Sketching Time on Analog Clocks (J)

Name: _____ Date: _____

Sketch each time on the clock face above it.

1. 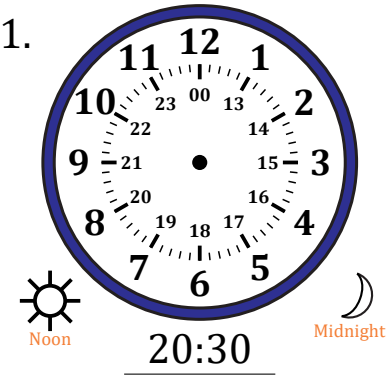

20:30

2. 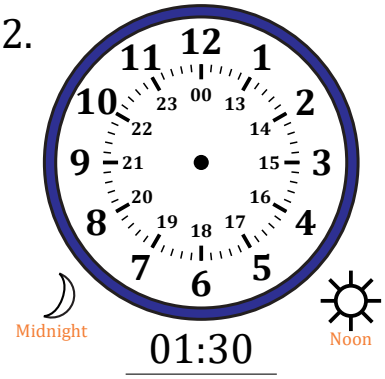

01:30

3. 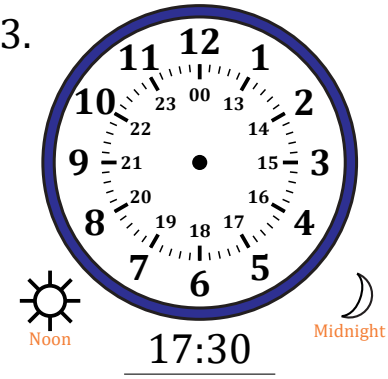

17:30

4. 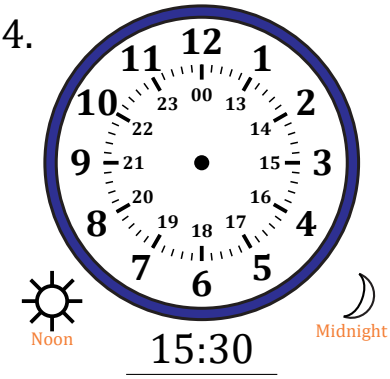

15:30

5. 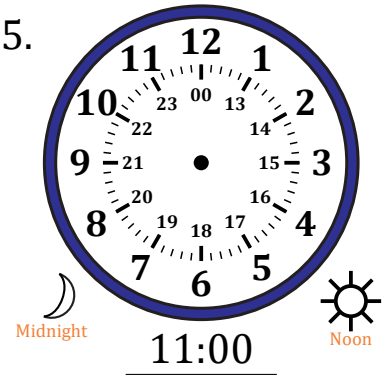

11:00

6. 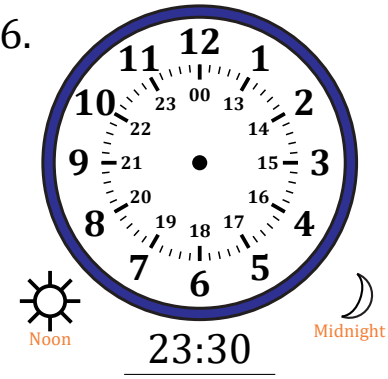

23:30

7. 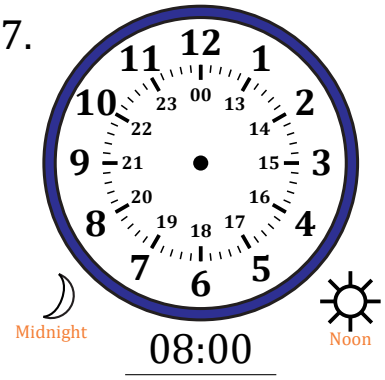

08:00

8. 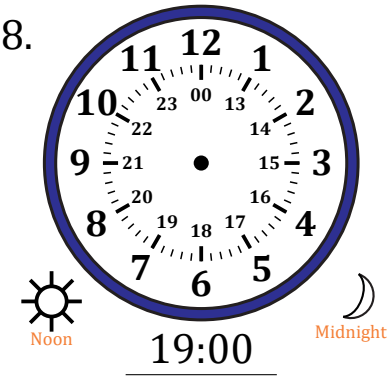

19:00

9. 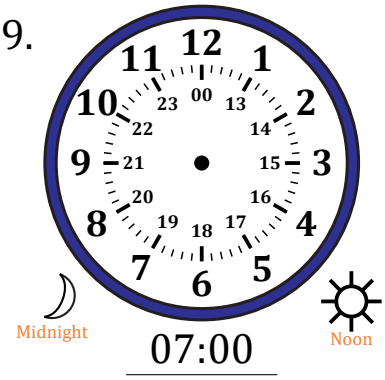

07:00

10. 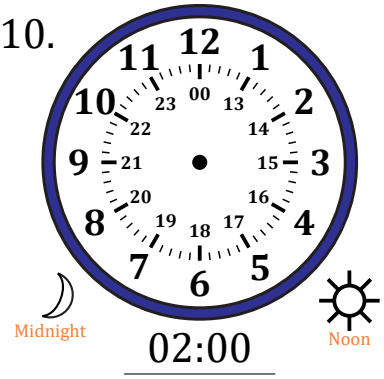

02:00

11. 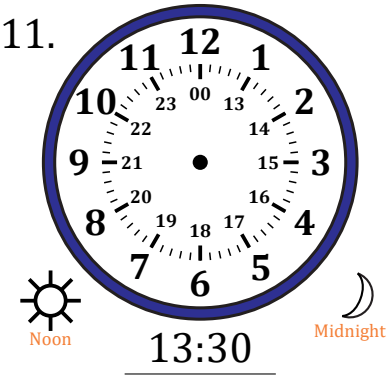

13:30

12. 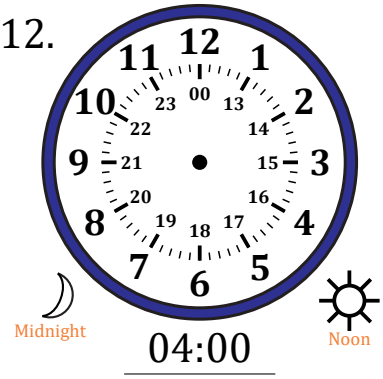

04:00

Sketching Time on Analog Clocks (J) Answers

Name: _____ Date: _____

Sketch each time on the clock face above it.

1. 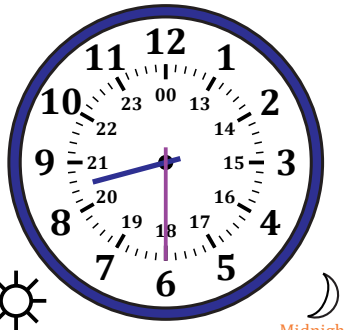

20:30

2. 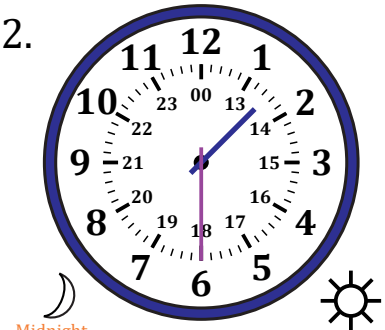

01:30

3. 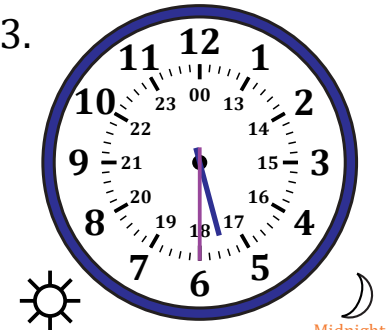

17:30

4. 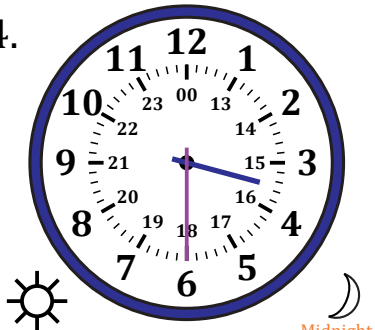

15:30

5. 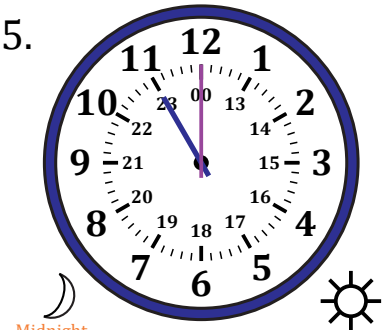

11:00

6. 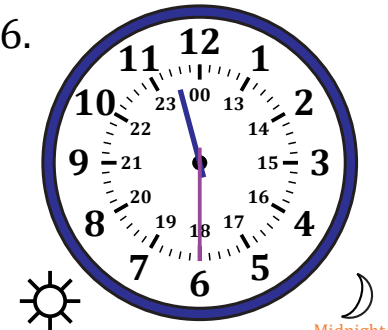

23:30

7. 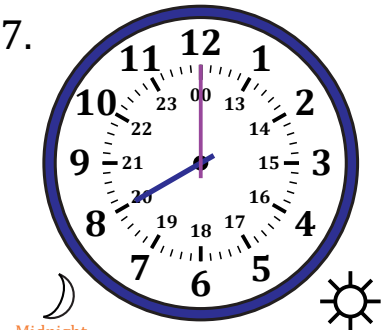

08:00

8. 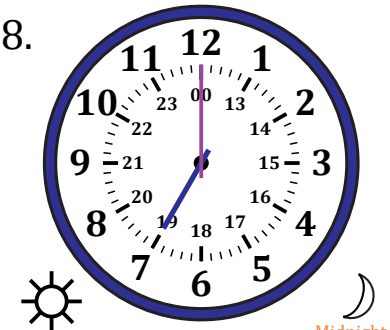

19:00

9. 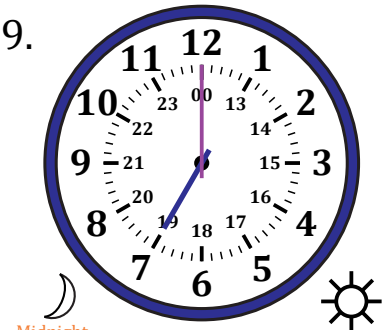

07:00

10. 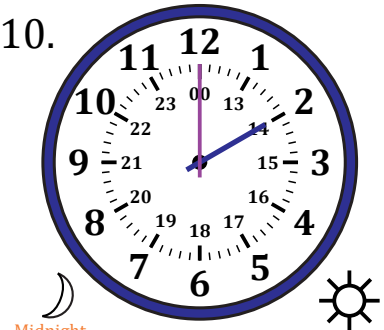

02:00

11. 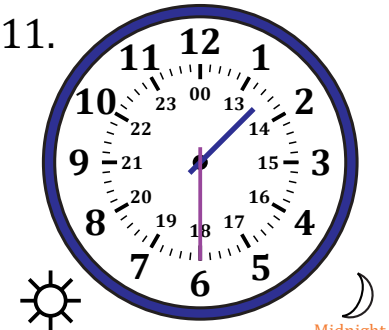

13:30

12. 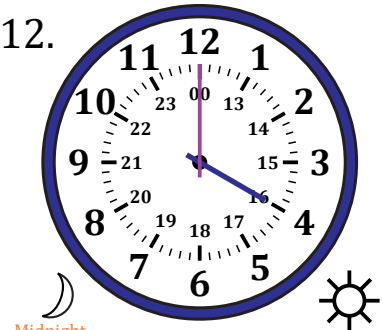

04:00