Sketching Time on Analog Clocks (A)

Name: _____ Date: _____

Sketch each time on the clock face above it.

1. 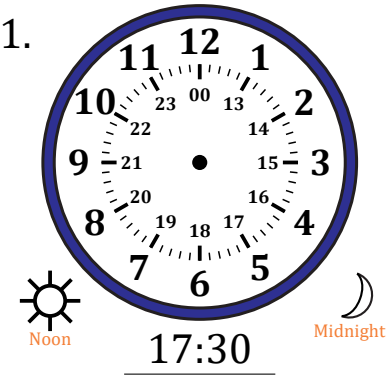

17:30

2. 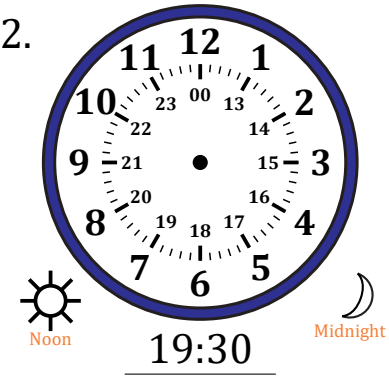

19:30

3. 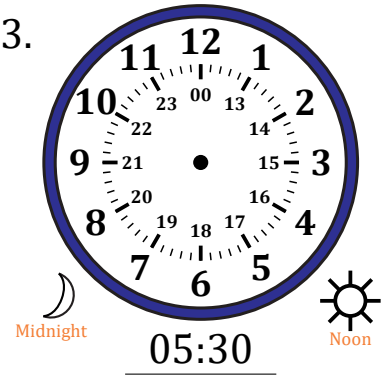

05:30

4. 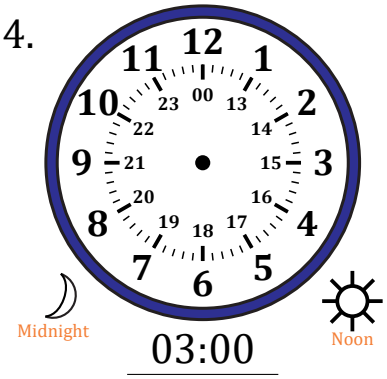

03:00

5. 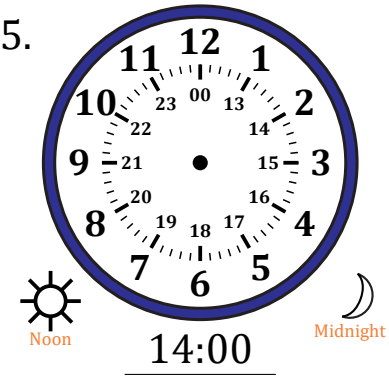

14:00

6. 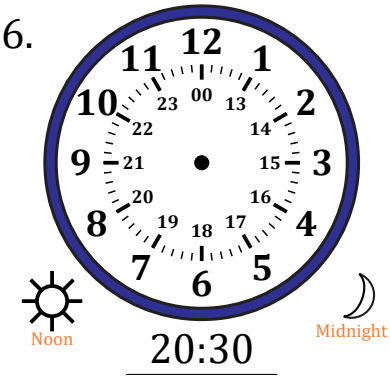

20:30

7. 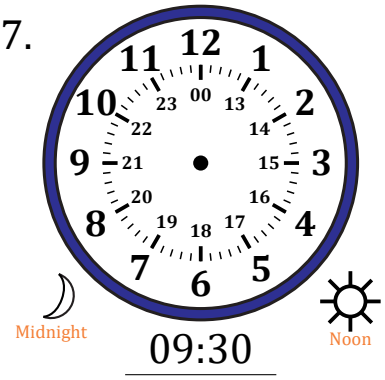

09:30

8. 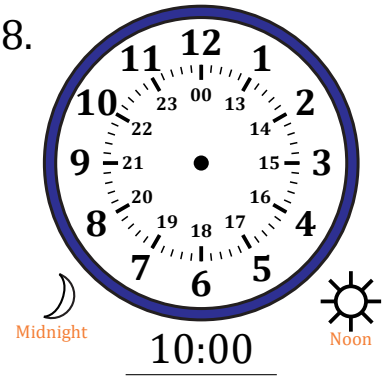

10:00

9. 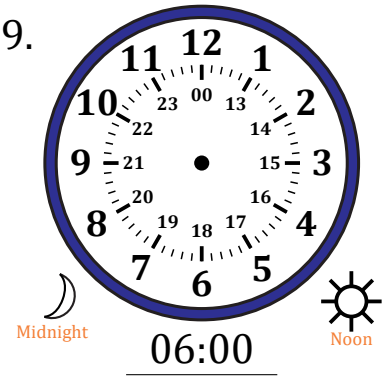

06:00

10. 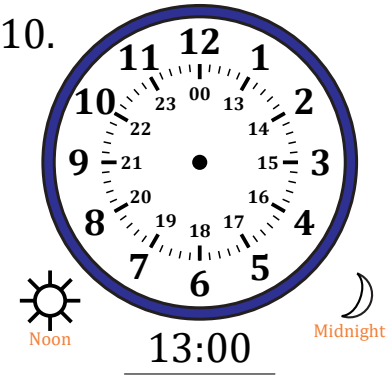

13:00

11. 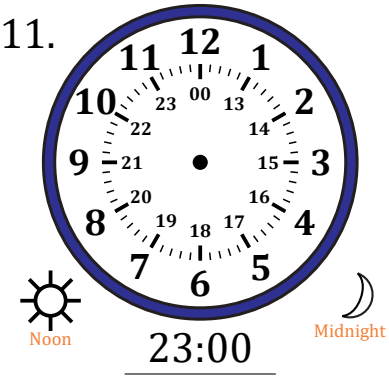

23:00

12. 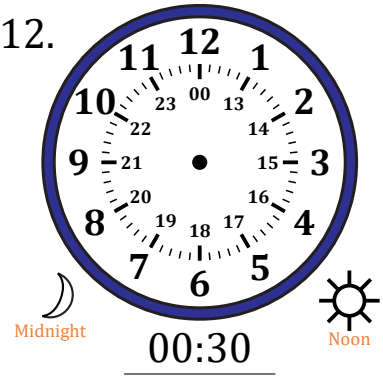

00:30

Sketching Time on Analog Clocks (A) Answers

Name: _____ Date: _____

Sketch each time on the clock face above it.

1. 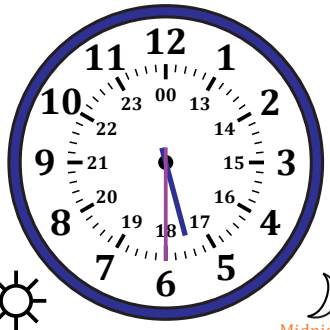

17:30

2. 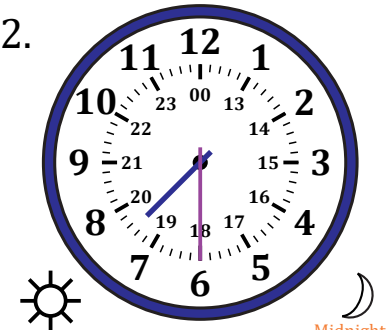

19:30

3. 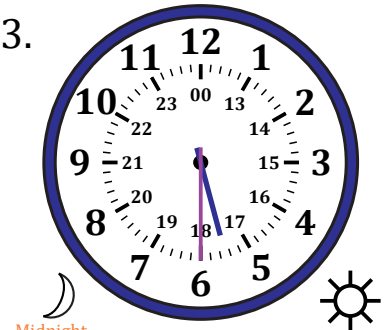

05:30

4. 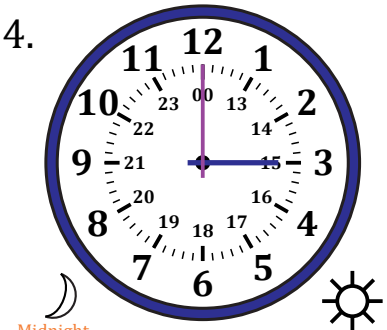

03:00

5. 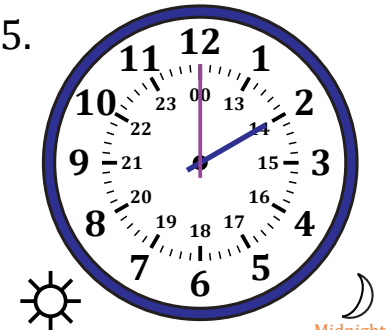

14:00

6. 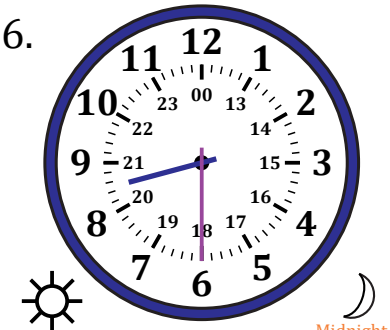

20:30

7. 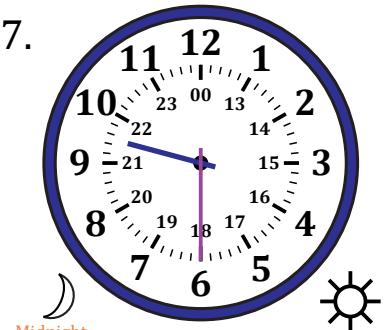

09:30

8. 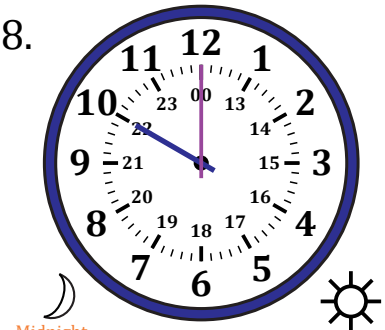

10:00

9. 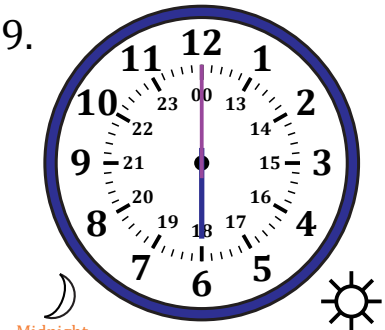

06:00

10. 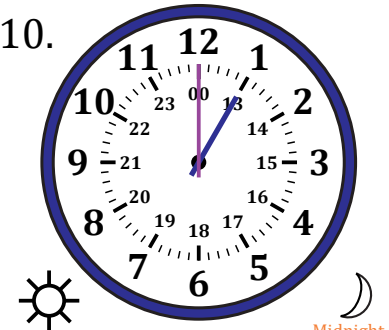

13:00

11. 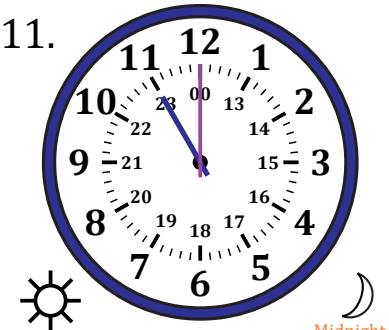

23:00

12. 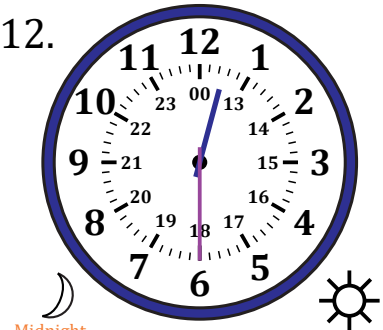

00:30

Sketching Time on Analog Clocks (B)

Name: _____ Date: _____

Sketch each time on the clock face above it.

1. 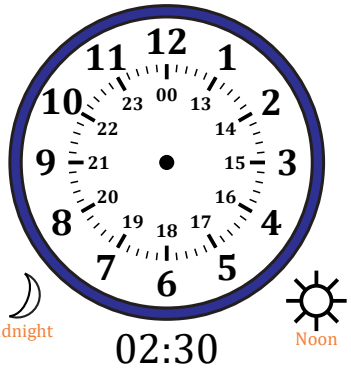

02:30

2. 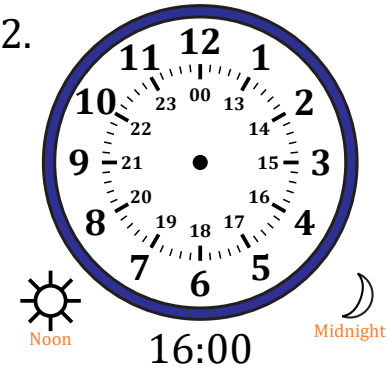

16:00

3. 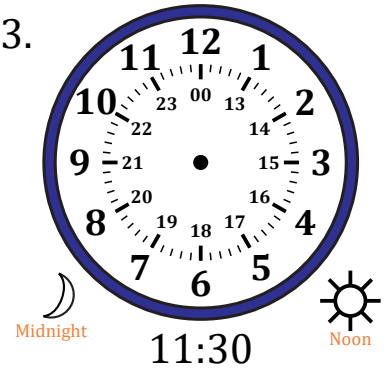

11:30

4. 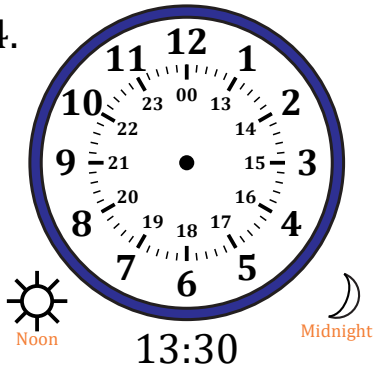

13:30

5. 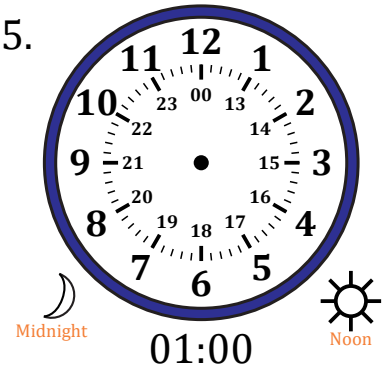

01:00

6. 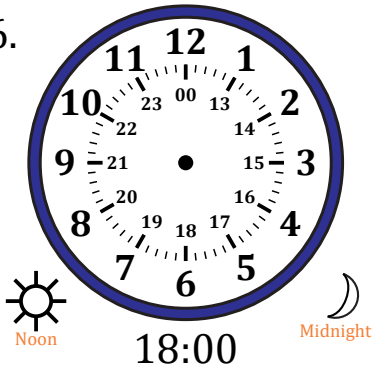

18:00

7. 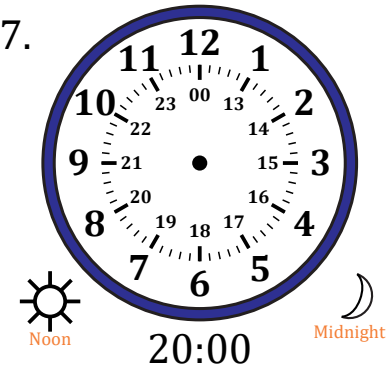

20:00

8. 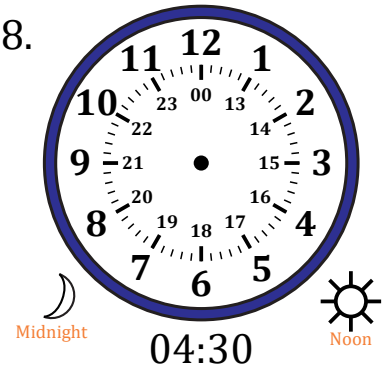

04:30

9. 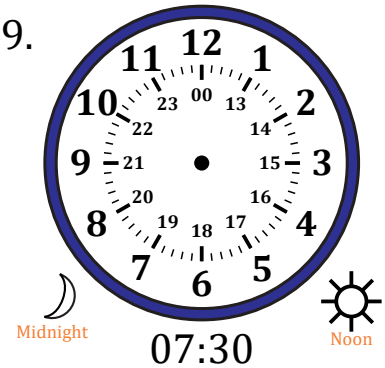

07:30

10. 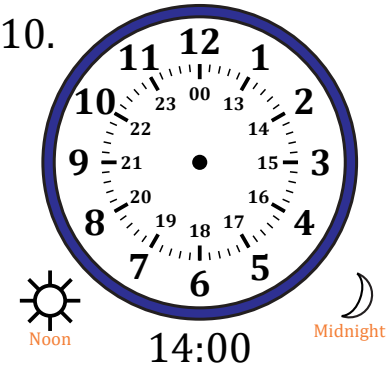

14:00

11. 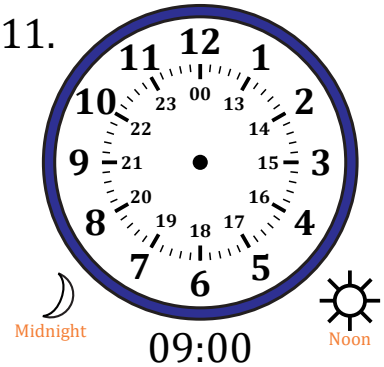

09:00

12. 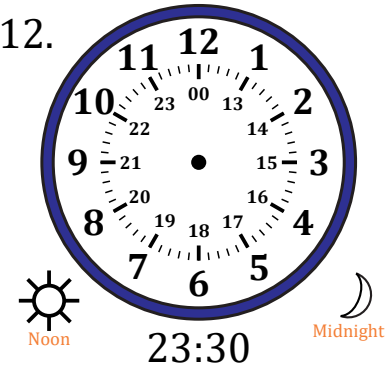

23:30

Sketching Time on Analog Clocks (B) Answers

Name: _____ Date: _____

Sketch each time on the clock face above it.

1. 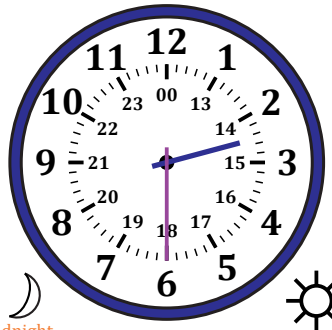

02:30

2. 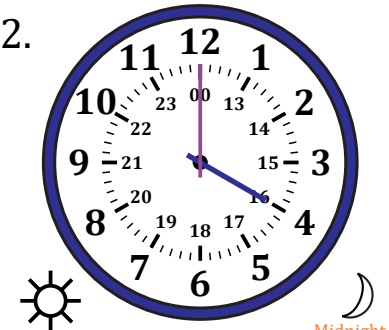

16:00

3. 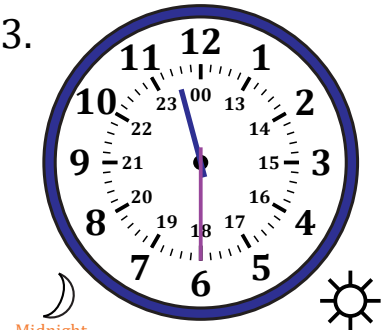

11:30

4. 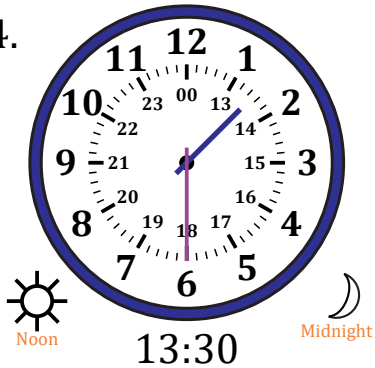

13:30

5. 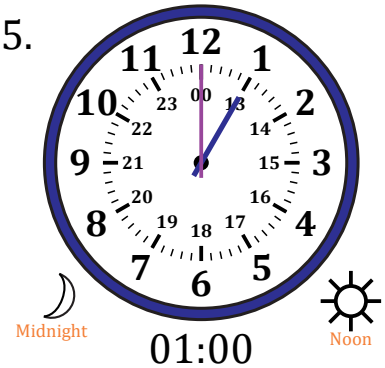

01:00

6. 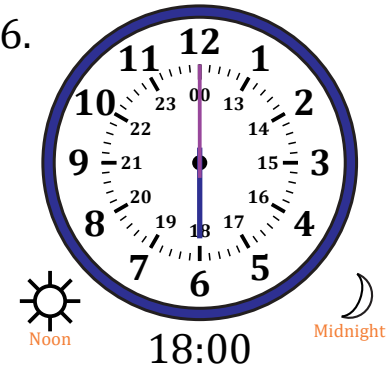

18:00

7. 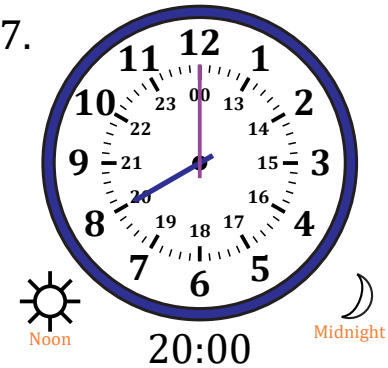

20:00

8. 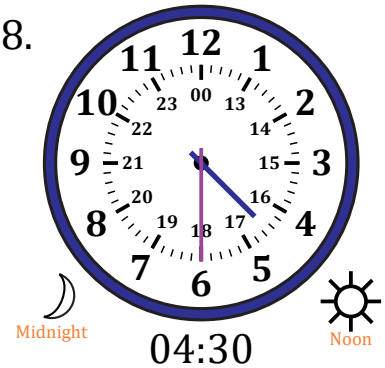

04:30

9. 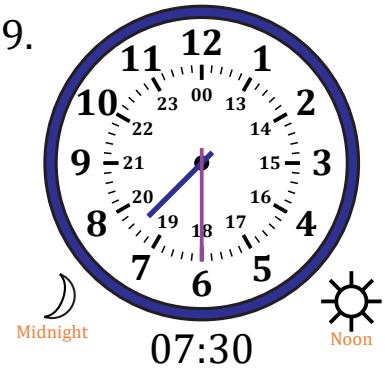

07:30

10. 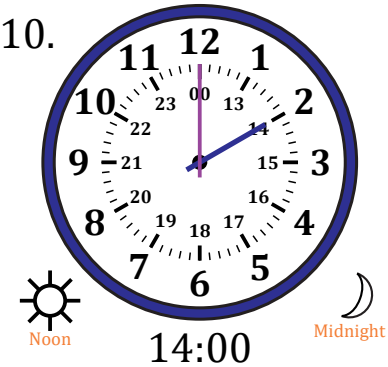

14:00

11. 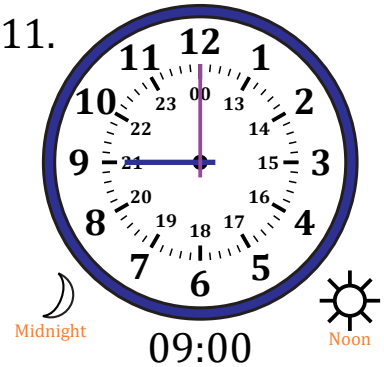

09:00

12. 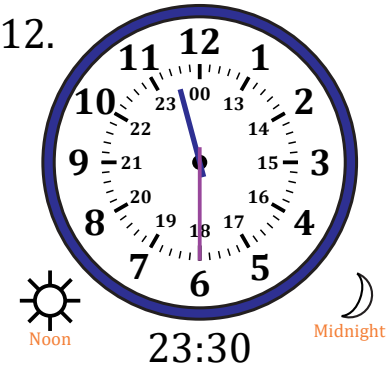

23:30

Sketching Time on Analog Clocks (C)

Name: _____ Date: _____

Sketch each time on the clock face above it.

1. 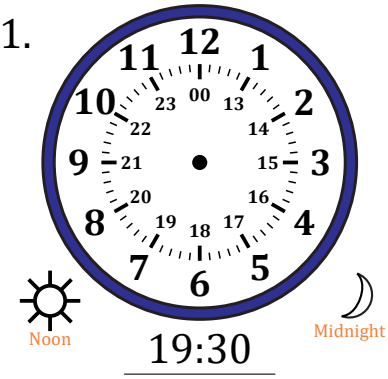

19:30

2. 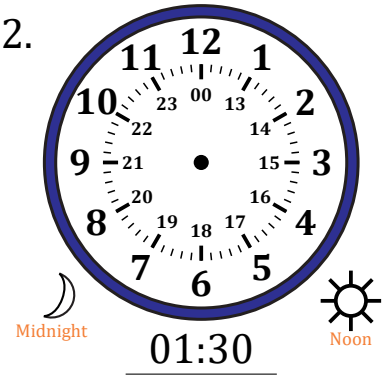

01:30

3. 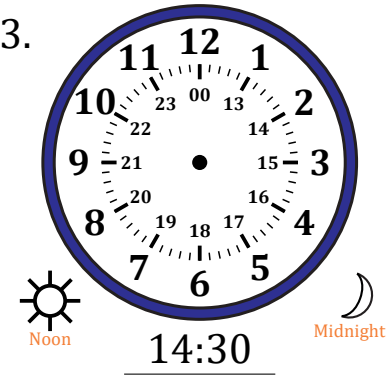

14:30

4. 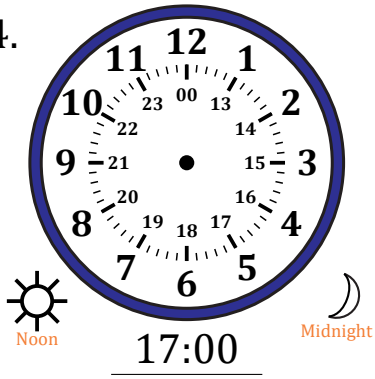

17:00

5. 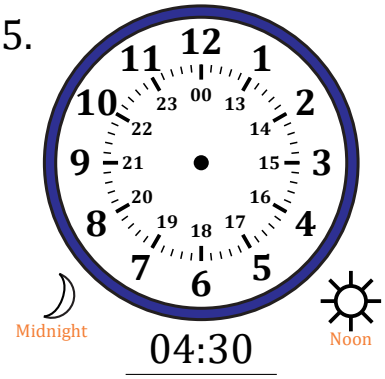

04:30

6. 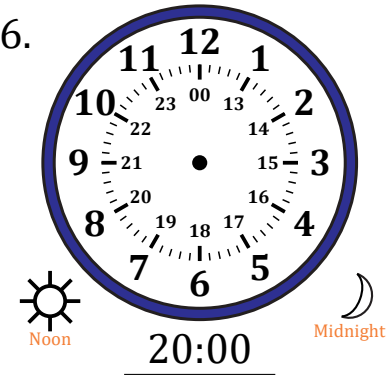

20:00

7. 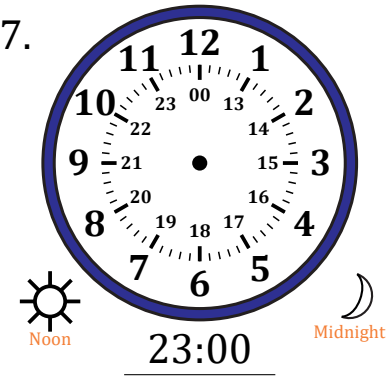

23:00

8. 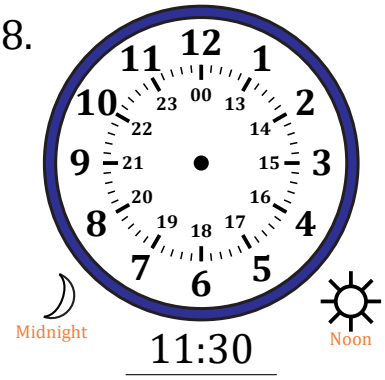

11:30

9. 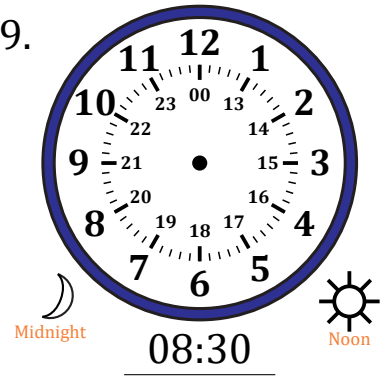

08:30

10. 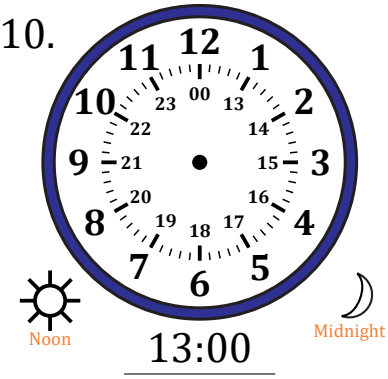

13:00

11. 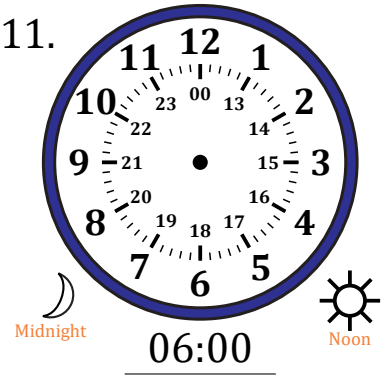

06:00

12. 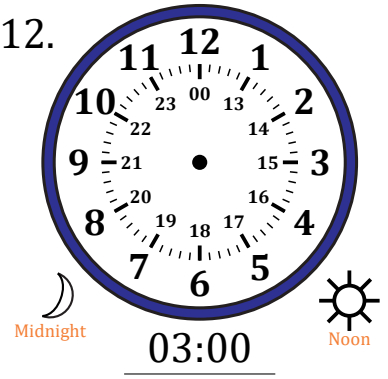

03:00

Sketching Time on Analog Clocks (C) Answers

Name: _____ Date: _____

Sketch each time on the clock face above it.

1. 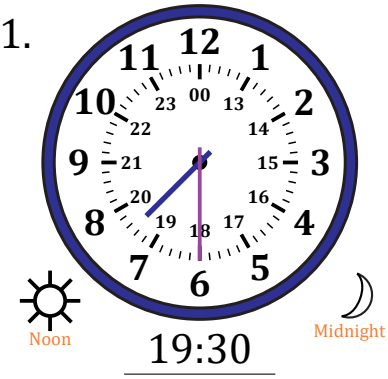

19:30

2. 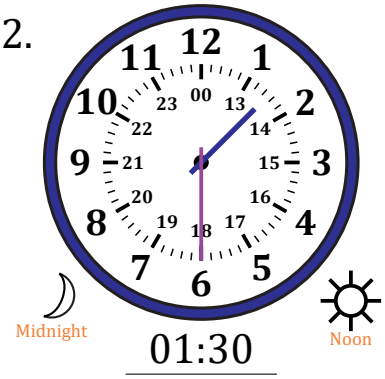

01:30

3. 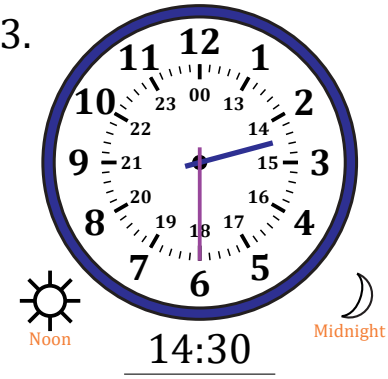

14:30

4. 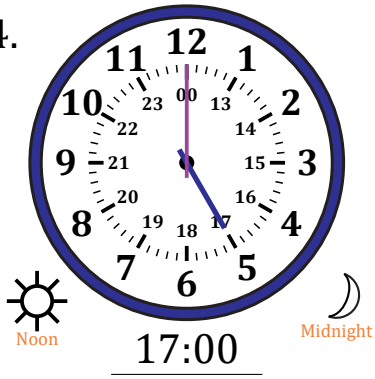

17:00

5. 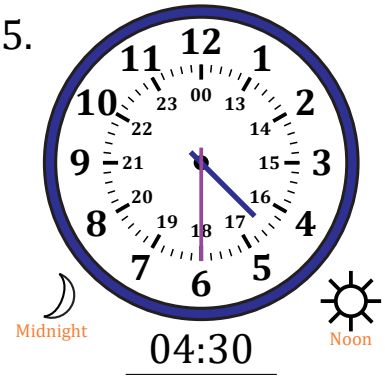

04:30

6. 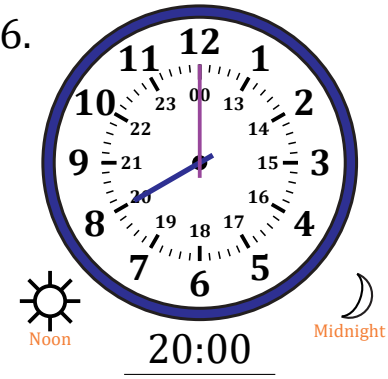

20:00

7. 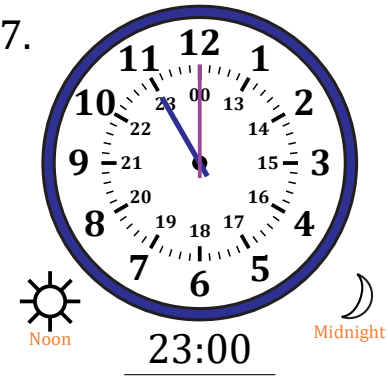

23:00

8. 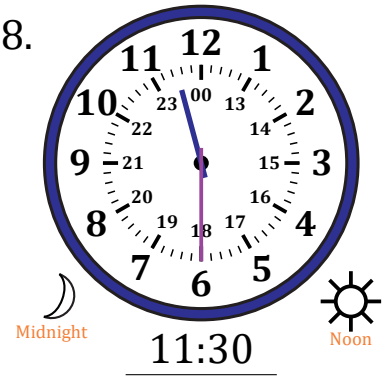

11:30

9. 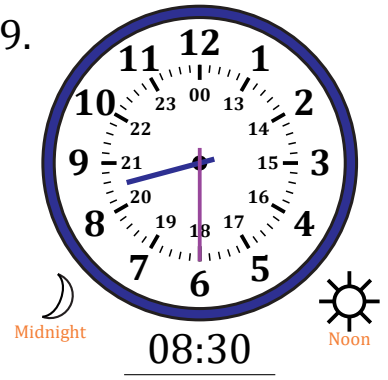

08:30

10. 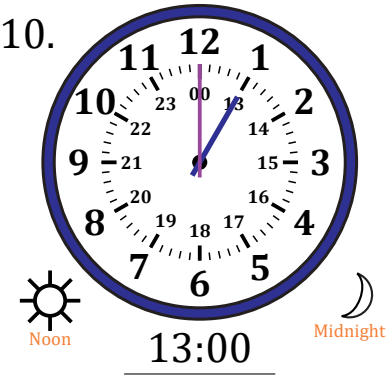

13:00

11. 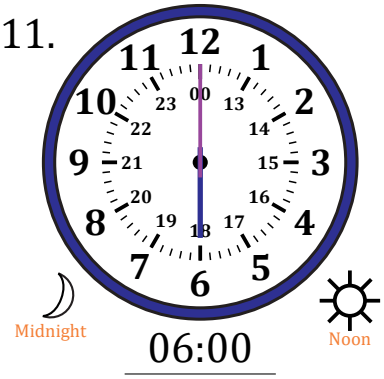

06:00

12. 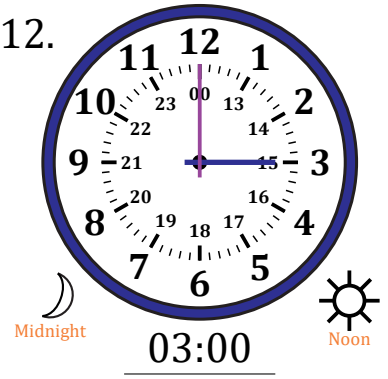

03:00

Sketching Time on Analog Clocks (D)

Name: _____ Date: _____

Sketch each time on the clock face above it.

1. 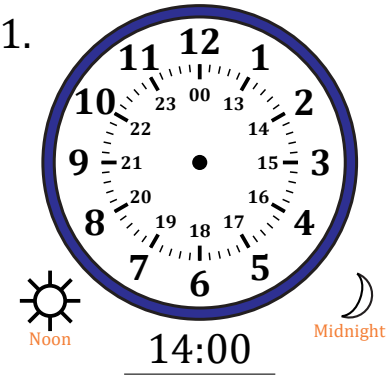

14:00

2. 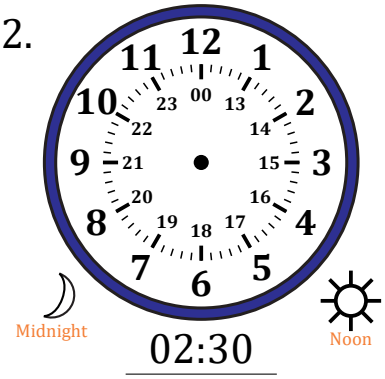

02:30

3. 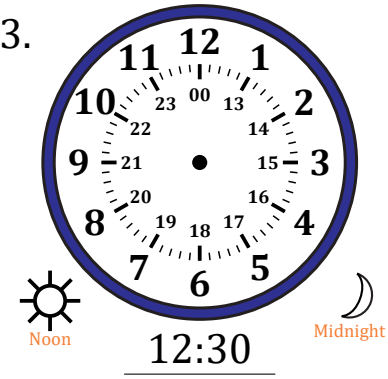

12:30

4. 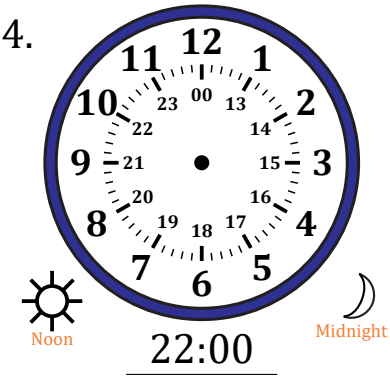

22:00

5. 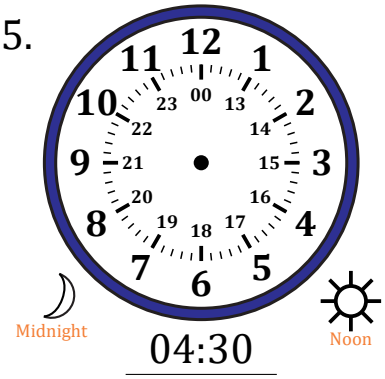

04:30

6. 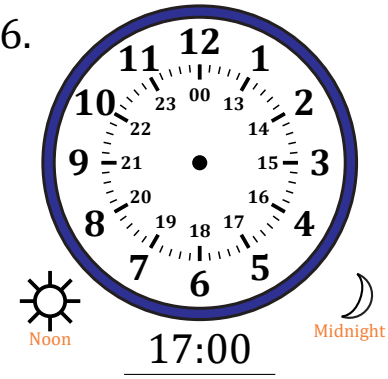

17:00

7. 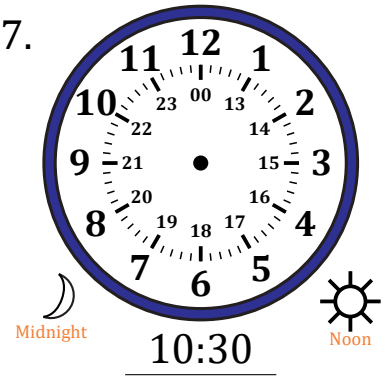

10:30

8. 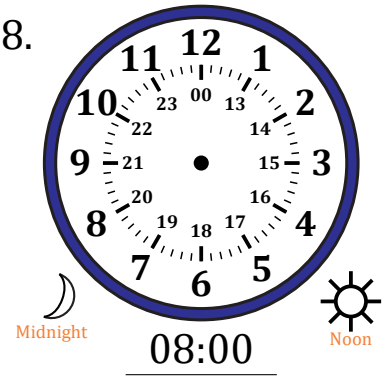

08:00

9. 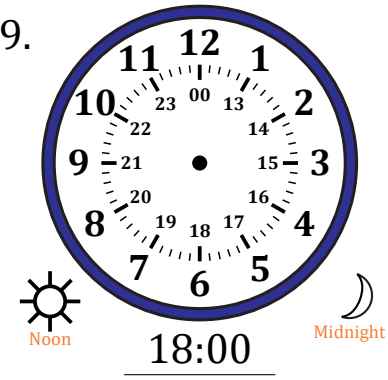

18:00

10. 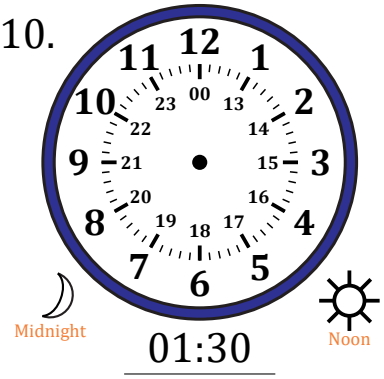

01:30

11. 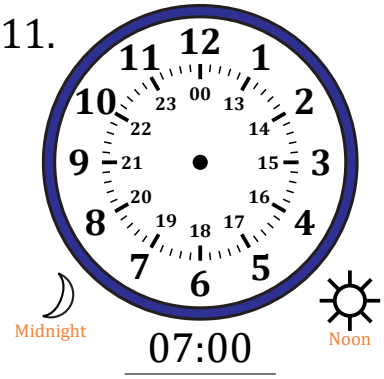

07:00

12. 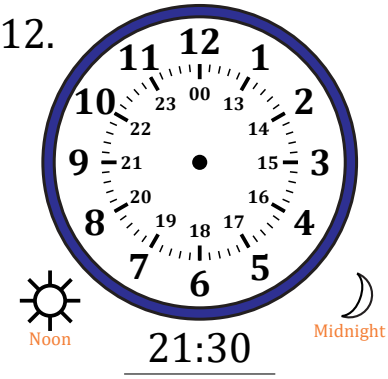

21:30

Sketching Time on Analog Clocks (D) Answers

Name: _____ Date: _____

Sketch each time on the clock face above it.

1. 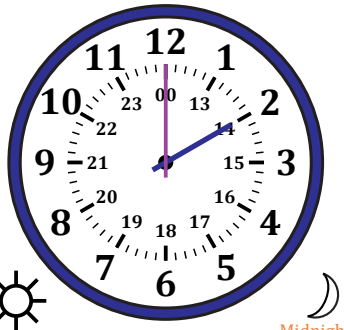

14:00

2. 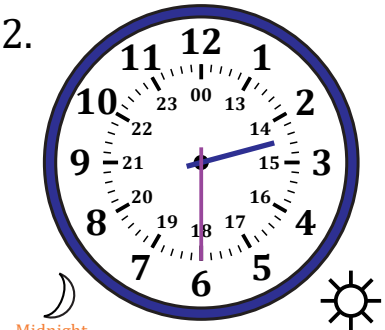

02:30

3. 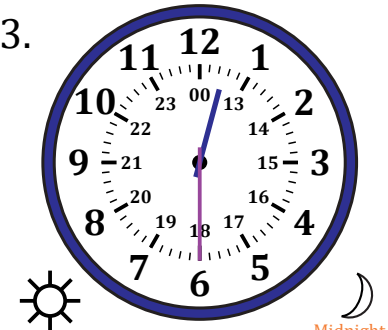

12:30

4. 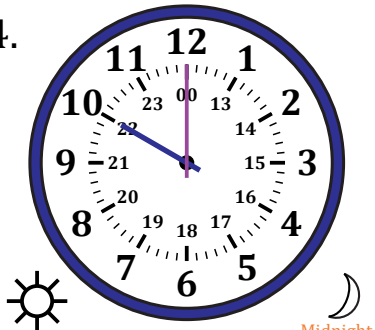

22:00

5. 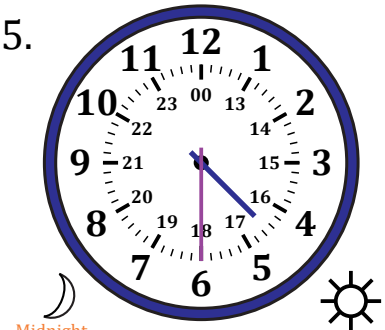

04:30

6. 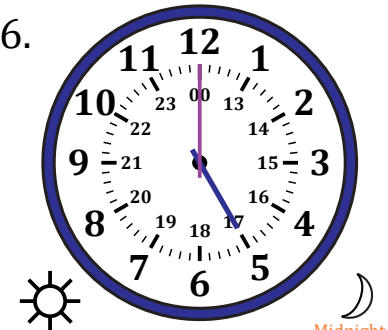

17:00

7. 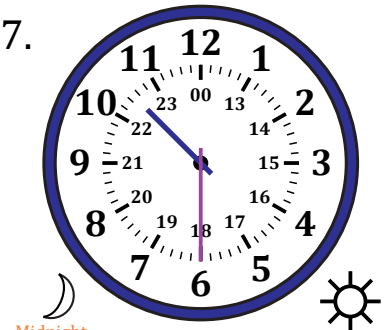

10:30

8. 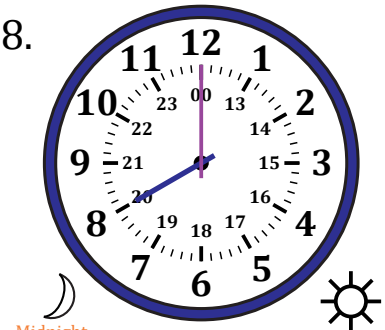

08:00

9. 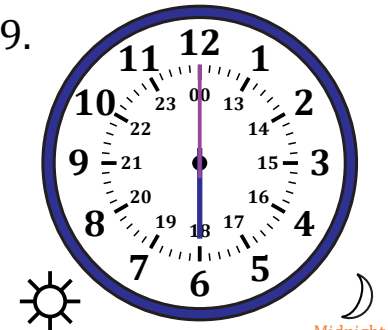

18:00

10. 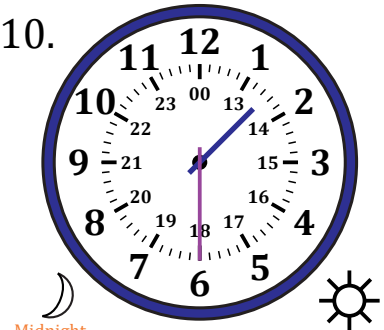

01:30

11. 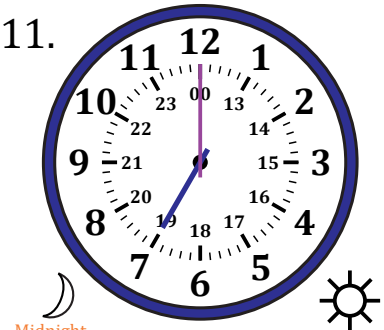

07:00

12. 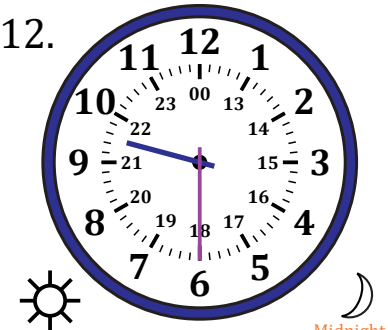

21:30

Sketching Time on Analog Clocks (E)

Name: _____ Date: _____

Sketch each time on the clock face above it.

1. 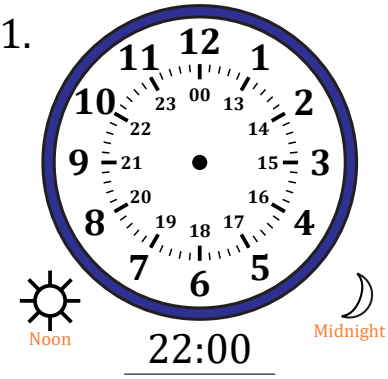

22:00

2. 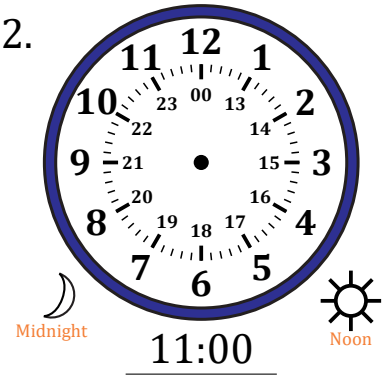

11:00

3. 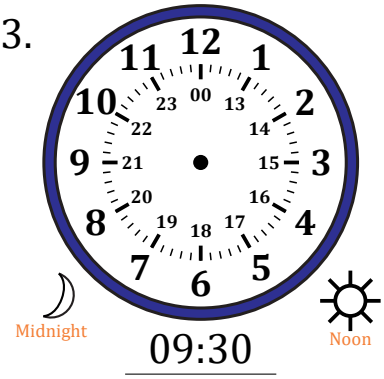

09:30

4. 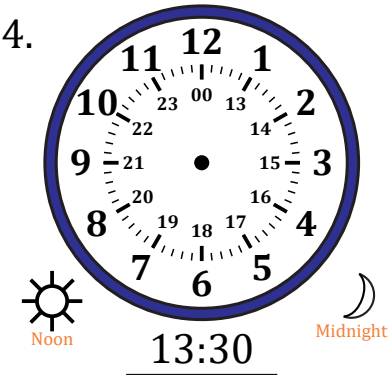

13:30

5. 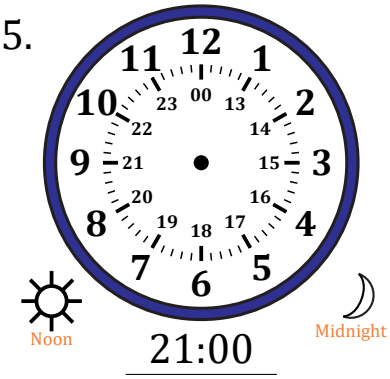

21:00

6. 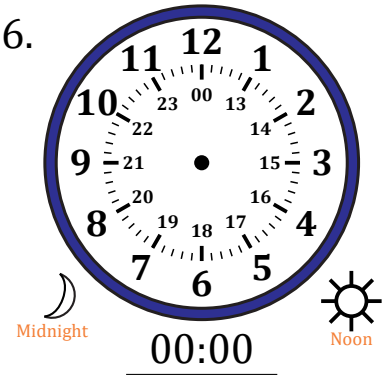

00:00

7. 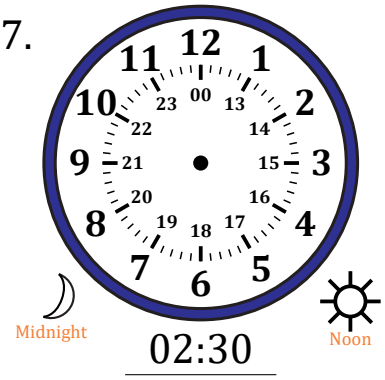

02:30

8. 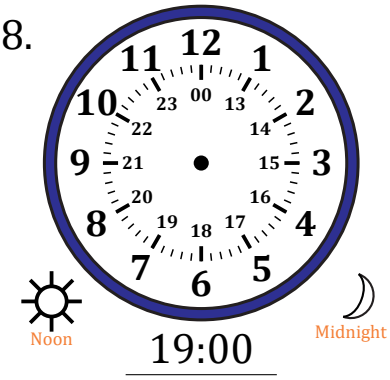

19:00

9. 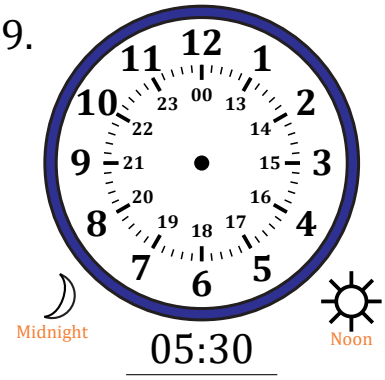

05:30

10. 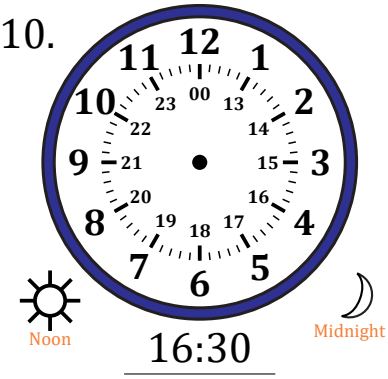

16:30

11. 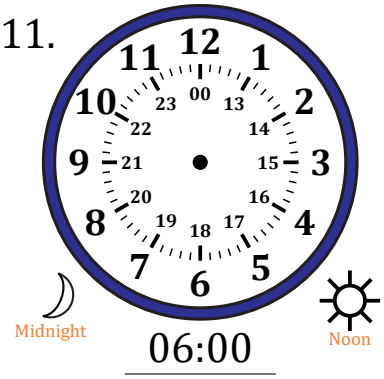

06:00

12. 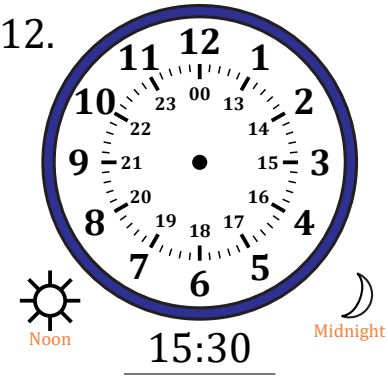

15:30

Sketching Time on Analog Clocks (E) Answers

Name: _____ Date: _____

Sketch each time on the clock face above it.

1. 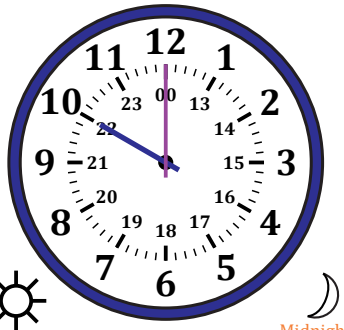

22:00

2. 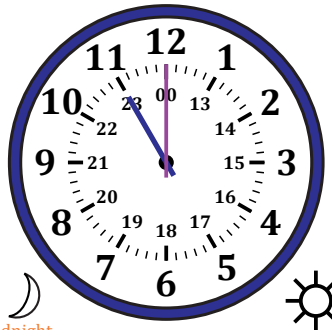

11:00

3. 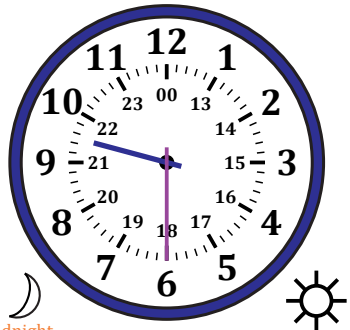

09:30

4. 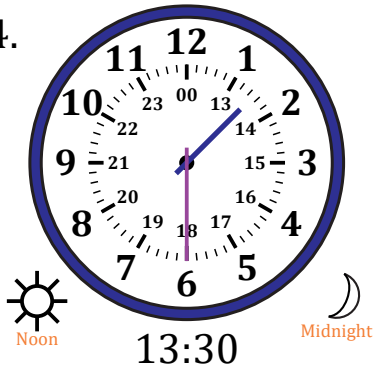

13:30

5. 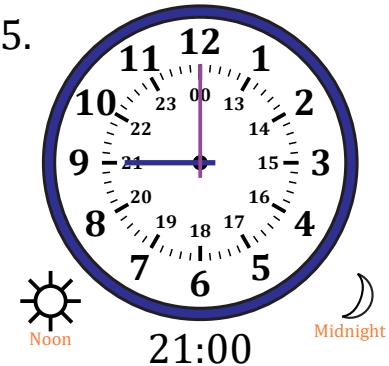

21:00

6. 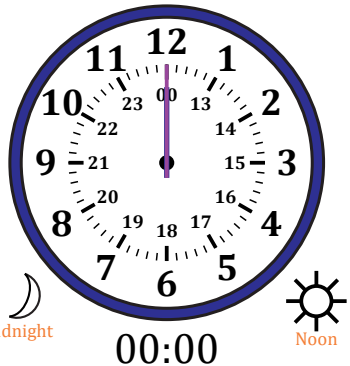

00:00

7. 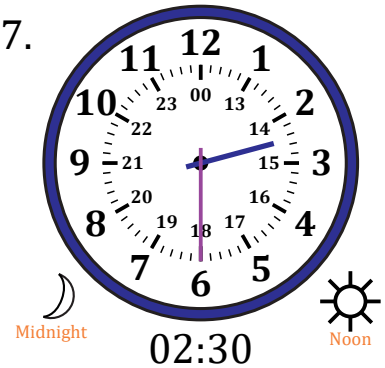

02:30

8. 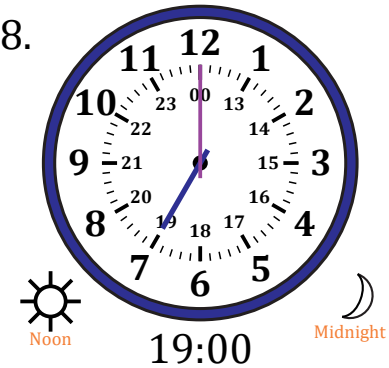

19:00

9. 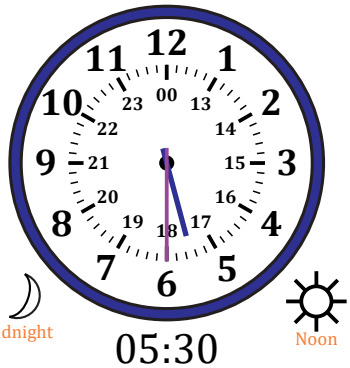

05:30

10. 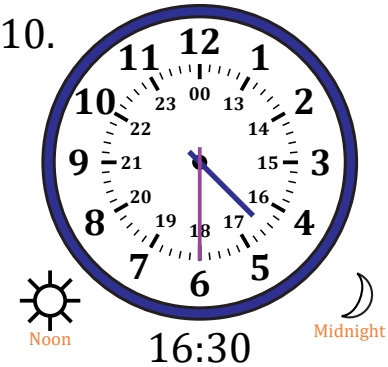

16:30

11. 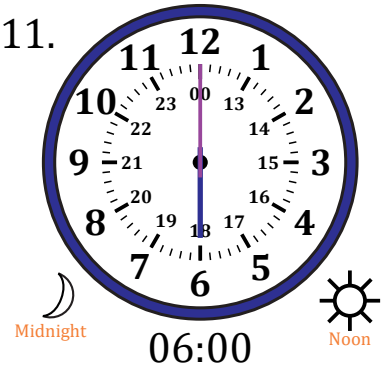

06:00

12. 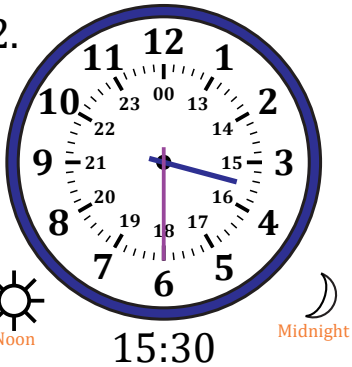

15:30

Sketching Time on Analog Clocks (F)

Name: _____ Date: _____

Sketch each time on the clock face above it.

1. 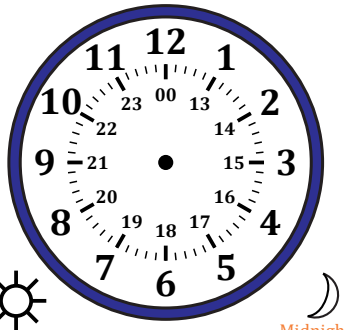

15:00

2. 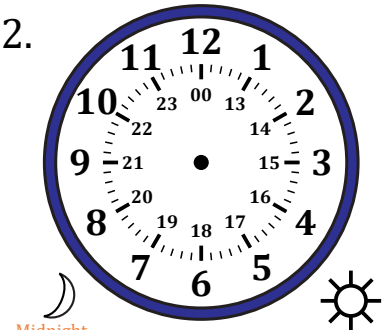

07:30

3. 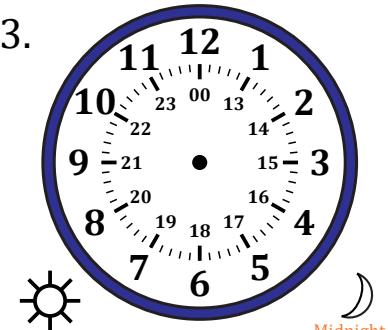

20:30

4. 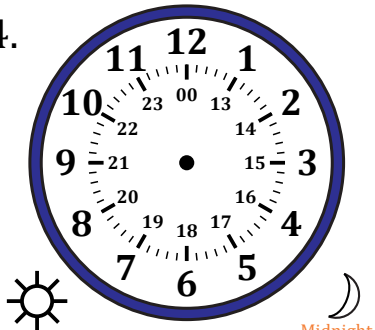

17:00

5. 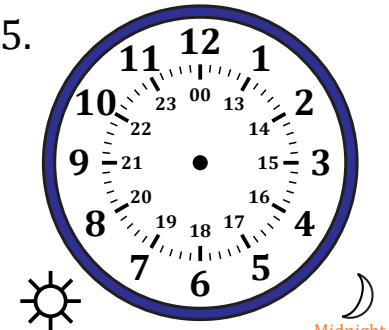

19:30

6. 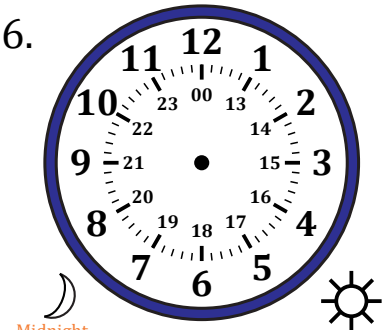

10:00

7. 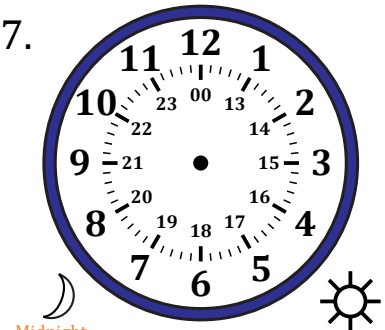

04:30

8. 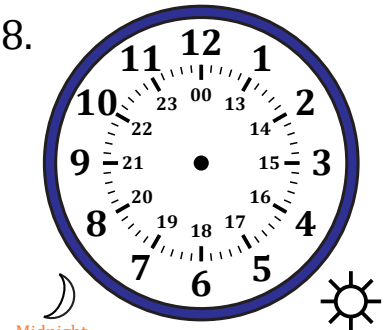

02:30

9. 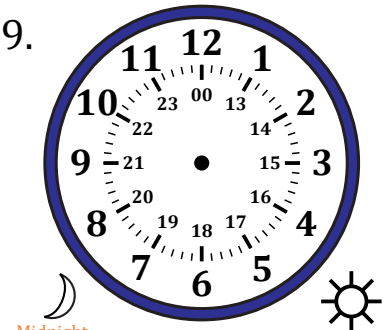

01:00

10. 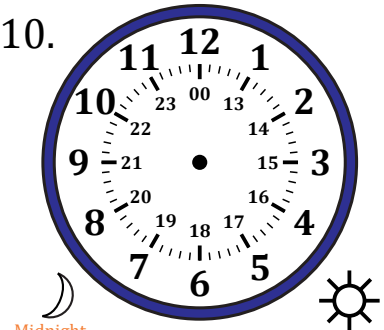

08:00

11. 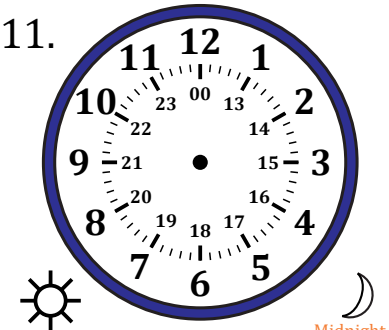

13:30

12. 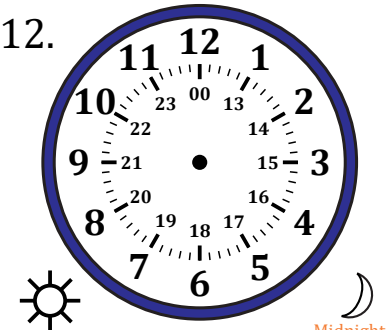

22:00

Sketching Time on Analog Clocks (F) Answers

Name: _____ Date: _____

Sketch each time on the clock face above it.

1. 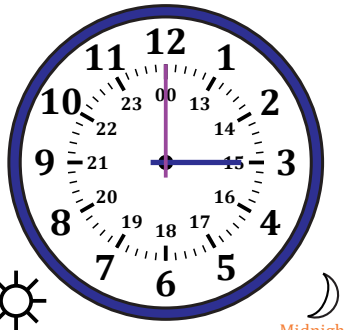

15:00

2. 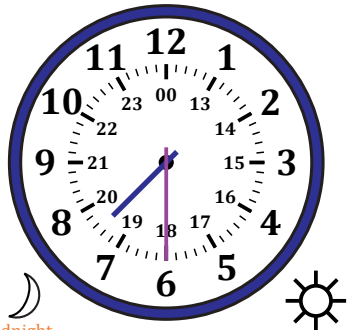

07:30

3. 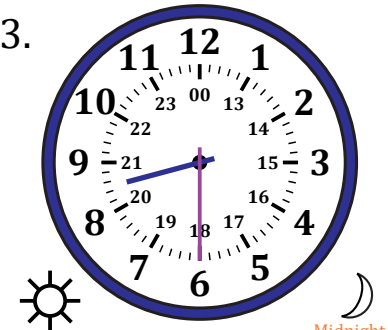

20:30

4. 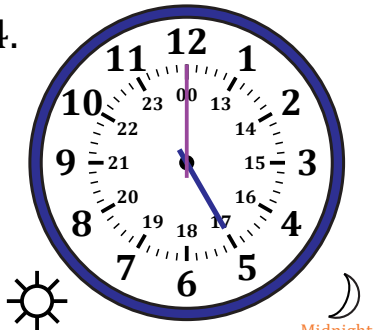

17:00

5. 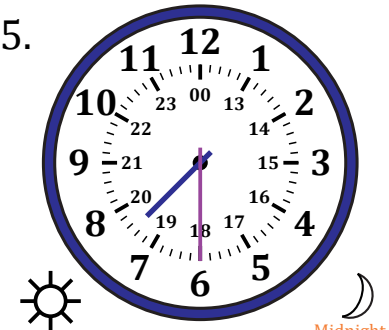

19:30

6. 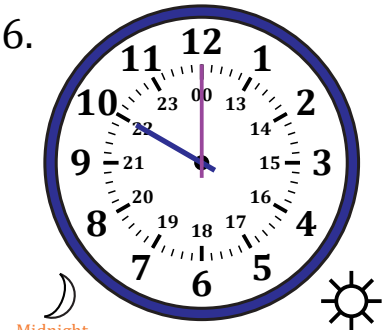

10:00

7. 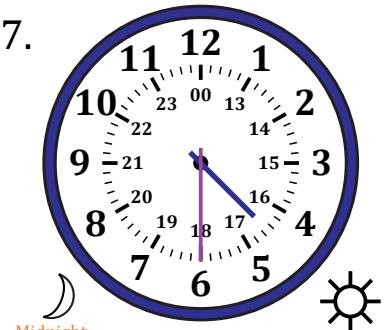

04:30

8. 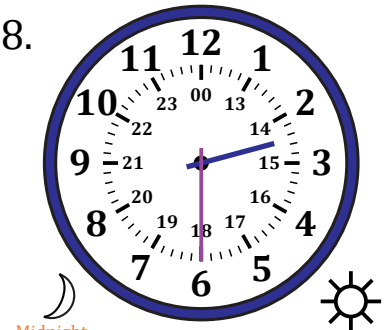

02:30

9. 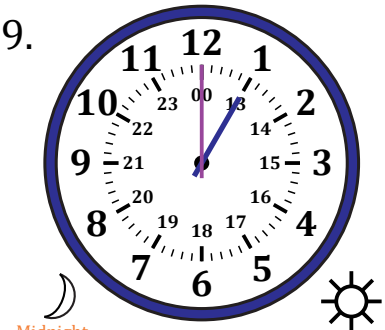

01:00

10. 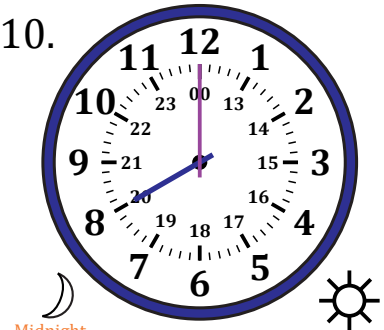

08:00

11. 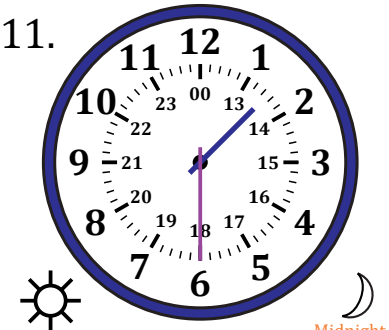

13:30

12. 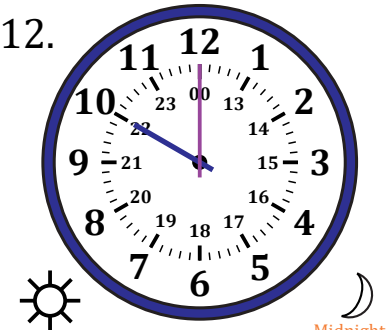

22:00

Sketching Time on Analog Clocks (G)

Name: _____ Date: _____

Sketch each time on the clock face above it.

1. 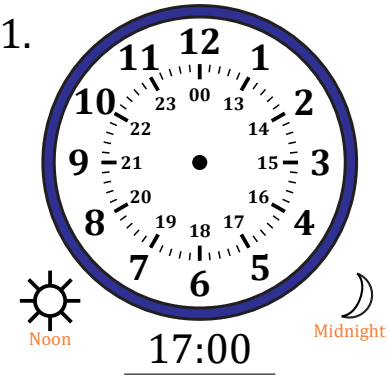

17:00

2. 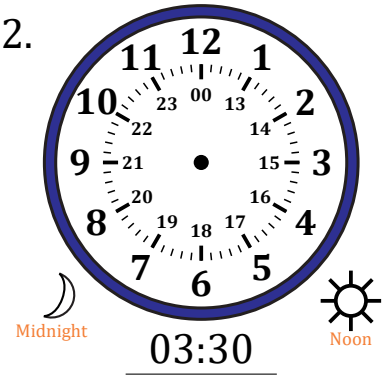

03:30

3. 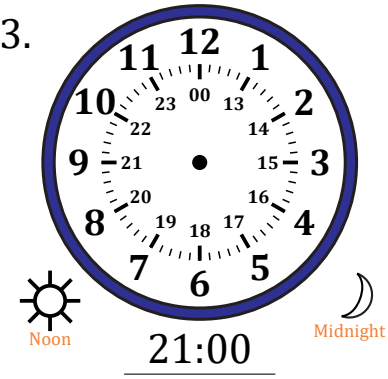

21:00

4. 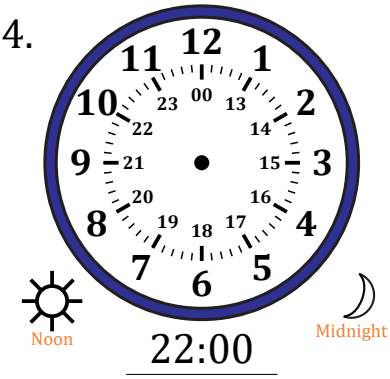

22:00

5. 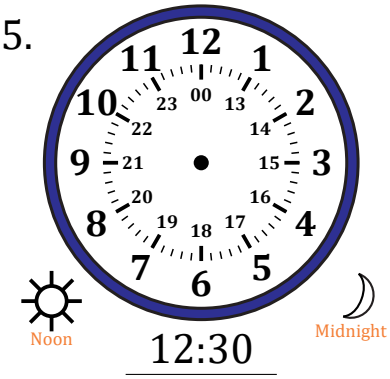

12:30

6. 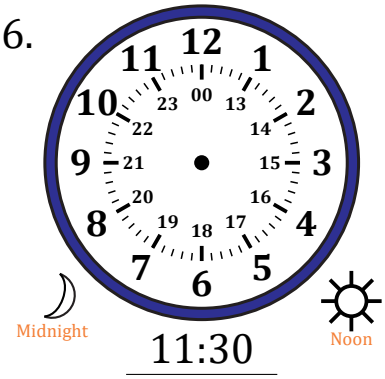

11:30

7. 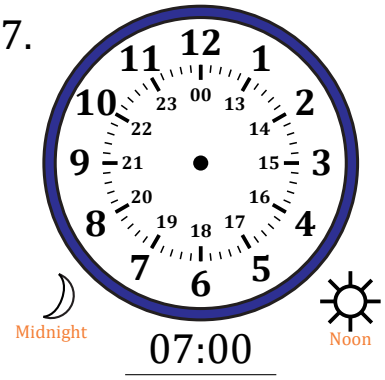

07:00

8. 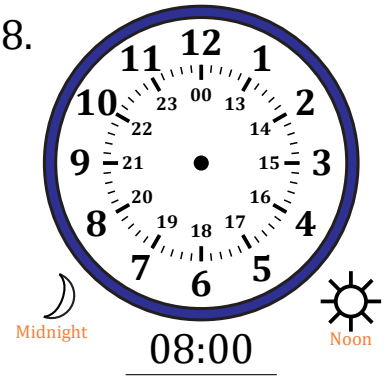

08:00

9. 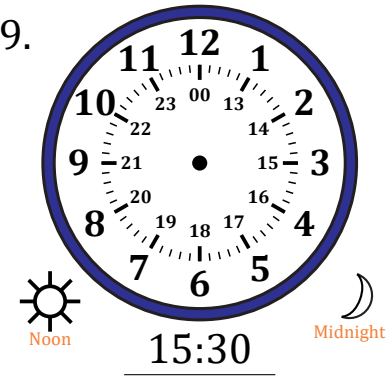

15:30

10. 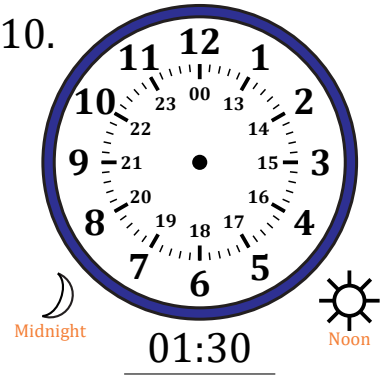

01:30

11. 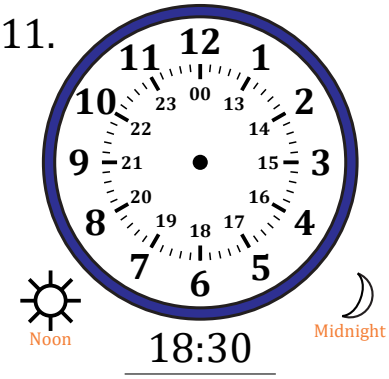

18:30

12. 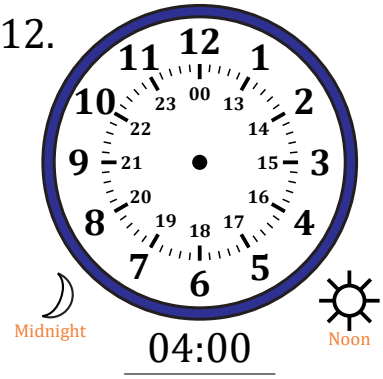

04:00

Sketching Time on Analog Clocks (G) Answers

Name: _____ Date: _____

Sketch each time on the clock face above it.

1. 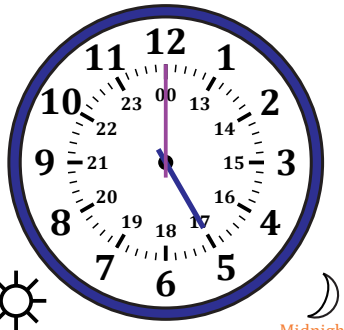

17:00

2. 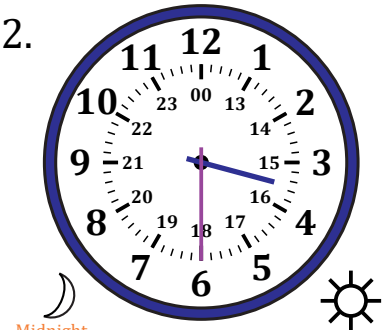

03:30

3. 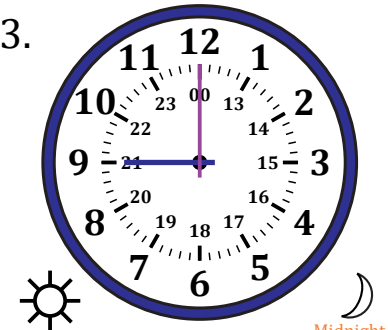

21:00

4. 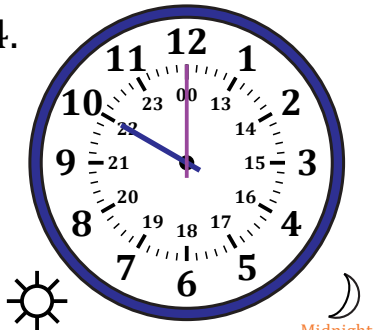

22:00

5. 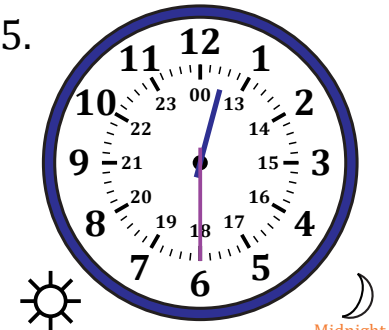

12:30

6. 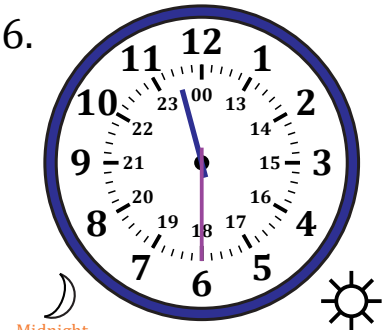

11:30

7. 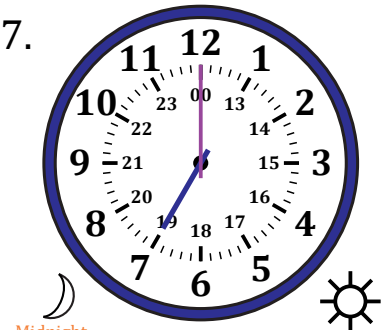

07:00

8. 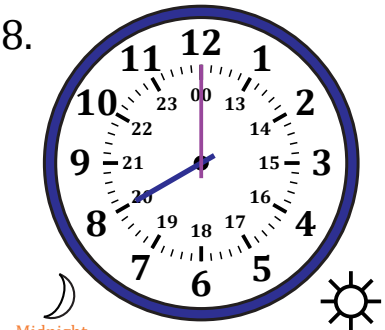

08:00

9. 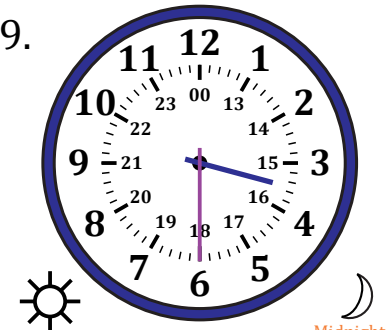

15:30

10. 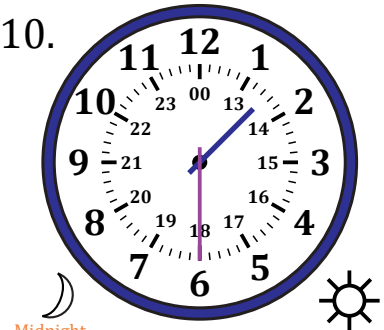

01:30

11. 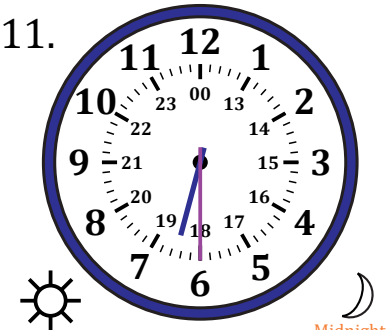

18:30

12. 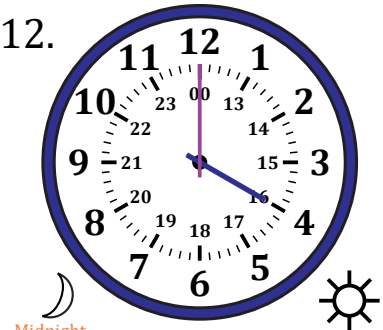

04:00

Sketching Time on Analog Clocks (H)

Name: _____ Date: _____

Sketch each time on the clock face above it.

1. 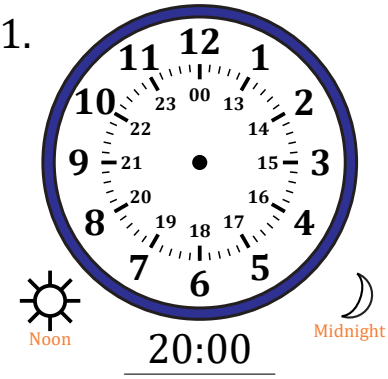

20:00

2. 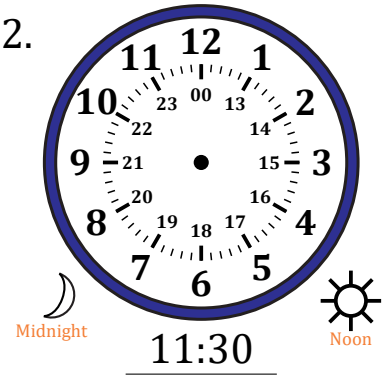

11:30

3. 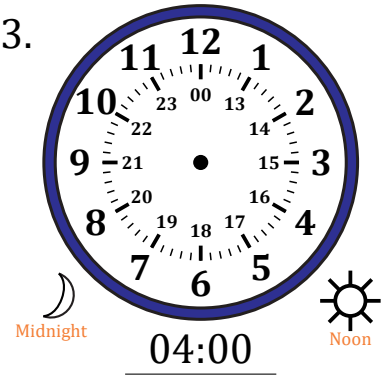

04:00

4. 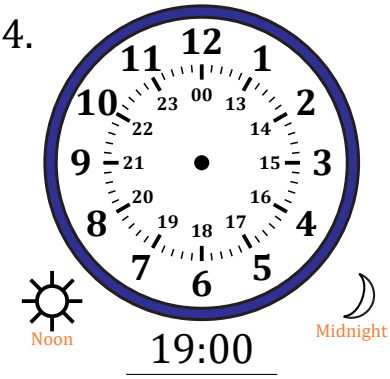

19:00

5. 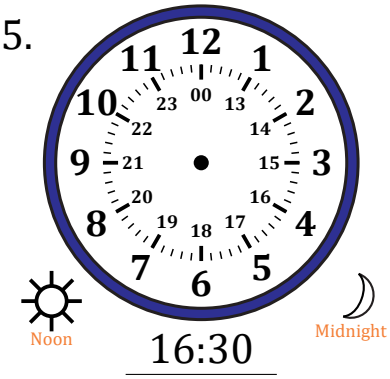

16:30

6. 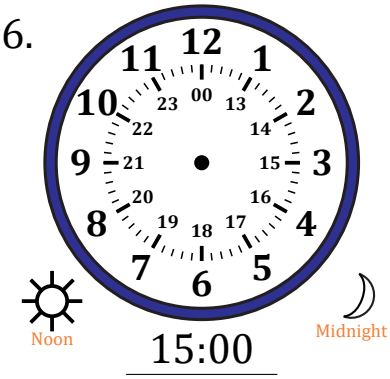

15:00

7. 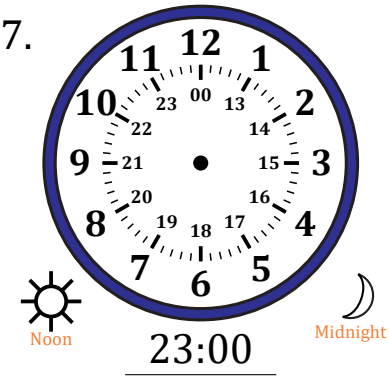

23:00

8. 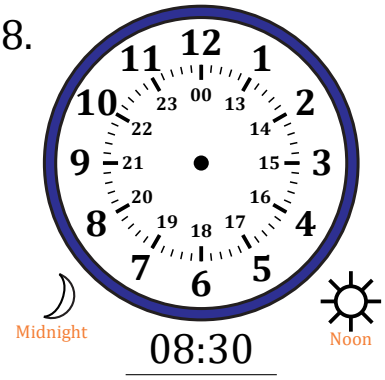

08:30

9. 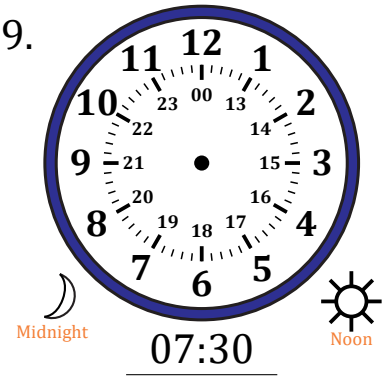

07:30

10. 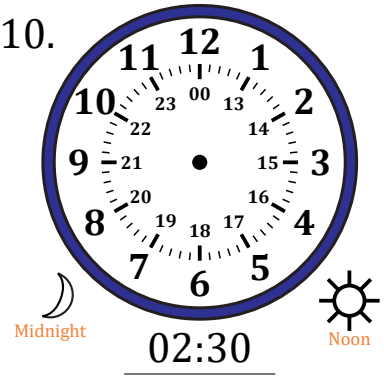

02:30

11. 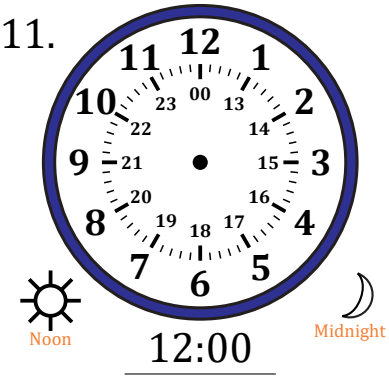

12:00

12. 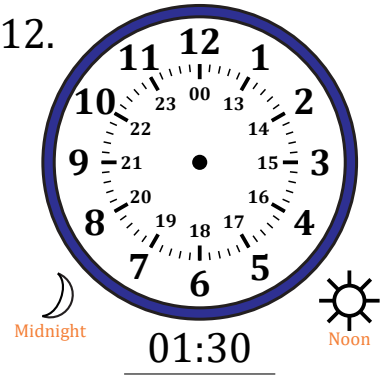

01:30

Sketching Time on Analog Clocks (H) Answers

Name: _____ Date: _____

Sketch each time on the clock face above it.

1. 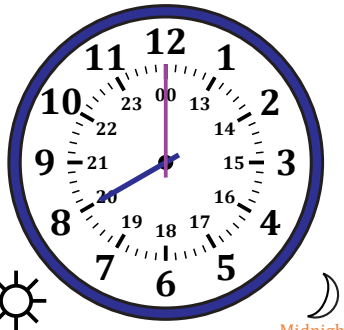

20:00

2. 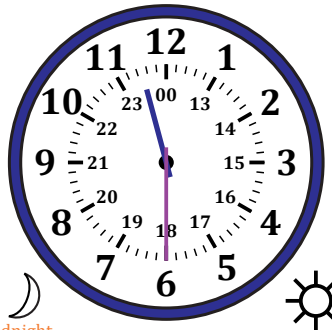

11:30

3. 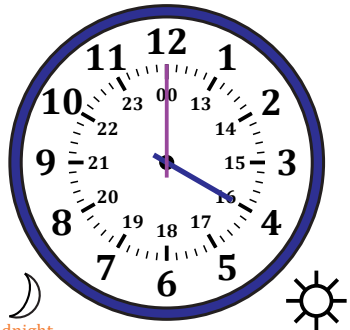

04:00

4. 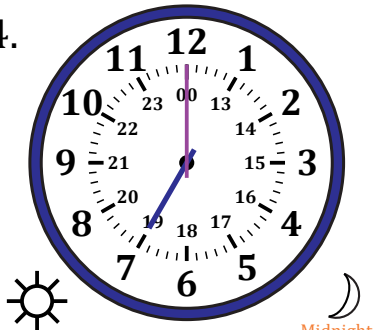

19:00

5. 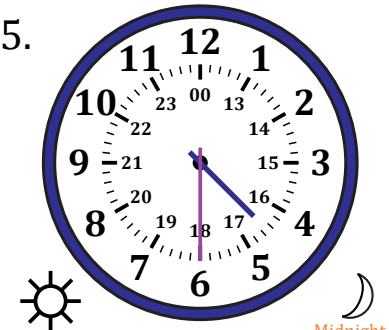

16:30

6. 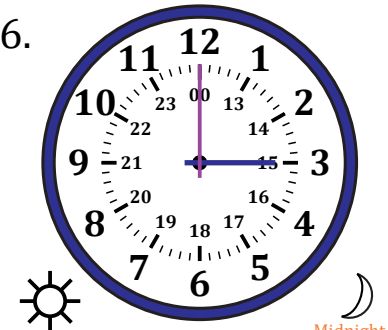

15:00

7. 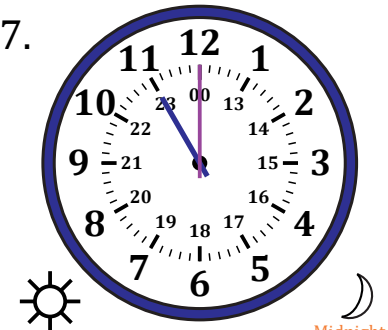

23:00

8. 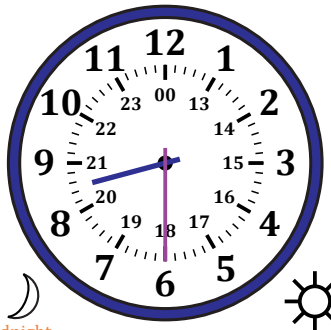

08:30

9. 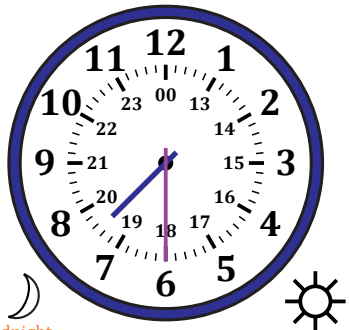

07:30

10. 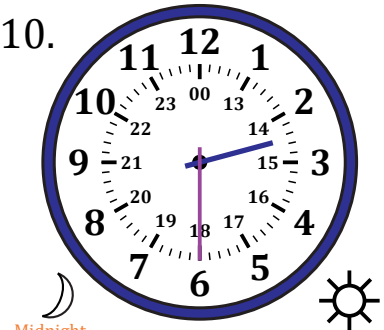

02:30

11. 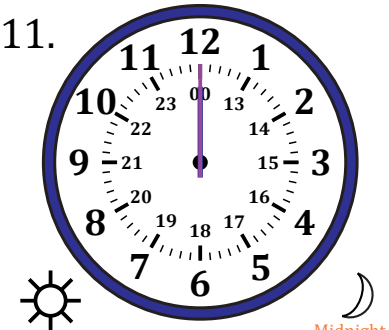

12:00

12. 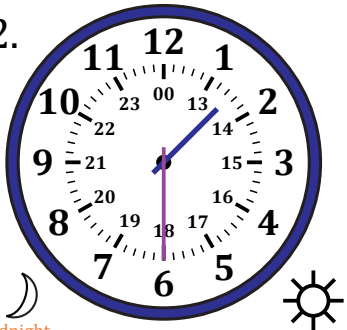

01:30

Sketching Time on Analog Clocks (I)

Name: _____ Date: _____

Sketch each time on the clock face above it.

1. 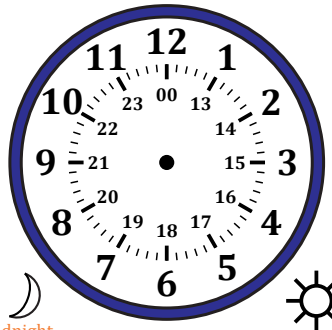

03:30

2. 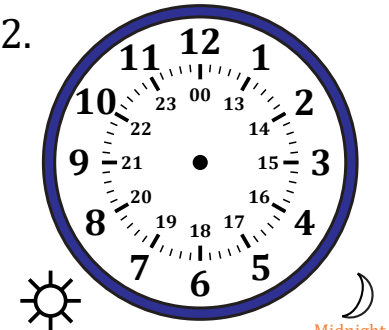

23:00

3. 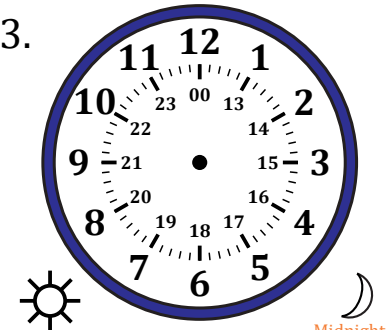

12:00

4. 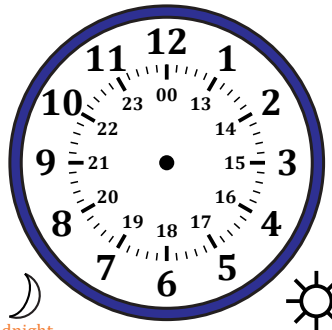

09:30

5. 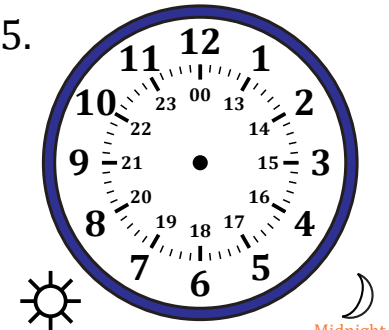

19:30

6. 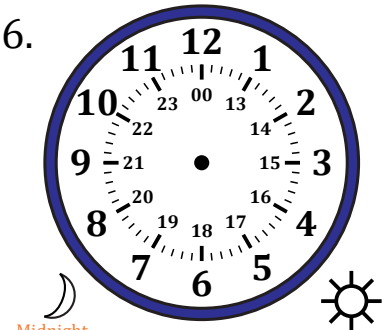

11:00

7. 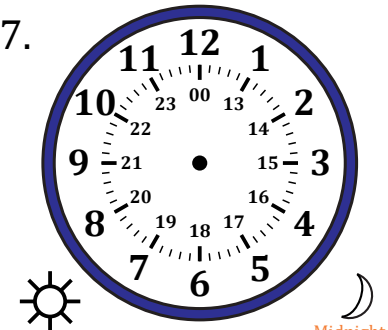

17:30

8. 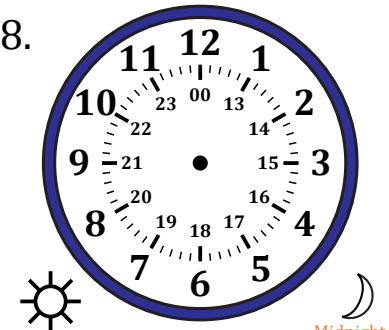

15:00

9. 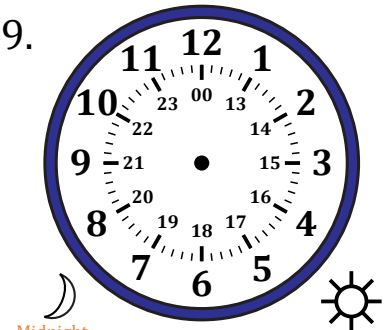

05:30

10. 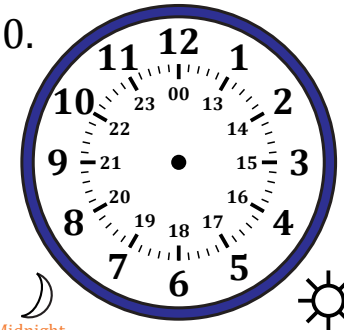

00:00

11. 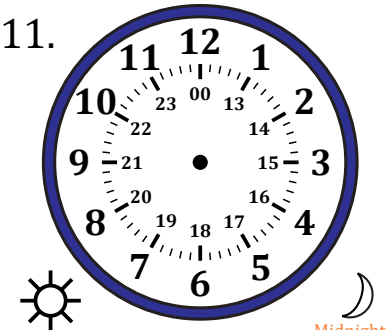

21:00

12. 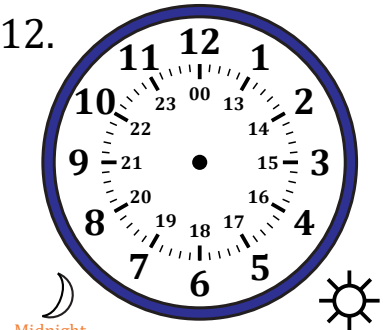

06:30

Sketching Time on Analog Clocks (I) Answers

Name: _____ Date: _____

Sketch each time on the clock face above it.

1. 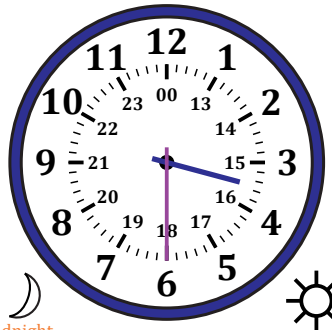

03:30

2. 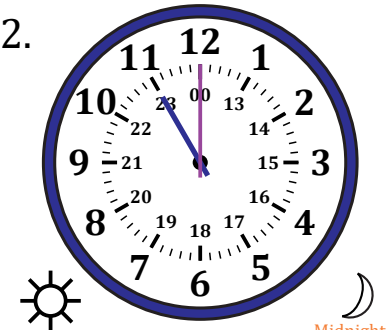

23:00

3. 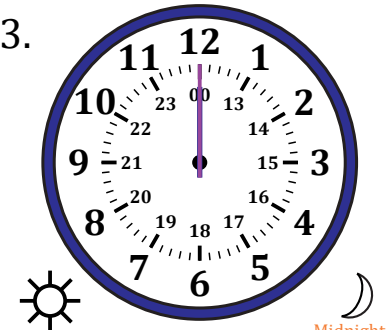

12:00

4. 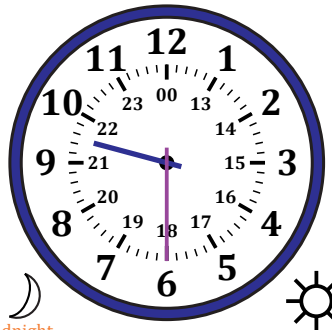

09:30

5. 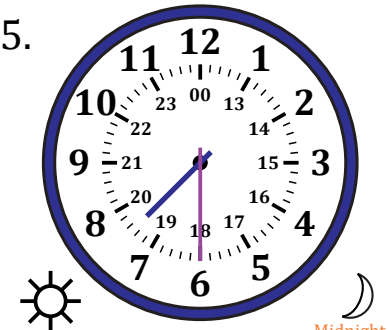

19:30

6. 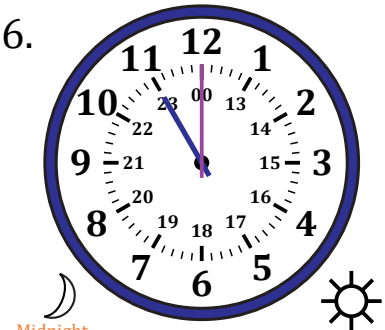

11:00

7. 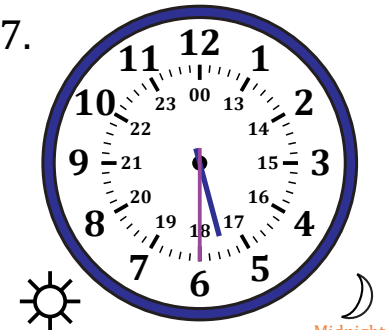

17:30

8. 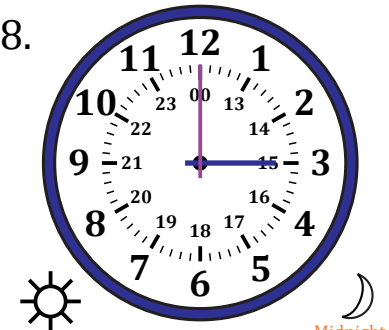

15:00

9. 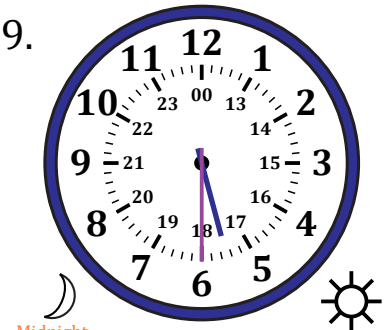

05:30

10. 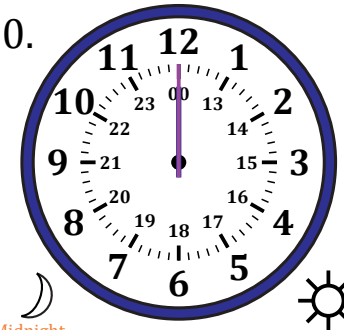

00:00

11. 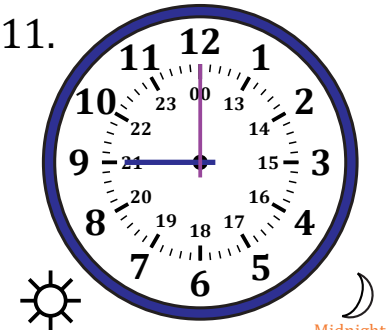

21:00

12. 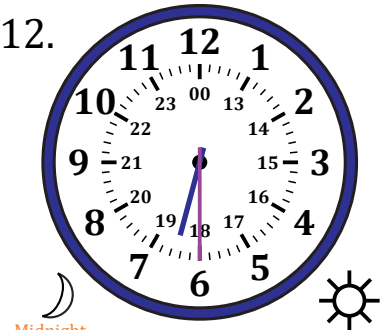

06:30

Sketching Time on Analog Clocks (J)

Name: _____ Date: _____

Sketch each time on the clock face above it.

1. 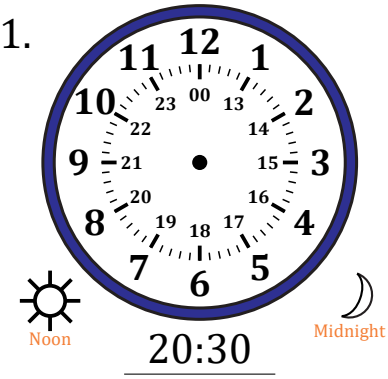

20:30

2. 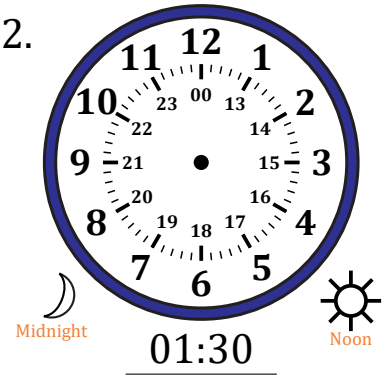

01:30

3. 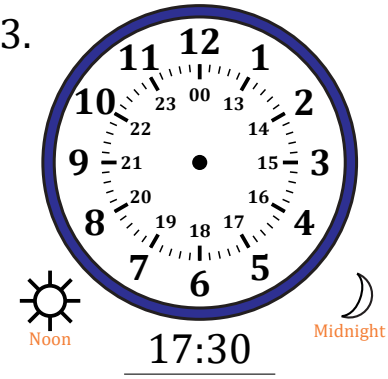

17:30

4. 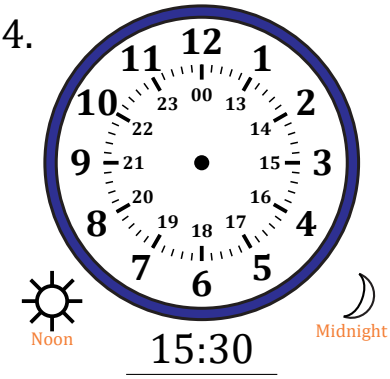

15:30

5. 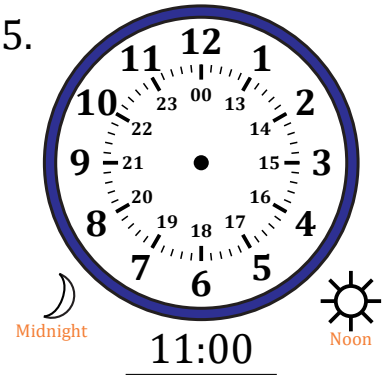

11:00

6. 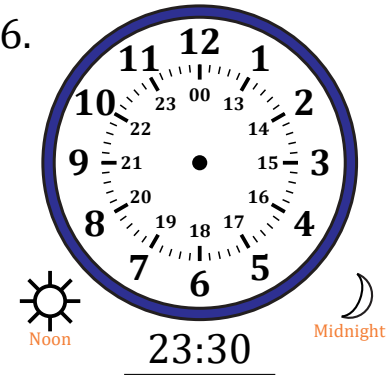

23:30

7. 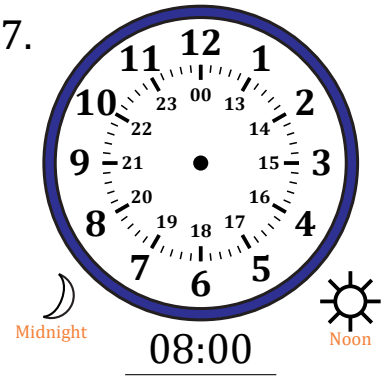

08:00

8. 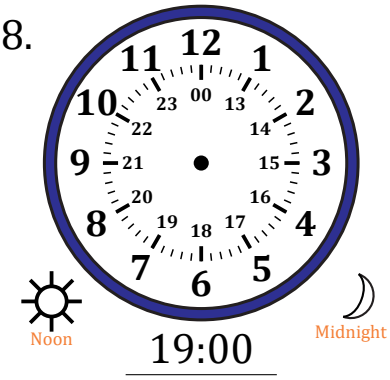

19:00

9. 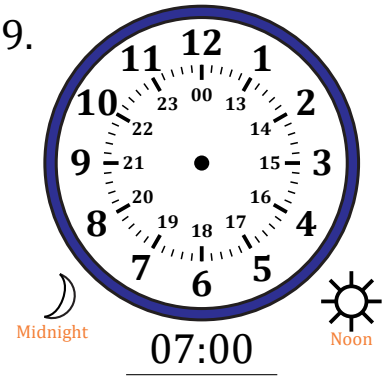

07:00

10. 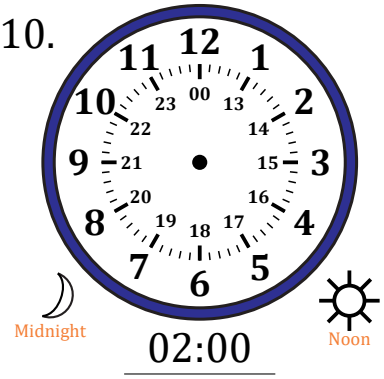

02:00

11. 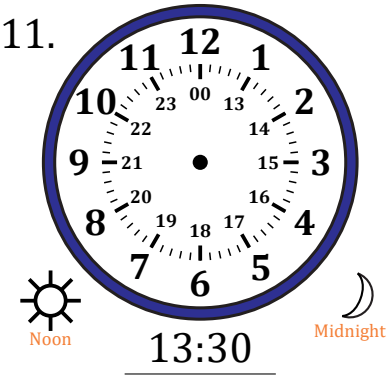

13:30

12. 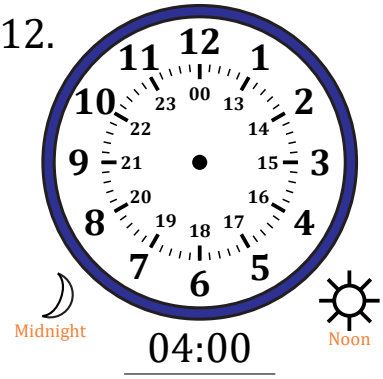

04:00

Sketching Time on Analog Clocks (J) Answers

Name: _____ Date: _____

Sketch each time on the clock face above it.

1. 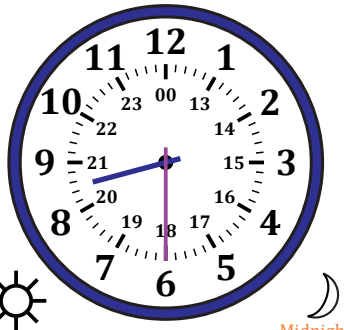

20:30

2. 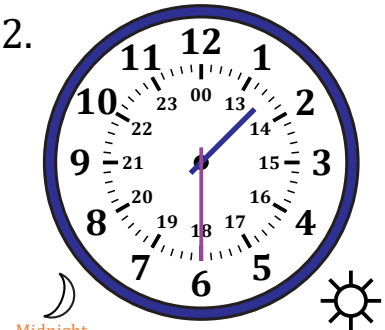

01:30

3. 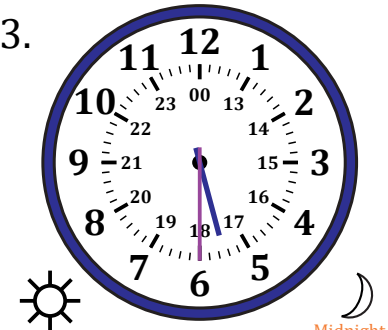

17:30

4. 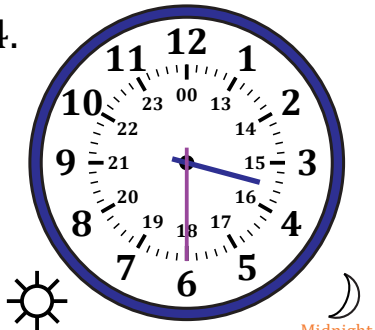

15:30

5. 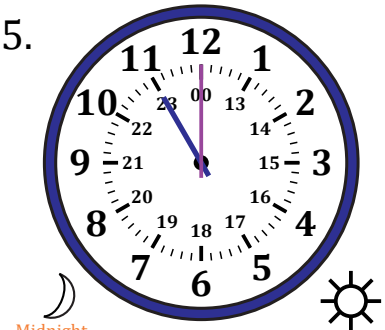

11:00

6. 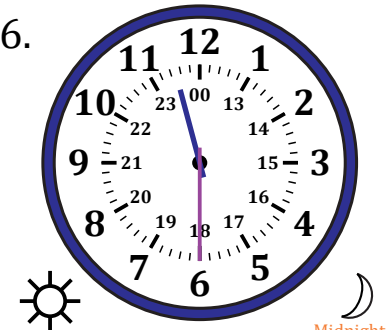

23:30

7. 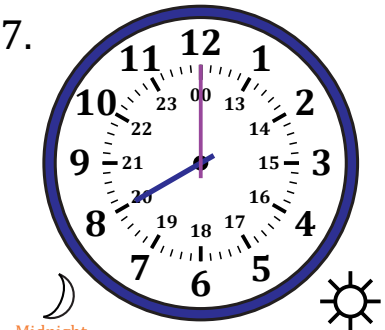

08:00

8. 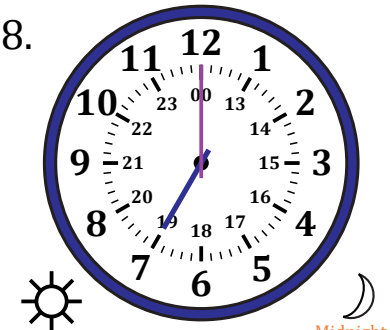

19:00

9. 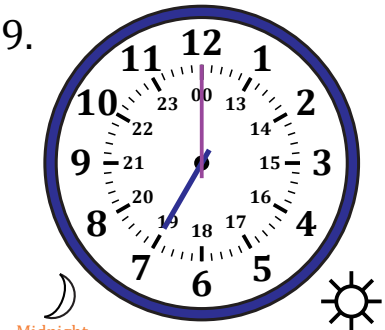

07:00

10. 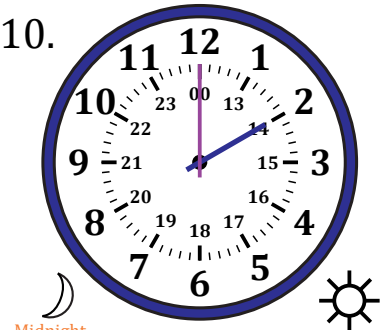

02:00

11. 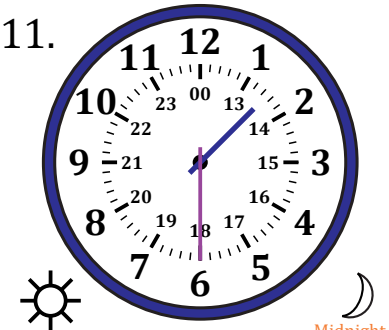

13:30

12. 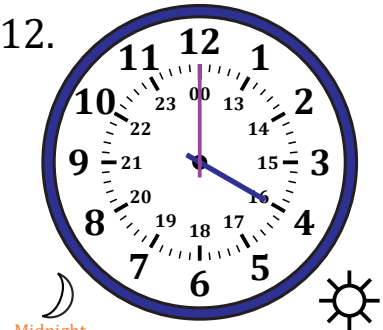

04:00