# Sketching Time on Analog Clocks (B)

Name: _____ Date: _____

Sketch each time on the clock face above it.

1. 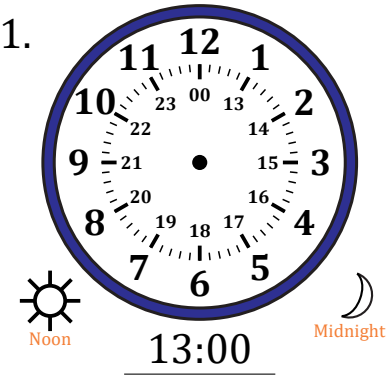

13:00

2. 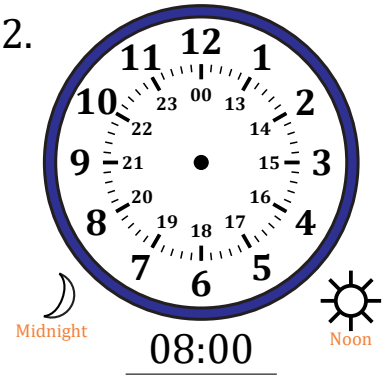

08:00

3. 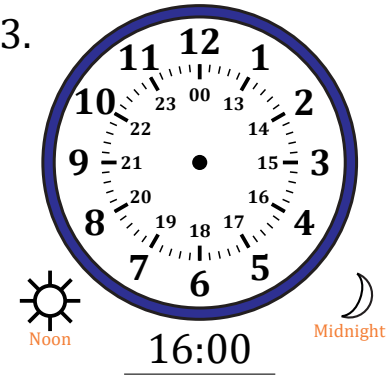

16:00

4. 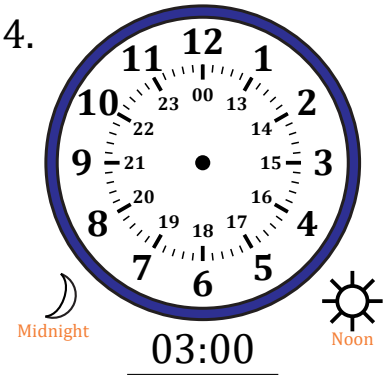

03:00

5. 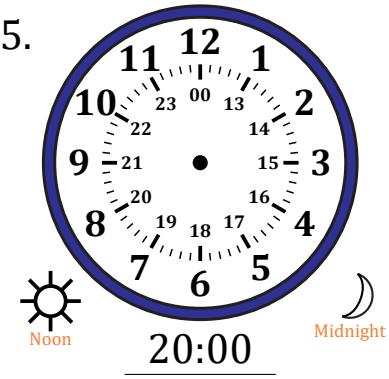

20:00

6. 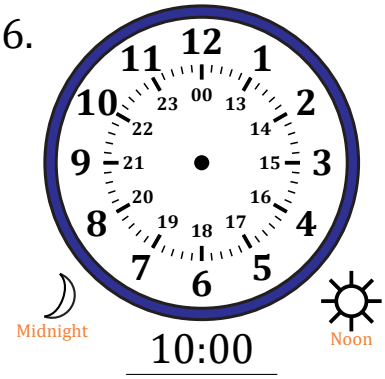

10:00

7. 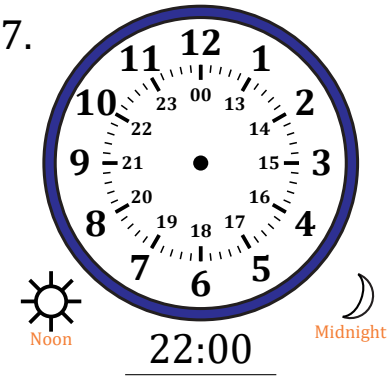

22:00

8. 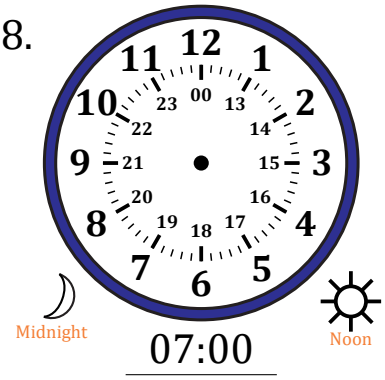

07:00

9. 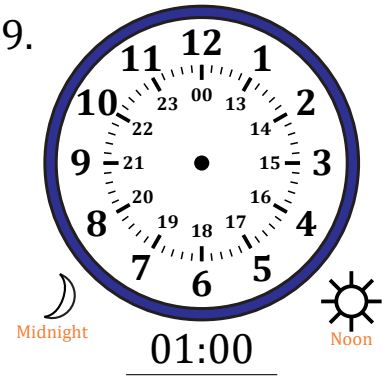

01:00

10. 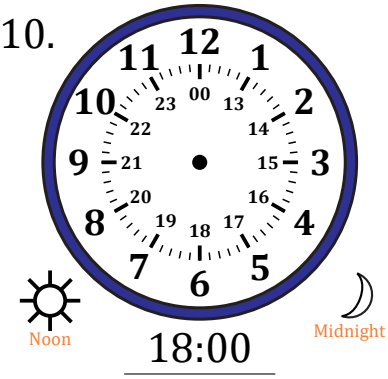

18:00

11. 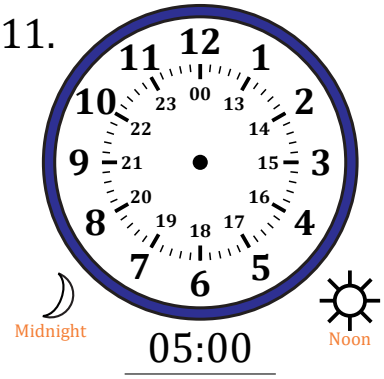

05:00

12. 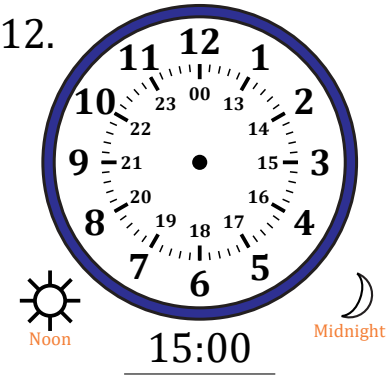

15:00