Sketching Time on Analog Clocks (D)

Name: _____ Date: _____

Sketch each time on the clock face above it.

1. 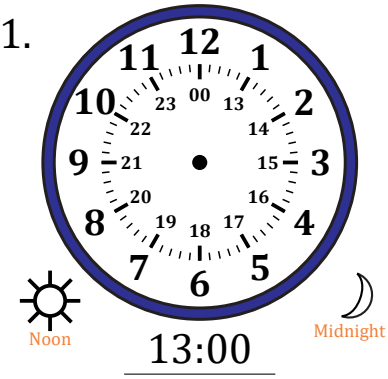

13:00

2. 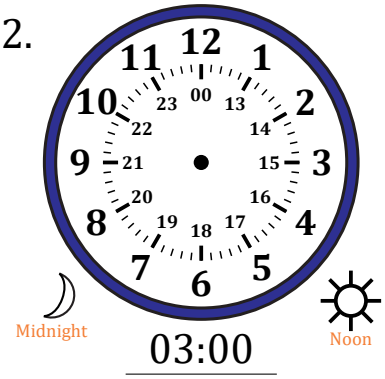

03:00

3. 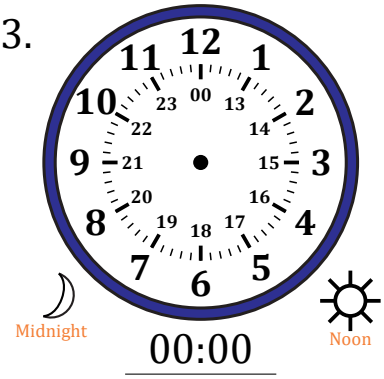

00:00

4. 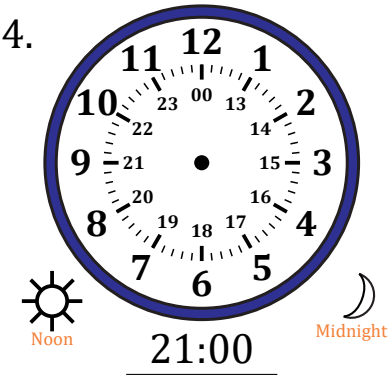

21:00

5. 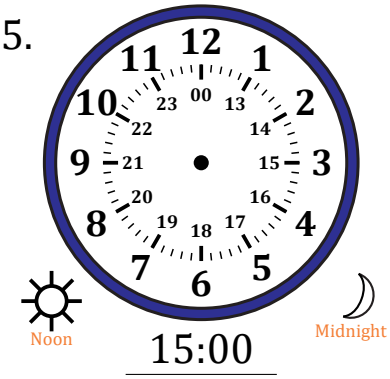

15:00

6. 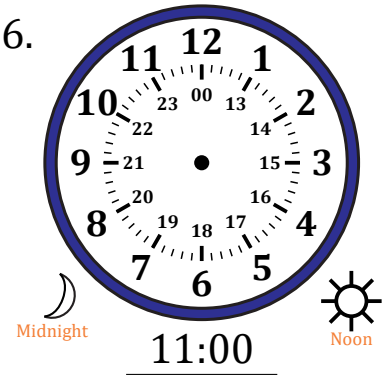

11:00

7. 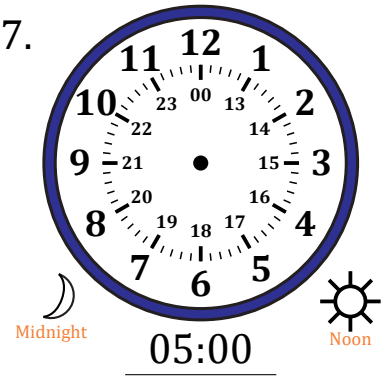

05:00

8. 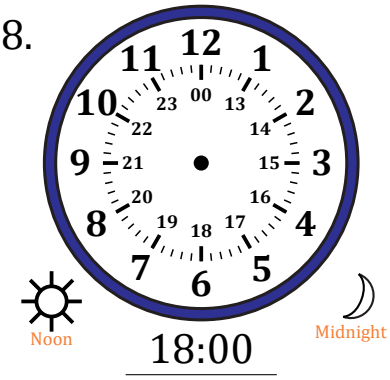

18:00

9. 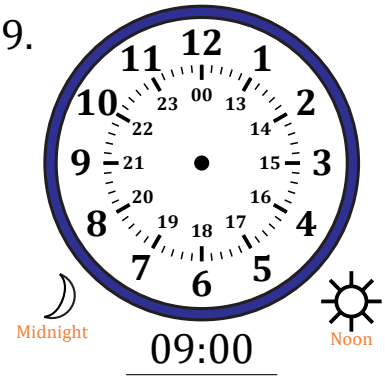

09:00

10. 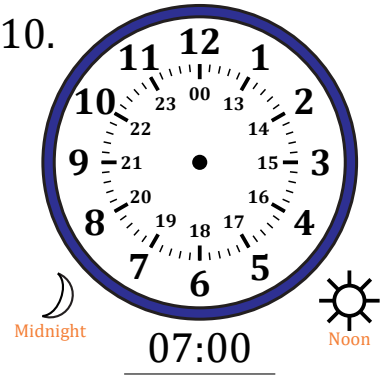

07:00

11. 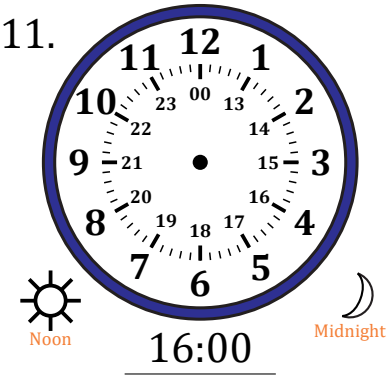

16:00

12. 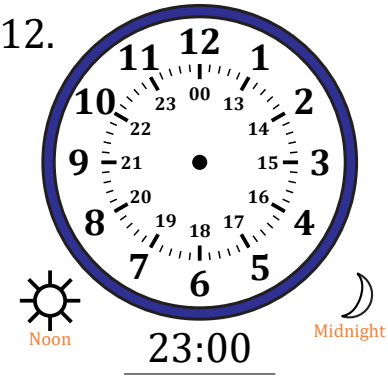

23:00

Sketching Time on Analog Clocks (D) Answers

Name: _____ Date: _____

Sketch each time on the clock face above it.

1. 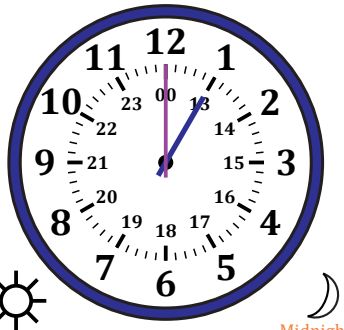

13:00

2. 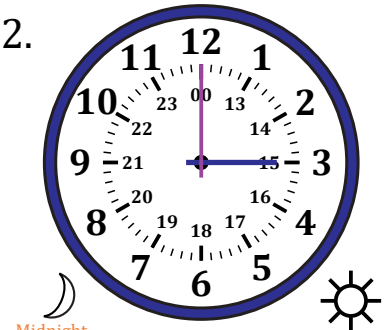

03:00

3. 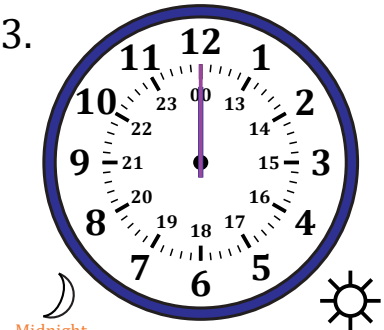

00:00

4. 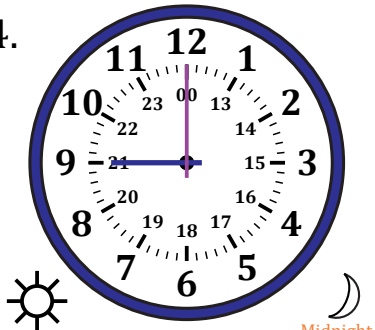

21:00

5. 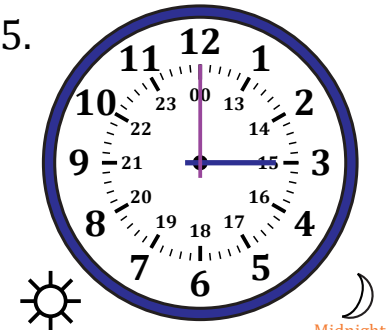

15:00

6. 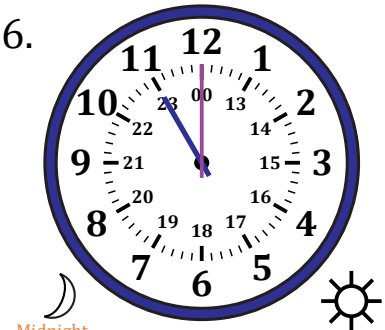

11:00

7. 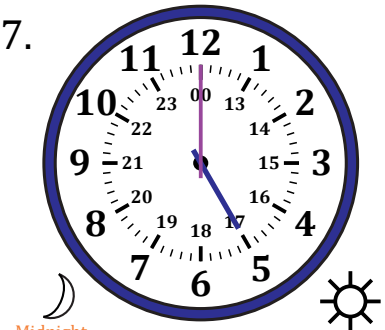

05:00

8. 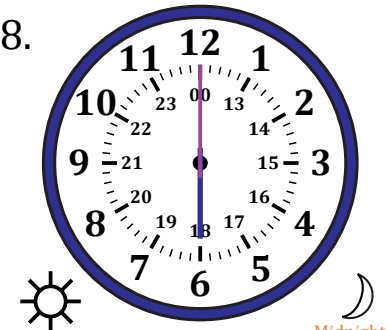

18:00

9. 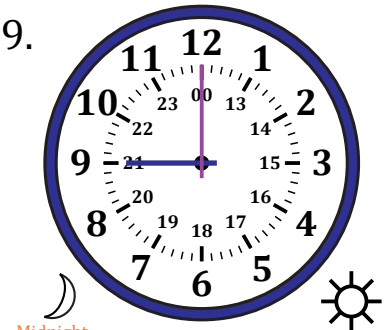

09:00

10. 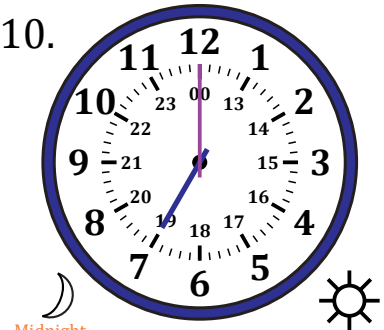

07:00

11. 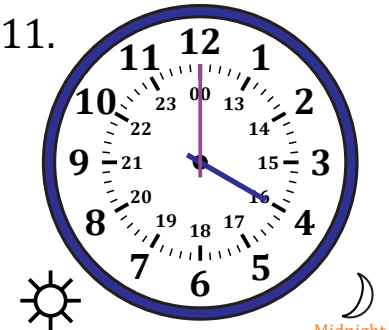

16:00

12. 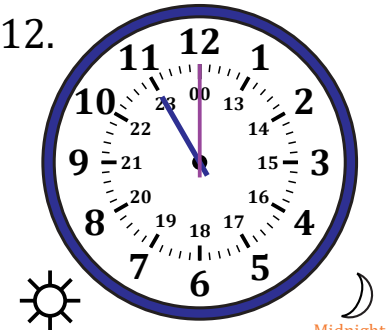

23:00