Sketching Time on Analog Clocks (F)

Name: _____ Date: _____

Sketch each time on the clock face above it.

1. 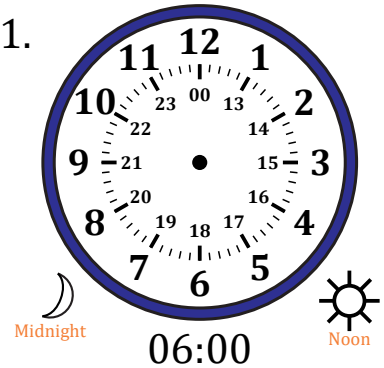

06:00

2. 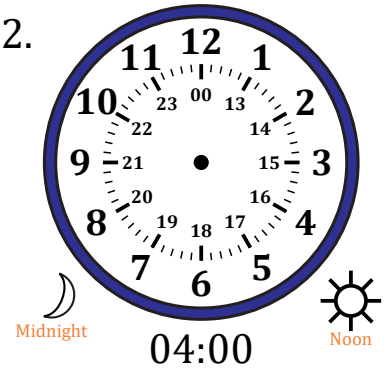

04:00

3. 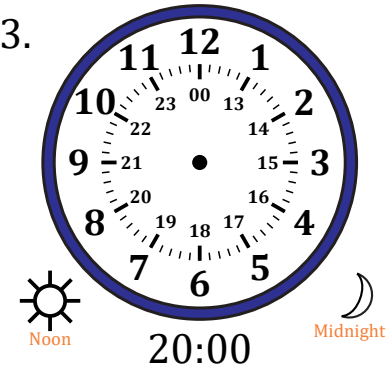

20:00

4. 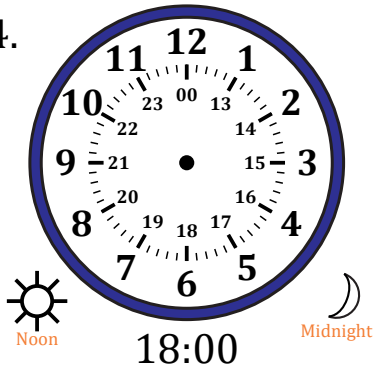

18:00

5. 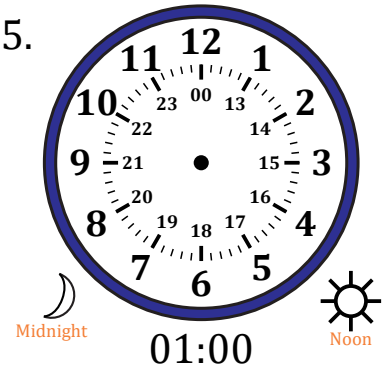

01:00

6. 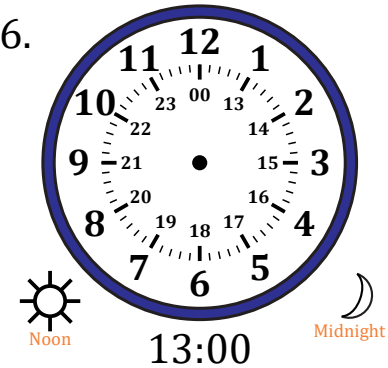

13:00

7. 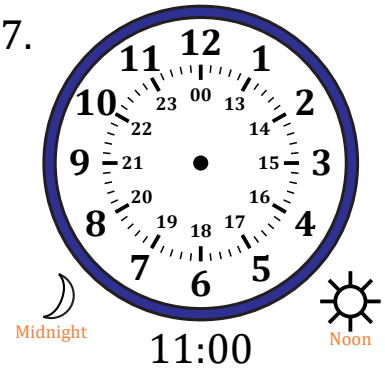

11:00

8. 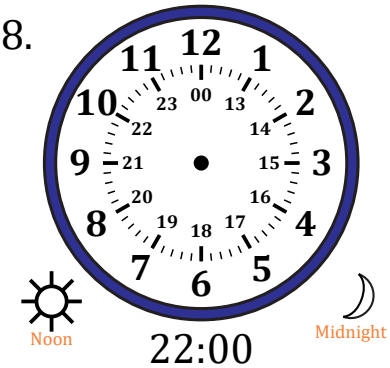

22:00

9. 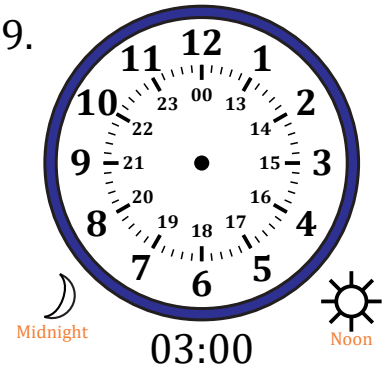

03:00

10. 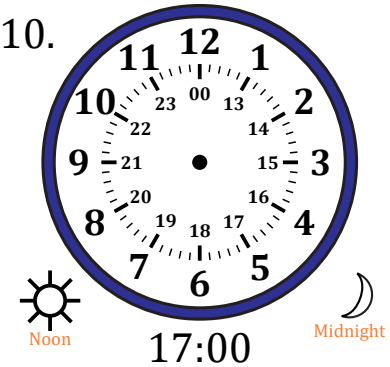

17:00

11. 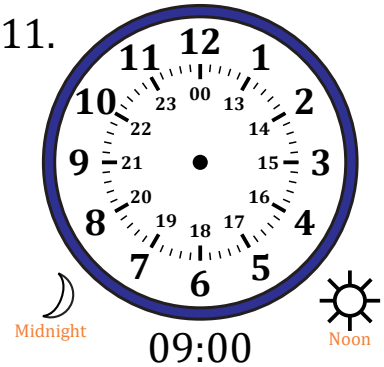

09:00

12. 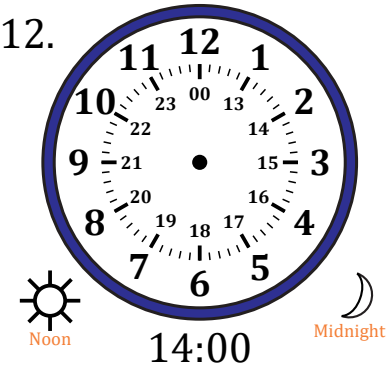

14:00

Sketching Time on Analog Clocks (F) Answers

Name: _____ Date: _____

Sketch each time on the clock face above it.

1. 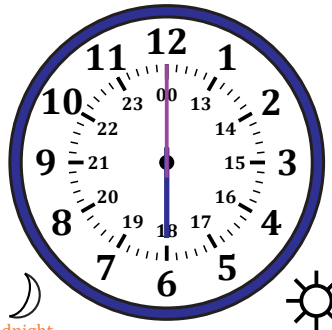

06:00

2. 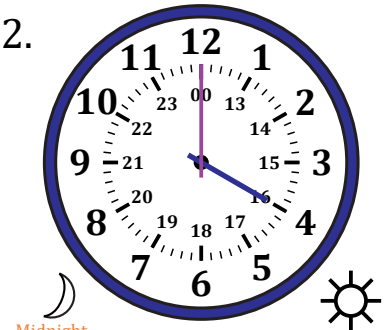

04:00

3. 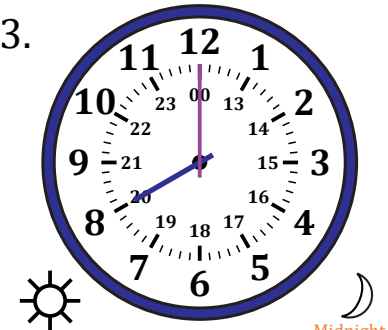

20:00

4. 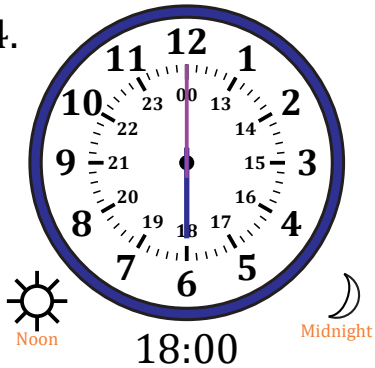

18:00

5. 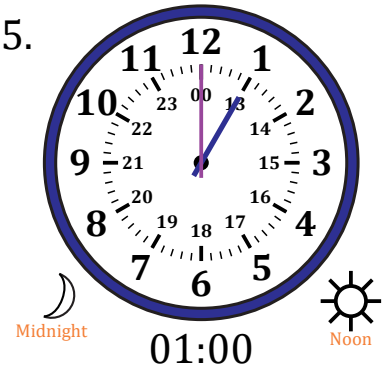

01:00

6. 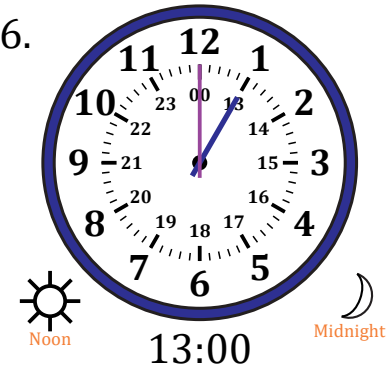

13:00

7. 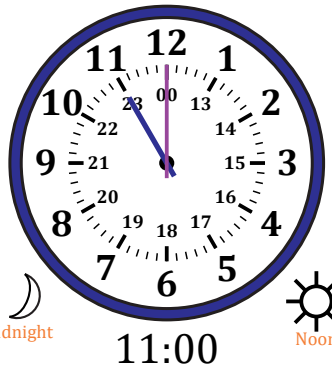

11:00

8. 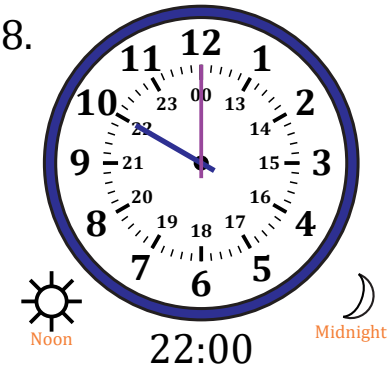

22:00

9. 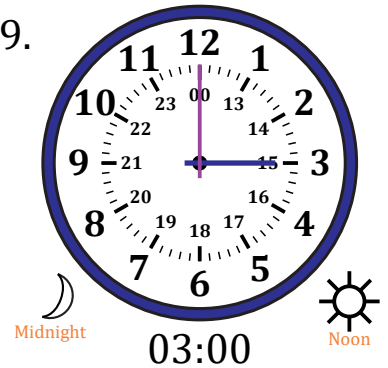

03:00

10. 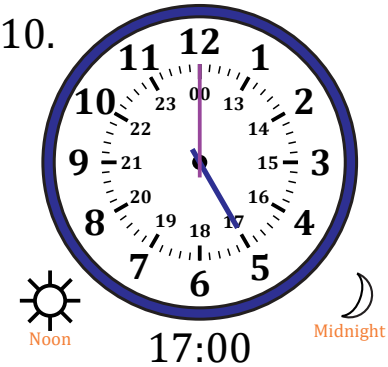

17:00

11. 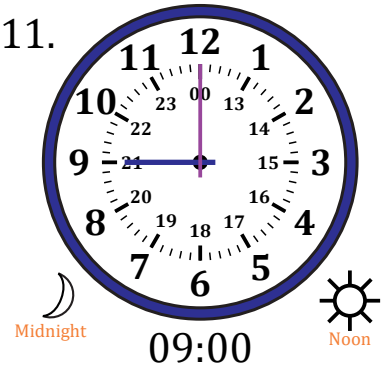

09:00

12. 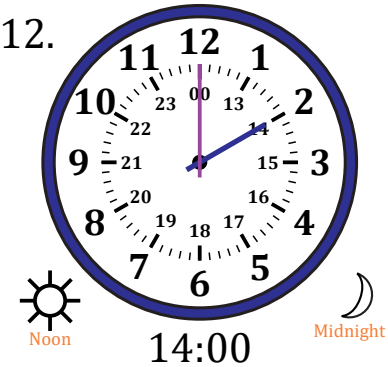

14:00