Sketching Time on Analog Clocks (G)

Name: _____ Date: _____

Sketch each time on the clock face above it.

1. 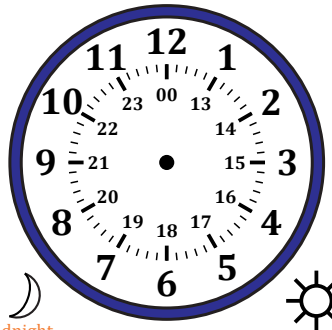

01:00

2. 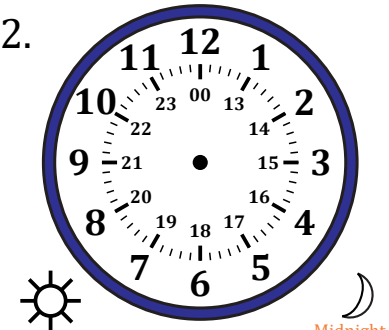

17:00

3. 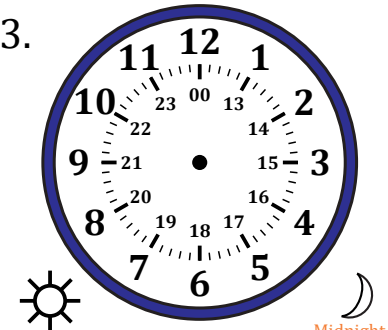

21:00

4. 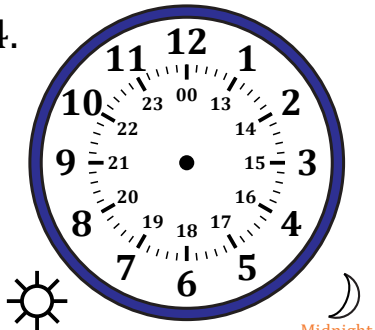

19:00

5. 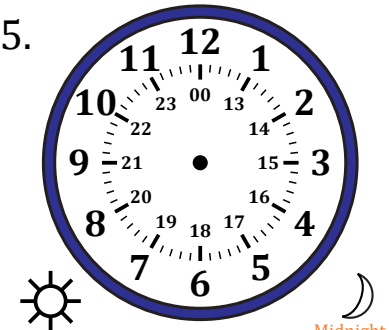

12:00

6. 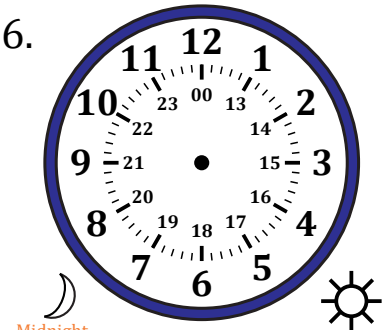

09:00

7. 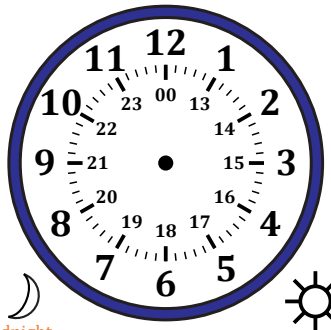

03:00

8. 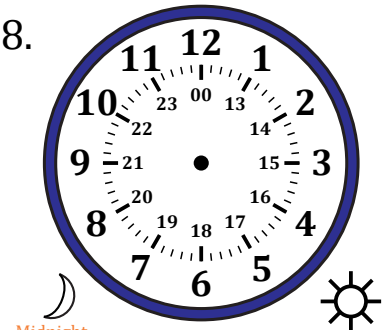

10:00

9. 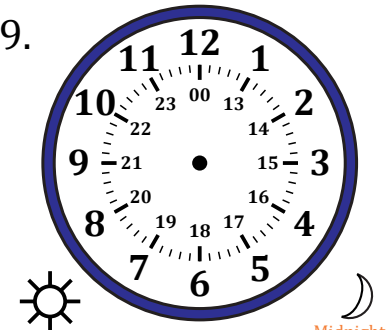

14:00

10. 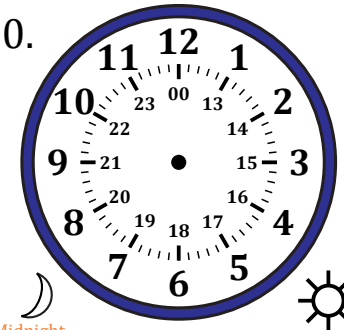

05:00

11. 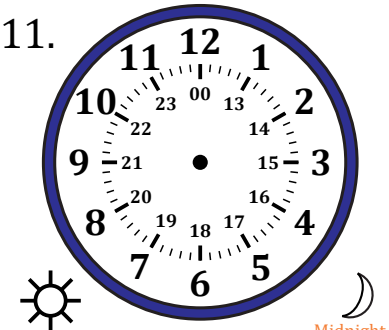

23:00

12. 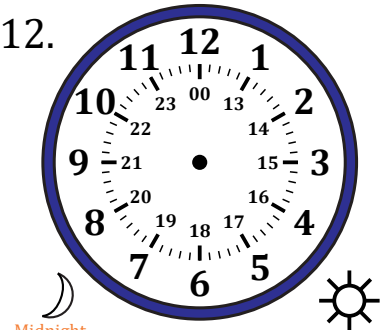

07:00