Sketching Time on Analog Clocks (H)

Name: _____ Date: _____

Sketch each time on the clock face above it.

1. 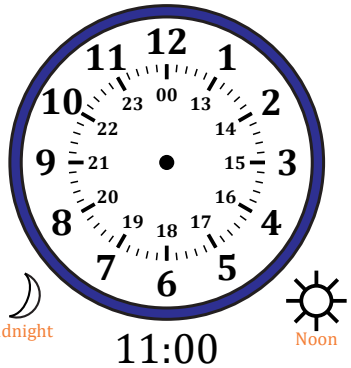

11:00

2. 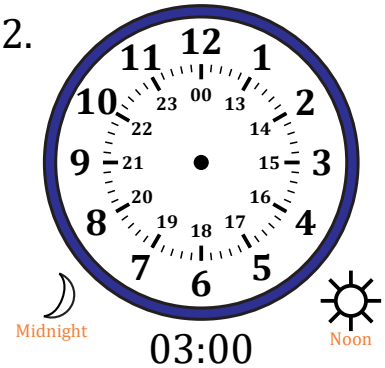

03:00

3. 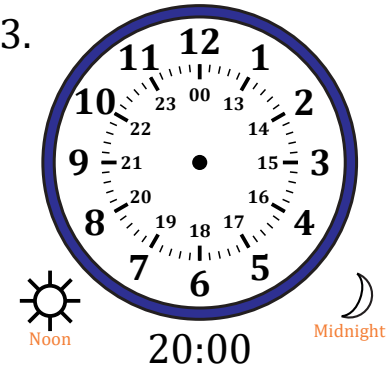

20:00

4. 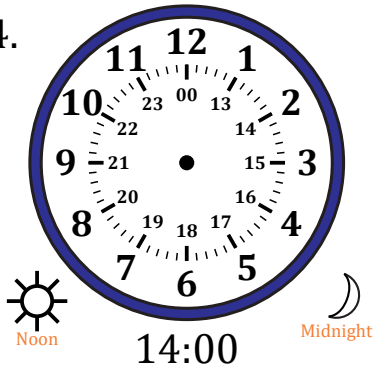

14:00

5. 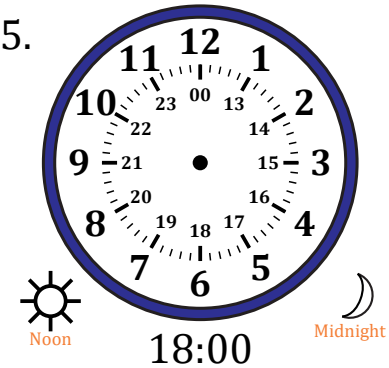

18:00

6. 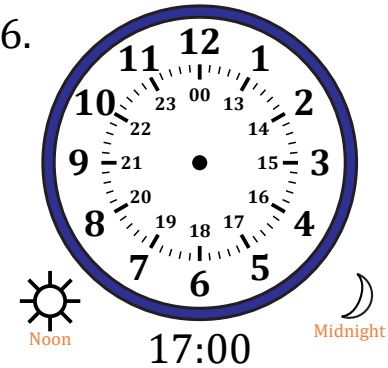

17:00

7. 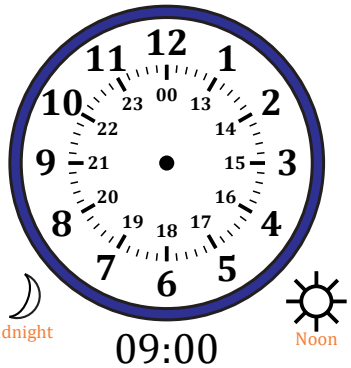

09:00

8. 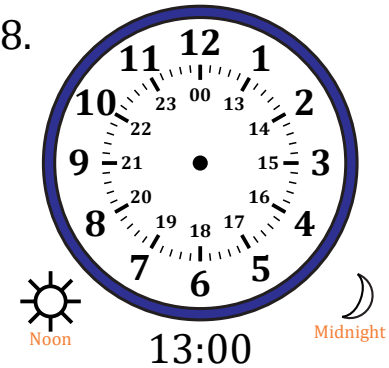

13:00

9. 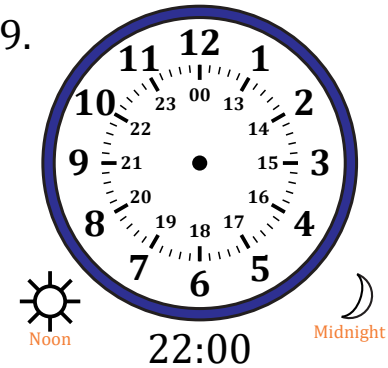

22:00

10. 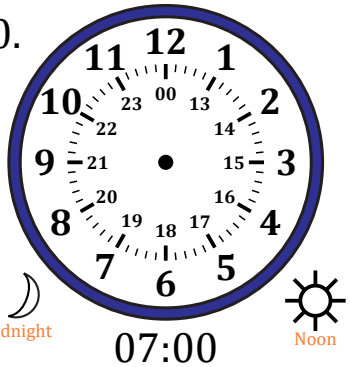

07:00

11. 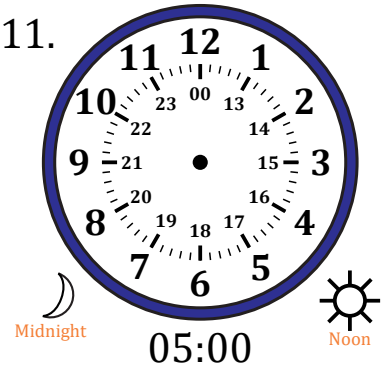

05:00

12. 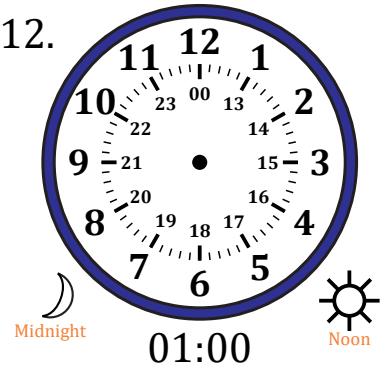

01:00

Sketching Time on Analog Clocks (H) Answers

Name: _____ Date: _____

Sketch each time on the clock face above it.

1.
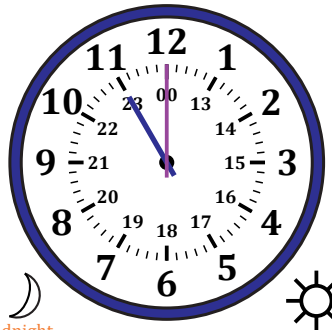

11:00

2.
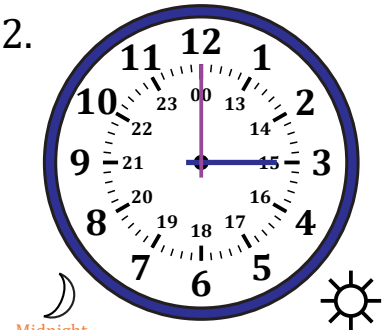

03:00

3.
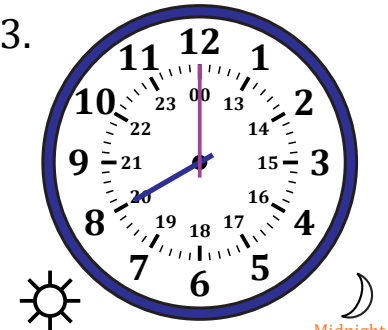

20:00

4.
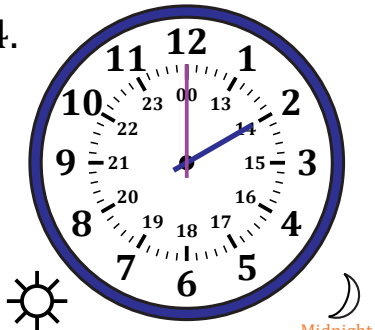

14:00

5.
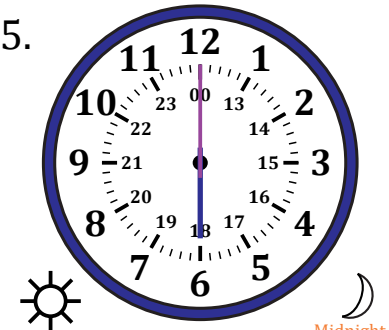

18:00

6.
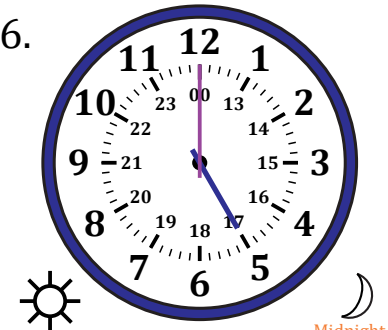

17:00

7.
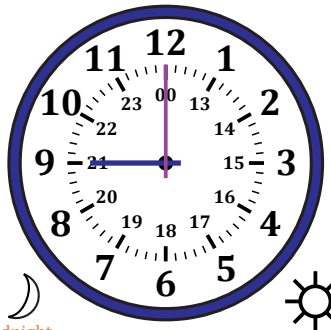

09:00

8.
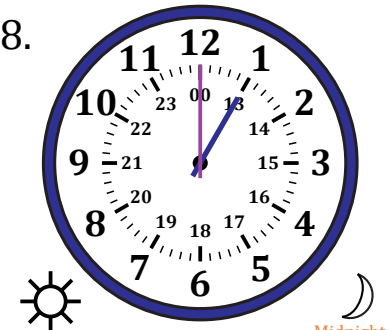

13:00

9.
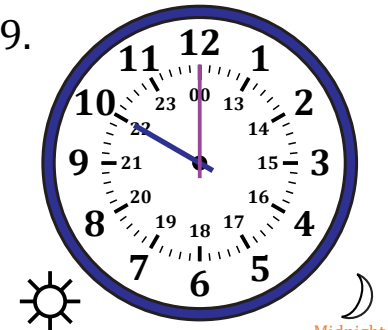

22:00

10.
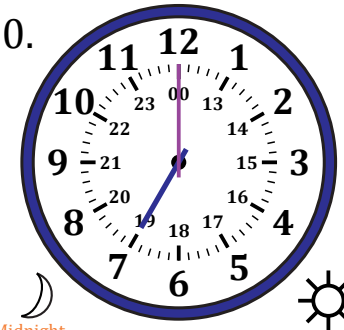

07:00

11.
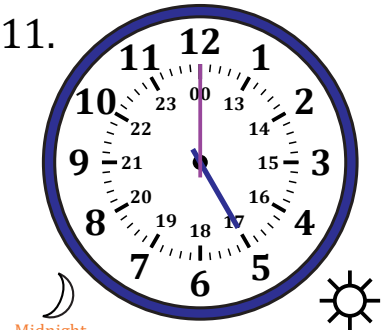

05:00

12.
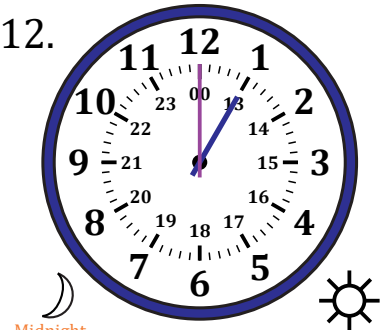

01:00