Sketching Time on Analog Clocks (I)

Name: _____ Date: _____

Sketch each time on the clock face above it.

1. 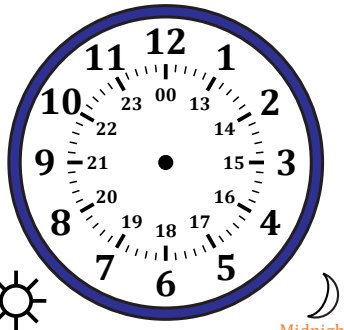

18:00

2. 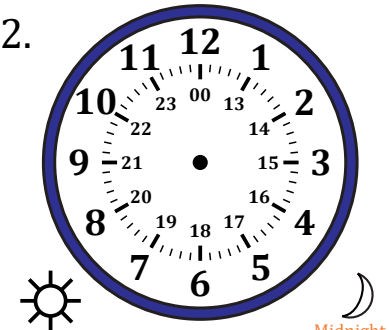

21:00

3. 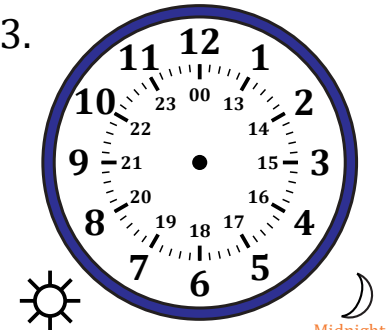

22:00

4. 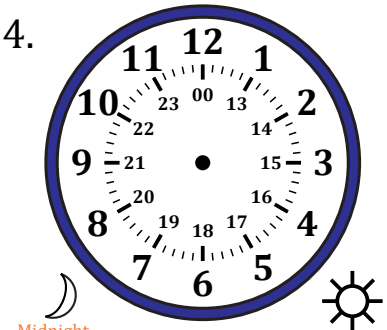

07:00

5. 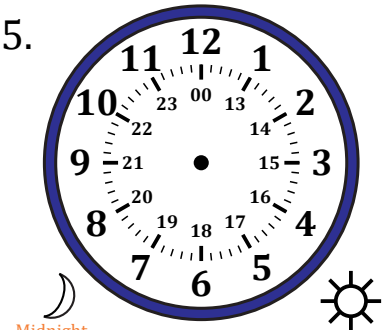

09:00

6. 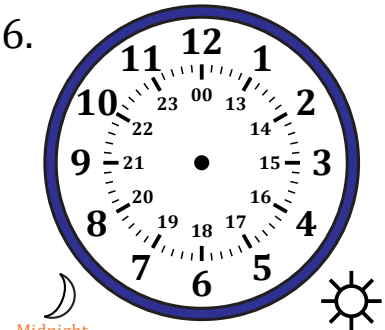

00:00

7. 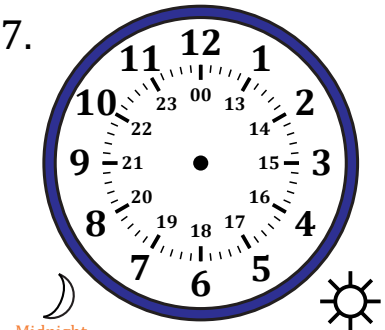

05:00

8. 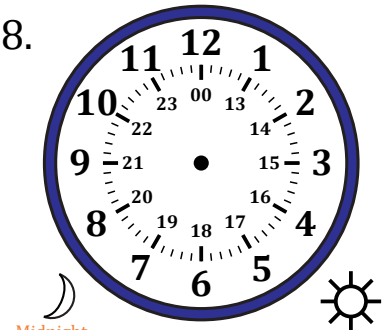

11:00

9. 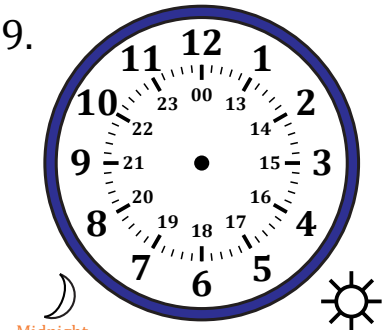

03:00

10. 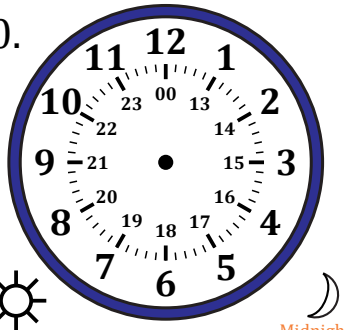

16:00

11. 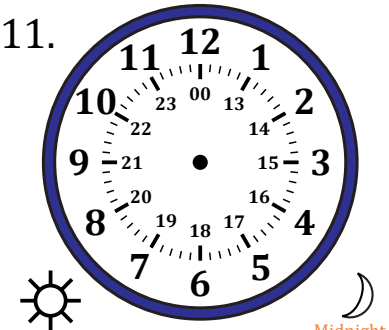

14:00

12. 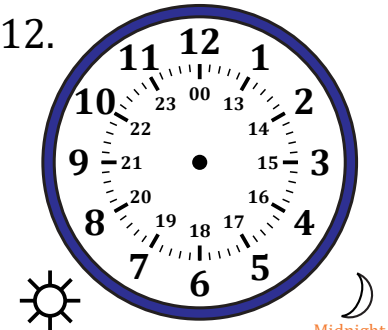

12:00