Sketching Time on Analog Clocks (A)

Name: _____ Date: _____

Sketch each time on the clock face above it.

1. 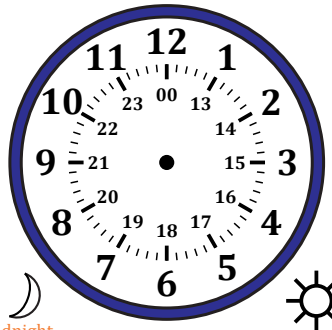

03:00

2. 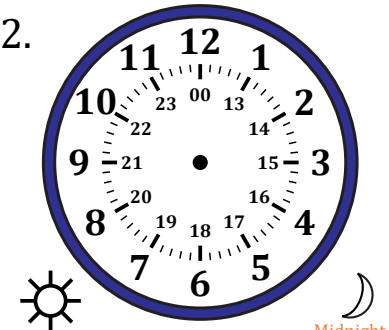

20:00

3. 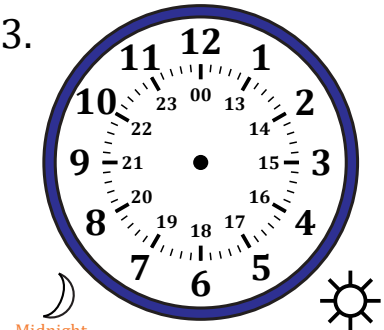

10:00

4. 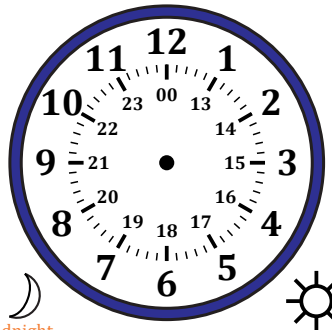

00:00

5. 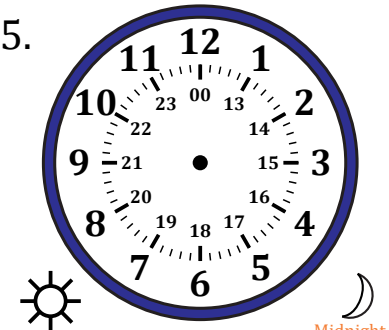

18:00

6. 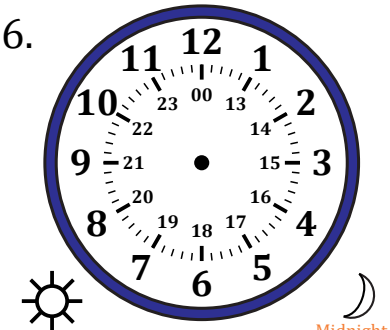

16:00

7. 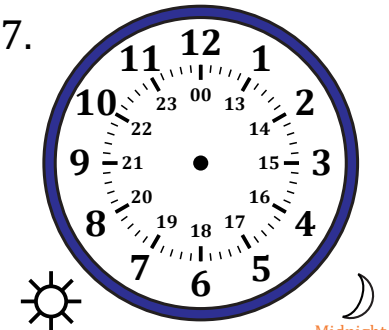

22:00

8. 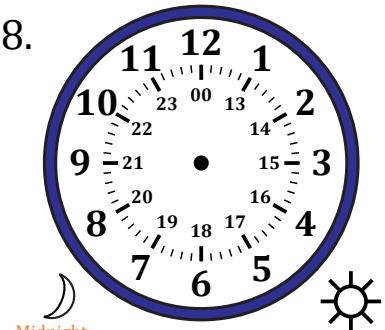

04:00

9. 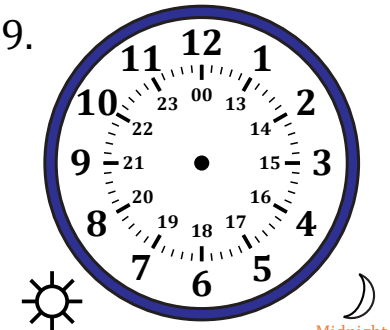

13:00

10. 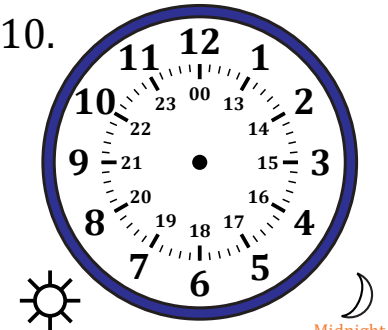

14:00

11. 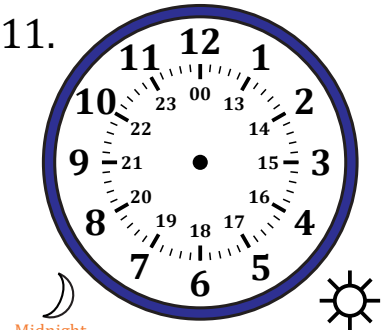

06:00

12. 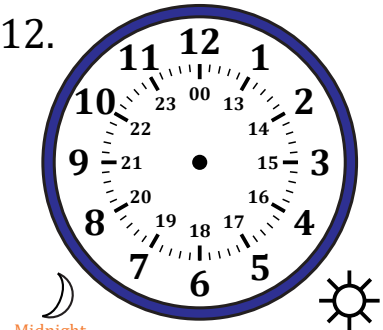

09:00

Sketching Time on Analog Clocks (A) Answers

Name: _____ Date: _____

Sketch each time on the clock face above it.

1. 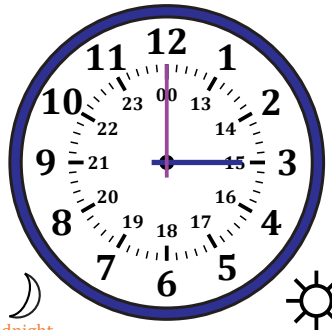

03:00

2. 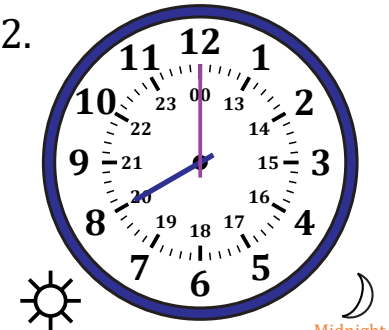

20:00

3. 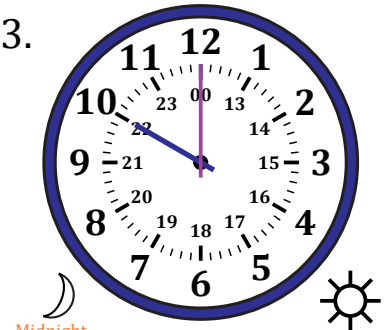

10:00

4. 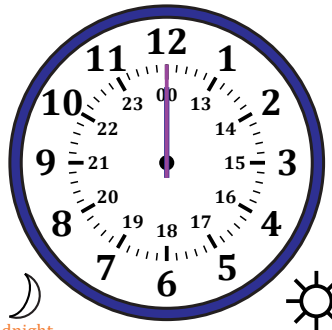

00:00

5. 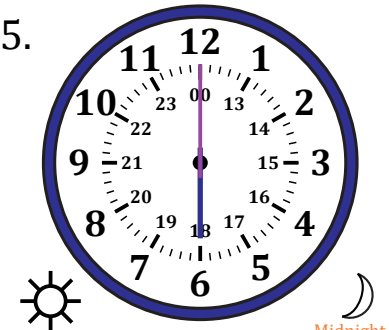

18:00

6. 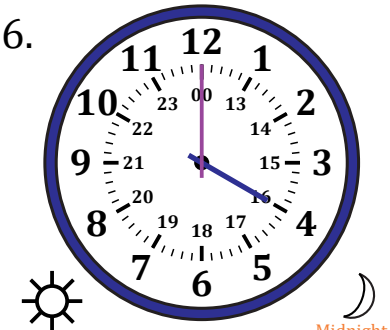

16:00

7. 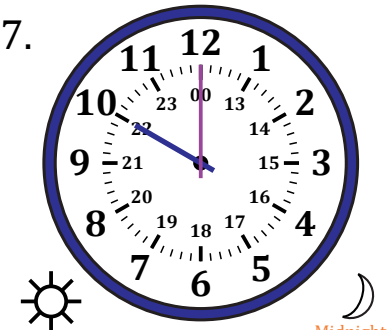

22:00

8. 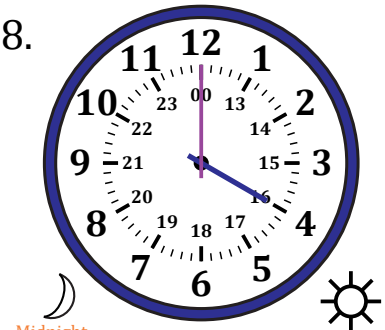

04:00

9. 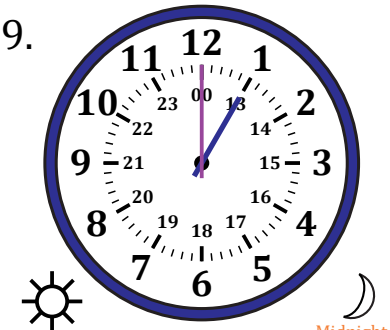

13:00

10. 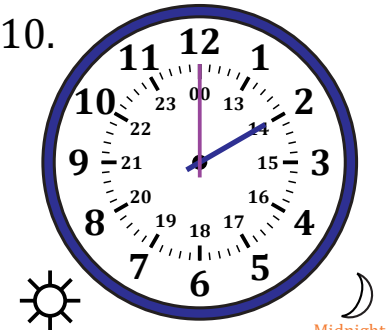

14:00

11. 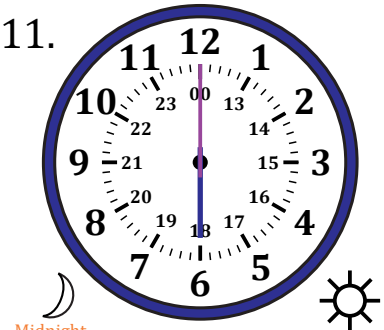

06:00

12. 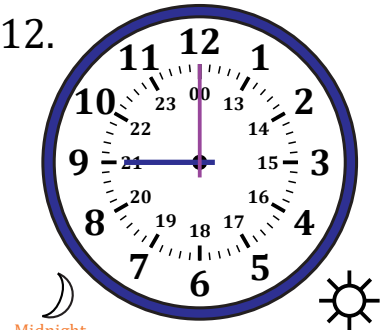

09:00

Sketching Time on Analog Clocks (B)

Name: _____ Date: _____

Sketch each time on the clock face above it.

1. 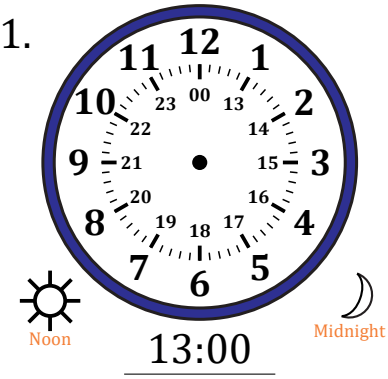

13:00

2. 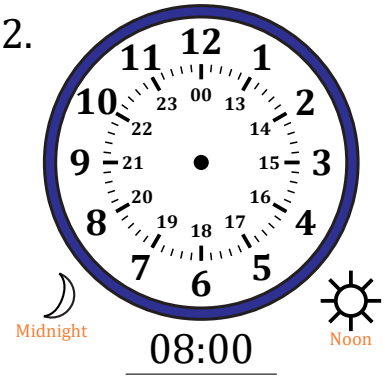

08:00

3. 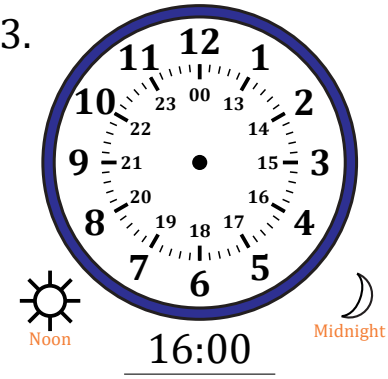

16:00

4. 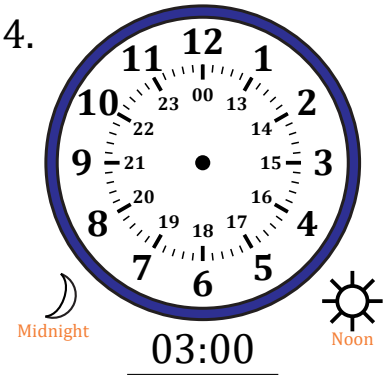

03:00

5. 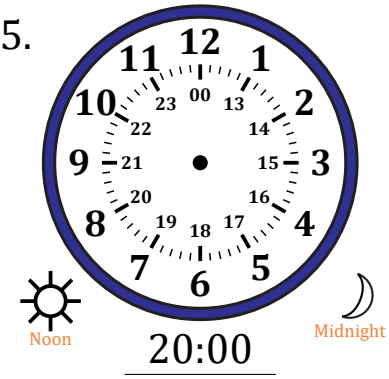

20:00

6. 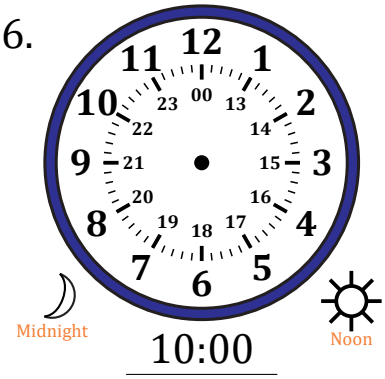

10:00

7. 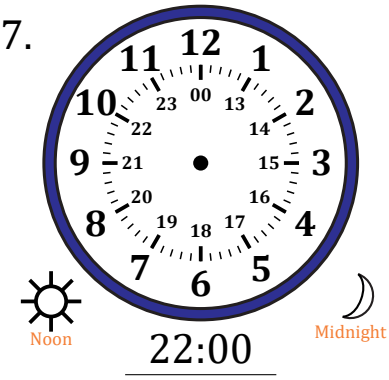

22:00

8. 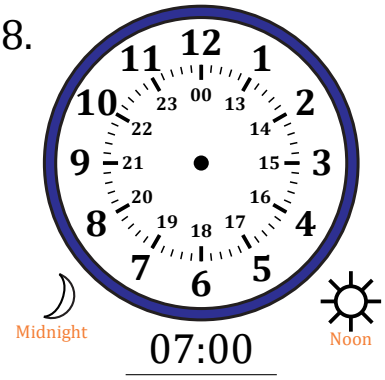

07:00

9. 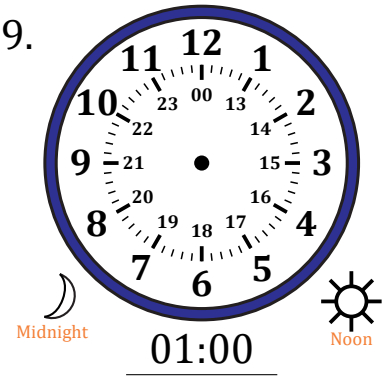

01:00

10. 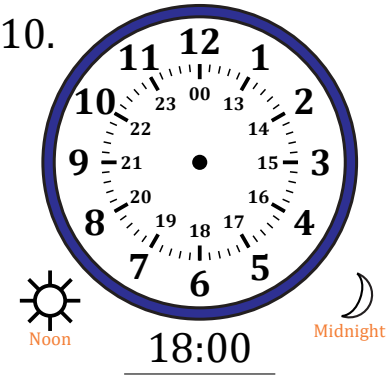

18:00

11. 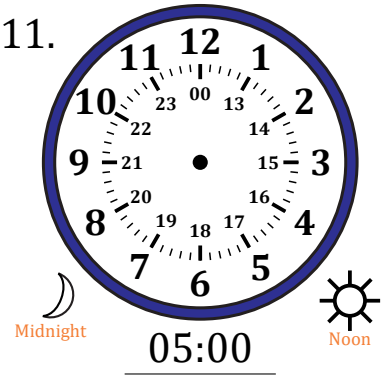

05:00

12. 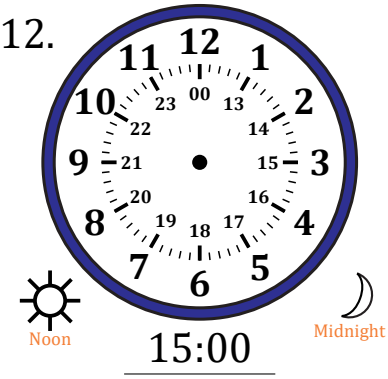

15:00

Sketching Time on Analog Clocks (B) Answers

Name: _____ Date: _____

Sketch each time on the clock face above it.

1. 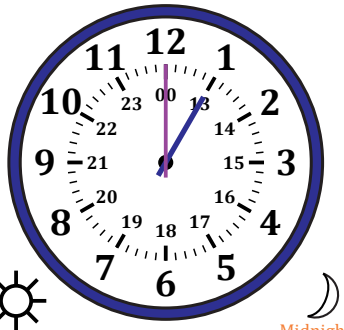

13:00

2. 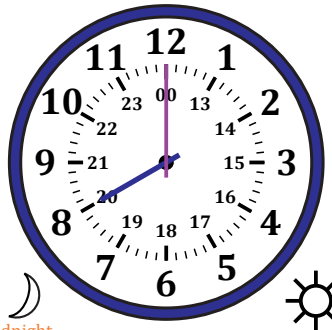

08:00

3. 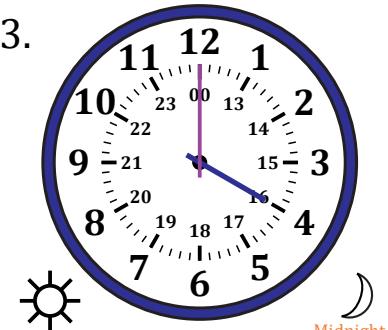

16:00

4. 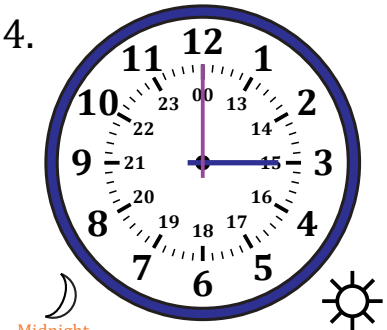

03:00

5. 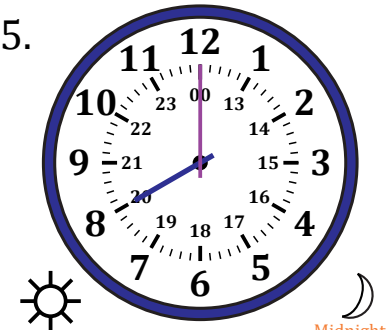

20:00

6. 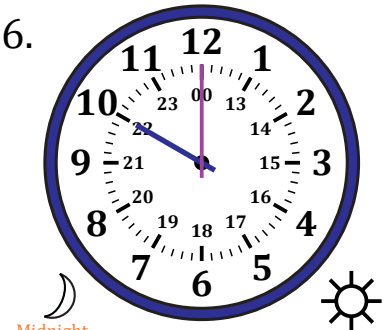

10:00

7. 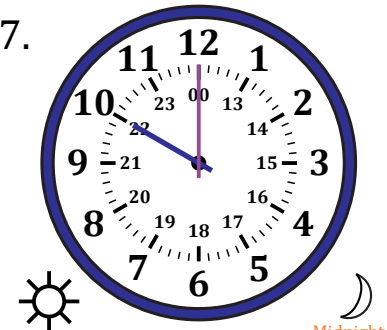

22:00

8. 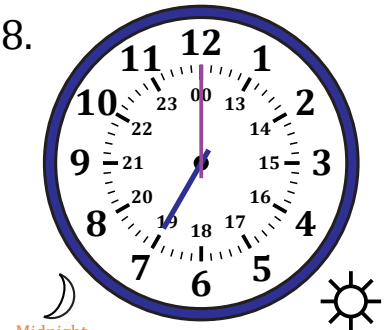

07:00

9. 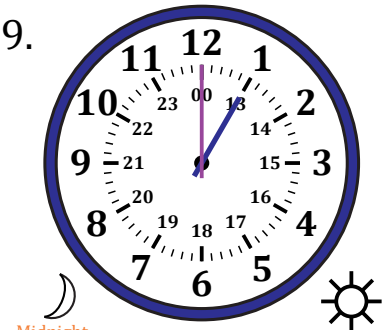

01:00

10. 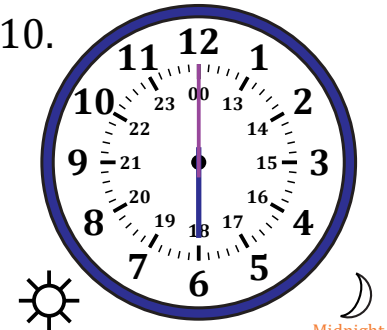

18:00

11. 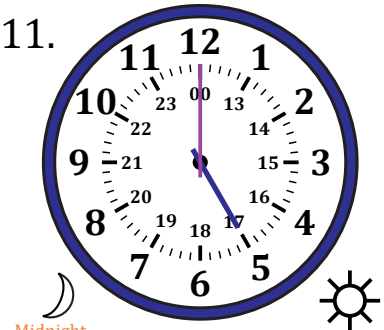

05:00

12. 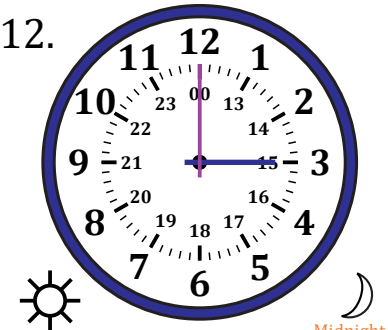

15:00

Sketching Time on Analog Clocks (C)

Name: _____ Date: _____

Sketch each time on the clock face above it.

1. 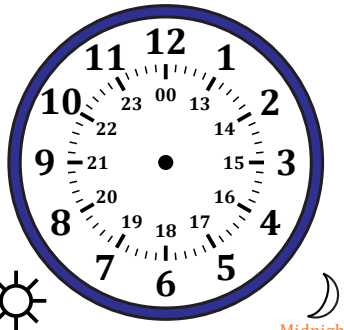

15:00

2. 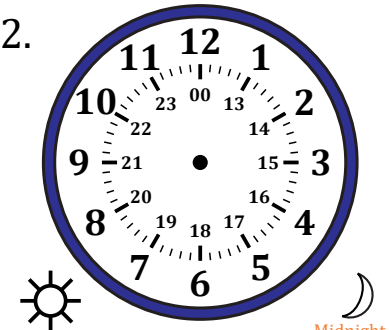

18:00

3. 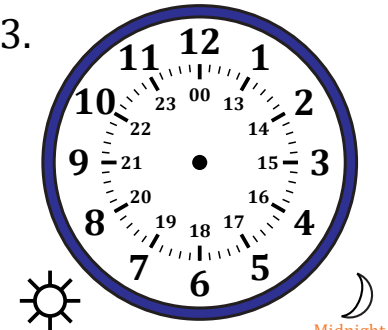

22:00

4. 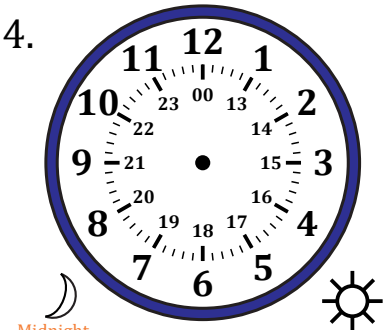

03:00

5. 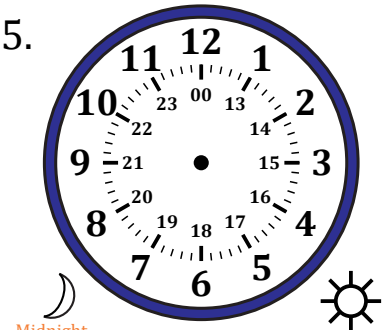

04:00

6. 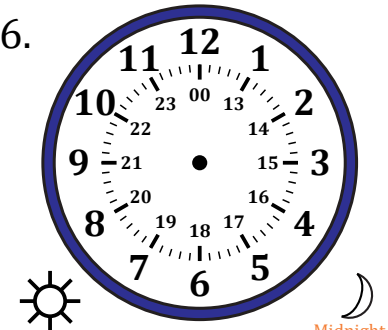

16:00

7. 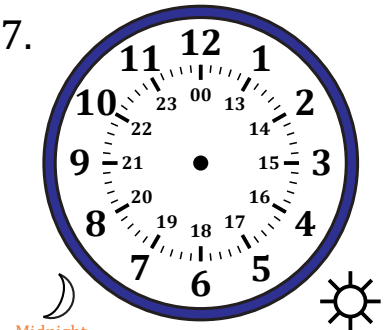

06:00

8. 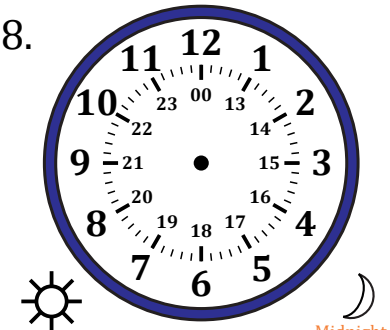

12:00

9. 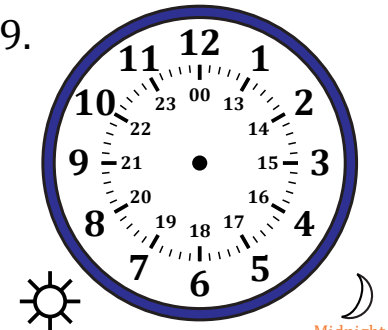

20:00

10. 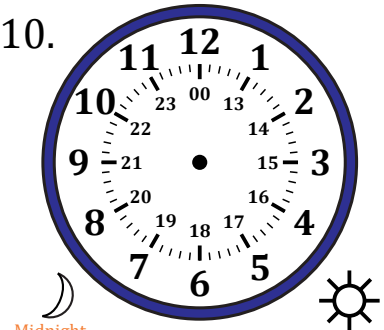

09:00

11. 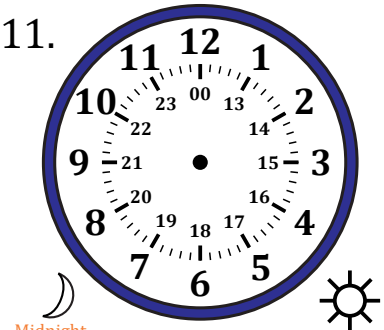

10:00

12. 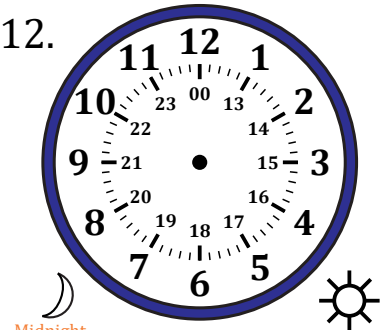

00:00

Sketching Time on Analog Clocks (C) Answers

Name: _____ Date: _____

Sketch each time on the clock face above it.

1. 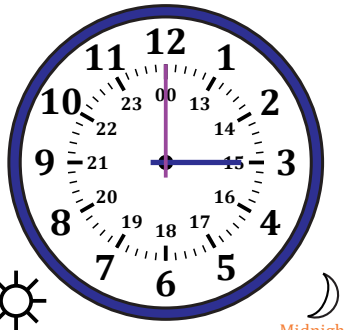

15:00

2. 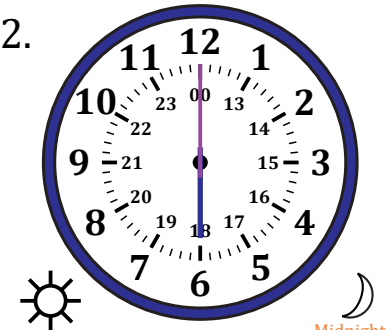

18:00

3. 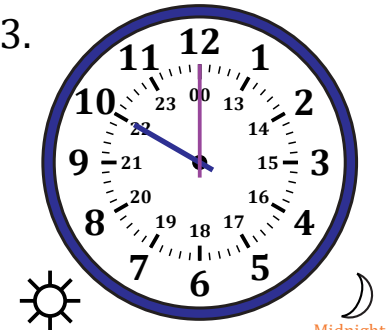

22:00

4. 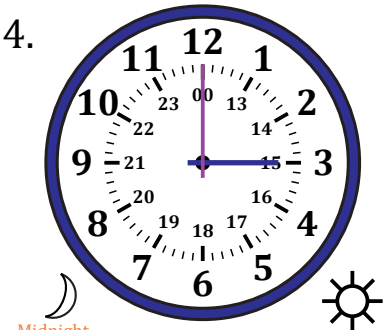

03:00

5. 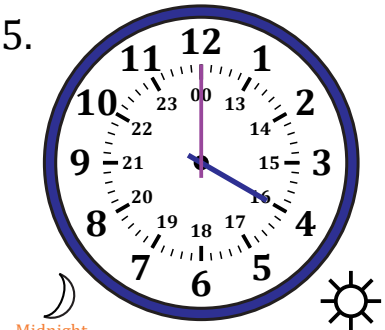

04:00

6. 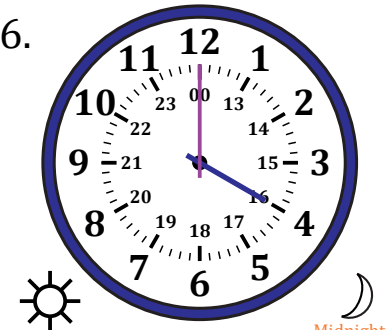

16:00

7. 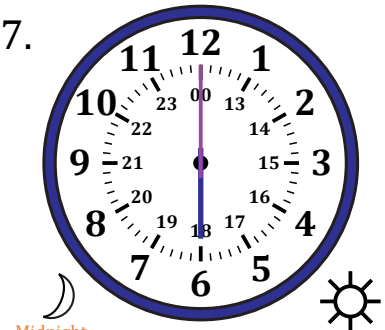

06:00

8. 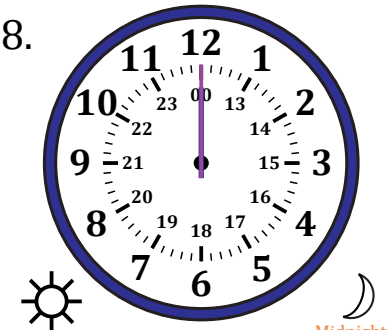

12:00

9. 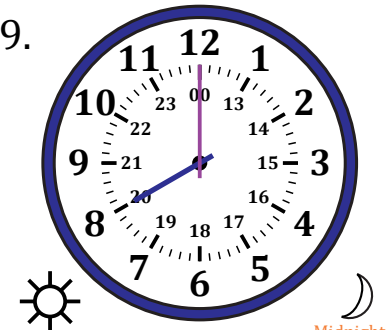

20:00

10. 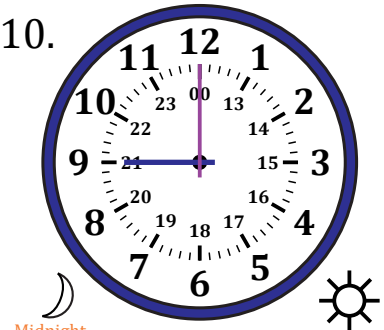

09:00

11. 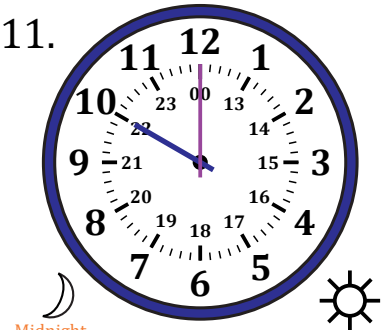

10:00

12. 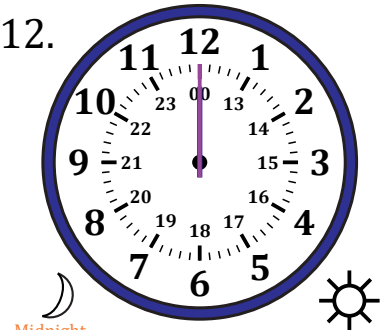

00:00

Sketching Time on Analog Clocks (D)

Name: _____ Date: _____

Sketch each time on the clock face above it.

1. 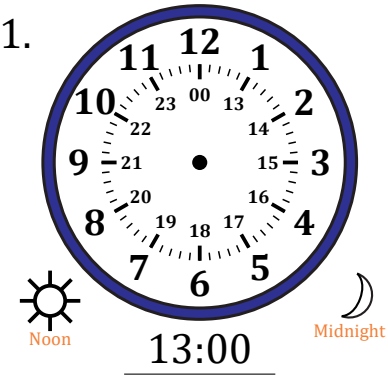

13:00

2. 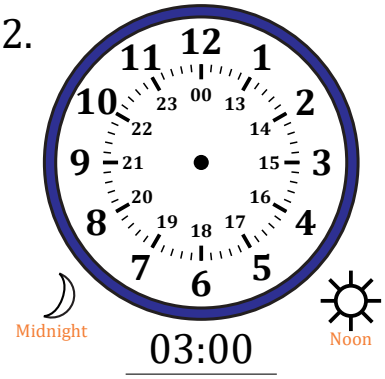

03:00

3. 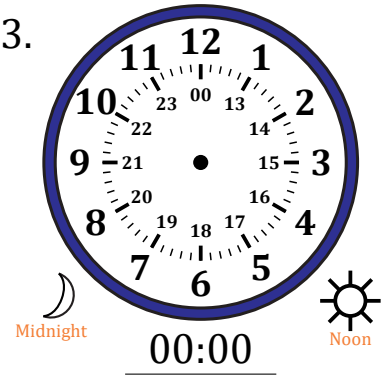

00:00

4. 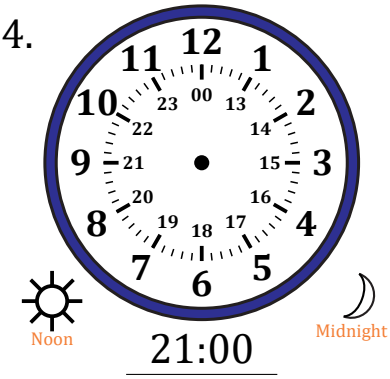

21:00

5. 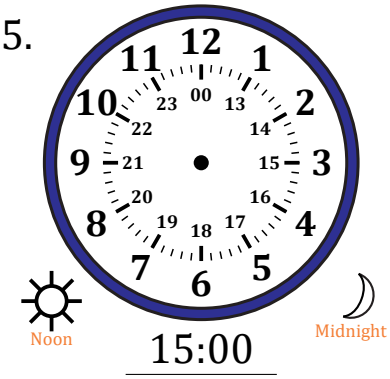

15:00

6. 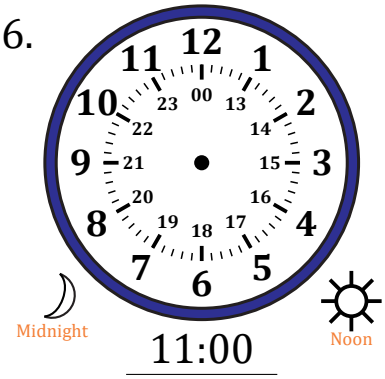

11:00

7. 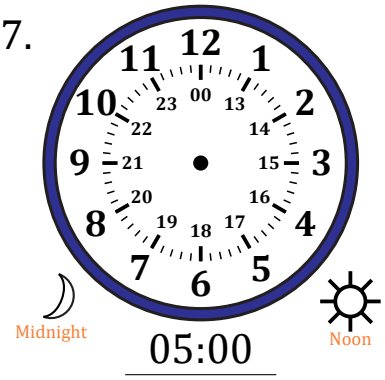

05:00

8. 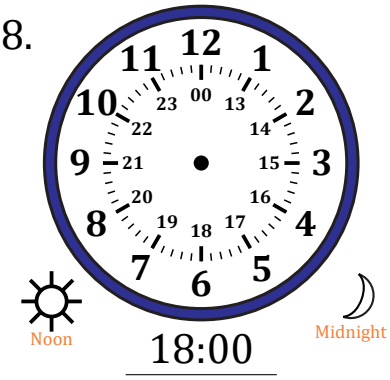

18:00

9. 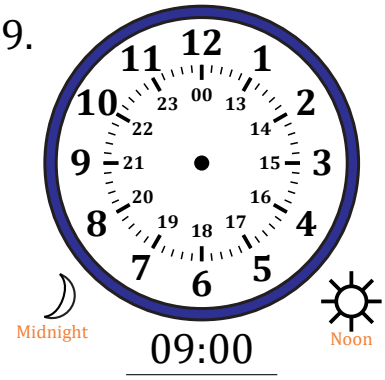

09:00

10. 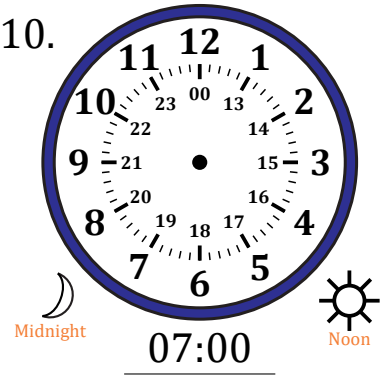

07:00

11. 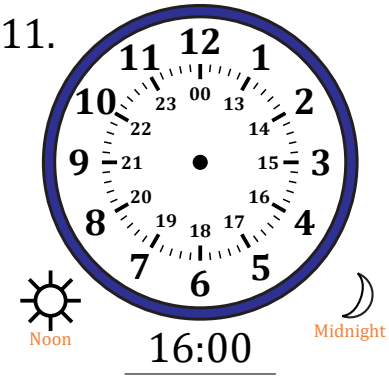

16:00

12. 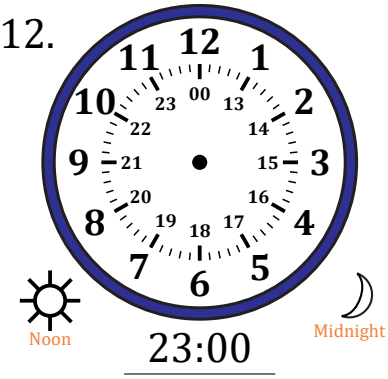

23:00

Sketching Time on Analog Clocks (D) Answers

Name: _____ Date: _____

Sketch each time on the clock face above it.

1. 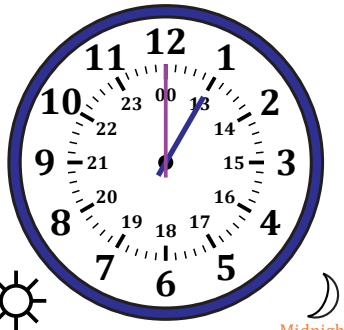

13:00

2. 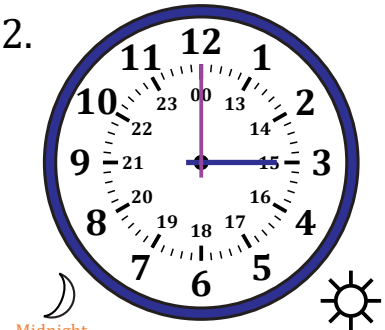

03:00

3. 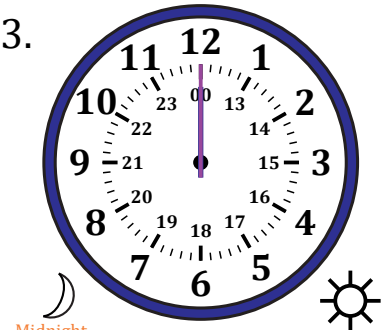

00:00

4. 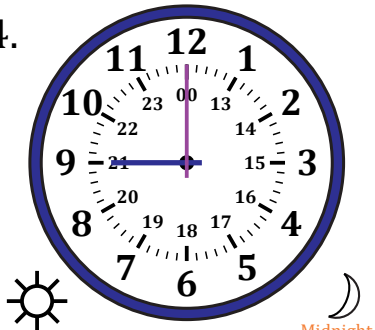

21:00

5. 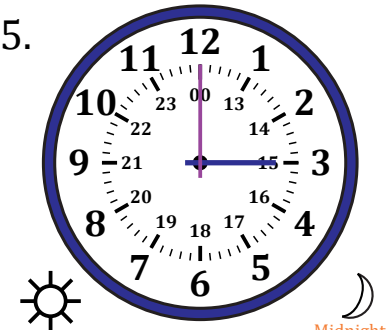

15:00

6. 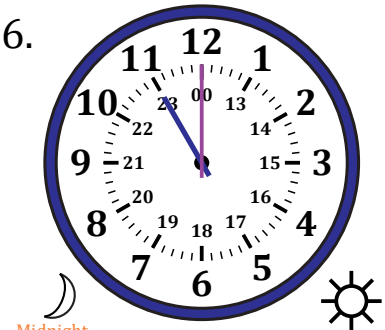

11:00

7. 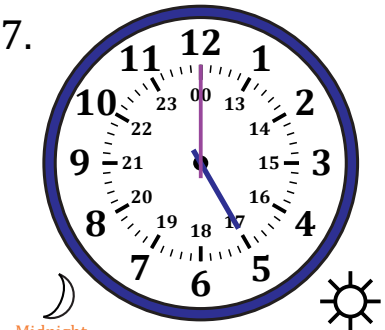

05:00

8. 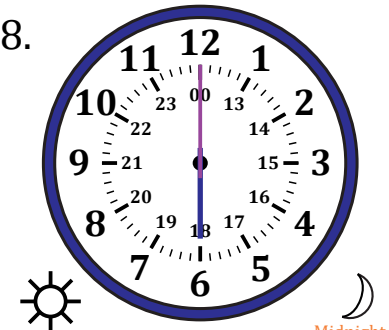

18:00

9. 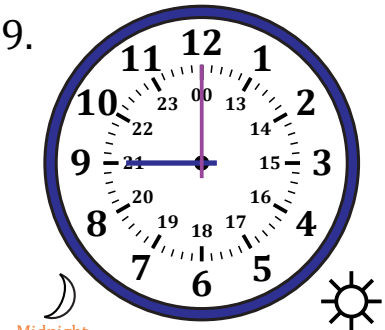

09:00

10. 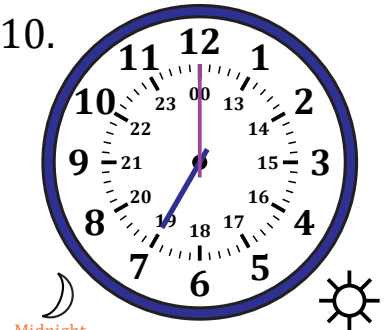

07:00

11. 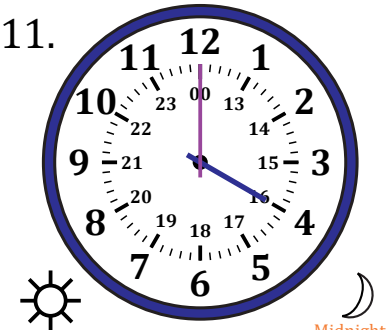

16:00

12. 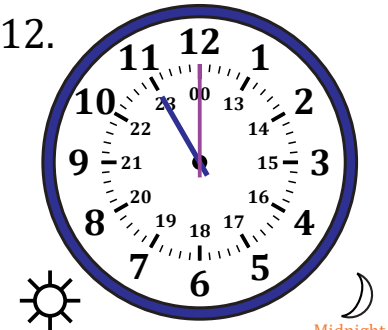

23:00

Sketching Time on Analog Clocks (E)

Name: _____ Date: _____

Sketch each time on the clock face above it.

1. 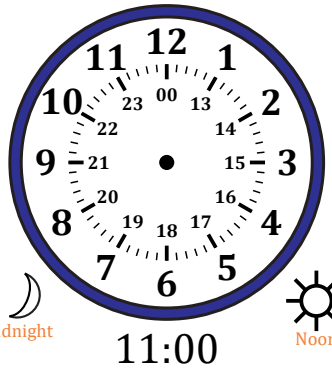

11:00

2. 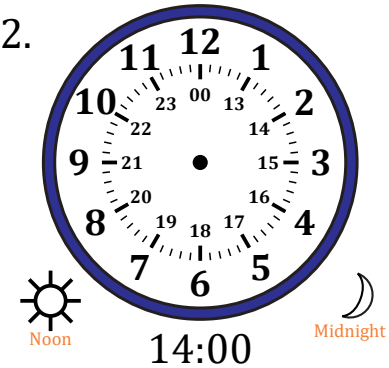

14:00

3. 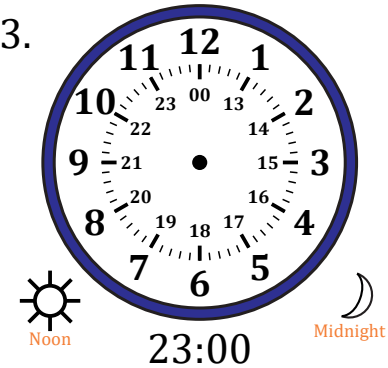

23:00

4. 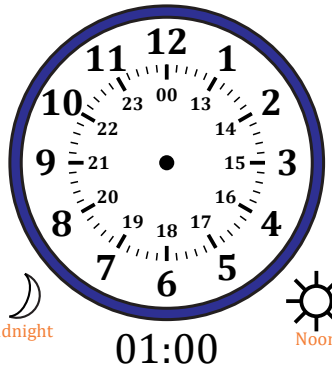

01:00

5. 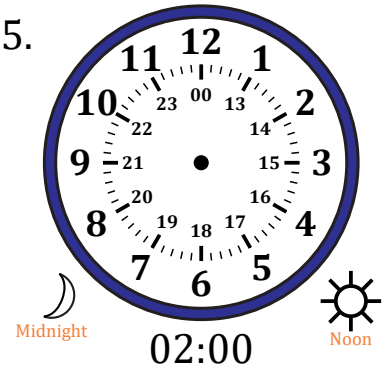

02:00

6. 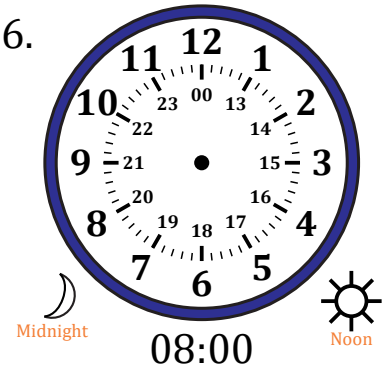

08:00

7. 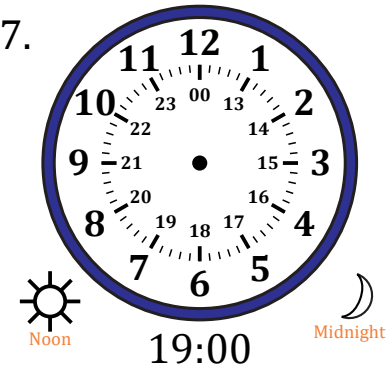

19:00

8. 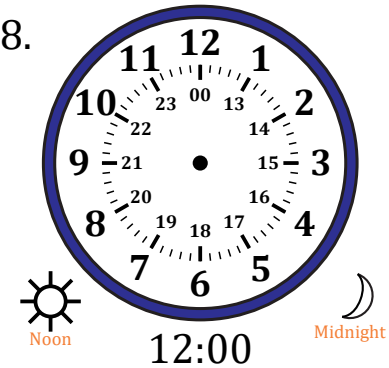

12:00

9. 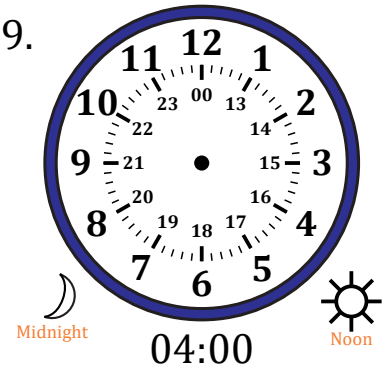

04:00

10. 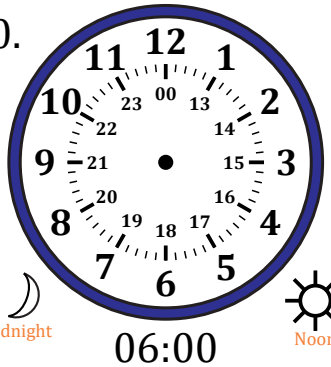

06:00

11. 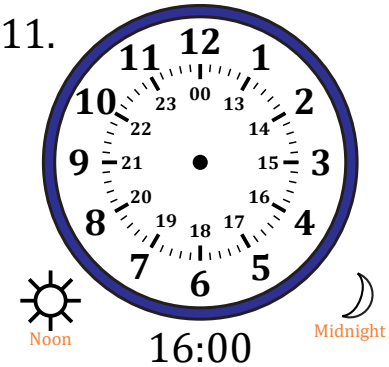

16:00

12. 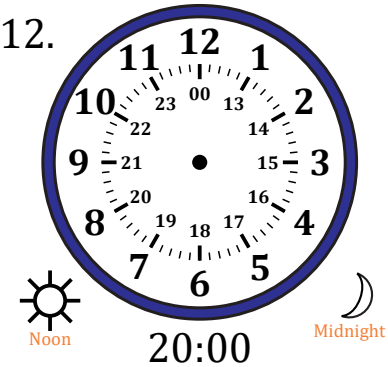

20:00

Sketching Time on Analog Clocks (E) Answers

Name: _____ Date: _____

Sketch each time on the clock face above it.

1. 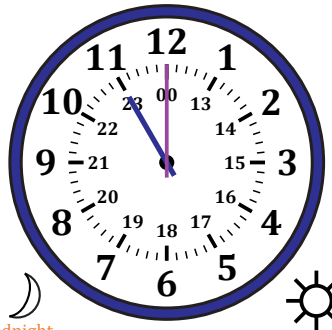

11:00

2. 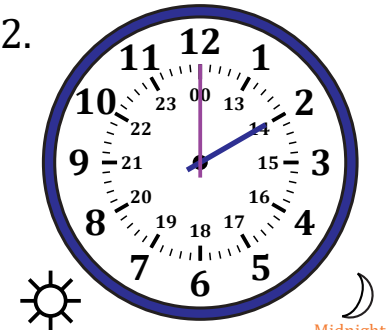

14:00

3. 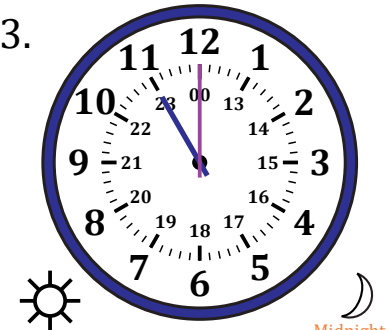

23:00

4. 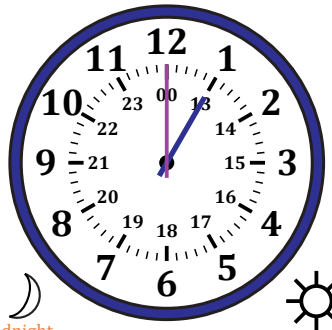

01:00

5. 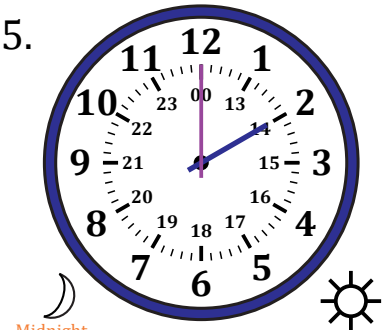

02:00

6. 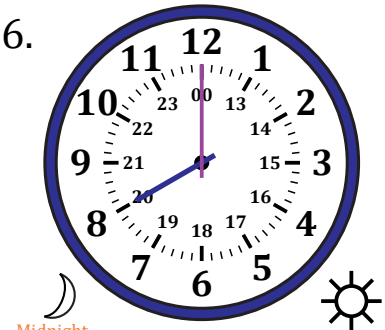

08:00

7. 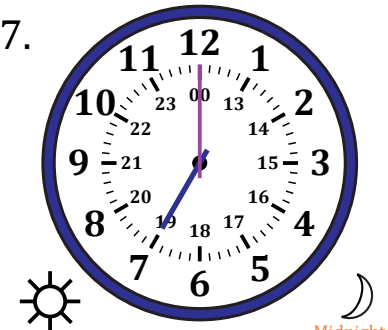

19:00

8. 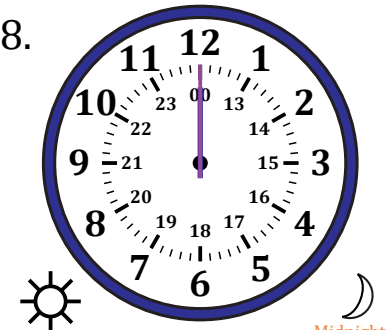

12:00

9. 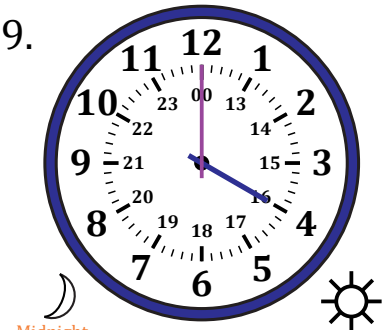

04:00

10. 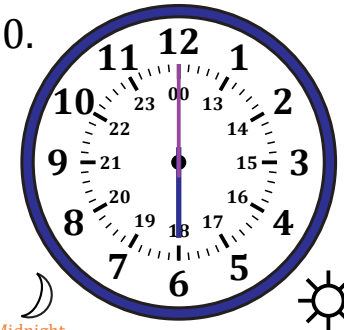

06:00

11. 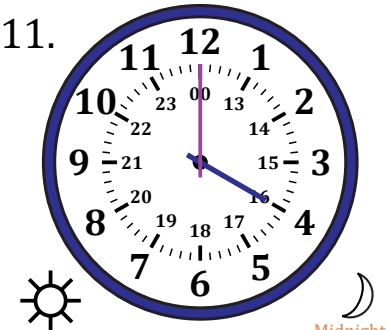

16:00

12. 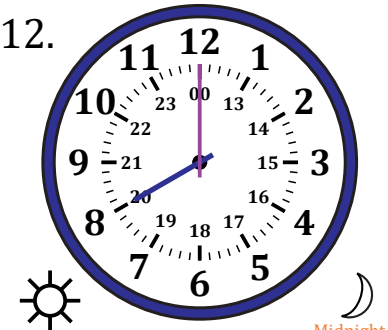

20:00

Sketching Time on Analog Clocks (F)

Name: _____ Date: _____

Sketch each time on the clock face above it.

1. 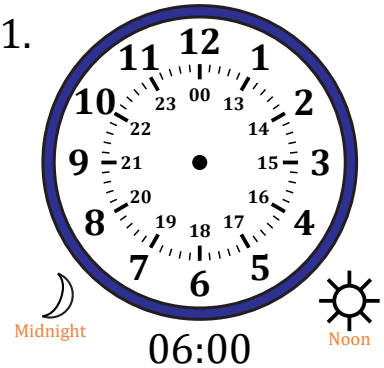

06:00

2. 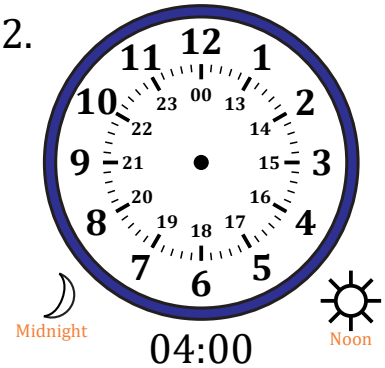

04:00

3. 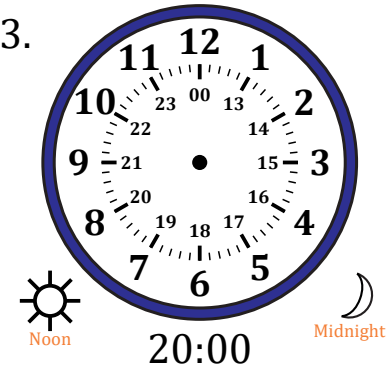

20:00

4. 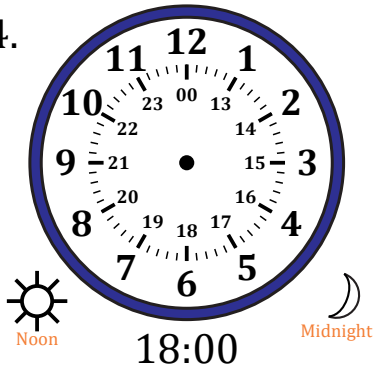

18:00

5. 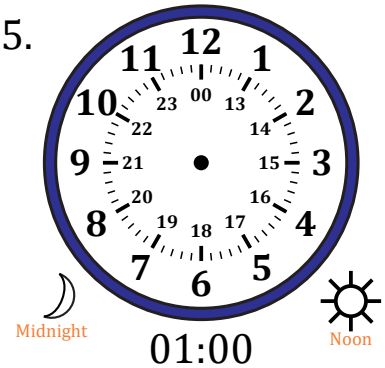

01:00

6. 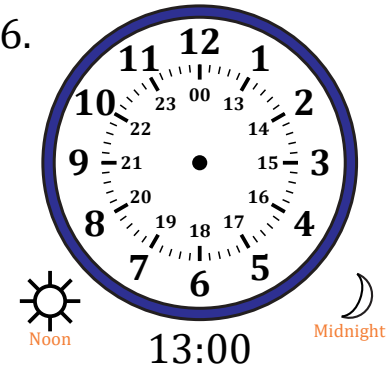

13:00

7. 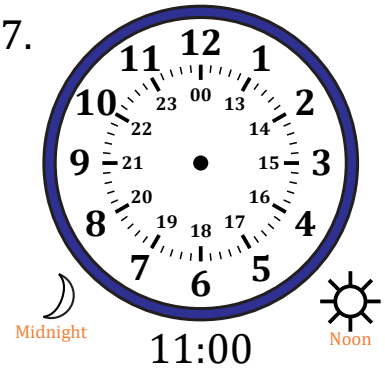

11:00

8. 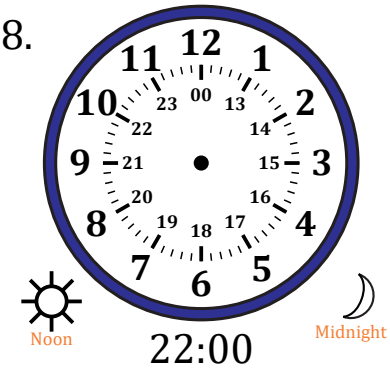

22:00

9. 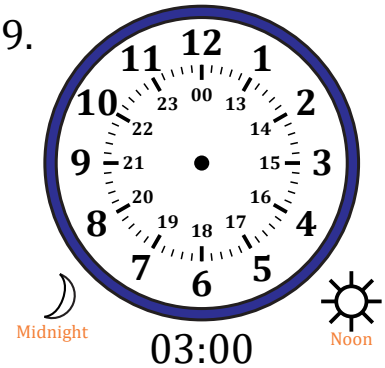

03:00

10. 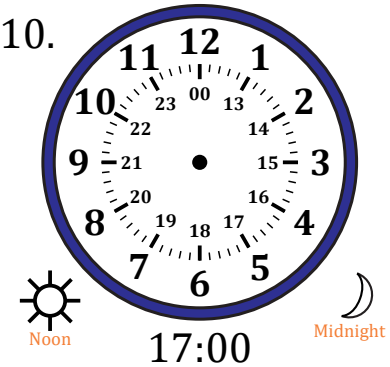

17:00

11. 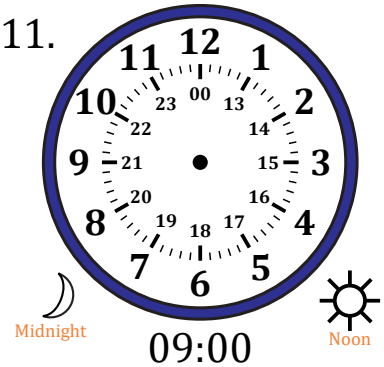

09:00

12. 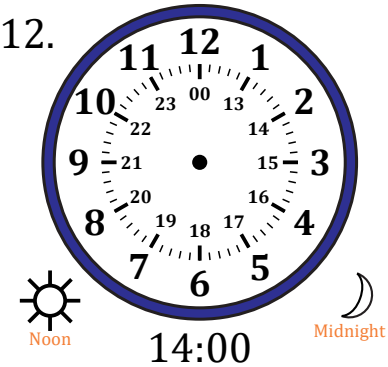

14:00

Sketching Time on Analog Clocks (F) Answers

Name: _____ Date: _____

Sketch each time on the clock face above it.

1. 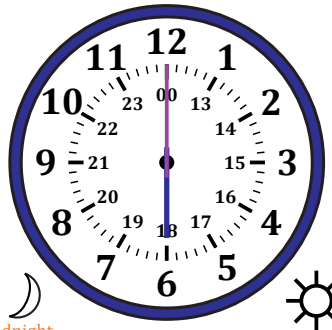

06:00

2. 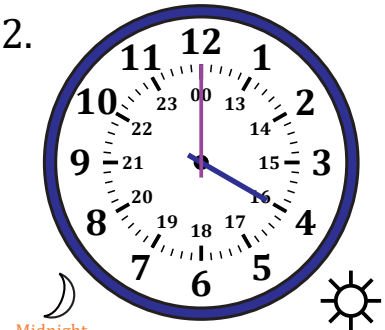

04:00

3. 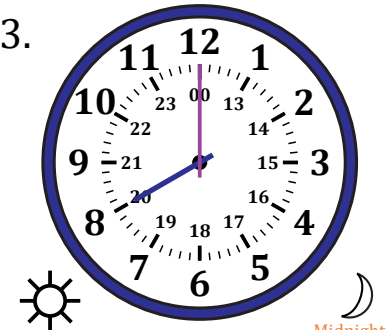

20:00

4. 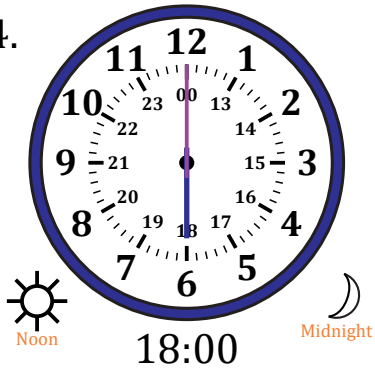

18:00

5. 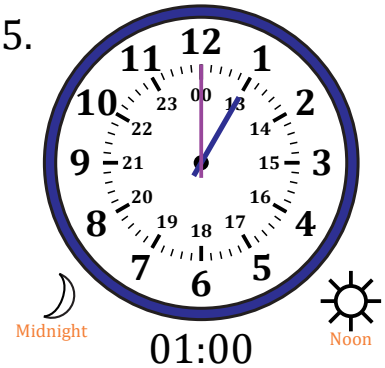

01:00

6. 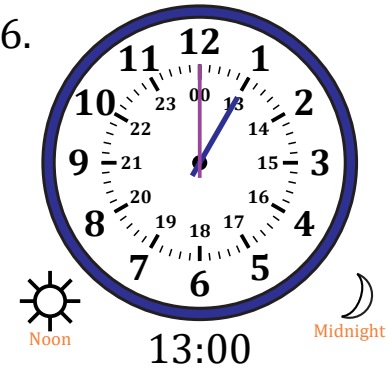

13:00

7. 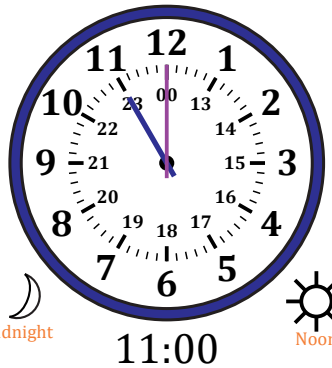

11:00

8. 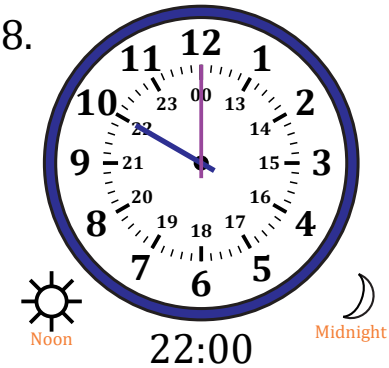

22:00

9. 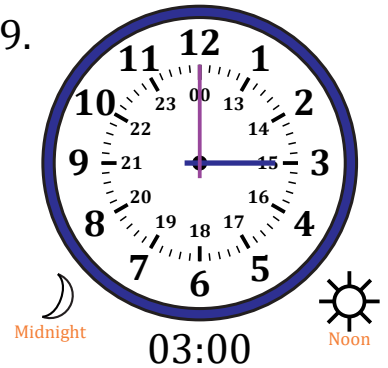

03:00

10. 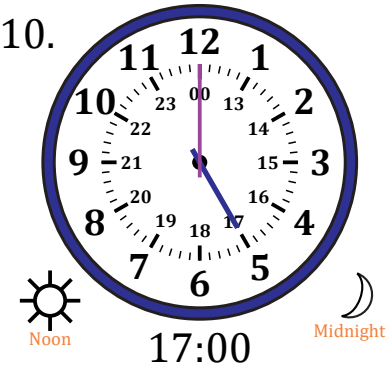

17:00

11. 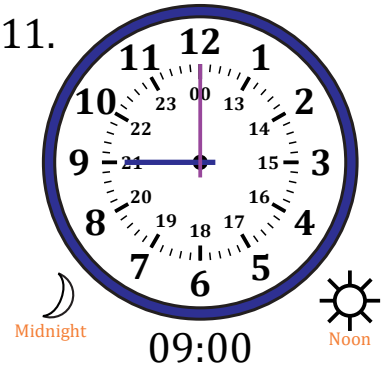

09:00

12. 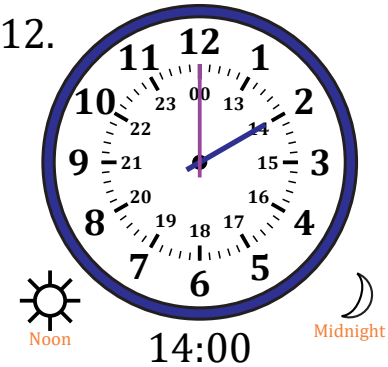

14:00

Sketching Time on Analog Clocks (G)

Name: _____ Date: _____

Sketch each time on the clock face above it.

1. 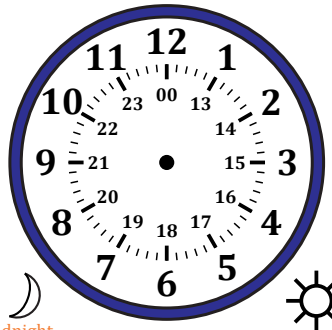

01:00

2. 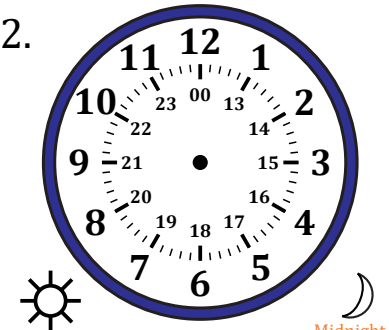

17:00

3. 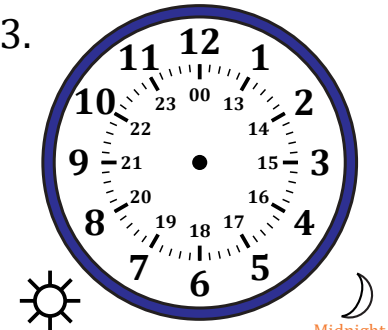

21:00

4. 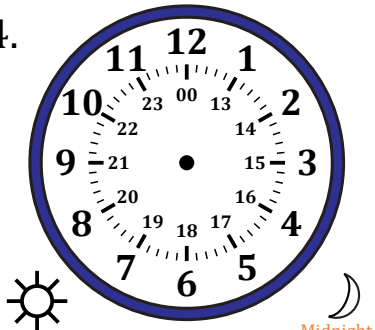

19:00

5. 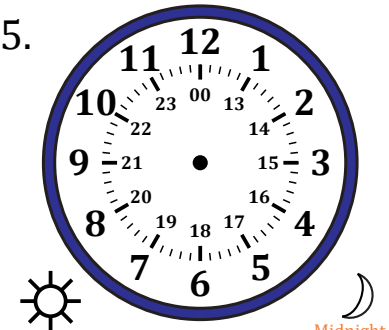

12:00

6. 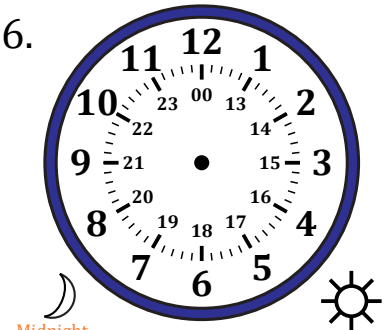

09:00

7. 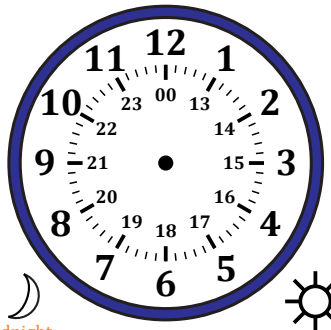

03:00

8. 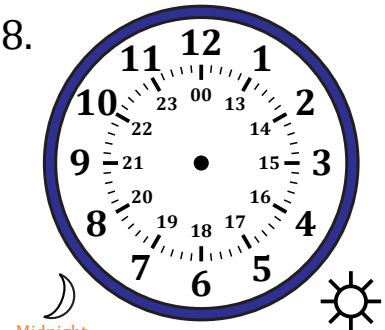

10:00

9. 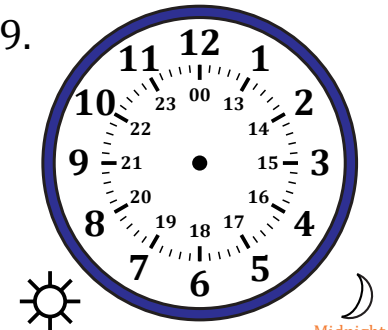

14:00

10. 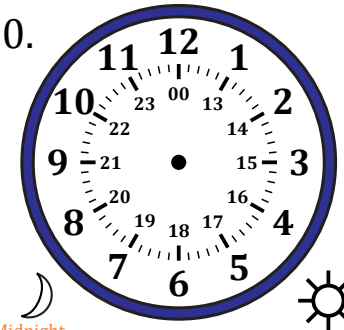

05:00

11. 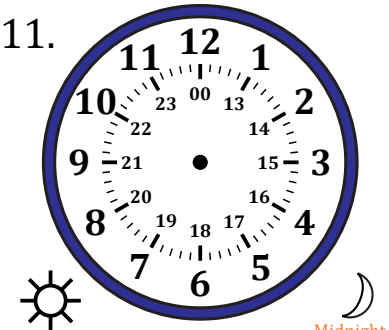

23:00

12. 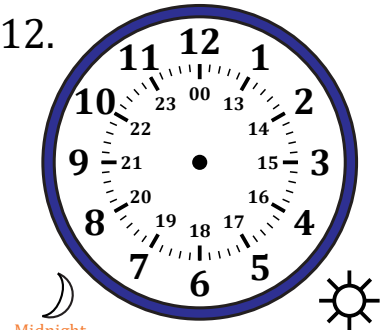

07:00

Sketching Time on Analog Clocks (G) Answers

Name: _____ Date: _____

Sketch each time on the clock face above it.

1. 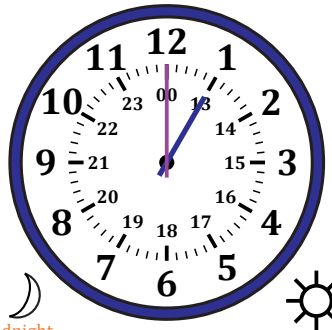

01:00

2. 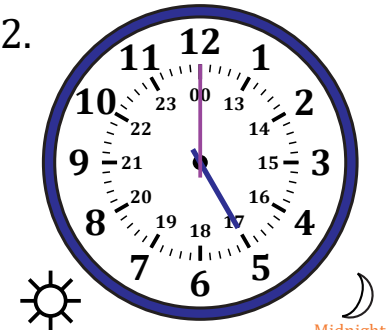

17:00

3. 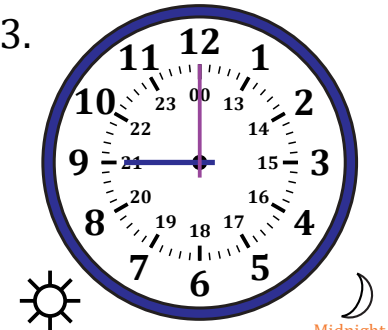

21:00

4. 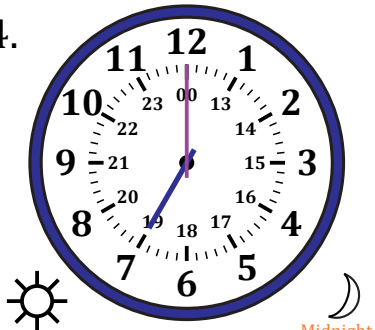

19:00

5. 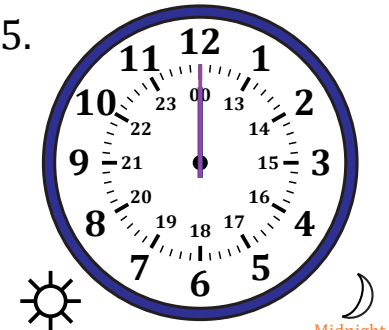

12:00

6. 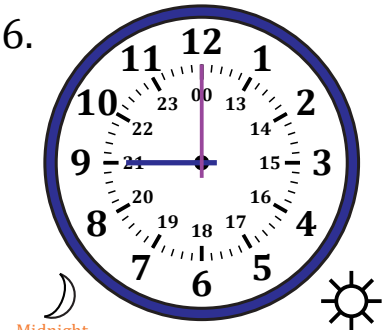

09:00

7. 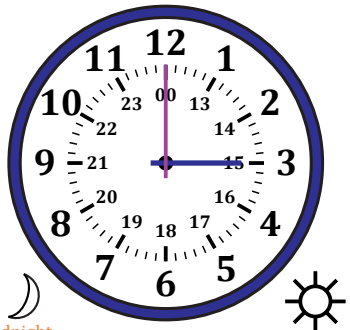

03:00

8. 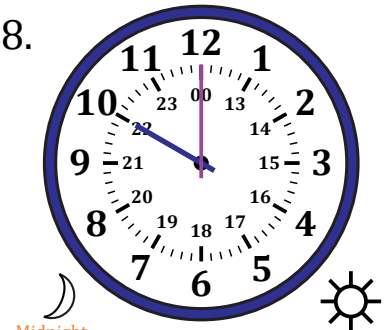

10:00

9. 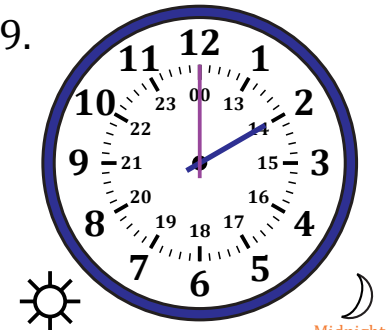

14:00

10. 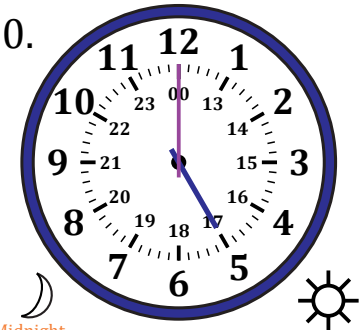

05:00

11. 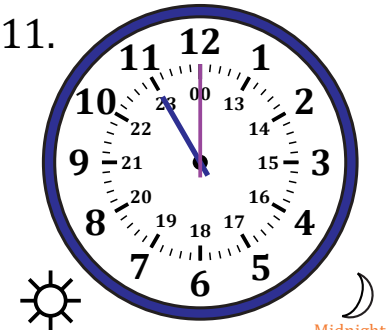

23:00

12. 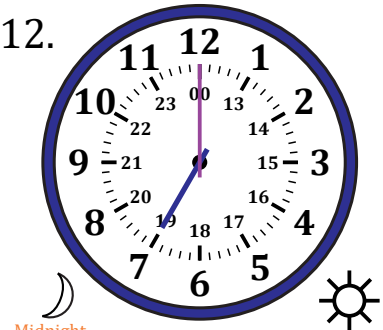

07:00

Sketching Time on Analog Clocks (H)

Name: _____ Date: _____

Sketch each time on the clock face above it.

1. 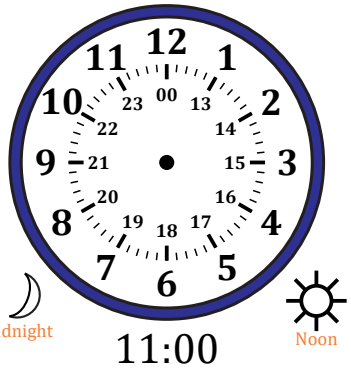

11:00

2. 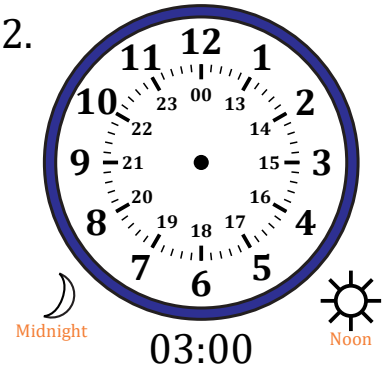

03:00

3. 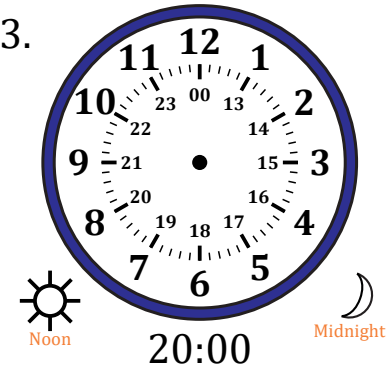

20:00

4. 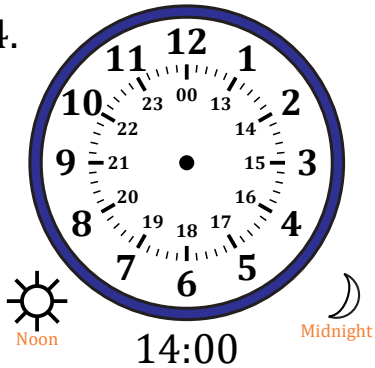

14:00

5. 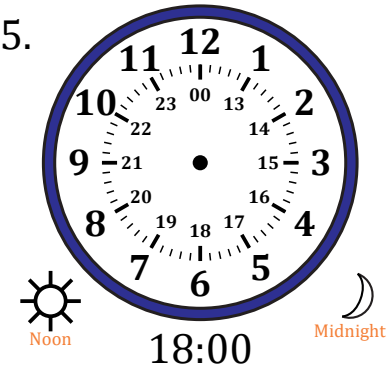

18:00

6. 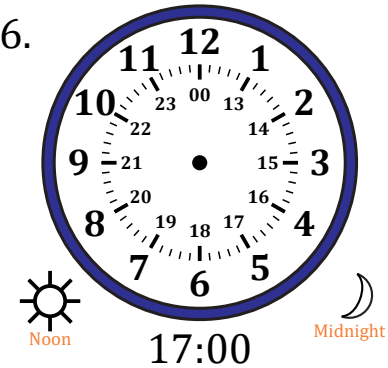

17:00

7. 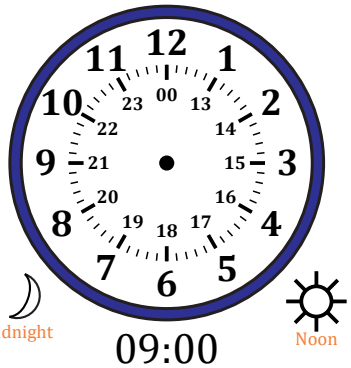

09:00

8. 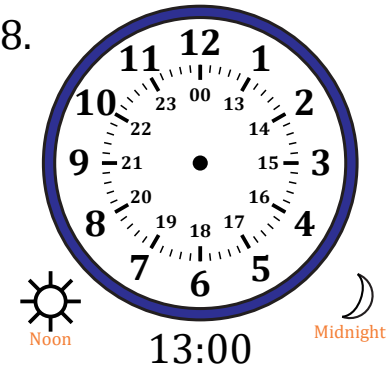

13:00

9. 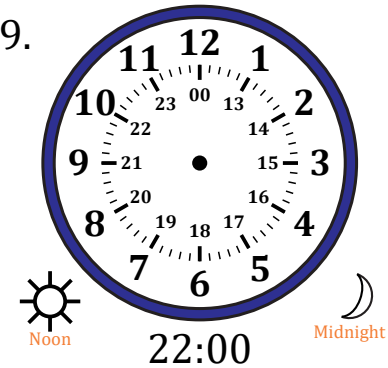

22:00

10. 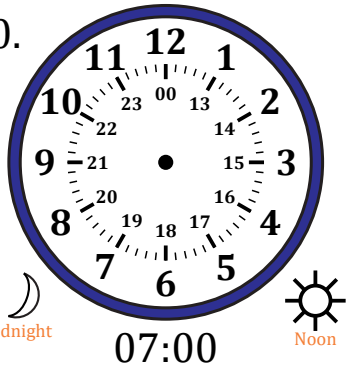

07:00

11. 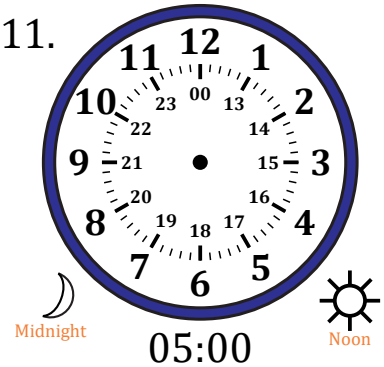

05:00

12. 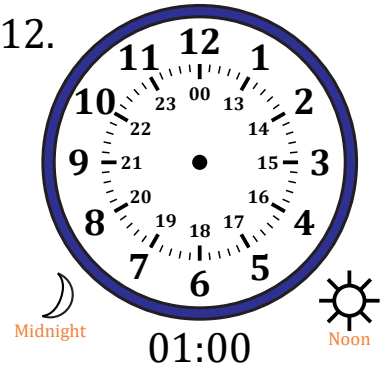

01:00

Sketching Time on Analog Clocks (H) Answers

Name: _____ Date: _____

Sketch each time on the clock face above it.

1.
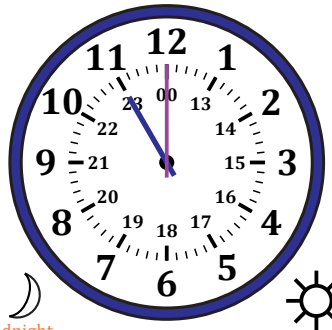

11:00

2.
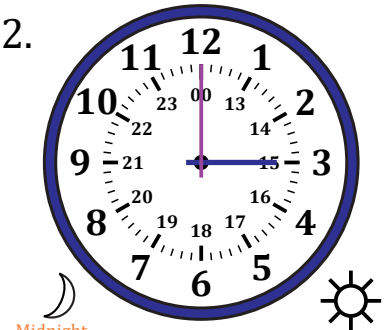

03:00

3.
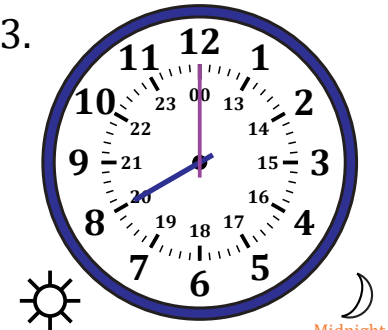

20:00

4.
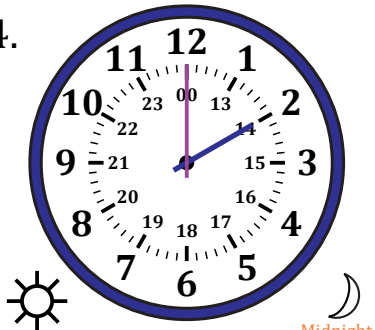

14:00

5.
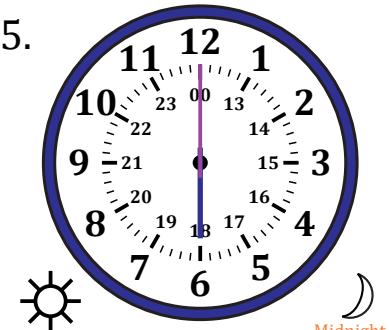

18:00

6.
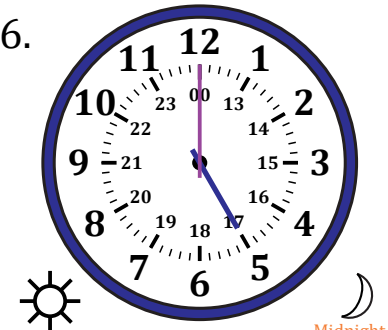

17:00

7.
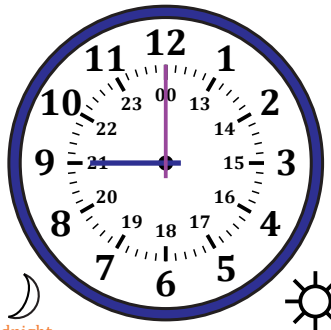

09:00

8.
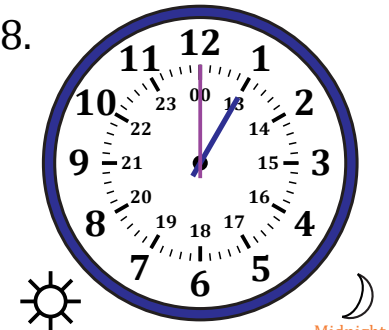

13:00

9.
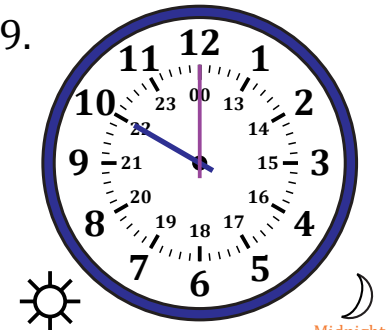

22:00

10.
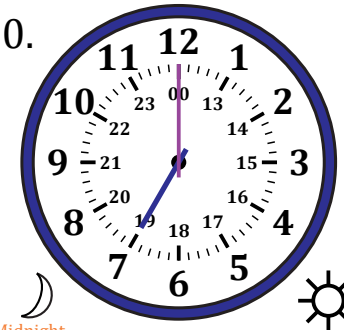

07:00

11.
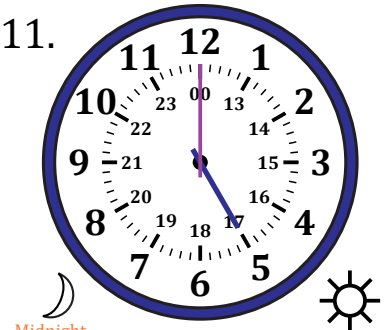

05:00

12.
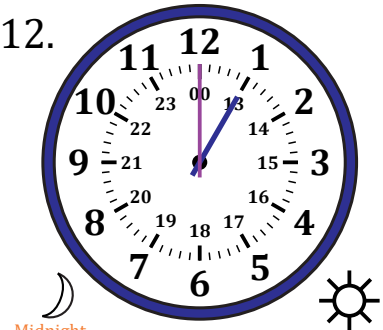

01:00

Sketching Time on Analog Clocks (I)

Name: _____ Date: _____

Sketch each time on the clock face above it.

1. 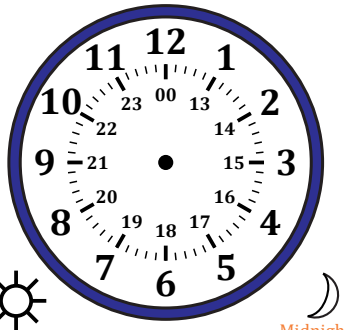

18:00

2. 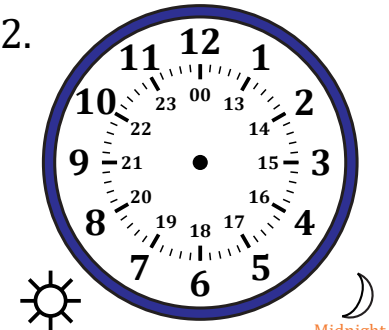

21:00

3. 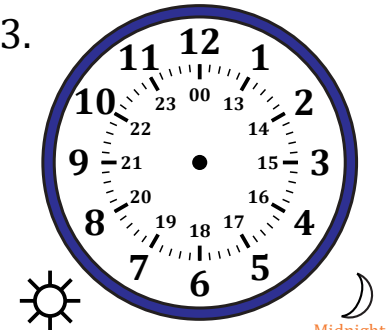

22:00

4. 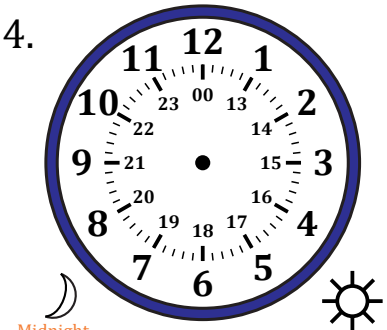

07:00

5. 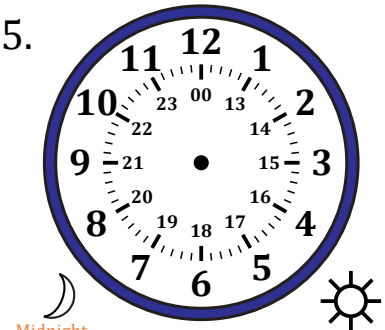

09:00

6. 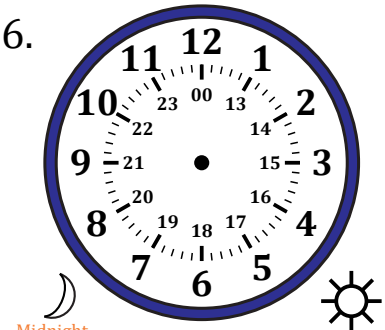

00:00

7. 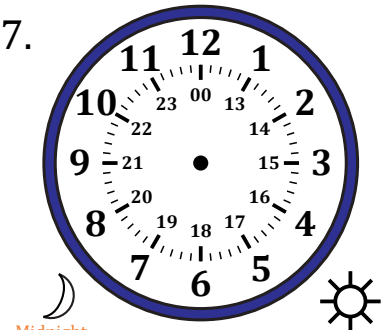

05:00

8. 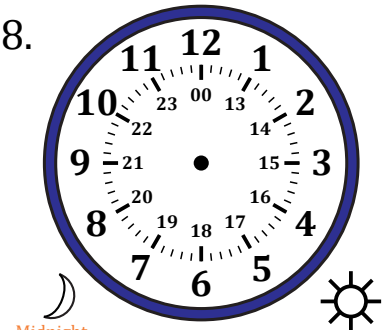

11:00

9. 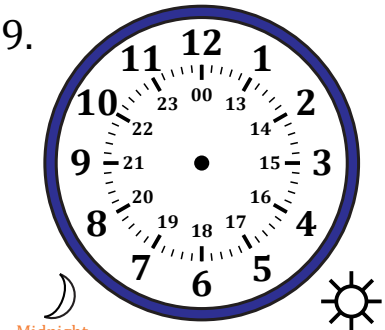

03:00

10. 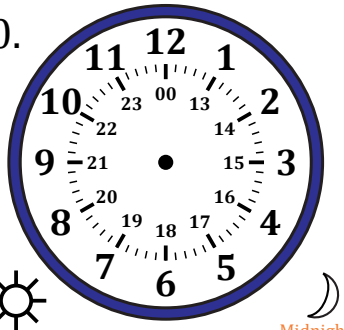

16:00

11. 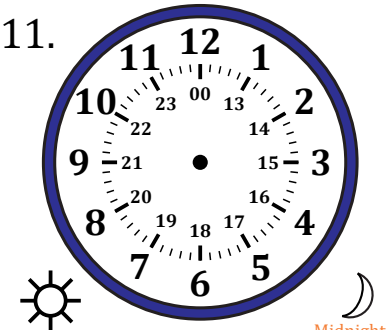

14:00

12. 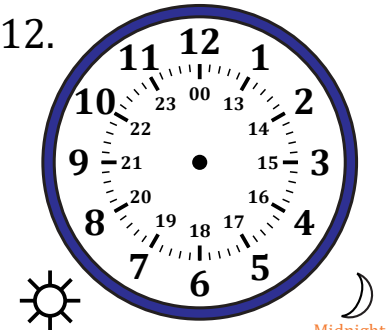

12:00

Sketching Time on Analog Clocks (I) Answers

Name: _____ Date: _____

Sketch each time on the clock face above it.

1. 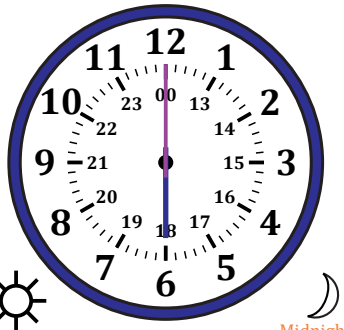

18:00

2. 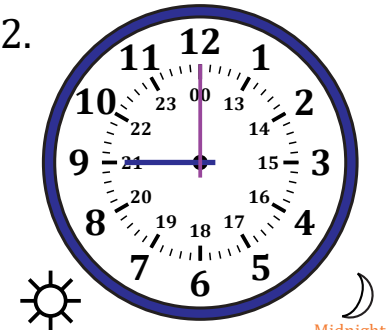

21:00

3. 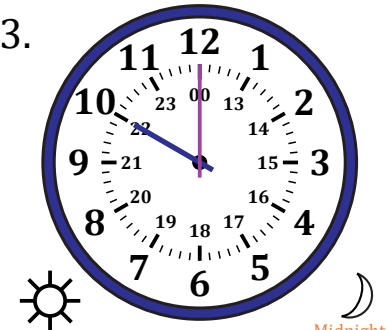

22:00

4. 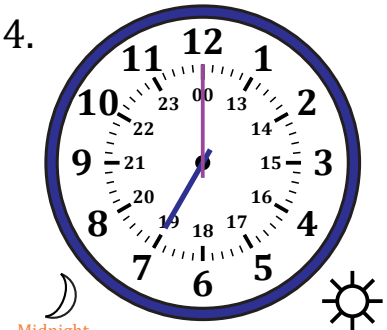

07:00

5. 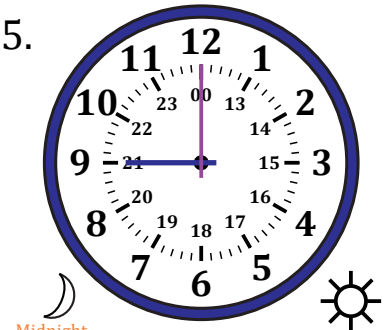

09:00

6. 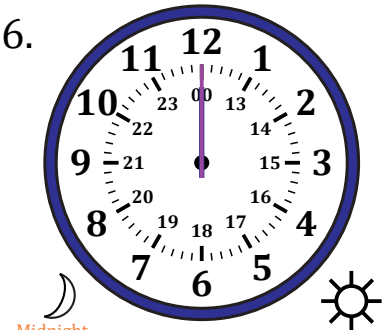

00:00

7. 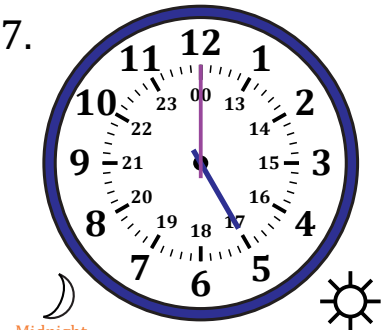

05:00

8. 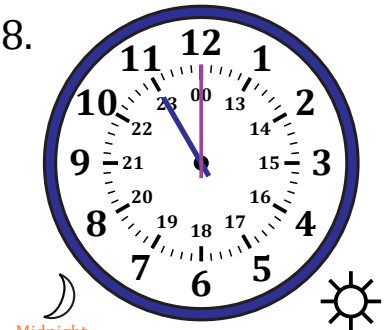

11:00

9. 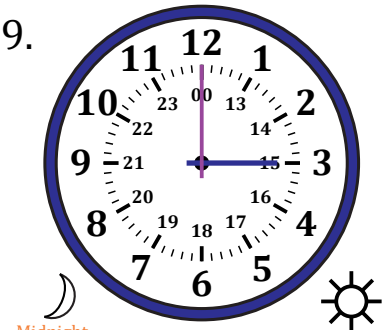

03:00

10. 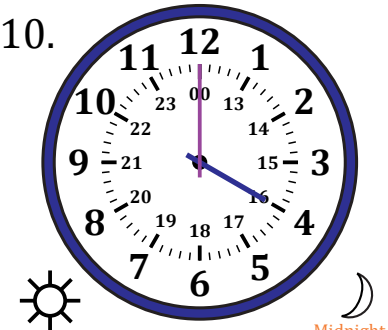

16:00

11. 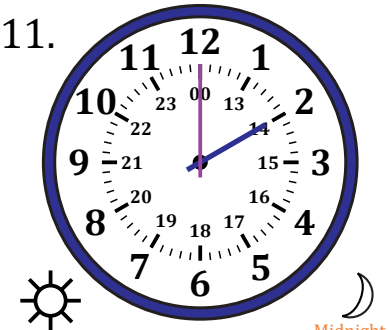

14:00

12. 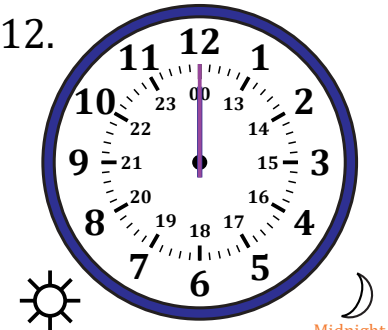

12:00

Sketching Time on Analog Clocks (J)

Name: _____ Date: _____

Sketch each time on the clock face above it.

1. 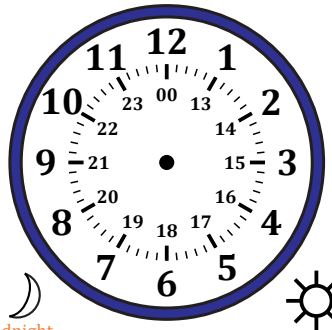

04:00

2. 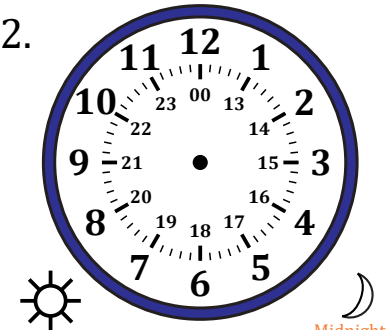

16:00

3. 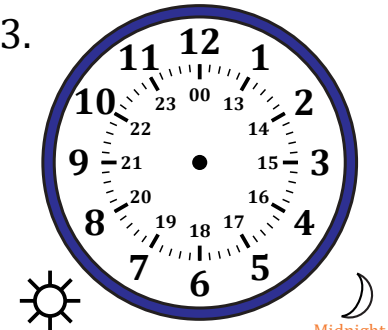

22:00

4. 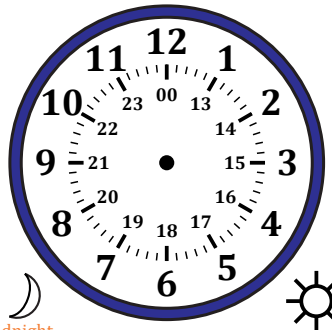

06:00

5. 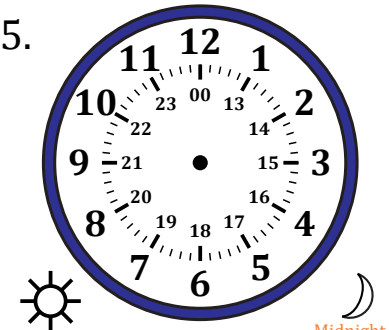

21:00

6. 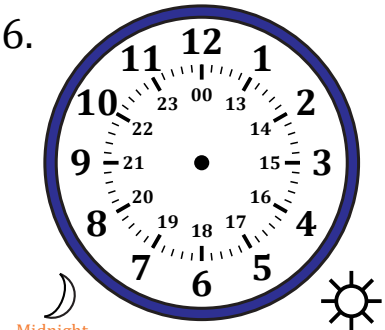

10:00

7. 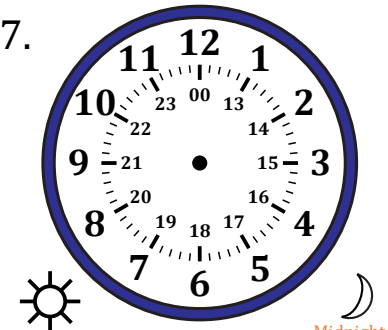

15:00

8. 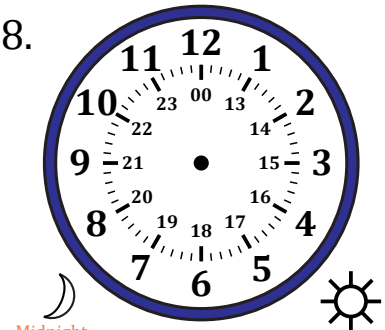

08:00

9. 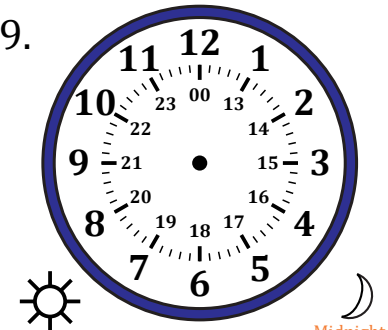

13:00

10. 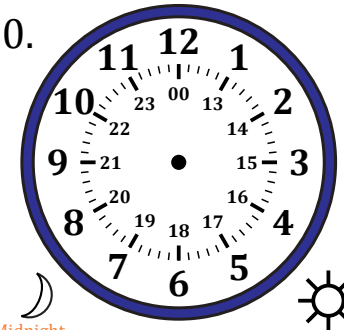

00:00

11. 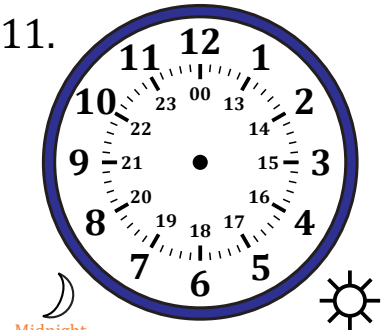

03:00

12. 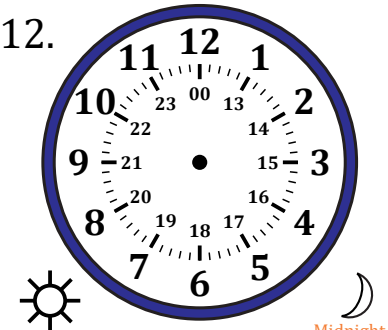

18:00

Sketching Time on Analog Clocks (J) Answers

Name: _____ Date: _____

Sketch each time on the clock face above it.

1. 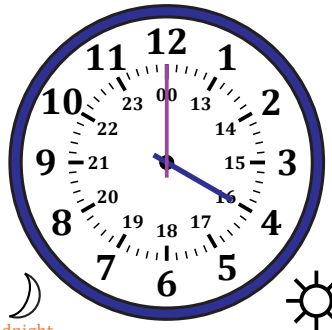

04:00

2. 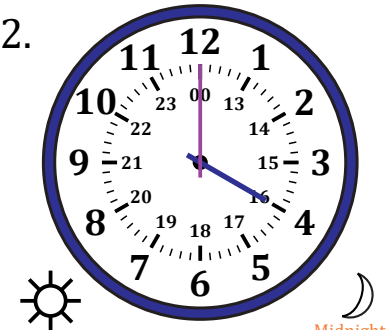

16:00

3. 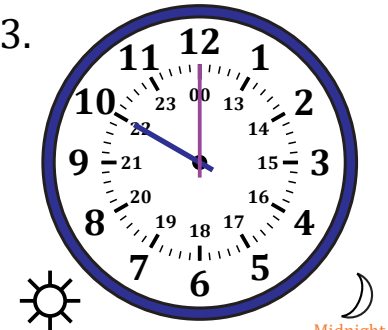

22:00

4. 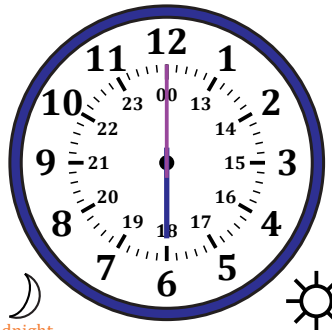

06:00

5. 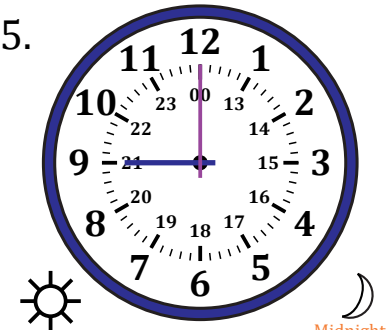

21:00

6. 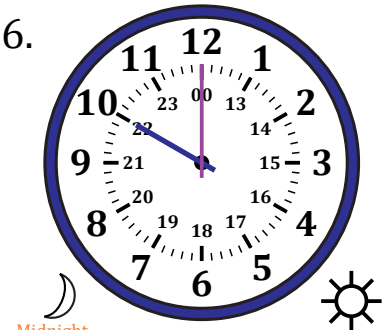

10:00

7. 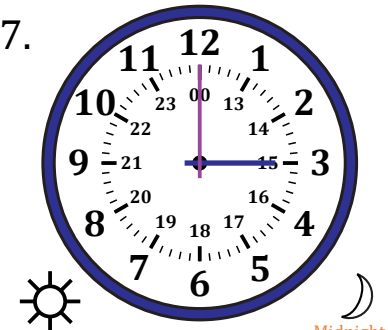

15:00

8. 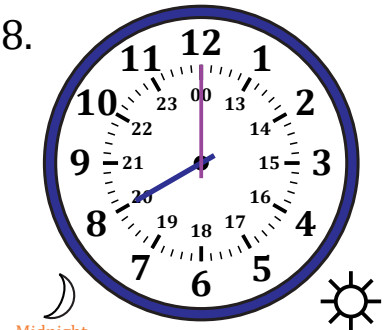

08:00

9. 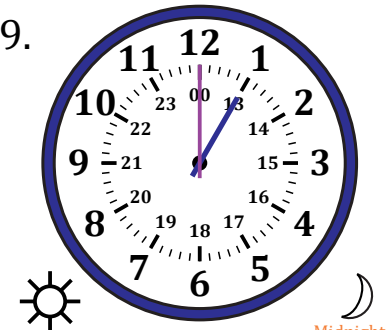

13:00

10. 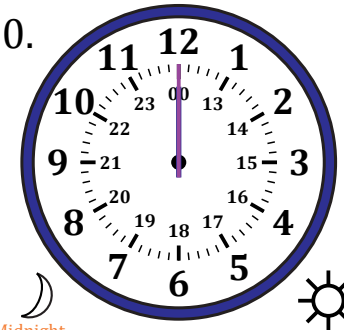

00:00

11. 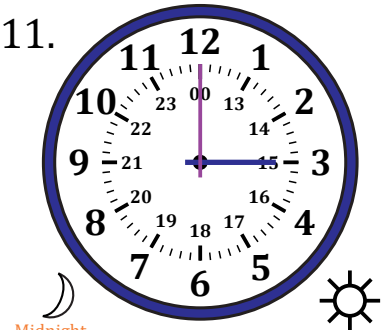

03:00

12. 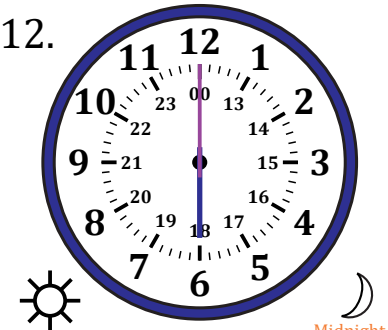

18:00