Sketching Time on Analog Clocks (C)

Name: _____ Date: _____

Sketch each time on the clock face above it.

1.

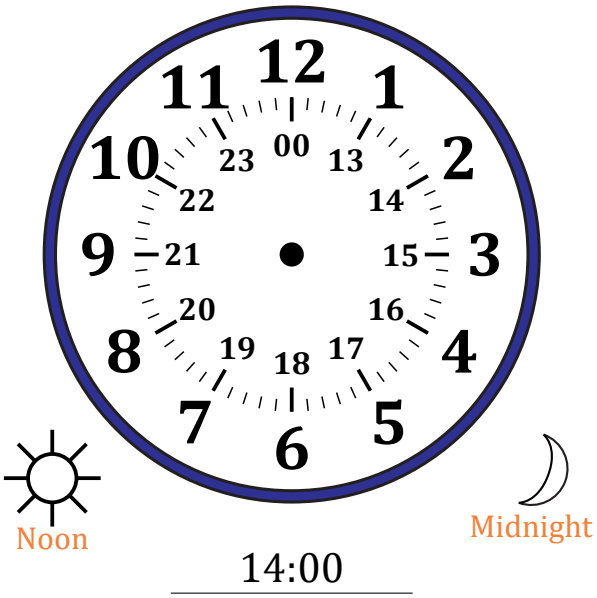

14:00

2.

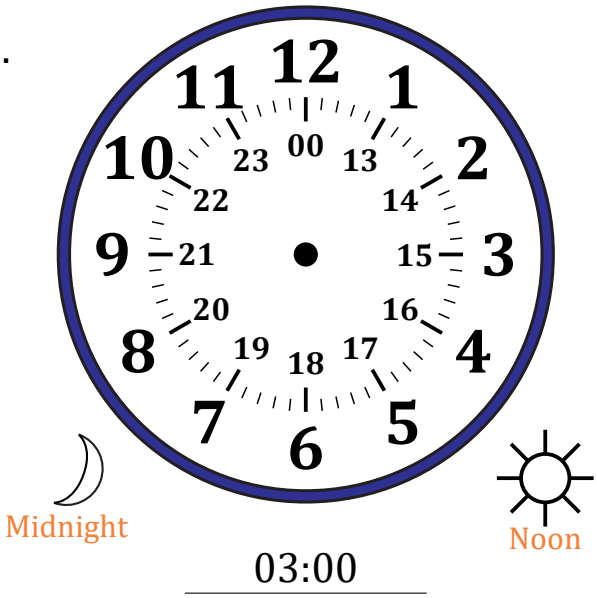

03:00

3.

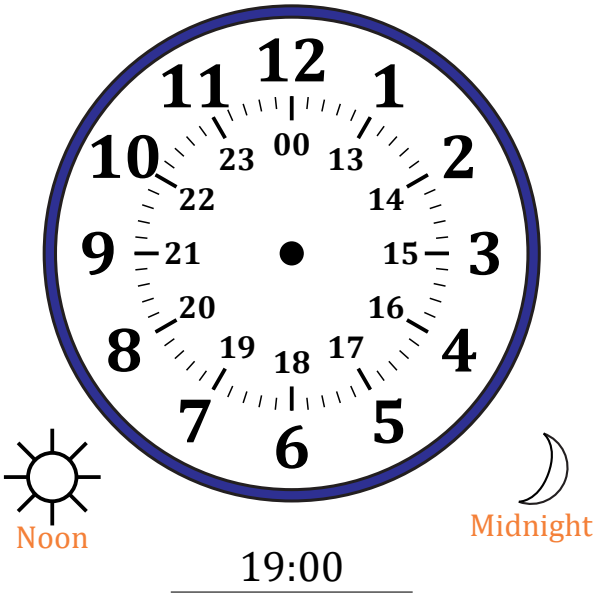

19:00

4.

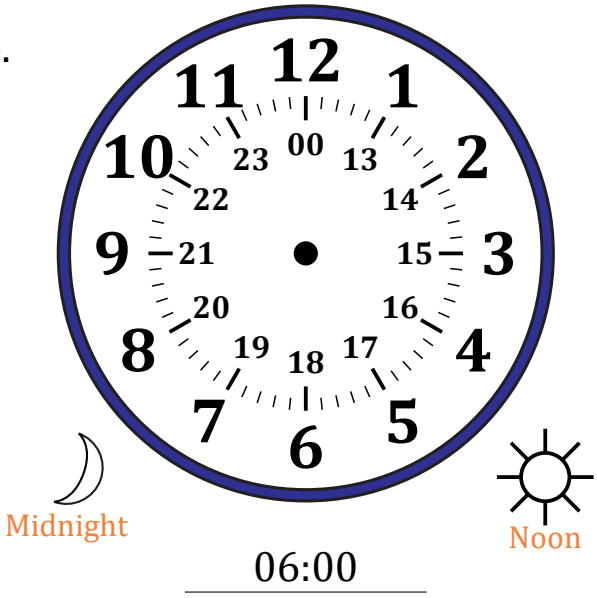

06:00