Sketching Time on Analog Clocks (D)

Name: _____ Date: _____

Sketch each time on the clock face above it.

1.

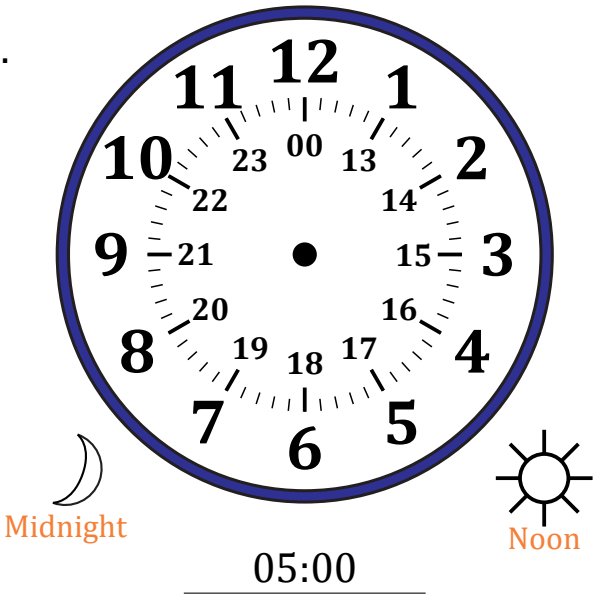

05:00

2.

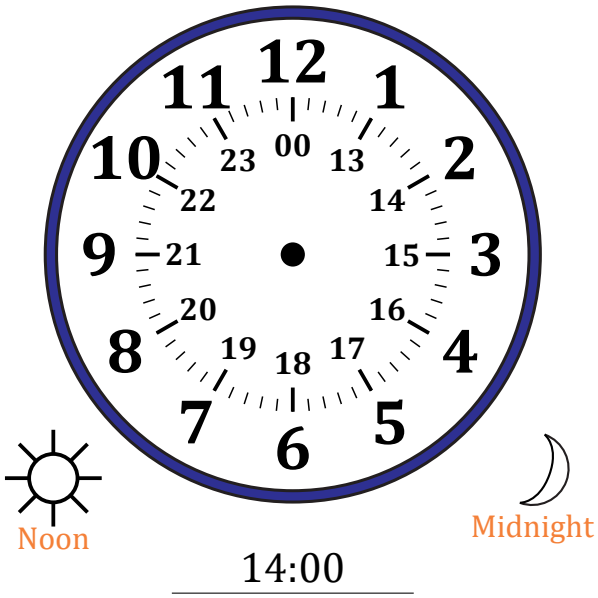

14:00

3.

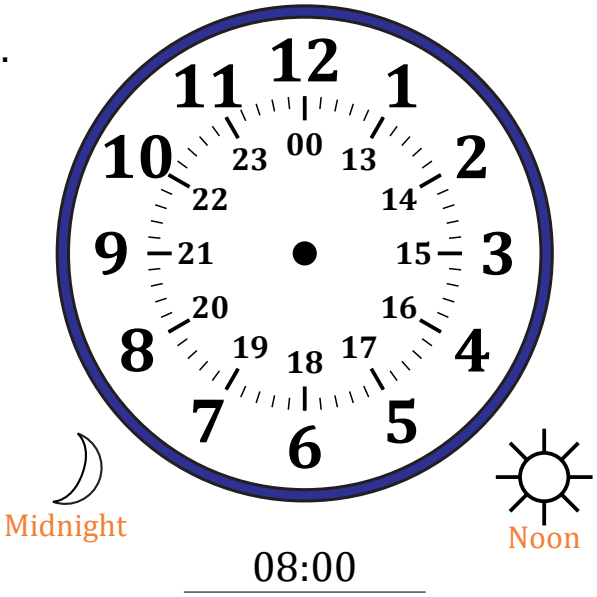

08:00

4.

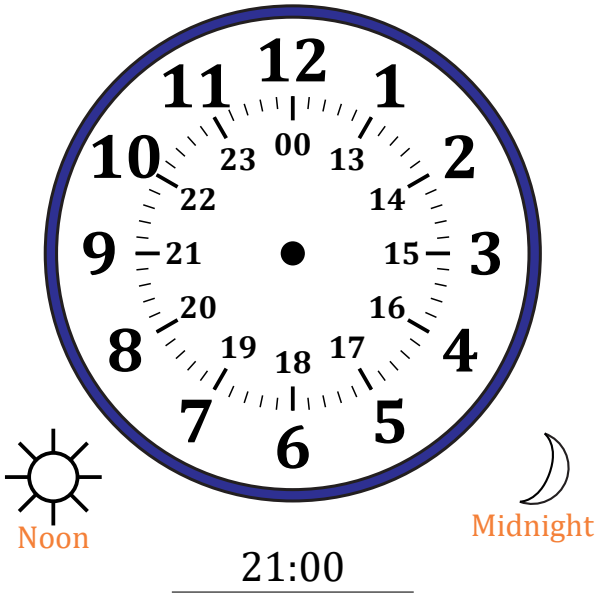

21:00