Sketching Time on Analog Clocks (I)

Name: _____ Date: _____

Sketch each time on the clock face above it.

1.

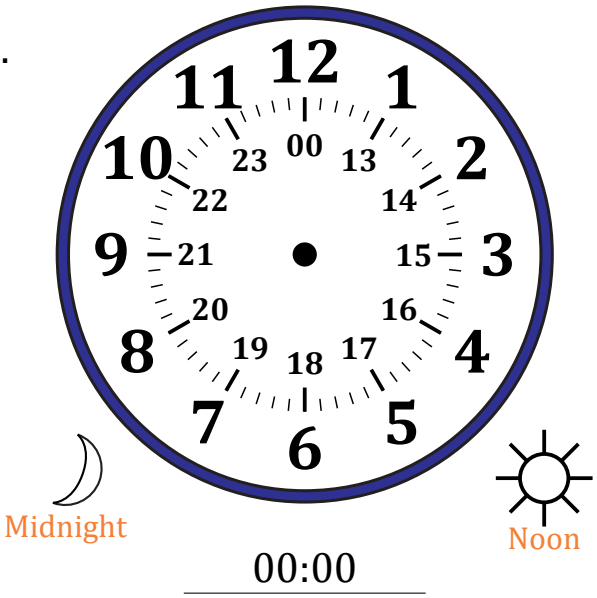

00:00

2.

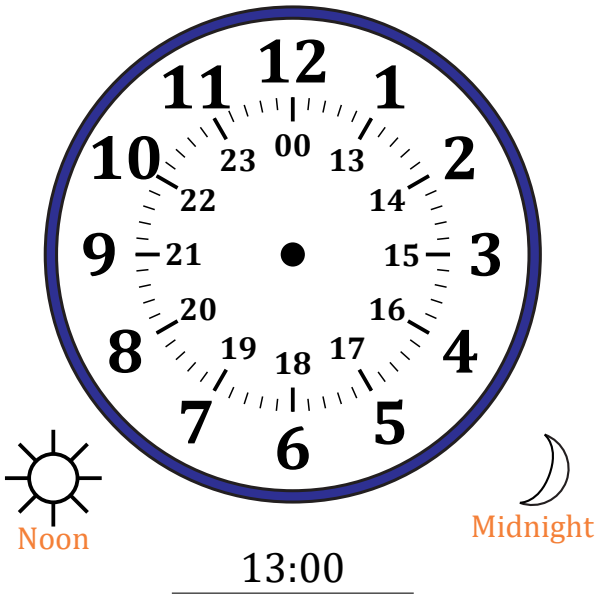

13:00

3.

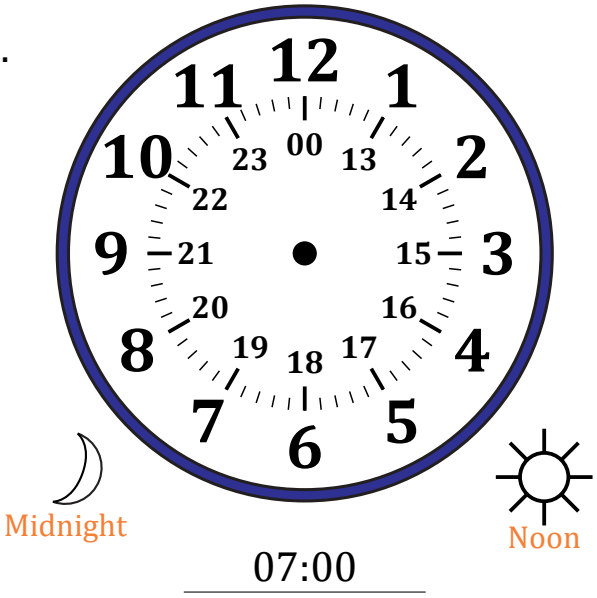

07:00

4.

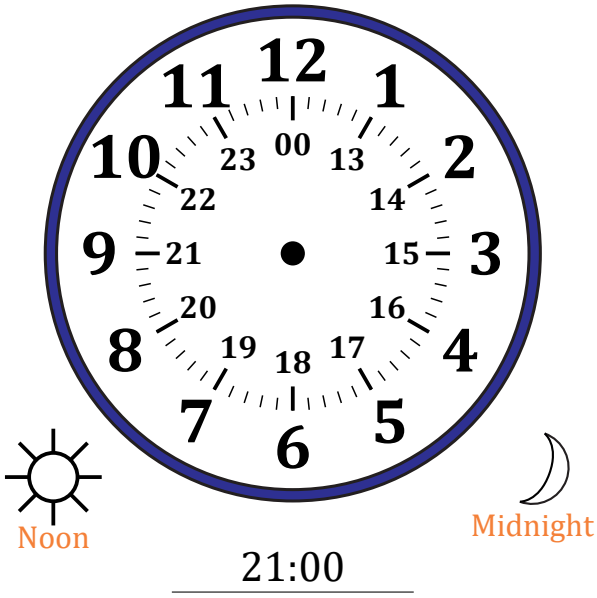

21:00

Sketching Time on Analog Clocks (I) Answers

Name: _____ Date: _____

Sketch each time on the clock face above it.

1.

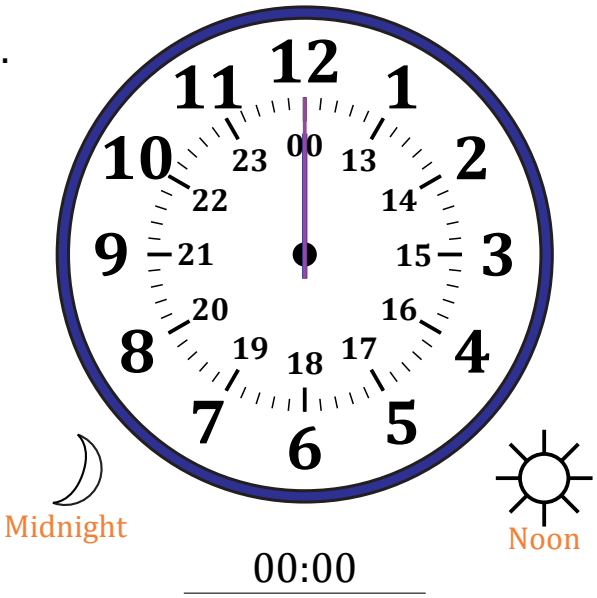

00:00

2.

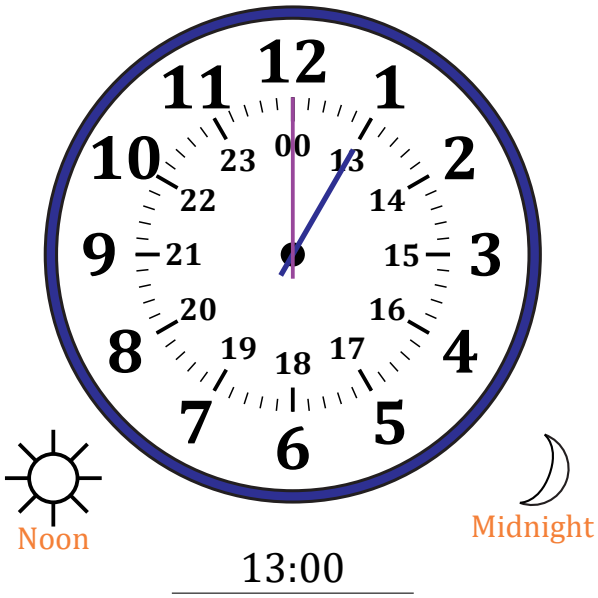

13:00

3.

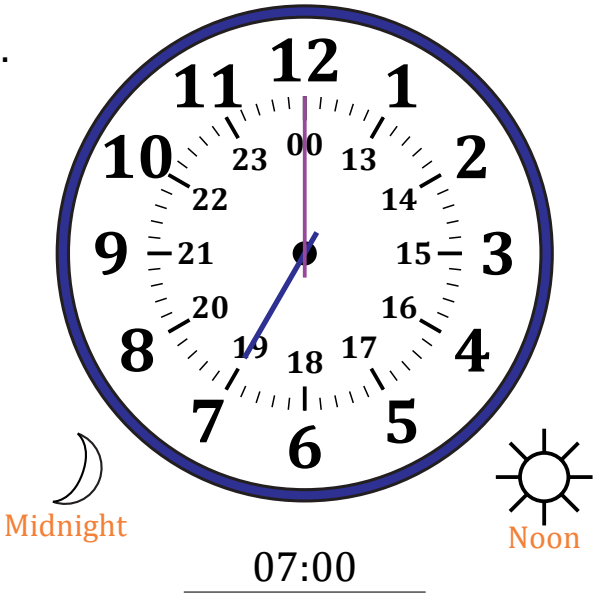

07:00

4.

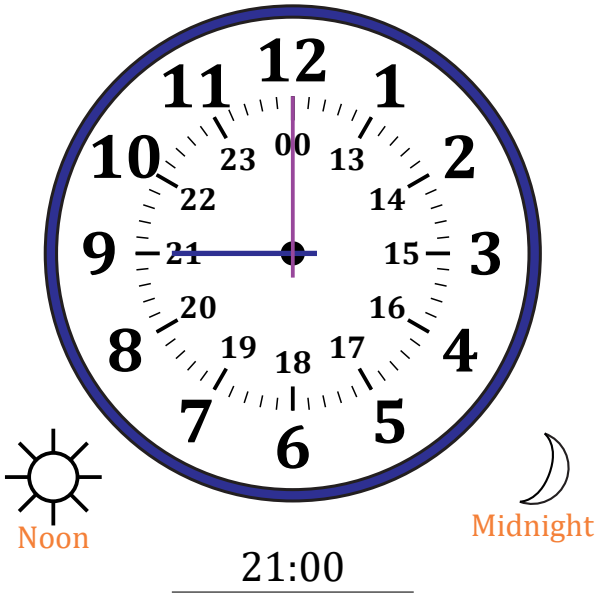

21:00