Sketching Time on Analog Clocks (D)

Name: _____ Date: _____

Sketch each time on the clock face above it.

1. 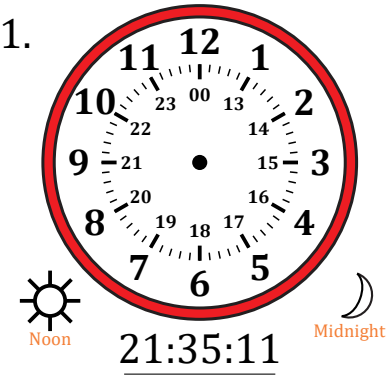

21:35:11

2. 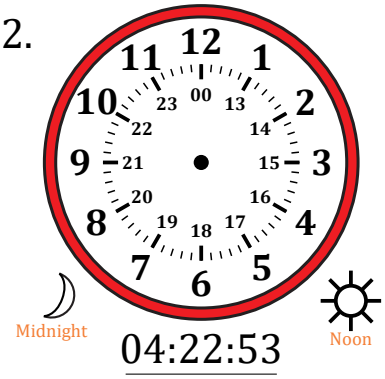

04:22:53

3. 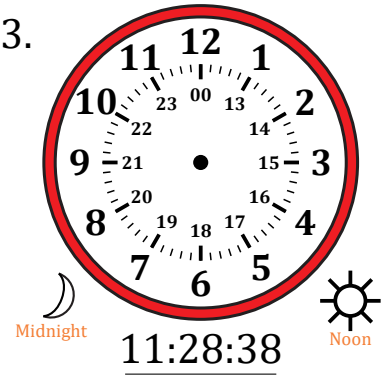

11:28:38

4. 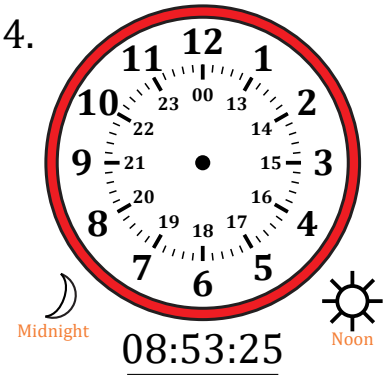

08:53:25

5. 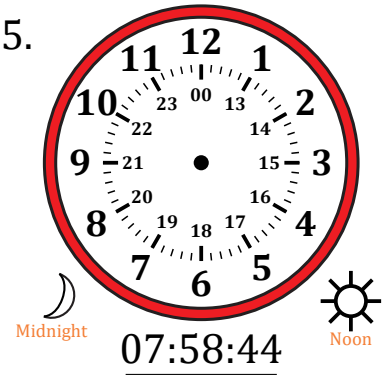

07:58:44

6. 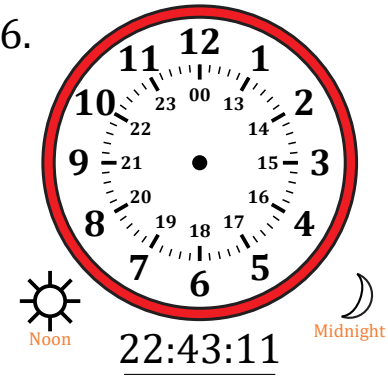

22:43:11

7. 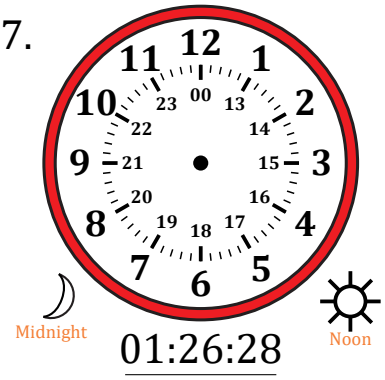

01:26:28

8. 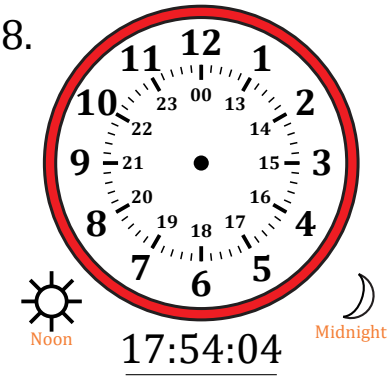

17:54:04

9. 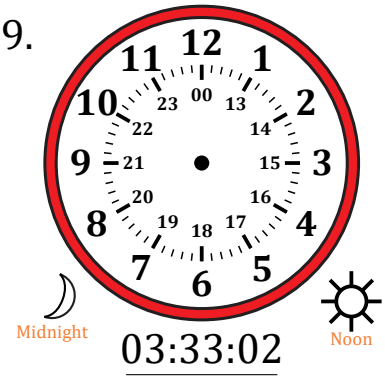

03:33:02

10. 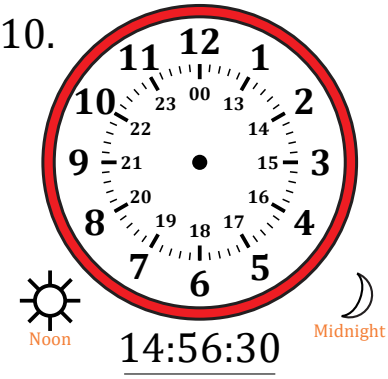

14:56:30

11. 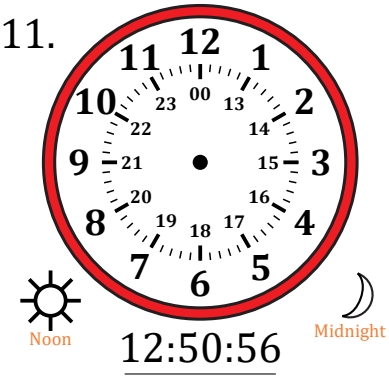

12:50:56

12. 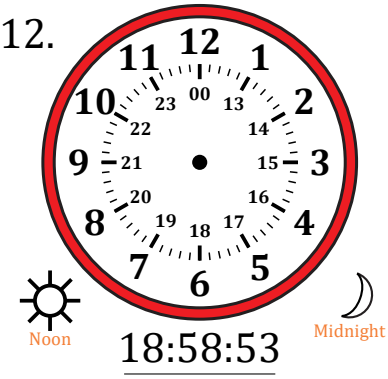

18:58:53