Sketching Time on Analog Clocks (G)

Name: _____ Date: _____

Sketch each time on the clock face above it.

1. 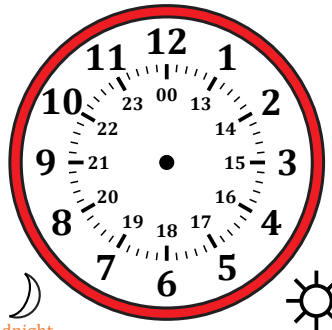

01:58:47

2. 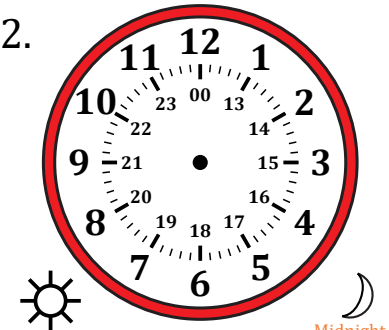

19:57:30

3. 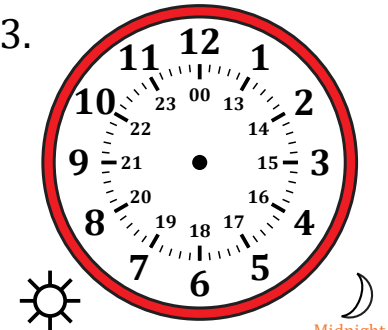

21:22:38

4. 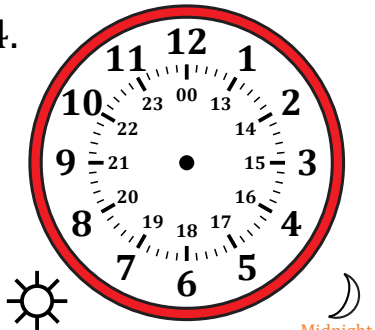

14:58:25

5. 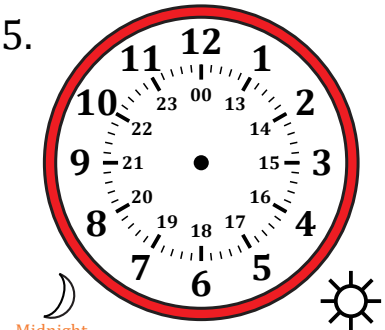

04:10:07

6. 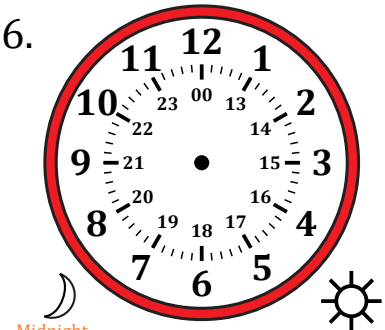

06:09:42

7. 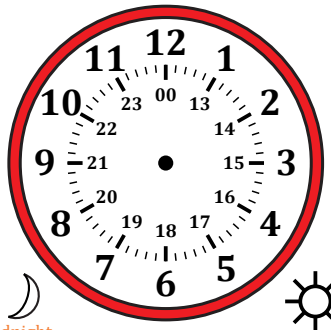

03:28:36

8. 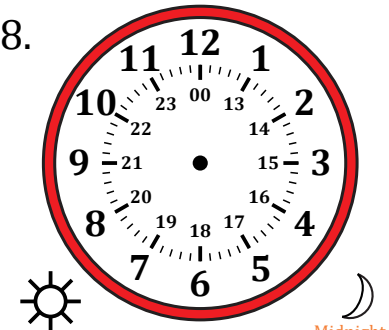

12:14:13

9. 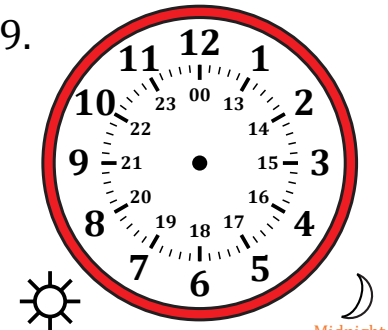

17:28:36

10. 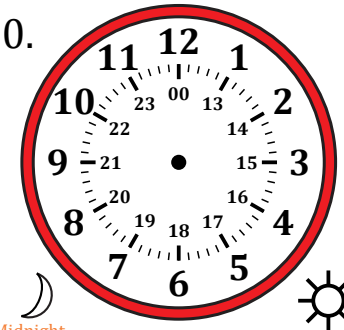

11:54:25

11. 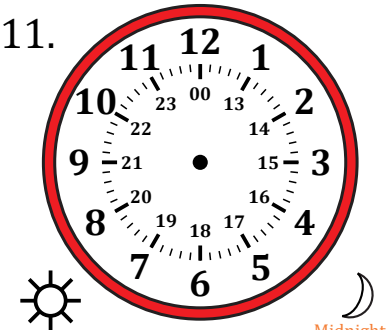

22:08:52

12. 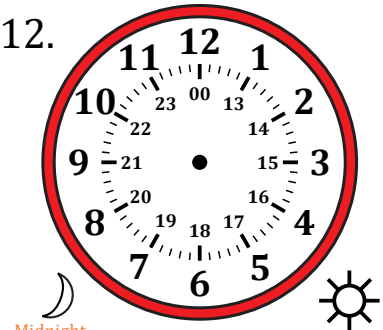

09:43:21

Sketching Time on Analog Clocks (G) Answers

Name: _____ Date: _____

Sketch each time on the clock face above it.

1.
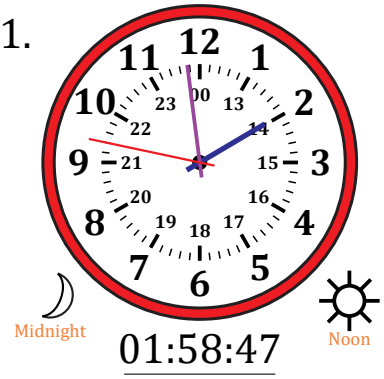

01:58:47

2.
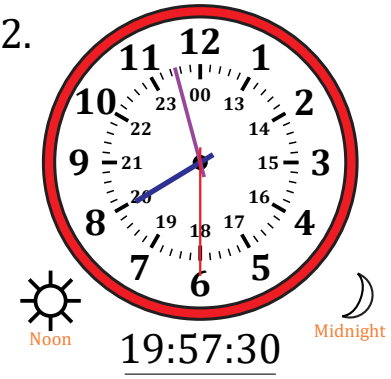

19:57:30

3.
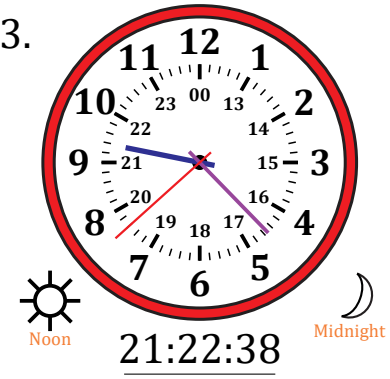

21:22:38

4.
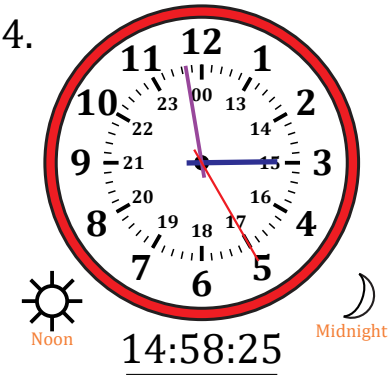

14:58:25

5.
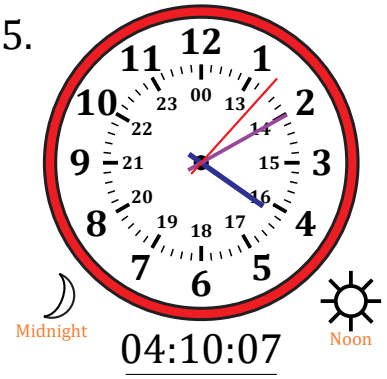

04:10:07

6.
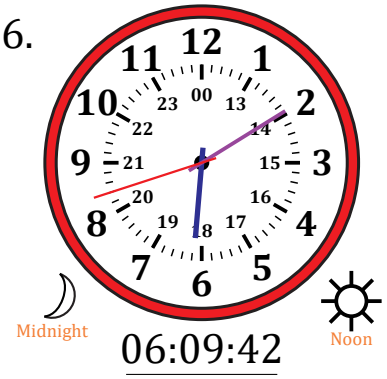

06:09:42

7.
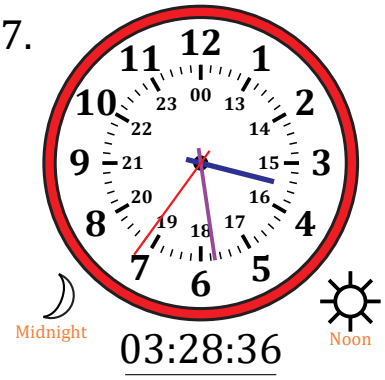

03:28:36

8.
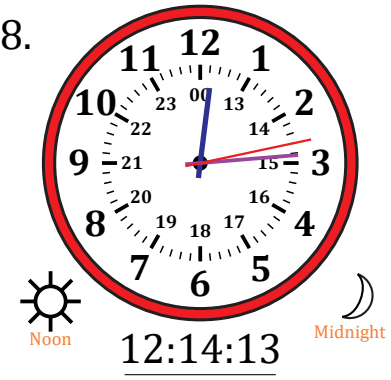

12:14:13

9.
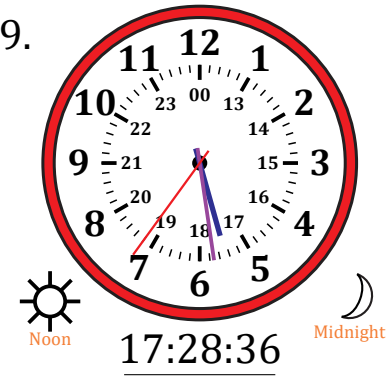

17:28:36

10.
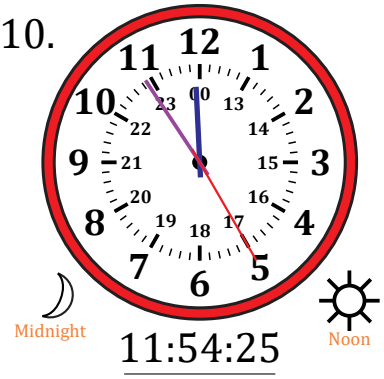

11:54:25

11.
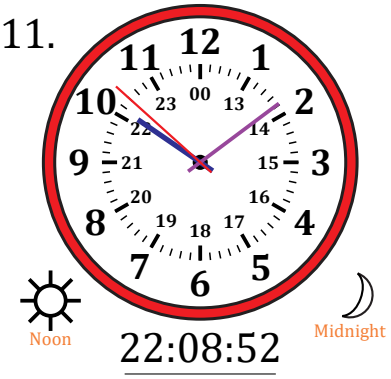

22:08:52

12.
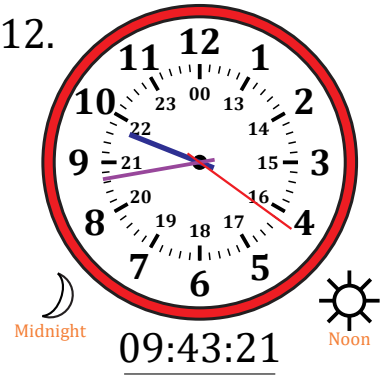

09:43:21