Sketching Time on Analog Clocks (A)

Name: _____ Date: _____

Sketch each time on the clock face above it.

1. 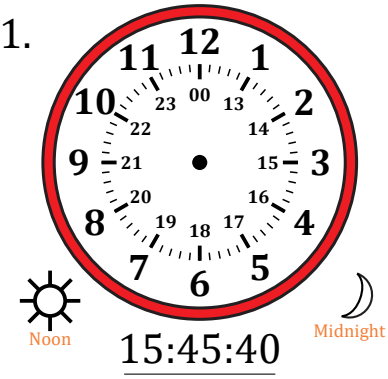

15:45:40

2. 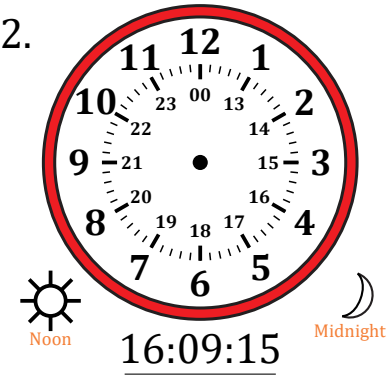

16:09:15

3. 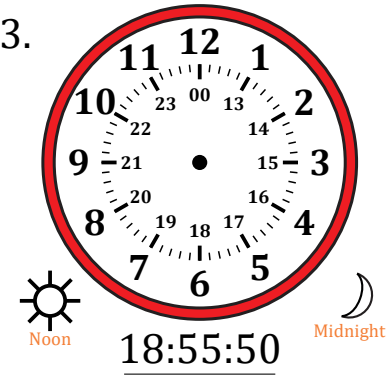

18:55:50

4. 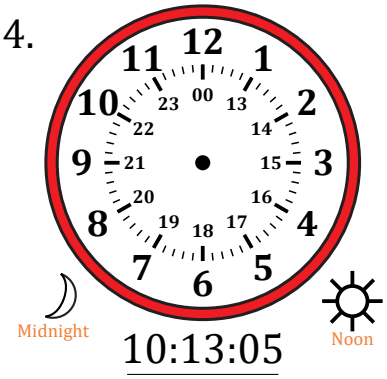

10:13:05

5. 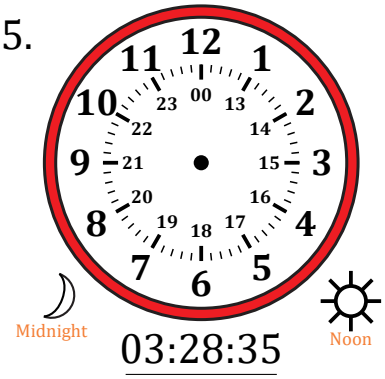

03:28:35

6. 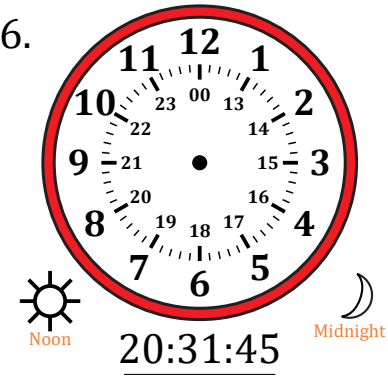

20:31:45

7. 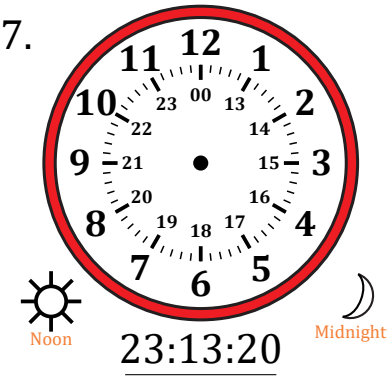

23:13:20

8. 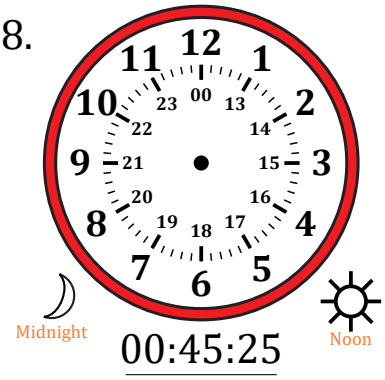

00:45:25

9. 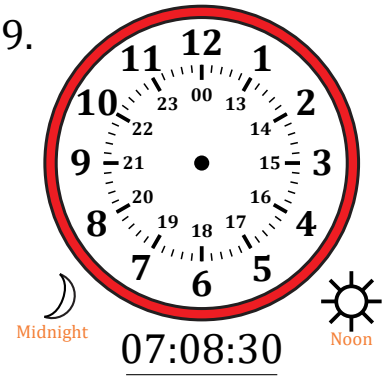

07:08:30

10. 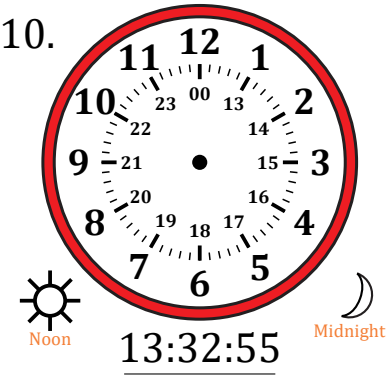

13:32:55

11. 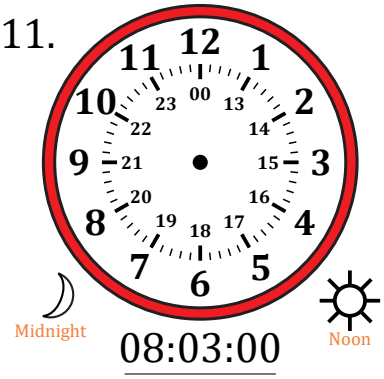

08:03:00

12. 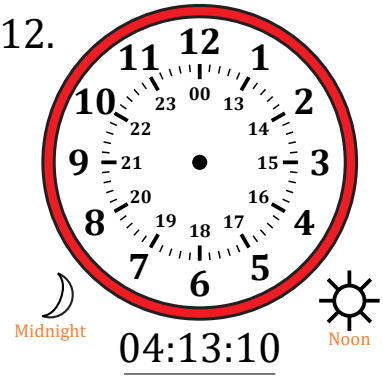

04:13:10

Sketching Time on Analog Clocks (A) Answers

Name: _____ Date: _____

Sketch each time on the clock face above it.

1.
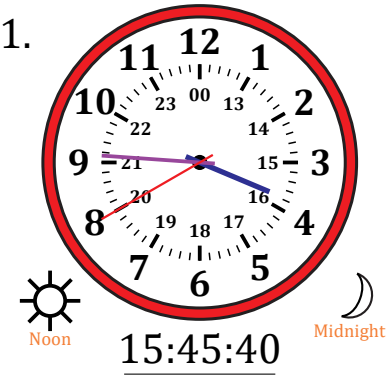

15:45:40

2.
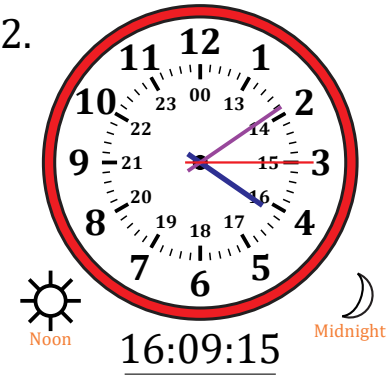

16:09:15

3.
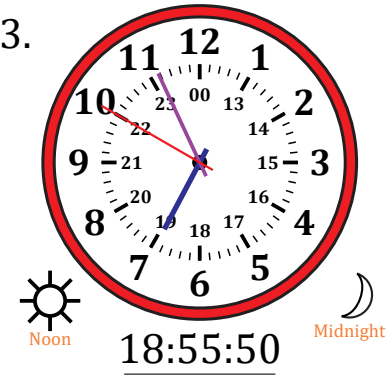

18:55:50

4.
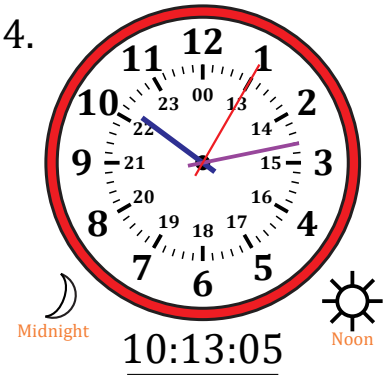

10:13:05

5.
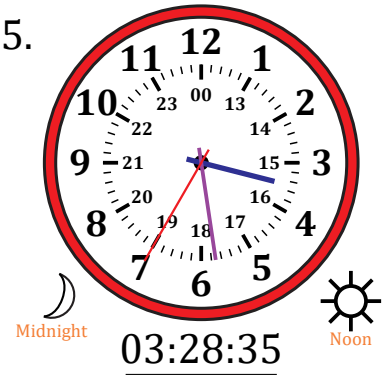

03:28:35

6.
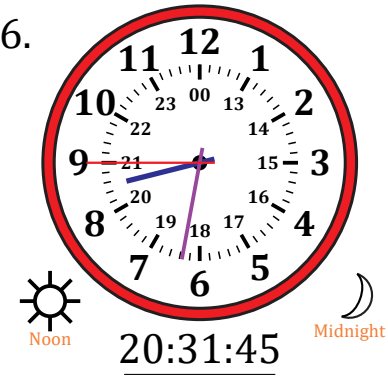

20:31:45

7.
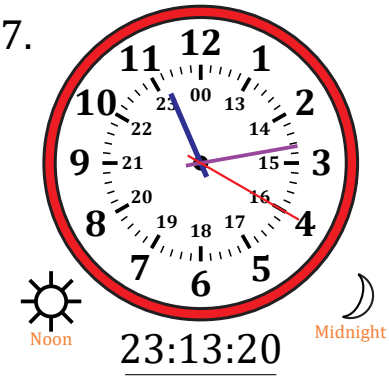

23:13:20

8.
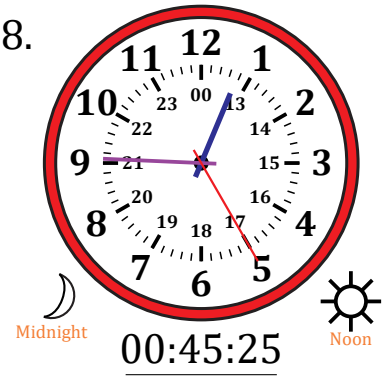

00:45:25

9.
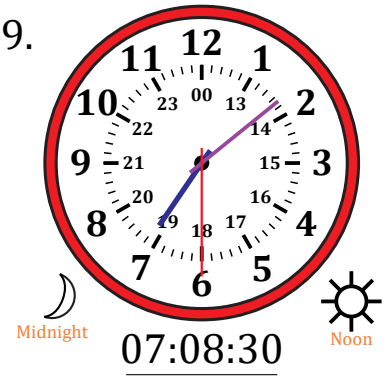

07:08:30

10.
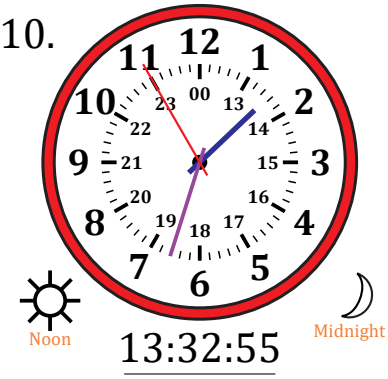

13:32:55

11.
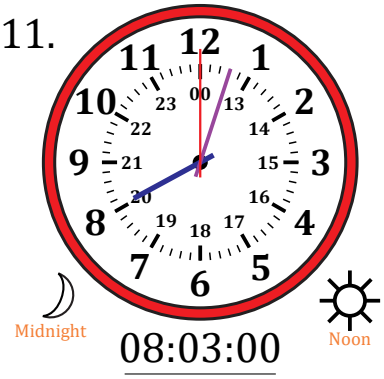

08:03:00

12.
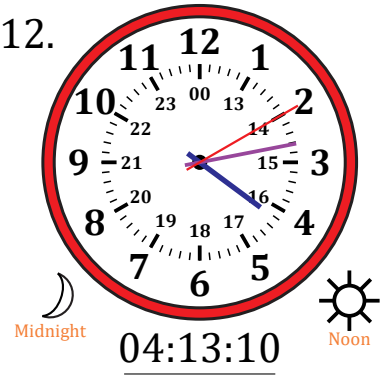

04:13:10

Sketching Time on Analog Clocks (B)

Name: _____ Date: _____

Sketch each time on the clock face above it.

1. 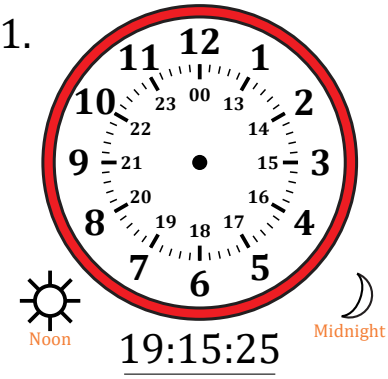

19:15:25

2. 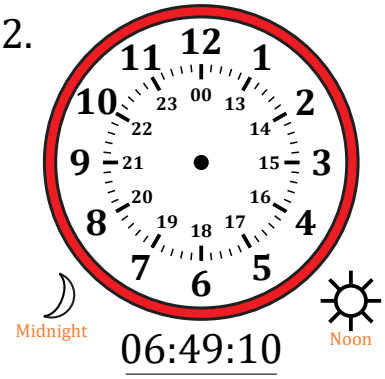

06:49:10

3. 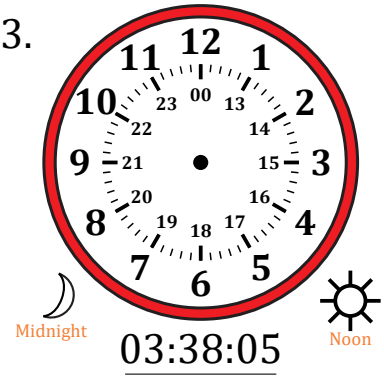

03:38:05

4. 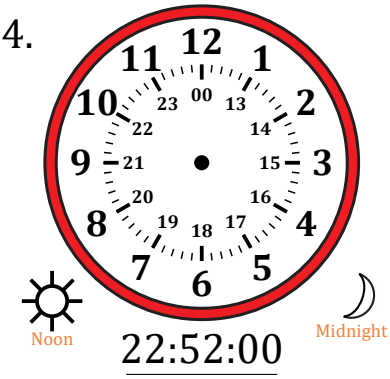

22:52:00

5. 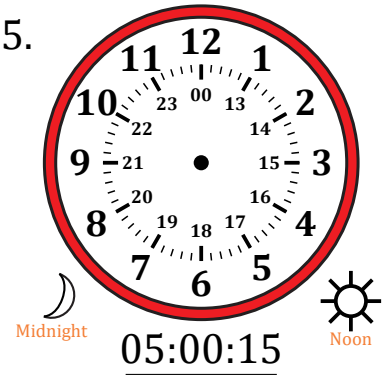

05:00:15

6. 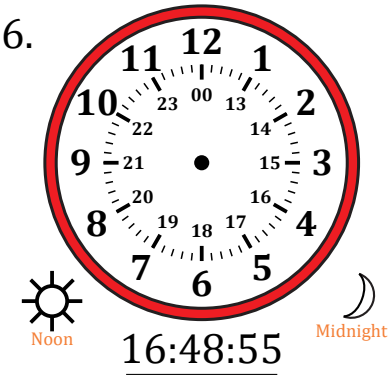

16:48:55

7. 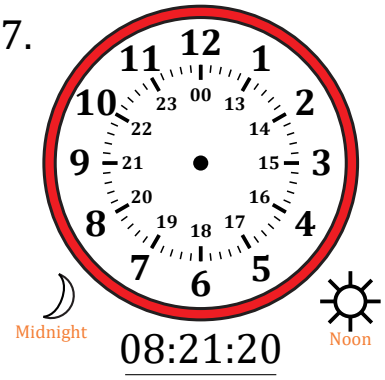

08:21:20

8. 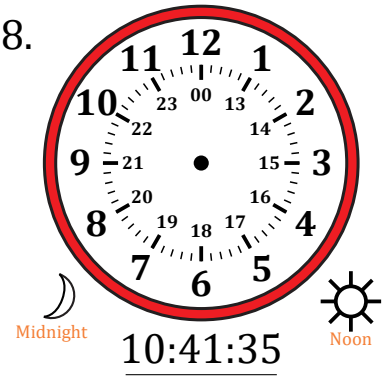

10:41:35

9. 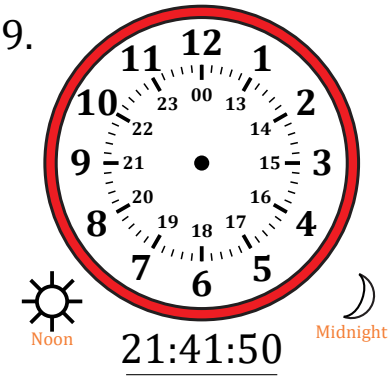

21:41:50

10. 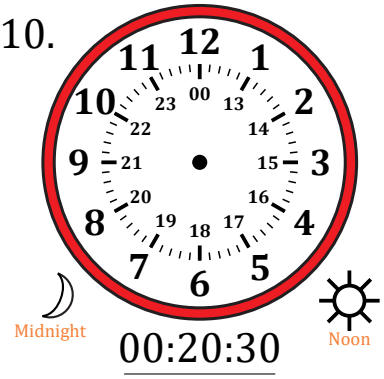

00:20:30

11. 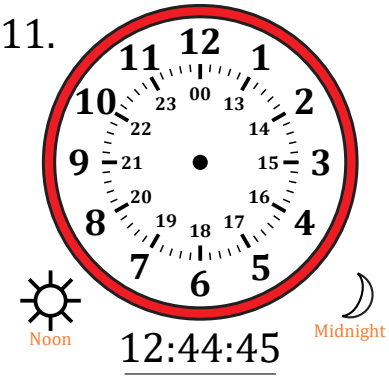

12:44:45

12. 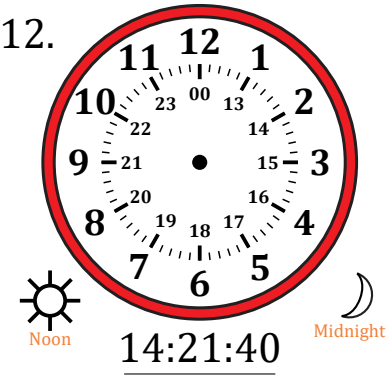

14:21:40

Sketching Time on Analog Clocks (B) Answers

Name: _____ Date: _____

Sketch each time on the clock face above it.

1. 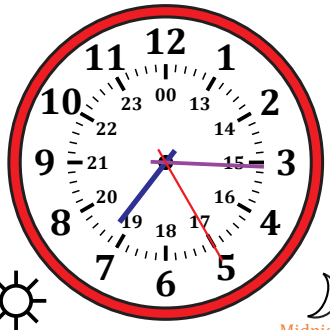

19:15:25

2. 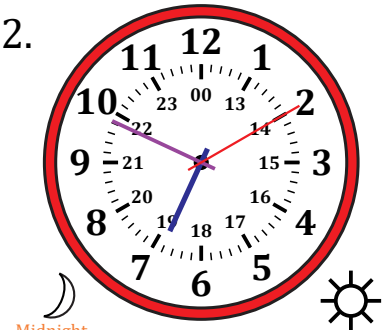

06:49:10

3. 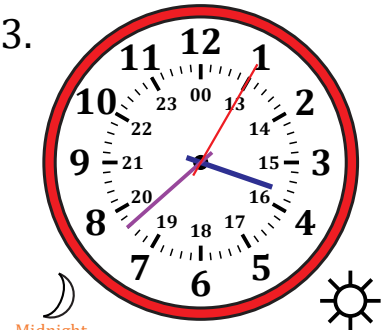

03:38:05

4. 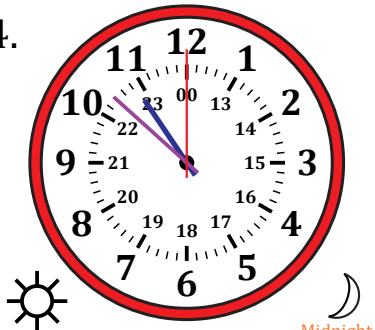

22:52:00

5. 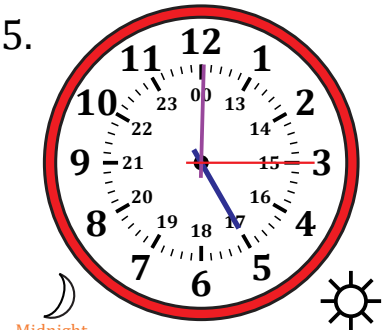

05:00:15

6. 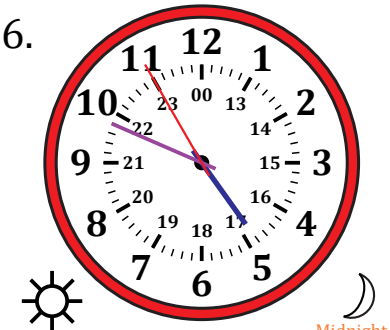

16:48:55

7. 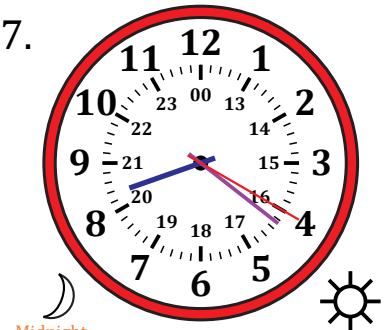

08:21:20

8. 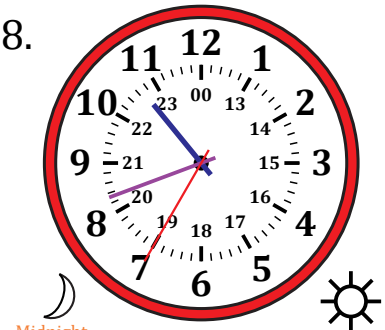

10:41:35

9. 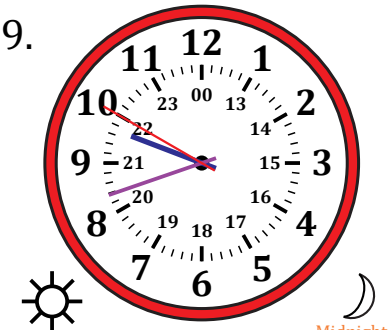

21:41:50

10. 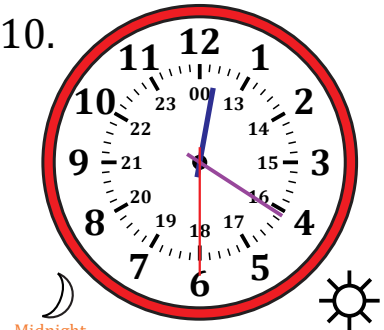

00:20:30

11. 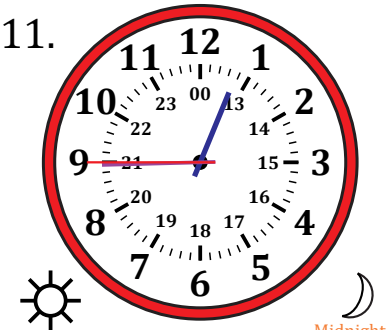

12:44:45

12. 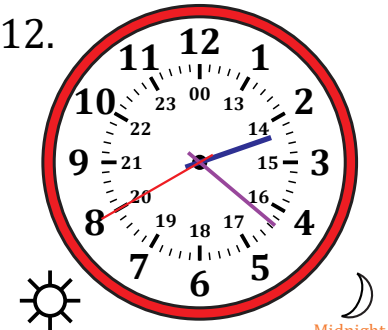

14:21:40

Sketching Time on Analog Clocks (C)

Name: _____ Date: _____

Sketch each time on the clock face above it.

1. 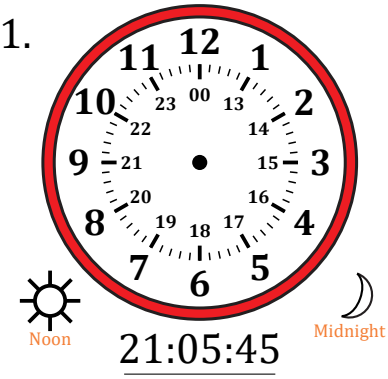

21:05:45

2. 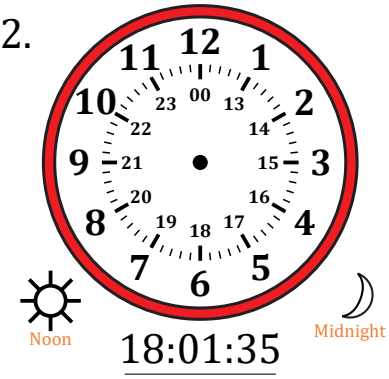

18:01:35

3. 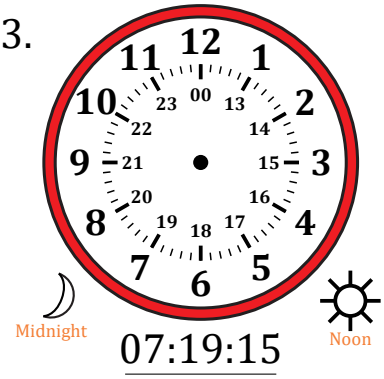

07:19:15

4. 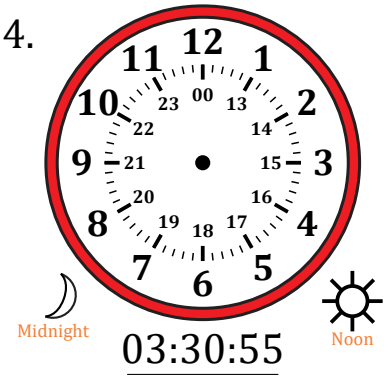

03:30:55

5. 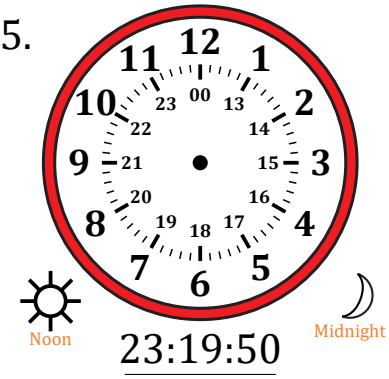

23:19:50

6. 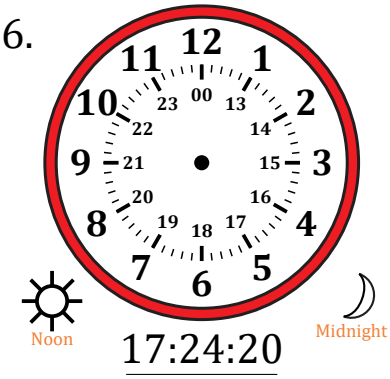

17:24:20

7. 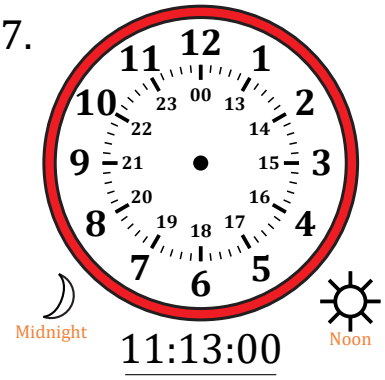

11:13:00

8. 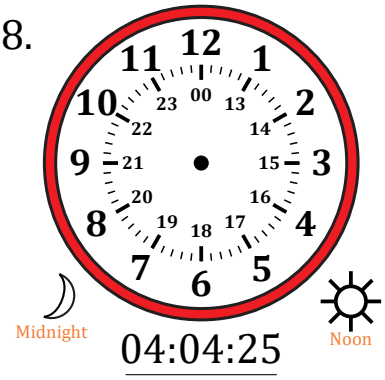

04:04:25

9. 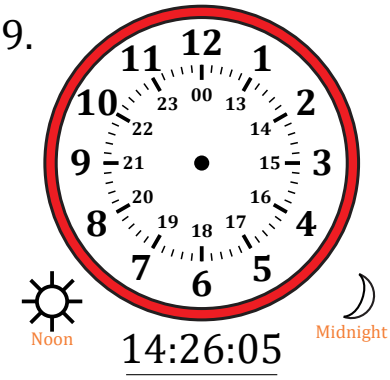

14:26:05

10. 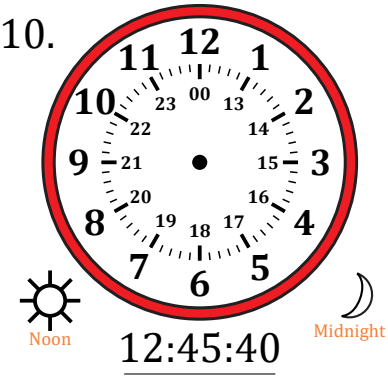

12:45:40

11. 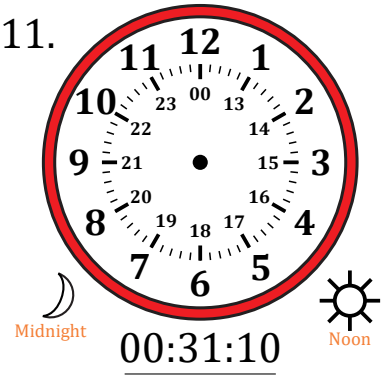

00:31:10

12. 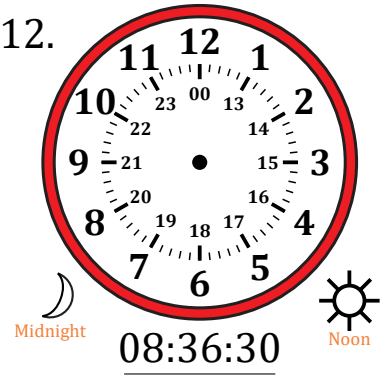

08:36:30

Sketching Time on Analog Clocks (C) Answers

Name: _____ Date: _____

Sketch each time on the clock face above it.

1. 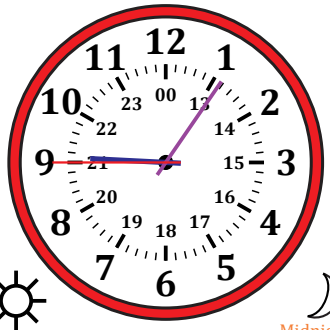

21:05:45

2. 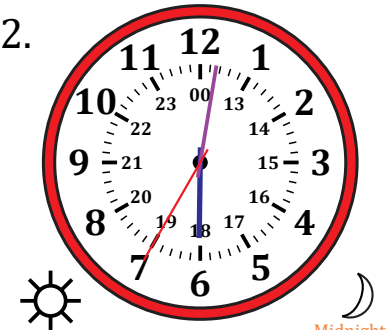

18:01:35

3. 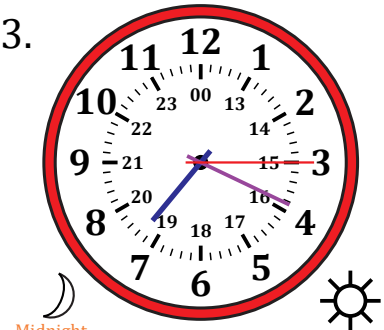

07:19:15

4. 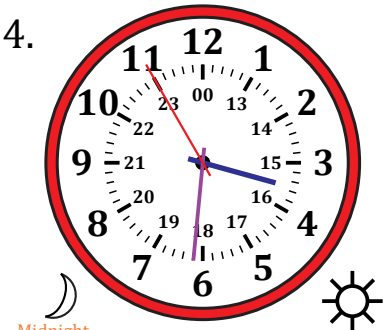

03:30:55

5. 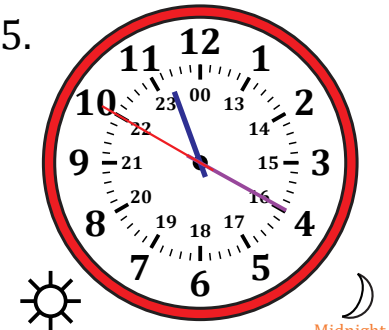

23:19:50

6. 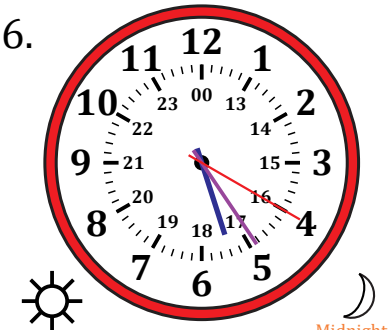

17:24:20

7. 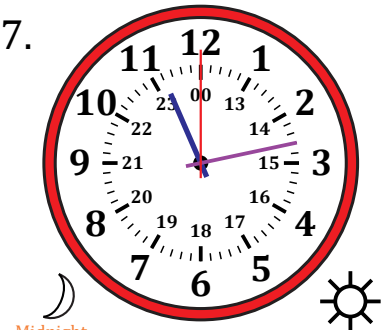

11:13:00

8. 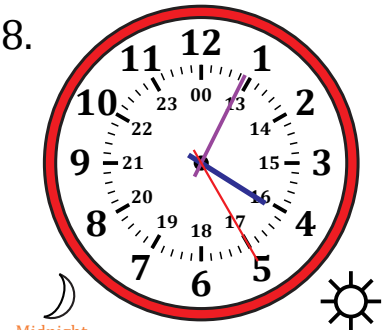

04:04:25

9. 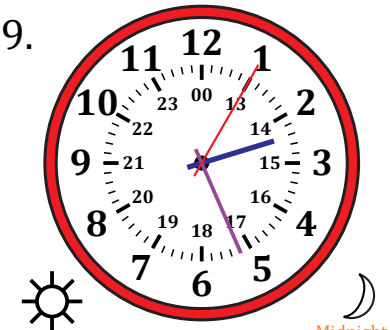

14:26:05

10. 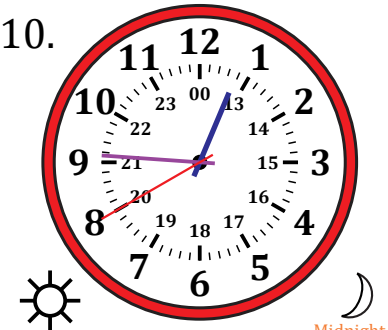

12:45:40

11. 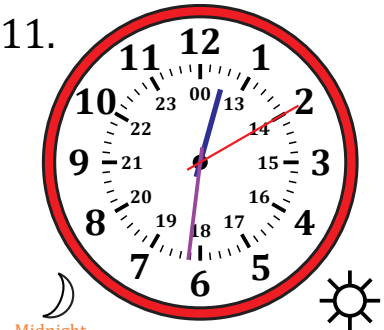

00:31:10

12. 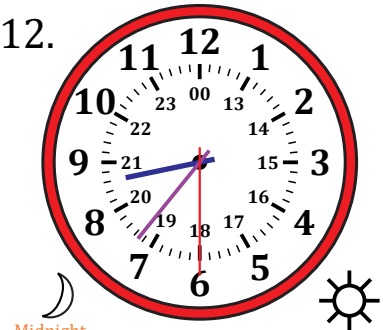

08:36:30

Sketching Time on Analog Clocks (D)

Name: _____ Date: _____

Sketch each time on the clock face above it.

1. 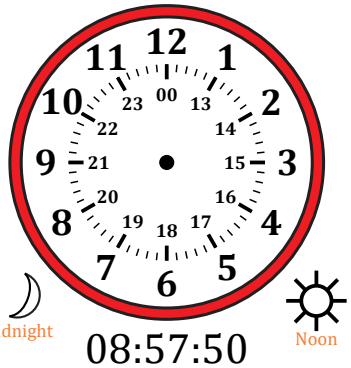

08:57:50

2. 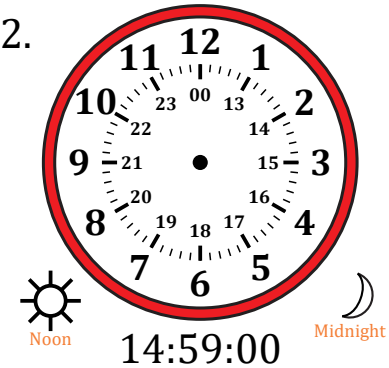

14:59:00

3. 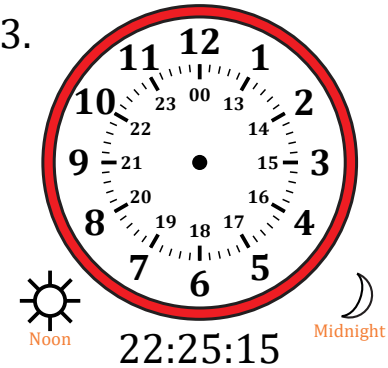

22:25:15

4. 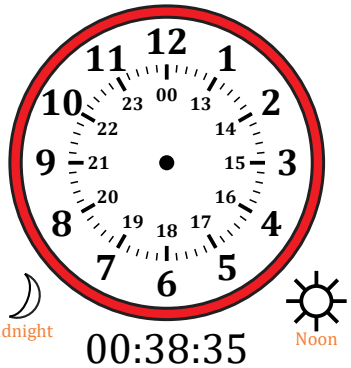

00:38:35

5. 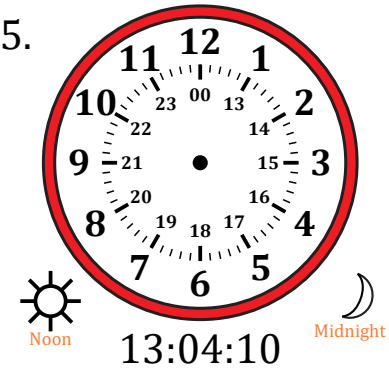

13:04:10

6. 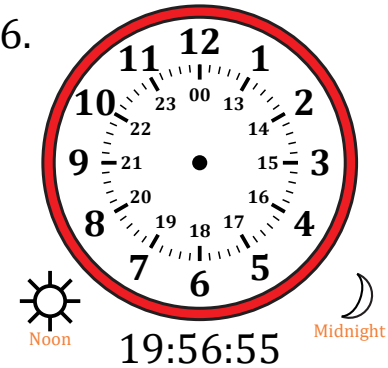

19:56:55

7. 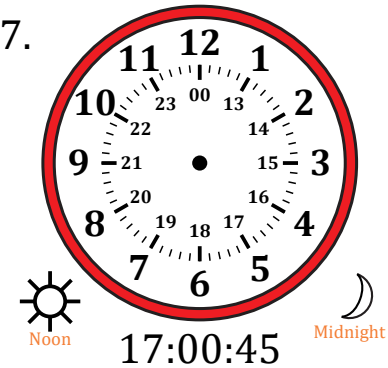

17:00:45

8. 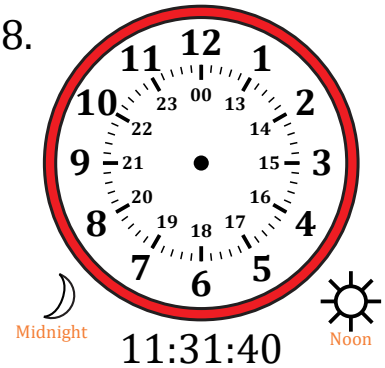

11:31:40

9. 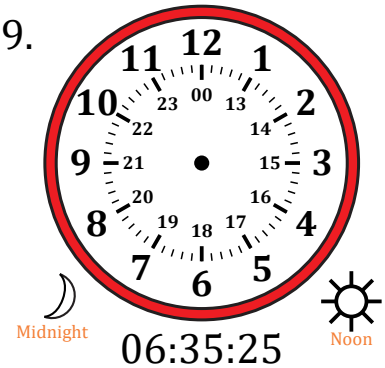

06:35:25

10. 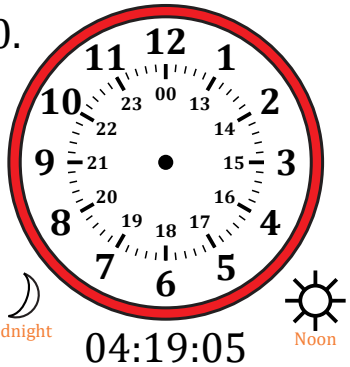

04:19:05

11. 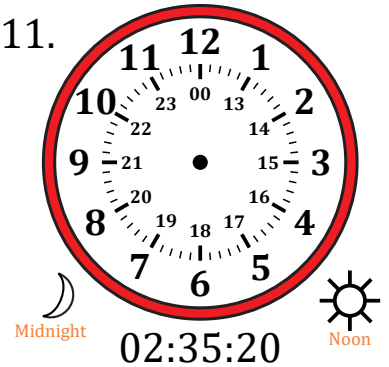

02:35:20

12. 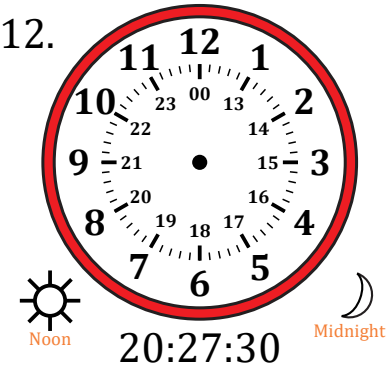

20:27:30

Sketching Time on Analog Clocks (D) Answers

Name: _____ Date: _____

Sketch each time on the clock face above it.

1. 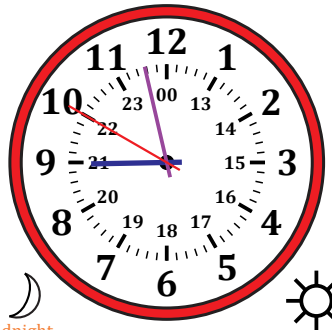

08:57:50

2. 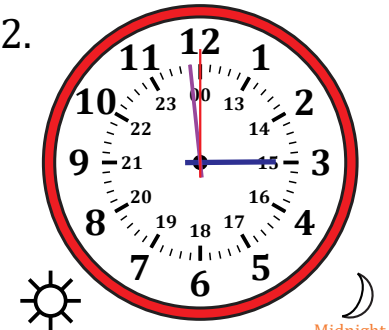

14:59:00

3. 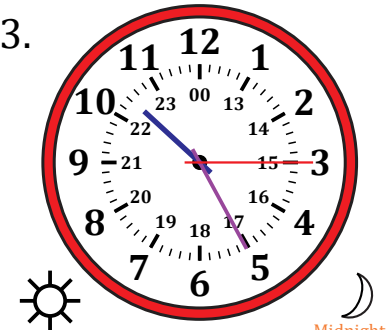

22:25:15

4. 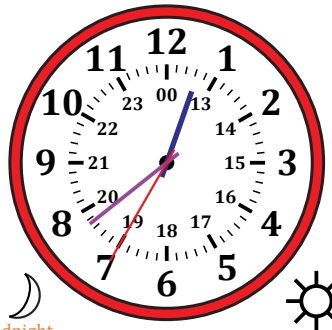

00:38:35

5. 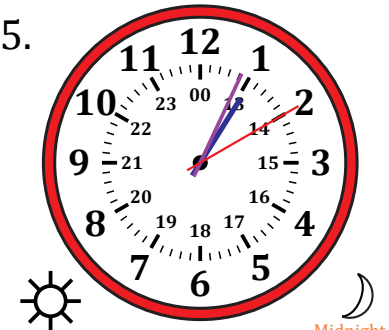

13:04:10

6. 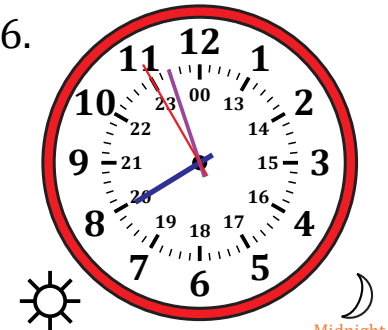

19:56:55

7. 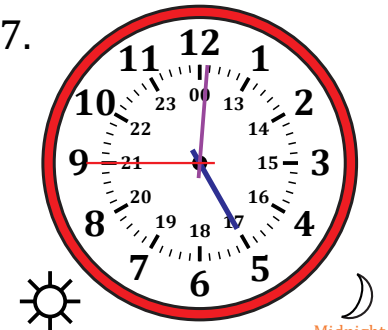

17:00:45

8. 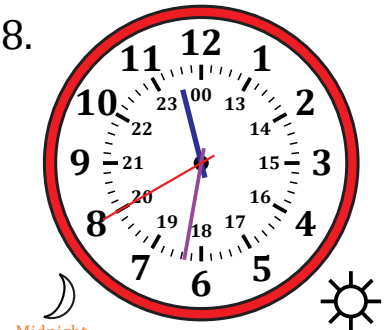

11:31:40

9. 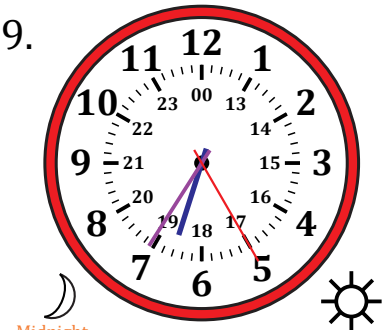

06:35:25

10. 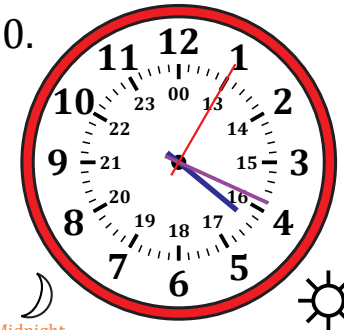

04:19:05

11. 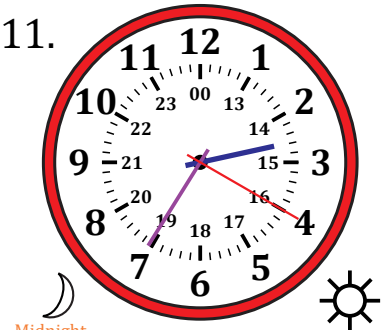

02:35:20

12. 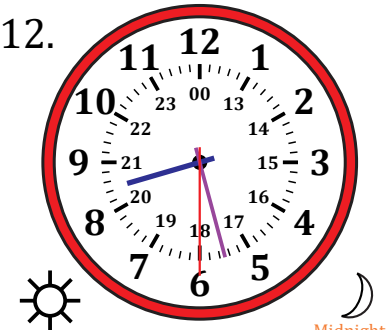

20:27:30

Sketching Time on Analog Clocks (E)

Name: _____ Date: _____

Sketch each time on the clock face above it.

1. 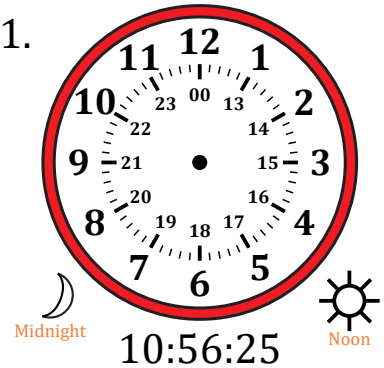

10:56:25

2. 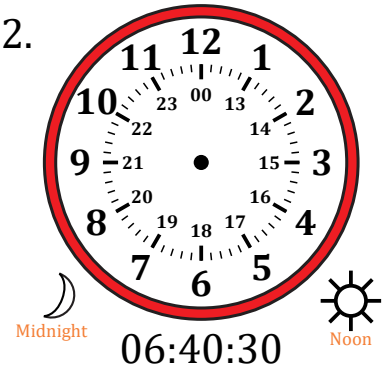

06:40:30

3. 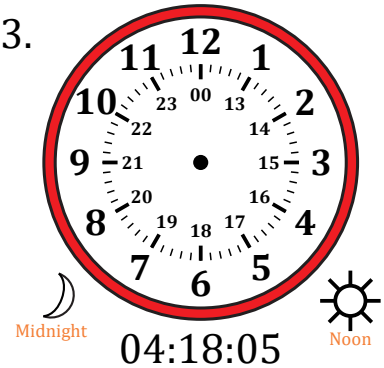

04:18:05

4. 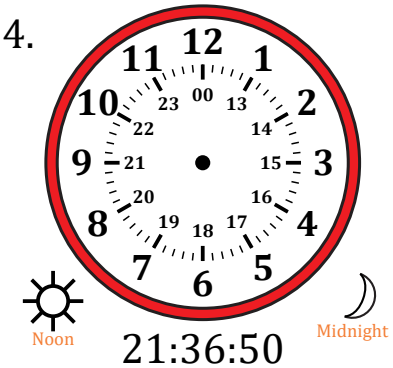

21:36:50

5. 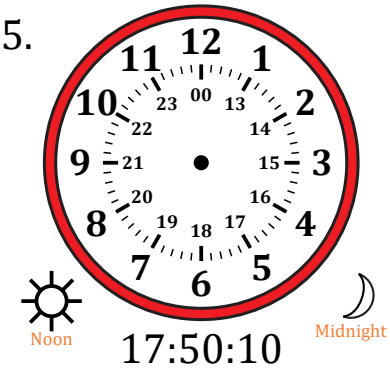

17:50:10

6. 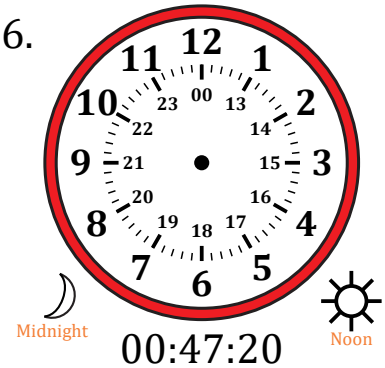

00:47:20

7. 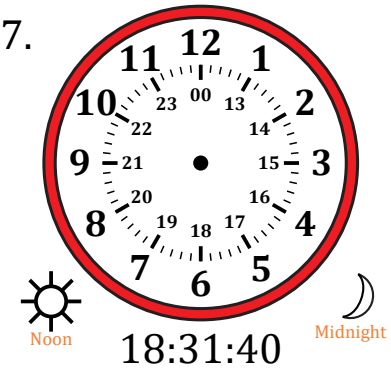

18:31:40

8. 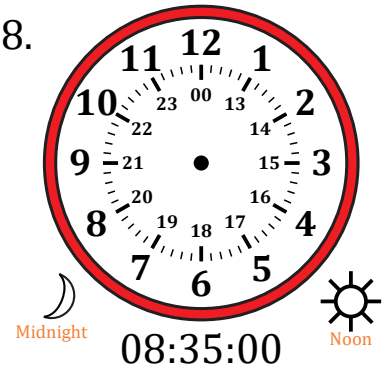

08:35:00

9. 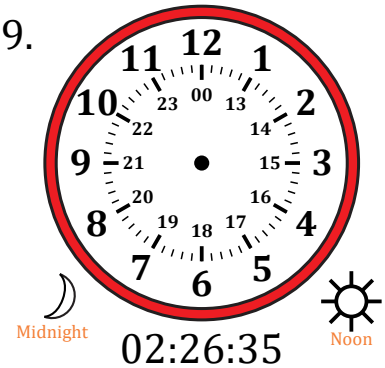

02:26:35

10. 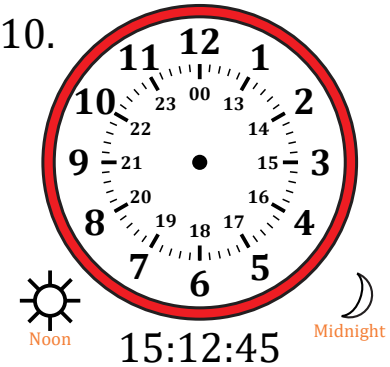

15:12:45

11. 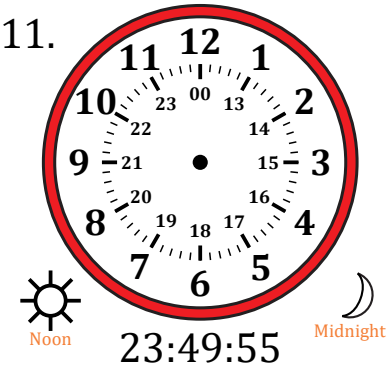

23:49:55

12. 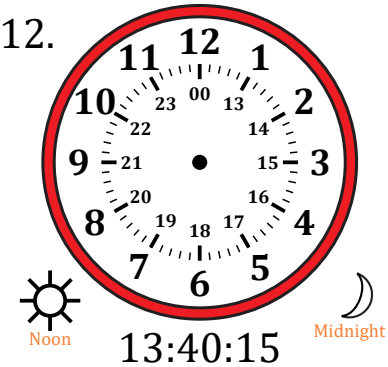

13:40:15

Sketching Time on Analog Clocks (E) Answers

Name: _____ Date: _____

Sketch each time on the clock face above it.

1.
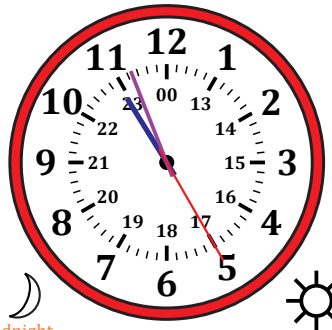

10:56:25

2.
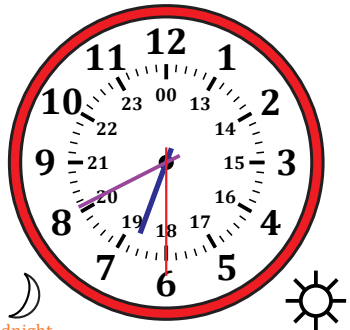

06:40:30

3.
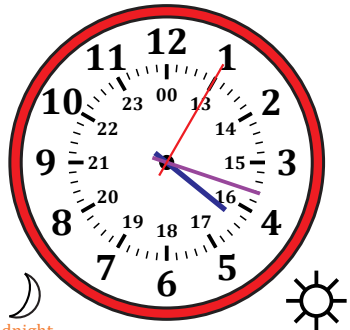

04:18:05

4.
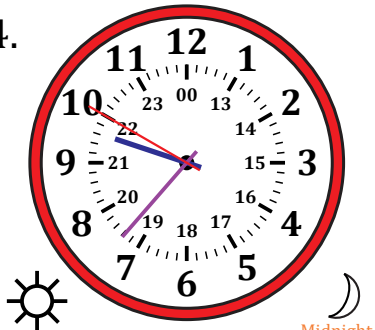

21:36:50

5.
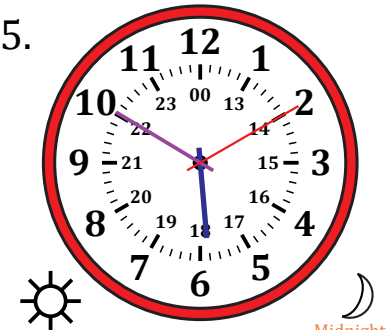

17:50:10

6.
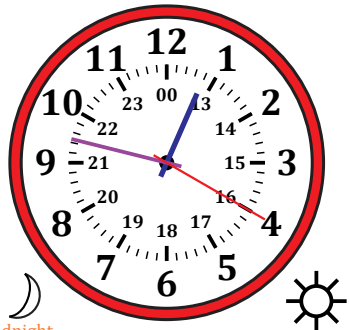

00:47:20

7.
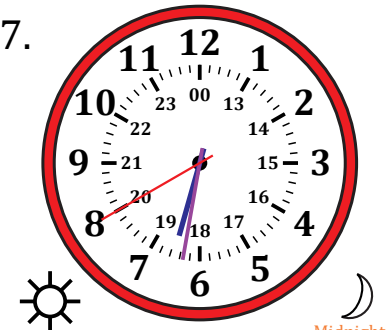

18:31:40

8.
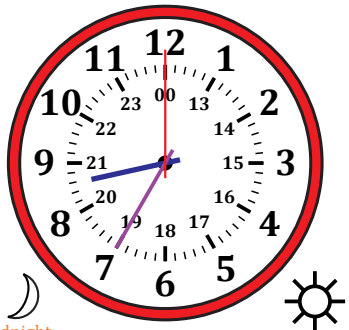

08:35:00

9.
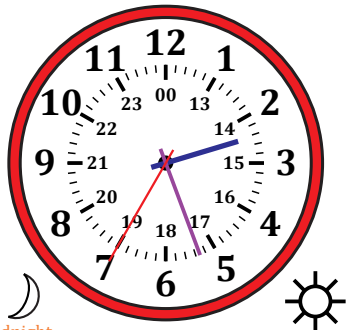

02:26:35

10.
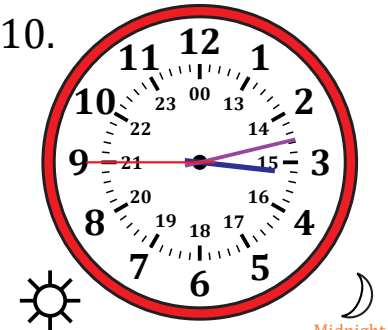

15:12:45

11.
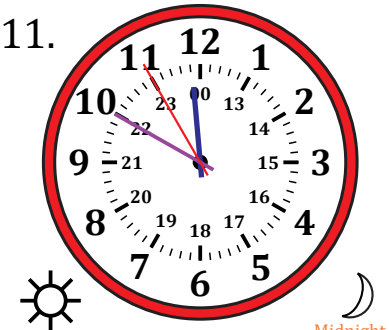

23:49:55

12.
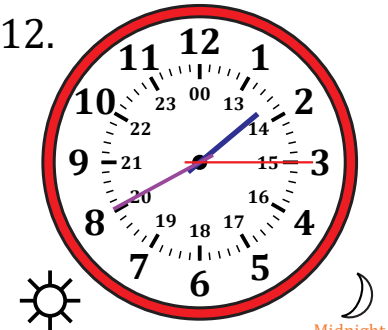

13:40:15

Sketching Time on Analog Clocks (F)

Name: _____ Date: _____

Sketch each time on the clock face above it.

1. 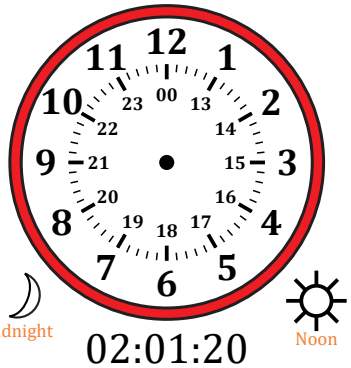

02:01:20

2. 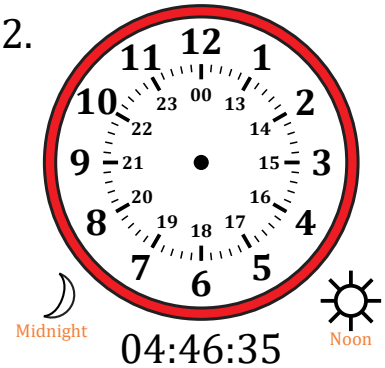

04:46:35

3. 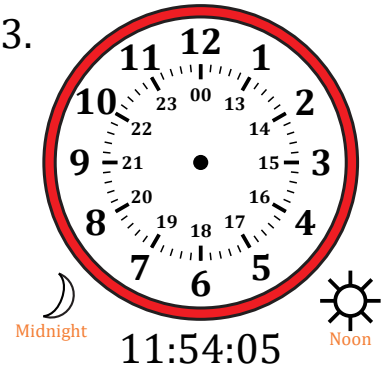

11:54:05

4. 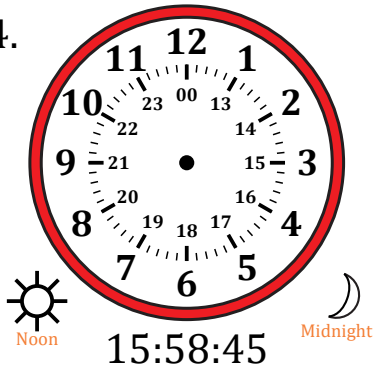

15:58:45

5. 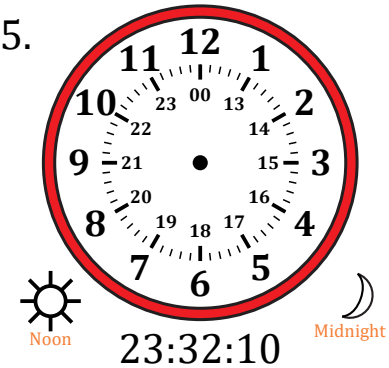

23:32:10

6. 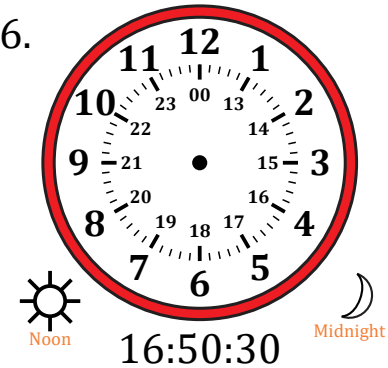

16:50:30

7. 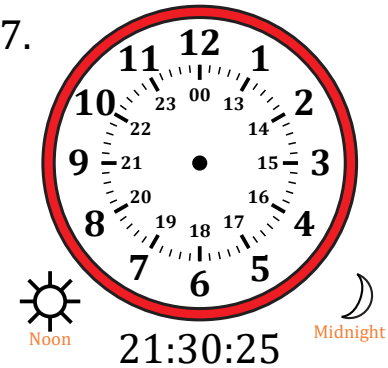

21:30:25

8. 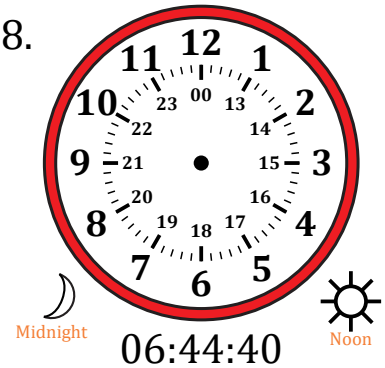

06:44:40

9. 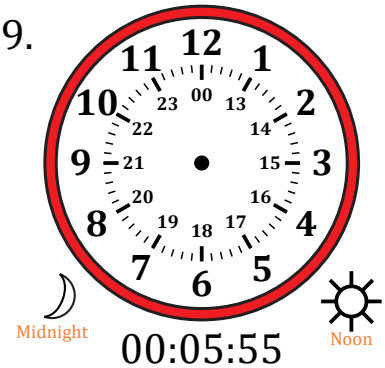

00:05:55

10. 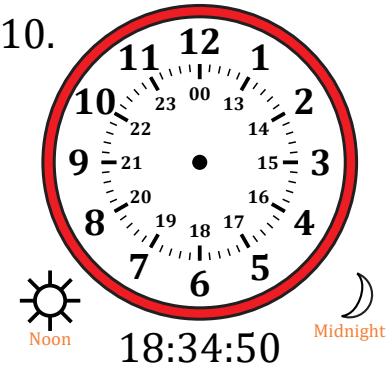

18:34:50

11. 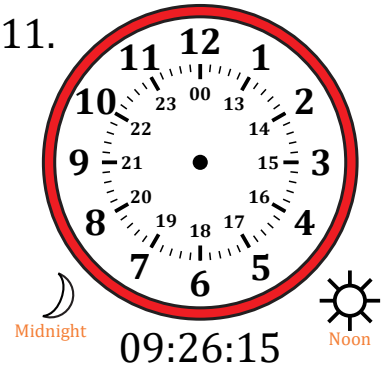

09:26:15

12. 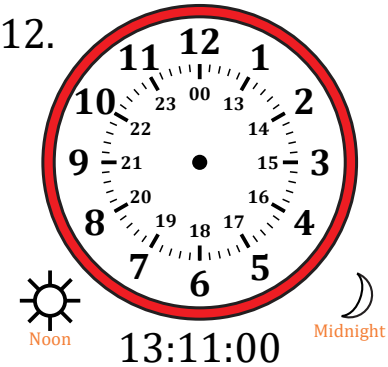

13:11:00

Sketching Time on Analog Clocks (F) Answers

Name: _____ Date: _____

Sketch each time on the clock face above it.

1.
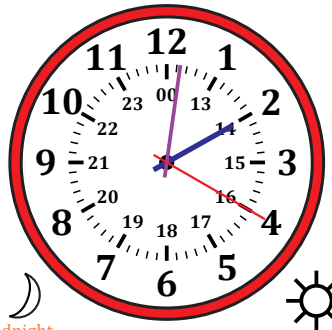

02:01:20

2.
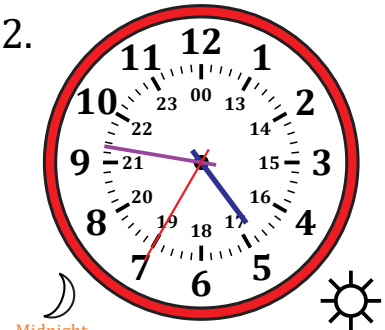

04:46:35

3.
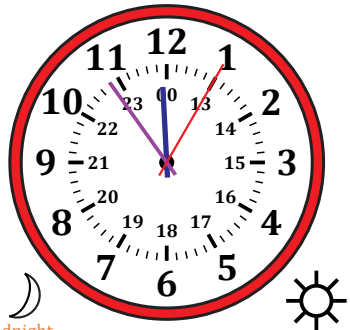

11:54:05

4.
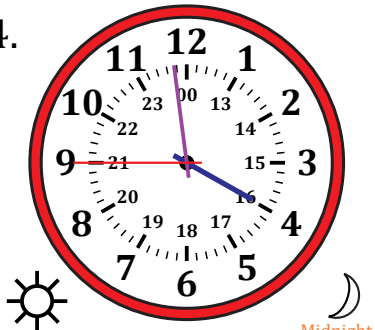

15:58:45

5.
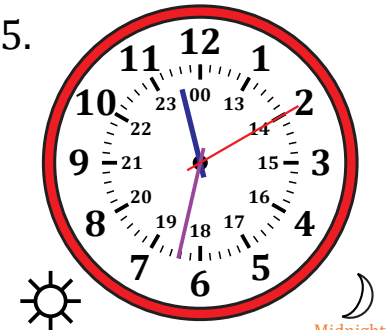

23:32:10

6.
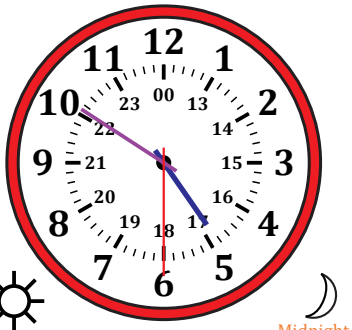

16:50:30

7.
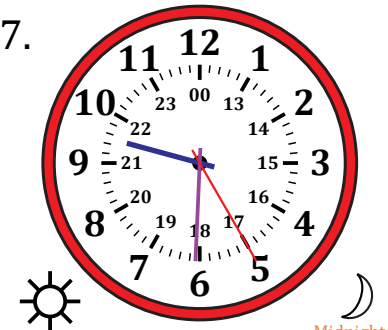

21:30:25

8.
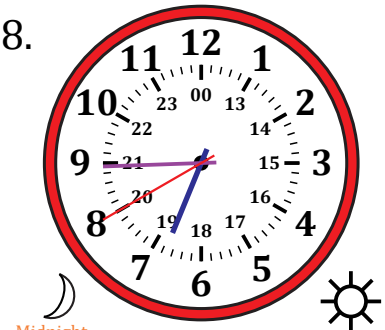

06:44:40

9.
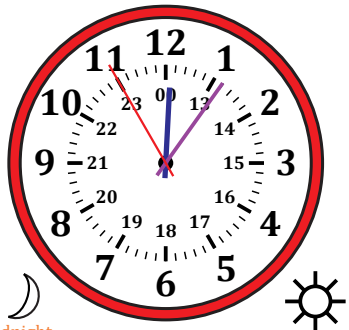

00:05:55

10.
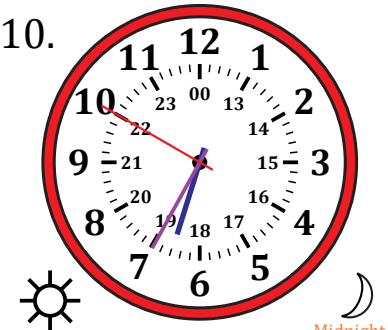

18:34:50

11.
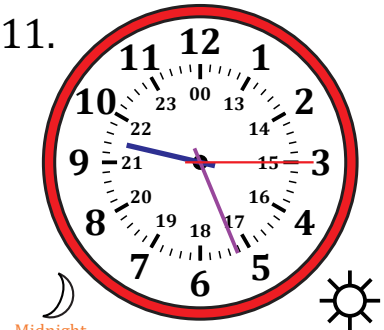

09:26:15

12.
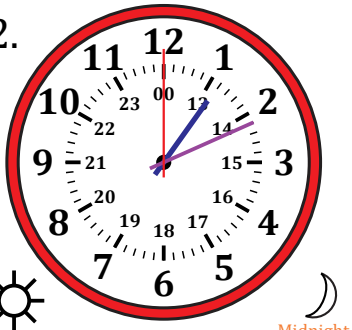

13:11:00

Sketching Time on Analog Clocks (G)

Name: _____ Date: _____

Sketch each time on the clock face above it.

1. 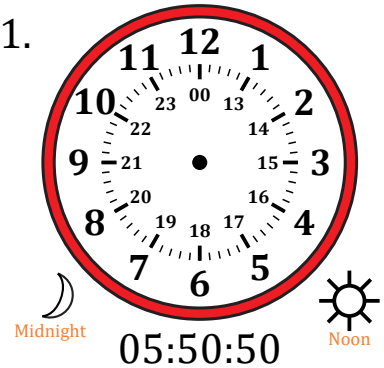

05:50:50

2. 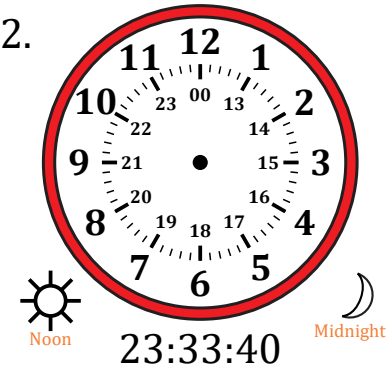

23:33:40

3. 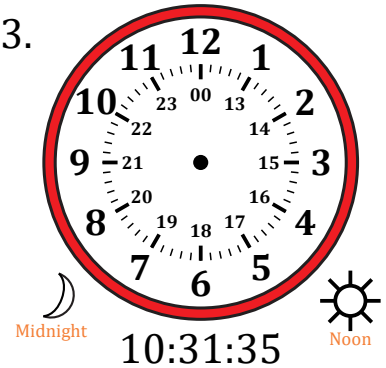

10:31:35

4. 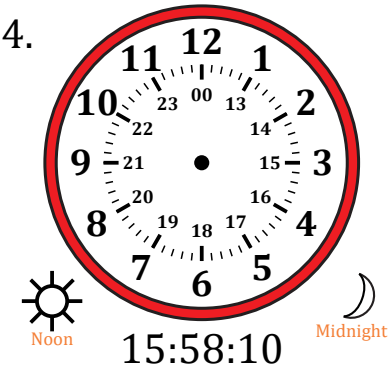

15:58:10

5. 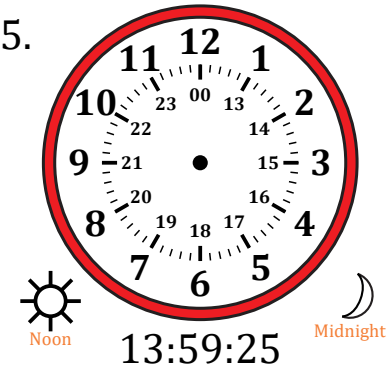

13:59:25

6. 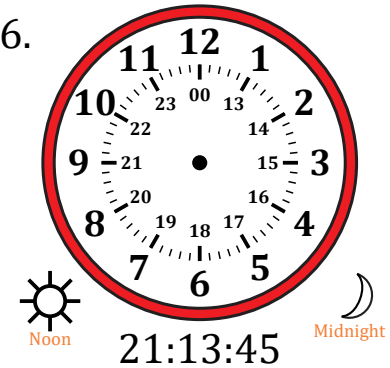

21:13:45

7. 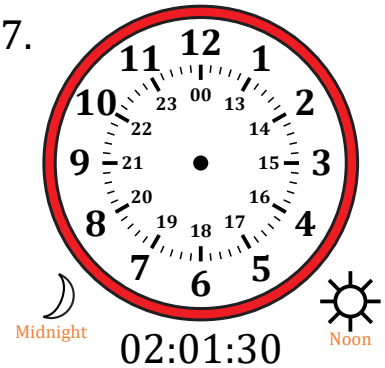

02:01:30

8. 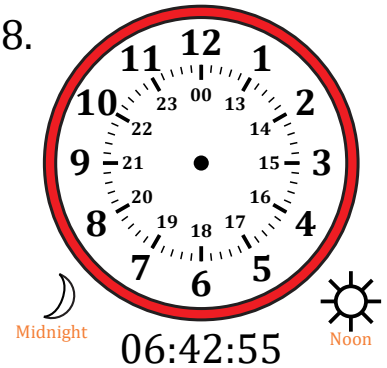

06:42:55

9. 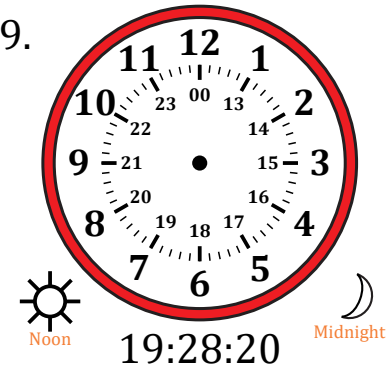

19:28:20

10. 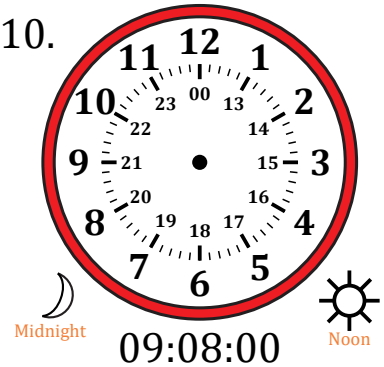

09:08:00

11. 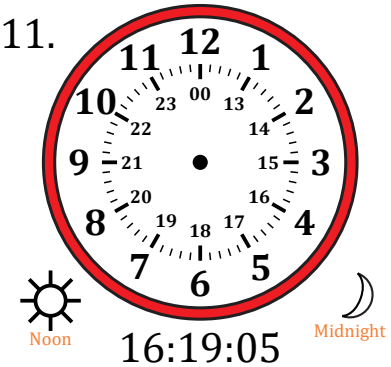

16:19:05

12. 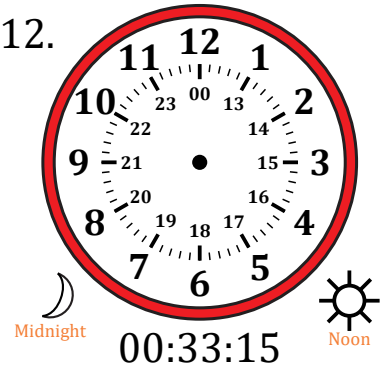

00:33:15

Sketching Time on Analog Clocks (G) Answers

Name: _____ Date: _____

Sketch each time on the clock face above it.

1.
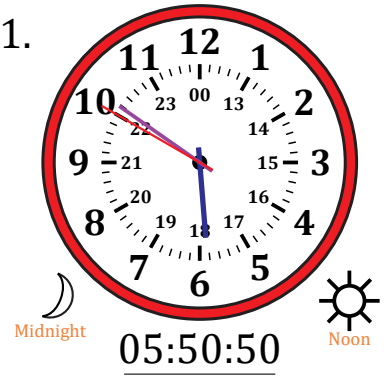

05:50:50

2.
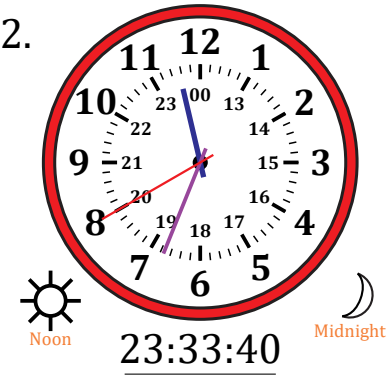

23:33:40

3.
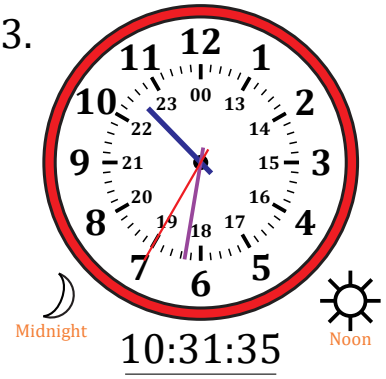

10:31:35

4.
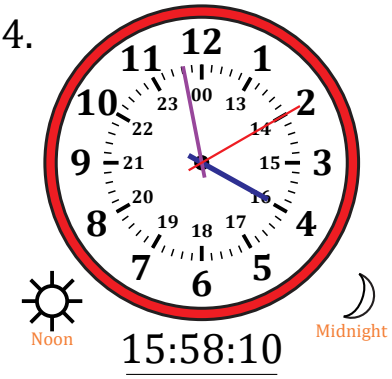

15:58:10

5.
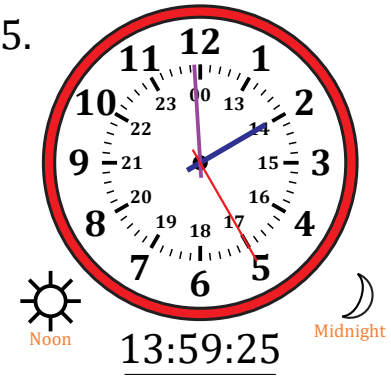

13:59:25

6.
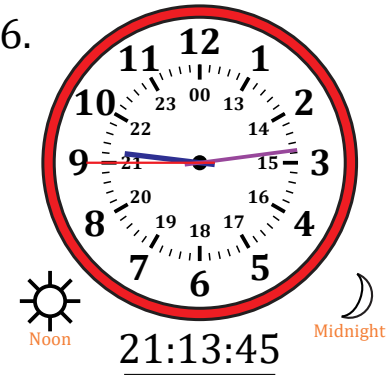

21:13:45

7.
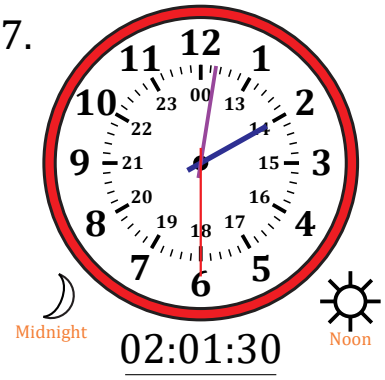

02:01:30

8.
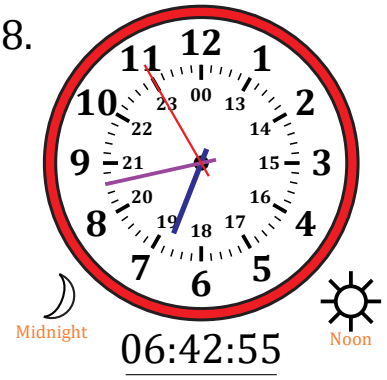

06:42:55

9.
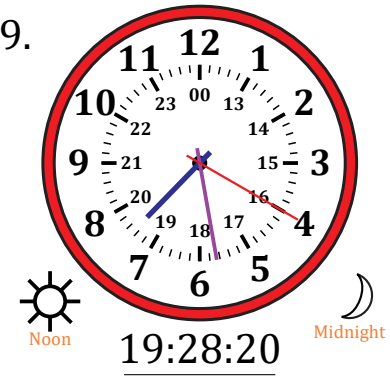

19:28:20

10.
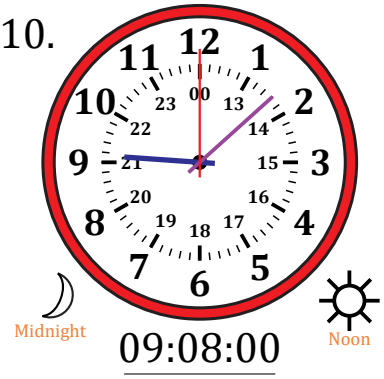

09:08:00

11.
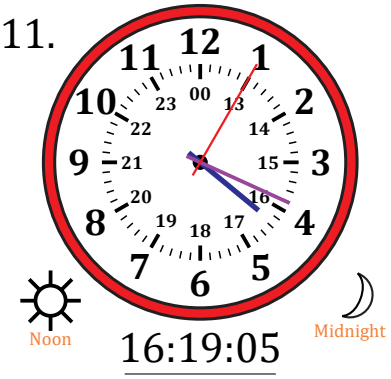

16:19:05

12.
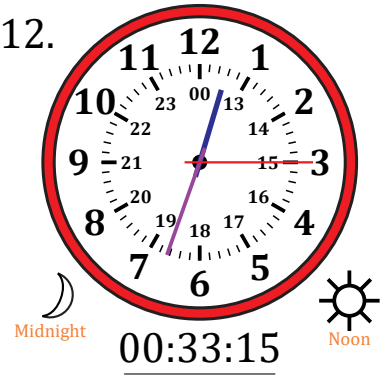

00:33:15

Sketching Time on Analog Clocks (H)

Name: _____ Date: _____

Sketch each time on the clock face above it.

1. 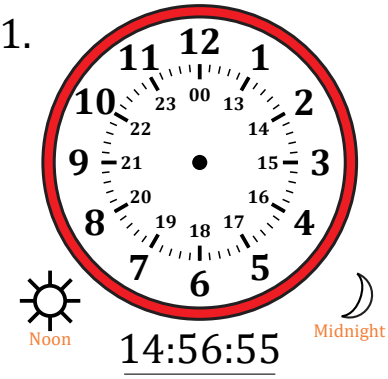

14:56:55

2. 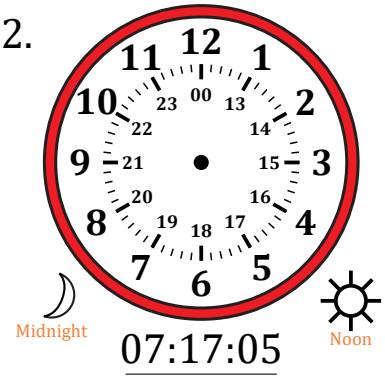

07:17:05

3. 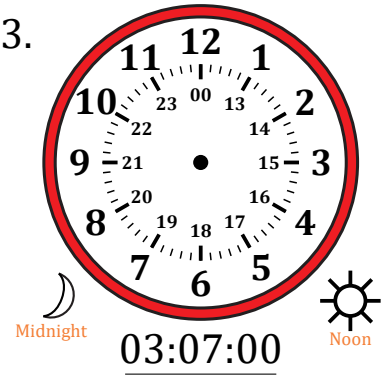

03:07:00

4. 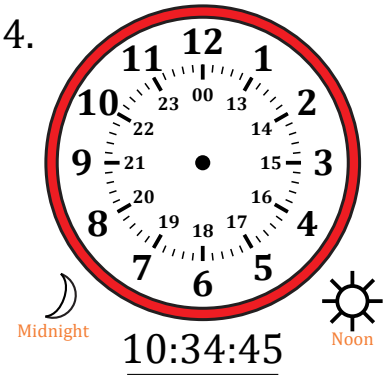

10:34:45

5. 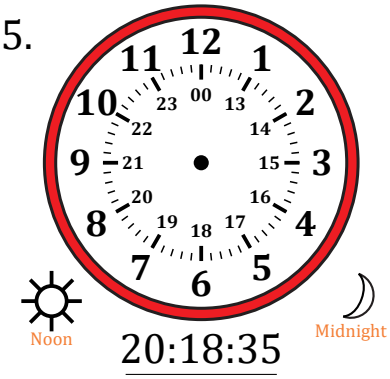

20:18:35

6. 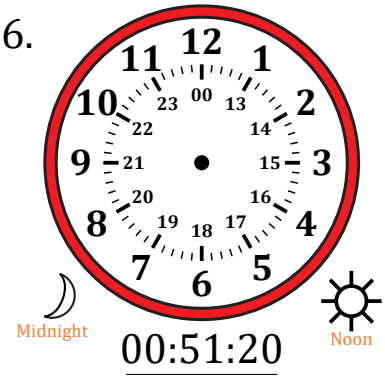

00:51:20

7. 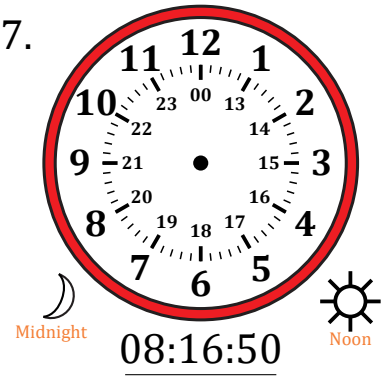

08:16:50

8. 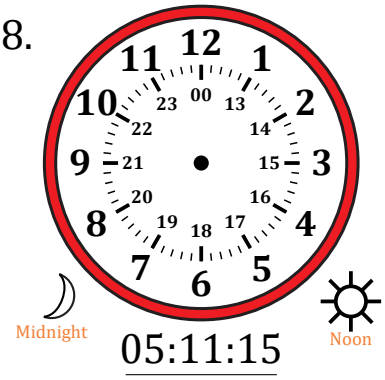

05:11:15

9. 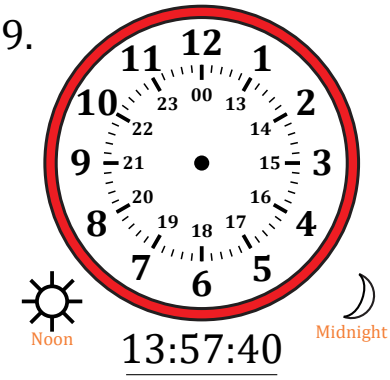

13:57:40

10. 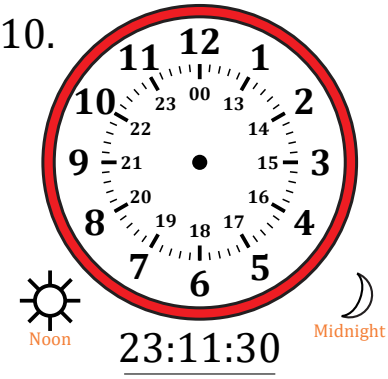

23:11:30

11. 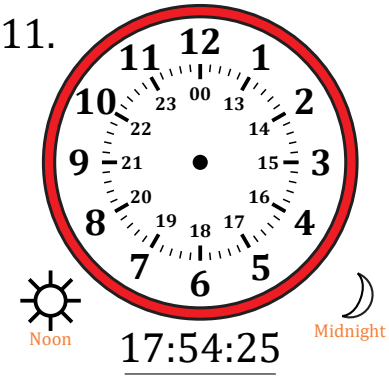

17:54:25

12. 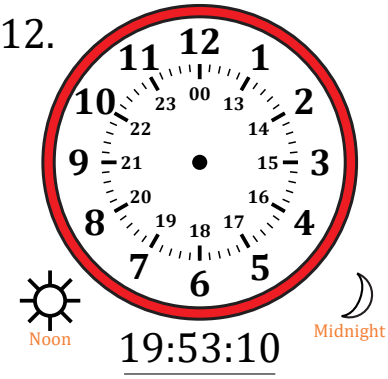

19:53:10

Sketching Time on Analog Clocks (H) Answers

Name: _____ Date: _____

Sketch each time on the clock face above it.

1.
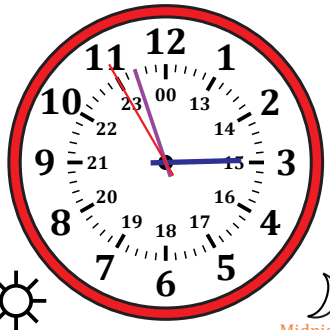

14:56:55

2.
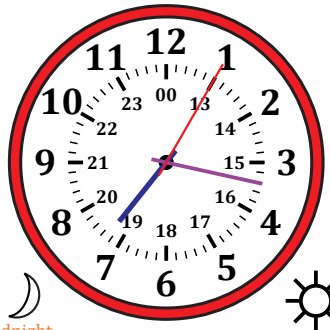

07:17:05

3.
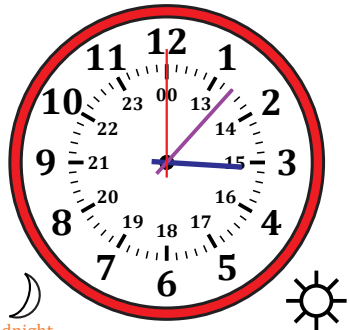

03:07:00

4.
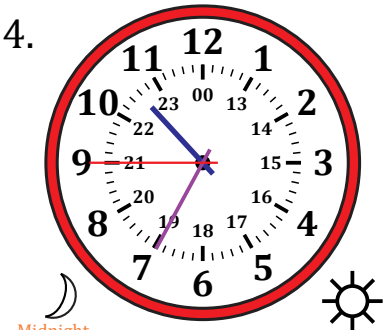

10:34:45

5.
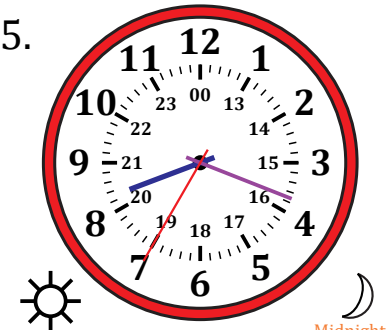

20:18:35

6.
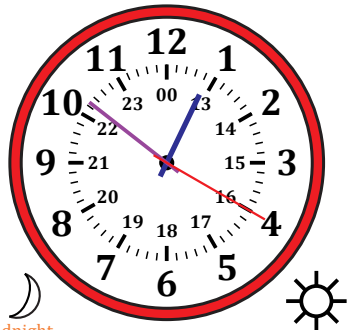

00:51:20

7.
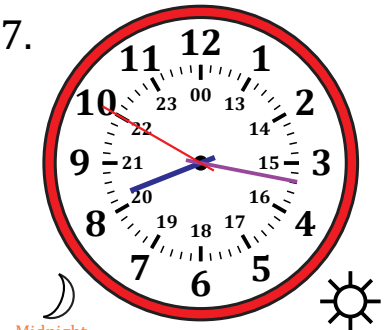

08:16:50

8.
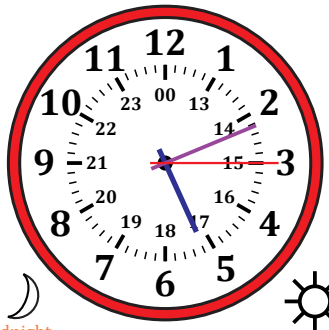

05:11:15

9.
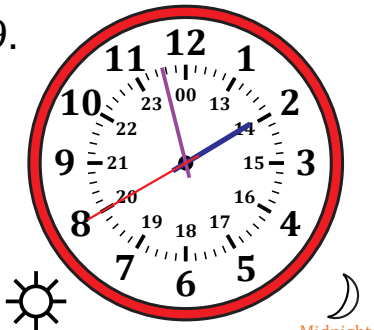

13:57:40

10.
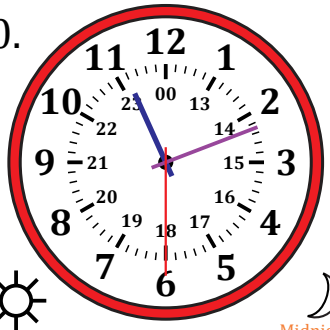

23:11:30

11.
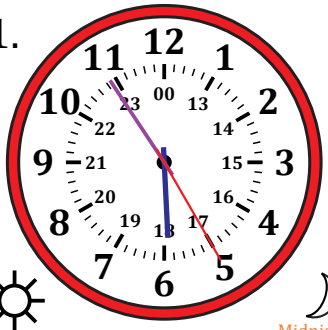

17:54:25

12.
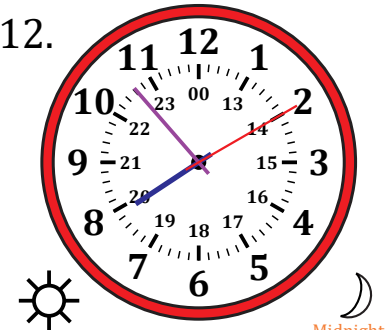

19:53:10

Sketching Time on Analog Clocks (I)

Name: _____ Date: _____

Sketch each time on the clock face above it.

1. 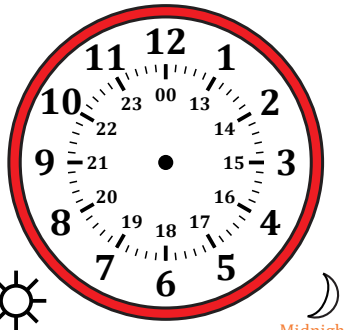

21:04:10

2. 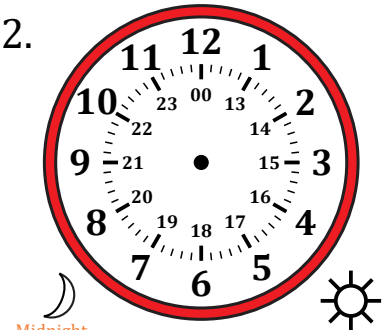

05:56:35

3. 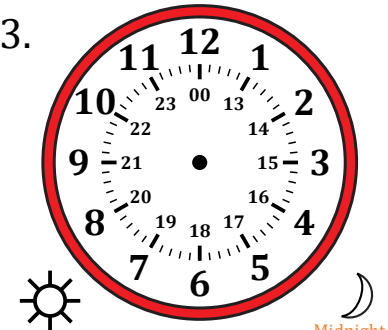

18:56:45

4. 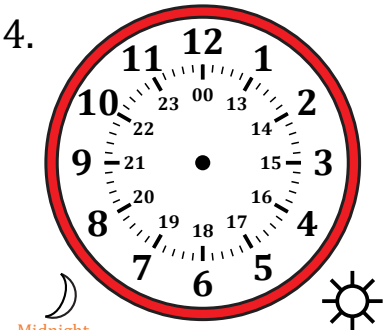

10:28:00

5. 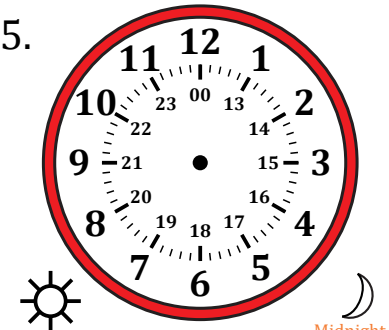

16:56:25

6. 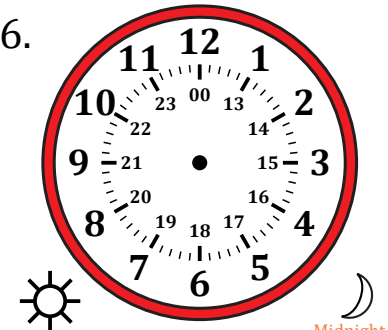

14:24:50

7. 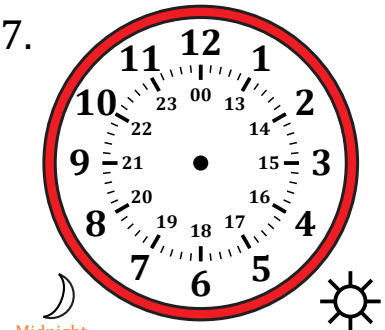

07:34:05

8. 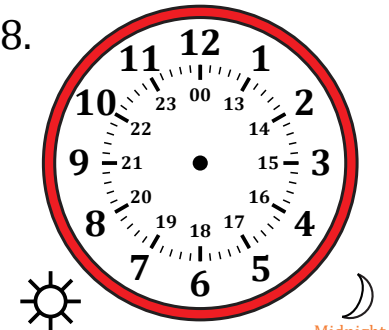

13:51:15

9. 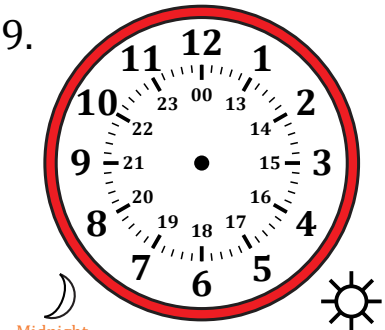

02:21:20

10. 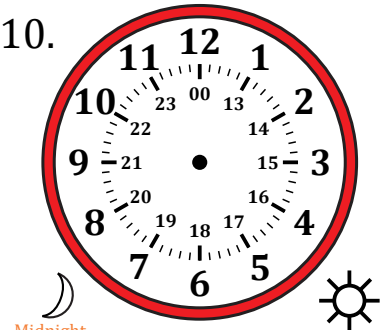

08:33:55

11. 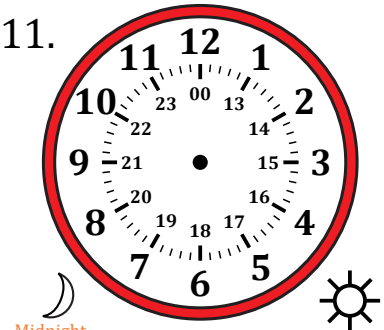

00:27:30

12. 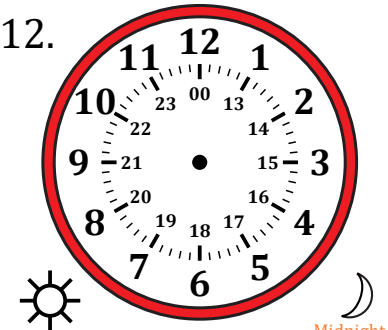

22:18:40

Sketching Time on Analog Clocks (I) Answers

Name: _____ Date: _____

Sketch each time on the clock face above it.

1. 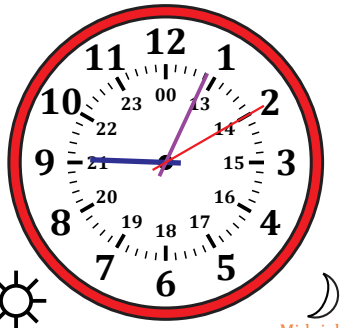

21:04:10

2. 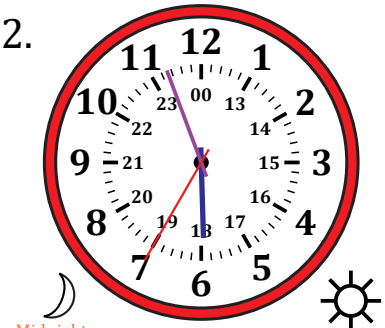

05:56:35

3. 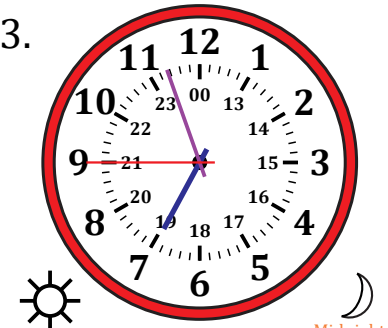

18:56:45

4. 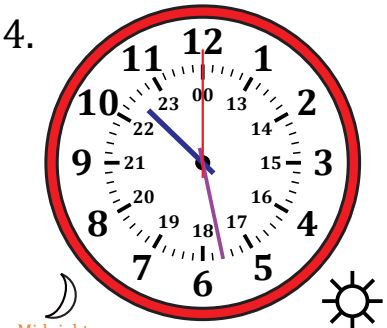

10:28:00

5. 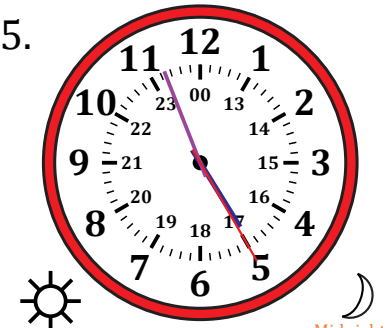

16:56:25

6. 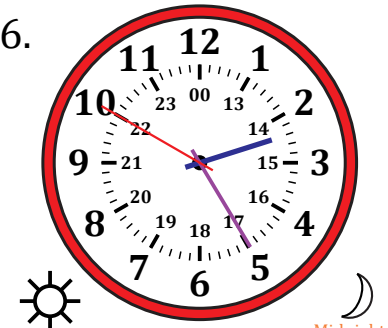

14:24:50

7. 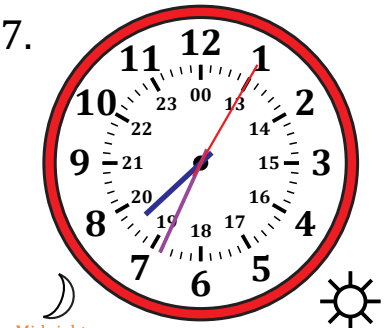

07:34:05

8. 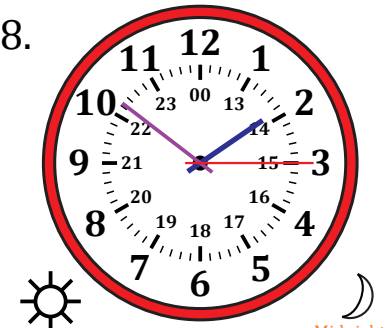

13:51:15

9. 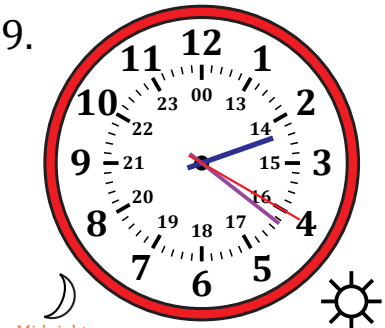

02:21:20

10. 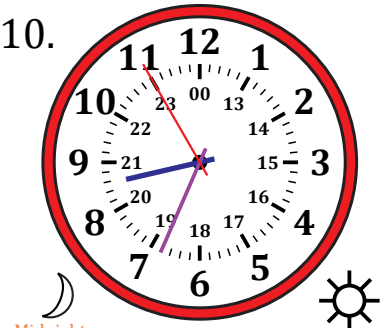

08:33:55

11. 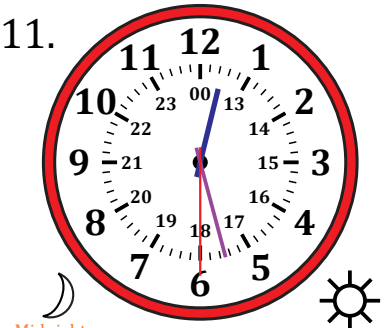

00:27:30

12. 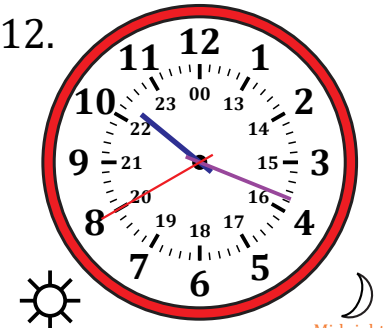

22:18:40

Sketching Time on Analog Clocks (J)

Name: _____ Date: _____

Sketch each time on the clock face above it.

1. 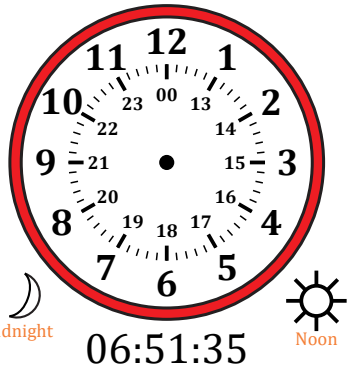

06:51:35

2. 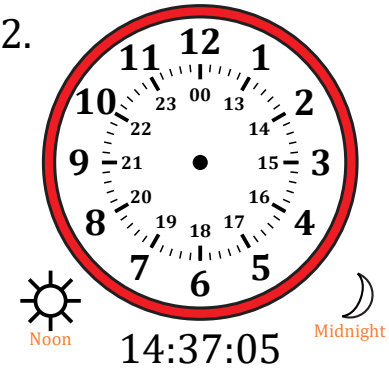

14:37:05

3. 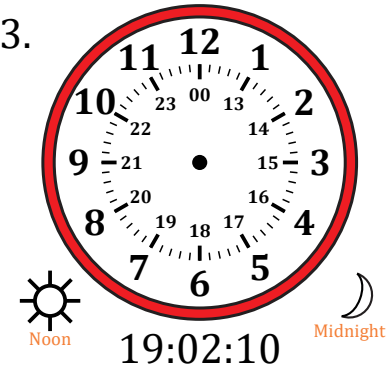

19:02:10

4. 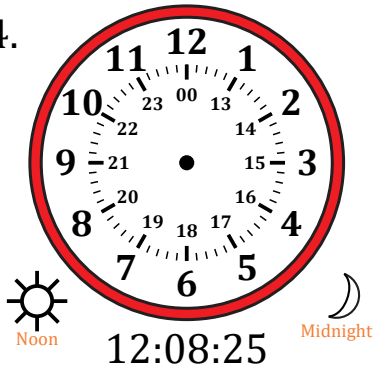

12:08:25

5. 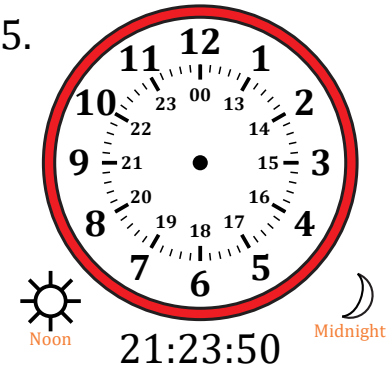

21:23:50

6. 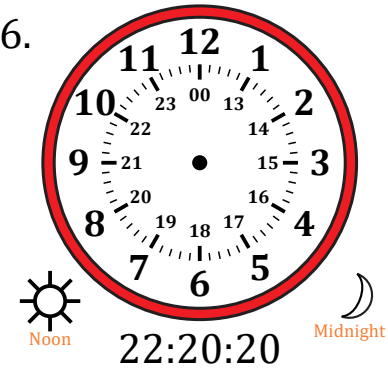

22:20:20

7. 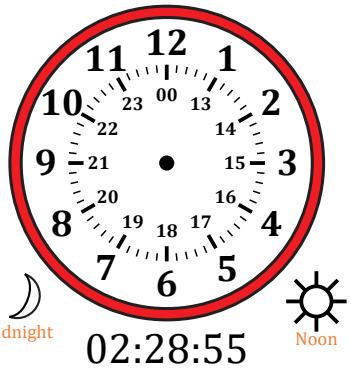

02:28:55

8. 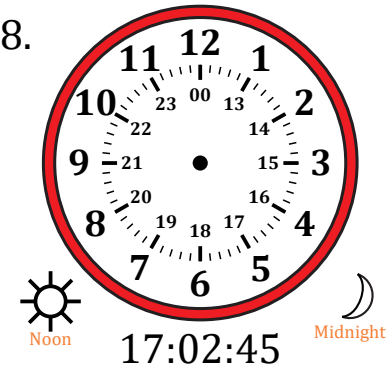

17:02:45

9. 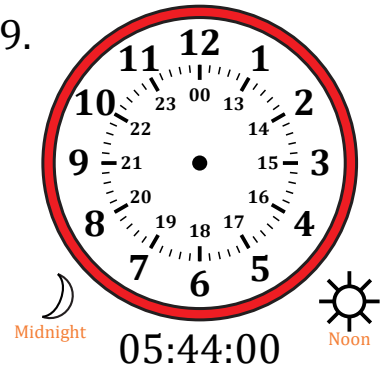

05:44:00

10. 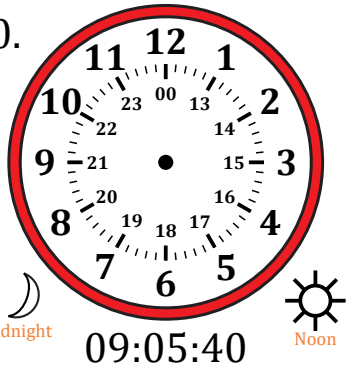

09:05:40

11. 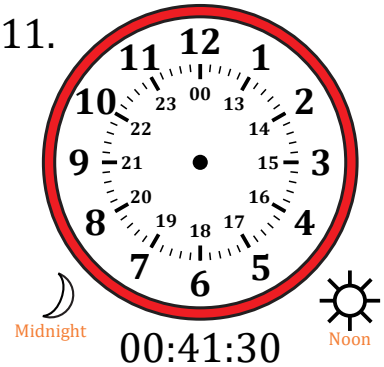

00:41:30

12. 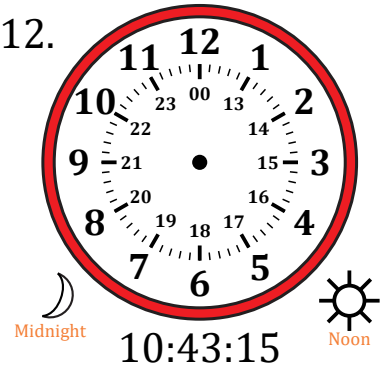

10:43:15

Sketching Time on Analog Clocks (J) Answers

Name: _____ Date: _____

Sketch each time on the clock face above it.

1. 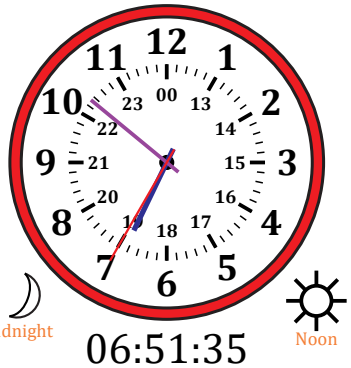

06:51:35

2. 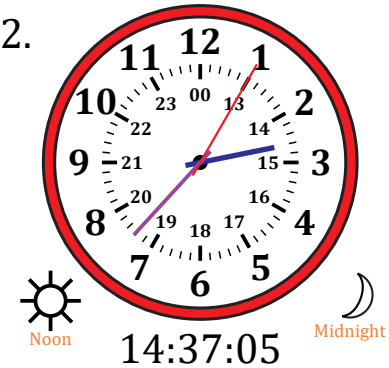

14:37:05

3. 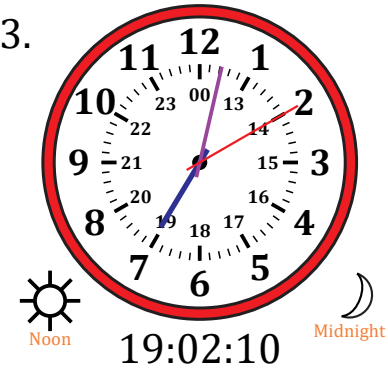

19:02:10

4. 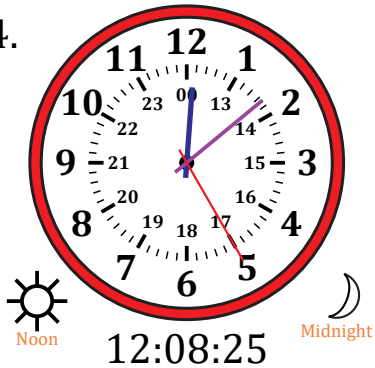

12:08:25

5. 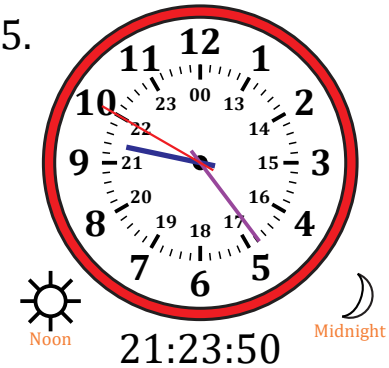

21:23:50

6. 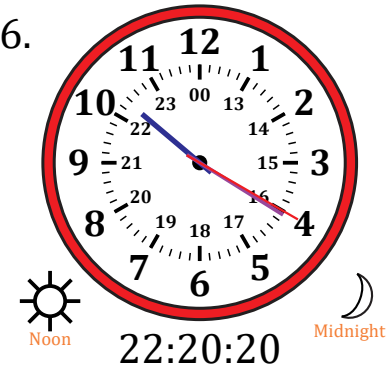

22:20:20

7. 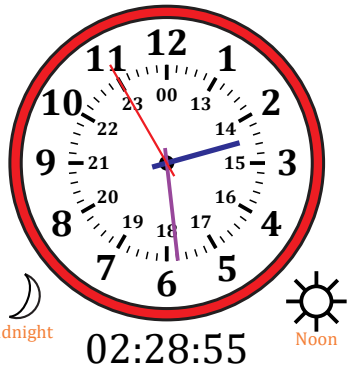

02:28:55

8. 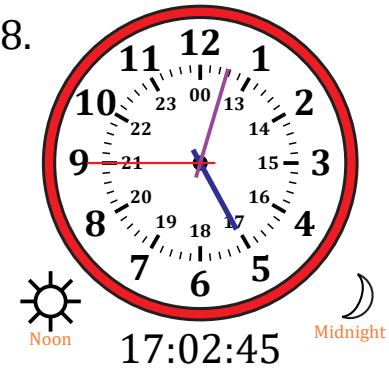

17:02:45

9. 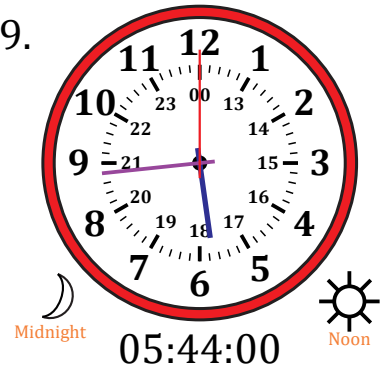

05:44:00

10. 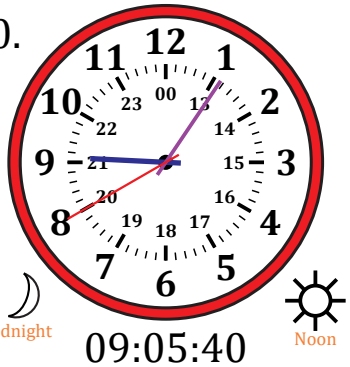

09:05:40

11. 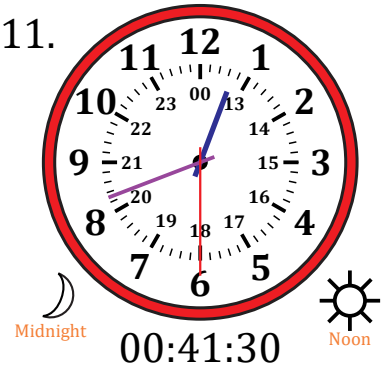

00:41:30

12. 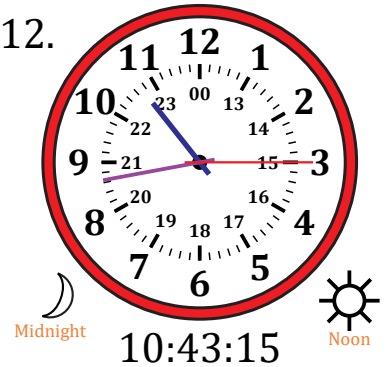

10:43:15