# Sketching Time on Analog Clocks (E)

Name: _____ Date: _____

Sketch each time on the clock face above it.

1.

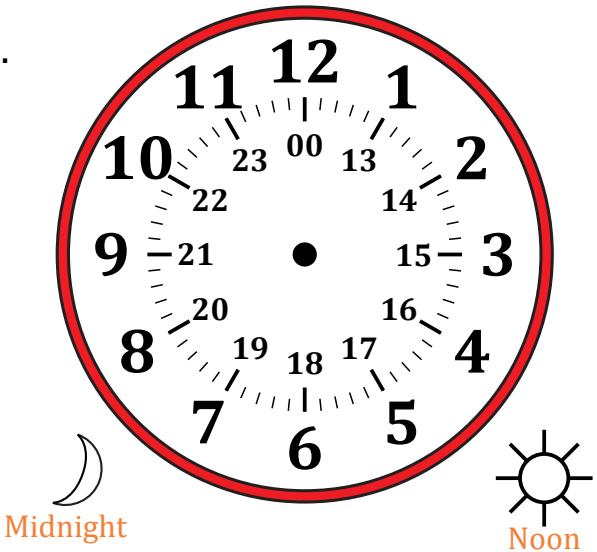


05:26:40

2.

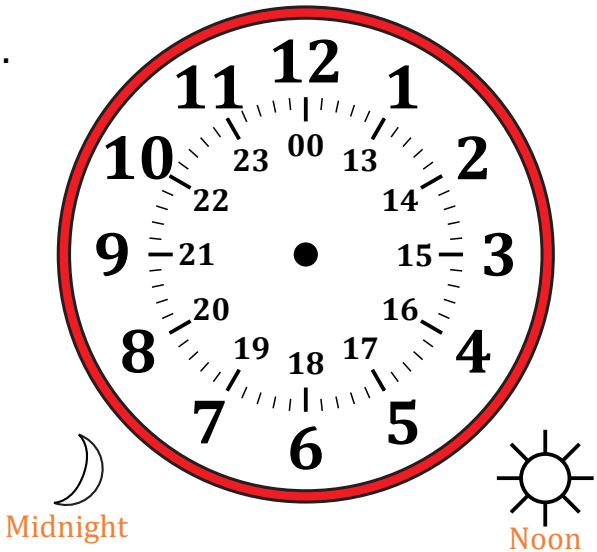


10:45:00

3.

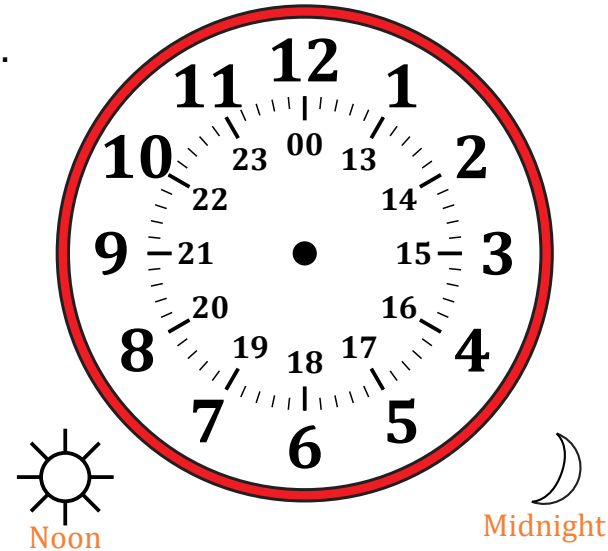


19:56:20

4.

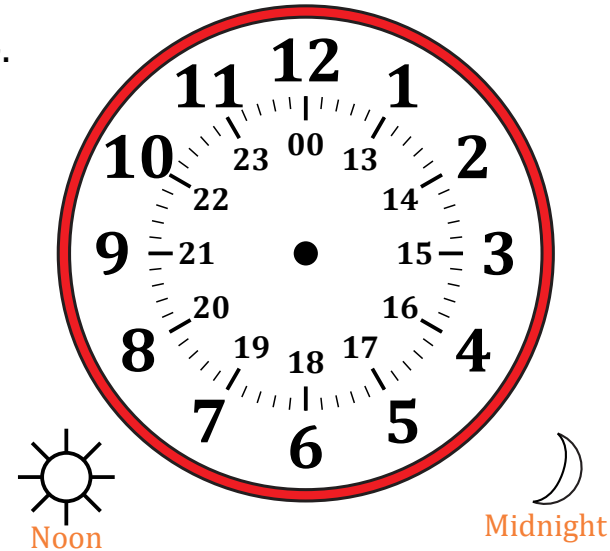


12:43:45

# Sketching Time on Analog Clocks (E) Answers

Name: _____ Date: _____

Sketch each time on the clock face above it.

1.

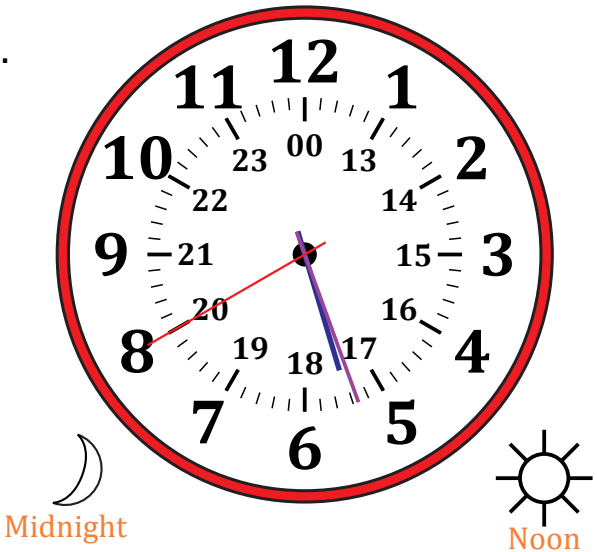


05:26:40

2.

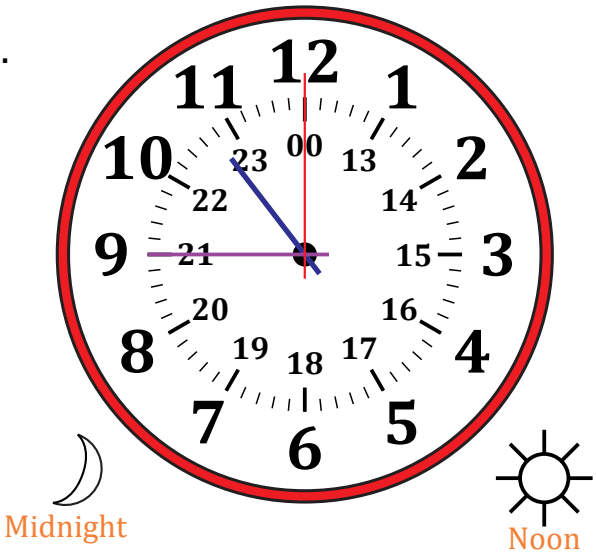


10:45:00

3.

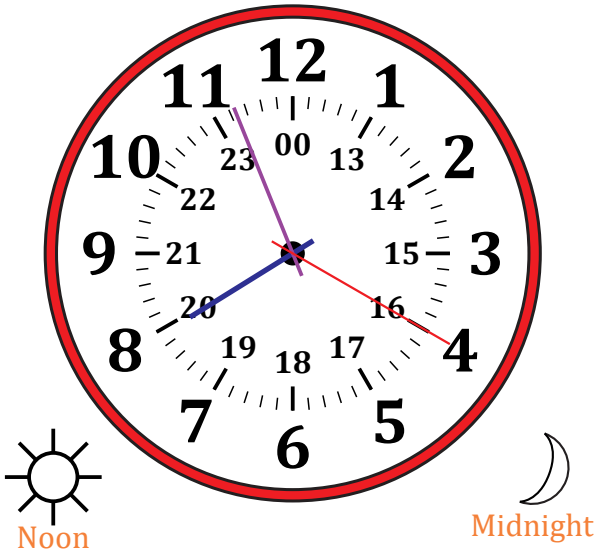


19:56:20

4.

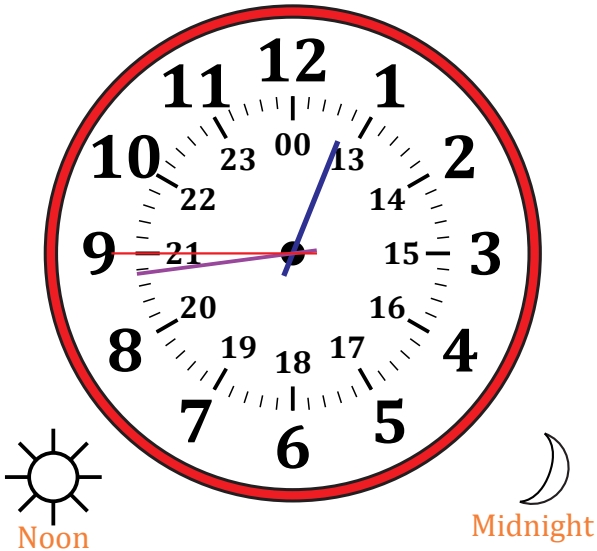


12:43:45