Sketching Time on Analog Clocks (H)

Name: _____ Date: _____

Sketch each time on the clock face above it.

1.

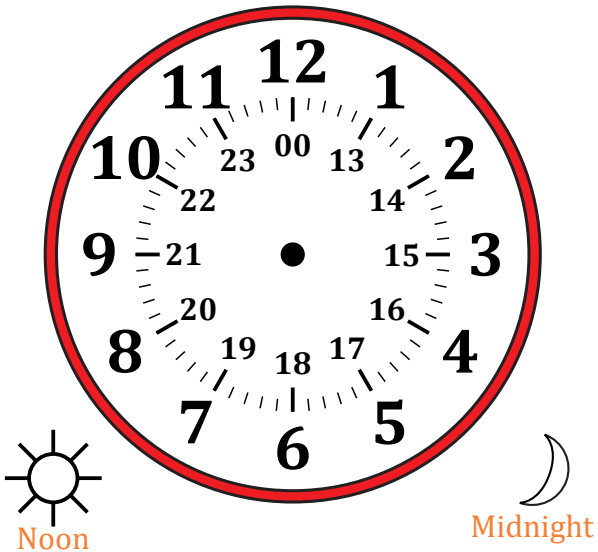

22:44:50

2.

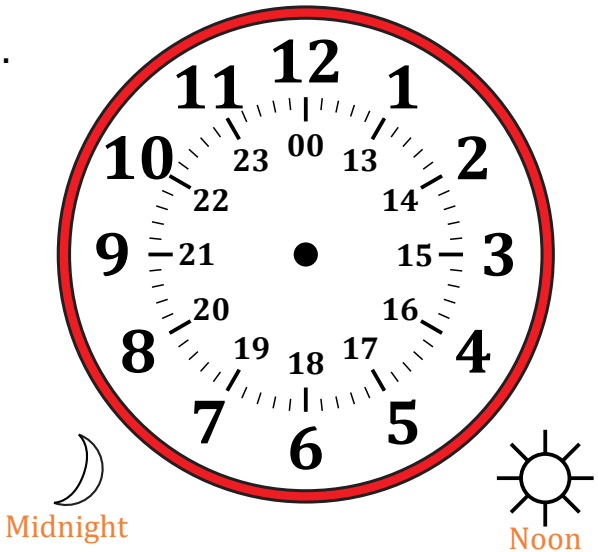

11:08:35

3.

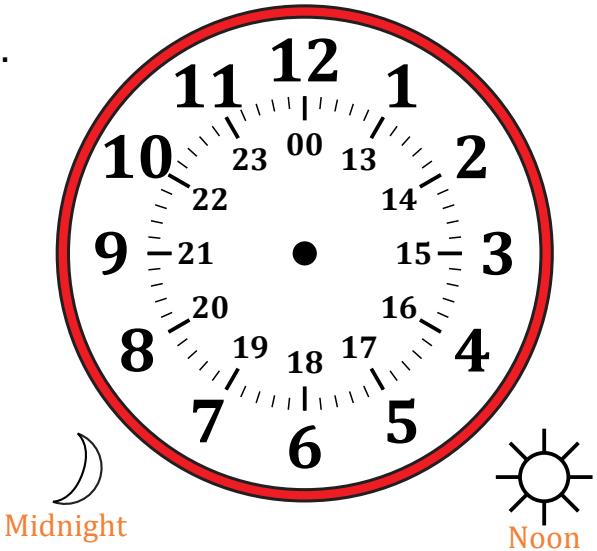

04:12:05

4.

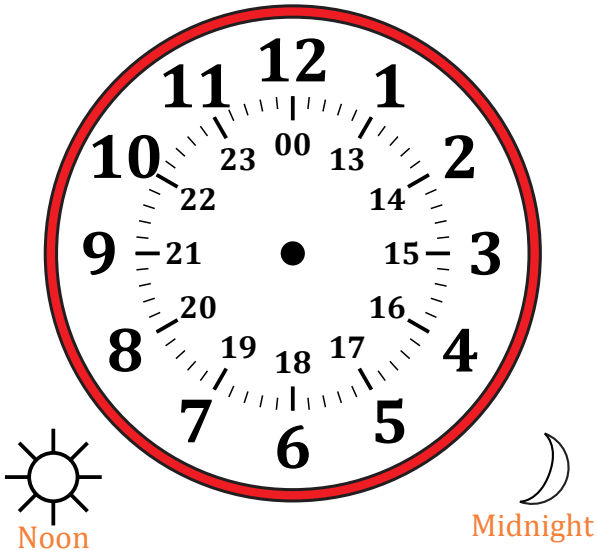

17:20:25

Sketching Time on Analog Clocks (H) Answers

Name: _____ Date: _____

Sketch each time on the clock face above it.

1.

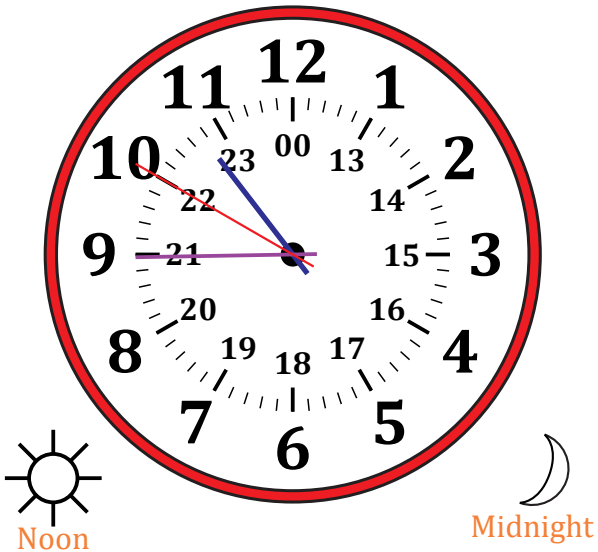

22:44:50

2.

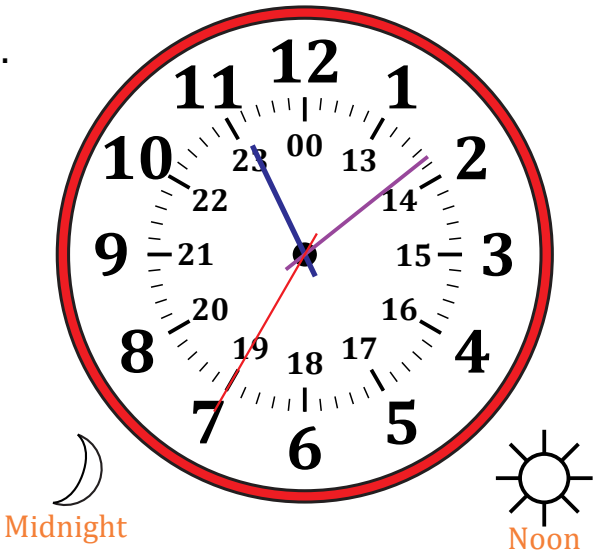

11:08:35

3.

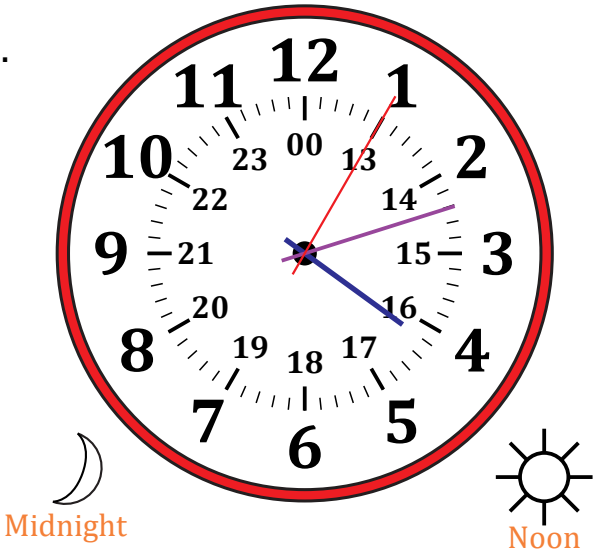

04:12:05

4.

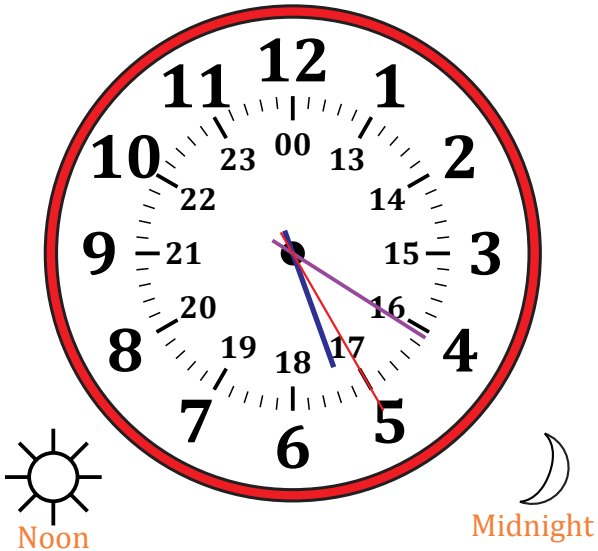

17:20:25