Sketching Time on Analog Clocks (J)

Name: _____ Date: _____

Sketch each time on the clock face above it.

1.

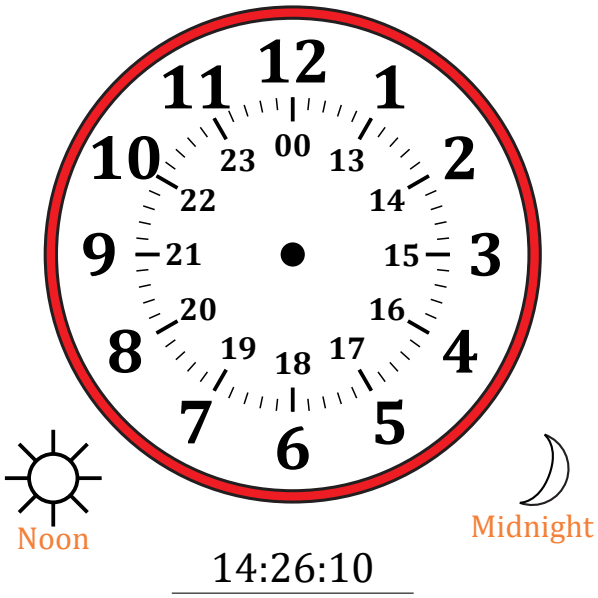

14:26:10

2.

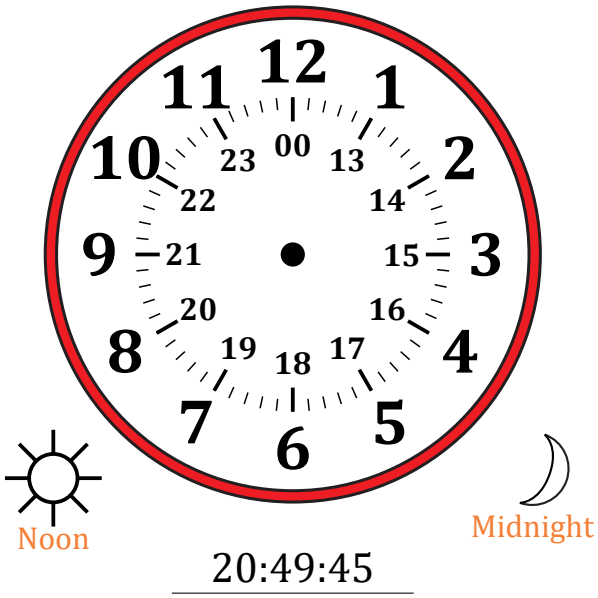

20:49:45

3.

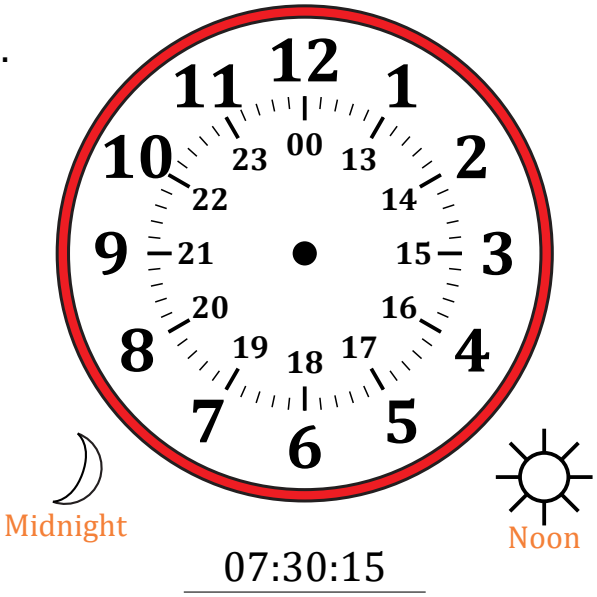

07:30:15

4.

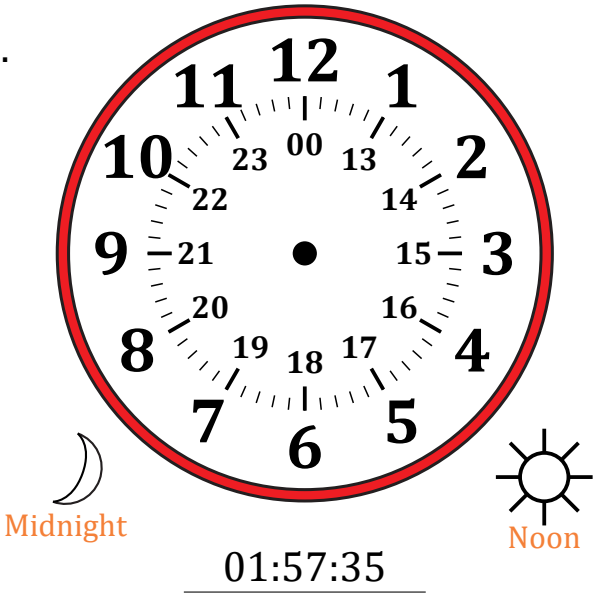

01:57:35

Sketching Time on Analog Clocks (J) Answers

Name: _____ Date: _____

Sketch each time on the clock face above it.

1.

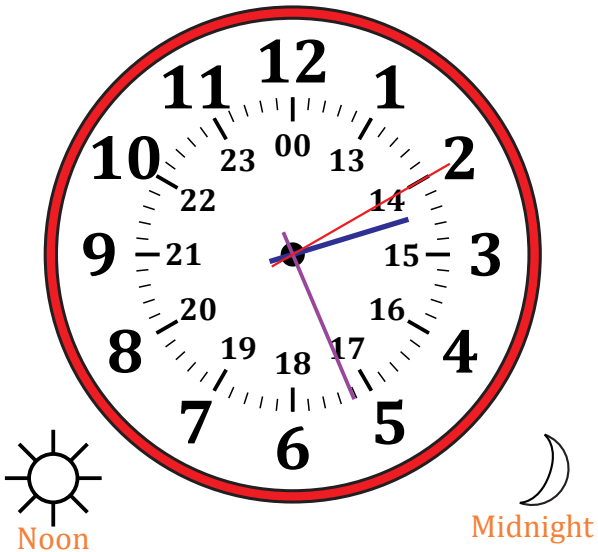

14:26:10

2.

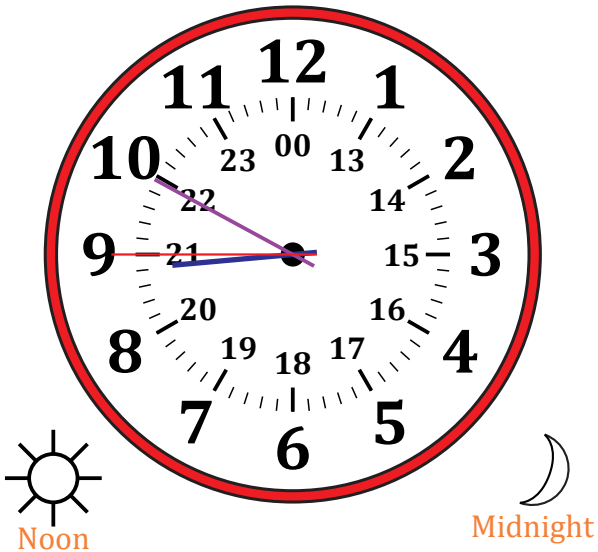

20:49:45

3.

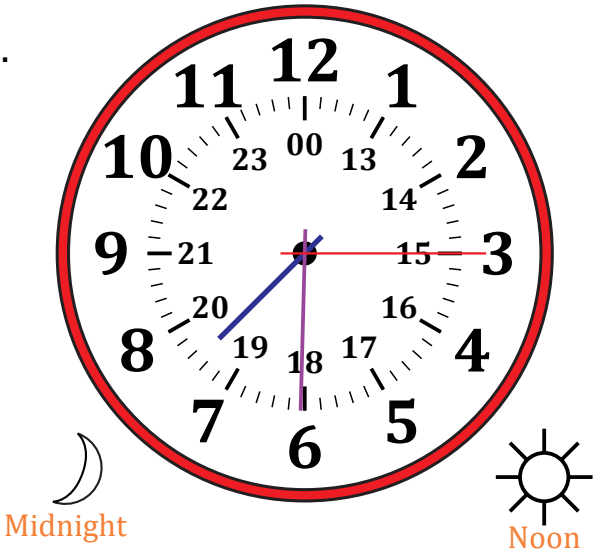

07:30:15

4.

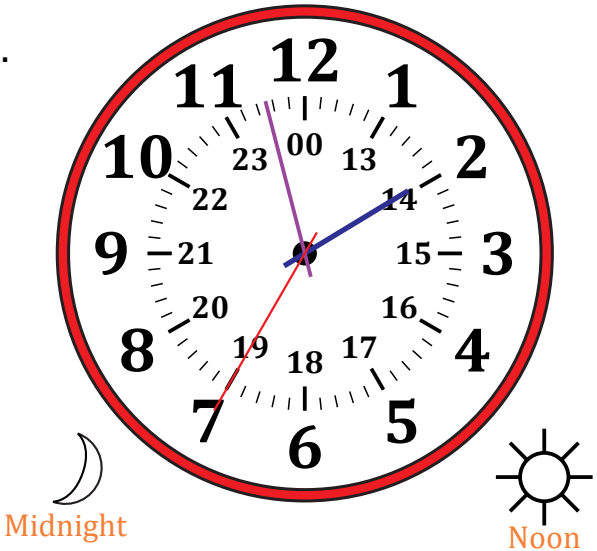

01:57:35