Sketching Time on Analog Clocks (H)

Name: _____ Date: _____

Sketch each time on the clock face above it.

1.

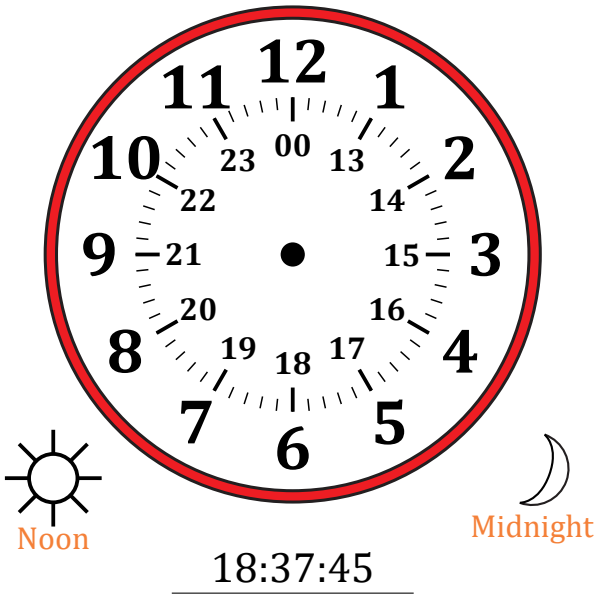

18:37:45

2.

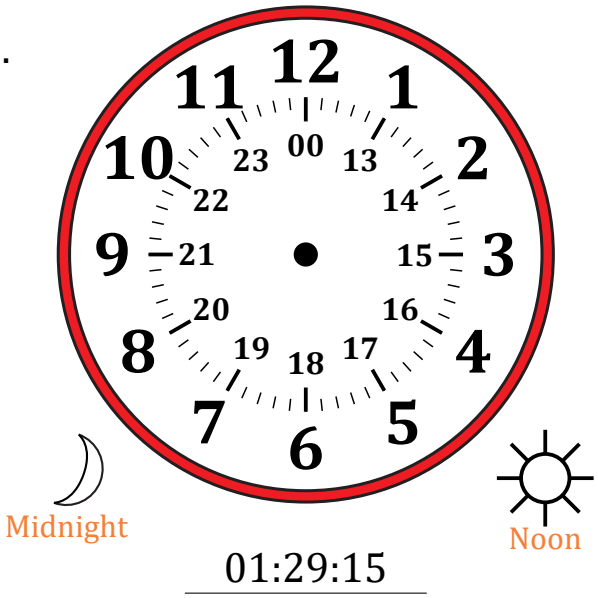

01:29:15

3.

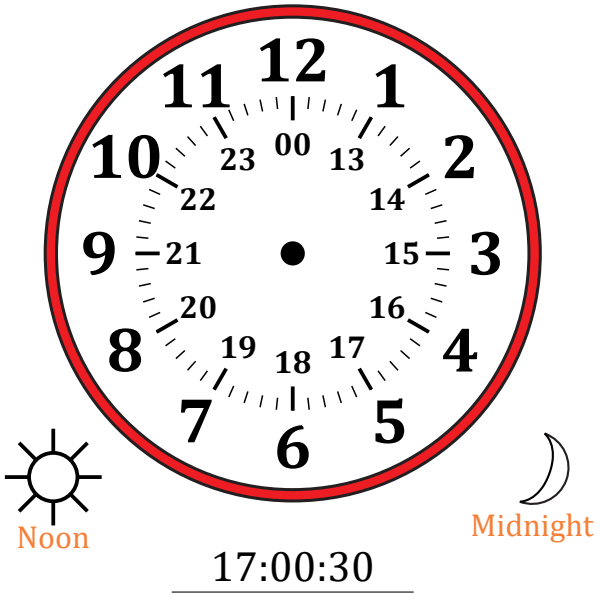

17:00:30

4.

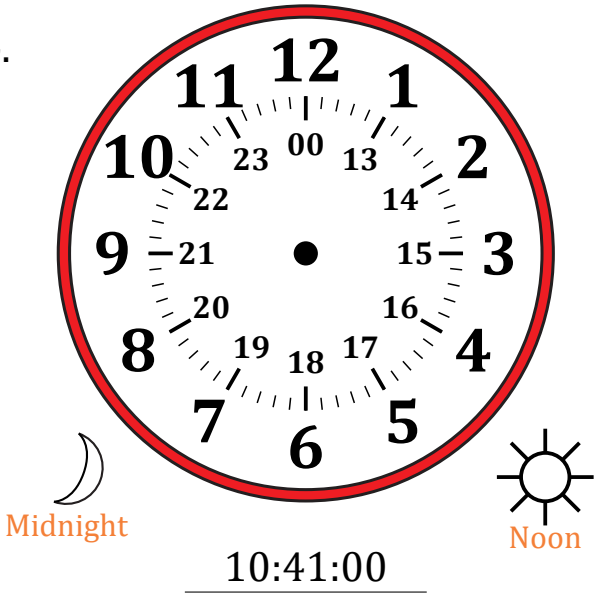

10:41:00