Sketching Time on Analog Clocks (D)

Name: _____ Date: _____

Sketch each time on the clock face above it.

1.

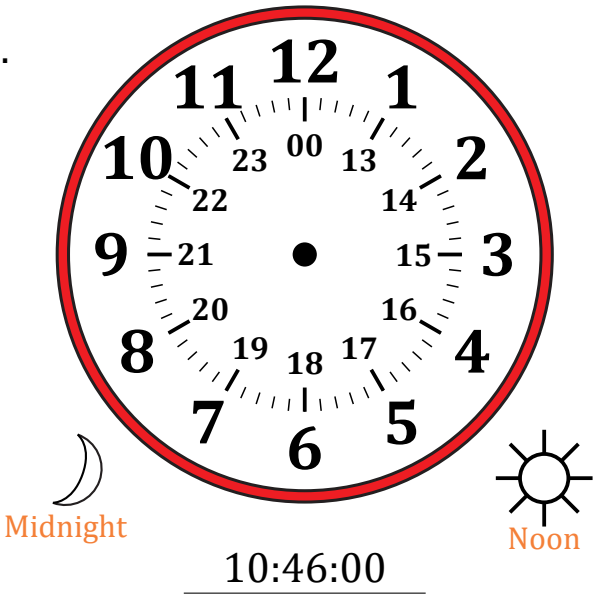

10:46:00

2.

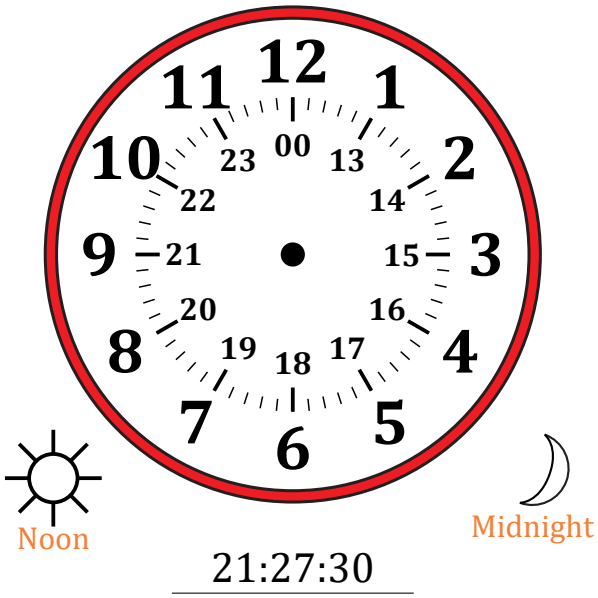

21:27:30

3.

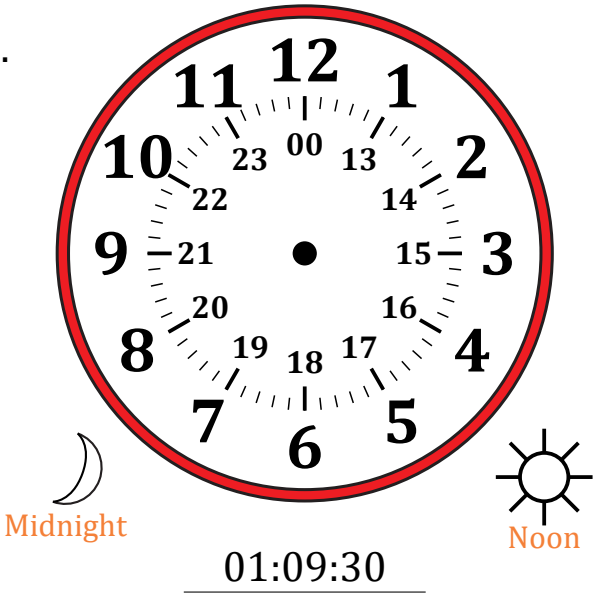

01:09:30

4.

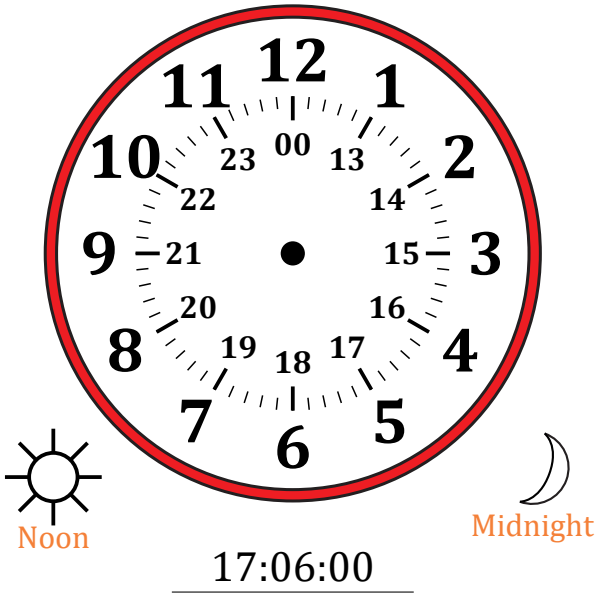

17:06:00

Sketching Time on Analog Clocks (D) Answers

Name: _____ Date: _____

Sketch each time on the clock face above it.

1.

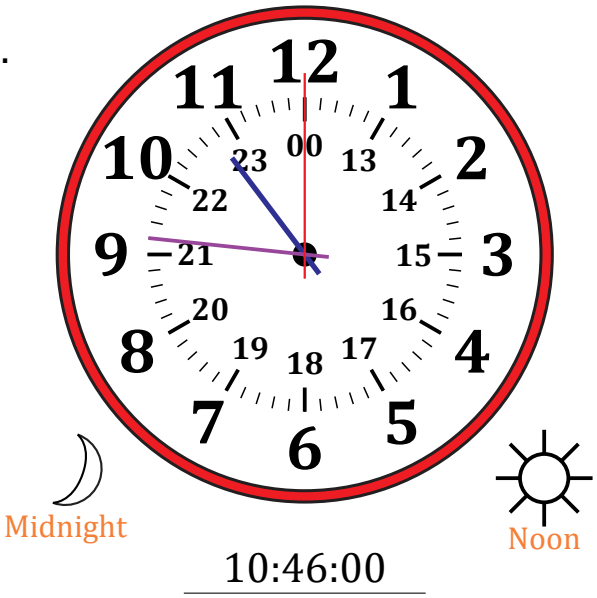

10:46:00

2.

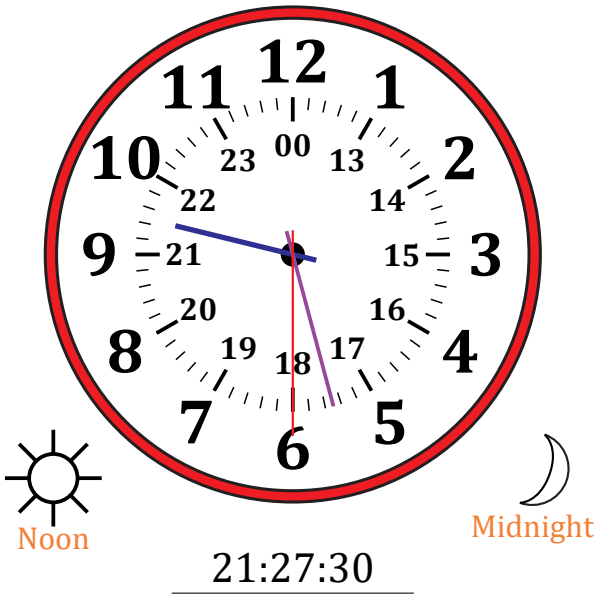

21:27:30

3.

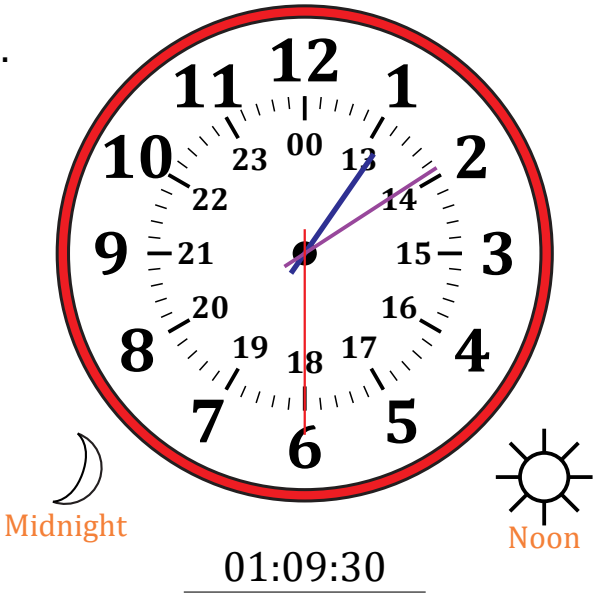

01:09:30

4.

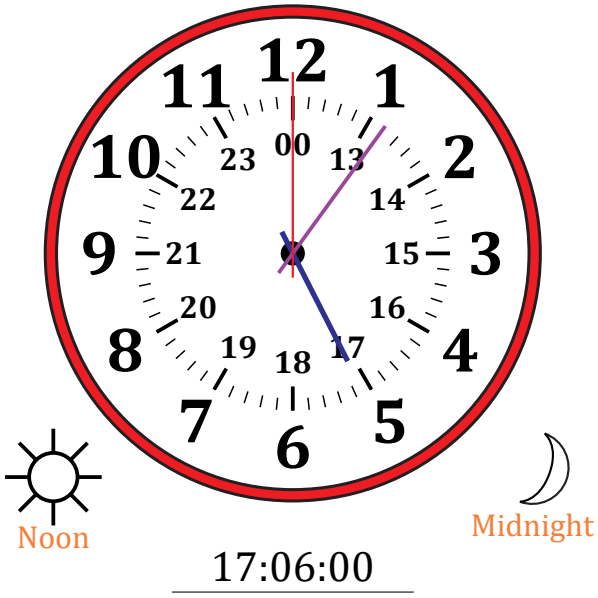

17:06:00