# Sketching Time on Analog Clocks (F)

Name: _____ Date: _____

Sketch each time on the clock face above it.

1.

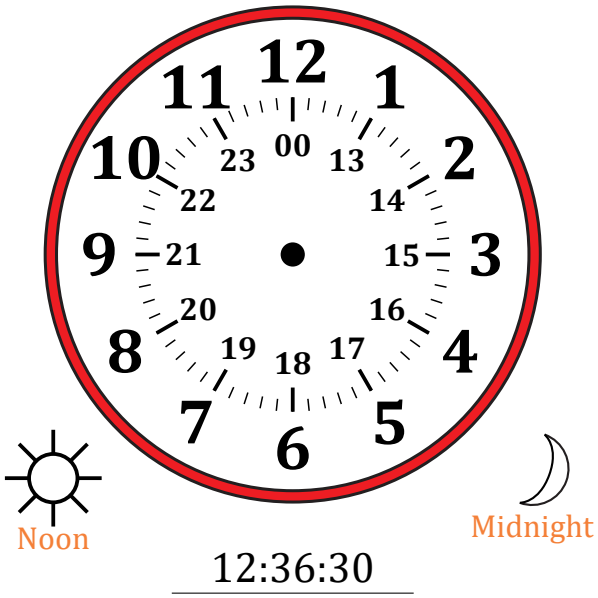


12:36:30

2.

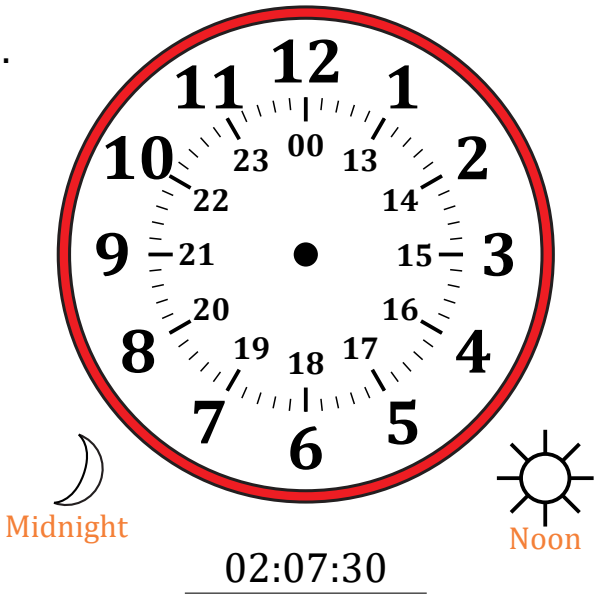


02:07:30

3.

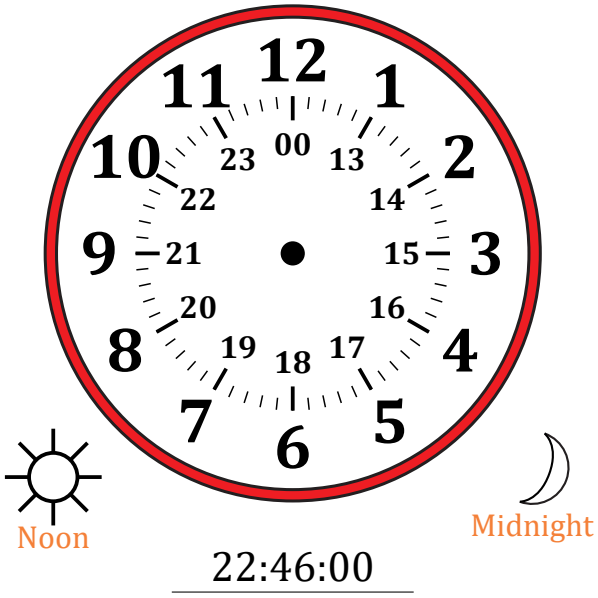


22:46:00

4.

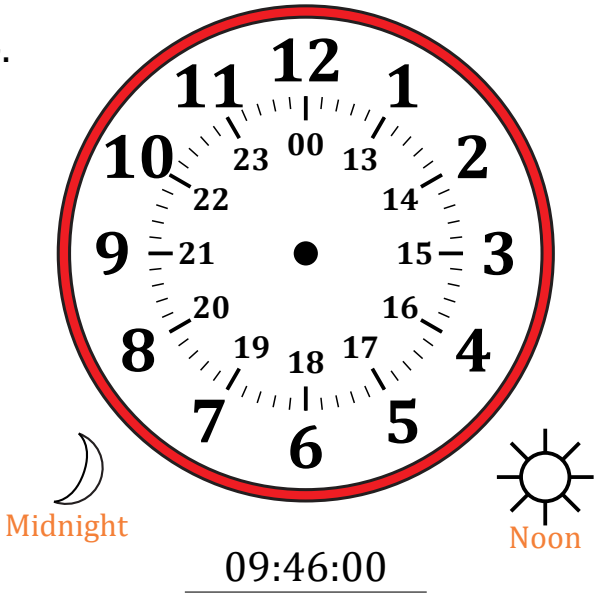


09:46:00

# Sketching Time on Analog Clocks (F) Answers

Name: _____ Date: _____

Sketch each time on the clock face above it.

1.

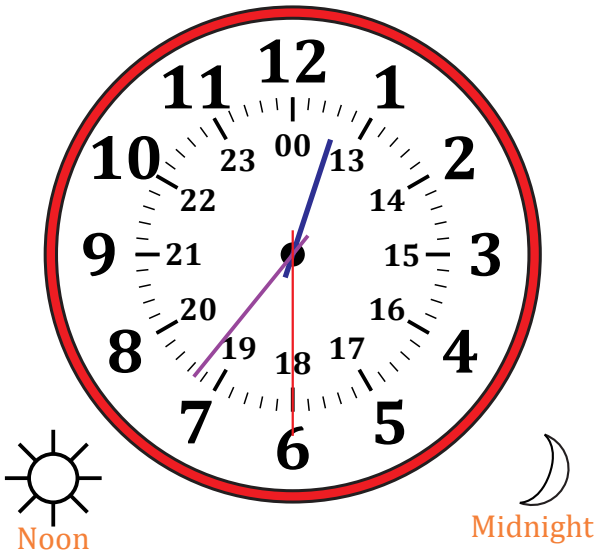


12:36:30

2.

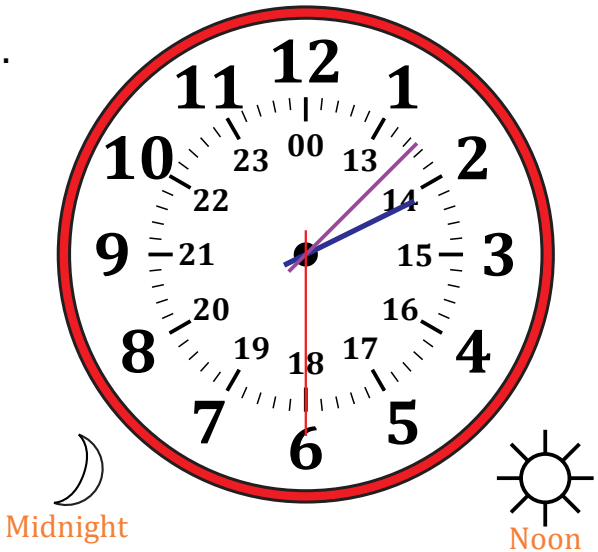


02:07:30

3.

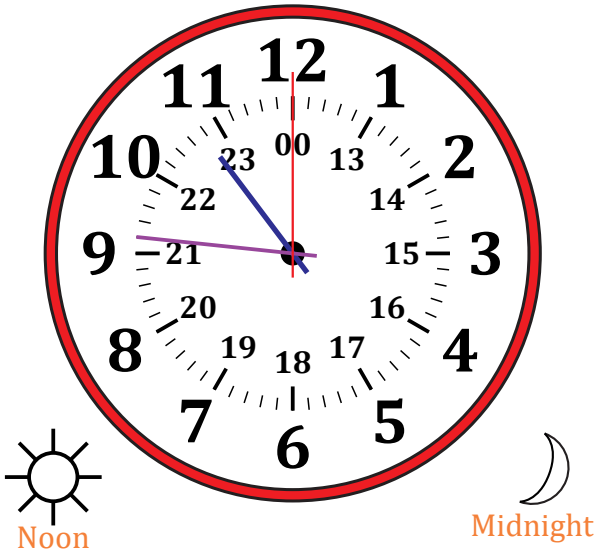


22:46:00

4.

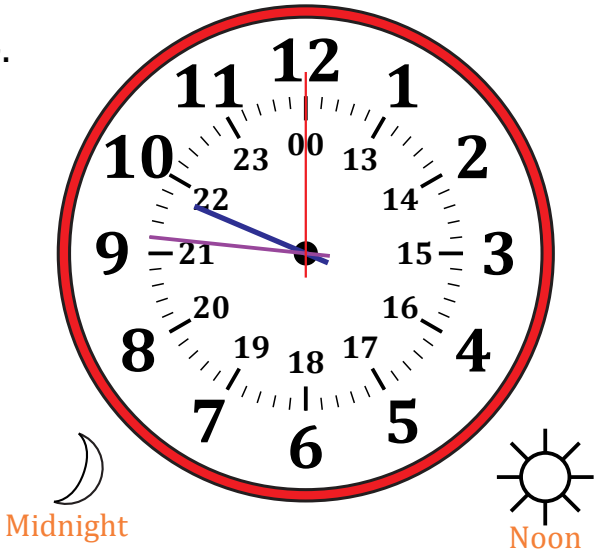


09:46:00