Sketching Time on Analog Clocks (F)

Name: _____ Date: _____

Sketch each time on the clock face above it.

1.

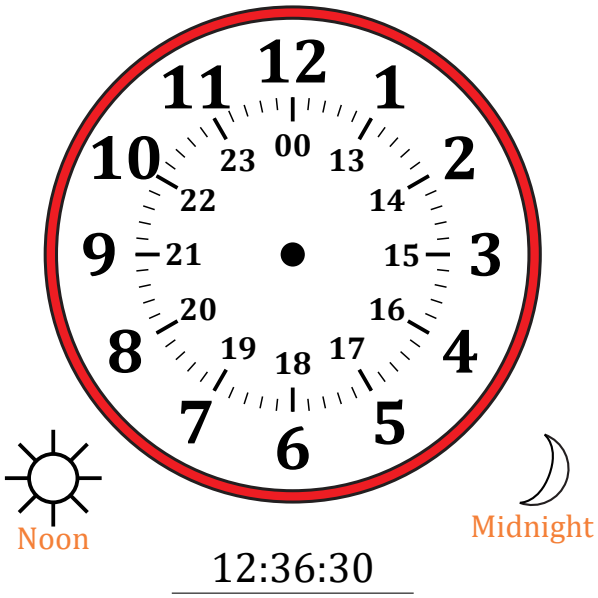

12:36:30

2.

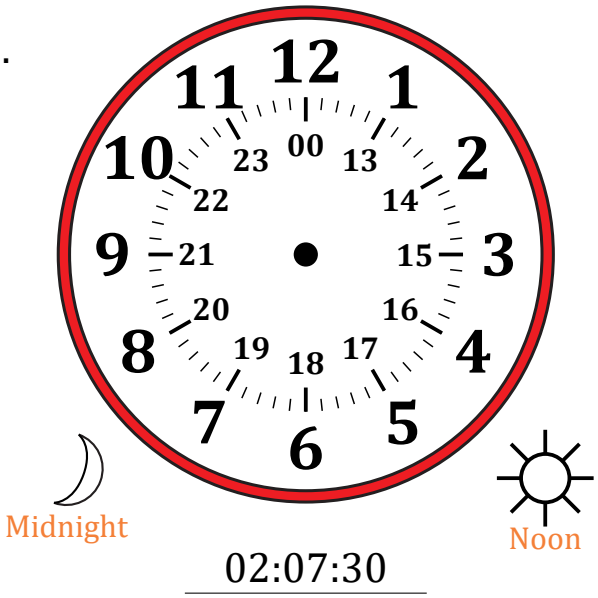

02:07:30

3.

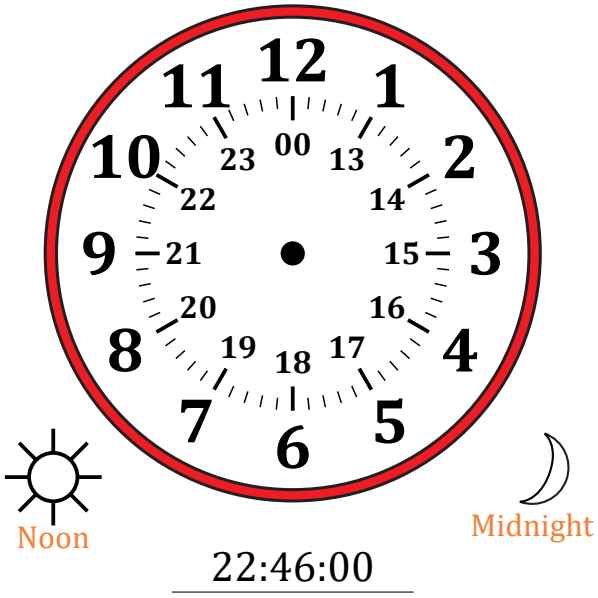

22:46:00

4.

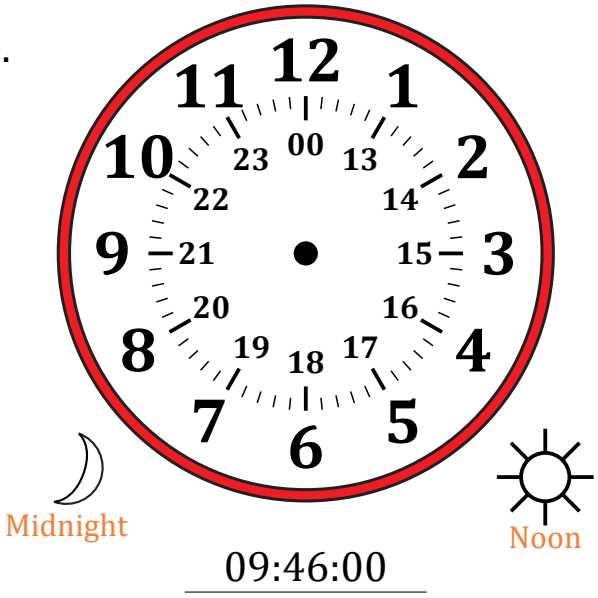

09:46:00