Sketching Time on Analog Clocks (F)

Name: _____ Date: _____

Sketch each time on the clock face above it.

1. 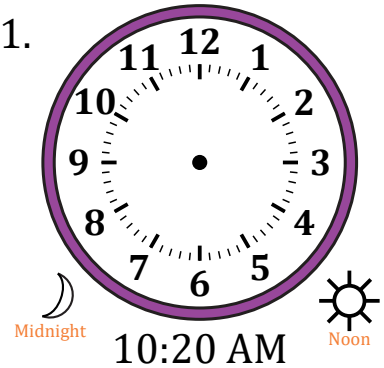

10:20 AM

2. 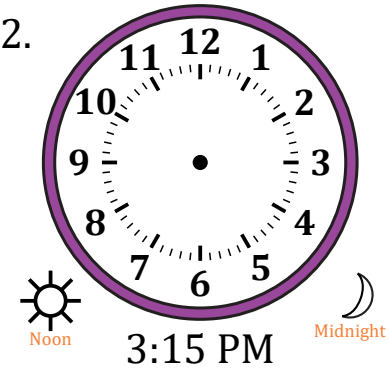

3:15 PM

3. 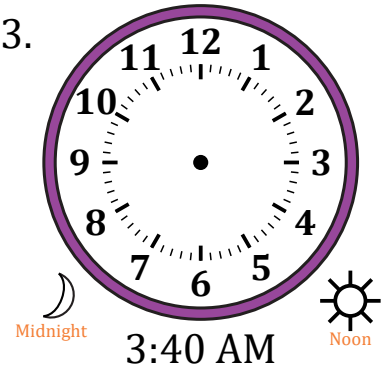

3:40 AM

4. 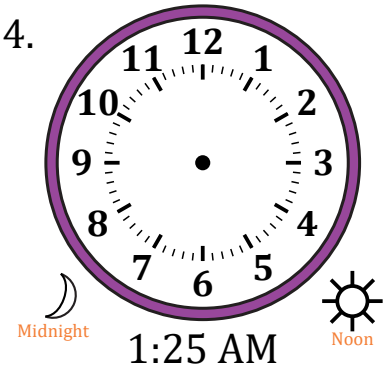

1:25 AM

5. 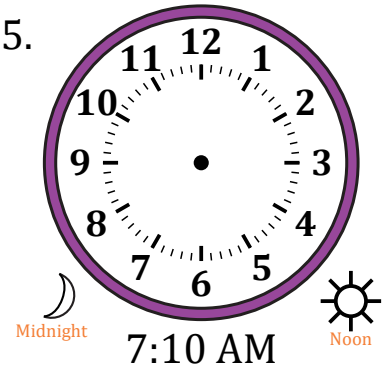

7:10 AM

6. 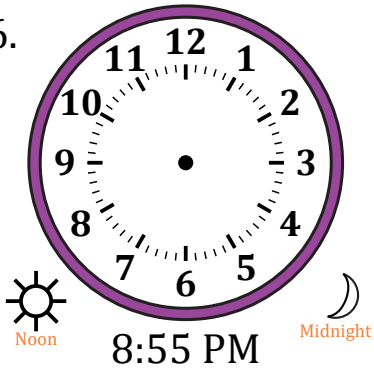

8:55 PM

7. 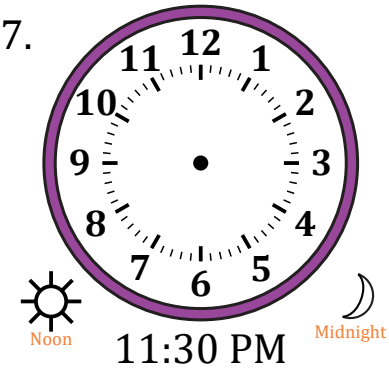

11:30 PM

8. 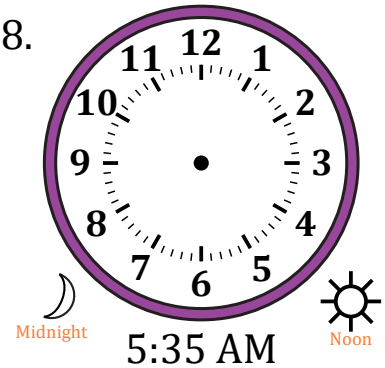

5:35 AM

9. 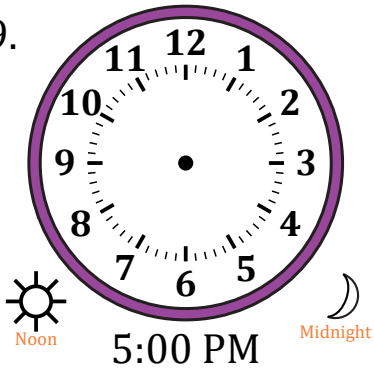

5:00 PM

10. 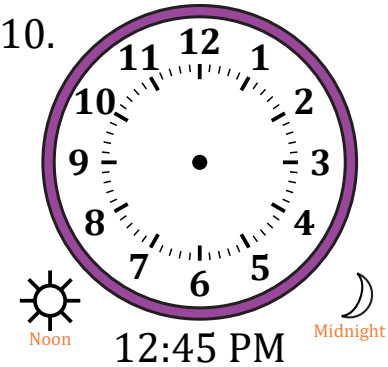

12:45 PM

11. 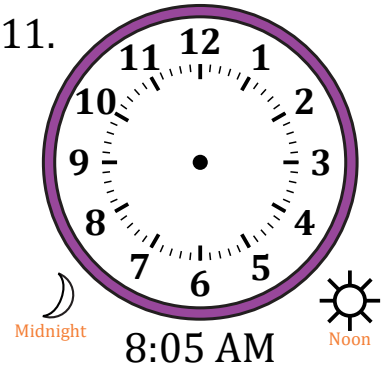

8:05 AM

12. 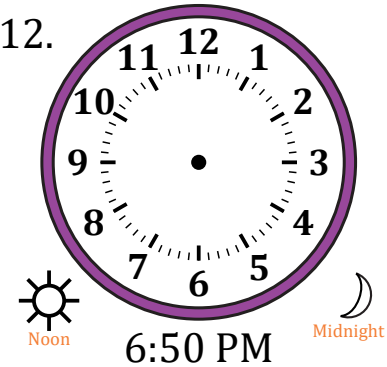

6:50 PM

Sketching Time on Analog Clocks (F) Answers

Name: _____ Date: _____

Sketch each time on the clock face above it.

1. 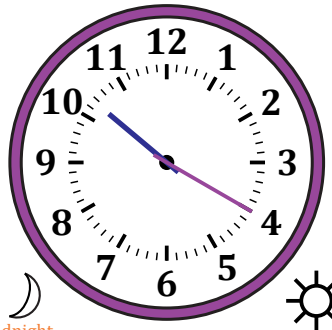

10:20 AM

2. 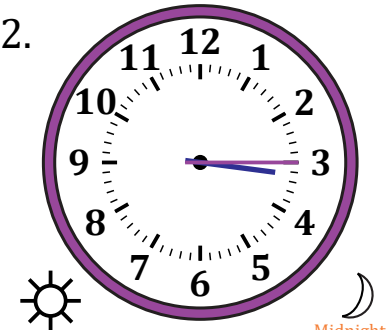

3:15 PM

3. 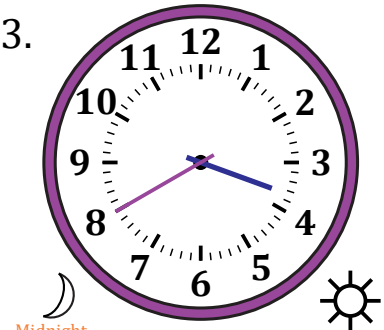

3:40 AM

4. 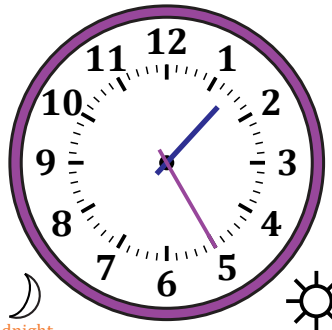

1:25 AM

5. 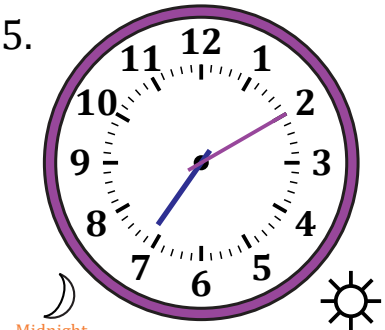

7:10 AM

6. 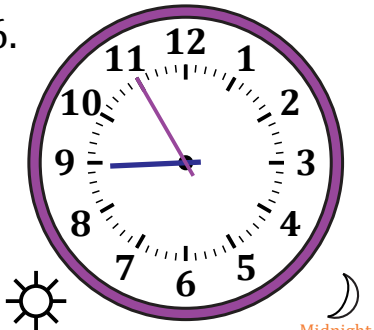

8:55 PM

7. 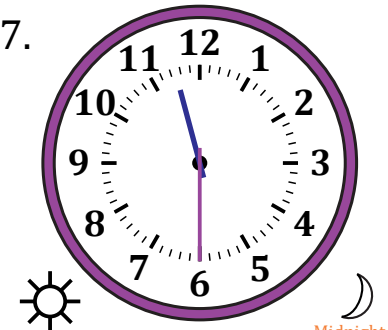

11:30 PM

8. 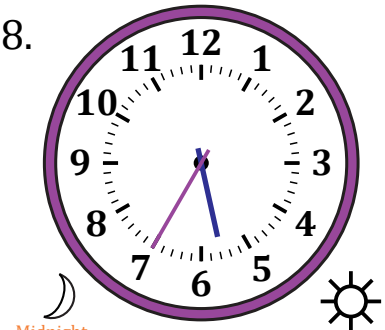

5:35 AM

9. 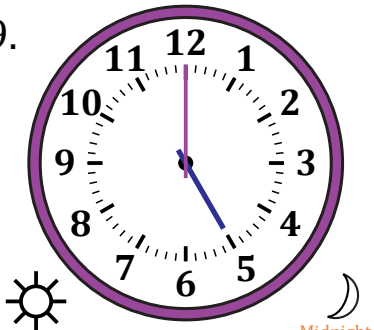

5:00 PM

10. 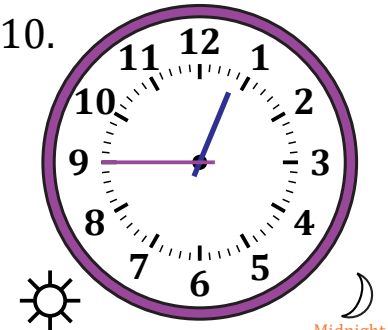

12:45 PM

11. 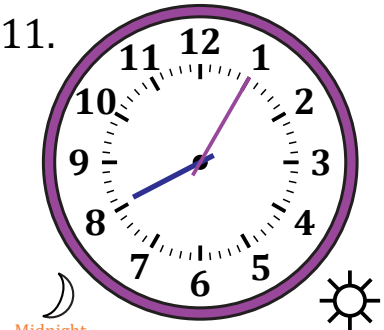

8:05 AM

12. 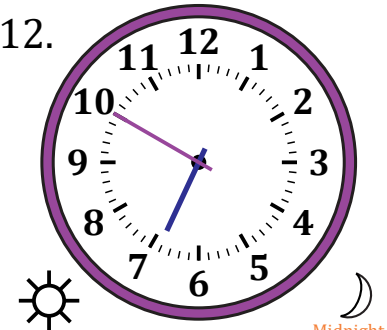

6:50 PM