Sketching Time on Analog Clocks (G)

Name: _____ Date: _____

Sketch each time on the clock face above it.

1. 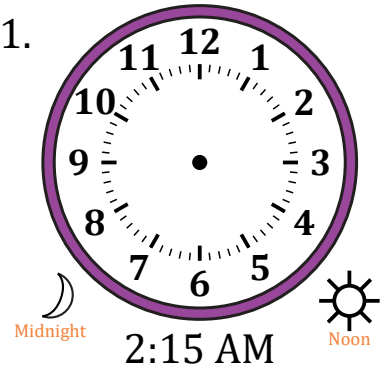

2:15 AM

2. 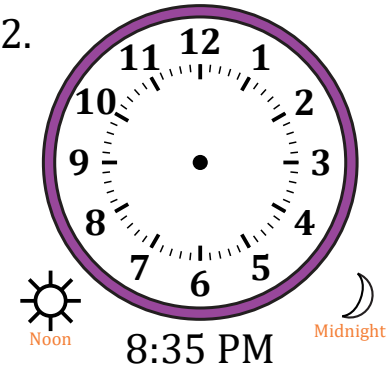

8:35 PM

3. 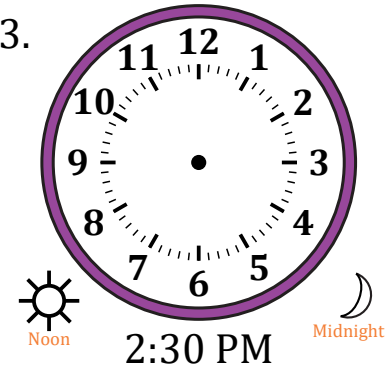

2:30 PM

4. 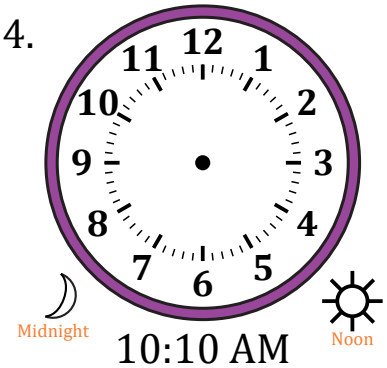

10:10 AM

5. 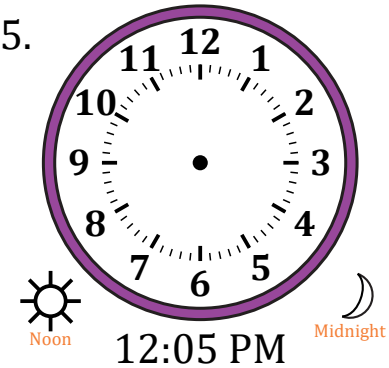

12:05 PM

6. 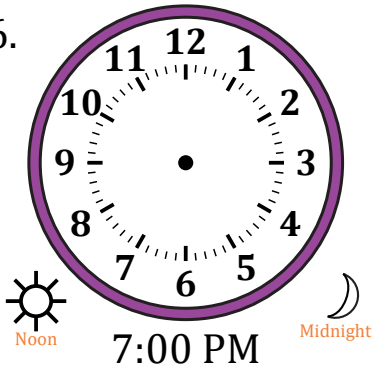

7:00 PM

7. 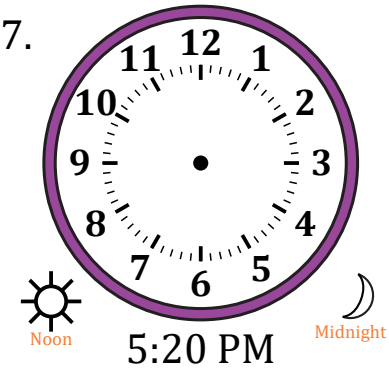

5:20 PM

8. 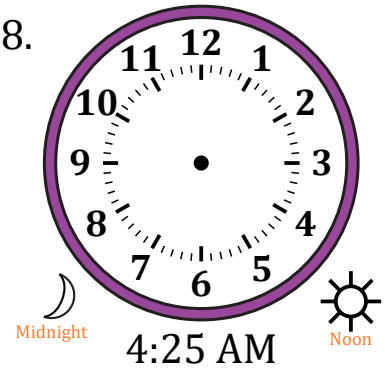

4:25 AM

9. 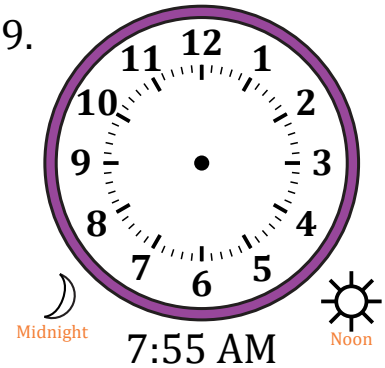

7:55 AM

10. 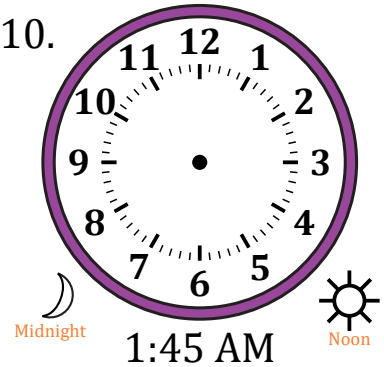

1:45 AM

11. 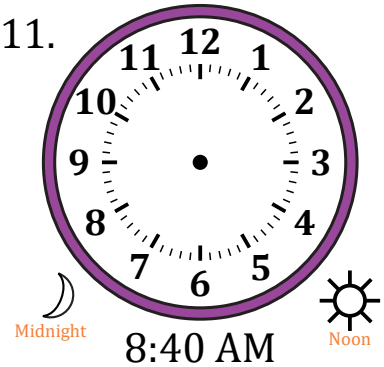

8:40 AM

12. 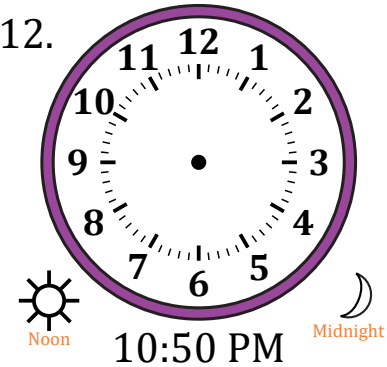

10:50 PM

Sketching Time on Analog Clocks (G) Answers

Name: _____ Date: _____

Sketch each time on the clock face above it.

1. 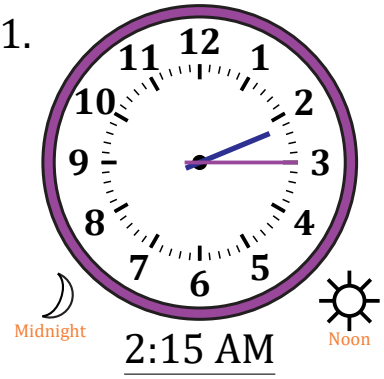

2:15 AM

2. 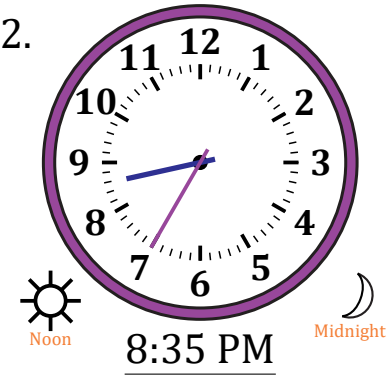

8:35 PM

3. 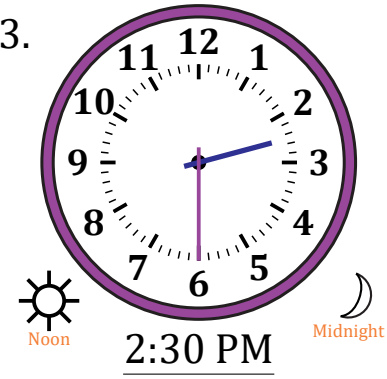

2:30 PM

4. 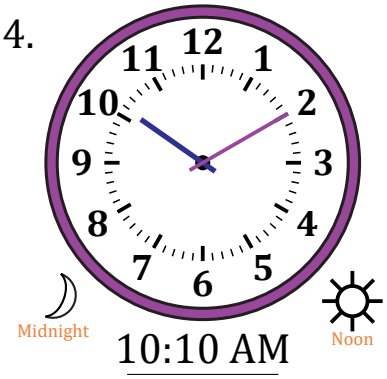

10:10 AM

5. 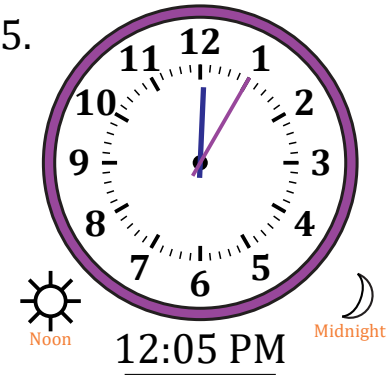

12:05 PM

6. 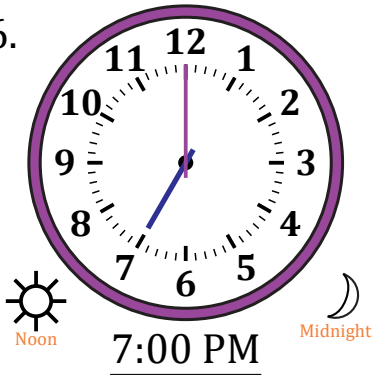

7:00 PM

7. 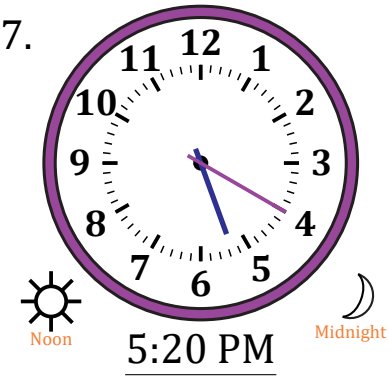

5:20 PM

8. 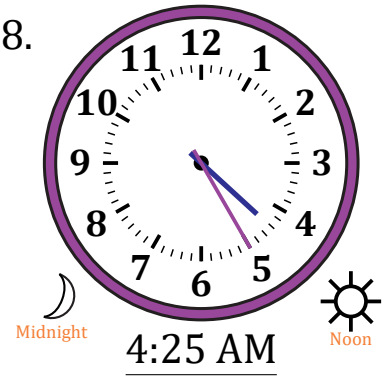

4:25 AM

9. 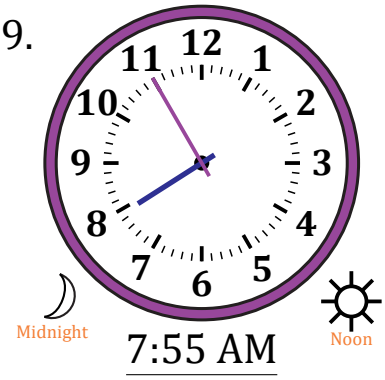

7:55 AM

10. 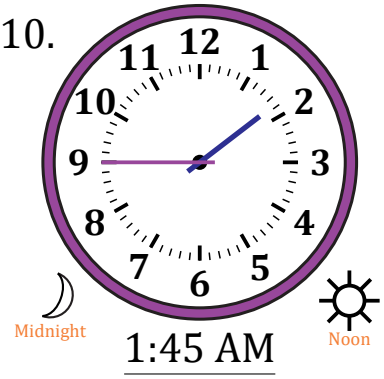

1:45 AM

11. 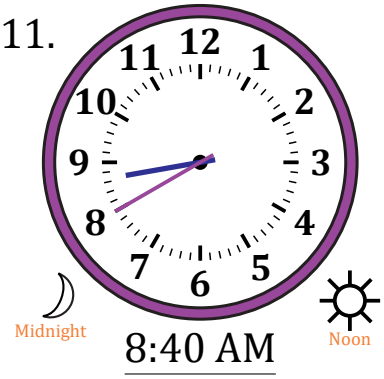

8:40 AM

12. 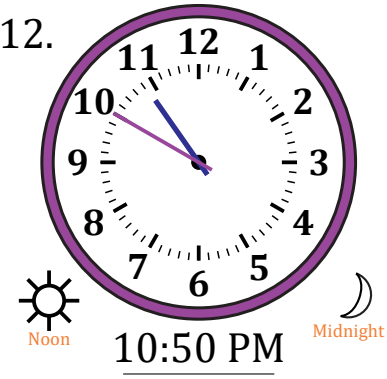

10:50 PM