






Sketching Time on Analog Clocks (G)




Name: _____




Date: _____

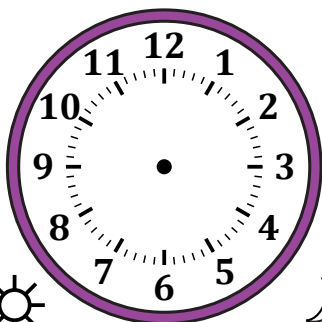


Sketch each time on the clock face above it.




1. 
Midnight  Noon 
2:15 AM


2. 
Noon  Midnight 
8:35 PM




3. 
Noon  Midnight 
2:30 PM




4. 
Midnight  Noon 
10:10 AM




5. 
Noon  Midnight 
12:05 PM




6. 
Noon  Midnight 
7:00 PM




7. 
Noon  Midnight 
5:20 PM

8. 
Midnight  Noon 
4:25 AM

9. 
Midnight  Noon 
7:55 AM

10. 
Midnight  Noon 
1:45 AM

11. 
Midnight  Noon 
8:40 AM

12. 
Noon  Midnight 
10:50 PM