Sketching Time on Analog Clocks (I)

Name: _____ Date: _____

Sketch each time on the clock face above it.

1.

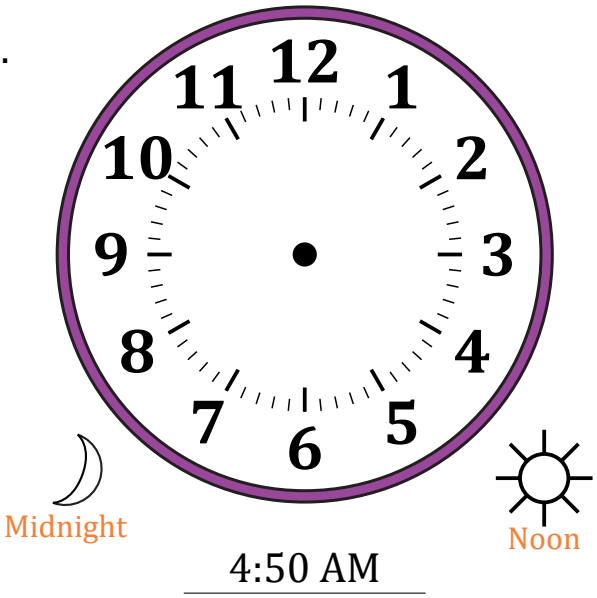

4:50 AM

2.

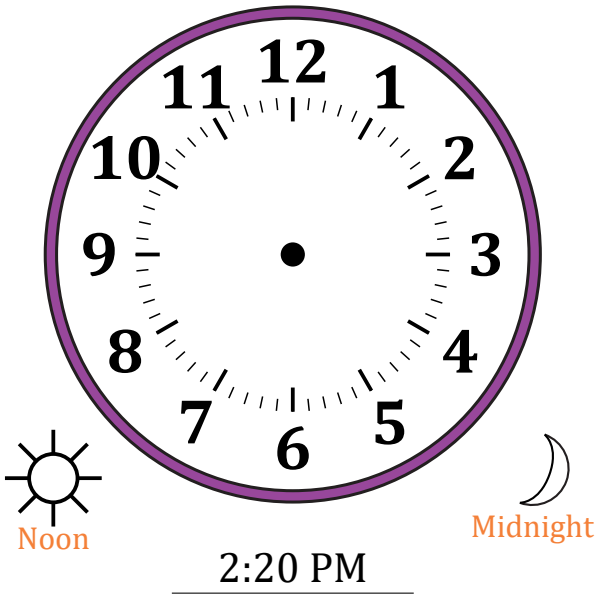

2:20 PM

3.

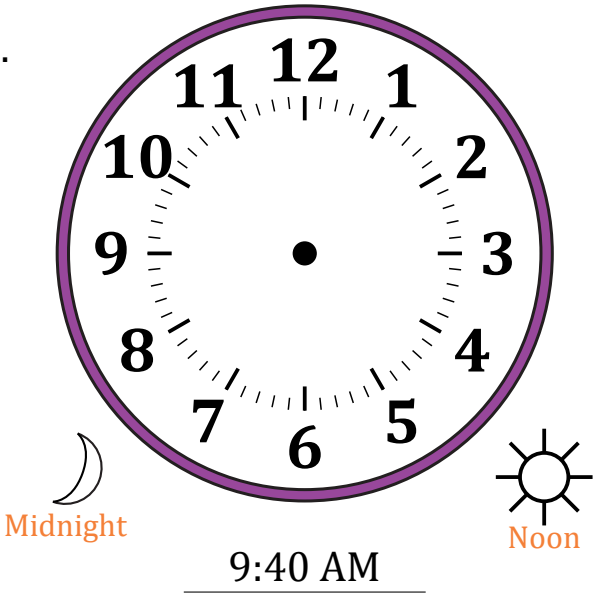

9:40 AM

4.

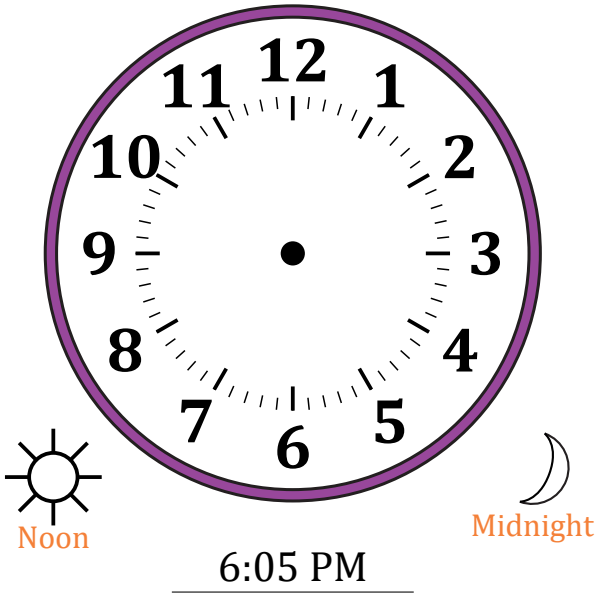

6:05 PM

Sketching Time on Analog Clocks (I) Answers

Name: _____ Date: _____

Sketch each time on the clock face above it.

1.

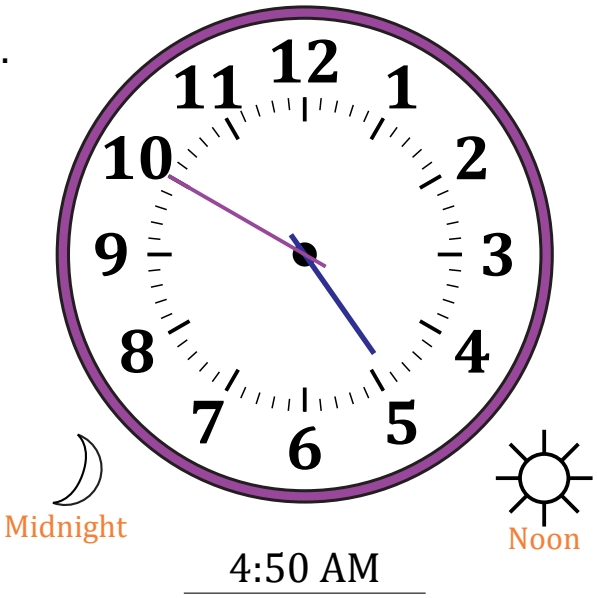

4:50 AM

2.

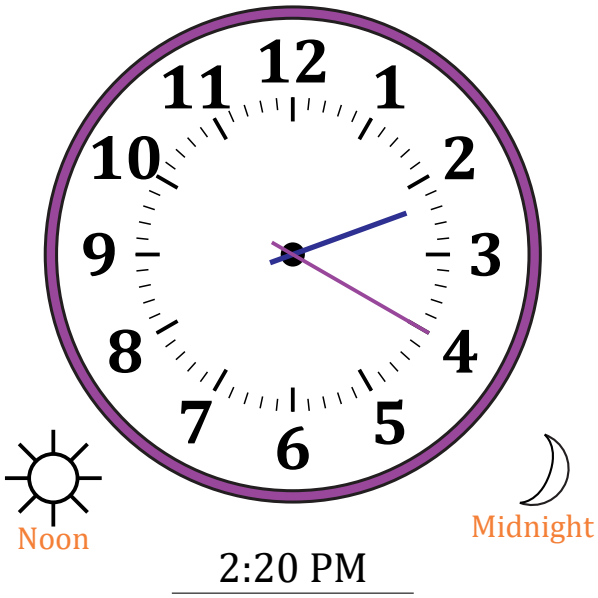

2:20 PM

3.

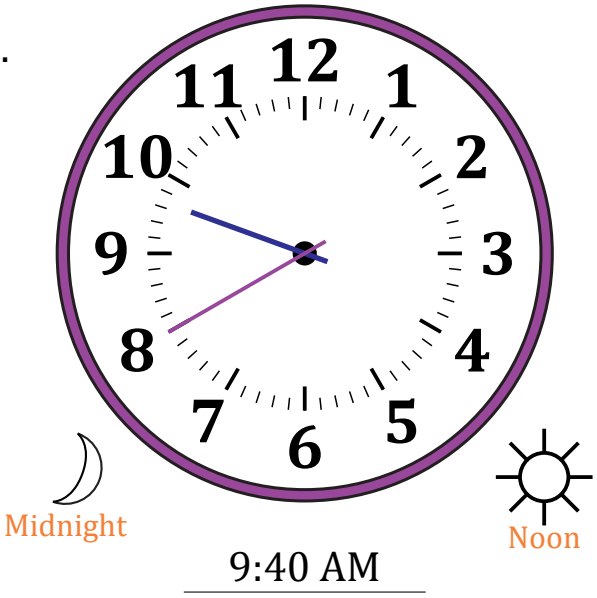

9:40 AM

4.

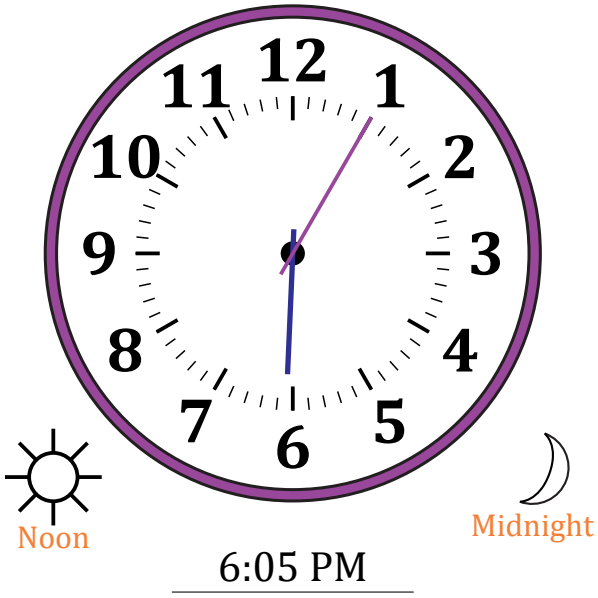

6:05 PM