# Sketching Time on Analog Clocks (A)

Name: _____ Date: _____

Sketch each time on the clock face above it.

1.

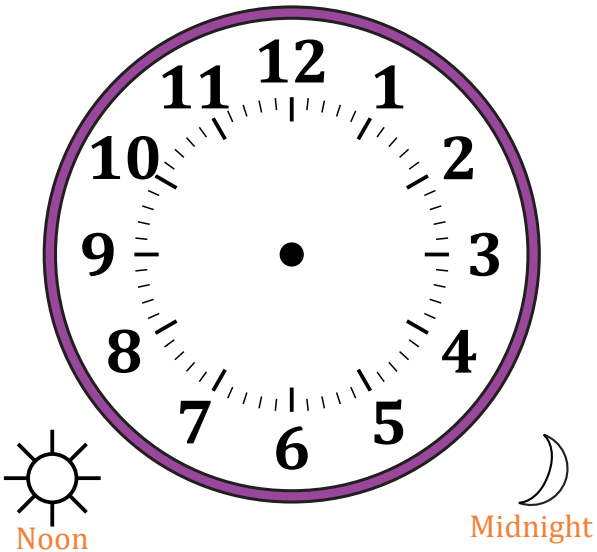


2:35 PM

2.

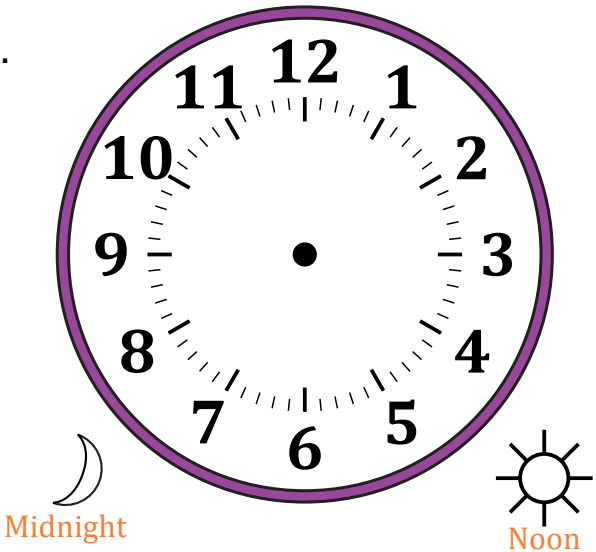


11:55 AM

3.

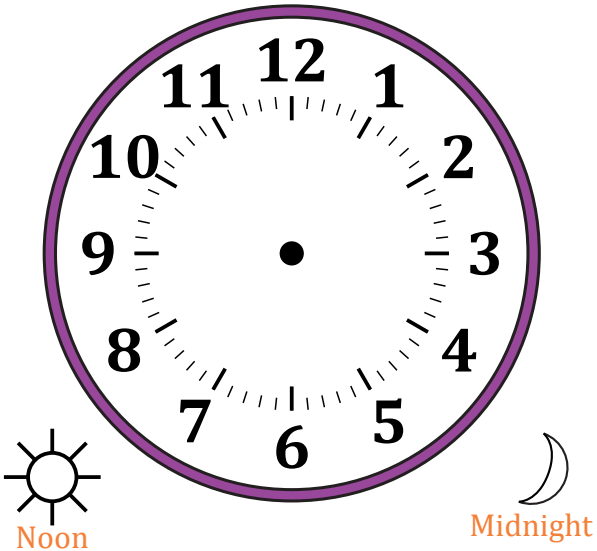


7:20 PM

4.

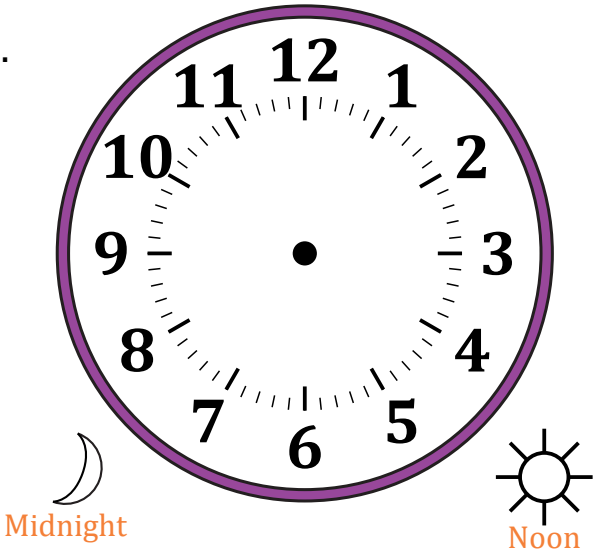


1:10 AM

# Sketching Time on Analog Clocks (A) Answers

Name: _____ Date: _____

Sketch each time on the clock face above it.

1.

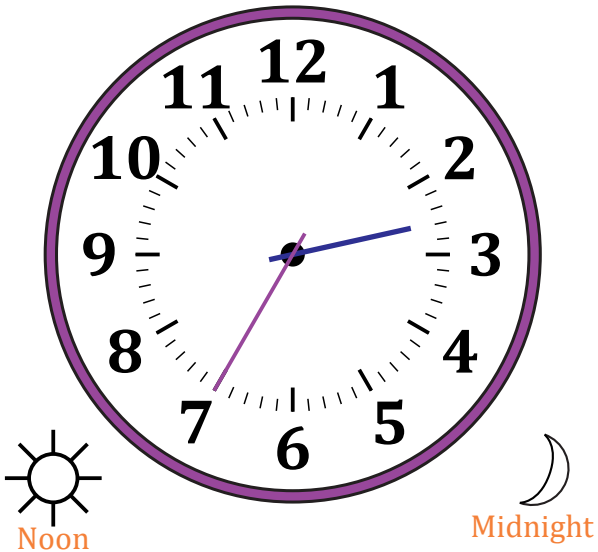


2:35 PM

2.

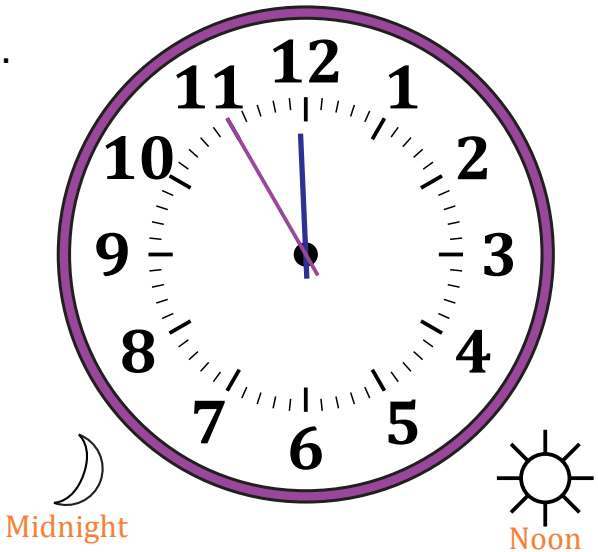


11:55 AM

3.

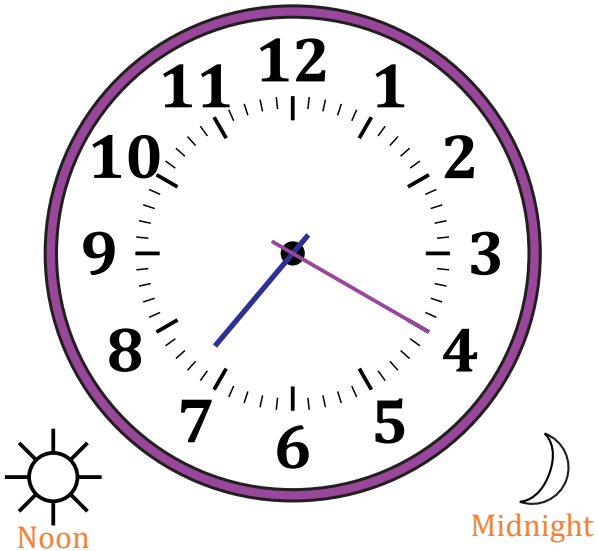


7:20 PM

4.

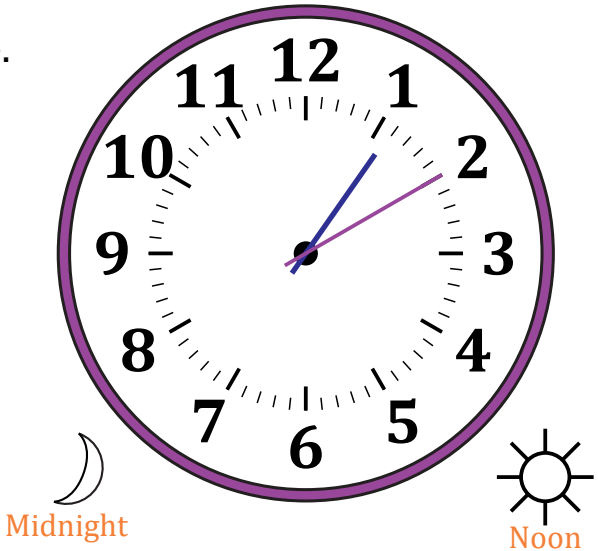


1:10 AM

# Sketching Time on Analog Clocks (B)

Name: _____ Date: _____

Sketch each time on the clock face above it.

1.

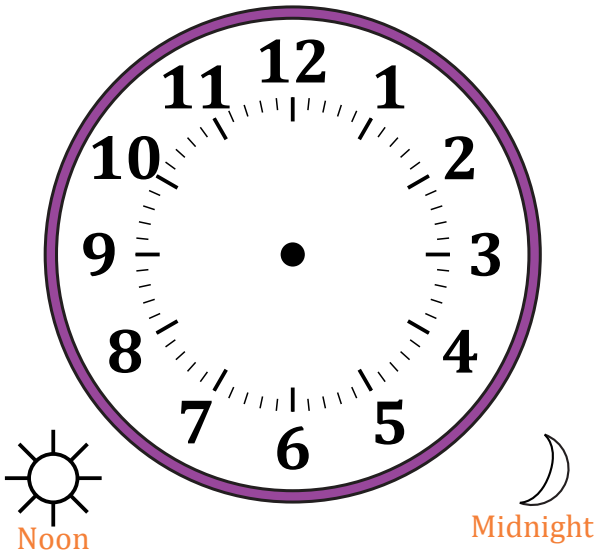


12:00 PM

2.

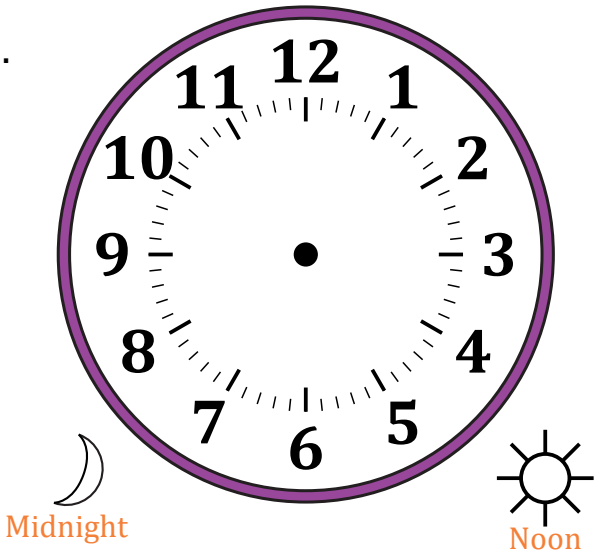


9:30 AM

3.

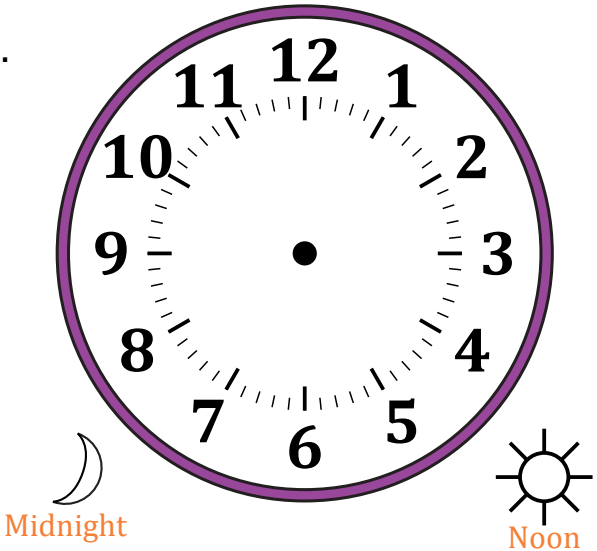


4:25 AM

4.

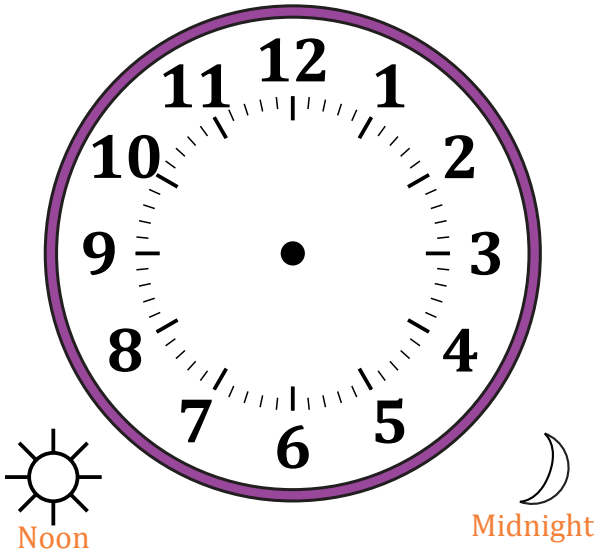


8:50 PM

# Sketching Time on Analog Clocks (B) Answers

Name: _____ Date: _____

Sketch each time on the clock face above it.

1.

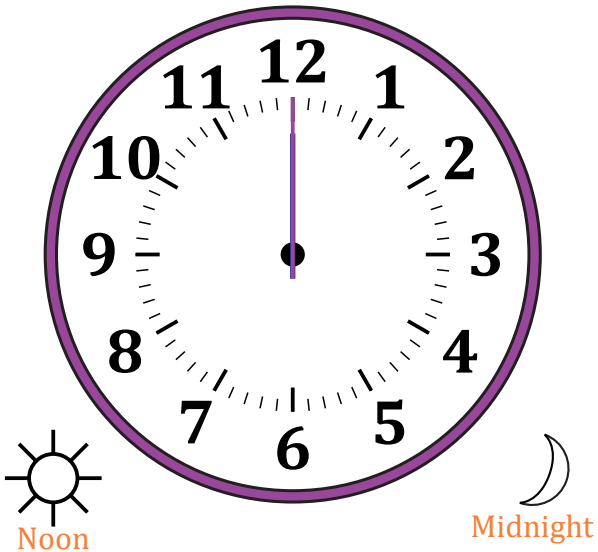


12:00 PM

2.

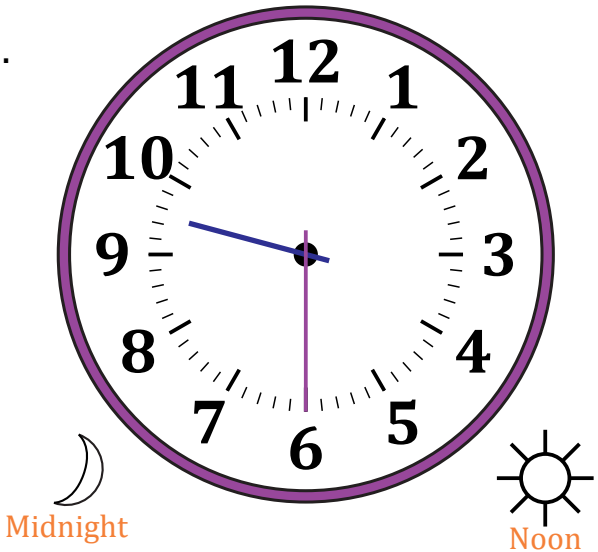


9:30 AM

3.

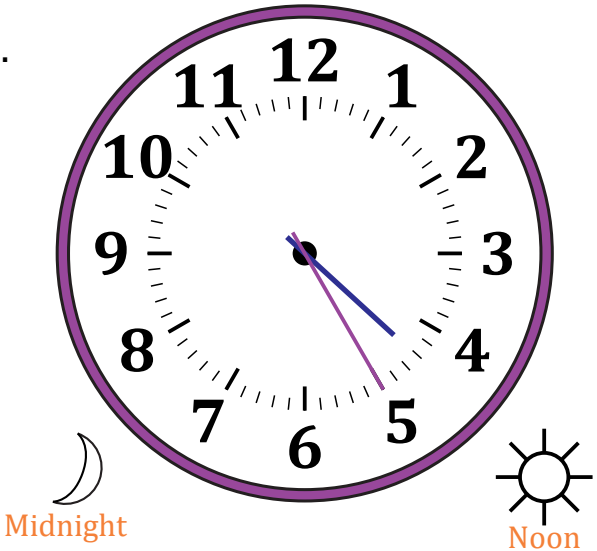


4:25 AM

4.

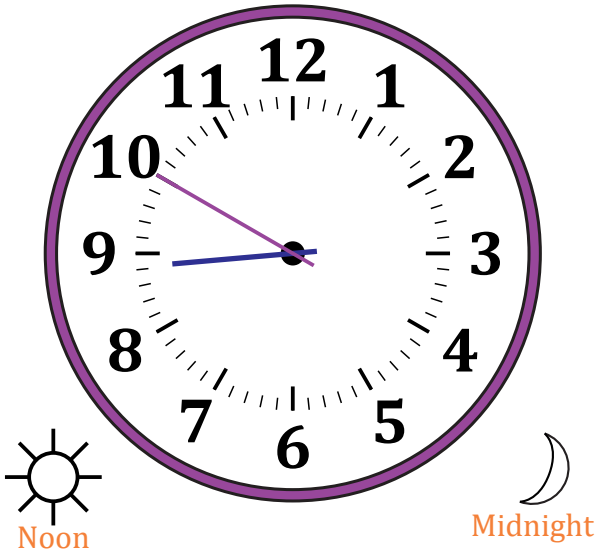


8:50 PM

# Sketching Time on Analog Clocks (C)

Name: _____ Date: _____

Sketch each time on the clock face above it.

1.

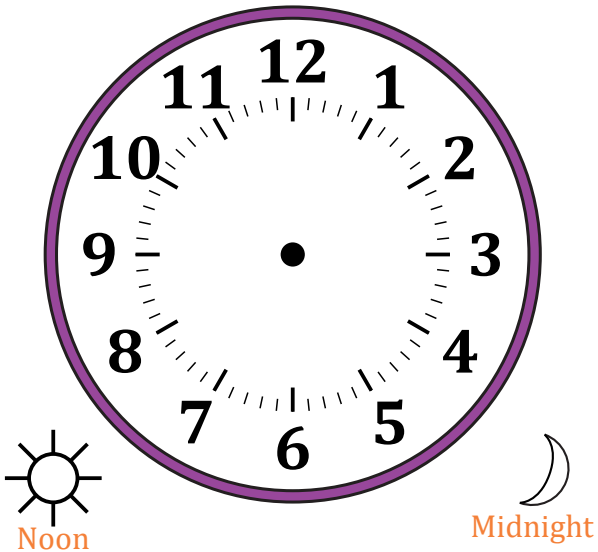


4:05 PM

2.

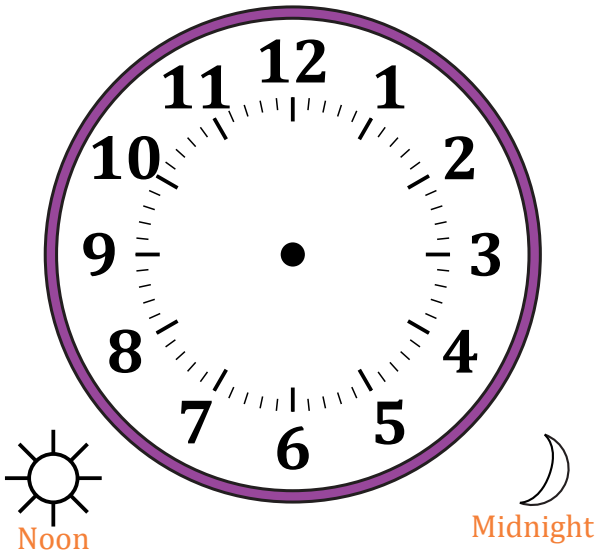


11:30 PM

3.

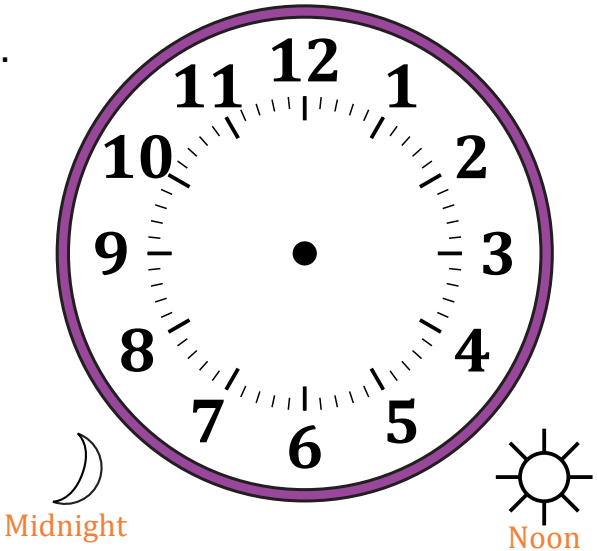


9:55 AM

4.

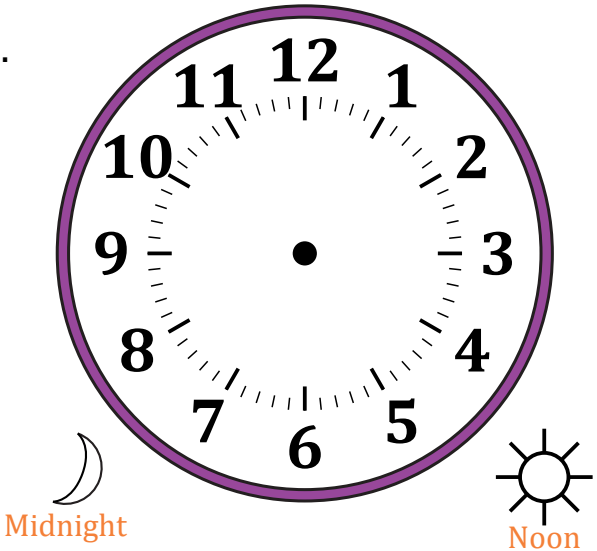


4:25 AM

# Sketching Time on Analog Clocks (C) Answers

Name: _____ Date: _____

Sketch each time on the clock face above it.

1.

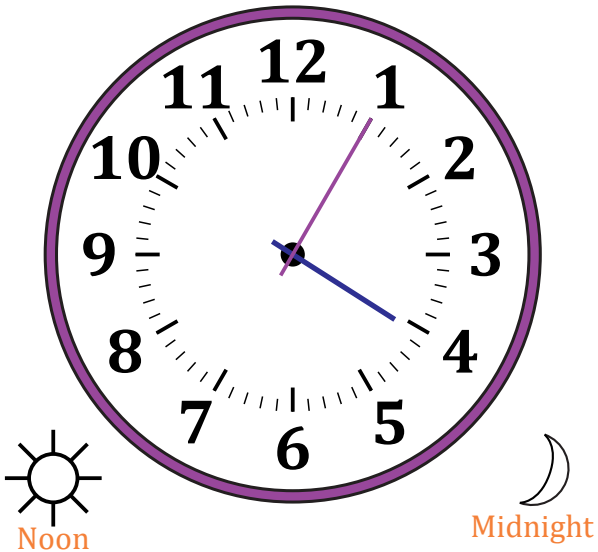


4:05 PM

2.

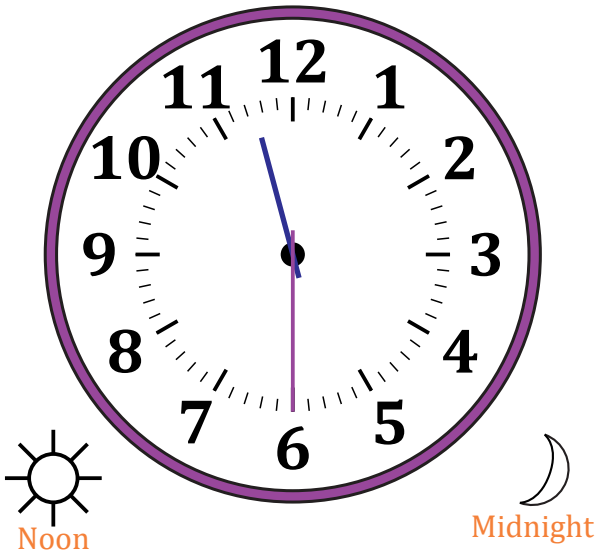


11:30 PM

3.

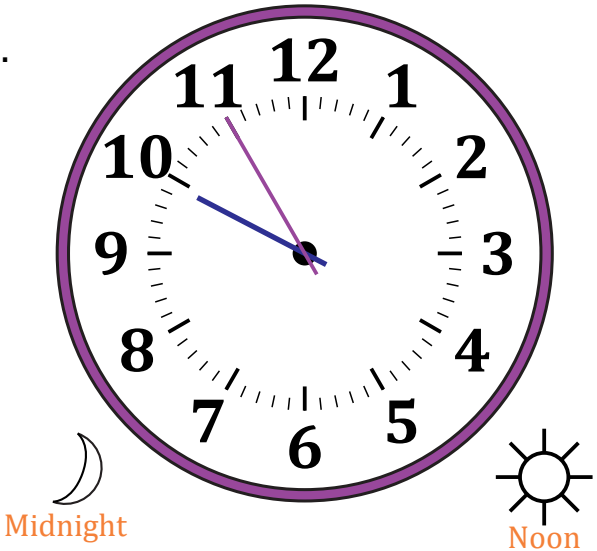


9:55 AM

4.

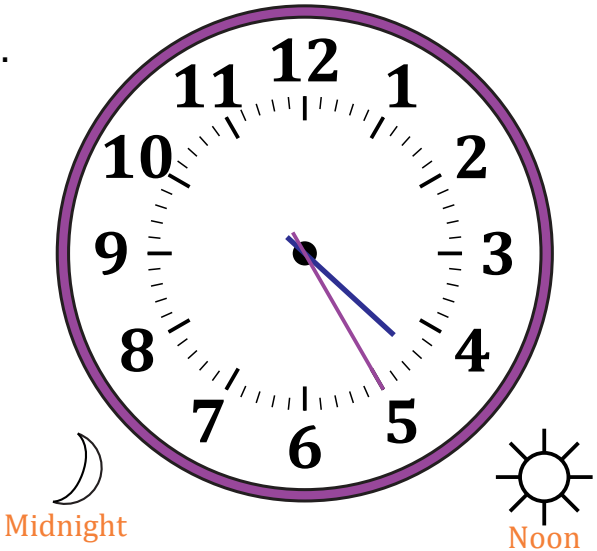


4:25 AM

# Sketching Time on Analog Clocks (D)

Name: _____ Date: _____

Sketch each time on the clock face above it.

1.

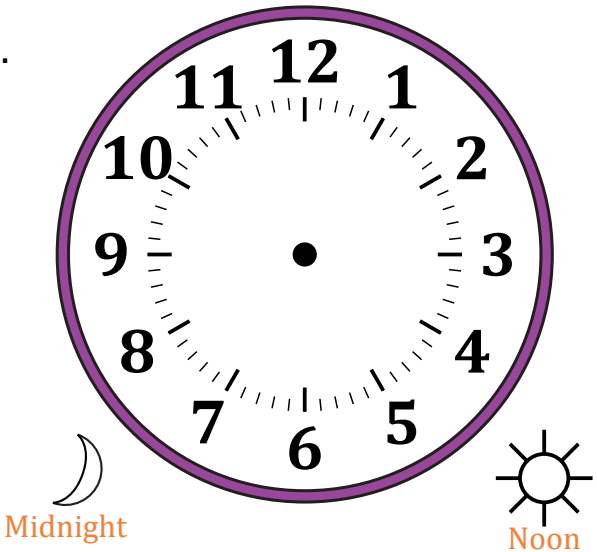


7:55 AM

2.

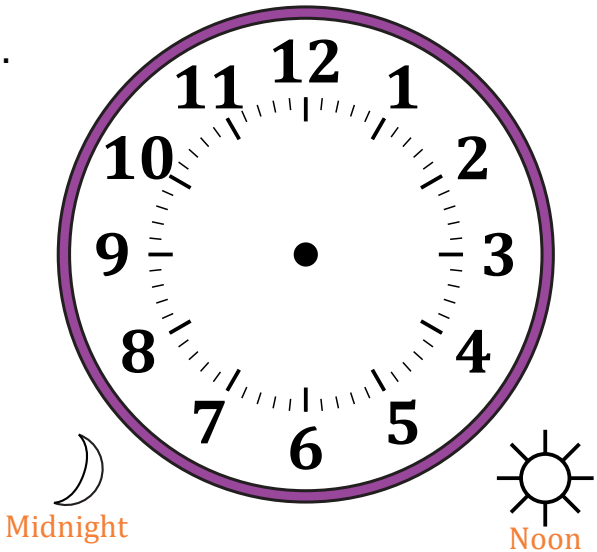


3:20 AM

3.

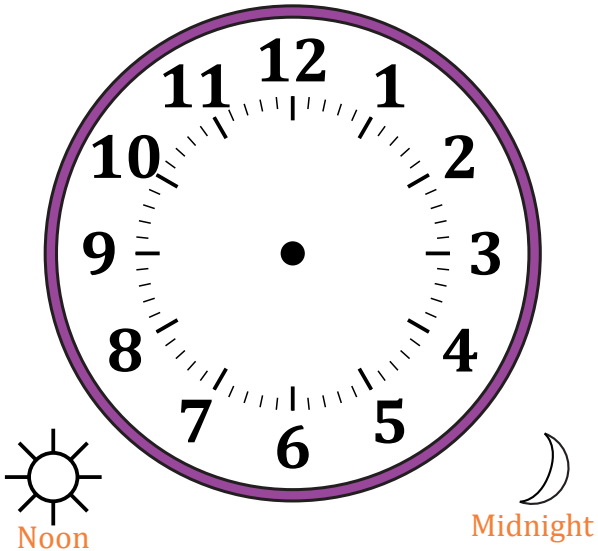


2:05 PM

4.

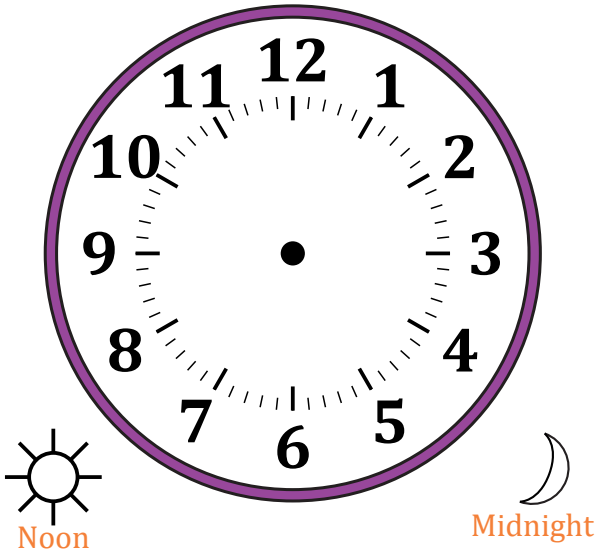


8:30 PM

# Sketching Time on Analog Clocks (D) Answers

Name: _____ Date: _____

Sketch each time on the clock face above it.

1.

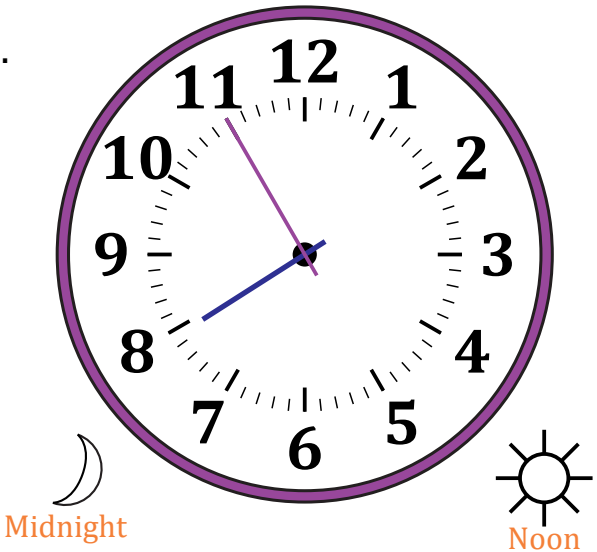


7:55 AM

2.

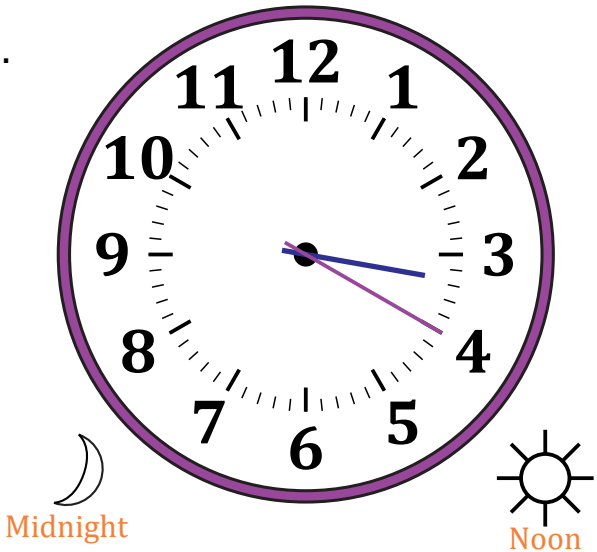


3:20 AM

3.

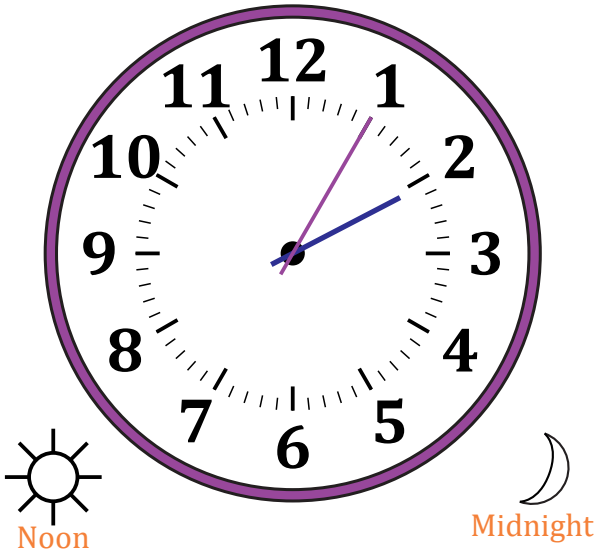


2:05 PM

4.

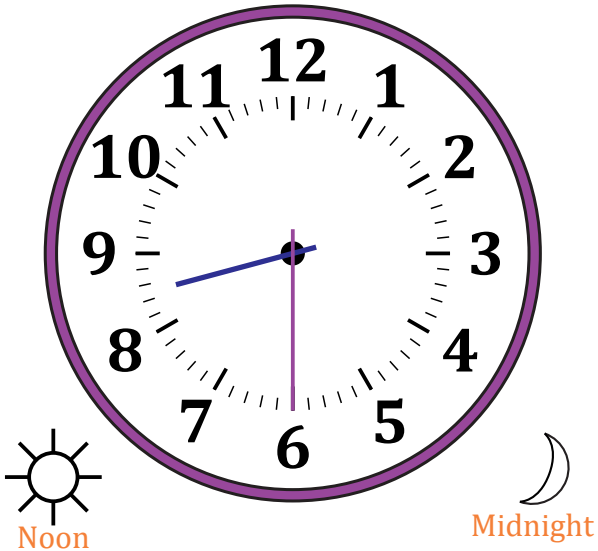


8:30 PM

# Sketching Time on Analog Clocks (E)

Name: _____ Date: _____

Sketch each time on the clock face above it.

1.

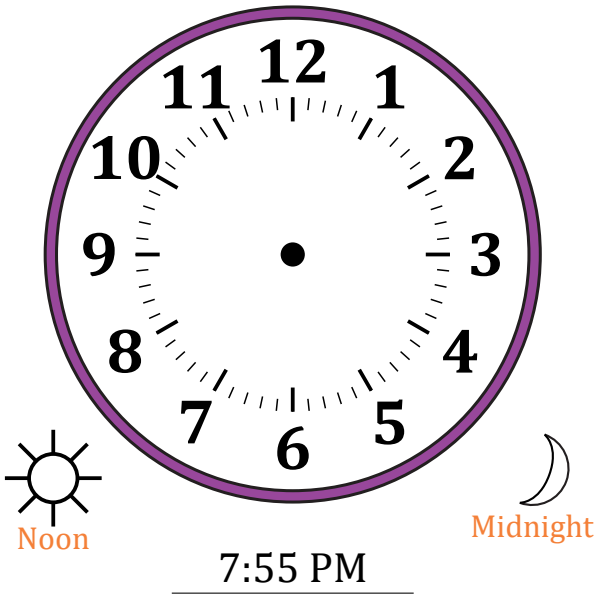


7:55 PM

2.

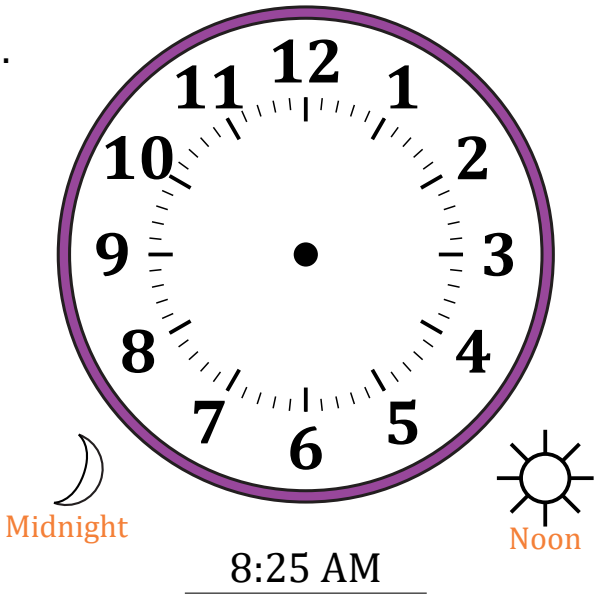


8:25 AM

3.

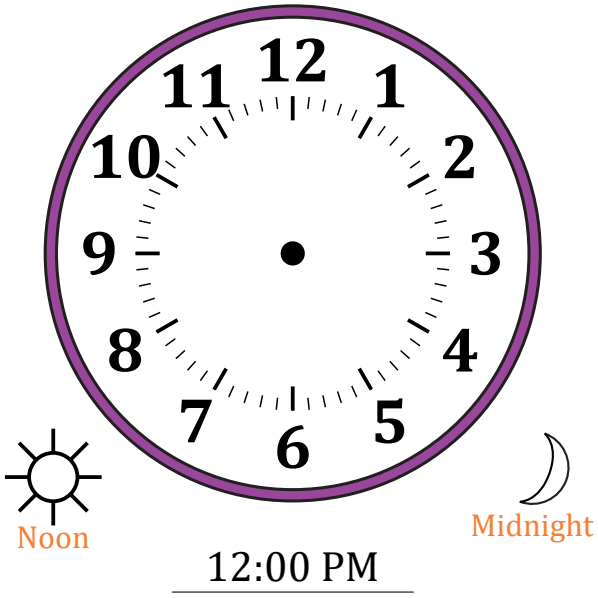


12:00 PM

4.

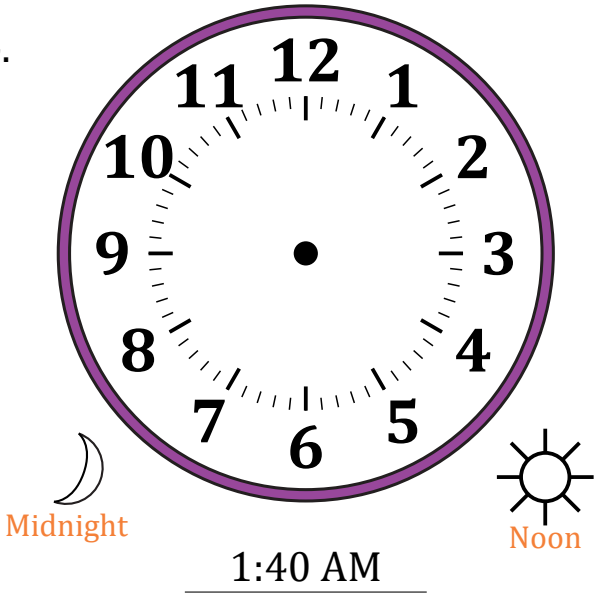


1:40 AM

# Sketching Time on Analog Clocks (E) Answers

Name: _____ Date: _____

Sketch each time on the clock face above it.

1.

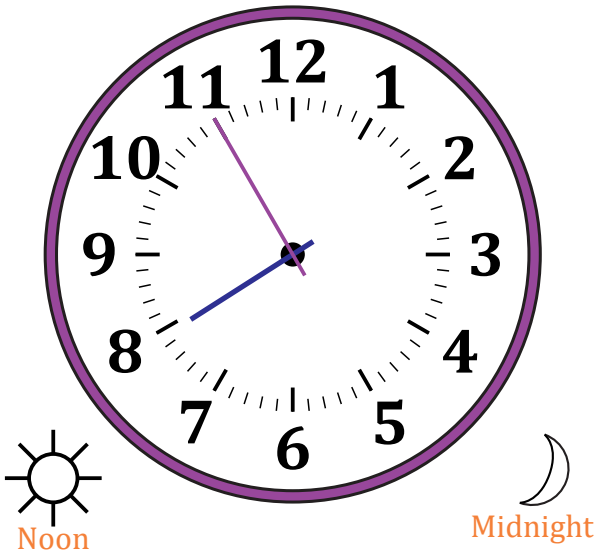


7:55 PM

2.

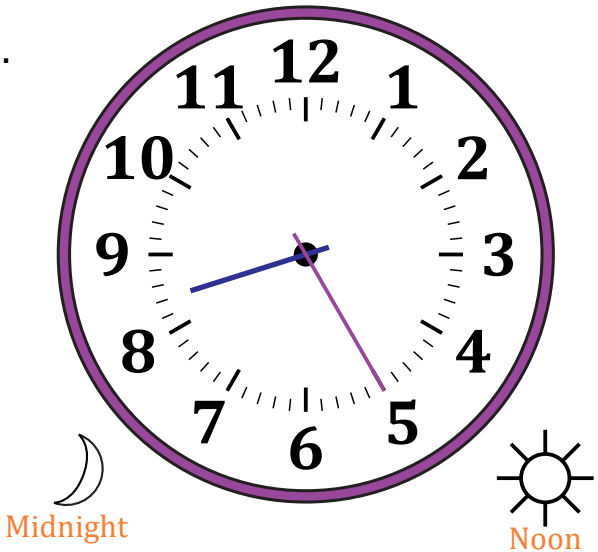


8:25 AM

3.

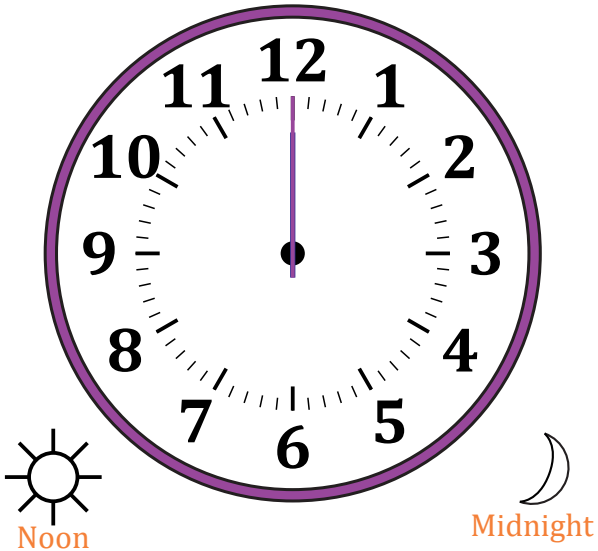


12:00 PM

4.

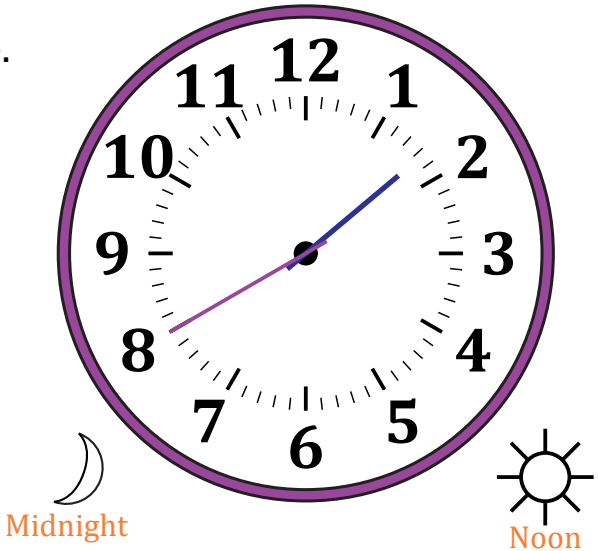


1:40 AM

# Sketching Time on Analog Clocks (F)

Name: _____ Date: _____

Sketch each time on the clock face above it.

1.

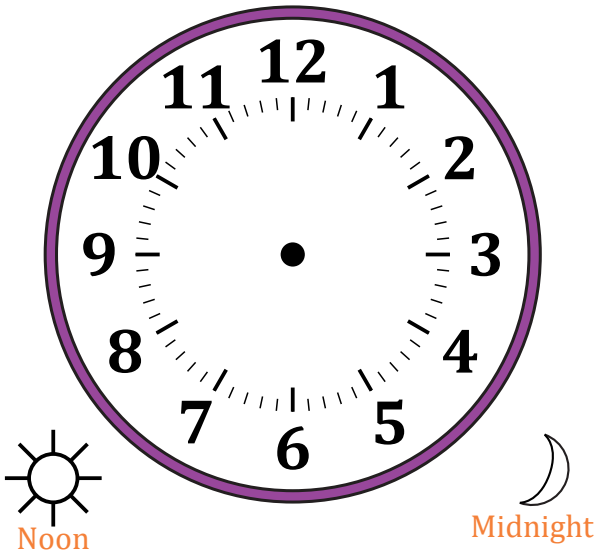


2:50 PM

2.

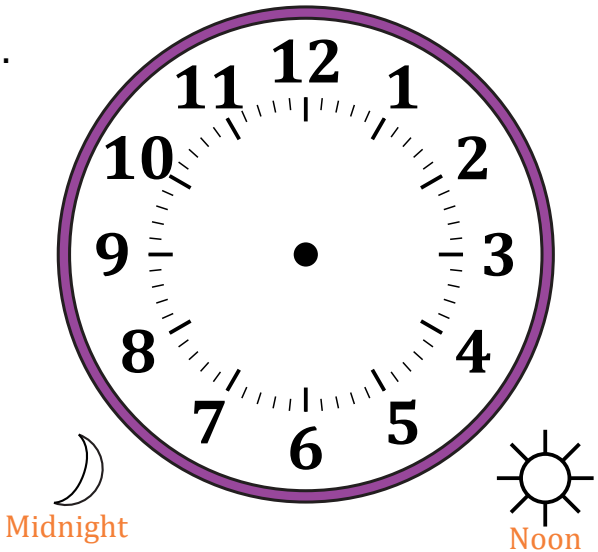


1:30 AM

3.

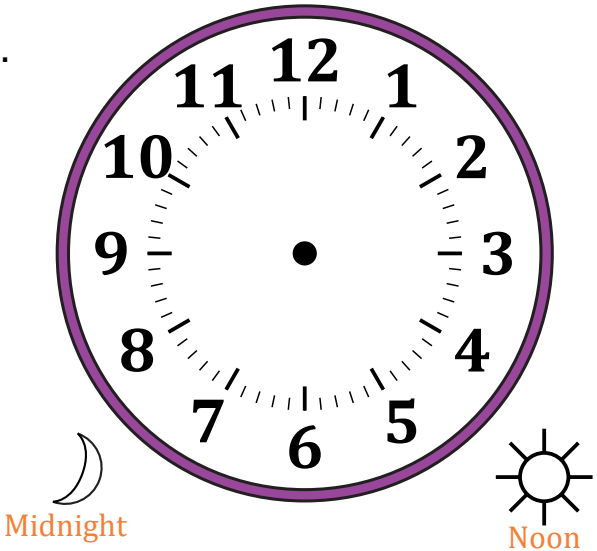


8:25 AM

4.

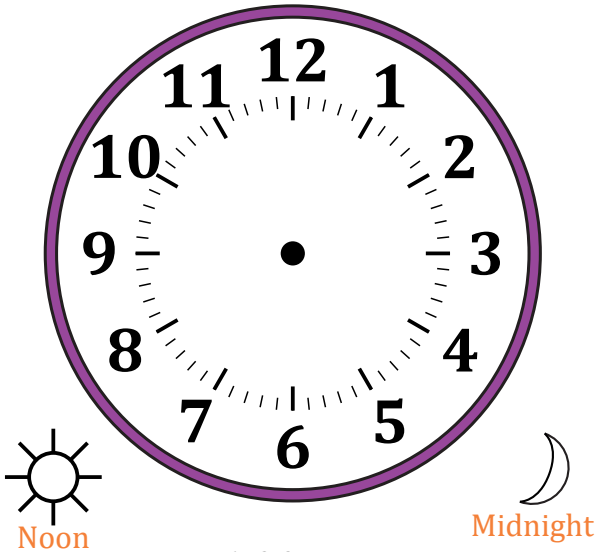


6:00 PM

# Sketching Time on Analog Clocks (F) Answers

Name: _____ Date: _____

Sketch each time on the clock face above it.

1.

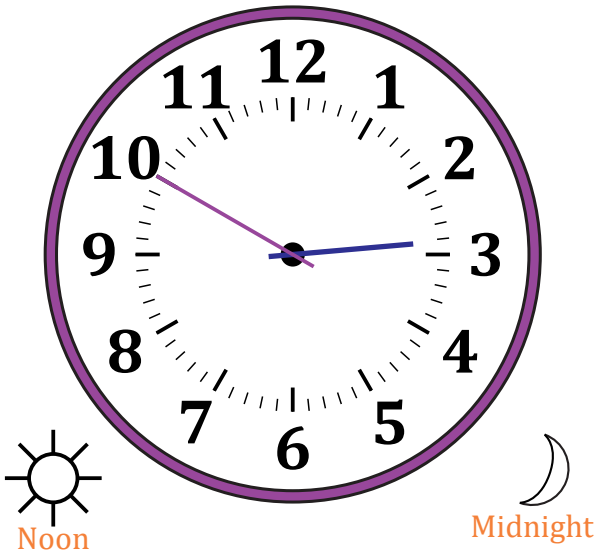


2:50 PM

2.

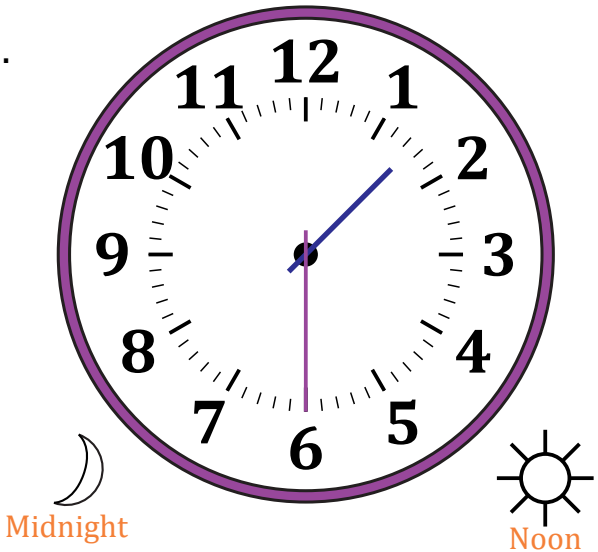


1:30 AM

3.

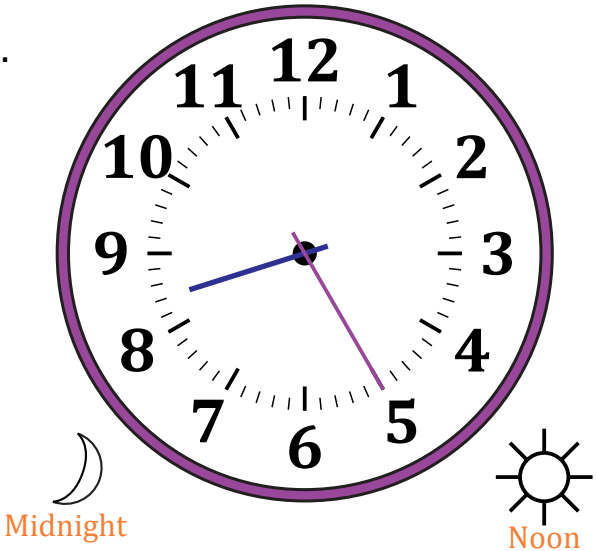


8:25 AM

4.

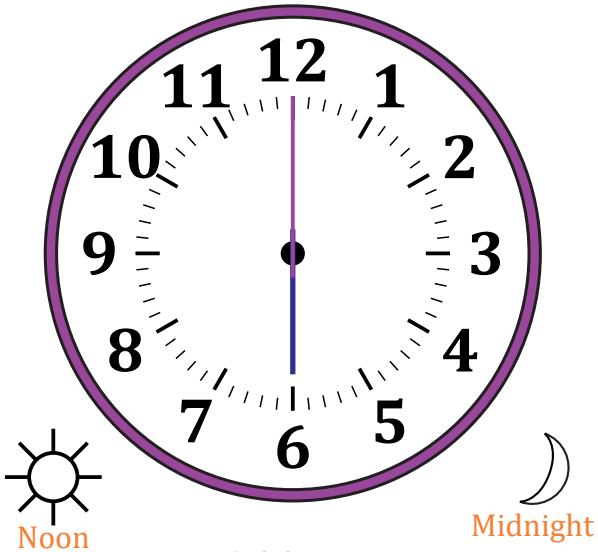


6:00 PM

# Sketching Time on Analog Clocks (G)

Name: _____ Date: _____

Sketch each time on the clock face above it.

1.

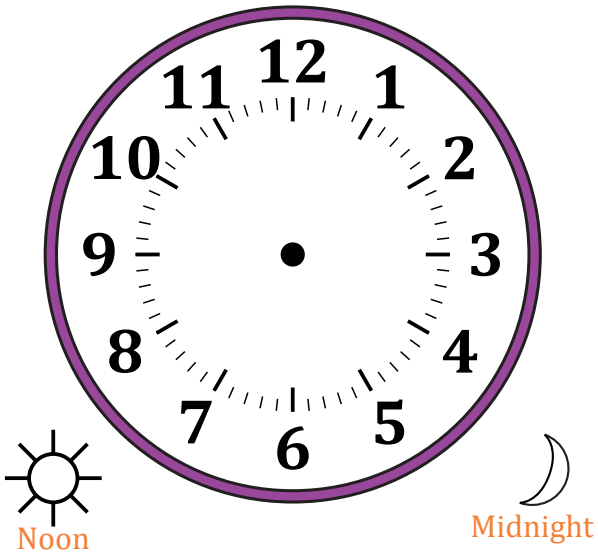


4:15 PM

2.

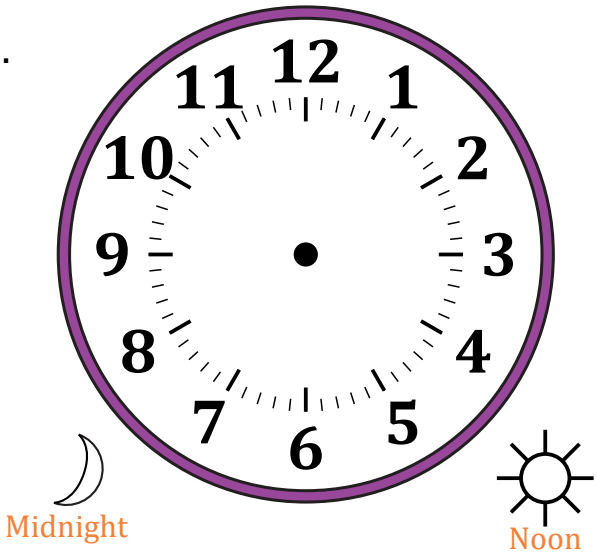


11:40 AM

3.

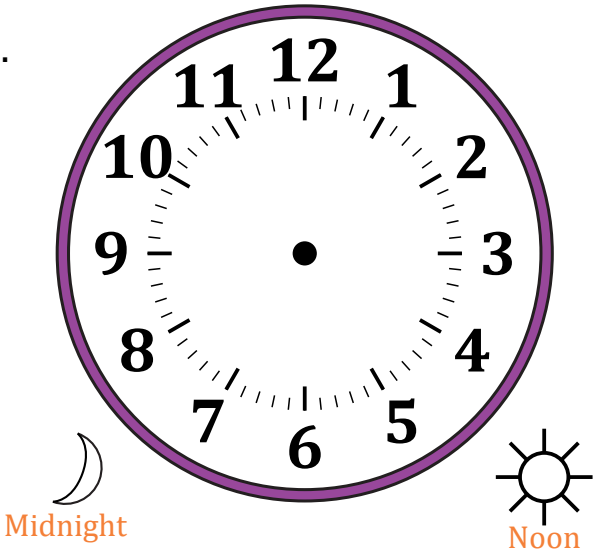


3:45 AM

4.

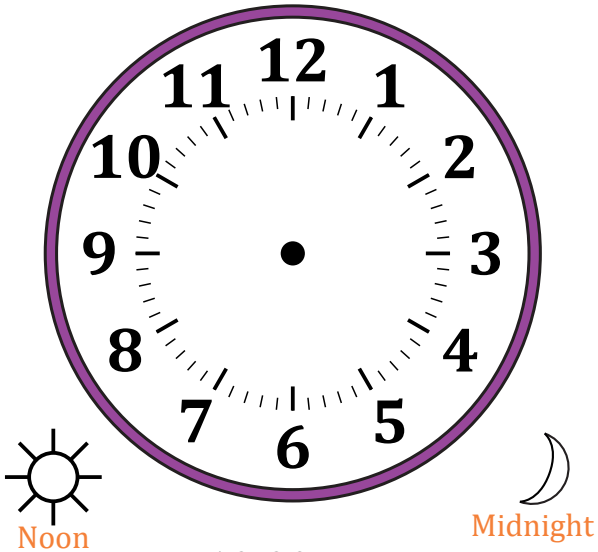


10:00 PM

# Sketching Time on Analog Clocks (G) Answers

Name: _____ Date: _____

Sketch each time on the clock face above it.

1.

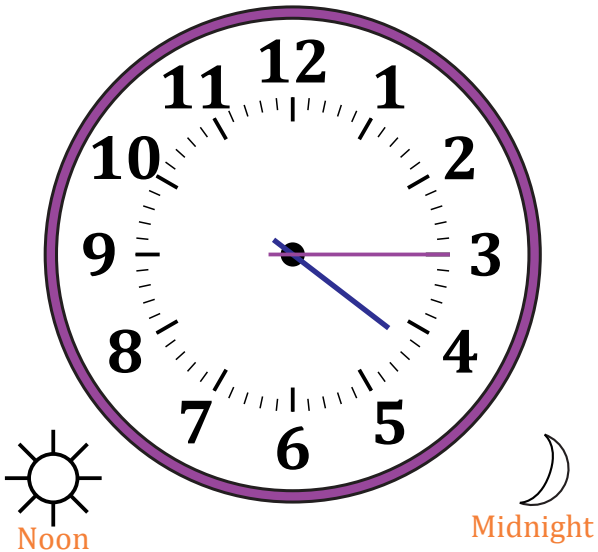


4:15 PM

2.

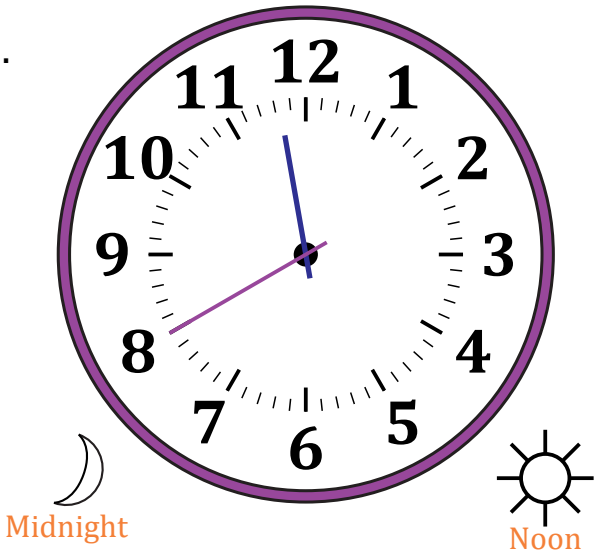


11:40 AM

3.

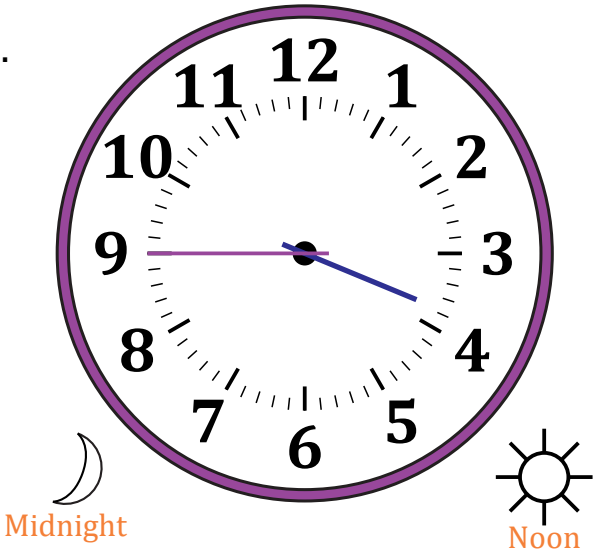


3:45 AM

4.

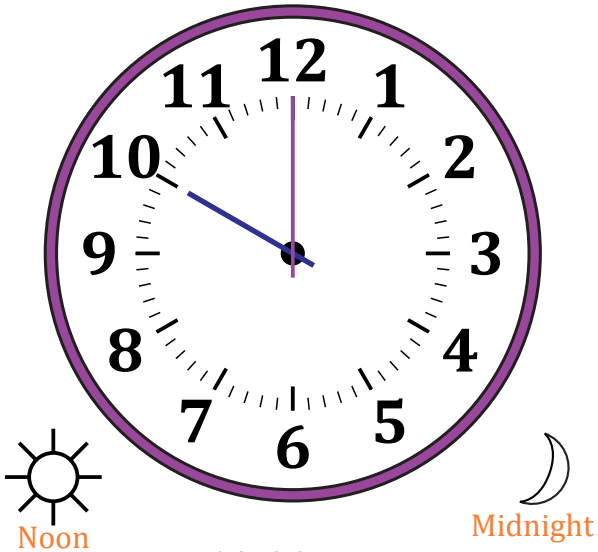


10:00 PM

# Sketching Time on Analog Clocks (H)

Name: _____ Date: _____

Sketch each time on the clock face above it.

1.

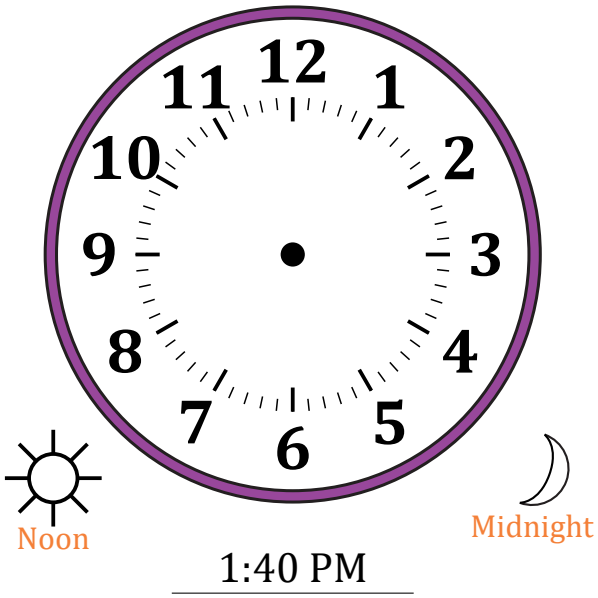


1:40 PM

2.

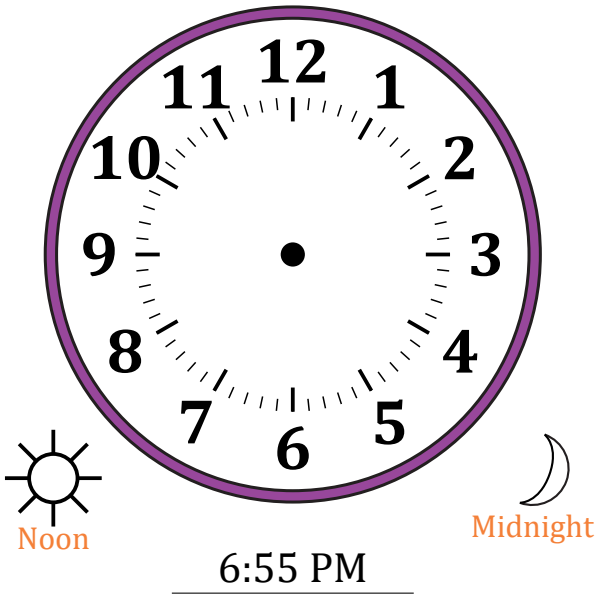


6:55 PM

3.

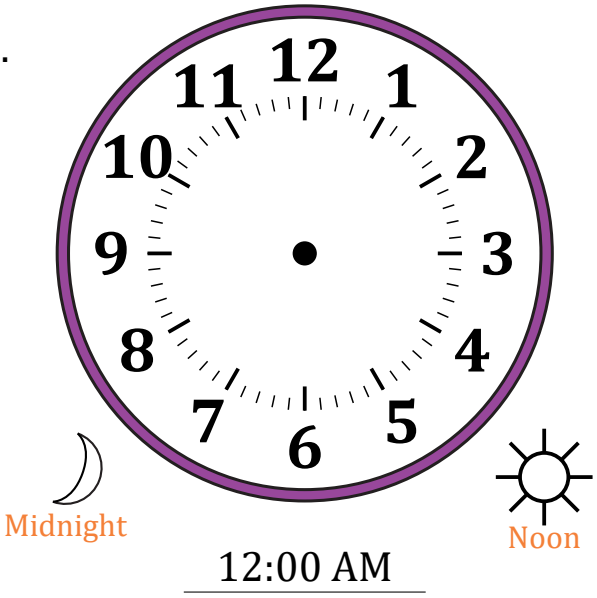


12:00 AM

4.

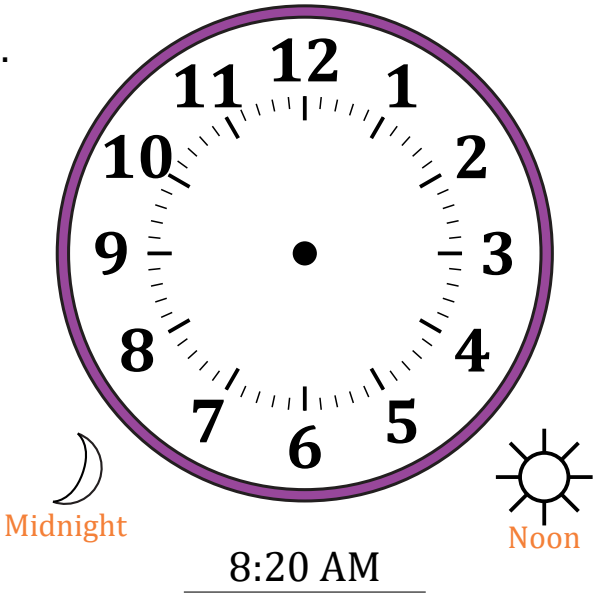


8:20 AM

# Sketching Time on Analog Clocks (H) Answers

Name: _____ Date: _____

Sketch each time on the clock face above it.

1.

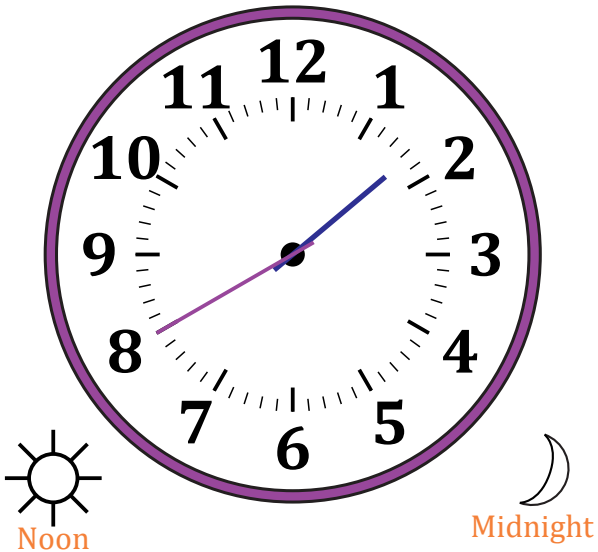


1:40 PM

2.

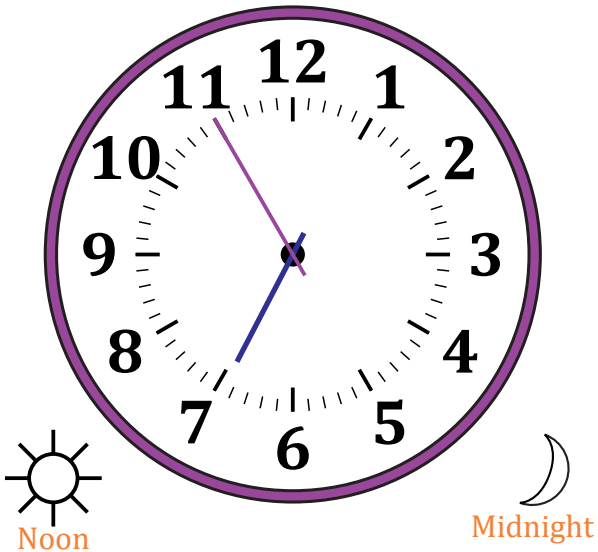


6:55 PM

3.

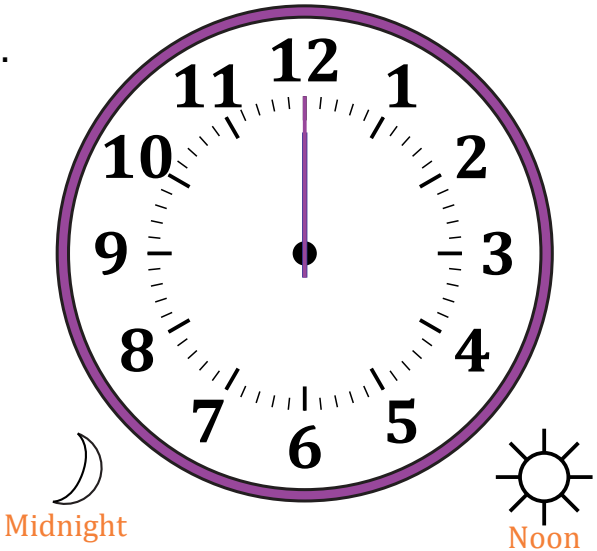


12:00 AM

4.

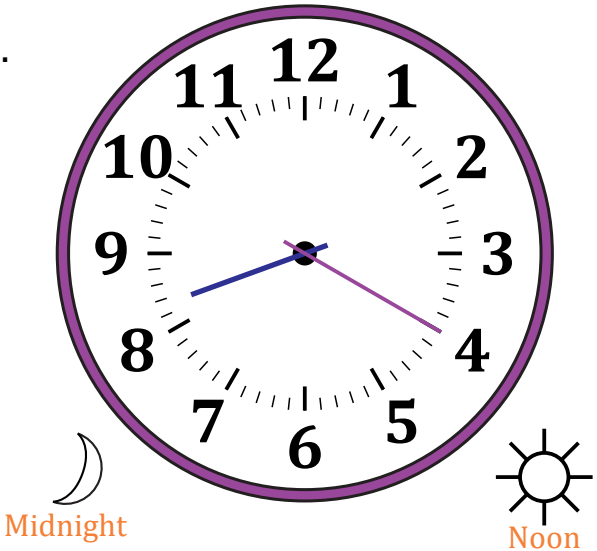


8:20 AM

# Sketching Time on Analog Clocks (I)

Name: _____ Date: _____

Sketch each time on the clock face above it.

1.

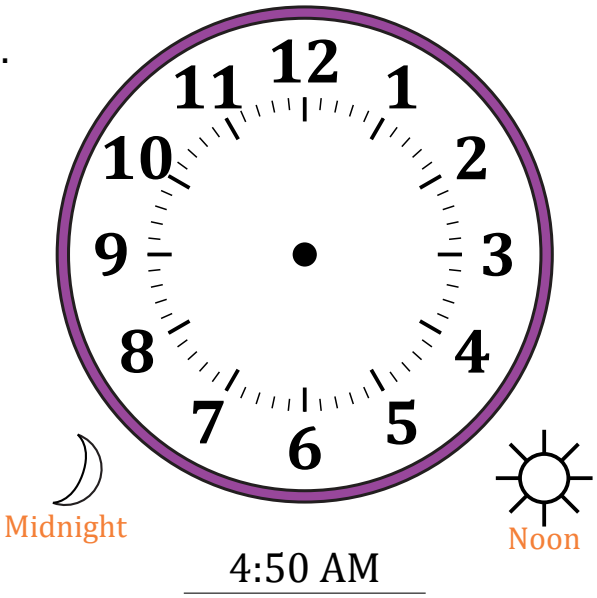


4:50 AM

2.

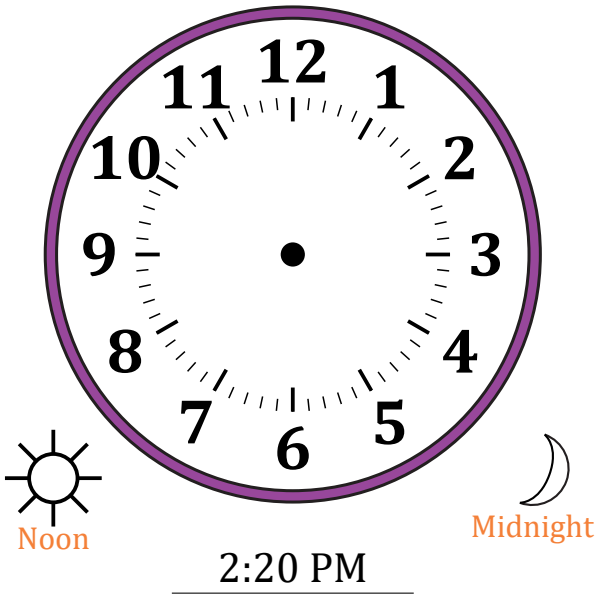


2:20 PM

3.

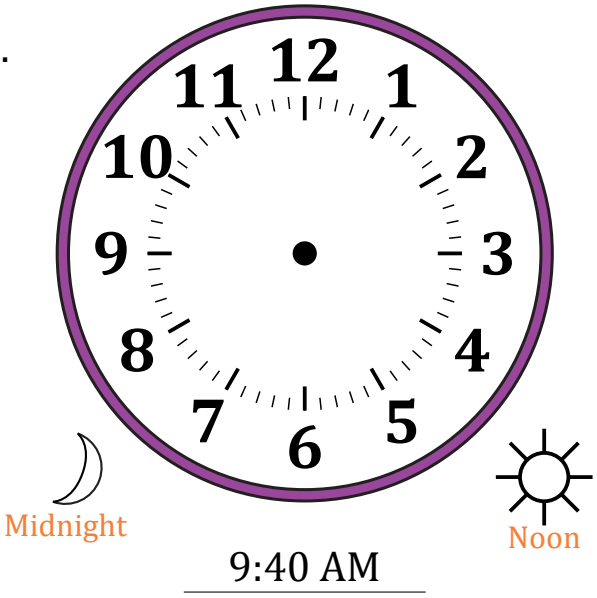


9:40 AM

4.

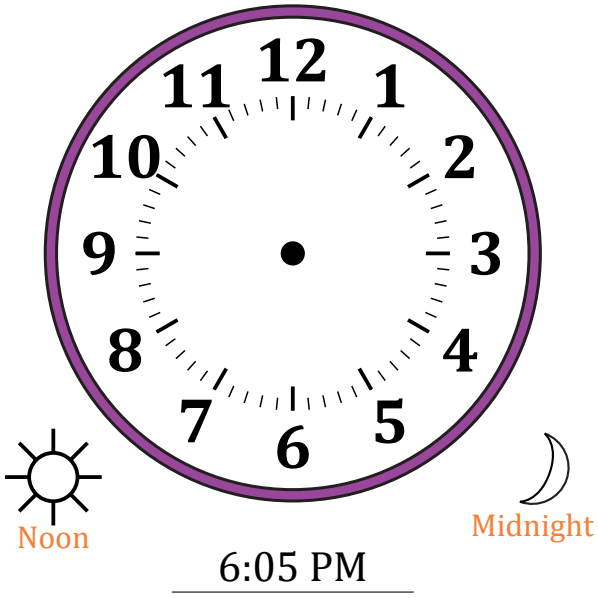


6:05 PM

# Sketching Time on Analog Clocks (I) Answers

Name: _____ Date: _____

Sketch each time on the clock face above it.

1.

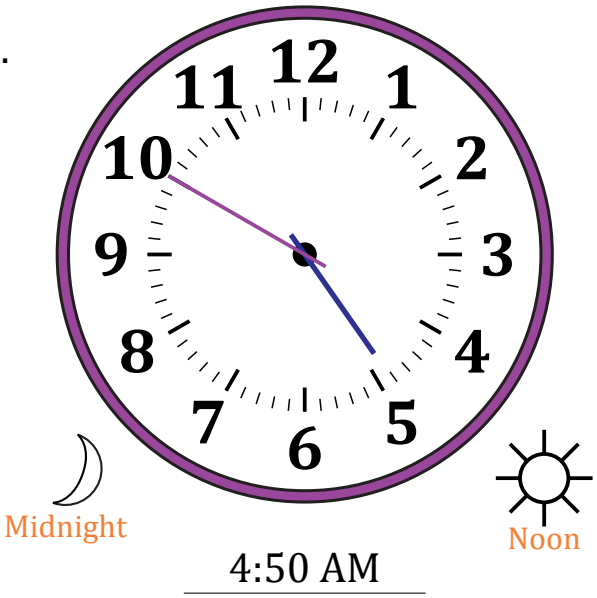


4:50 AM

2.

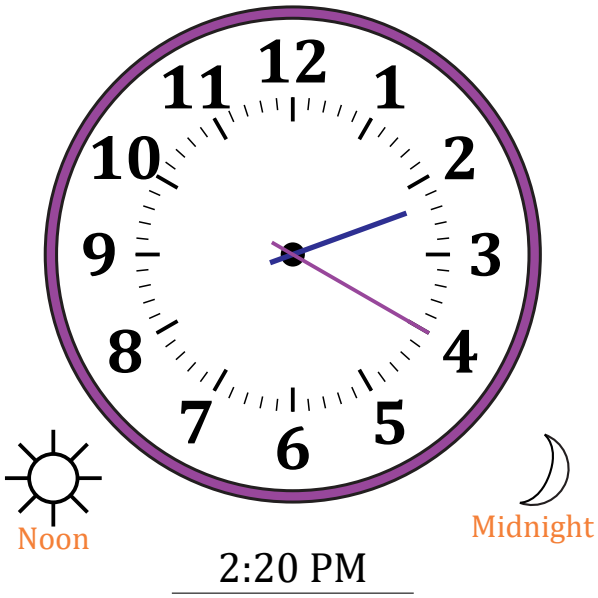


2:20 PM

3.

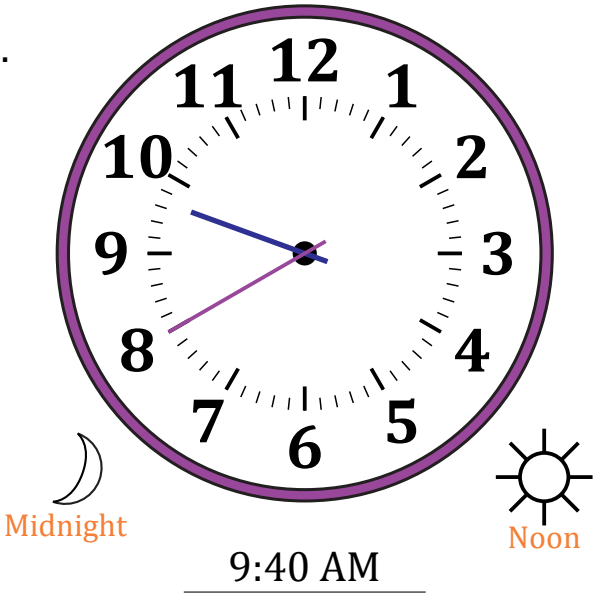


9:40 AM

4.

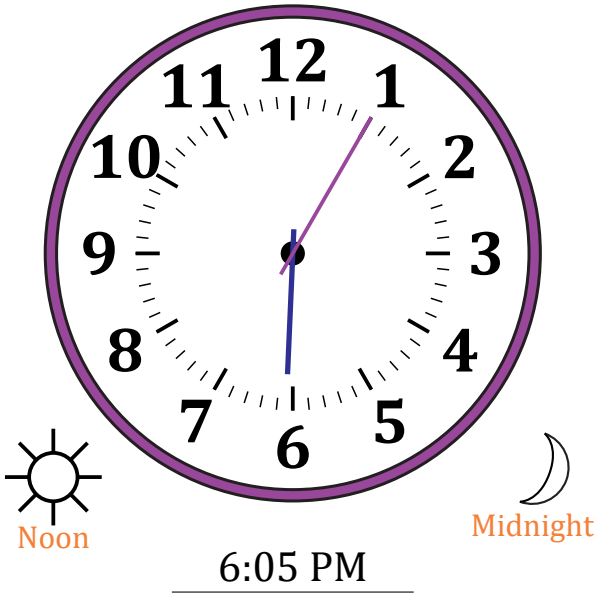


6:05 PM

# Sketching Time on Analog Clocks (J)

Name: _____ Date: _____

Sketch each time on the clock face above it.

1.

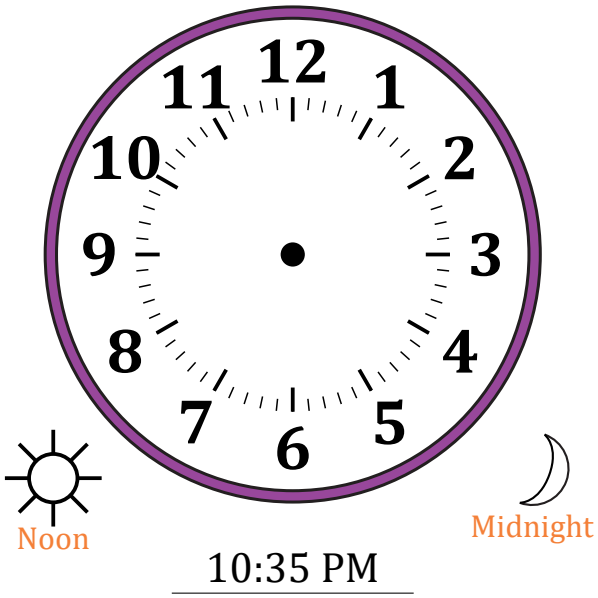


10:35 PM

2.

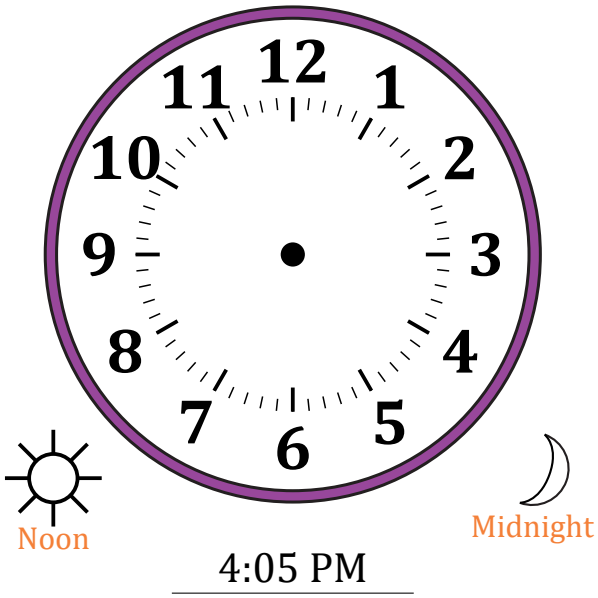


4:05 PM

3.

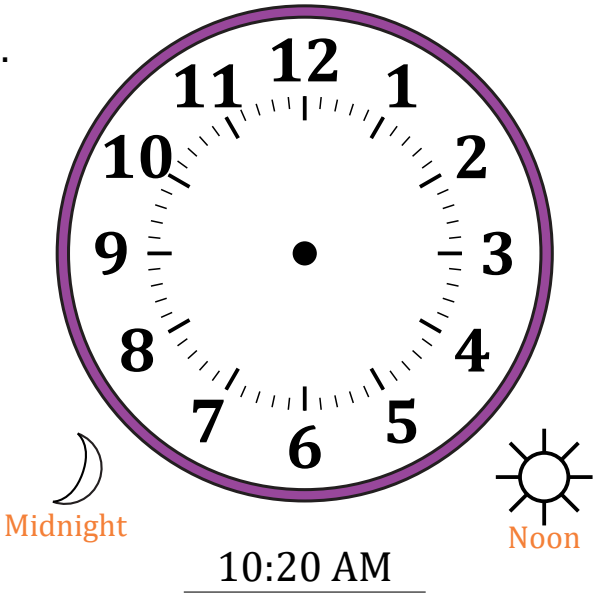


10:20 AM

4.

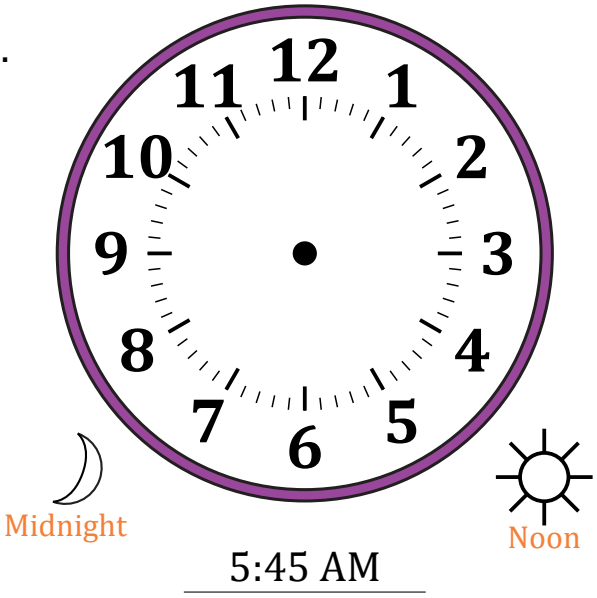


5:45 AM

# Sketching Time on Analog Clocks (J) Answers

Name: _____ Date: _____

Sketch each time on the clock face above it.

1.

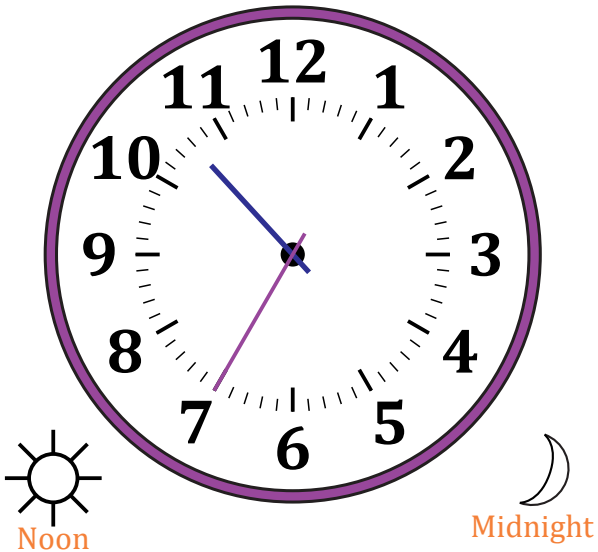


10:35 PM

2.

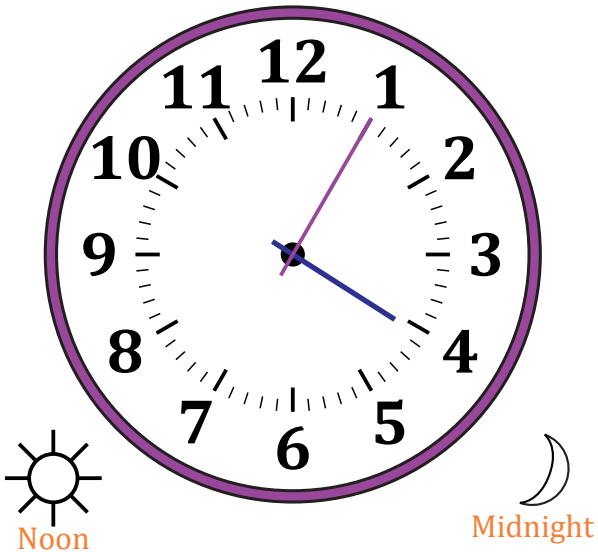


4:05 PM

3.

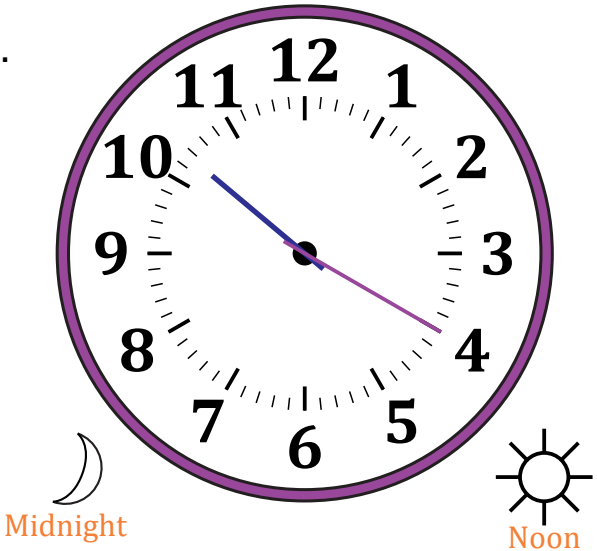


10:20 AM

4.

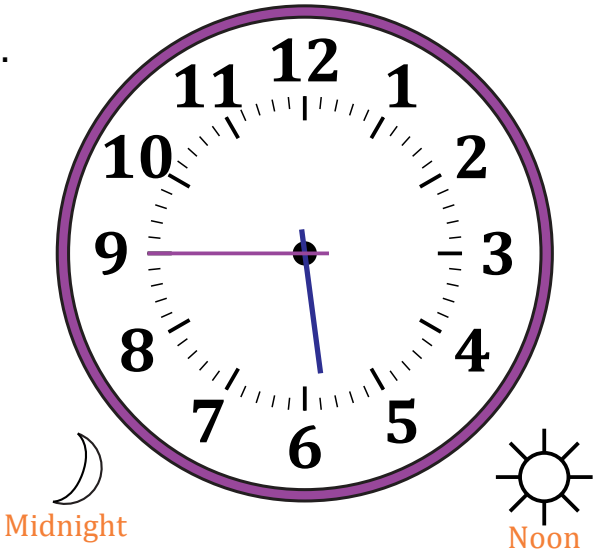


5:45 AM