Sketching Time on Analog Clocks (D)

Name: _____ Date: _____

Sketch each time on the clock face above it.

1. 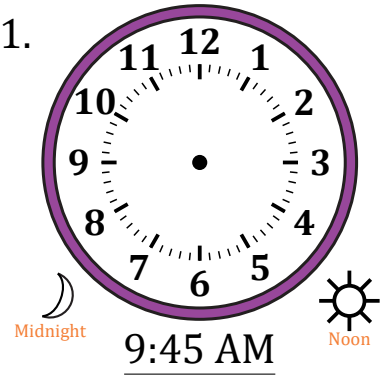

9:45 AM

2. 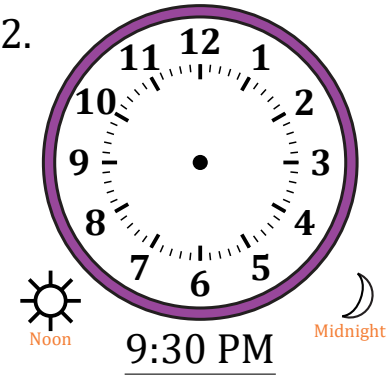

9:30 PM

3. 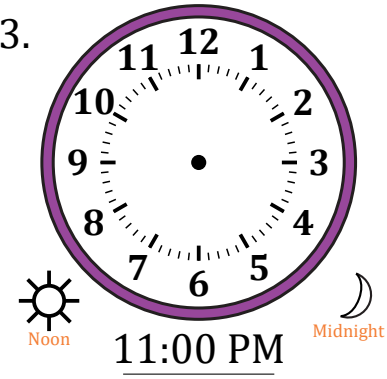

11:00 PM

4. 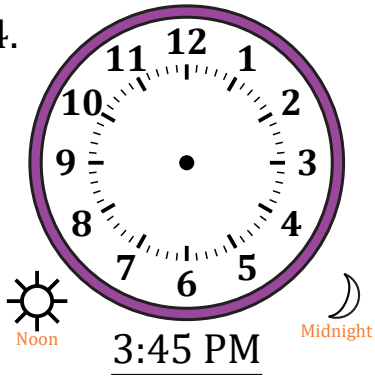

3:45 PM

5. 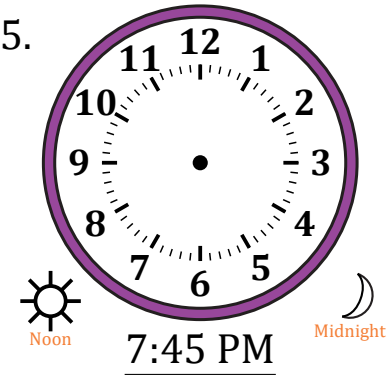

7:45 PM

6. 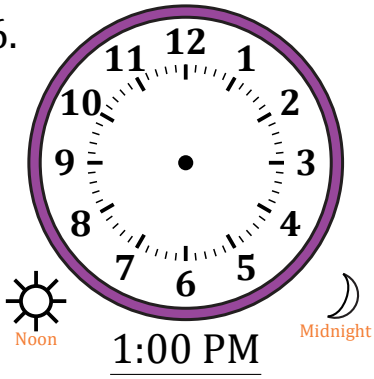

1:00 PM

7. 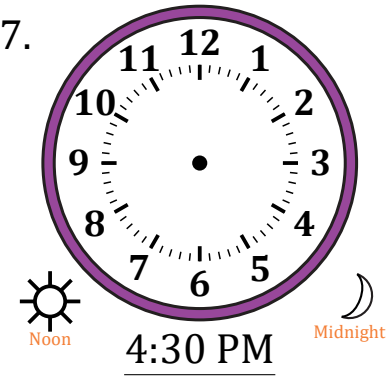

4:30 PM

8. 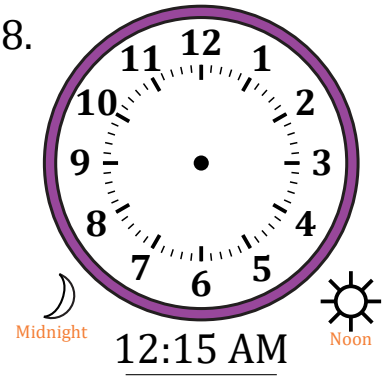

12:15 AM

9. 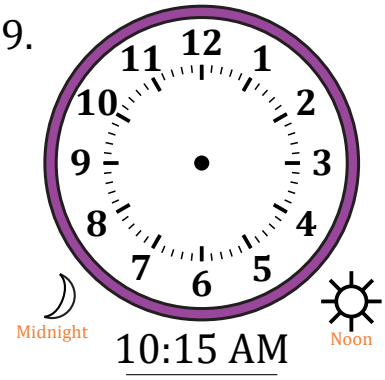

10:15 AM

10. 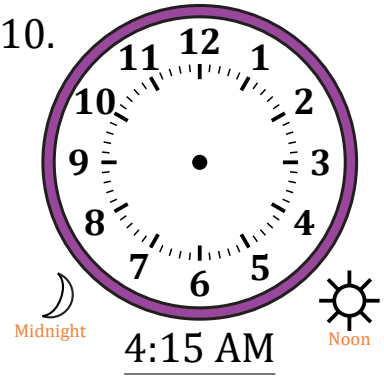

4:15 AM

11. 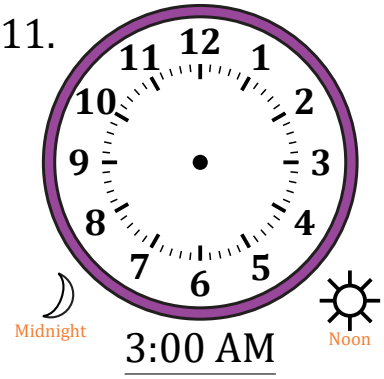

3:00 AM

12. 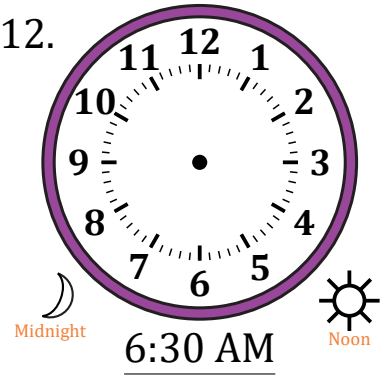

6:30 AM

Sketching Time on Analog Clocks (D) Answers

Name: _____ Date: _____

Sketch each time on the clock face above it.

1. 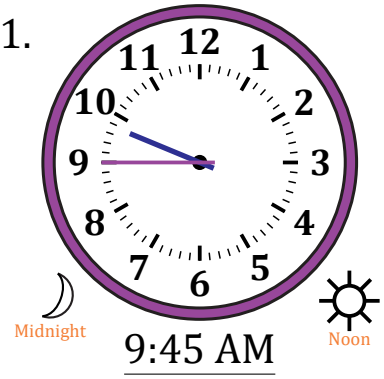

9:45 AM

2. 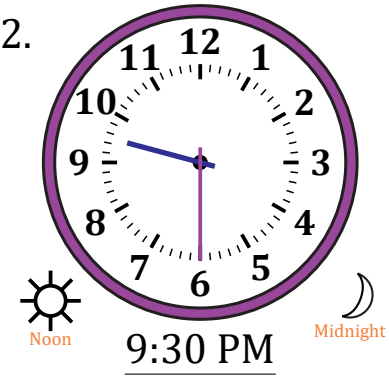

9:30 PM

3. 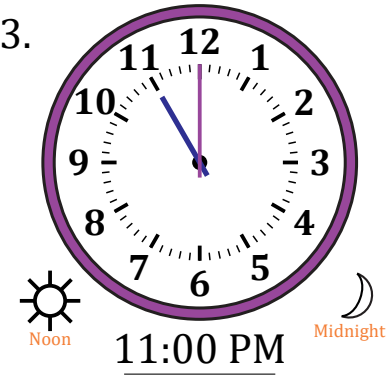

11:00 PM

4. 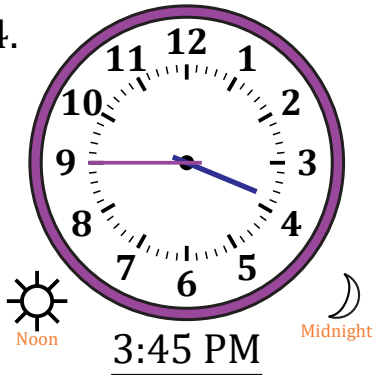

3:45 PM

5. 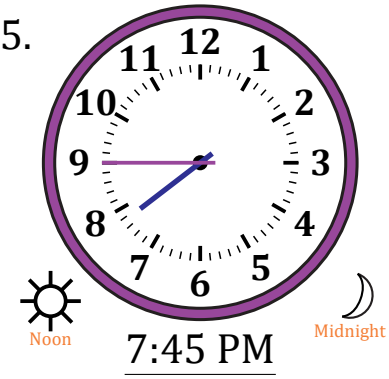

7:45 PM

6. 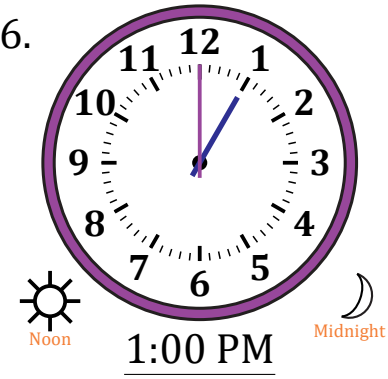

1:00 PM

7. 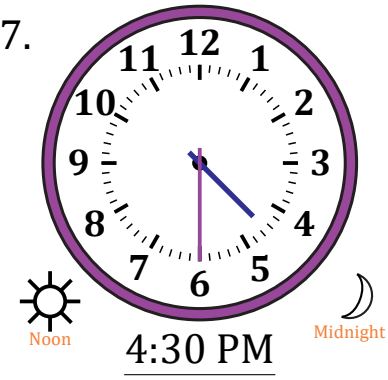

4:30 PM

8. 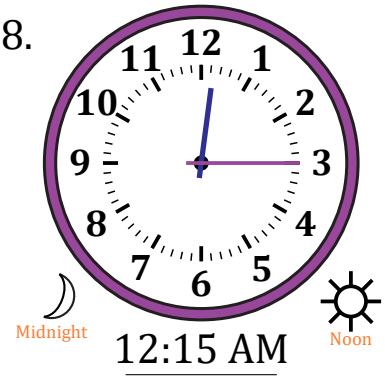

12:15 AM

9. 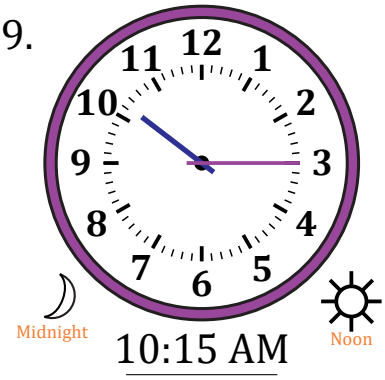

10:15 AM

10. 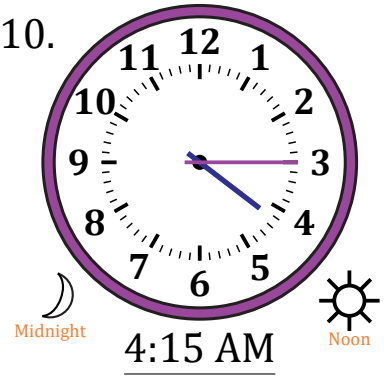

4:15 AM

11. 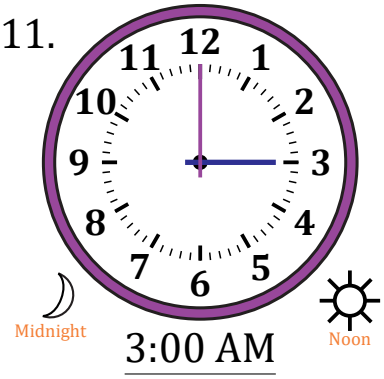

3:00 AM

12. 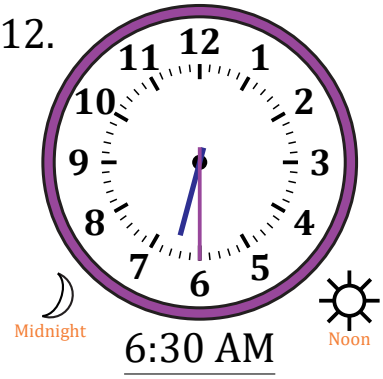

6:30 AM