Sketching Time on Analog Clocks (E)

Name: _____ Date: _____

Sketch each time on the clock face above it.

1. 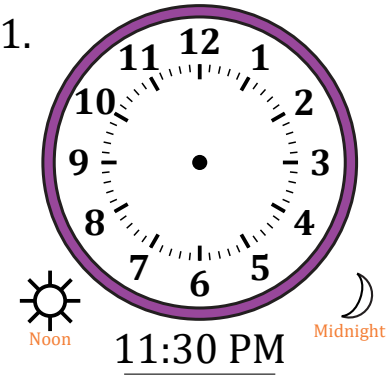

11:30 PM

2. 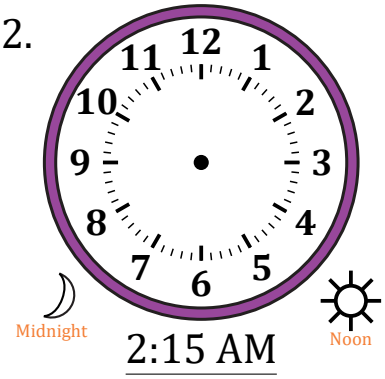

2:15 AM

3. 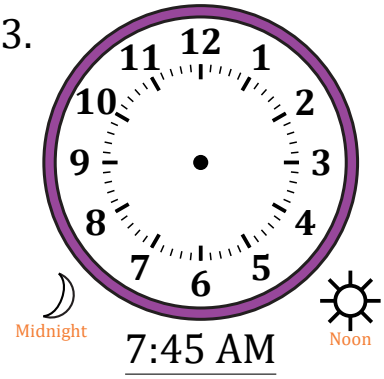

7:45 AM

4. 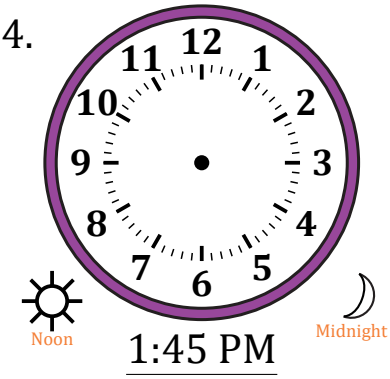

1:45 PM

5. 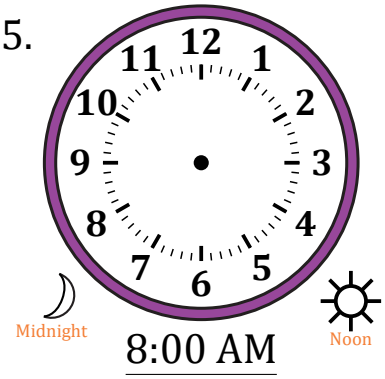

8:00 AM

6. 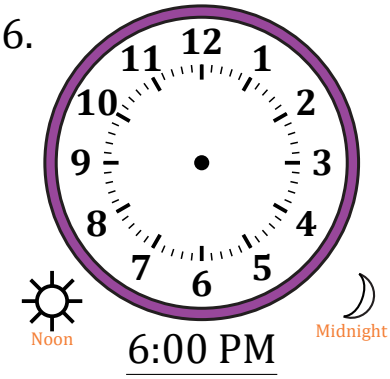

6:00 PM

7. 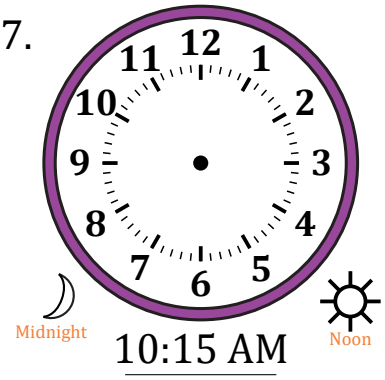

10:15 AM

8. 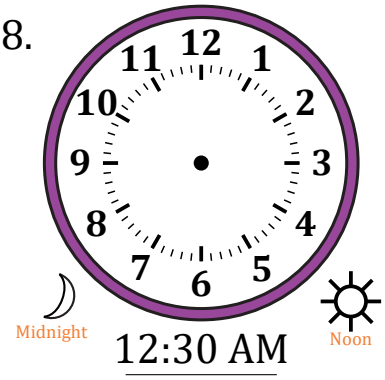

12:30 AM

9. 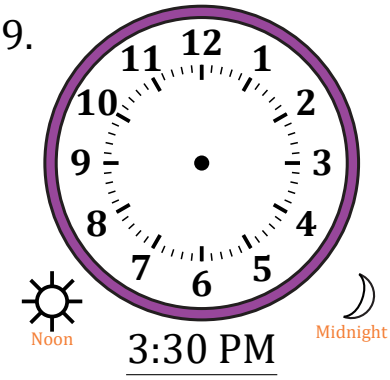

3:30 PM

10. 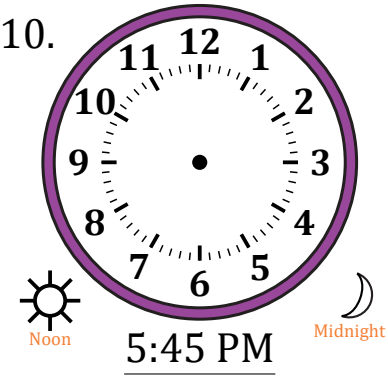

5:45 PM

11. 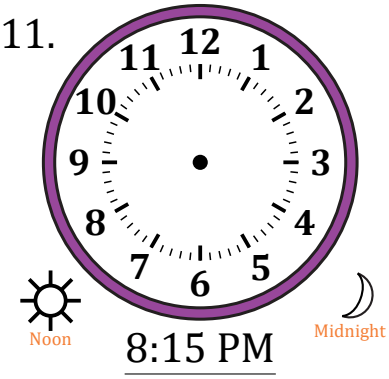

8:15 PM

12. 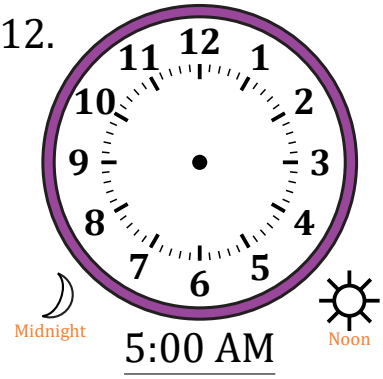

5:00 AM