Sketching Time on Analog Clocks (F)

Name: _____ Date: _____

Sketch each time on the clock face above it.

1. 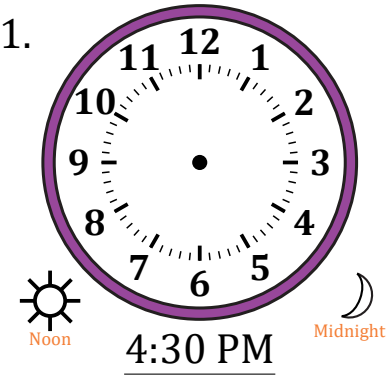

4:30 PM

2. 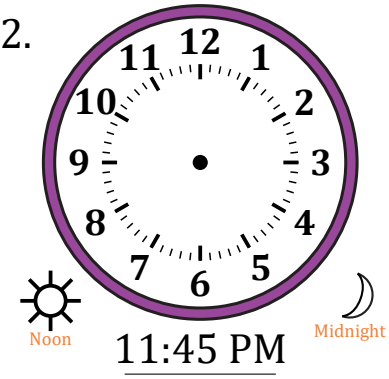

11:45 PM

3. 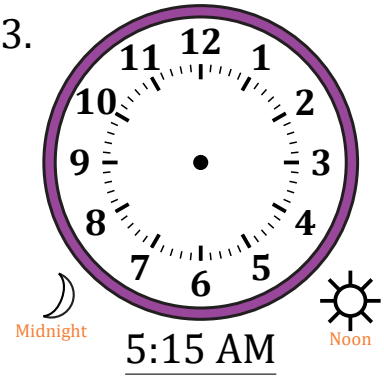

5:15 AM

4. 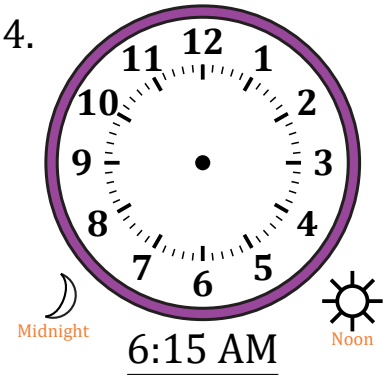

6:15 AM

5. 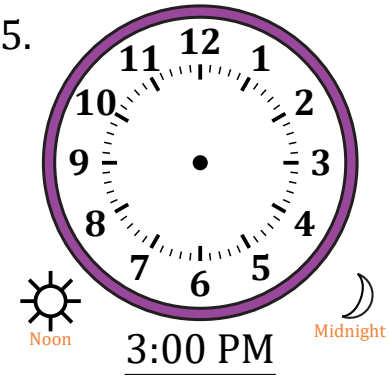

3:00 PM

6. 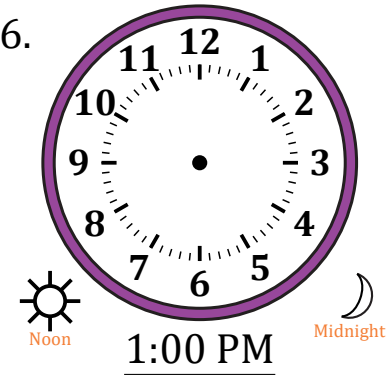

1:00 PM

7. 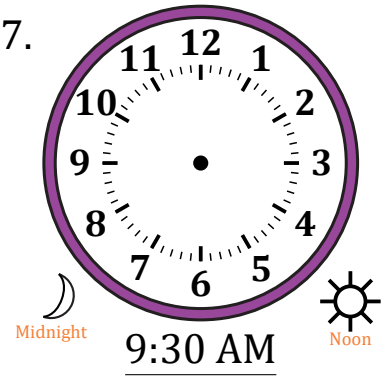

9:30 AM

8. 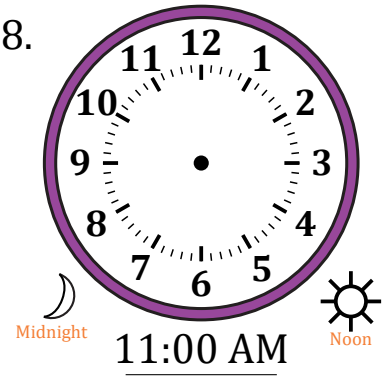

11:00 AM

9. 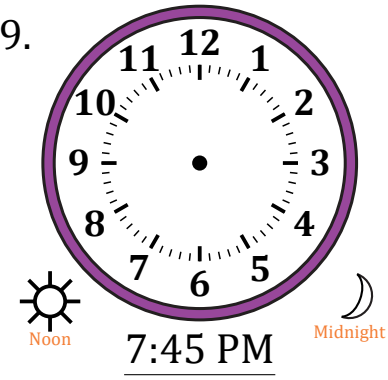

7:45 PM

10. 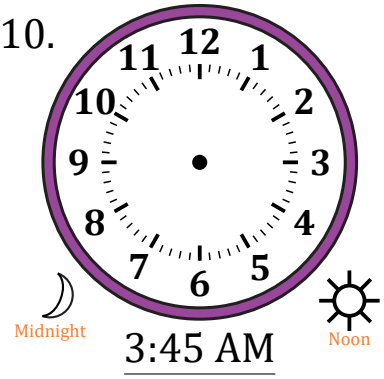

3:45 AM

11. 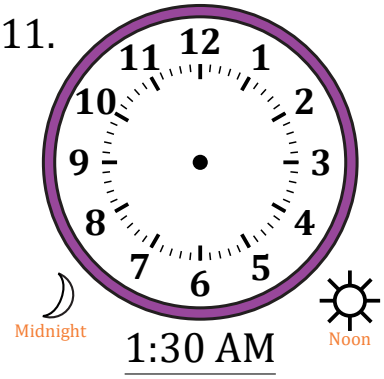

1:30 AM

12. 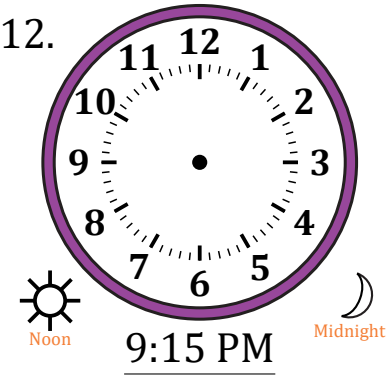

9:15 PM

Sketching Time on Analog Clocks (F) Answers

Name: _____ Date: _____

Sketch each time on the clock face above it.

1. 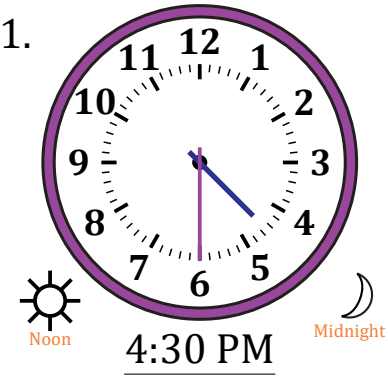

4:30 PM

2. 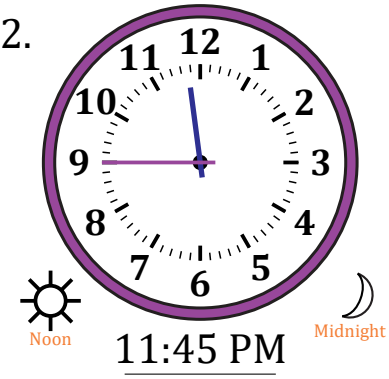

11:45 PM

3. 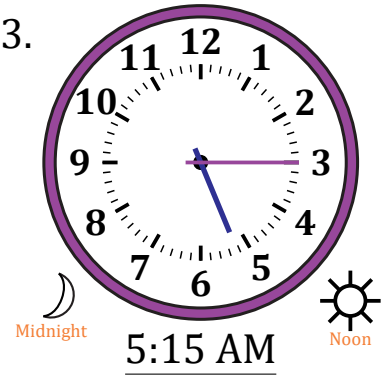

5:15 AM

4. 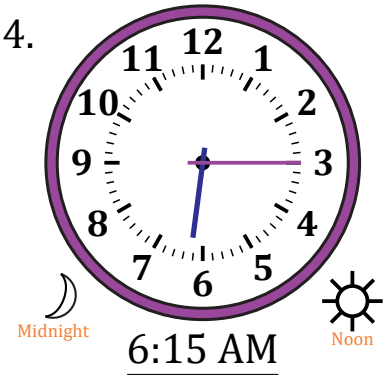

6:15 AM

5. 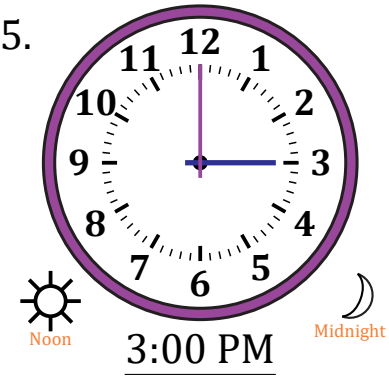

3:00 PM

6. 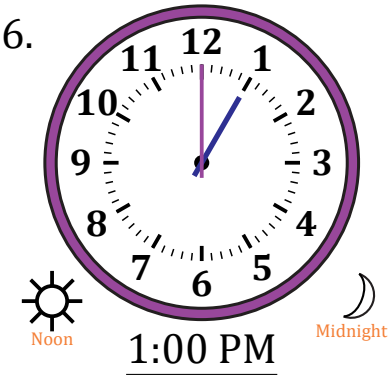

1:00 PM

7. 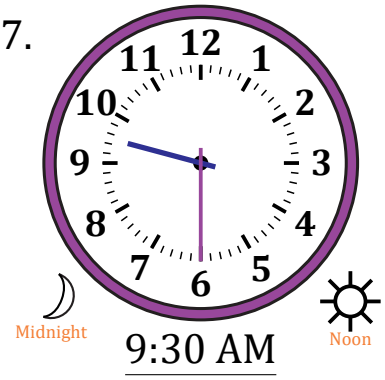

9:30 AM

8. 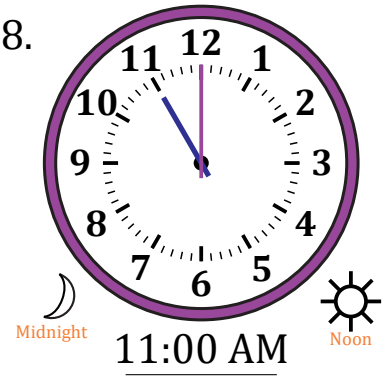

11:00 AM

9. 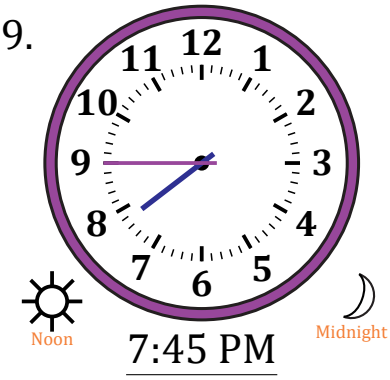

7:45 PM

10. 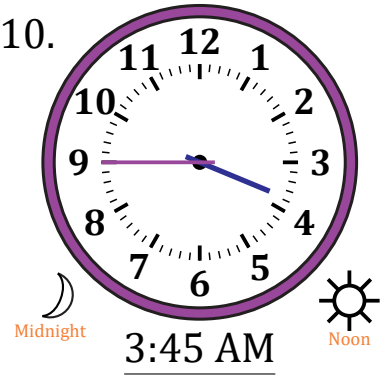

3:45 AM

11. 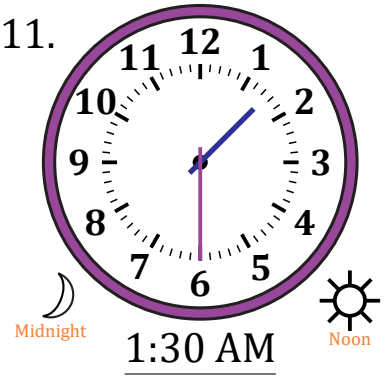

1:30 AM

12. 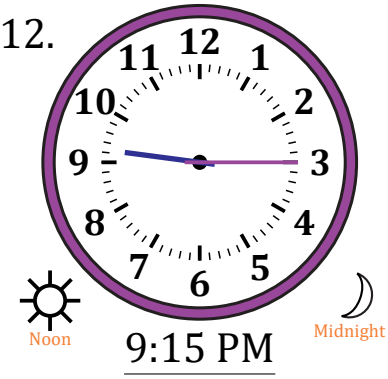

9:15 PM