



Sketching Time on Analog Clocks (F)


Name: _____


Date: _____


Sketch each time on the clock face above it.


1. 
Noon 4:30 PM Midnight


2. 
Noon 11:45 PM Midnight


3. 
Midnight 5:15 AM Noon


4. 
Midnight 6:15 AM Noon


5. 
Noon 3:00 PM Midnight


6. 
Noon 1:00 PM Midnight

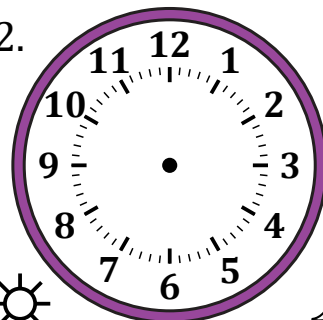
7. 
Midnight 9:30 AM Noon

8. 
Midnight 11:00 AM Noon

9. 
Noon 7:45 PM Midnight

10. 
Midnight 3:45 AM Noon

11. 
Midnight 1:30 AM Noon

12. 
Noon 9:15 PM Midnight