



Sketching Time on Analog Clocks (I)


Name: _____


Date: _____


Sketch each time on the clock face above it.


1. 
Noon Midnight
2:15 PM


2. 
Midnight Noon
12:00 AM


3. 
Noon Midnight
9:00 PM


4. 
Noon Midnight
7:00 PM

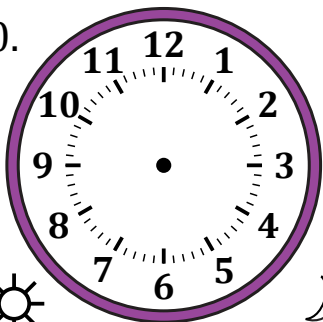
5. 
Midnight Noon
4:30 AM


6. 
Midnight Noon
7:30 AM


7. 
Midnight Noon
2:45 AM

8. 
Midnight Noon
9:30 AM

9. 
Midnight Noon
10:45 AM

10. 
Noon Midnight
5:15 PM

11. 
Noon Midnight
1:45 PM

12. 
Noon Midnight
10:15 PM