Sketching Time on Analog Clocks (J)

Name: _____ Date: _____

Sketch each time on the clock face above it.

1. 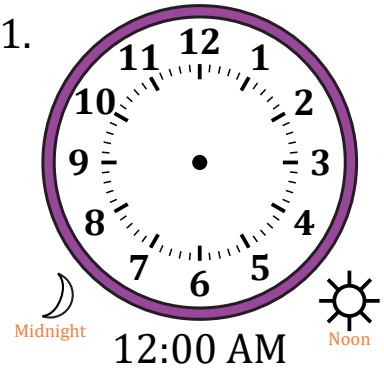

12:00 AM

2. 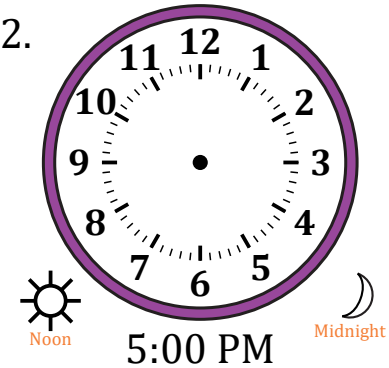

5:00 PM

3. 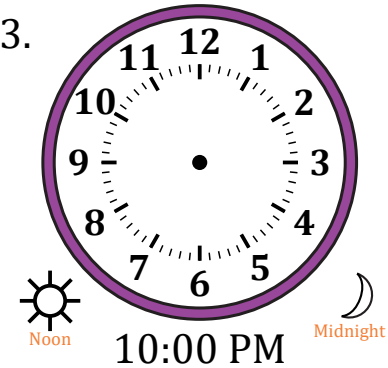

10:00 PM

4. 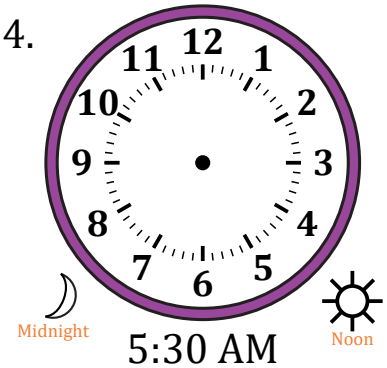

5:30 AM

5. 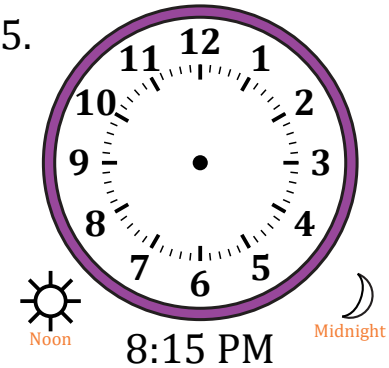

8:15 PM

6. 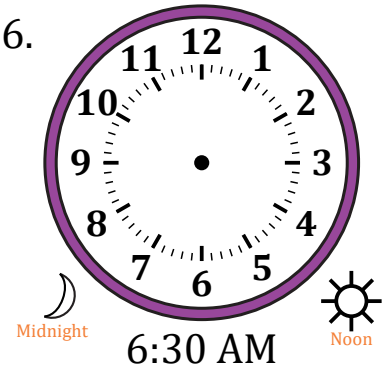

6:30 AM

7. 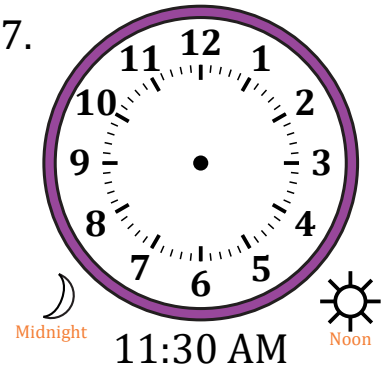

11:30 AM

8. 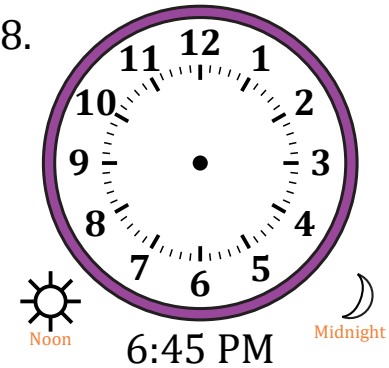

6:45 PM

9. 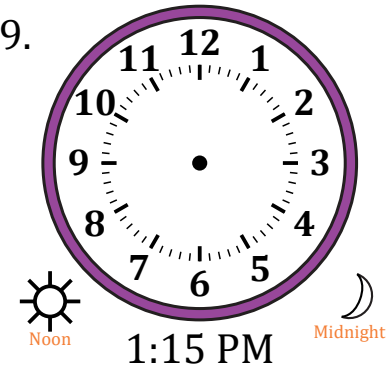

1:15 PM

10. 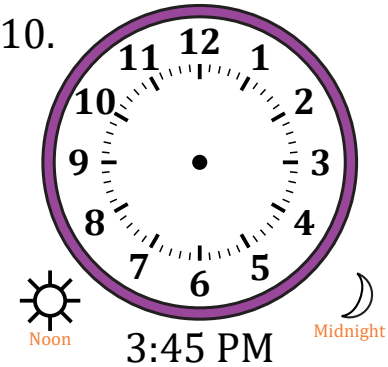

3:45 PM

11. 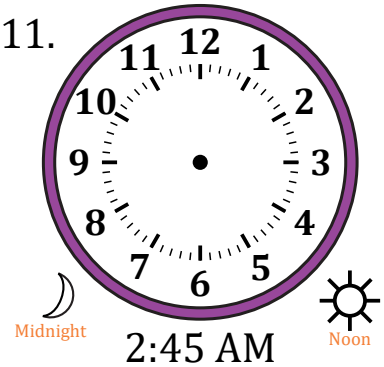

2:45 AM

12. 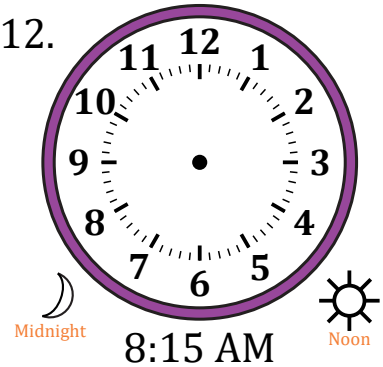

8:15 AM

Sketching Time on Analog Clocks (J) Answers

Name: _____ Date: _____

Sketch each time on the clock face above it.

1. 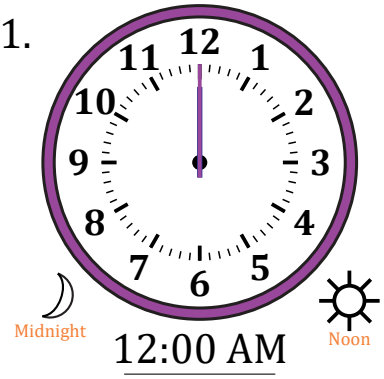

12:00 AM

2. 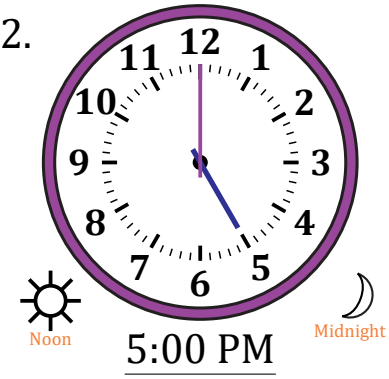

5:00 PM

3. 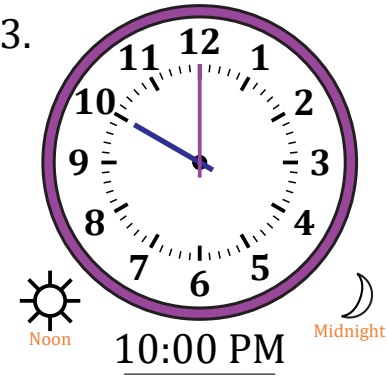

10:00 PM

4. 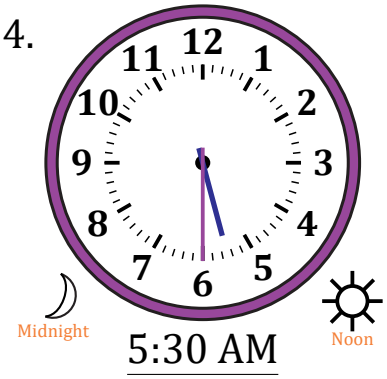

5:30 AM

5. 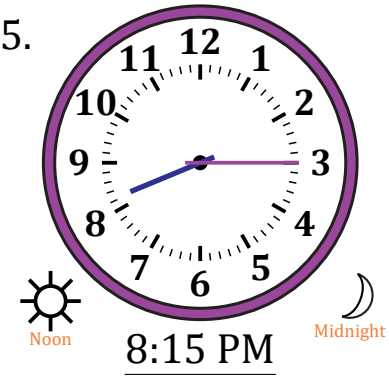

8:15 PM

6. 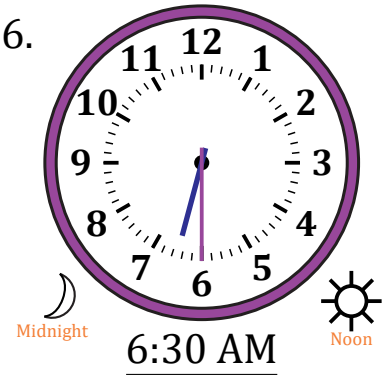

6:30 AM

7. 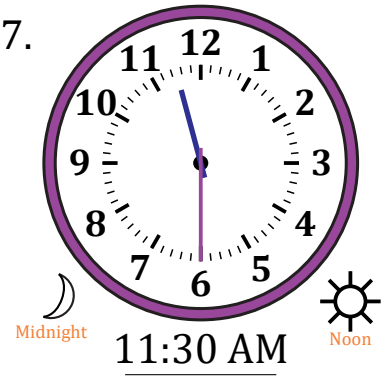

11:30 AM

8. 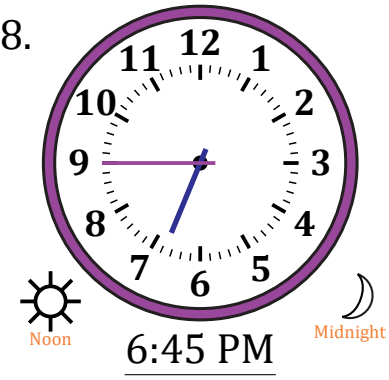

6:45 PM

9. 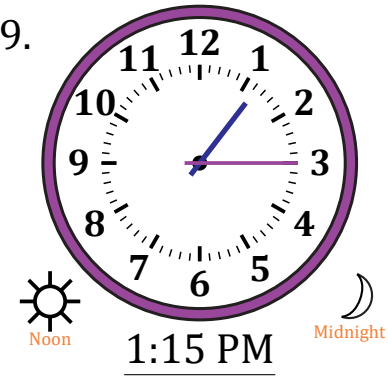

1:15 PM

10. 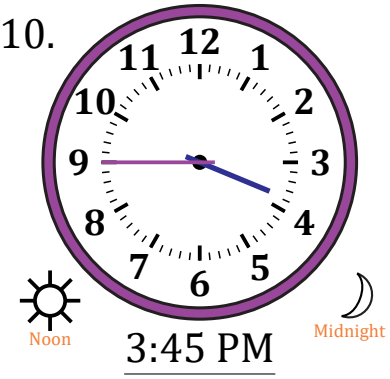

3:45 PM

11. 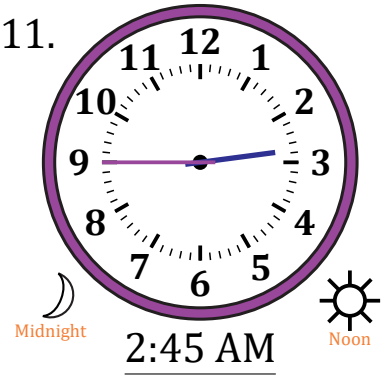

2:45 AM

12. 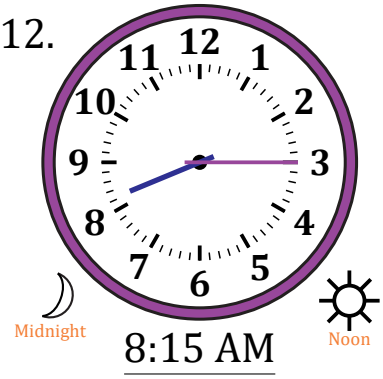

8:15 AM