Sketching Time on Analog Clocks (G)

Name: _____ Date: _____

Sketch each time on the clock face above it.

1. 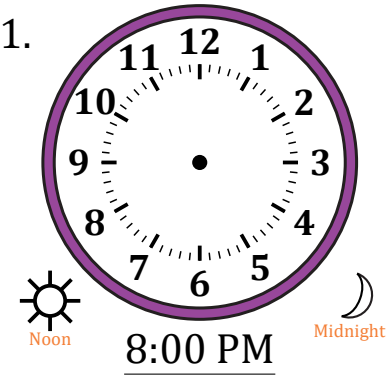

8:00 PM

2. 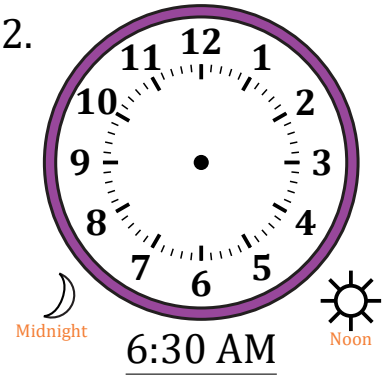

6:30 AM

3. 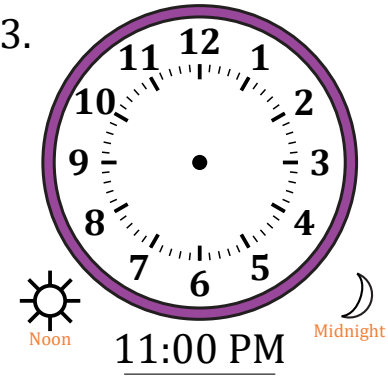

11:00 PM

4. 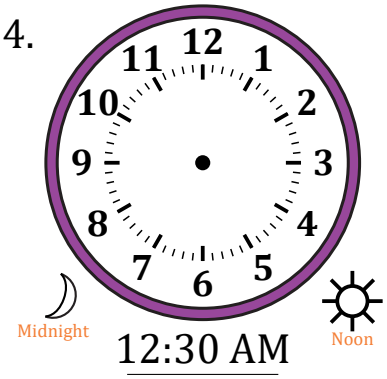

12:30 AM

5. 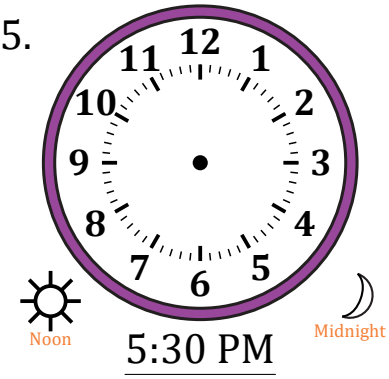

5:30 PM

6. 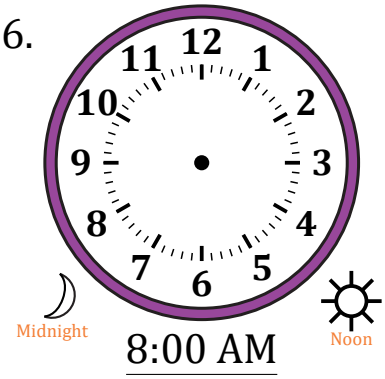

8:00 AM

7. 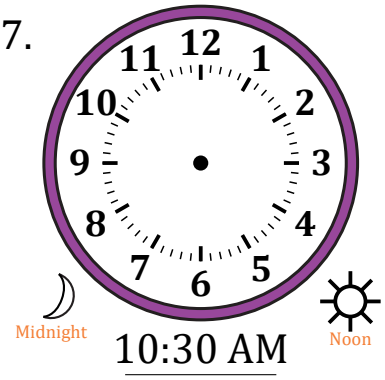

10:30 AM

8. 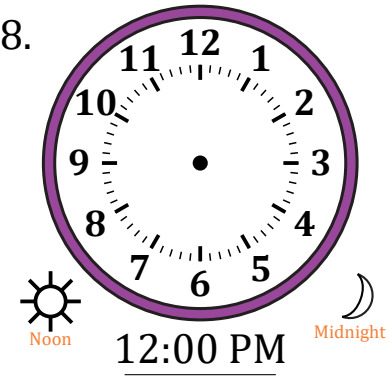

12:00 PM

9. 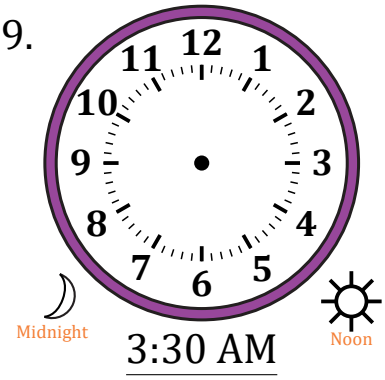

3:30 AM

10. 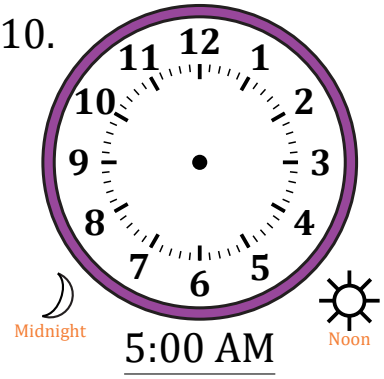

5:00 AM

11. 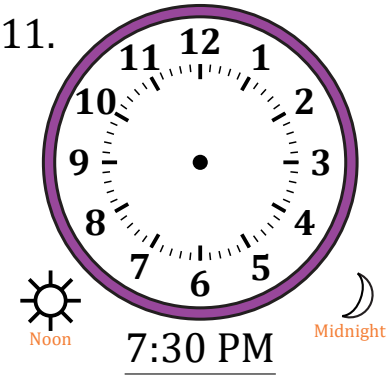

7:30 PM

12. 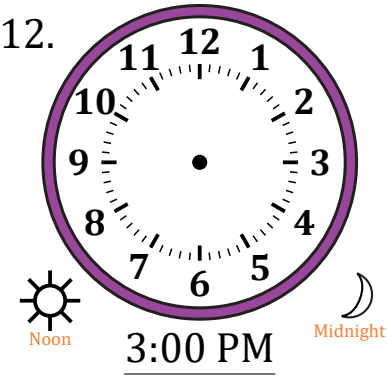

3:00 PM

Sketching Time on Analog Clocks (G) Answers

Name: _____ Date: _____

Sketch each time on the clock face above it.

1. 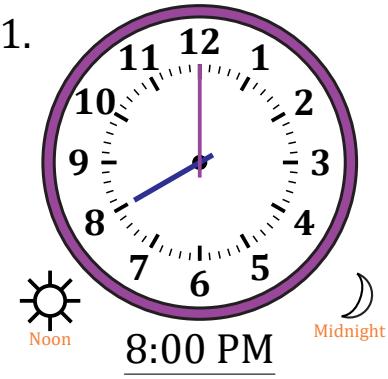

8:00 PM

2. 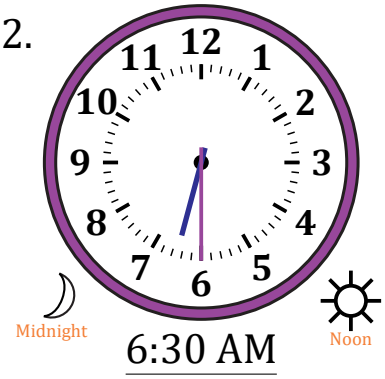

6:30 AM

3. 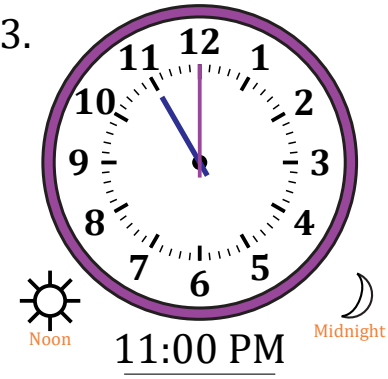

11:00 PM

4. 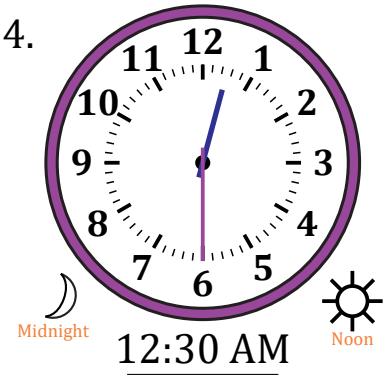

12:30 AM

5. 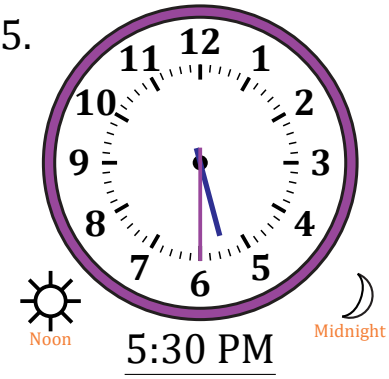

5:30 PM

6. 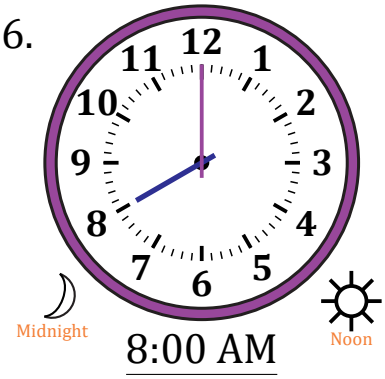

8:00 AM

7. 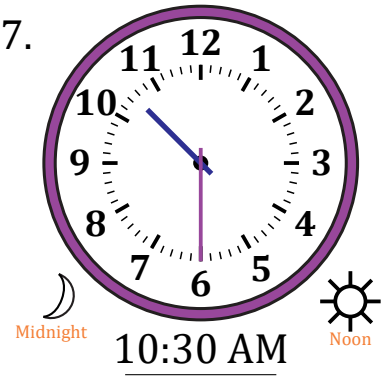

10:30 AM

8. 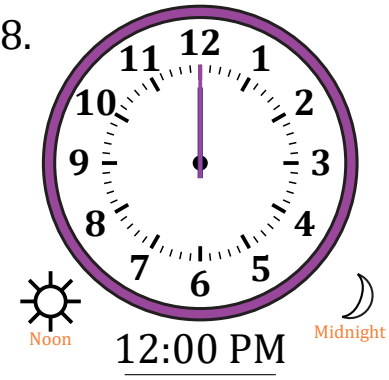

12:00 PM

9. 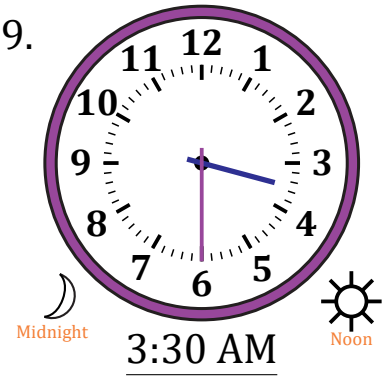

3:30 AM

10. 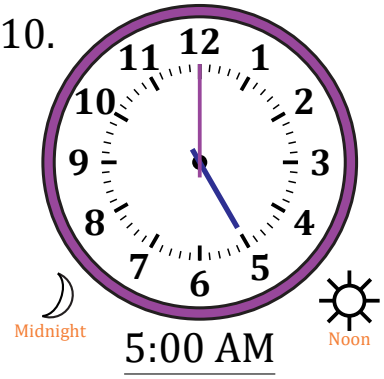

5:00 AM

11. 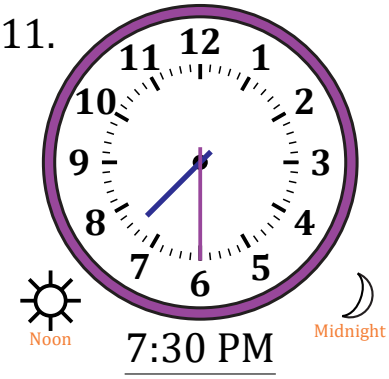

7:30 PM

12. 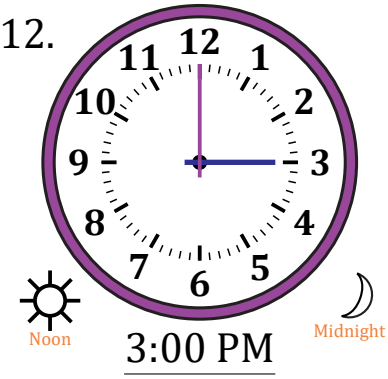

3:00 PM