Sketching Time on Analog Clocks (J)

Name: _____ Date: _____

Sketch each time on the clock face above it.

1. 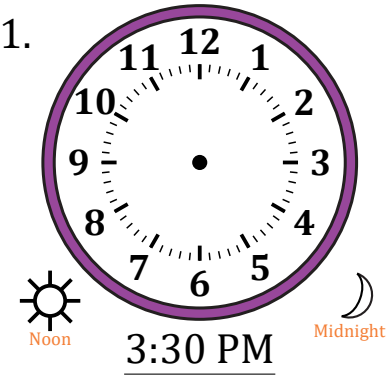

3:30 PM

2. 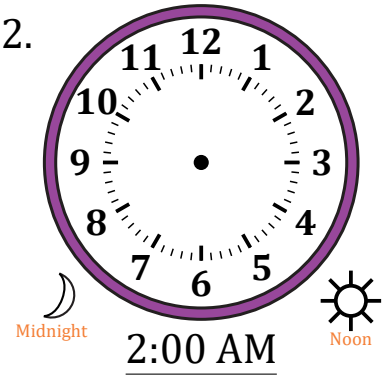

2:00 AM

3. 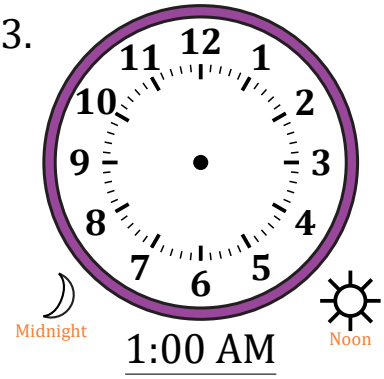

1:00 AM

4. 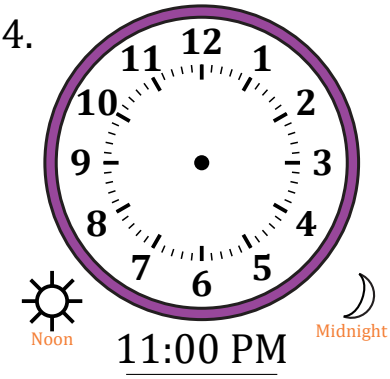

11:00 PM

5. 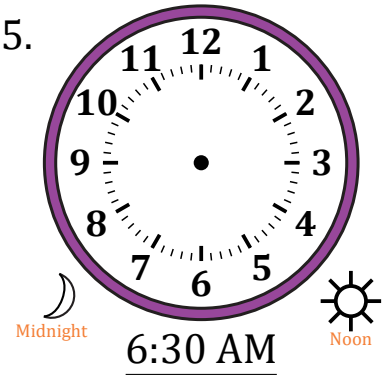

6:30 AM

6. 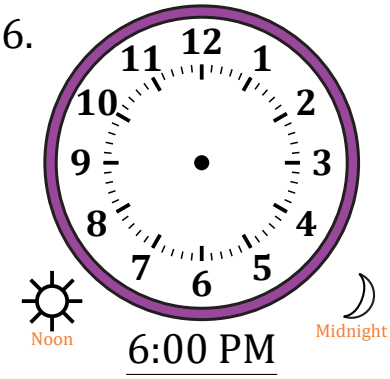

6:00 PM

7. 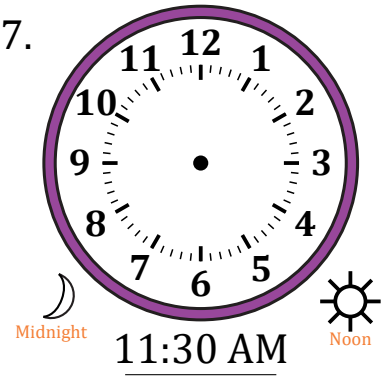

11:30 AM

8. 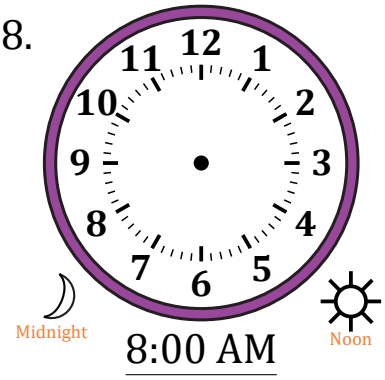

8:00 AM

9. 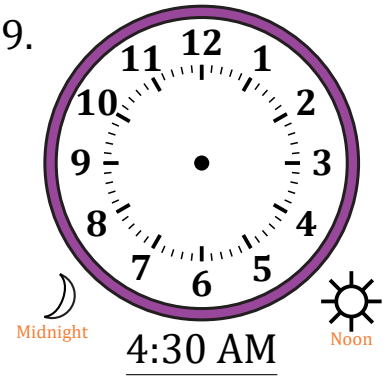

4:30 AM

10. 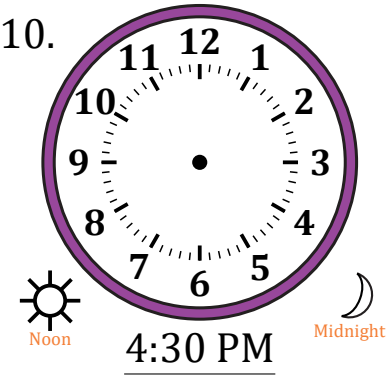

4:30 PM

11. 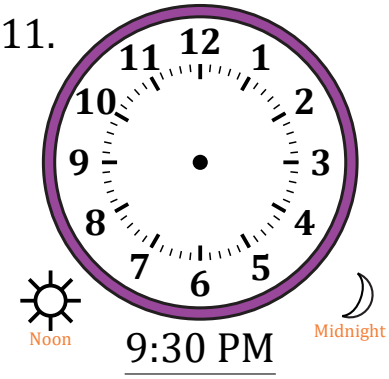

9:30 PM

12. 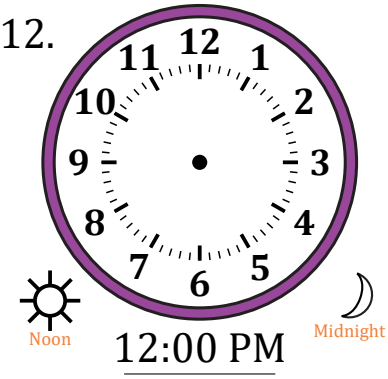

12:00 PM

Sketching Time on Analog Clocks (J) Answers

Name: _____ Date: _____

Sketch each time on the clock face above it.

1. 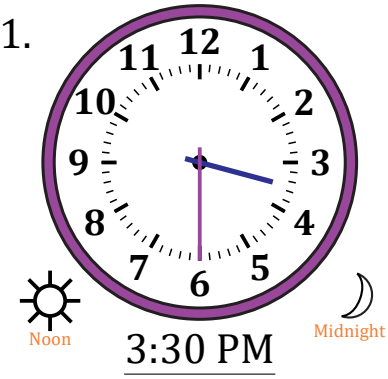

3:30 PM

2. 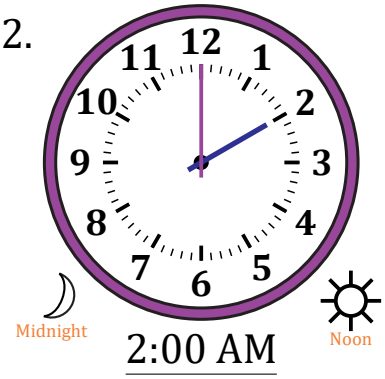

2:00 AM

3. 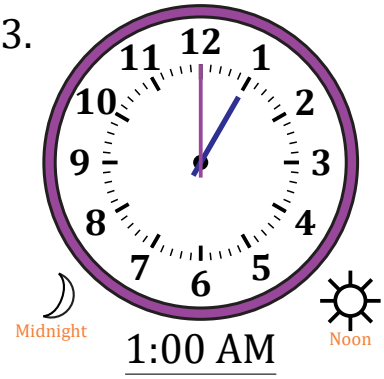

1:00 AM

4. 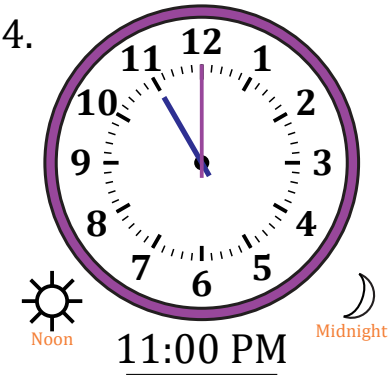

11:00 PM

5. 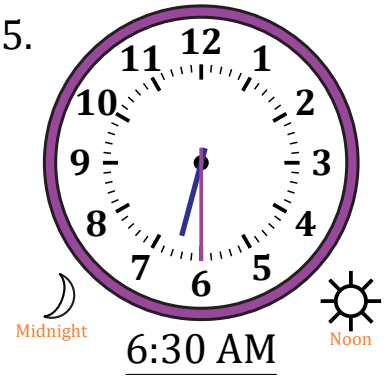

6:30 AM

6. 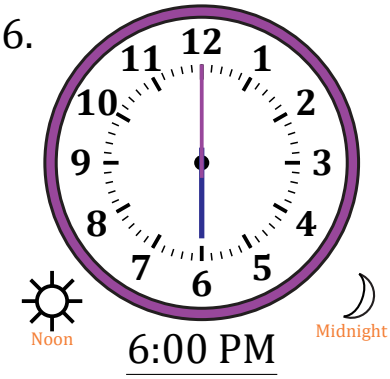

6:00 PM

7. 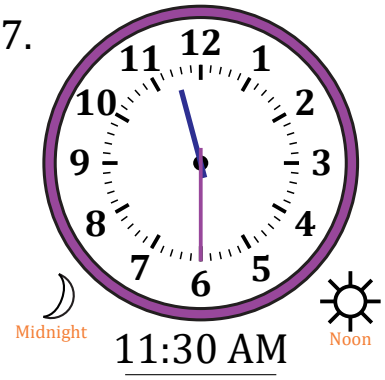

11:30 AM

8. 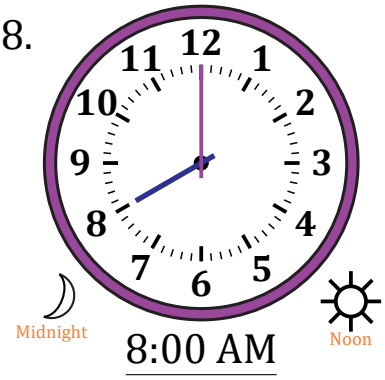

8:00 AM

9. 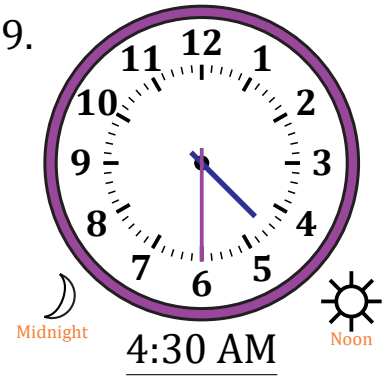

4:30 AM

10. 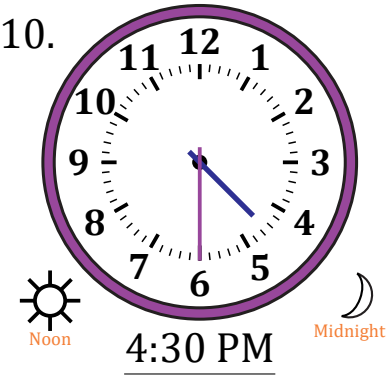

4:30 PM

11. 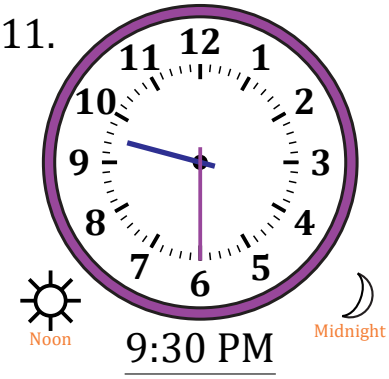

9:30 PM

12. 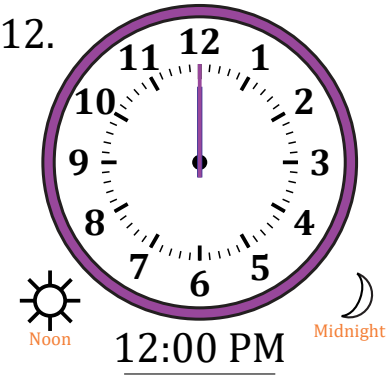

12:00 PM