Sketching Time on Analog Clocks (D)

Name: _____ Date: _____

Sketch each time on the clock face above it.

1. 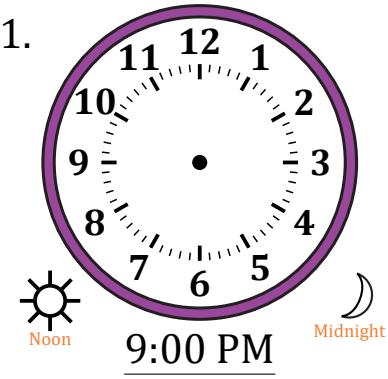

9:00 PM

2. 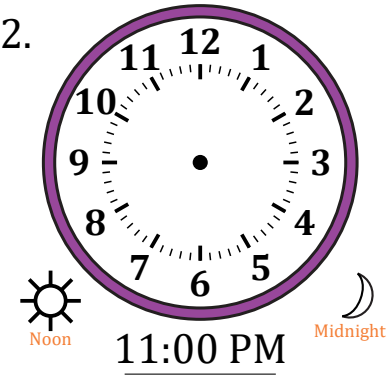

11:00 PM

3. 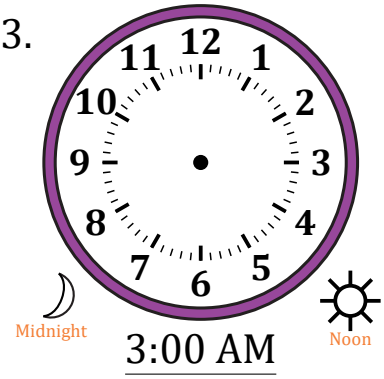

3:00 AM

4. 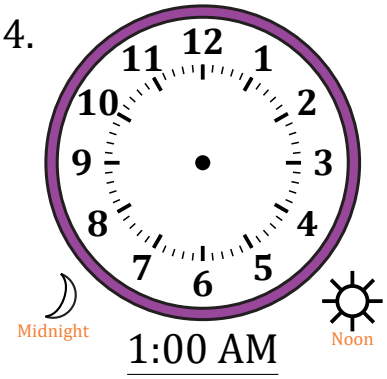

1:00 AM

5. 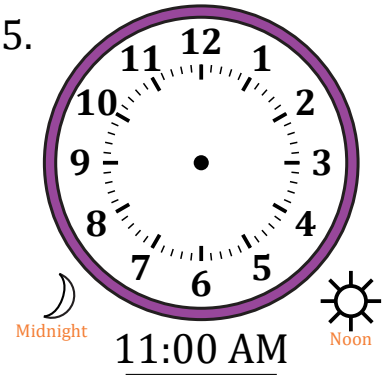

11:00 AM

6. 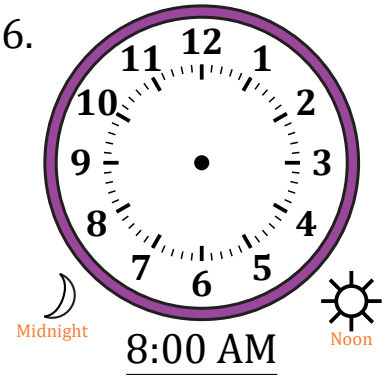

8:00 AM

7. 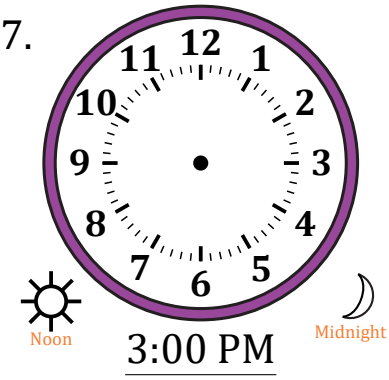

3:00 PM

8. 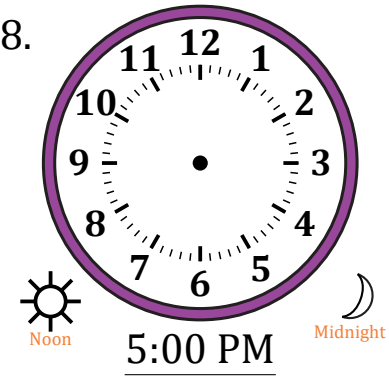

5:00 PM

9. 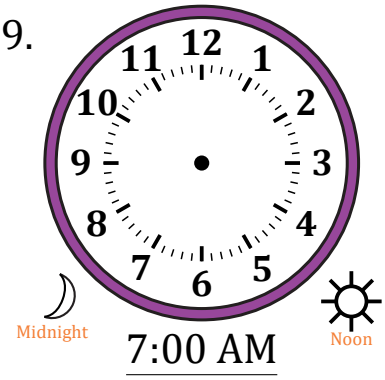

7:00 AM

10. 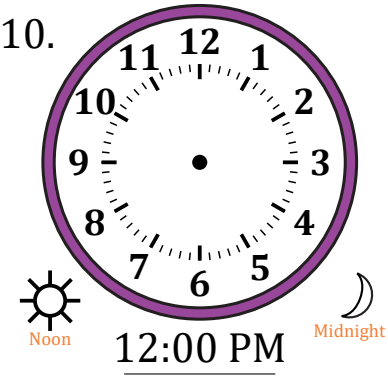

12:00 PM

11. 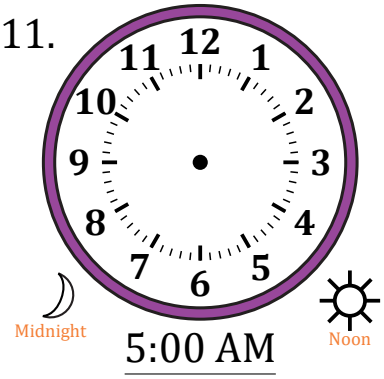

5:00 AM

12. 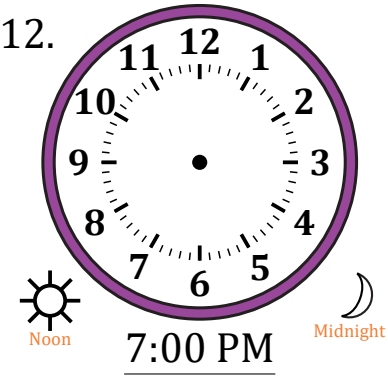

7:00 PM

Sketching Time on Analog Clocks (D) Answers

Name: _____ Date: _____

Sketch each time on the clock face above it.

1. 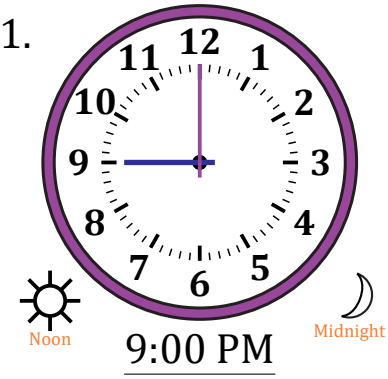

9:00 PM

2. 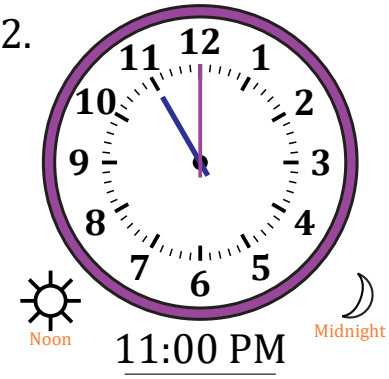

11:00 PM

3. 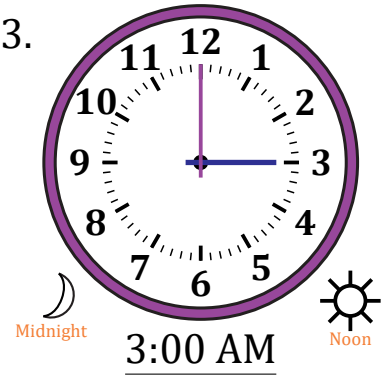

3:00 AM

4. 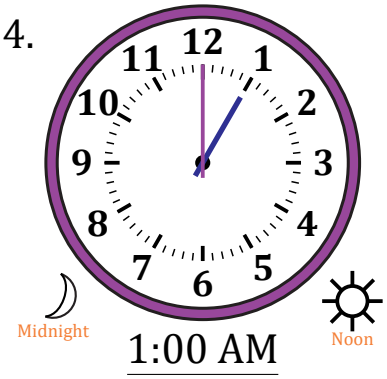

1:00 AM

5. 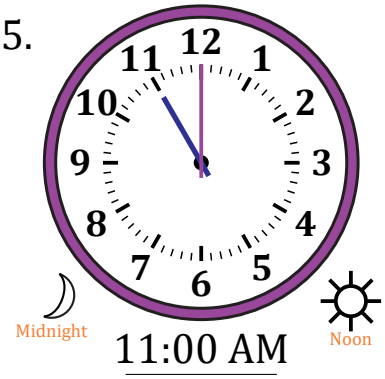

11:00 AM

6. 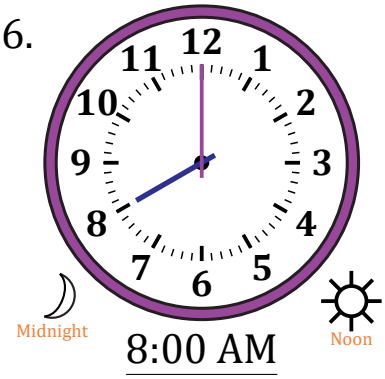

8:00 AM

7. 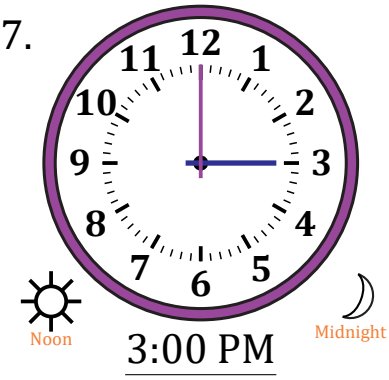

3:00 PM

8. 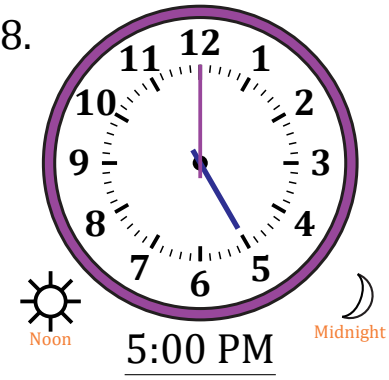

5:00 PM

9. 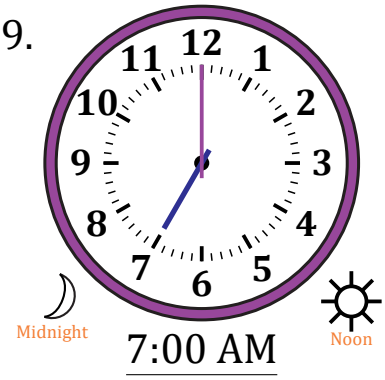

7:00 AM

10. 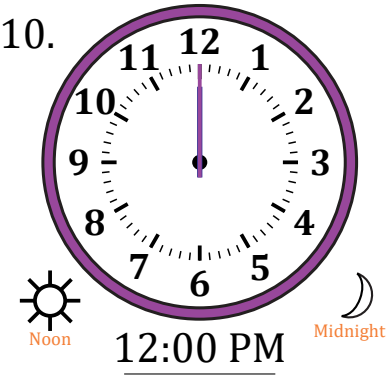

12:00 PM

11. 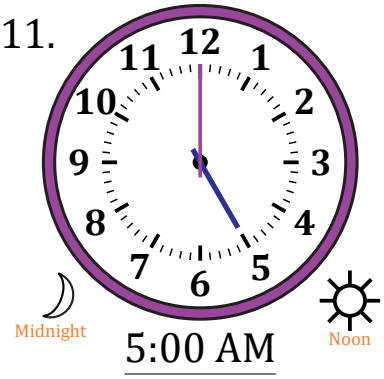

5:00 AM

12. 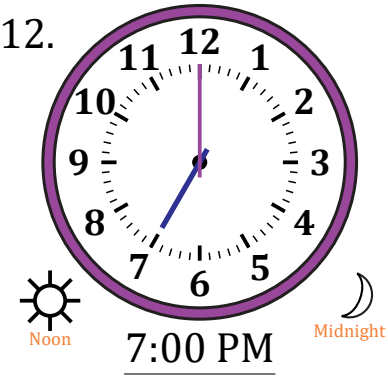

7:00 PM