Sketching Time on Analog Clocks (G)

Name: _____ Date: _____

Sketch each time on the clock face above it.

1. 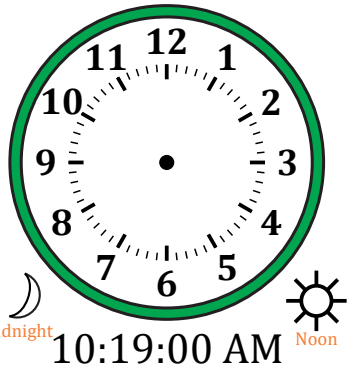

10:19:00 AM

2. 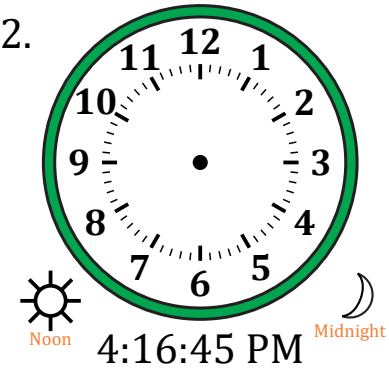

4:16:45 PM

3. 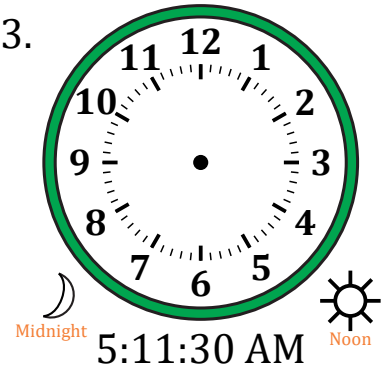

5:11:30 AM

4. 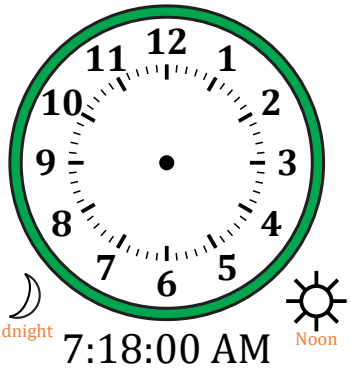

7:18:00 AM

5. 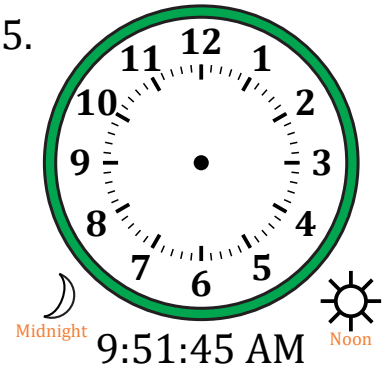

9:51:45 AM

6. 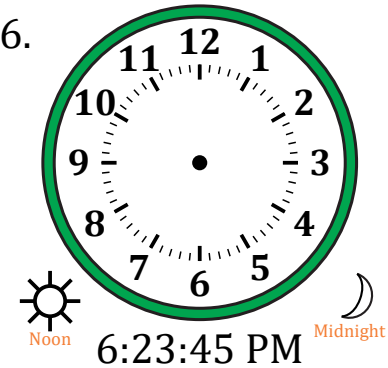

6:23:45 PM

7. 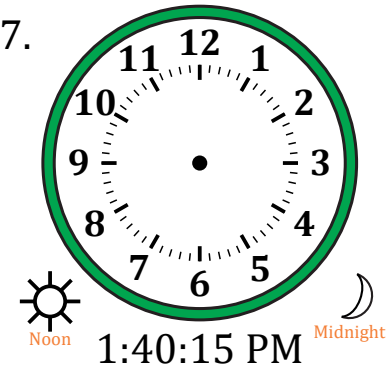

1:40:15 PM

8. 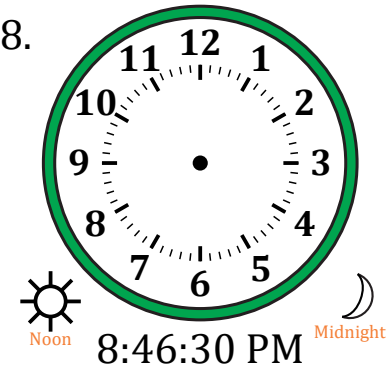

8:46:30 PM

9. 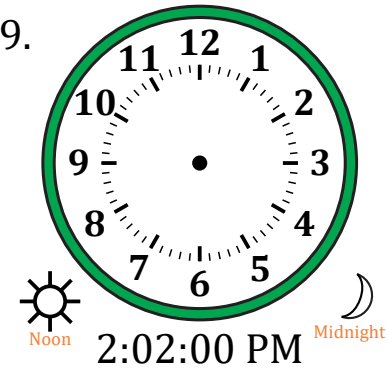

2:02:00 PM

10. 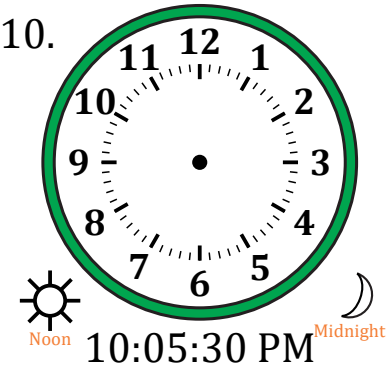

10:05:30 PM

11. 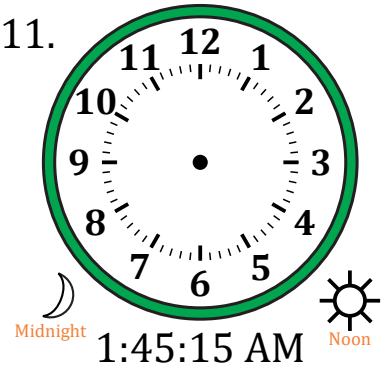

1:45:15 AM

12. 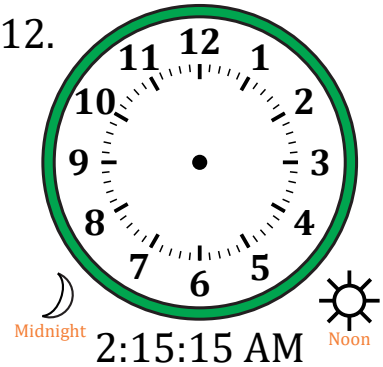

2:15:15 AM

Sketching Time on Analog Clocks (G) Answers

Name: _____ Date: _____

Sketch each time on the clock face above it.

1. 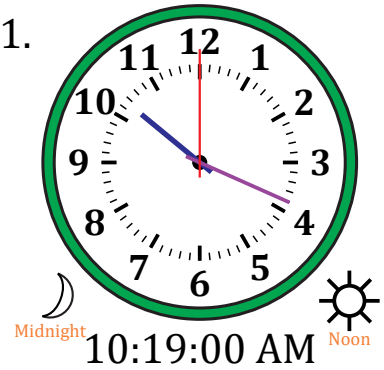

10:19:00 AM

2. 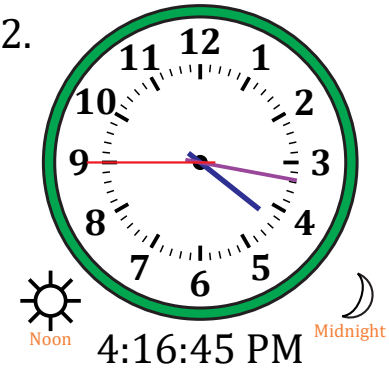

4:16:45 PM

3. 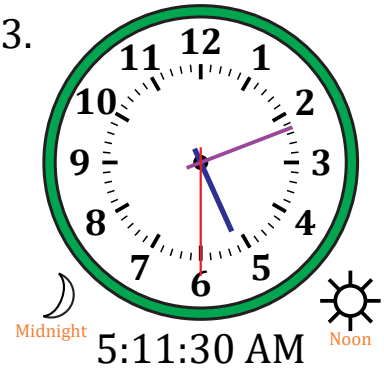

5:11:30 AM

4. 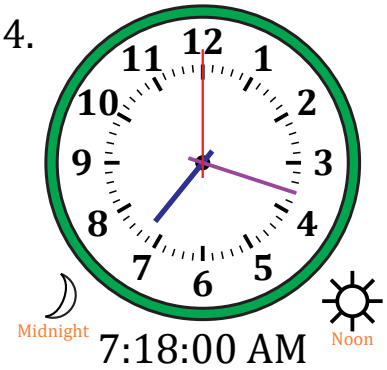

7:18:00 AM

5. 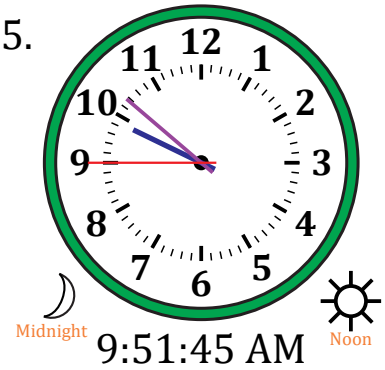

9:51:45 AM

6. 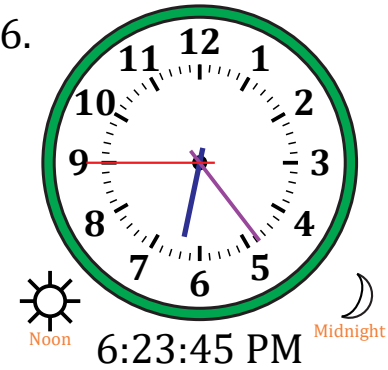

6:23:45 PM

7. 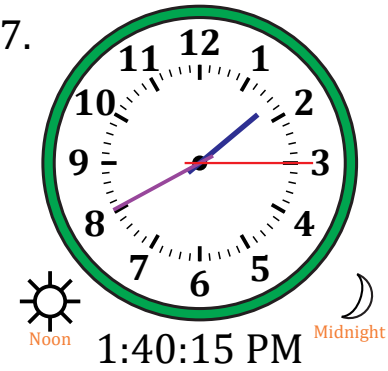

1:40:15 PM

8. 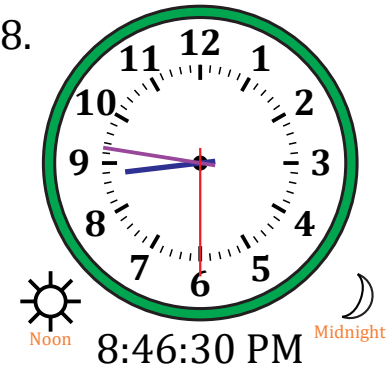

8:46:30 PM

9. 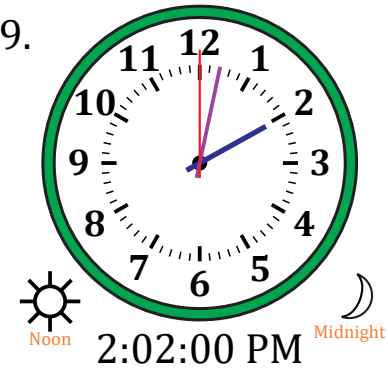

2:02:00 PM

10. 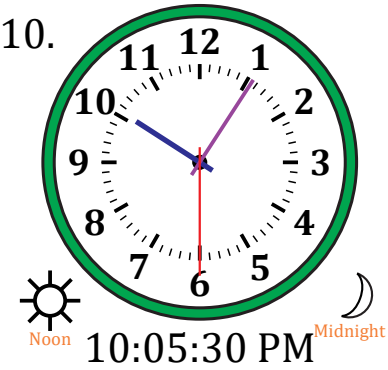

10:05:30 PM

11. 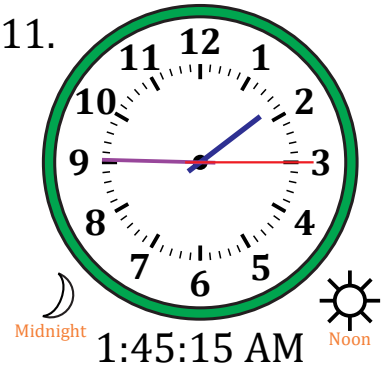

1:45:15 AM

12. 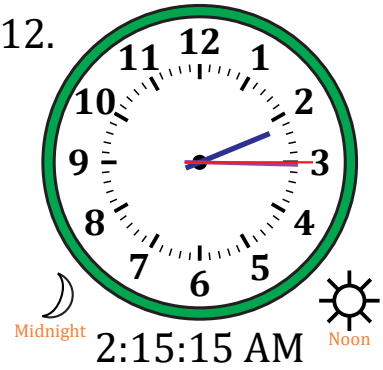

2:15:15 AM