Sketching Time on Analog Clocks (H)

Name: _____ Date: _____

Sketch each time on the clock face above it.

1. 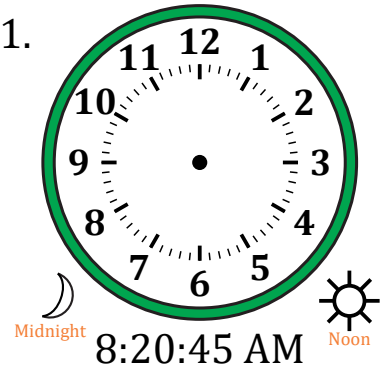

8:20:45 AM

2. 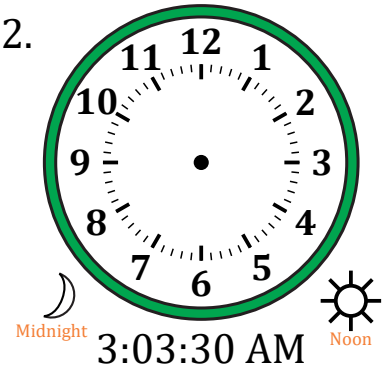

3:03:30 AM

3. 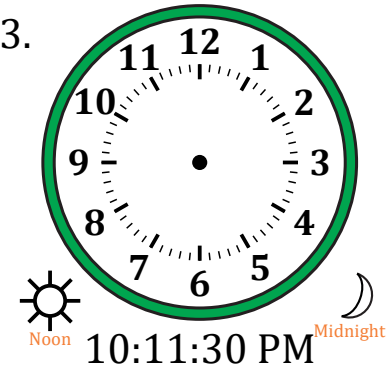

10:11:30 PM

4. 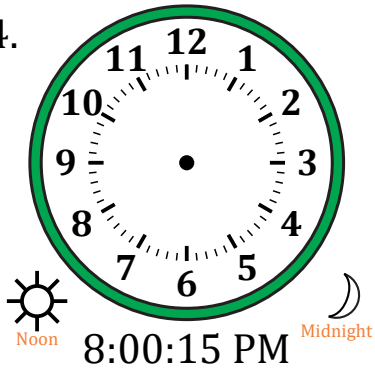

8:00:15 PM

5. 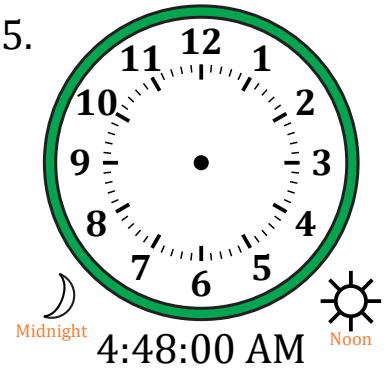

4:48:00 AM

6. 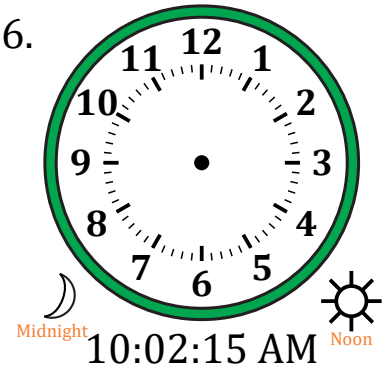

10:02:15 AM

7. 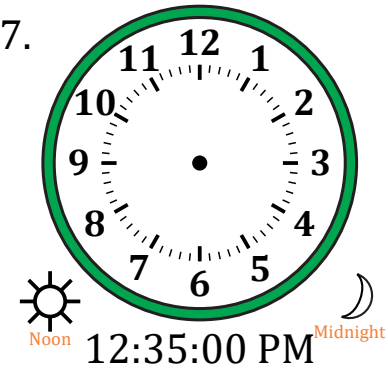

12:35:00 PM

8. 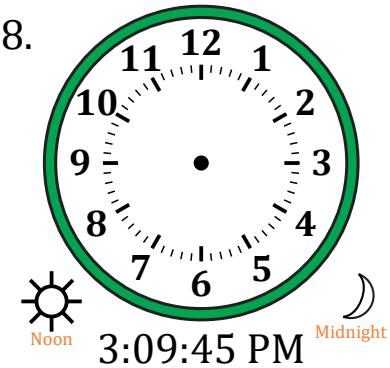

3:09:45 PM

9. 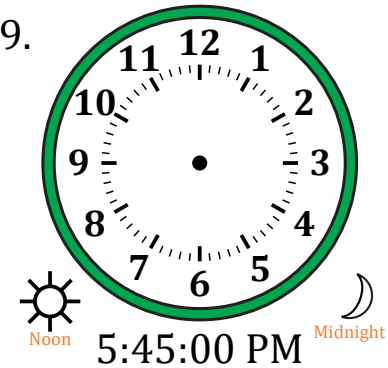

5:45:00 PM

10. 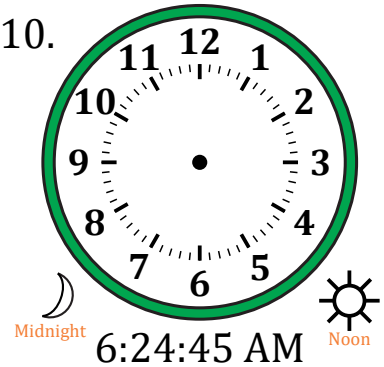

6:24:45 AM

11. 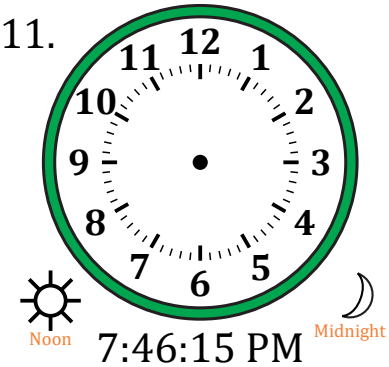

7:46:15 PM

12. 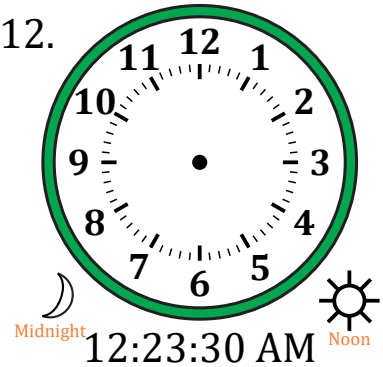

12:23:30 AM