Sketching Time on Analog Clocks (J)

Name: _____ Date: _____

Sketch each time on the clock face above it.

1. 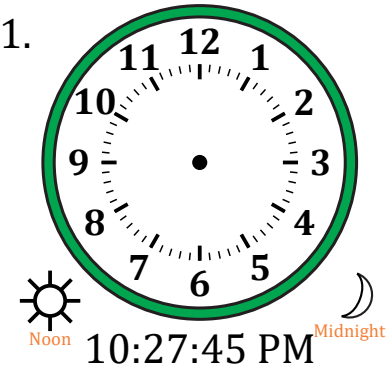

10:27:45 PM

2. 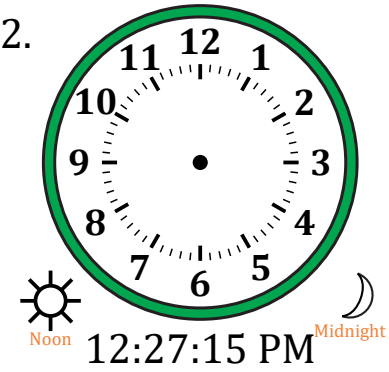

12:27:15 PM

3. 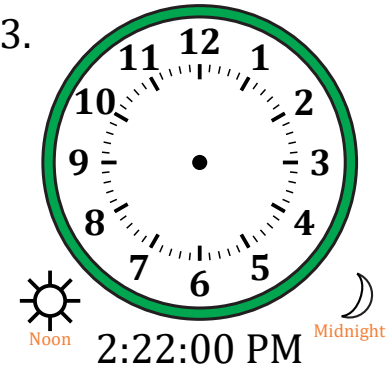

2:22:00 PM

4. 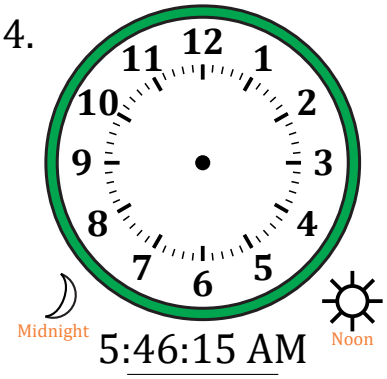

5:46:15 AM

5. 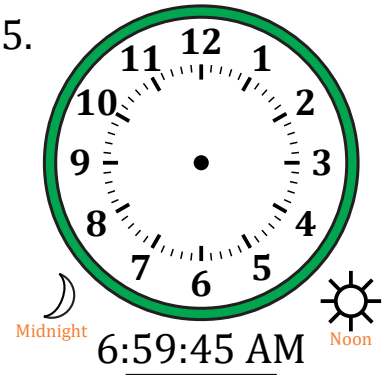

6:59:45 AM

6. 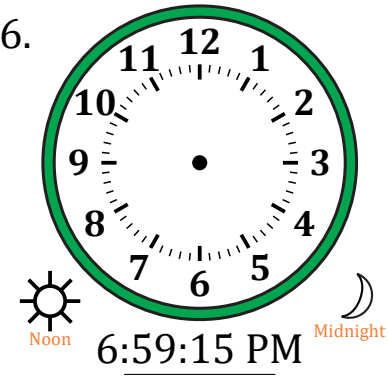

6:59:15 PM

7. 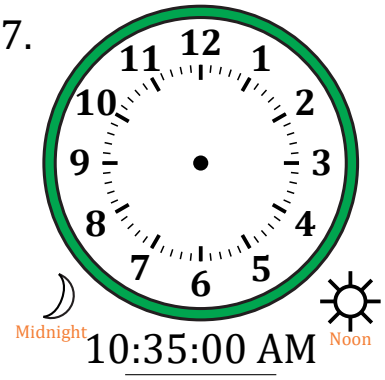

10:35:00 AM

8. 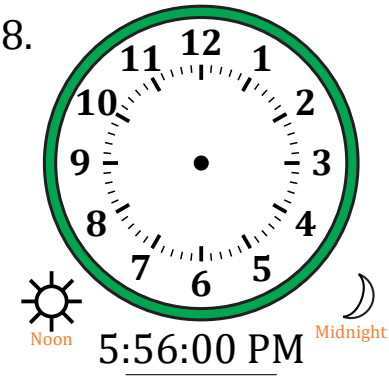

5:56:00 PM

9. 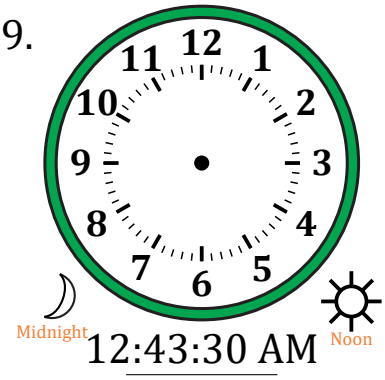

12:43:30 AM

10. 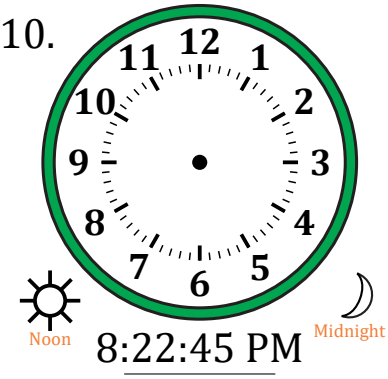

8:22:45 PM

11. 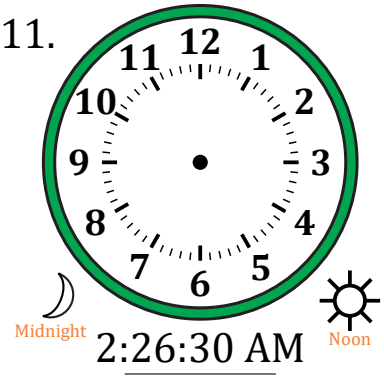

2:26:30 AM

12. 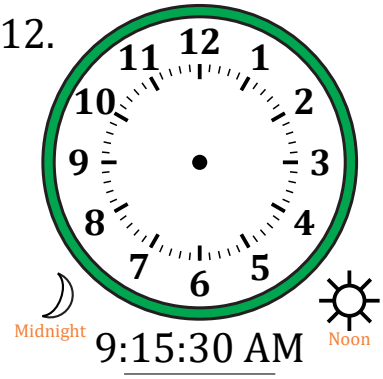

9:15:30 AM

Sketching Time on Analog Clocks (J) Answers

Name: _____ Date: _____

Sketch each time on the clock face above it.

1. 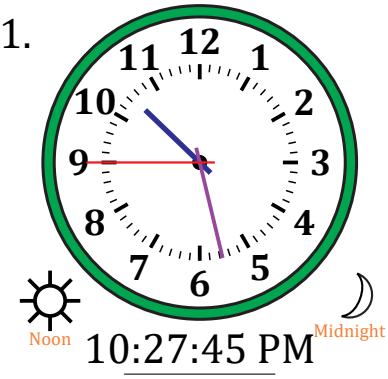

10:27:45 PM

2. 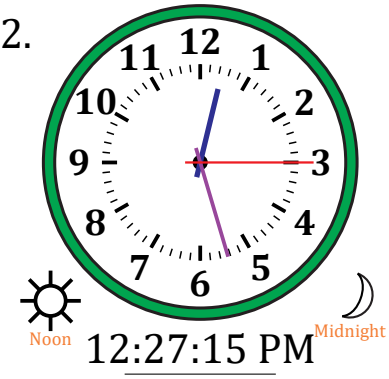

12:27:15 PM

3. 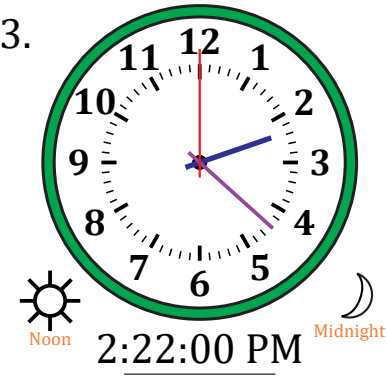

2:22:00 PM

4. 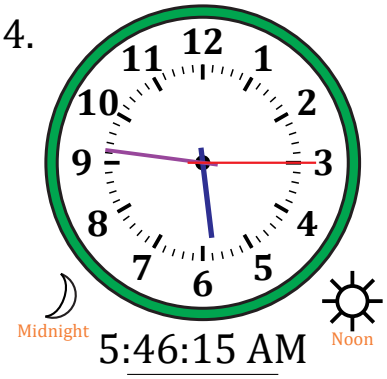

5:46:15 AM

5. 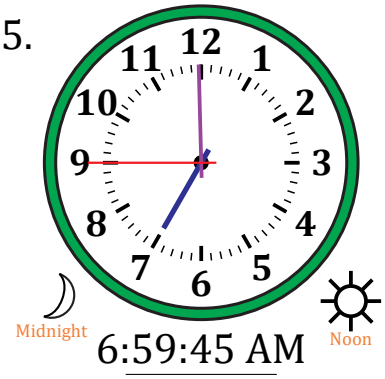

6:59:45 AM

6. 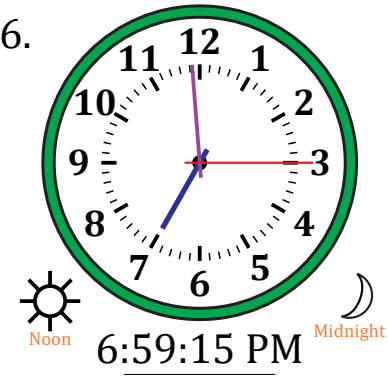

6:59:15 PM

7. 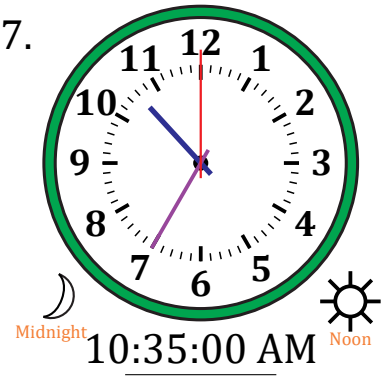

10:35:00 AM

8. 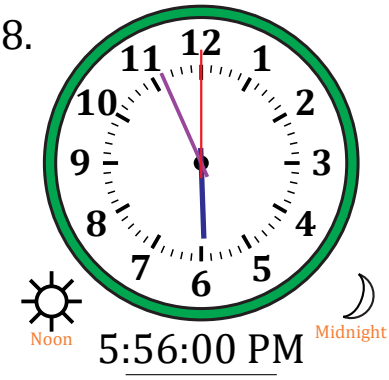

5:56:00 PM

9. 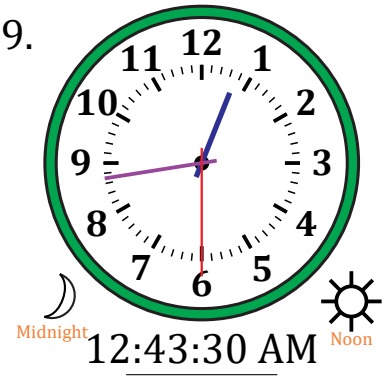

12:43:30 AM

10. 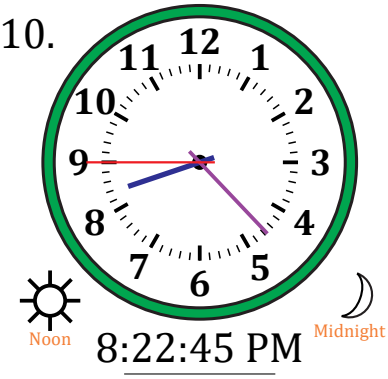

8:22:45 PM

11. 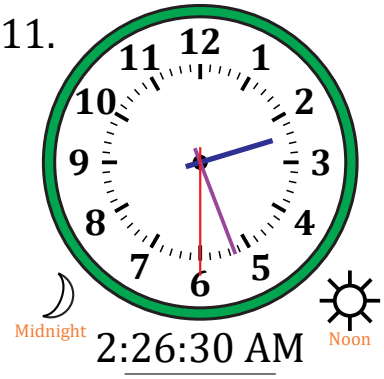

2:26:30 AM

12. 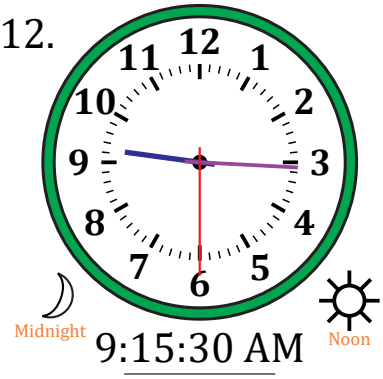

9:15:30 AM