Sketching Time on Analog Clocks (A)

Name: _____ Date: _____

Sketch each time on the clock face above it.

1. 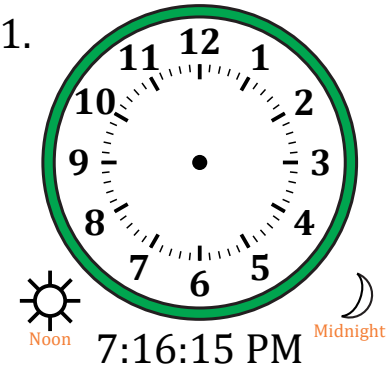

7:16:15 PM

2. 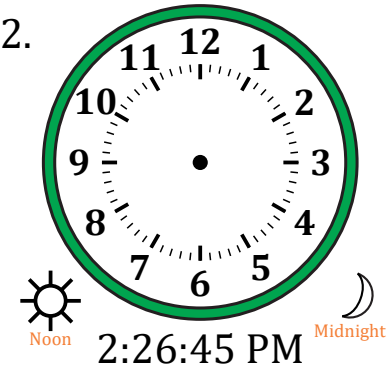

2:26:45 PM

3. 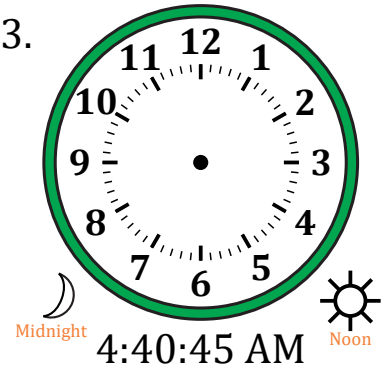

4:40:45 AM

4. 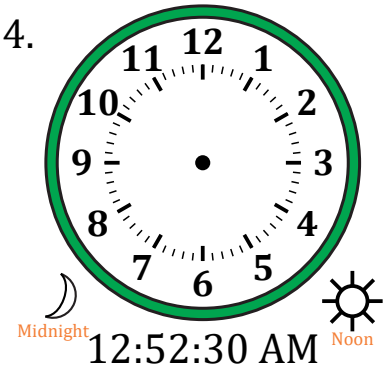

12:52:30 AM

5. 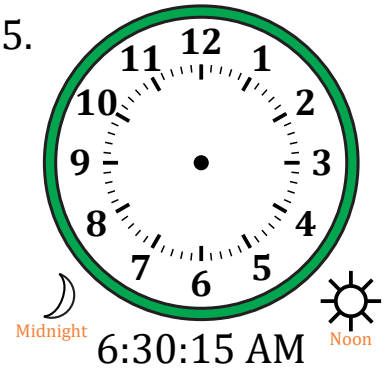

6:30:15 AM

6. 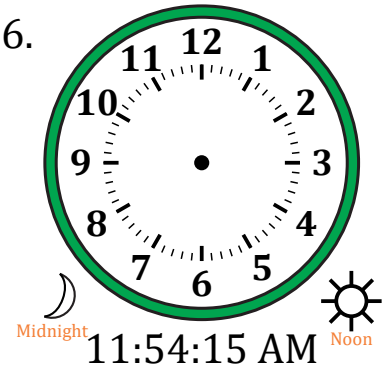

11:54:15 AM

7. 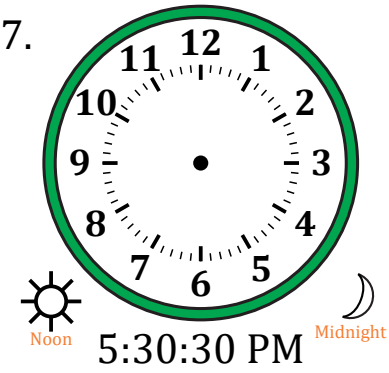

5:30:30 PM

8. 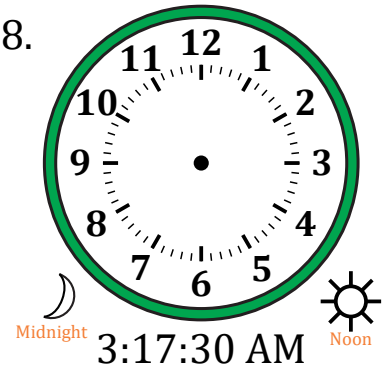

3:17:30 AM

9. 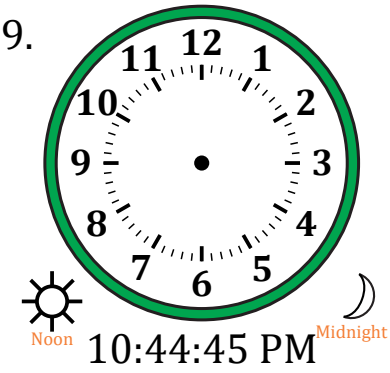

10:44:45 PM

10. 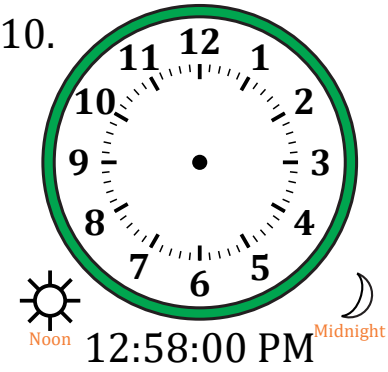

12:58:00 PM

11. 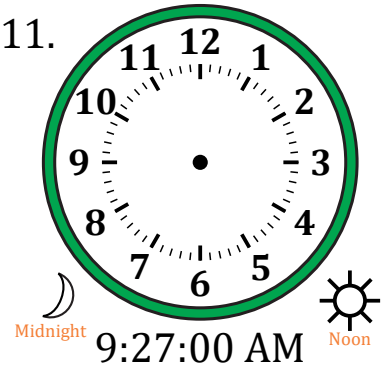

9:27:00 AM

12. 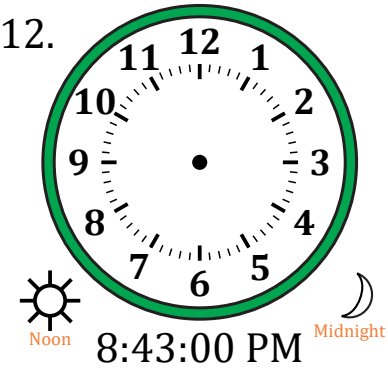

8:43:00 PM

Sketching Time on Analog Clocks (A) Answers

Name: _____ Date: _____

Sketch each time on the clock face above it.

1. 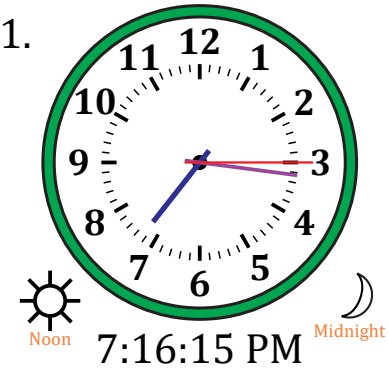

7:16:15 PM

2. 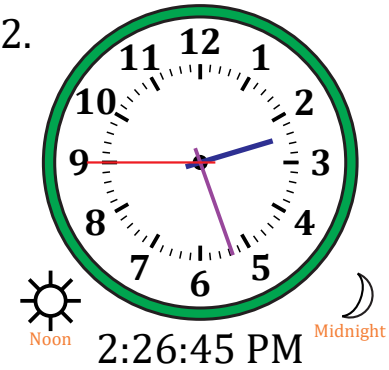

2:26:45 PM

3. 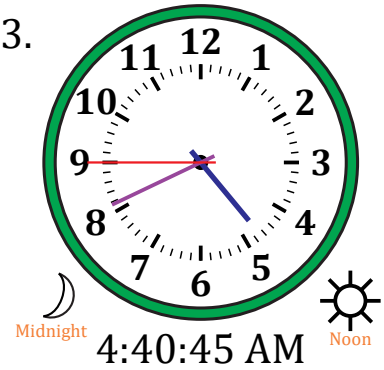

4:40:45 AM

4. 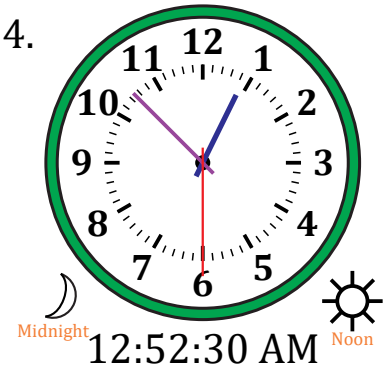

12:52:30 AM

5. 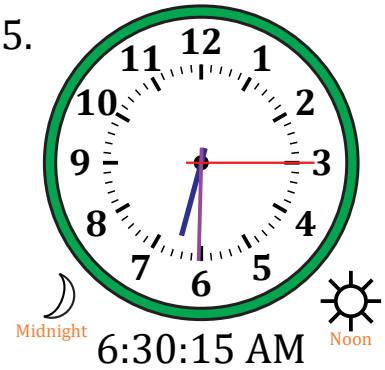

6:30:15 AM

6. 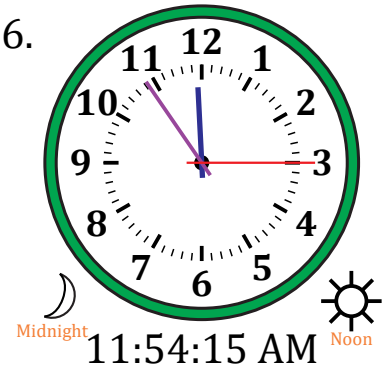

11:54:15 AM

7. 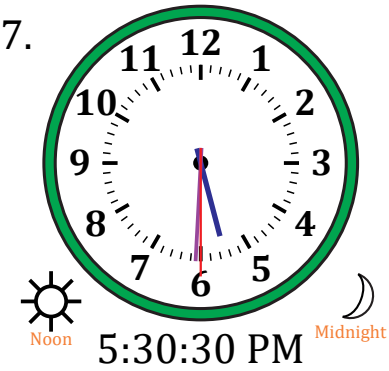

5:30:30 PM

8. 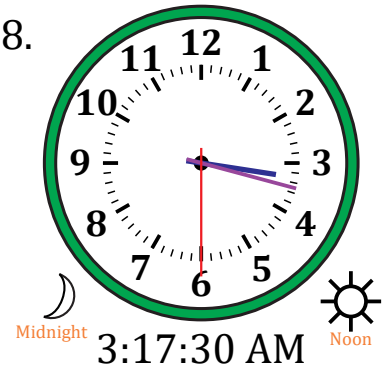

3:17:30 AM

9. 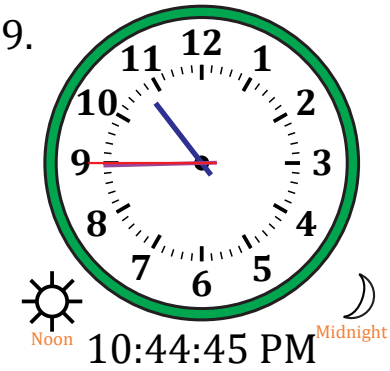

10:44:45 PM

10. 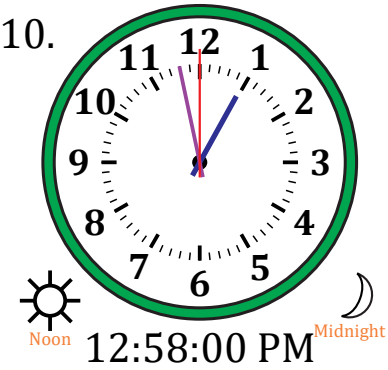

12:58:00 PM

11. 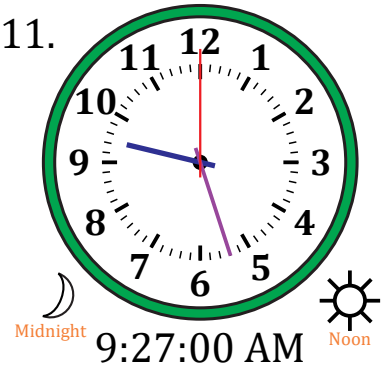

9:27:00 AM

12. 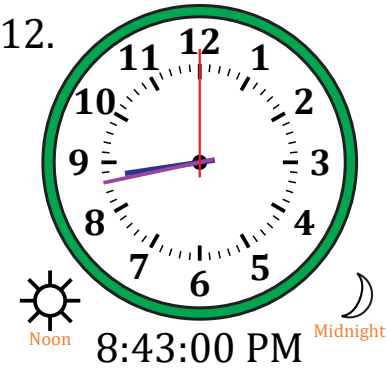

8:43:00 PM

Sketching Time on Analog Clocks (B)

Name: _____ Date: _____

Sketch each time on the clock face above it.

1. 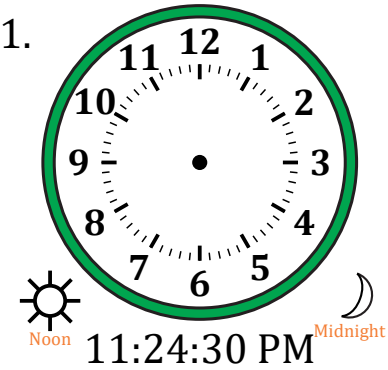

11:24:30 PM

2. 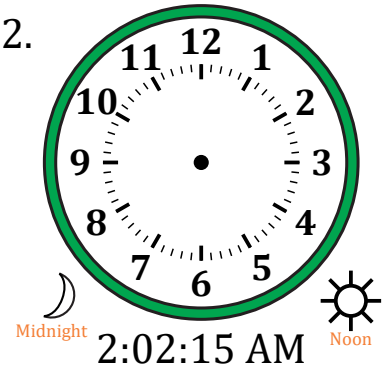

2:02:15 AM

3. 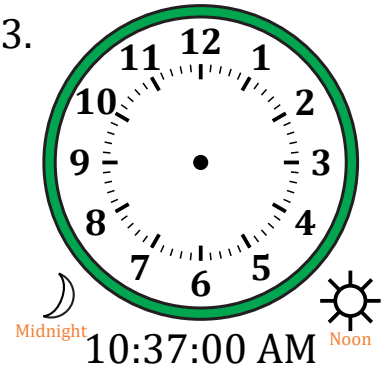

10:37:00 AM

4. 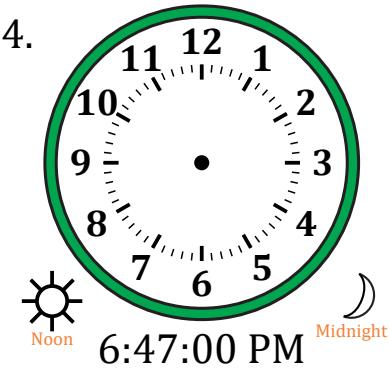

6:47:00 PM

5. 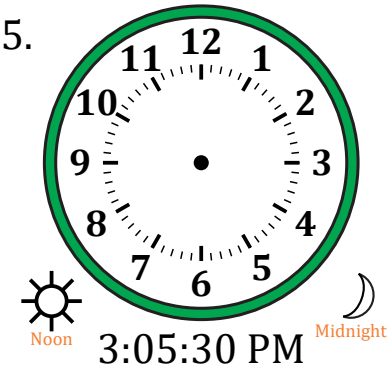

3:05:30 PM

6. 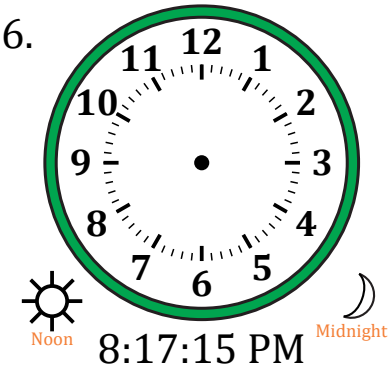

8:17:15 PM

7. 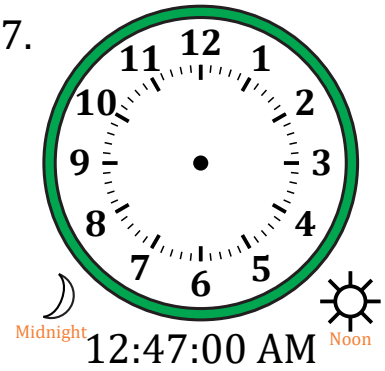

12:47:00 AM

8. 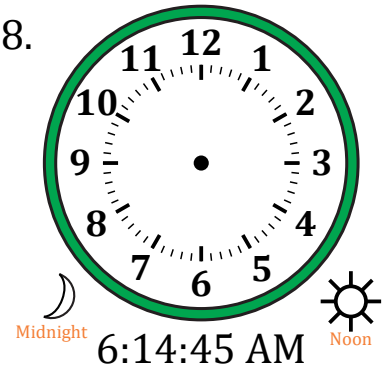

6:14:45 AM

9. 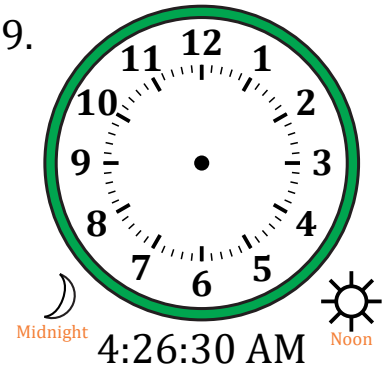

4:26:30 AM

10. 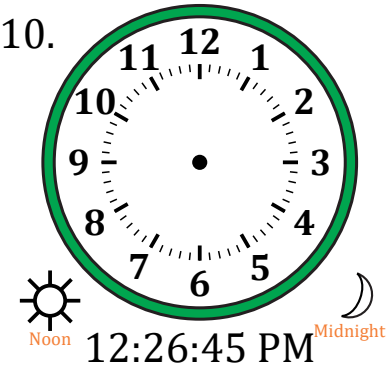

12:26:45 PM

11. 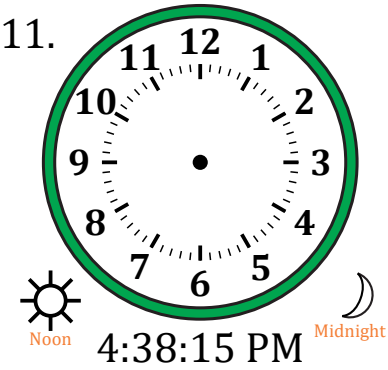

4:38:15 PM

12. 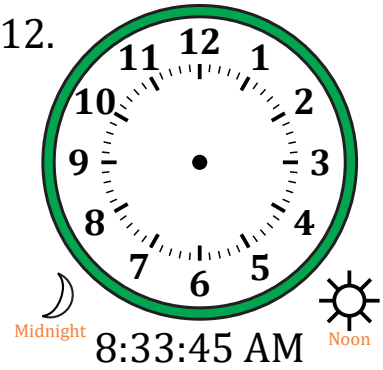

8:33:45 AM

Sketching Time on Analog Clocks (B) Answers

Name: _____ Date: _____

Sketch each time on the clock face above it.

1. 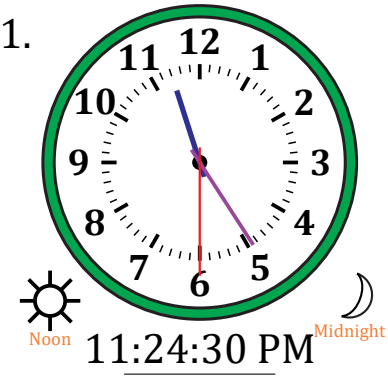

11:24:30 PM

2. 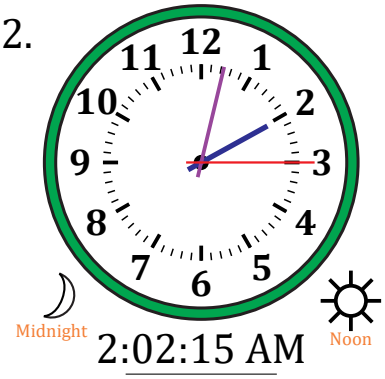

2:02:15 AM

3. 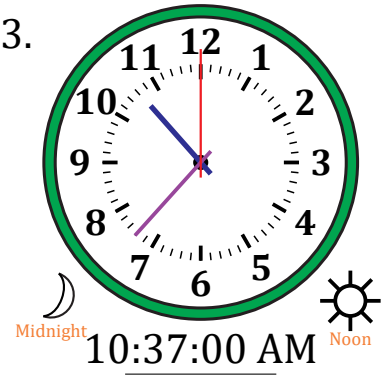

10:37:00 AM

4. 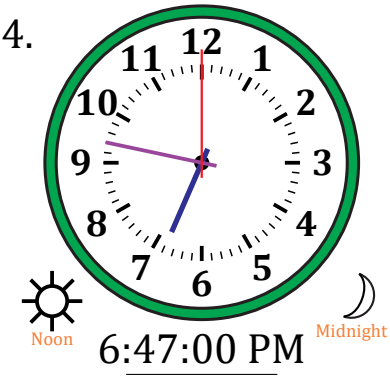

6:47:00 PM

5. 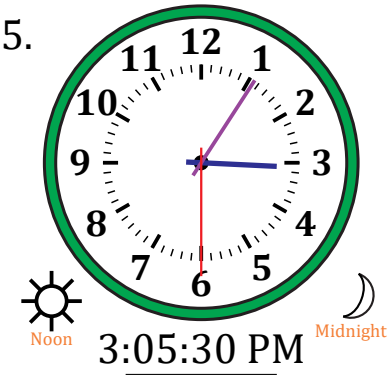

3:05:30 PM

6. 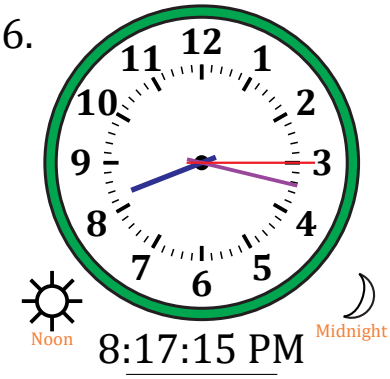

8:17:15 PM

7. 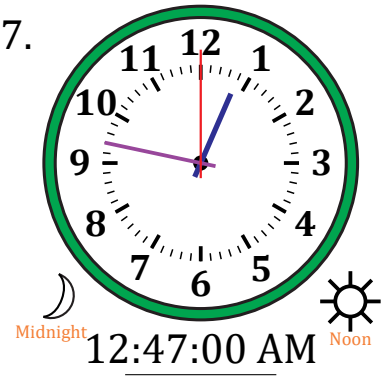

12:47:00 AM

8. 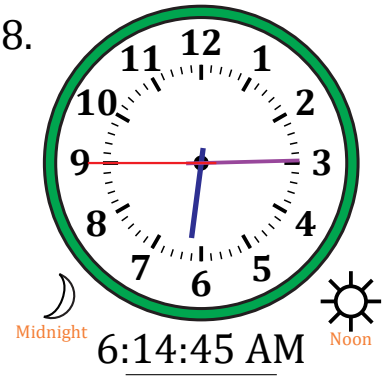

6:14:45 AM

9. 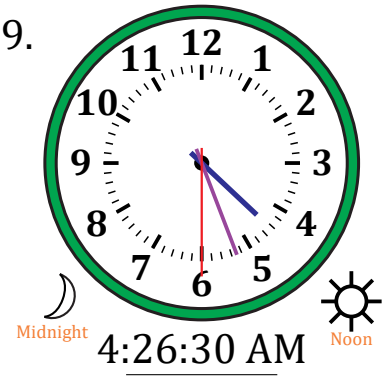

4:26:30 AM

10. 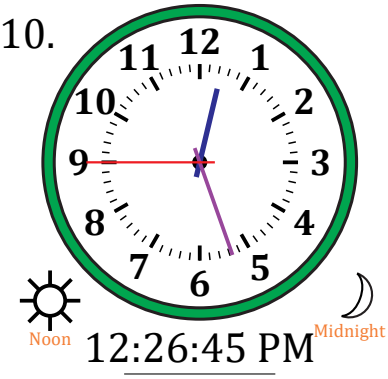

12:26:45 PM

11. 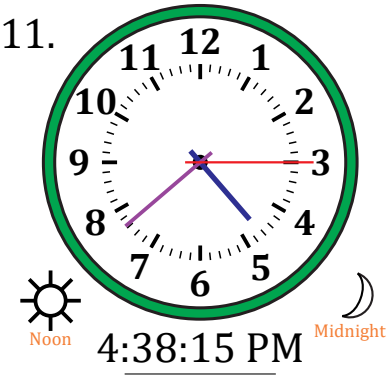

4:38:15 PM

12. 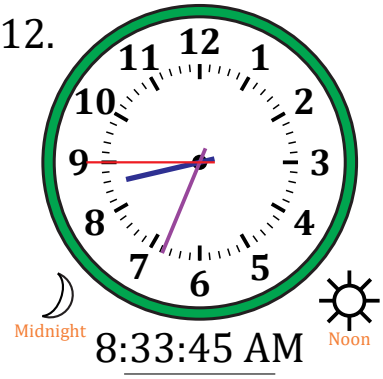

8:33:45 AM

Sketching Time on Analog Clocks (C)

Name: _____ Date: _____

Sketch each time on the clock face above it.

1. 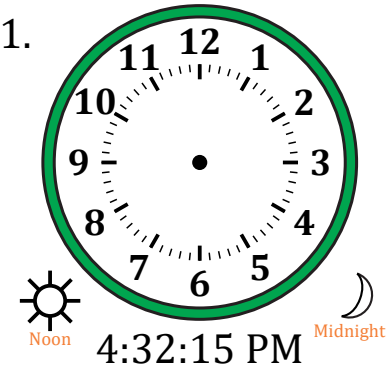

4:32:15 PM

2. 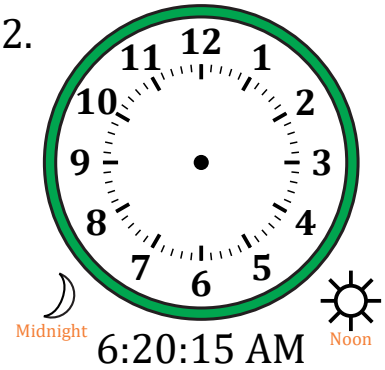

6:20:15 AM

3. 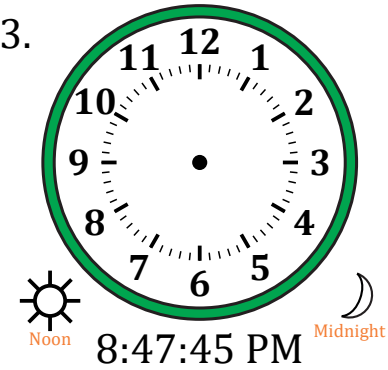

8:47:45 PM

4. 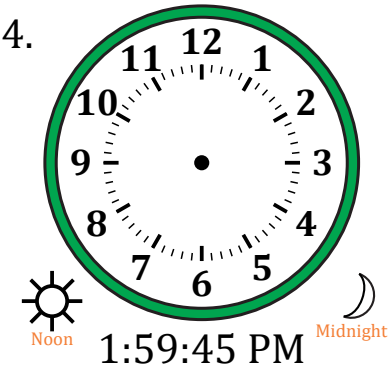

1:59:45 PM

5. 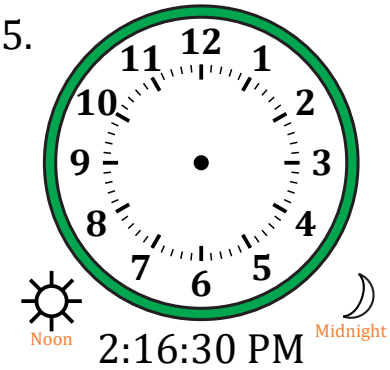

2:16:30 PM

6. 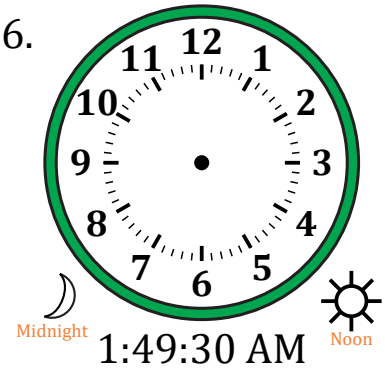

1:49:30 AM

7. 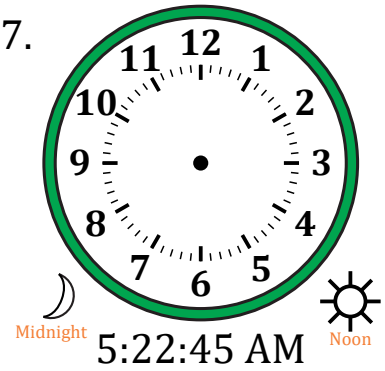

5:22:45 AM

8. 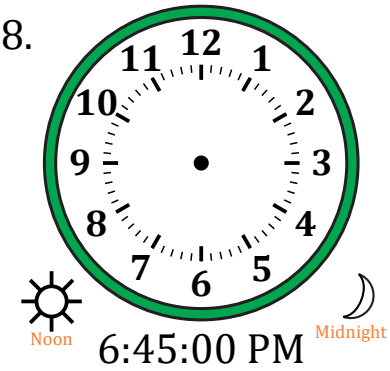

6:45:00 PM

9. 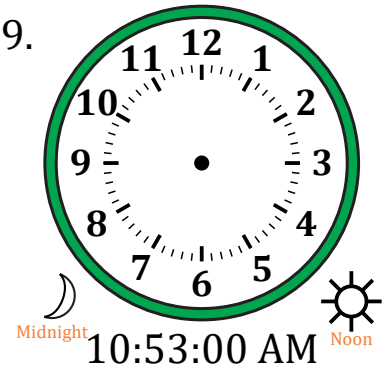

10:53:00 AM

10. 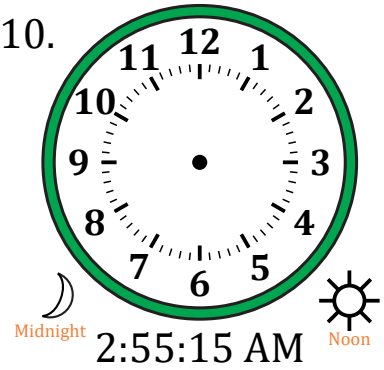

2:55:15 AM

11. 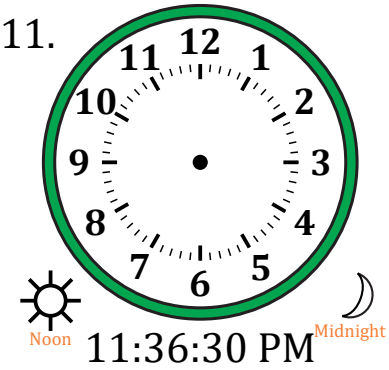

11:36:30 PM

12. 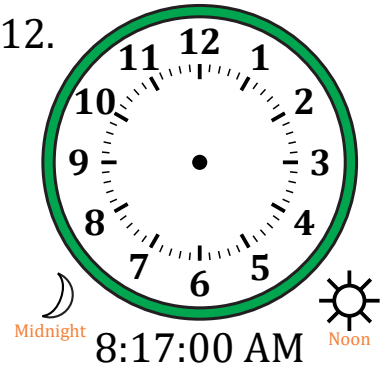

8:17:00 AM

Sketching Time on Analog Clocks (C) Answers

Name: _____ Date: _____

Sketch each time on the clock face above it.

1. 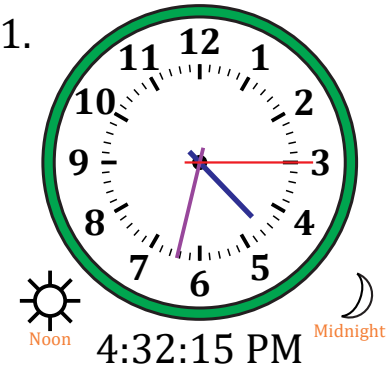

4:32:15 PM

2. 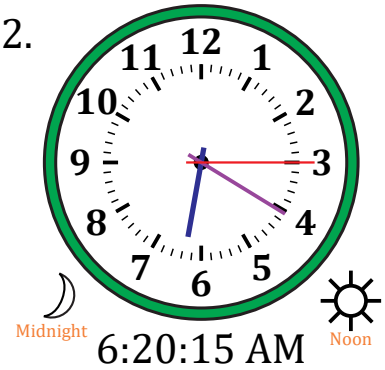

6:20:15 AM

3. 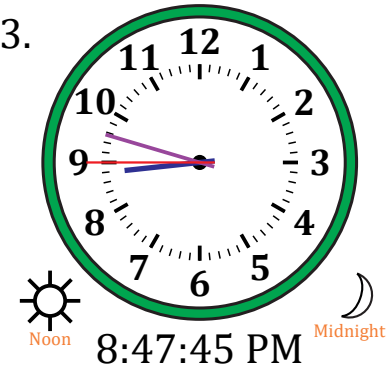

8:47:45 PM

4. 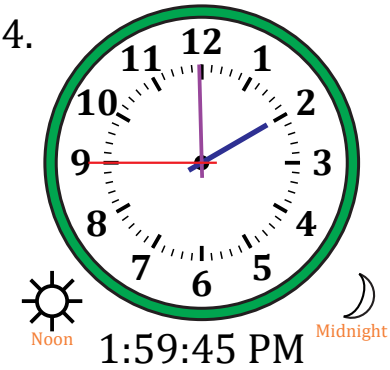

1:59:45 PM

5. 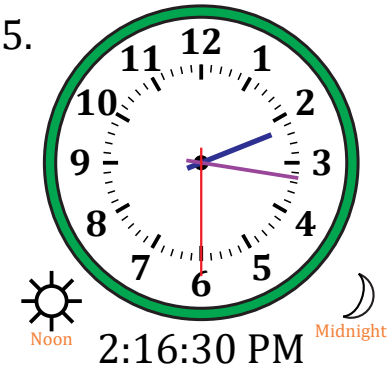

2:16:30 PM

6. 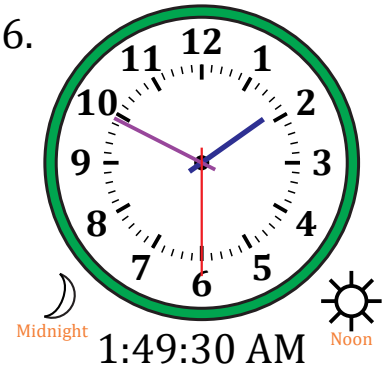

1:49:30 AM

7. 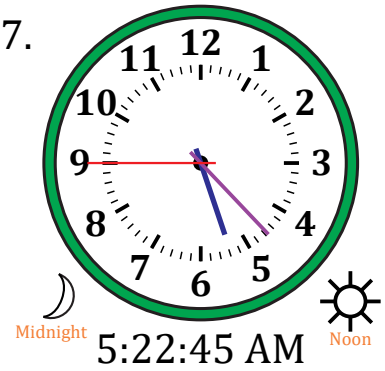

5:22:45 AM

8. 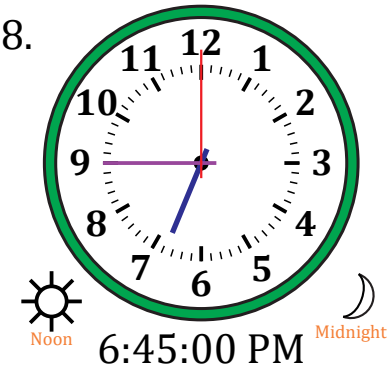

6:45:00 PM

9. 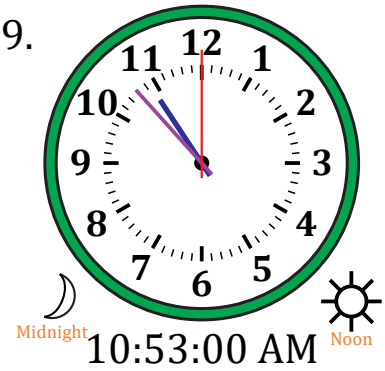

10:53:00 AM

10. 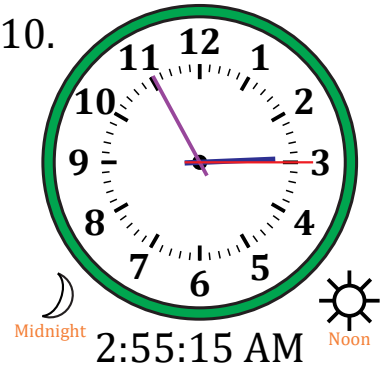

2:55:15 AM

11. 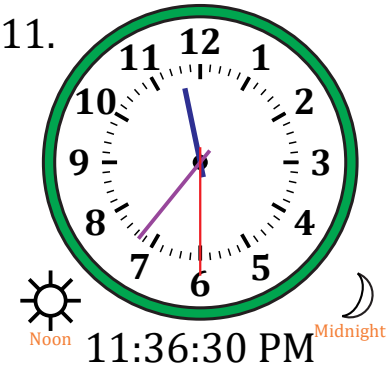

11:36:30 PM

12. 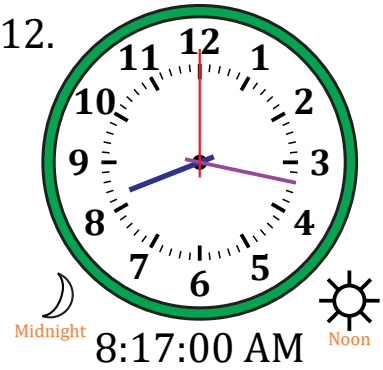

8:17:00 AM

Sketching Time on Analog Clocks (D)

Name: _____ Date: _____

Sketch each time on the clock face above it.

1. 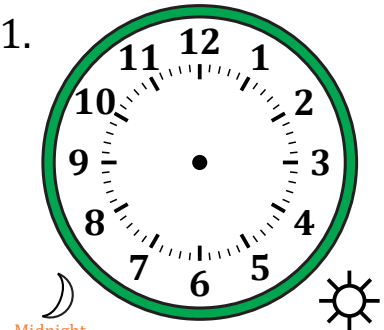

8:25:45 AM

2. 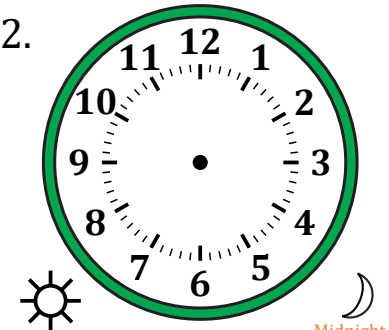

8:59:30 PM

3. 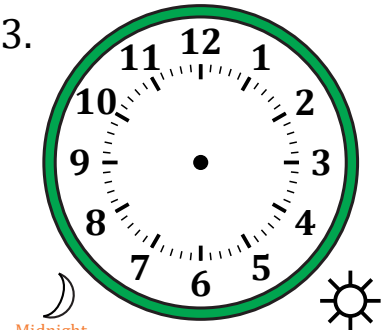

1:24:30 AM

4. 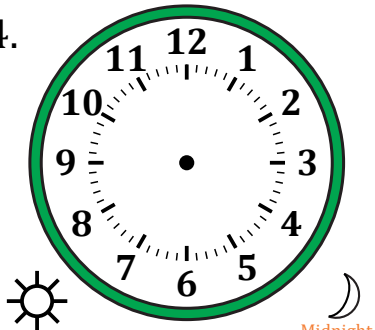

1:16:30 PM

5. 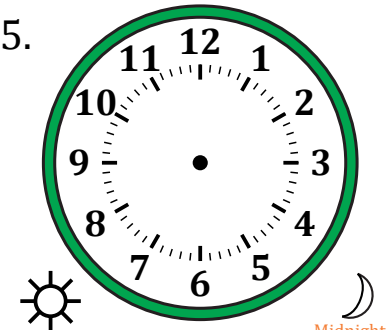

4:04:00 PM

6. 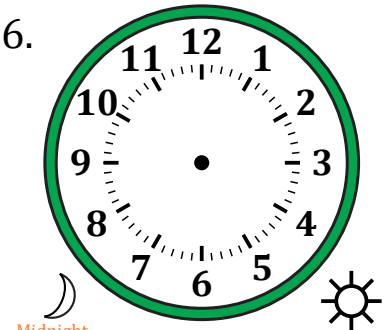

5:53:15 AM

7. 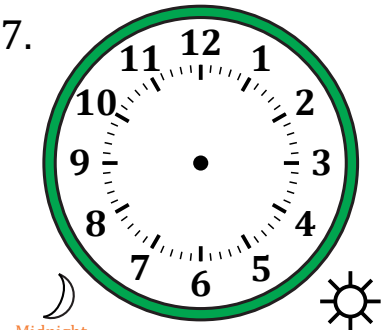

6:50:00 AM

8. 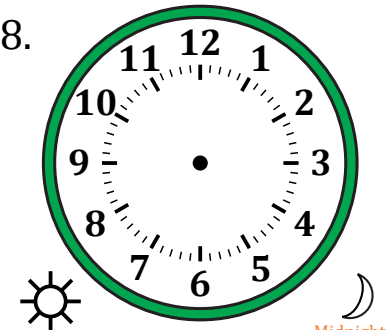

7:58:15 PM

9. 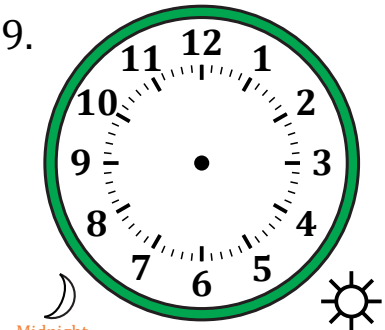

10:31:45 AM

10. 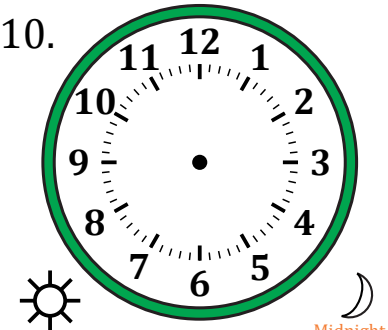

3:34:15 PM

11. 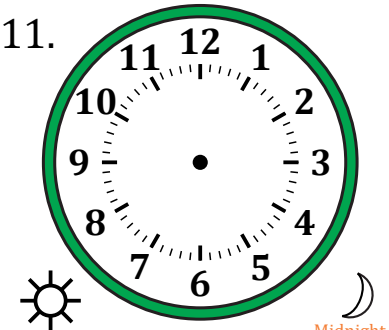

11:31:45 PM

12. 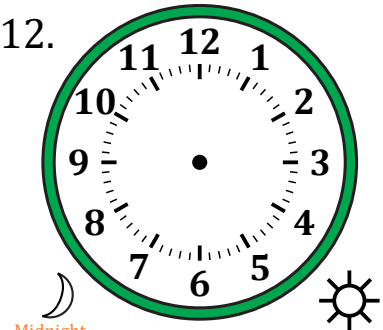

3:37:00 AM

Sketching Time on Analog Clocks (D) Answers

Name: _____ Date: _____

Sketch each time on the clock face above it.

1. 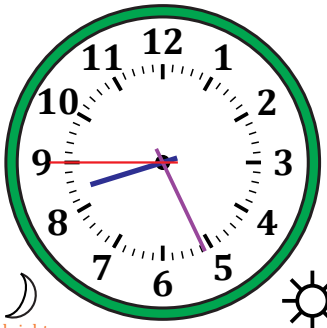

8:25:45 AM

2. 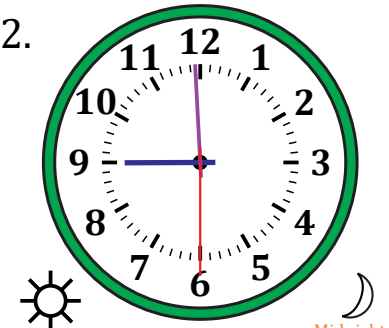

8:59:30 PM

3. 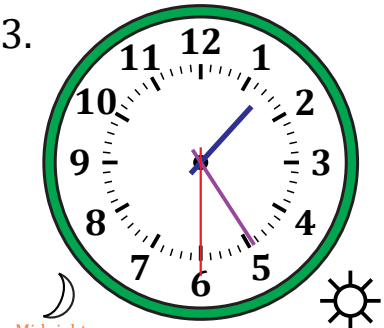

1:24:30 AM

4. 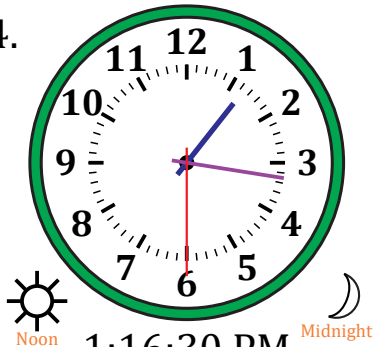

1:16:30 PM

5. 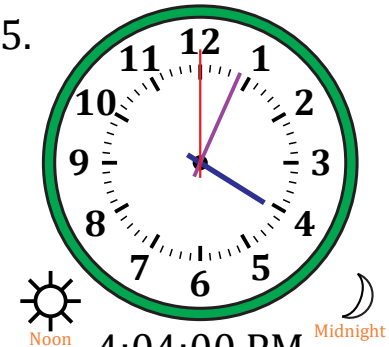

4:04:00 PM

6. 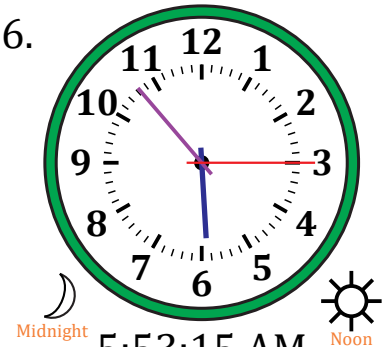

5:53:15 AM

7. 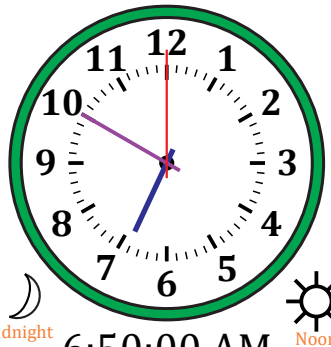

6:50:00 AM

8. 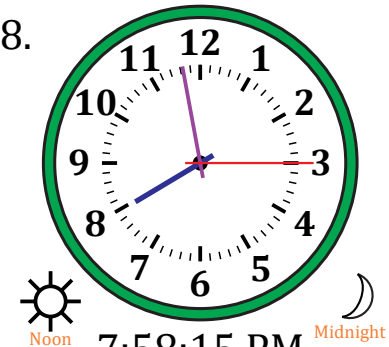

7:58:15 PM

9. 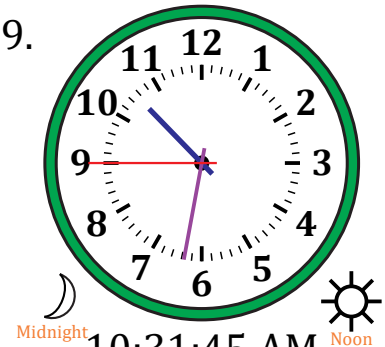

10:31:45 AM

10. 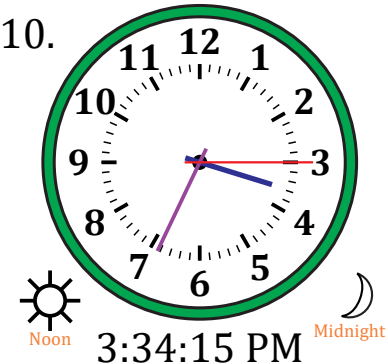

3:34:15 PM

11. 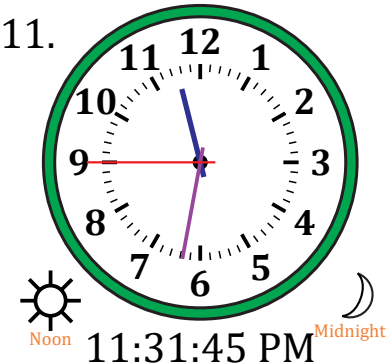

11:31:45 PM

12. 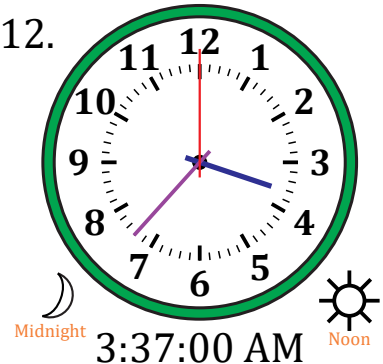

3:37:00 AM

Sketching Time on Analog Clocks (E)

Name: _____ Date: _____

Sketch each time on the clock face above it.

1. 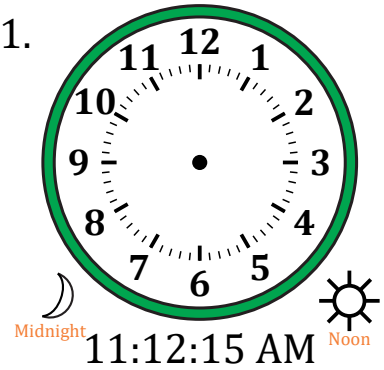

11:12:15 AM

2. 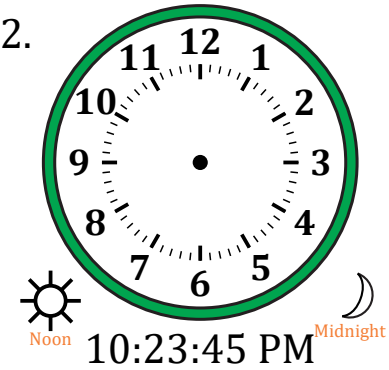

10:23:45 PM

3. 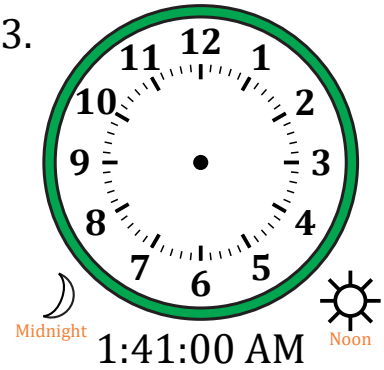

1:41:00 AM

4. 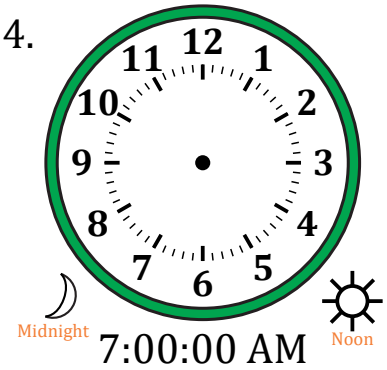

7:00:00 AM

5. 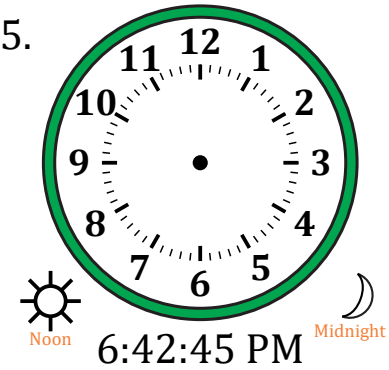

6:42:45 PM

6. 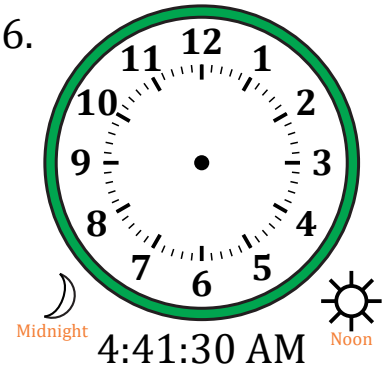

4:41:30 AM

7. 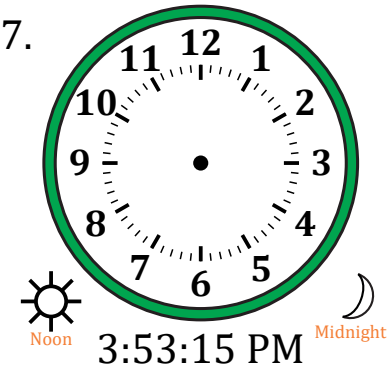

3:53:15 PM

8. 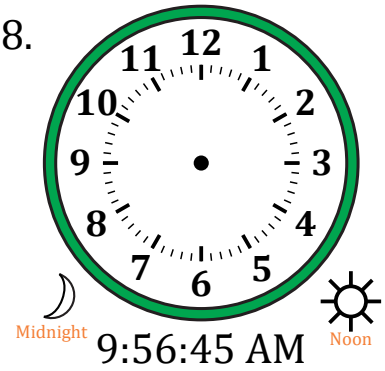

9:56:45 AM

9. 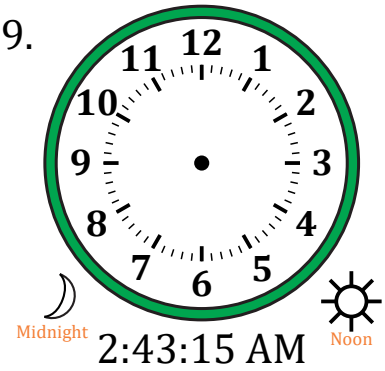

2:43:15 AM

10. 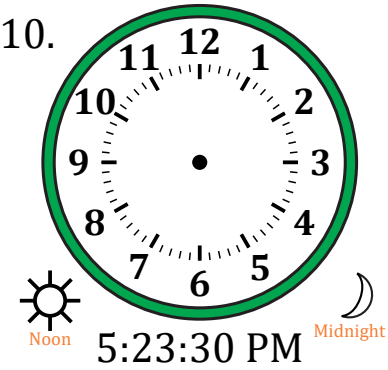

5:23:30 PM

11. 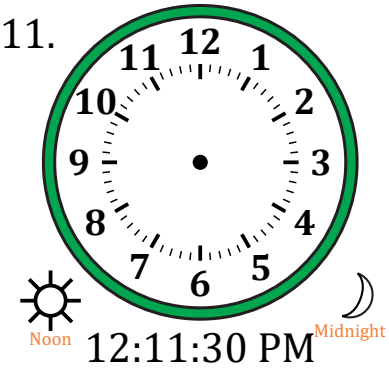

12:11:30 PM

12. 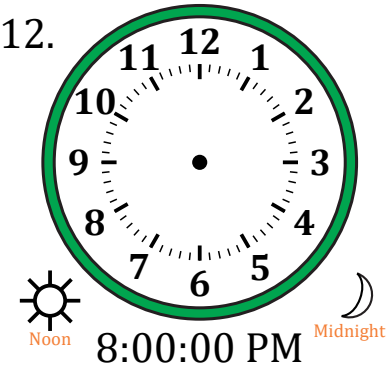

8:00:00 PM

Sketching Time on Analog Clocks (E) Answers

Name: _____ Date: _____

Sketch each time on the clock face above it.

1. 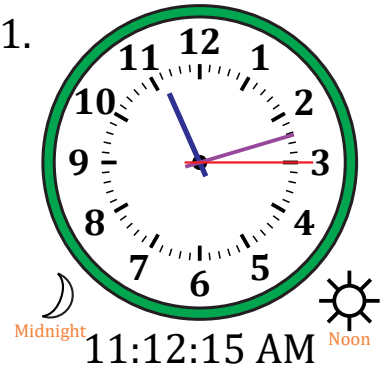

11:12:15 AM

2. 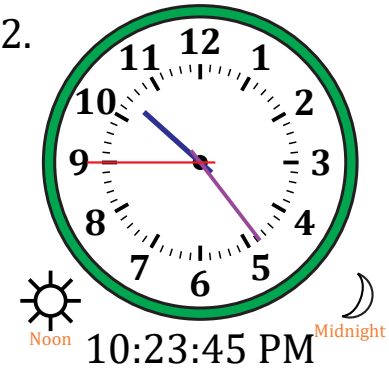

10:23:45 PM

3. 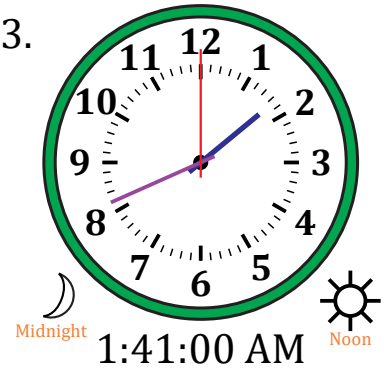

1:41:00 AM

4. 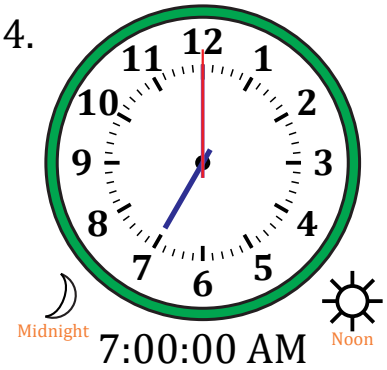

7:00:00 AM

5. 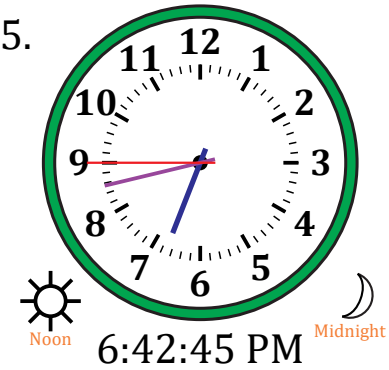

6:42:45 PM

6. 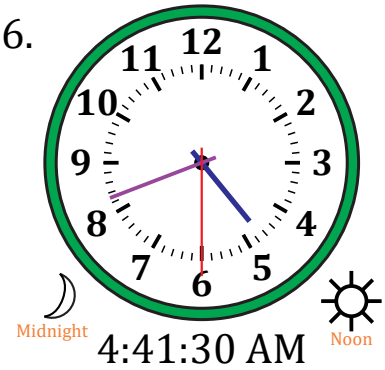

4:41:30 AM

7. 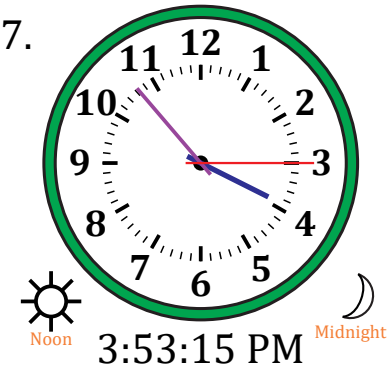

3:53:15 PM

8. 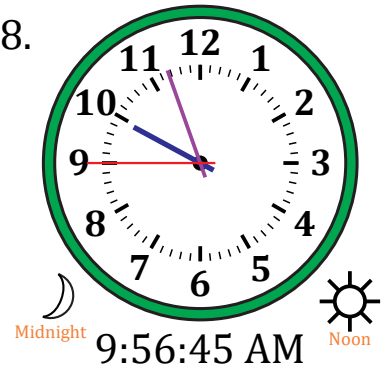

9:56:45 AM

9. 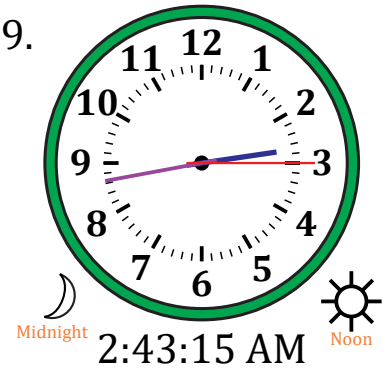

2:43:15 AM

10. 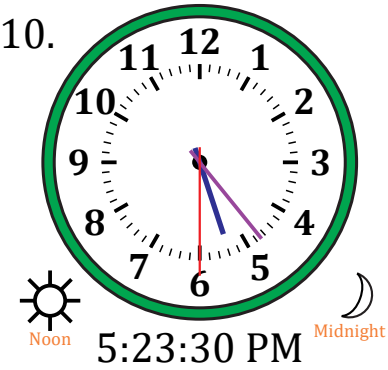

5:23:30 PM

11. 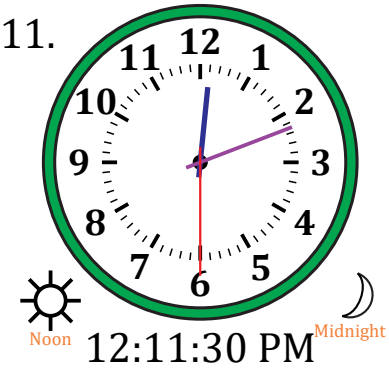

12:11:30 PM

12. 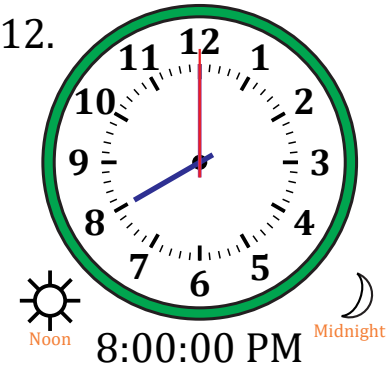

8:00:00 PM

Sketching Time on Analog Clocks (F)

Name: _____ Date: _____

Sketch each time on the clock face above it.

1. 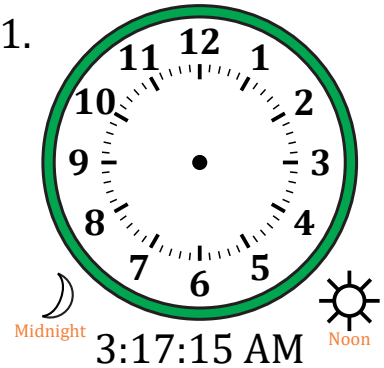

3:17:15 AM

2. 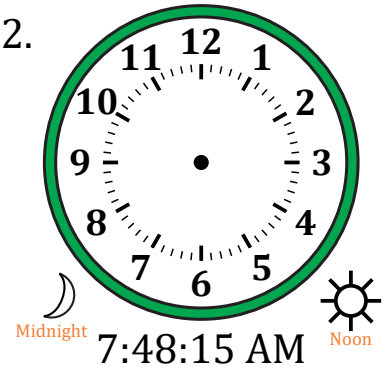

7:48:15 AM

3. 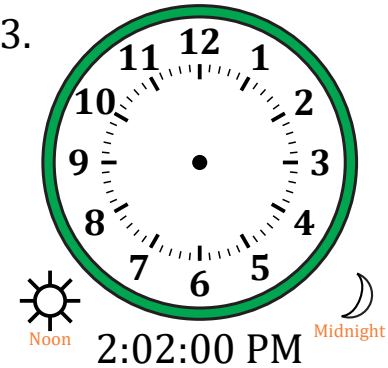

2:02:00 PM

4. 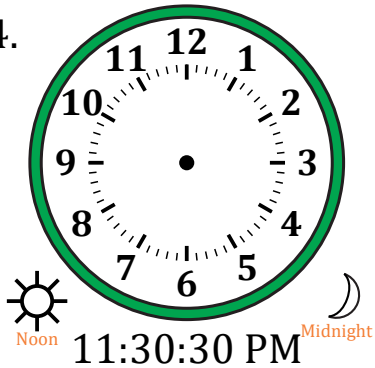

11:30:30 PM

5. 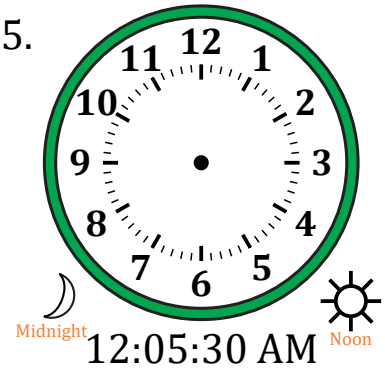

12:05:30 AM

6. 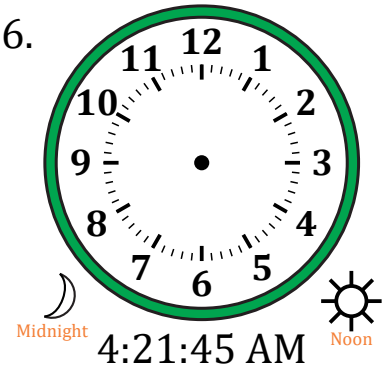

4:21:45 AM

7. 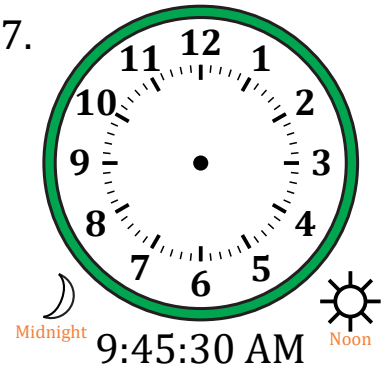

9:45:30 AM

8. 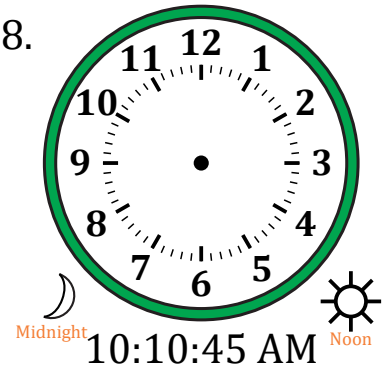

10:10:45 AM

9. 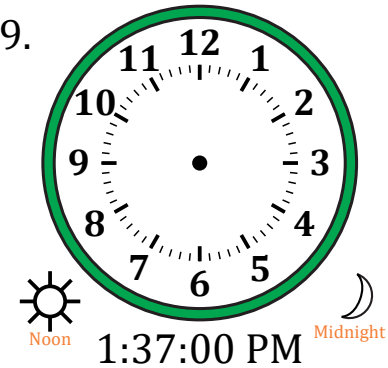

1:37:00 PM

10. 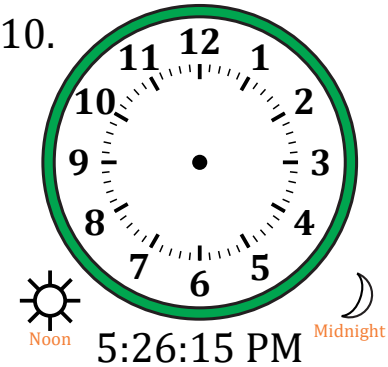

5:26:15 PM

11. 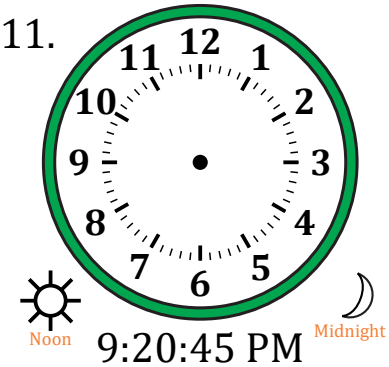

9:20:45 PM

12. 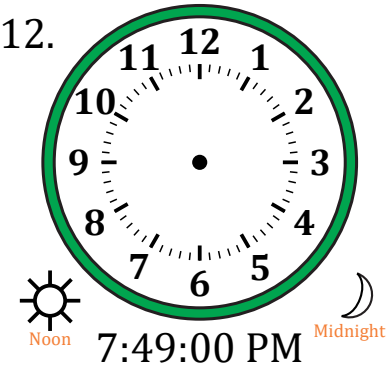

7:49:00 PM

Sketching Time on Analog Clocks (F) Answers

Name: _____ Date: _____

Sketch each time on the clock face above it.

1. 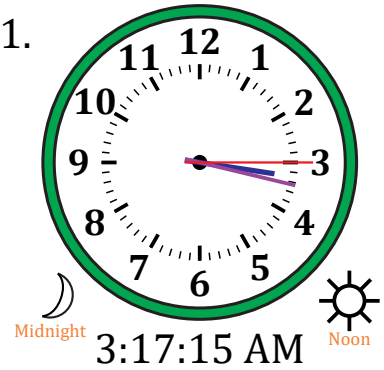

3:17:15 AM

2. 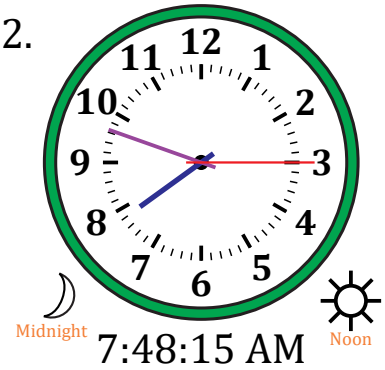

7:48:15 AM

3. 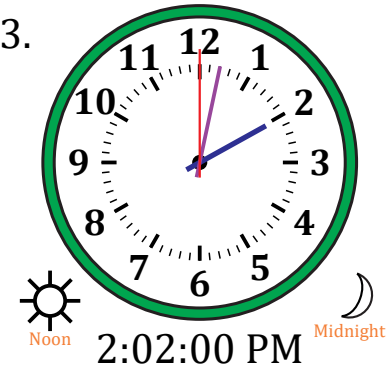

2:02:00 PM

4. 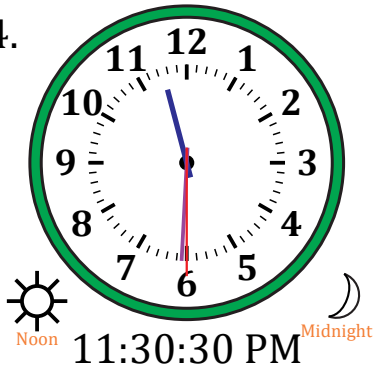

11:30:30 PM

5. 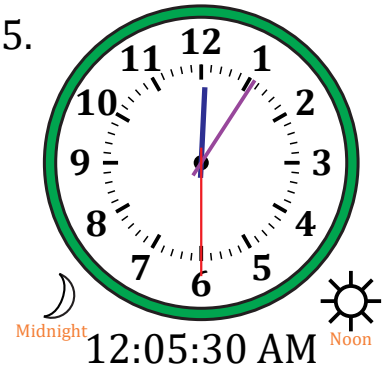

12:05:30 AM

6. 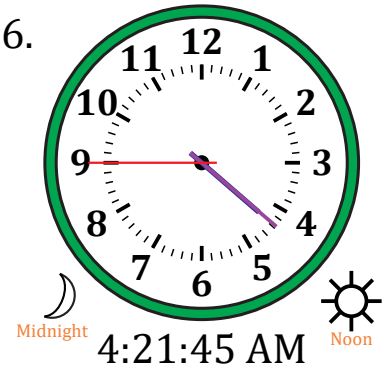

4:21:45 AM

7. 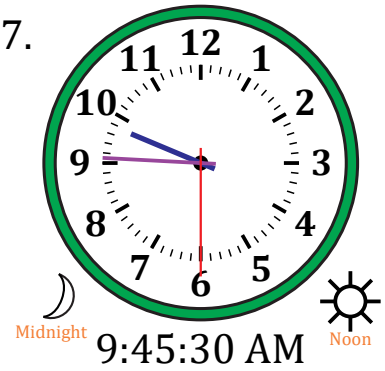

9:45:30 AM

8. 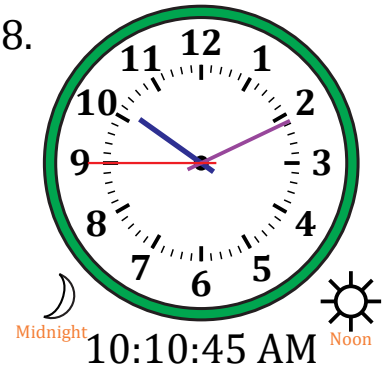

10:10:45 AM

9. 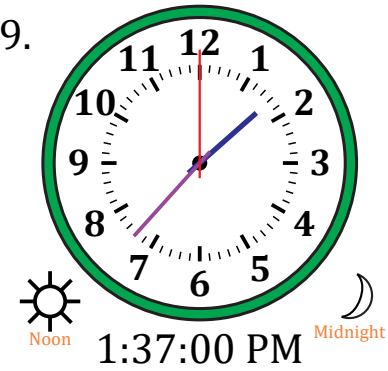

1:37:00 PM

10. 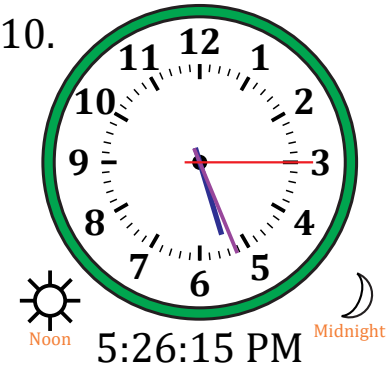

5:26:15 PM

11. 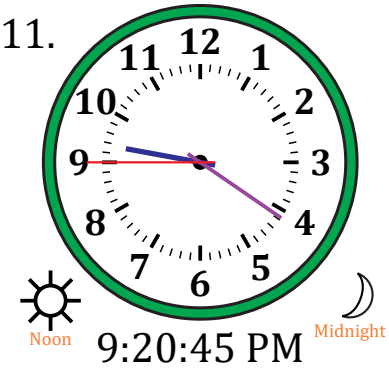

9:20:45 PM

12. 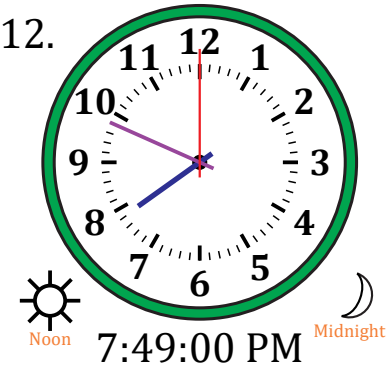

7:49:00 PM

Sketching Time on Analog Clocks (G)

Name: _____ Date: _____

Sketch each time on the clock face above it.

1. 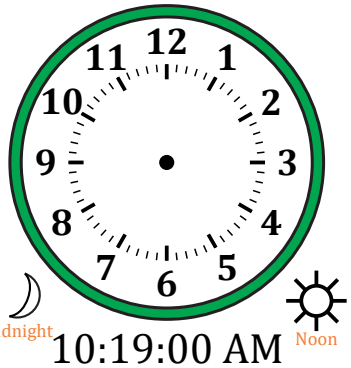

10:19:00 AM

2. 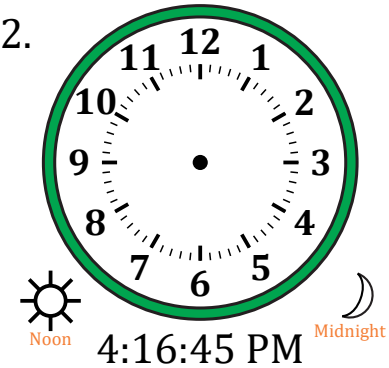

4:16:45 PM

3. 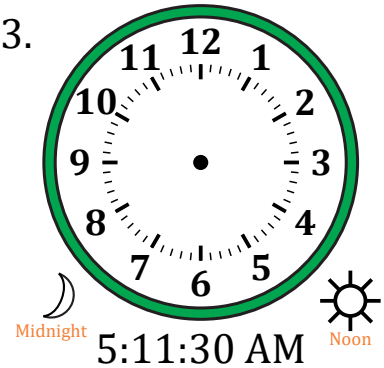

5:11:30 AM

4. 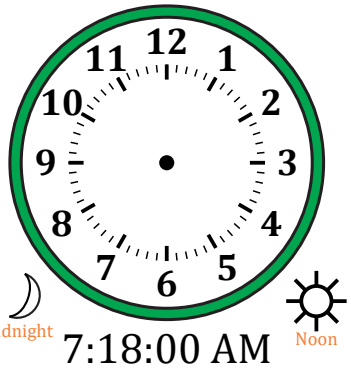

7:18:00 AM

5. 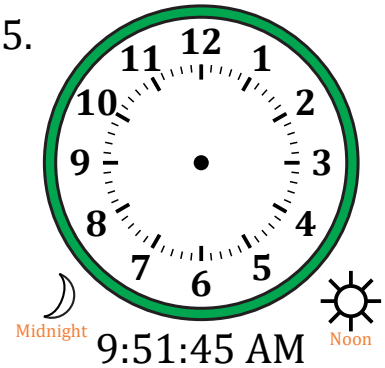

9:51:45 AM

6. 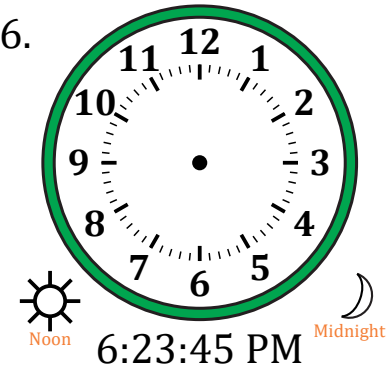

6:23:45 PM

7. 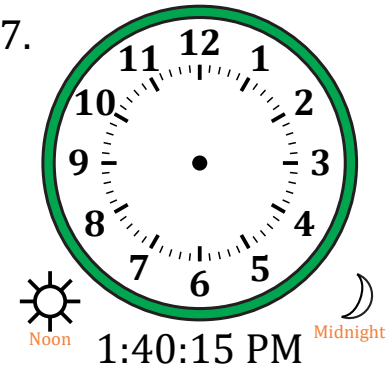

1:40:15 PM

8. 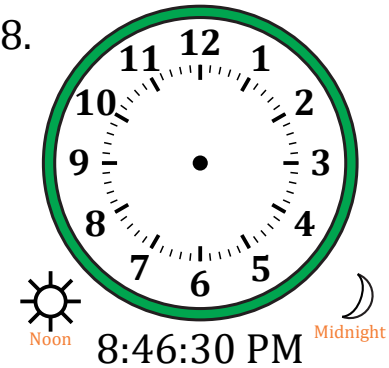

8:46:30 PM

9. 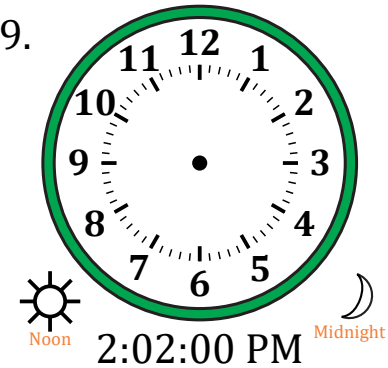

2:02:00 PM

10. 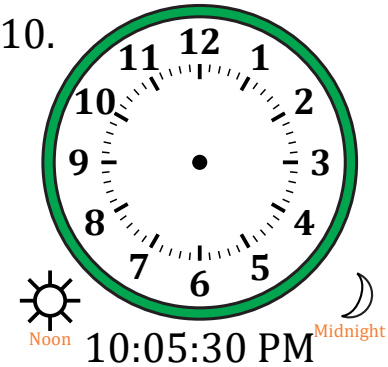

10:05:30 PM

11. 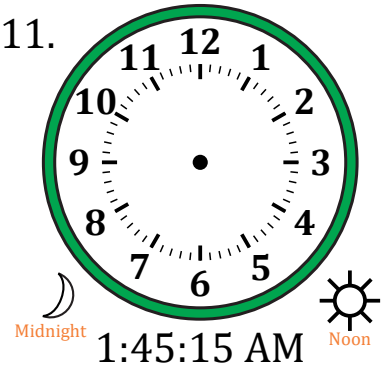

1:45:15 AM

12. 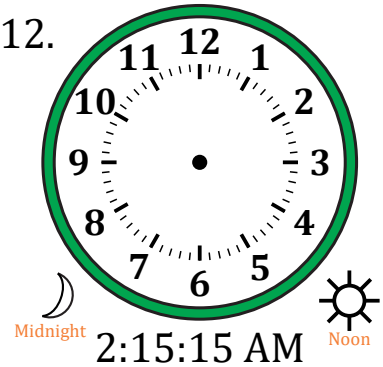

2:15:15 AM

Sketching Time on Analog Clocks (G) Answers

Name: _____ Date: _____

Sketch each time on the clock face above it.

1. 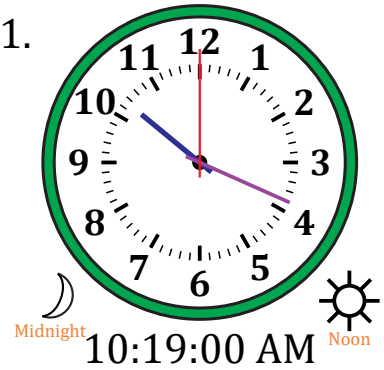

10:19:00 AM

2. 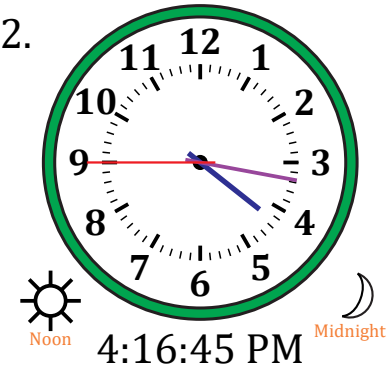

4:16:45 PM

3. 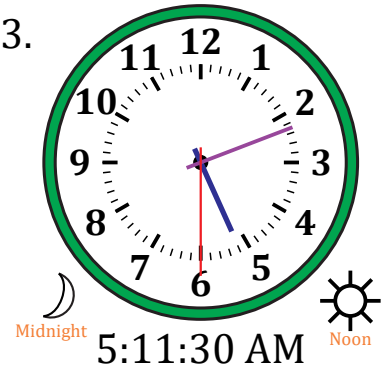

5:11:30 AM

4. 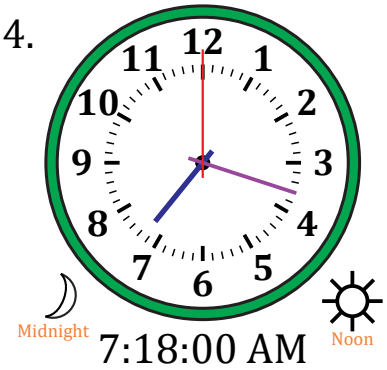

7:18:00 AM

5. 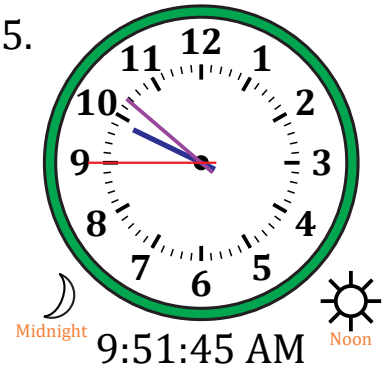

9:51:45 AM

6. 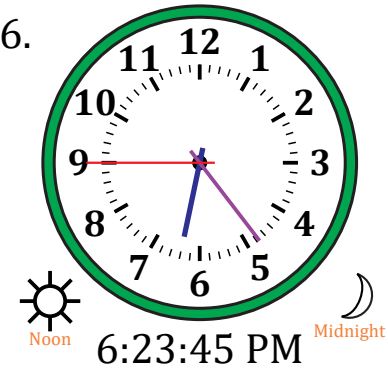

6:23:45 PM

7. 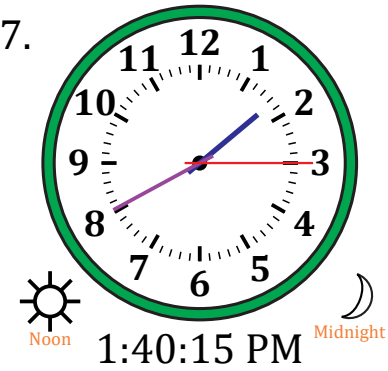

1:40:15 PM

8. 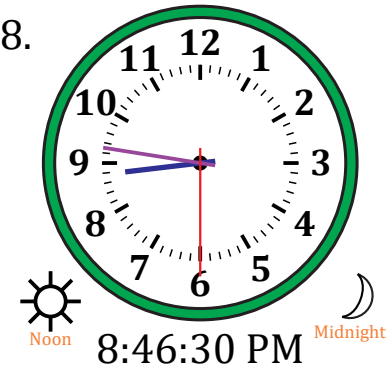

8:46:30 PM

9. 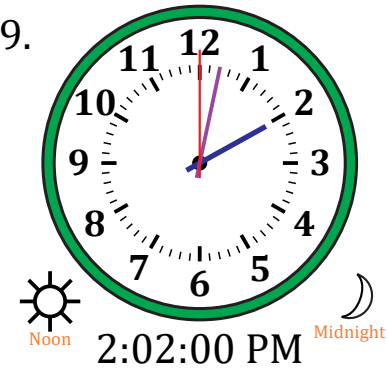

2:02:00 PM

10. 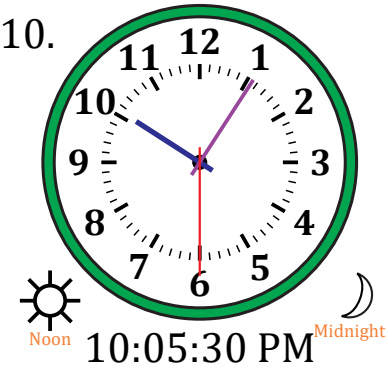

10:05:30 PM

11. 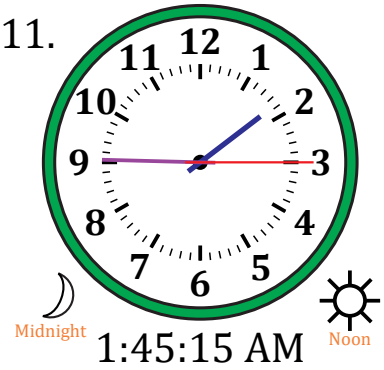

1:45:15 AM

12. 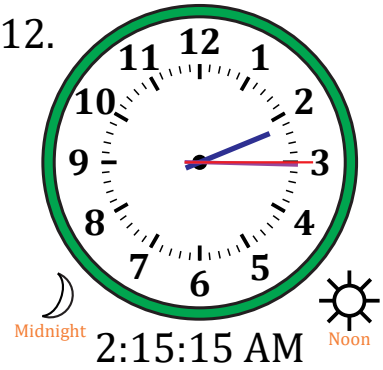

2:15:15 AM

Sketching Time on Analog Clocks (H)

Name: _____ Date: _____

Sketch each time on the clock face above it.

1. 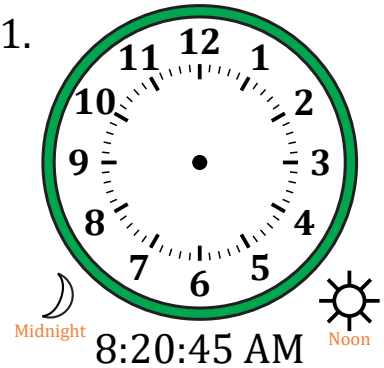

8:20:45 AM

2. 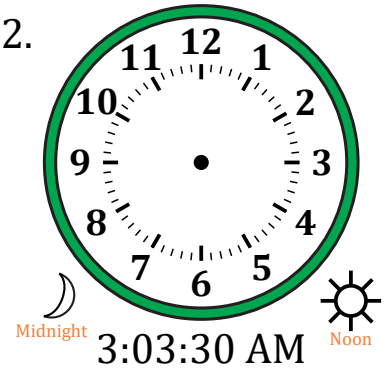

3:03:30 AM

3. 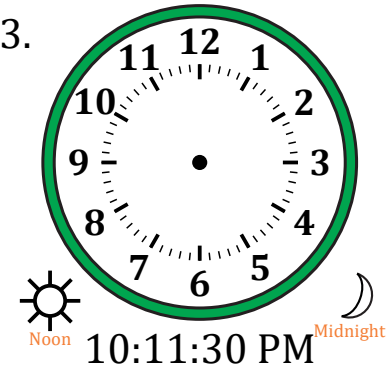

10:11:30 PM

4. 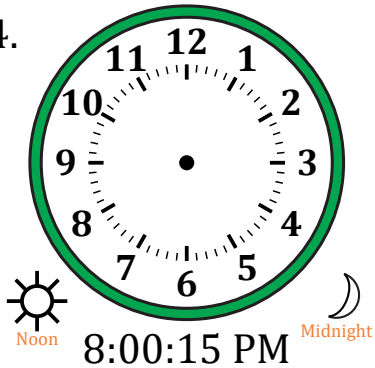

8:00:15 PM

5. 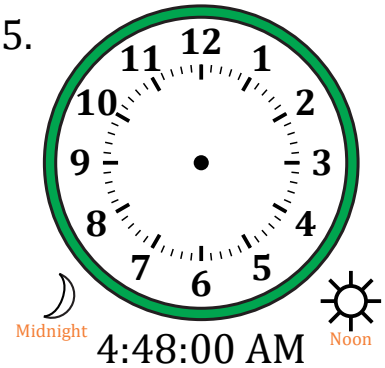

4:48:00 AM

6. 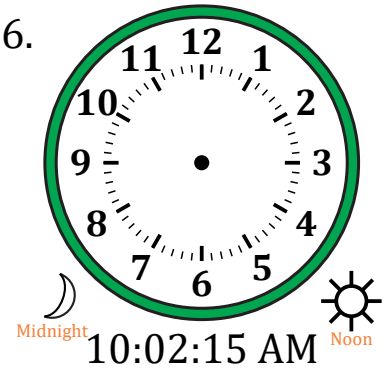

10:02:15 AM

7. 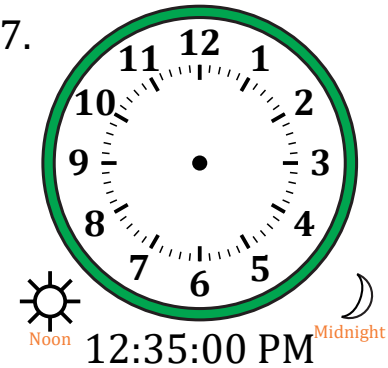

12:35:00 PM

8. 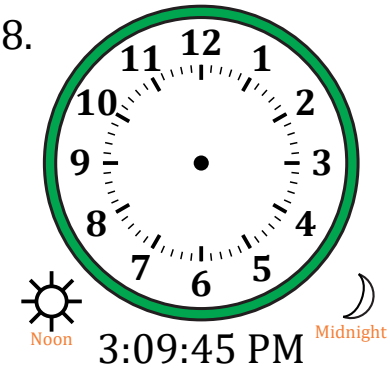

3:09:45 PM

9. 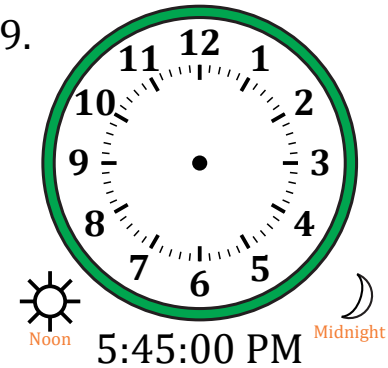

5:45:00 PM

10. 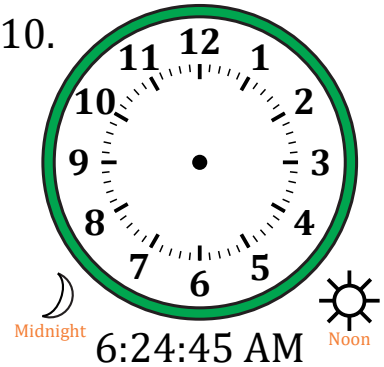

6:24:45 AM

11. 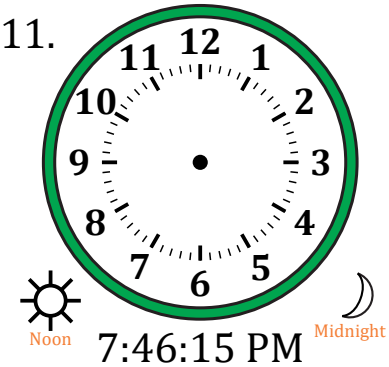

7:46:15 PM

12. 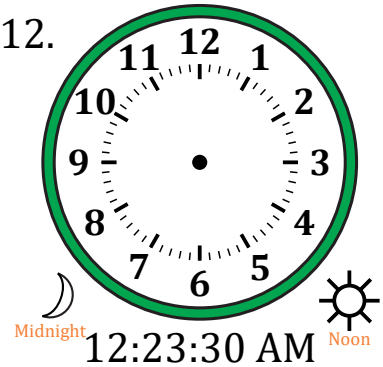

12:23:30 AM

Sketching Time on Analog Clocks (H) Answers

Name: _____ Date: _____

Sketch each time on the clock face above it.

1. 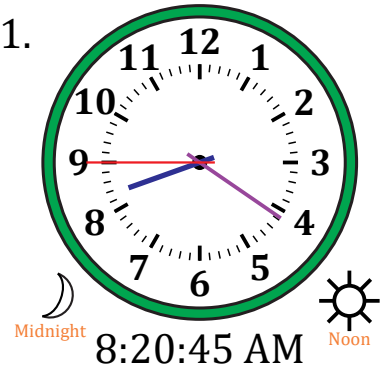

8:20:45 AM

2. 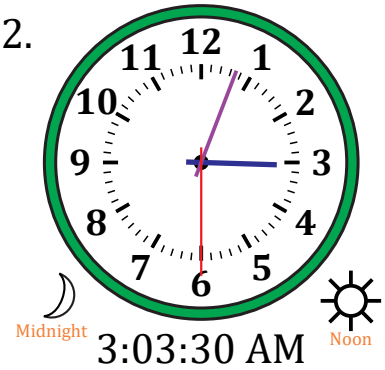

3:03:30 AM

3. 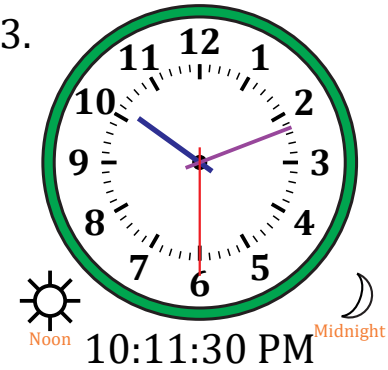

10:11:30 PM

4. 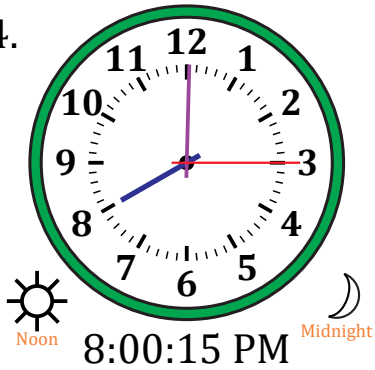

8:00:15 PM

5. 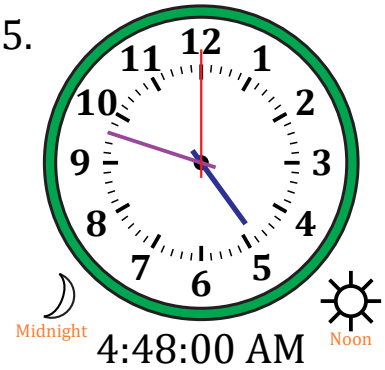

4:48:00 AM

6. 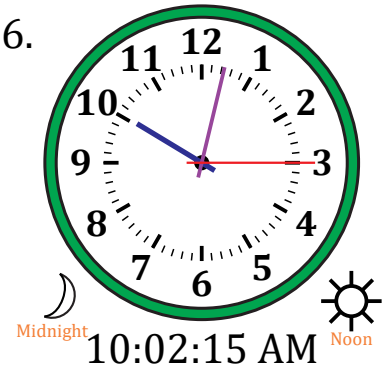

10:02:15 AM

7. 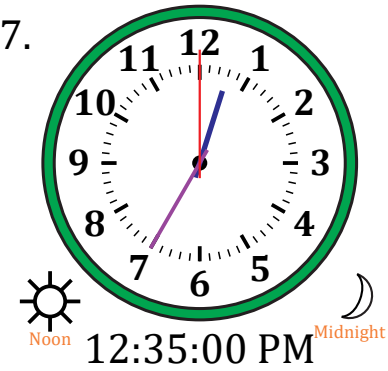

12:35:00 PM

8. 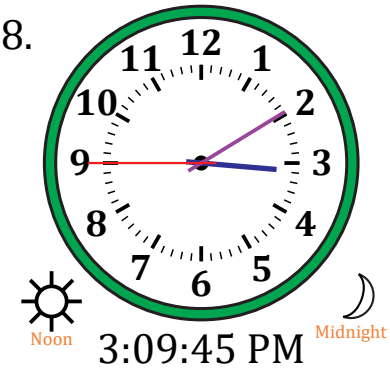

3:09:45 PM

9. 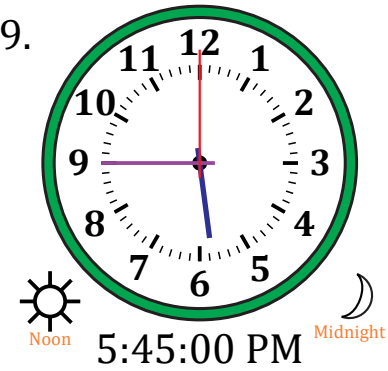

5:45:00 PM

10. 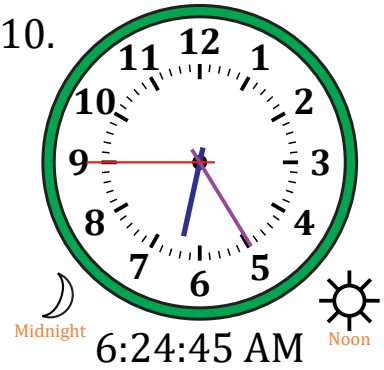

6:24:45 AM

11. 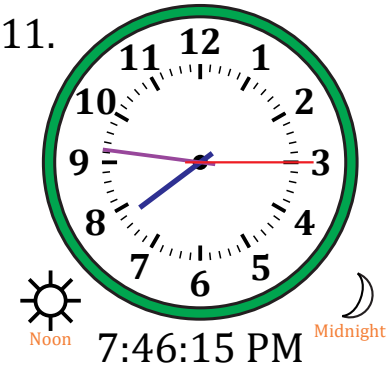

7:46:15 PM

12. 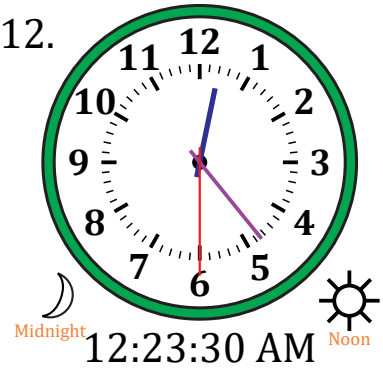

12:23:30 AM

Sketching Time on Analog Clocks (I)

Name: _____ Date: _____

Sketch each time on the clock face above it.

1. 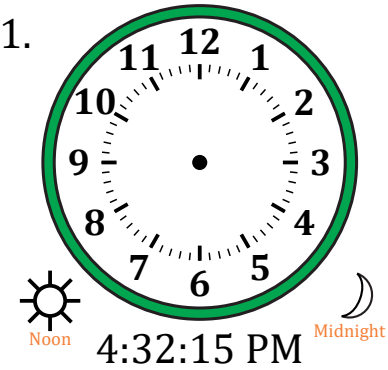

4:32:15 PM

2. 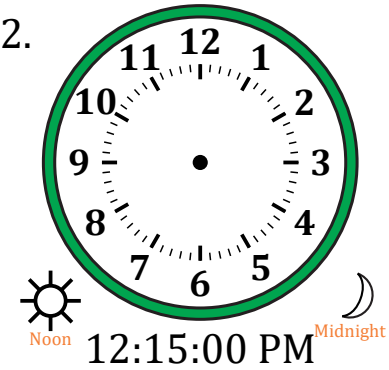

12:15:00 PM

3. 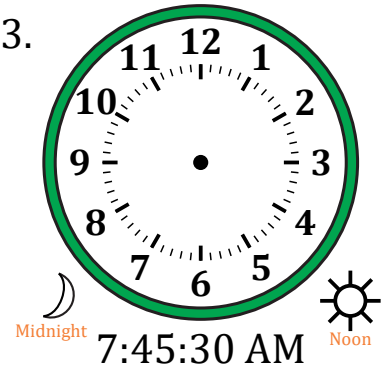

7:45:30 AM

4. 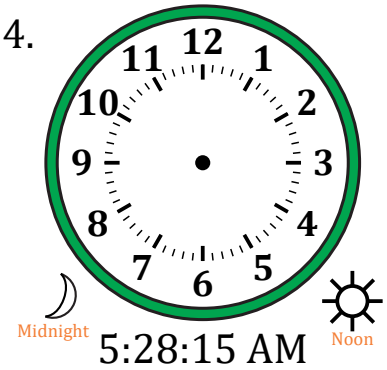

5:28:15 AM

5. 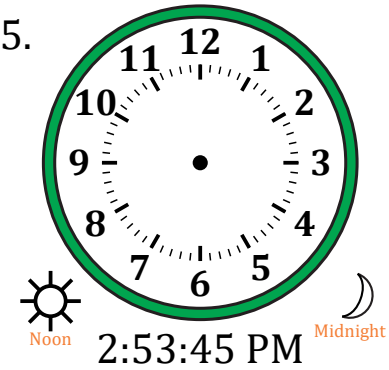

2:53:45 PM

6. 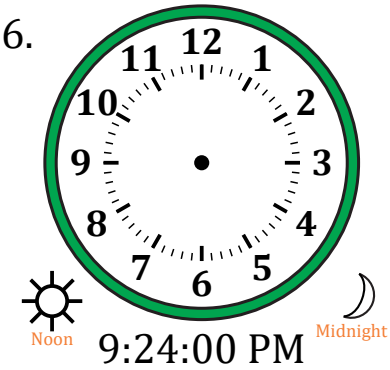

9:24:00 PM

7. 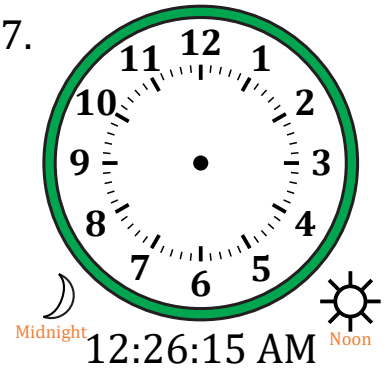

12:26:15 AM

8. 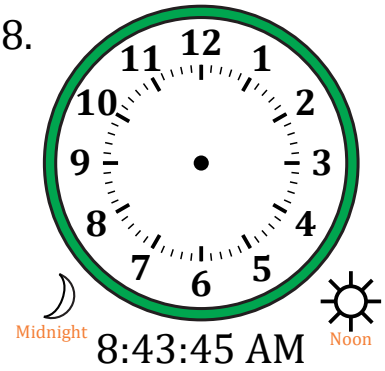

8:43:45 AM

9. 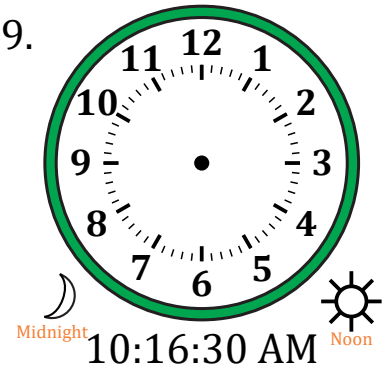

10:16:30 AM

10. 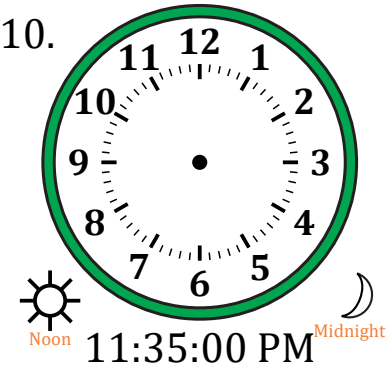

11:35:00 PM

11. 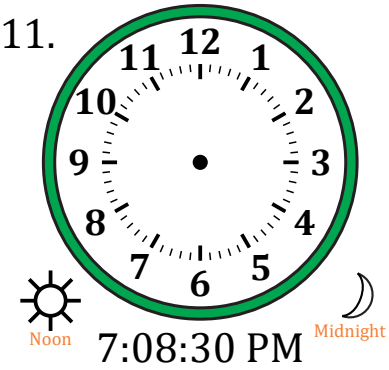

7:08:30 PM

12. 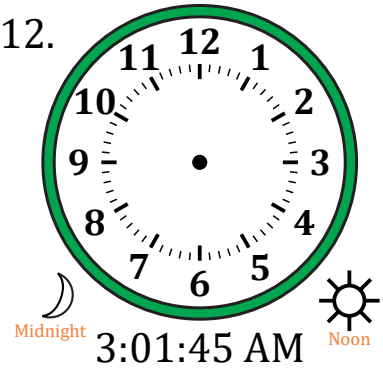

3:01:45 AM

Sketching Time on Analog Clocks (I) Answers

Name: _____ Date: _____

Sketch each time on the clock face above it.

1. 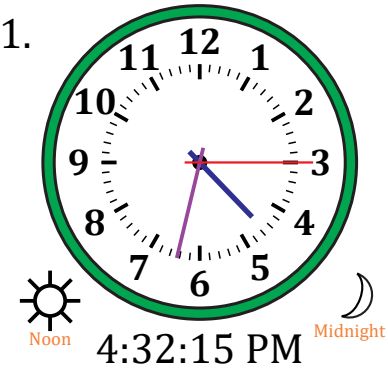

4:32:15 PM

2. 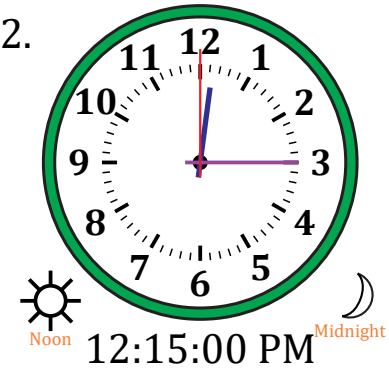

12:15:00 PM

3. 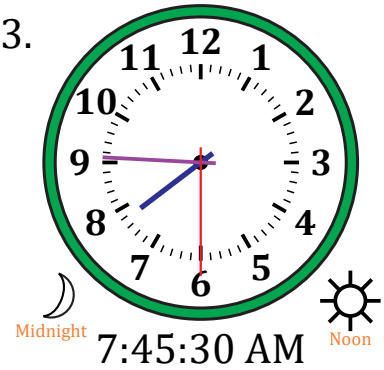

7:45:30 AM

4. 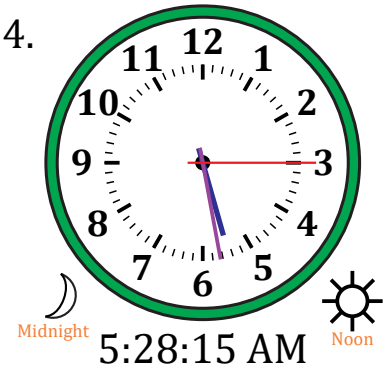

5:28:15 AM

5. 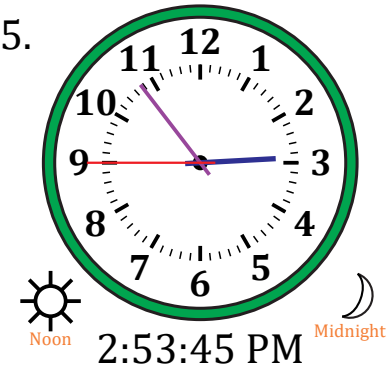

2:53:45 PM

6. 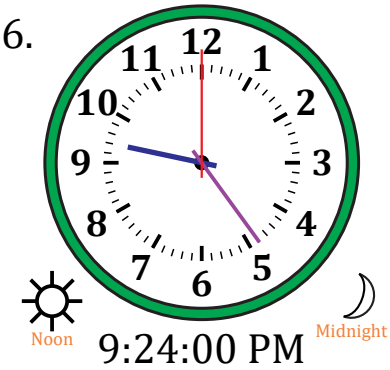

9:24:00 PM

7. 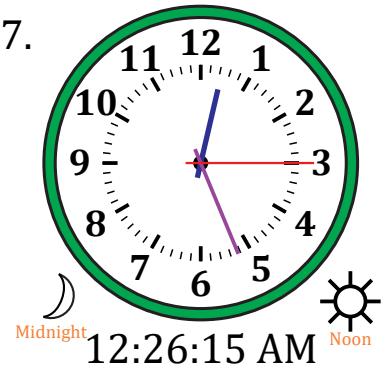

12:26:15 AM

8. 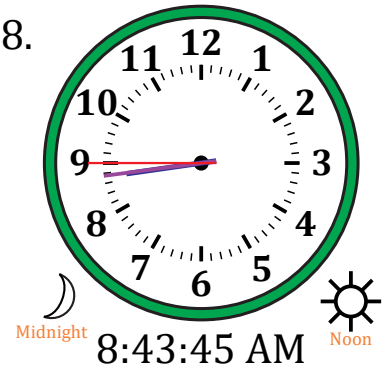

8:43:45 AM

9. 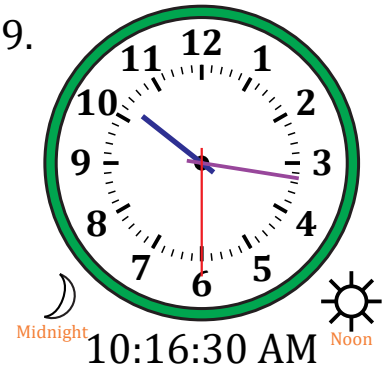

10:16:30 AM

10. 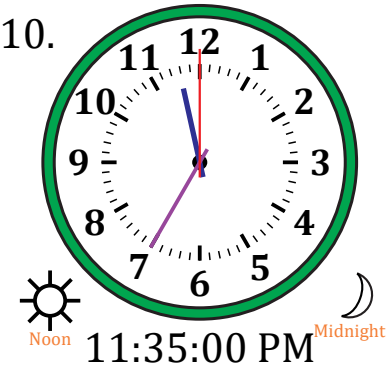

11:35:00 PM

11. 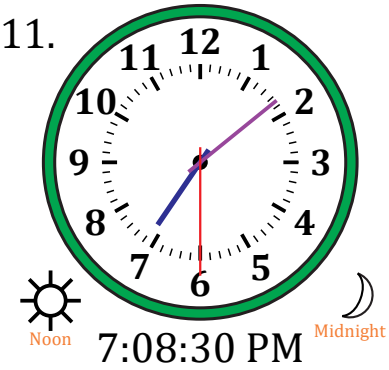

7:08:30 PM

12. 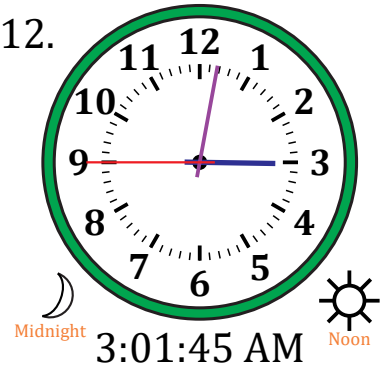

3:01:45 AM

Sketching Time on Analog Clocks (J)

Name: _____ Date: _____

Sketch each time on the clock face above it.

1. 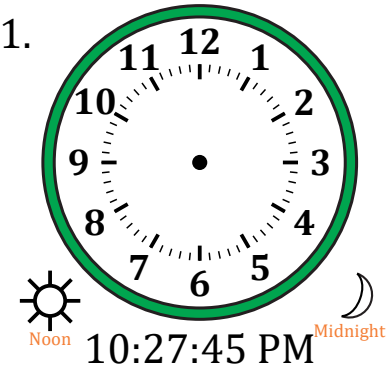

10:27:45 PM

2. 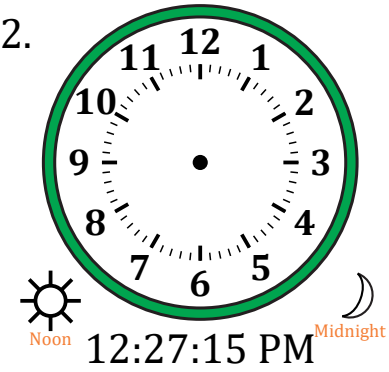

12:27:15 PM

3. 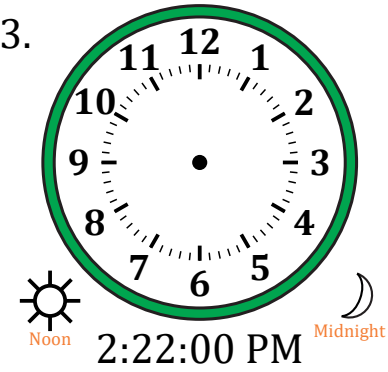

2:22:00 PM

4. 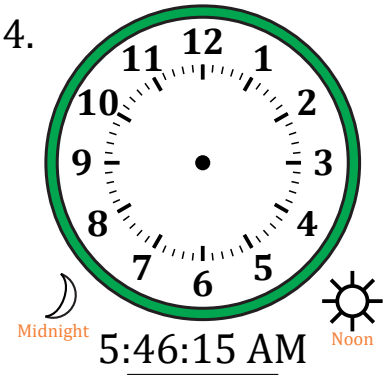

5:46:15 AM

5. 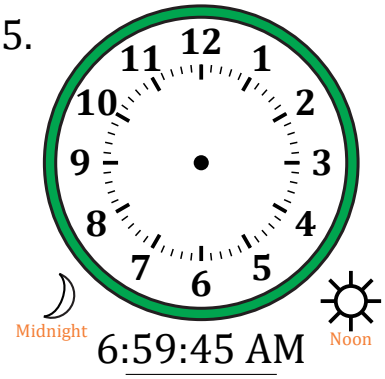

6:59:45 AM

6. 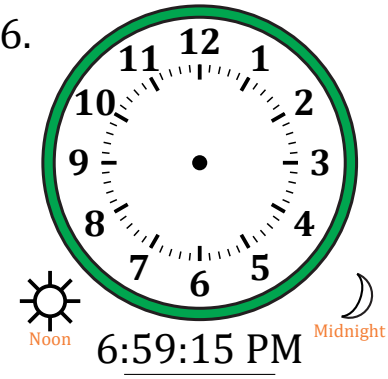

6:59:15 PM

7. 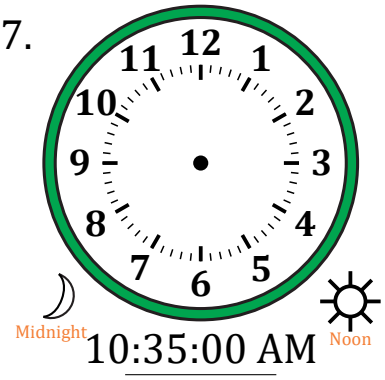

10:35:00 AM

8. 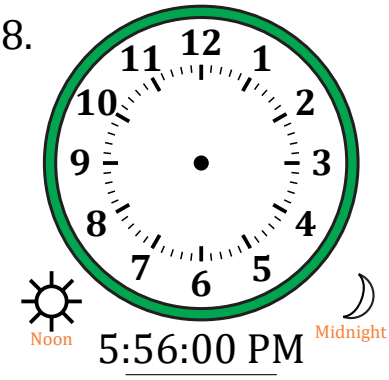

5:56:00 PM

9. 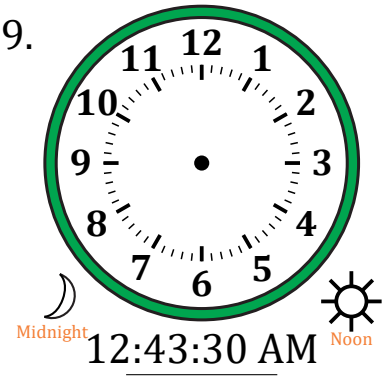

12:43:30 AM

10. 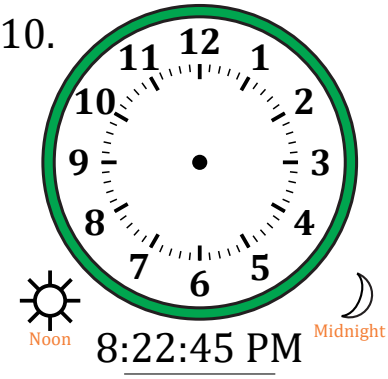

8:22:45 PM

11. 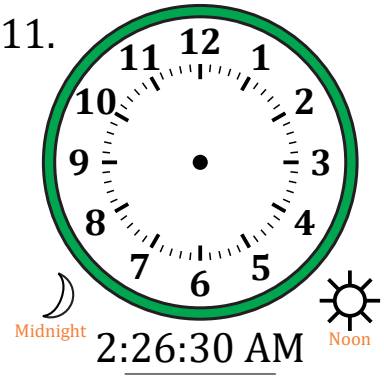

2:26:30 AM

12. 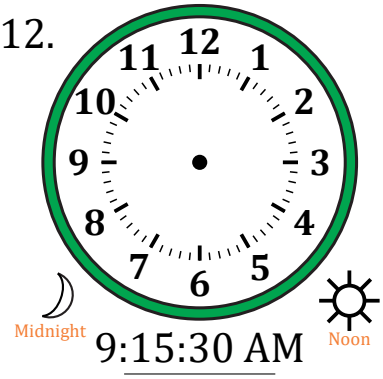

9:15:30 AM

Sketching Time on Analog Clocks (J) Answers

Name: _____ Date: _____

Sketch each time on the clock face above it.

1. 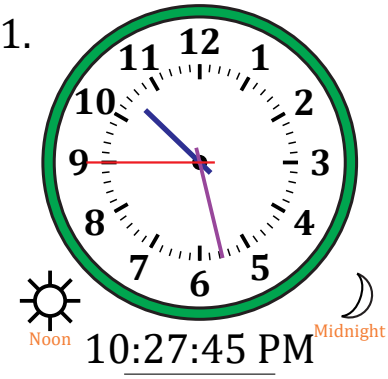

10:27:45 PM

2. 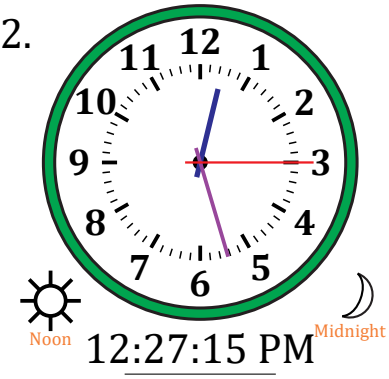

12:27:15 PM

3. 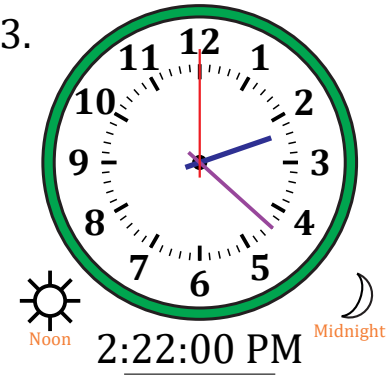

2:22:00 PM

4. 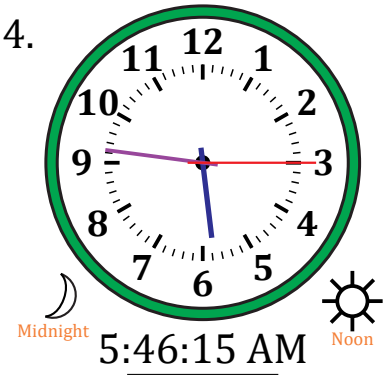

5:46:15 AM

5. 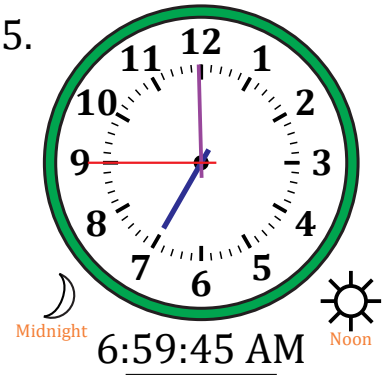

6:59:45 AM

6. 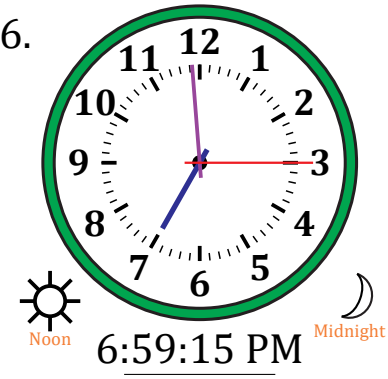

6:59:15 PM

7. 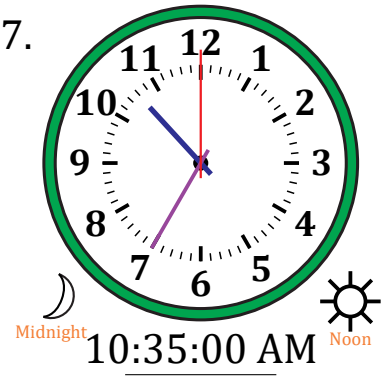

10:35:00 AM

8. 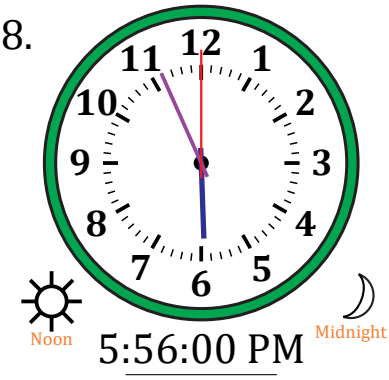

5:56:00 PM

9. 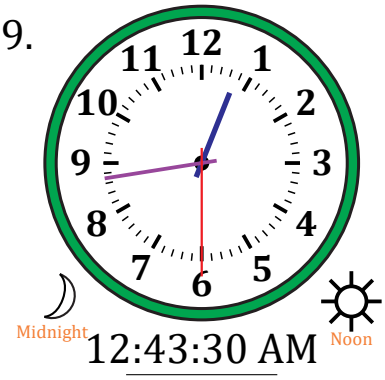

12:43:30 AM

10. 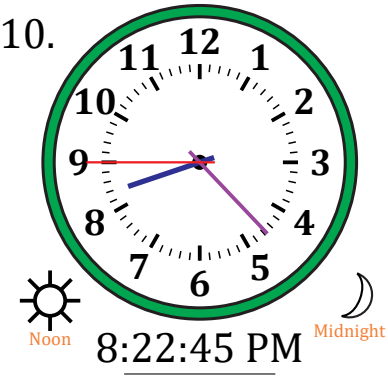

8:22:45 PM

11. 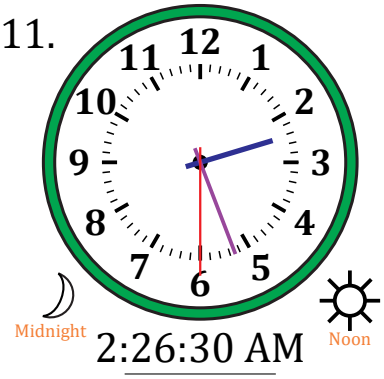

2:26:30 AM

12. 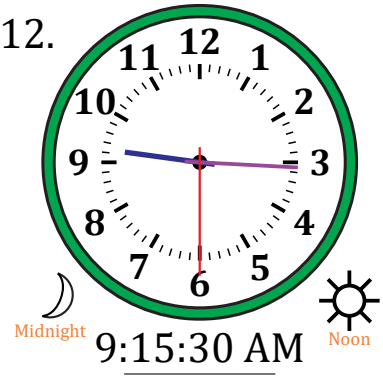

9:15:30 AM