Sketching Time on Analog Clocks (B)

Name: _____ Date: _____

Sketch each time on the clock face above it.

1.

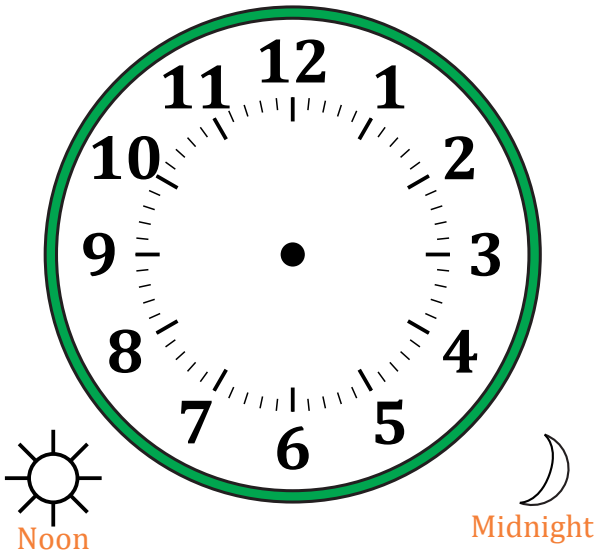

4:28:45 PM

2.

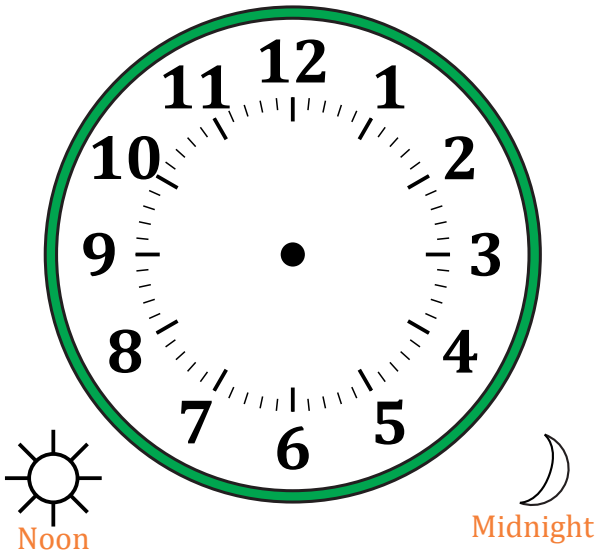

8:23:30 PM

3.

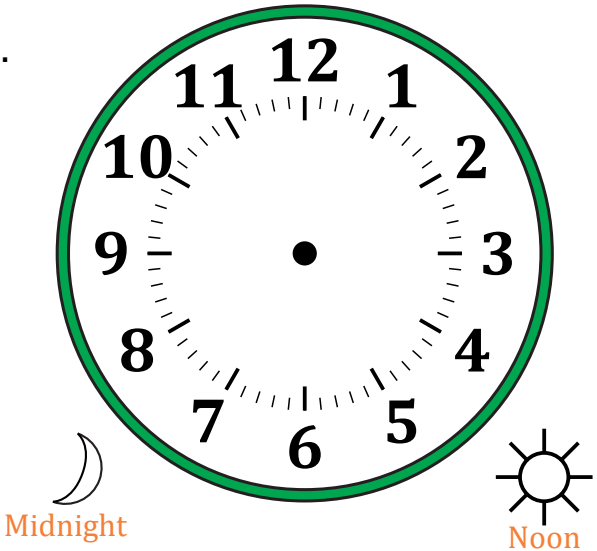

12:43:15 AM

4.

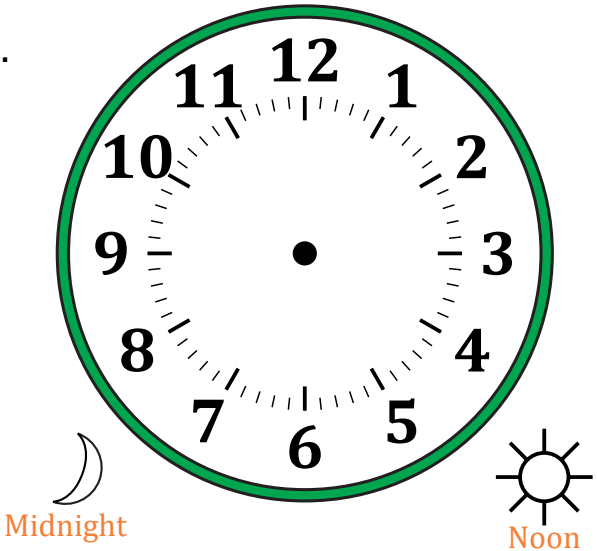

8:02:00 AM

Sketching Time on Analog Clocks (B) Answers

Name: _____ Date: _____

Sketch each time on the clock face above it.

1.

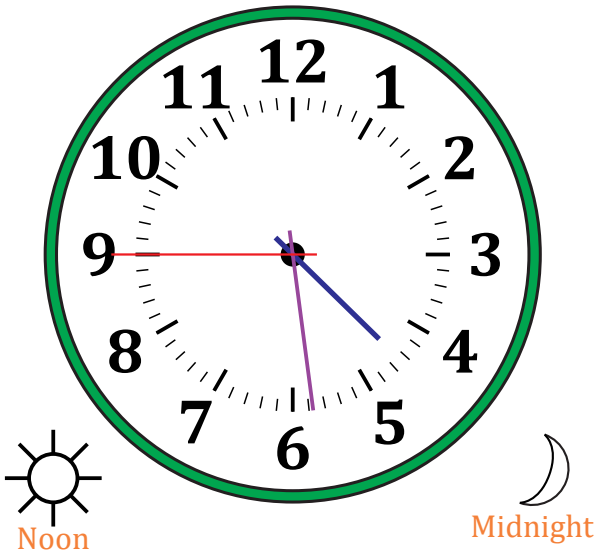

4:28:45 PM

2.

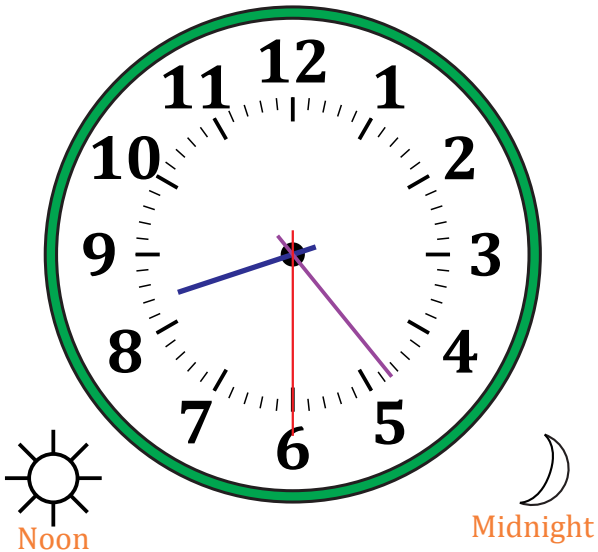

8:23:30 PM

3.

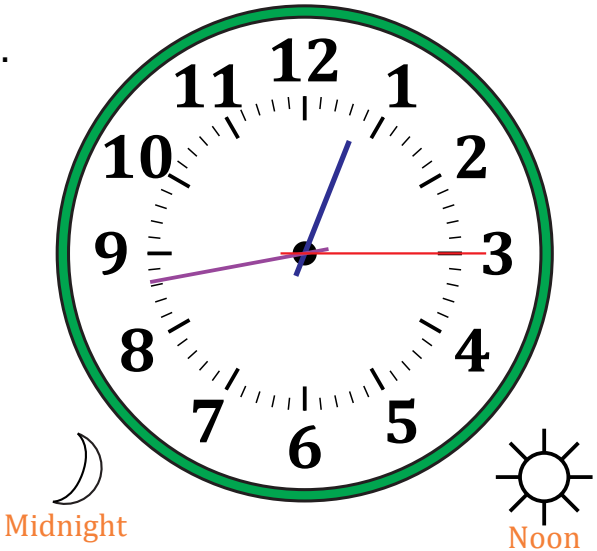

12:43:15 AM

4.

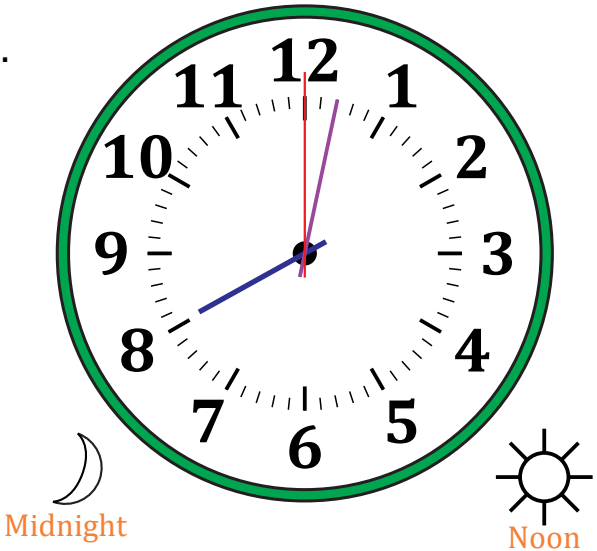

8:02:00 AM