Sketching Time on Analog Clocks (F)

Name: _____ Date: _____

Sketch each time on the clock face above it.

1.

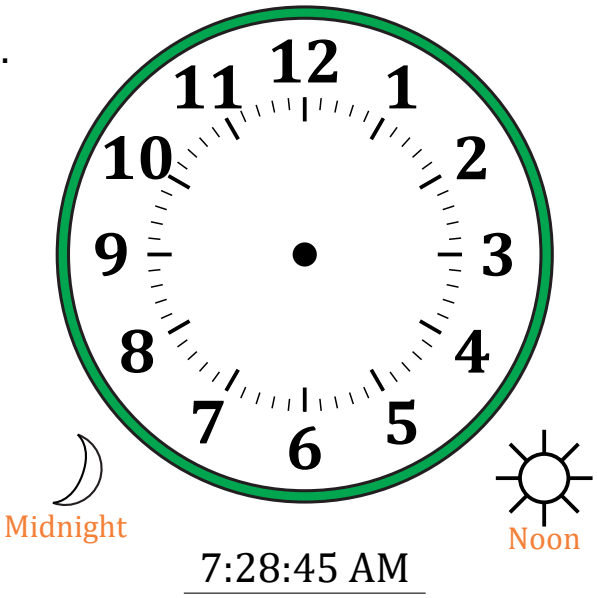

7:28:45 AM

2.

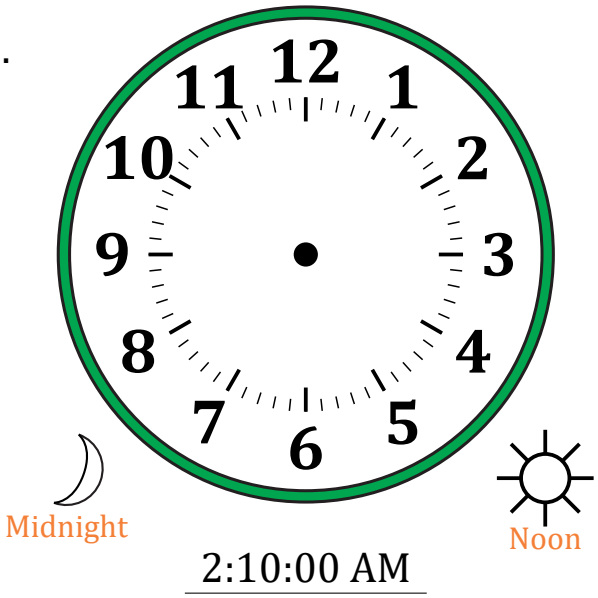

2:10:00 AM

3.

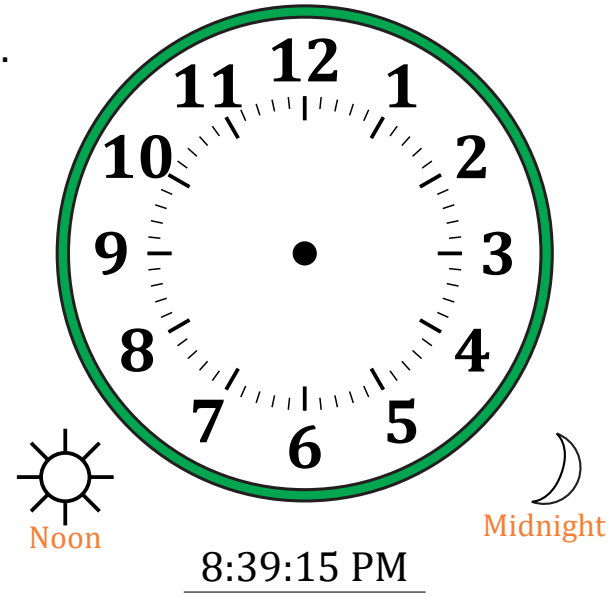

8:39:15 PM

4.

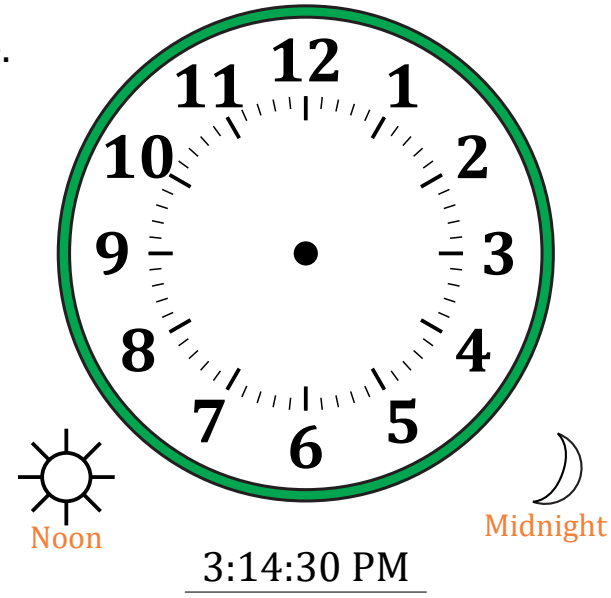

3:14:30 PM

Sketching Time on Analog Clocks (F) Answers

Name: _____ Date: _____

Sketch each time on the clock face above it.

1.

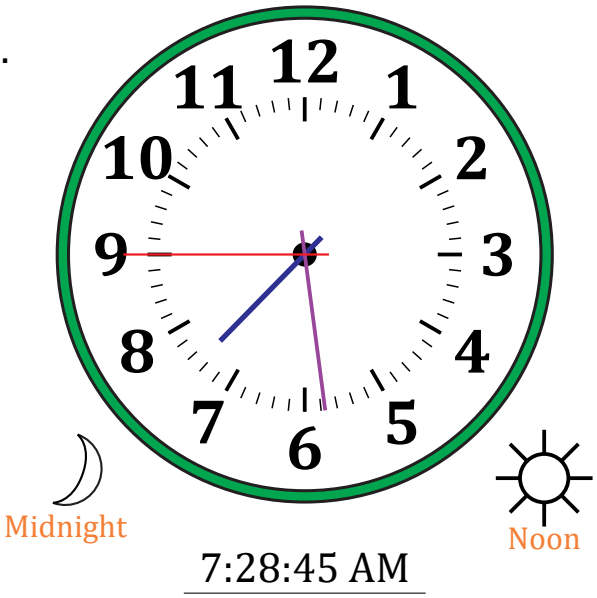

7:28:45 AM

2.

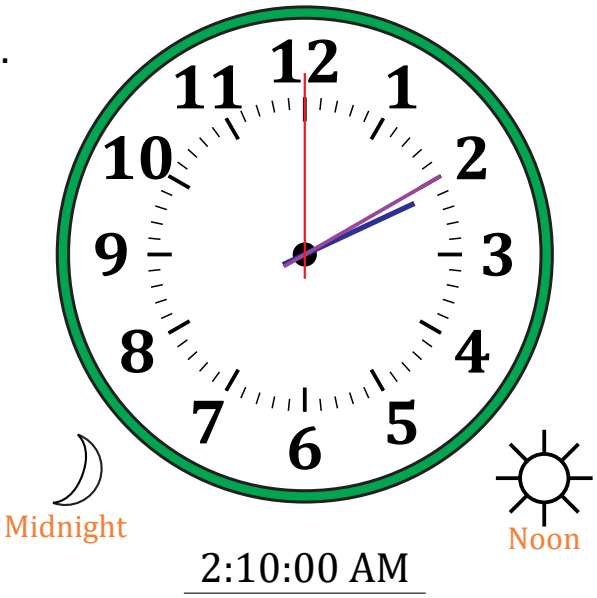

2:10:00 AM

3.

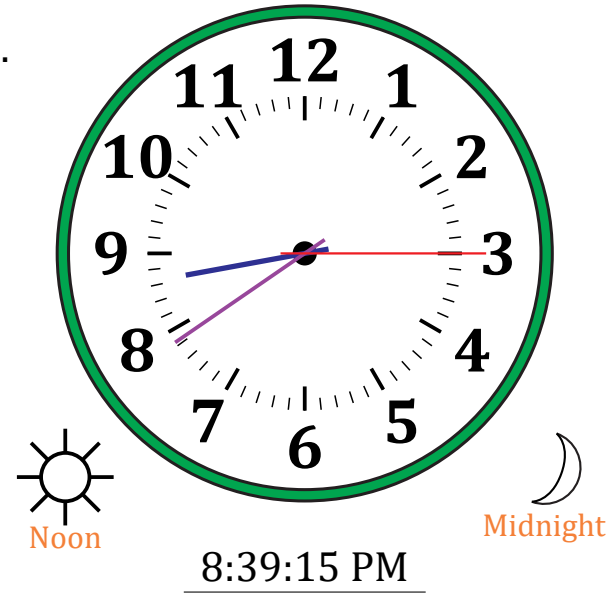

8:39:15 PM

4.

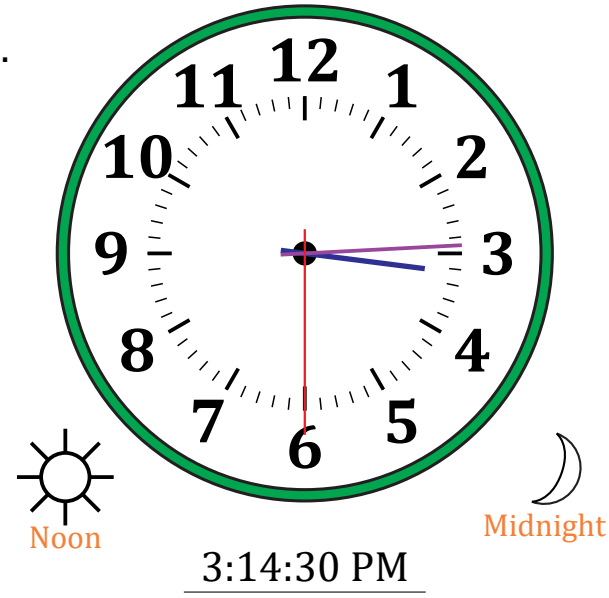

3:14:30 PM