Sketching Time on Analog Clocks (B)

Name: _____ Date: _____

Sketch each time on the clock face above it.

1. 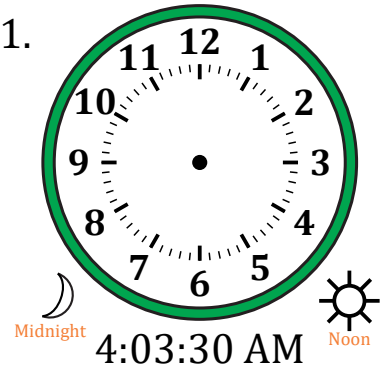

4:03:30 AM

2. 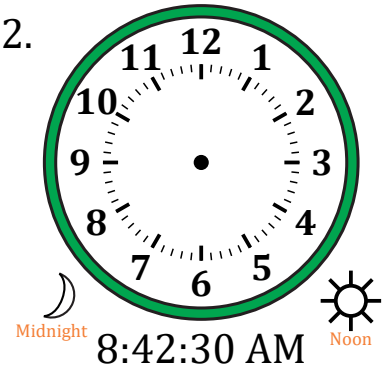

8:42:30 AM

3. 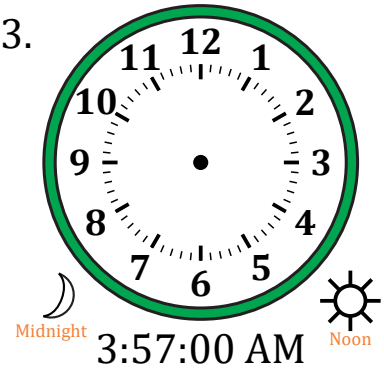

3:57:00 AM

4. 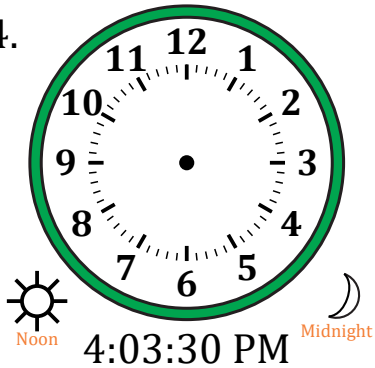

4:03:30 PM

5. 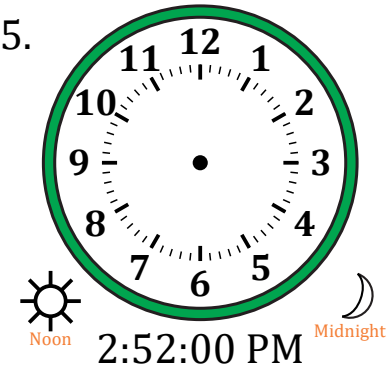

2:52:00 PM

6. 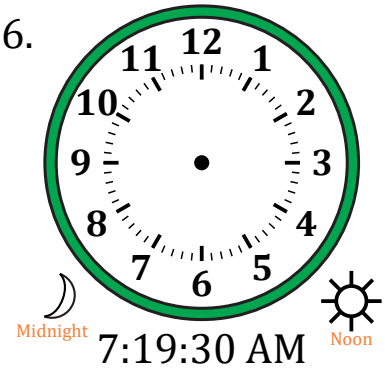

7:19:30 AM

7. 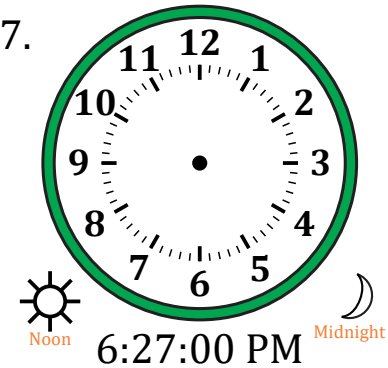

6:27:00 PM

8. 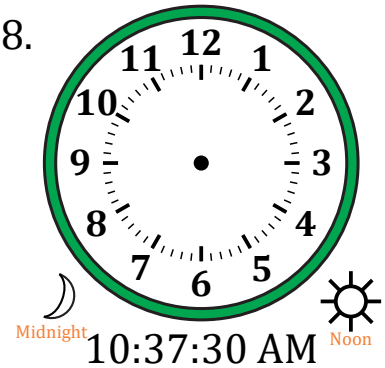

10:37:30 AM

9. 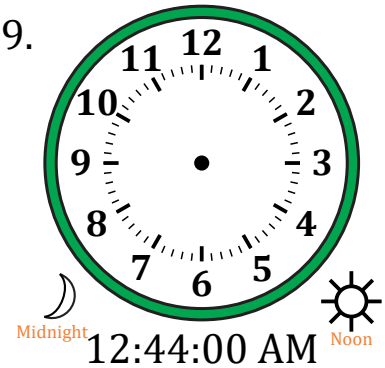

12:44:00 AM

10. 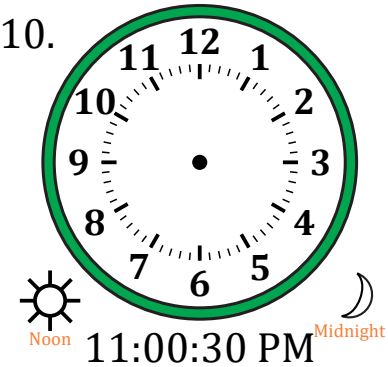

11:00:30 PM

11. 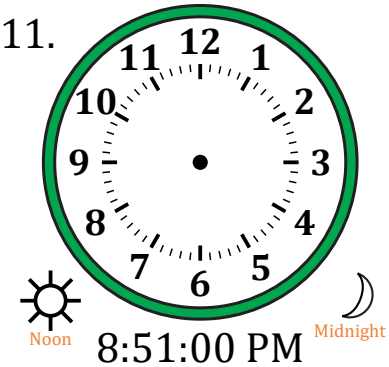

8:51:00 PM

12. 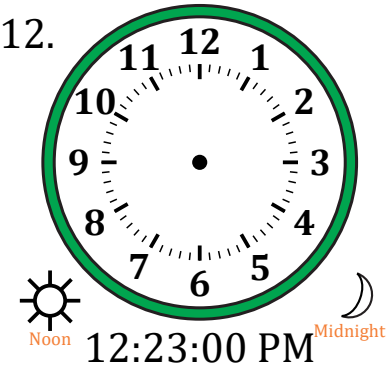

12:23:00 PM

Sketching Time on Analog Clocks (B) Answers

Name: _____ Date: _____

Sketch each time on the clock face above it.

1. 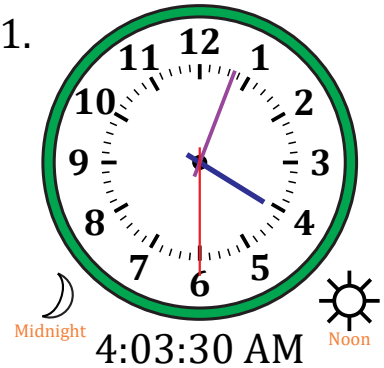

4:03:30 AM

2. 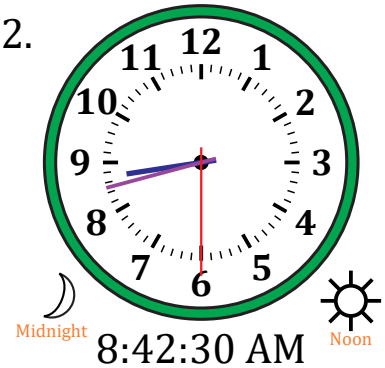

8:42:30 AM

3. 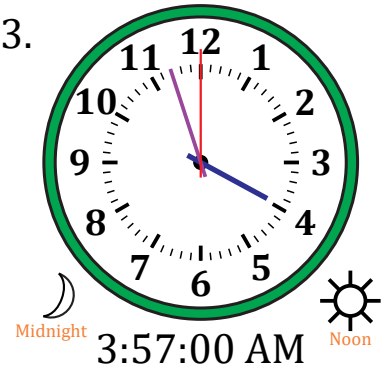

3:57:00 AM

4. 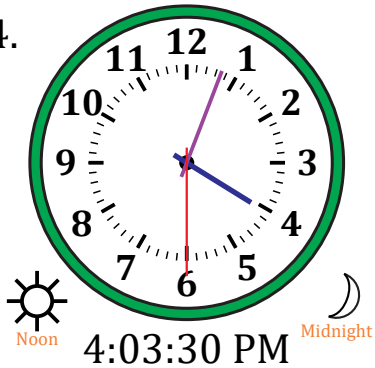

4:03:30 PM

5. 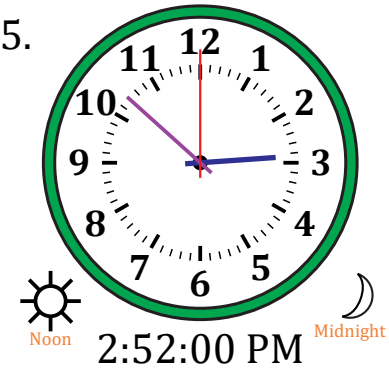

2:52:00 PM

6. 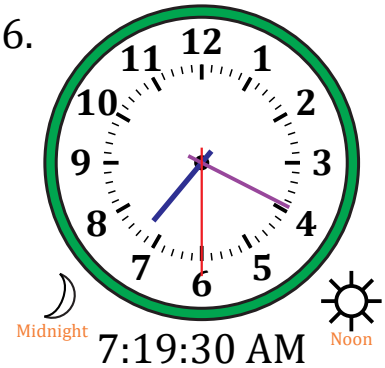

7:19:30 AM

7. 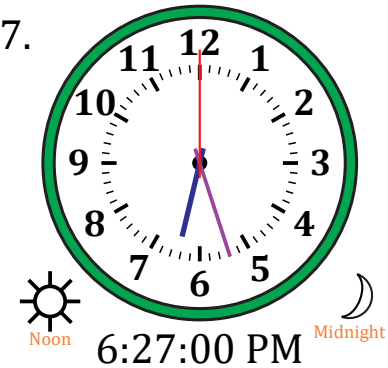

6:27:00 PM

8. 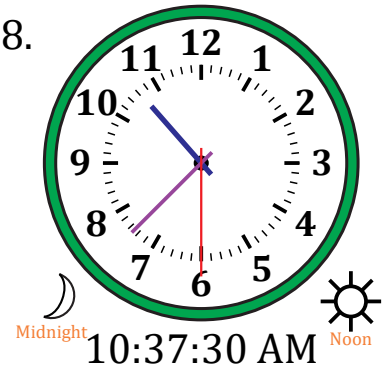

10:37:30 AM

9. 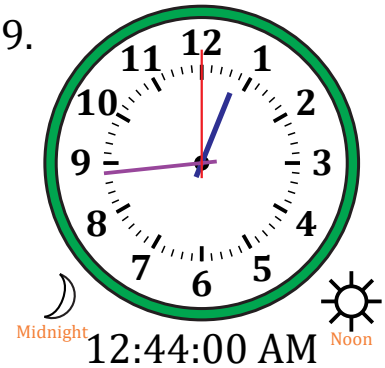

12:44:00 AM

10. 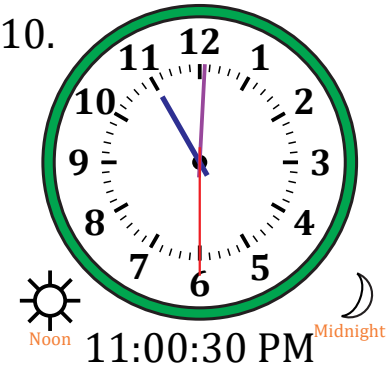

11:00:30 PM

11. 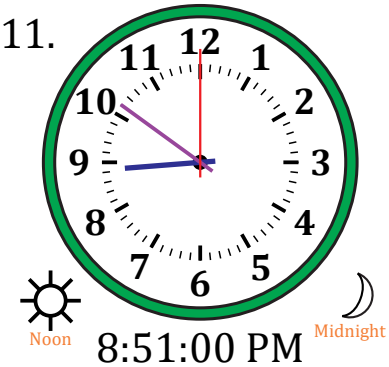

8:51:00 PM

12. 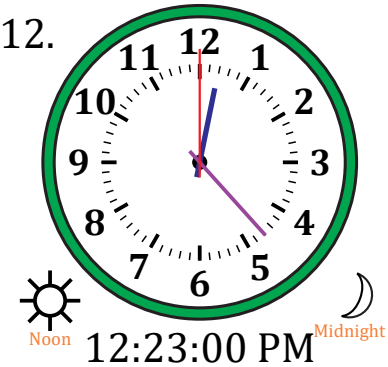

12:23:00 PM