Sketching Time on Analog Clocks (A)

Name: _____ Date: _____

Sketch each time on the clock face above it.

1. 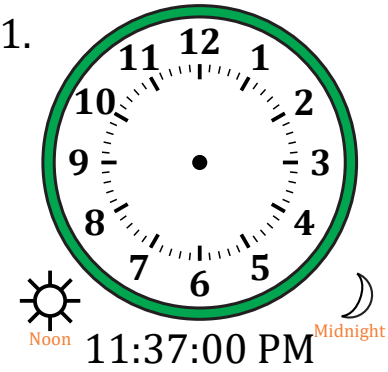

11:37:00 PM

2. 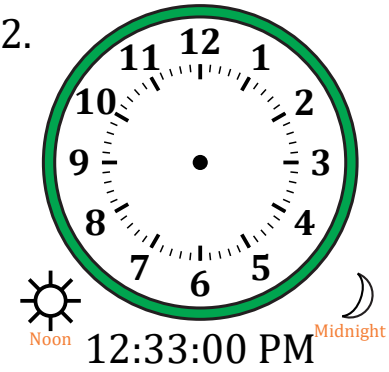

12:33:00 PM

3. 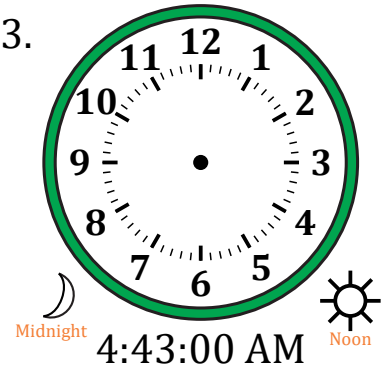

4:43:00 AM

4. 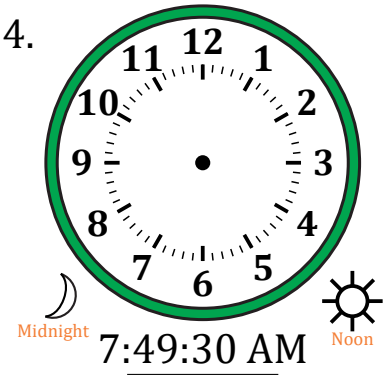

7:49:30 AM

5. 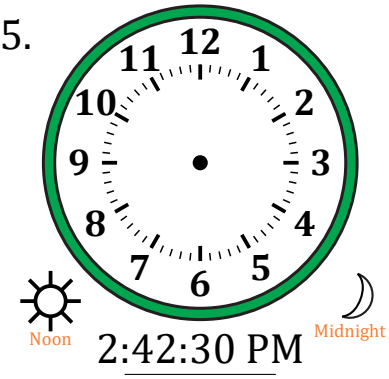

2:42:30 PM

6. 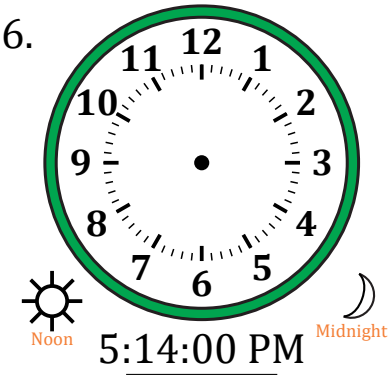

5:14:00 PM

7. 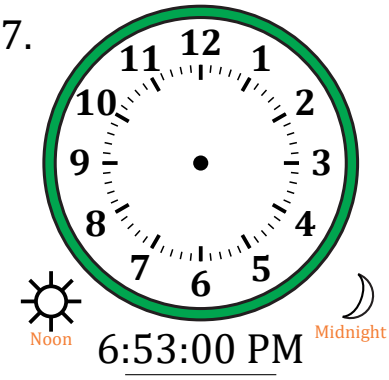

6:53:00 PM

8. 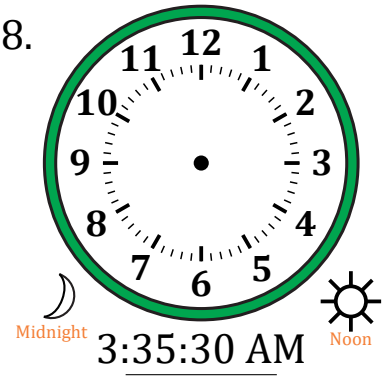

3:35:30 AM

9. 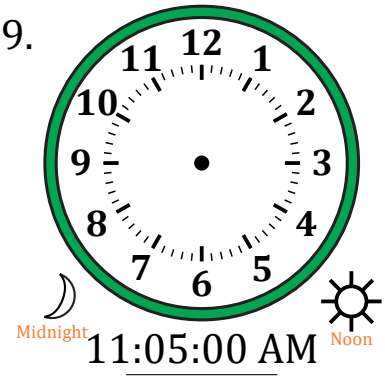

11:05:00 AM

10. 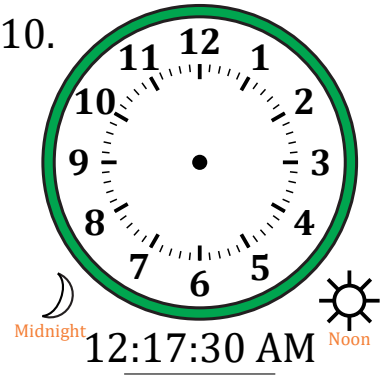

12:17:30 AM

11. 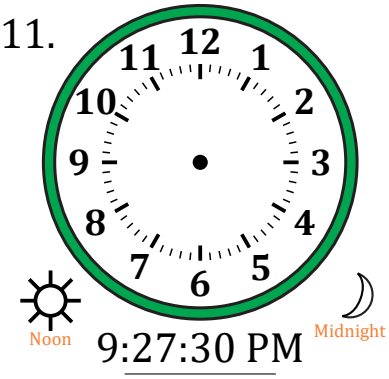

9:27:30 PM

12. 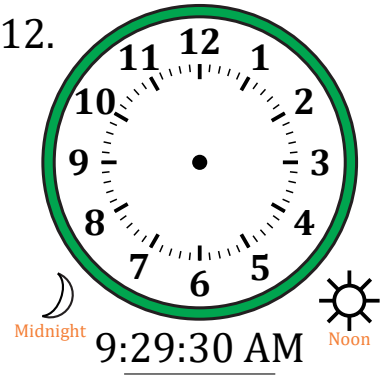

9:29:30 AM

Sketching Time on Analog Clocks (A) Answers

Name: _____ Date: _____

Sketch each time on the clock face above it.

1. 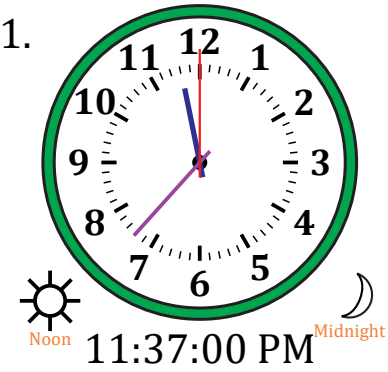

11:37:00 PM

2. 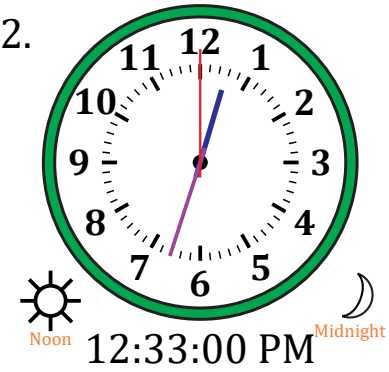

12:33:00 PM

3. 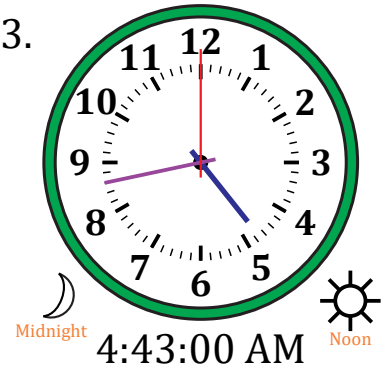

4:43:00 AM

4. 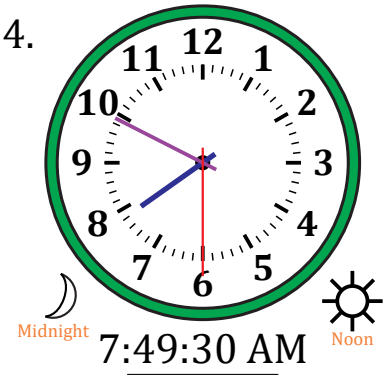

7:49:30 AM

5. 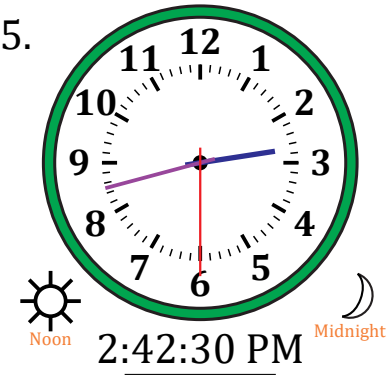

2:42:30 PM

6. 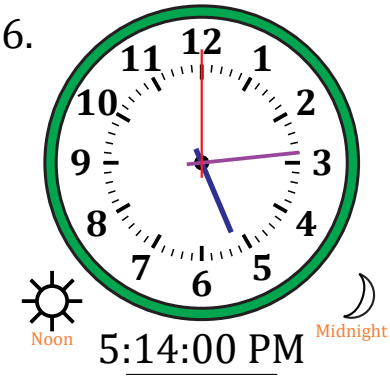

5:14:00 PM

7. 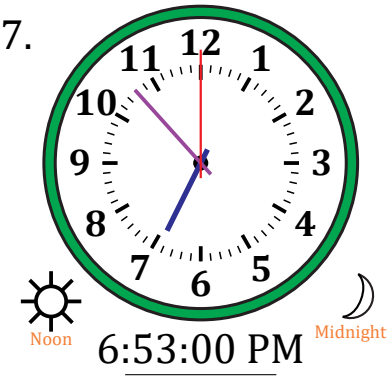

6:53:00 PM

8. 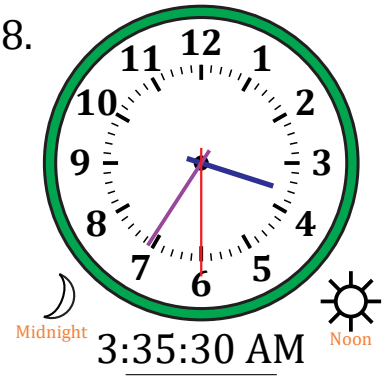

3:35:30 AM

9. 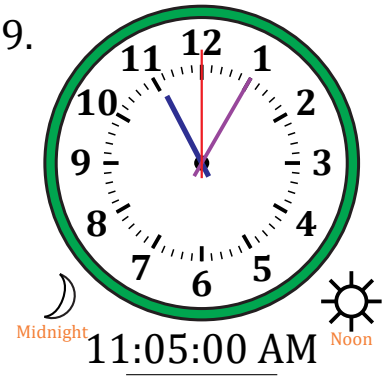

11:05:00 AM

10. 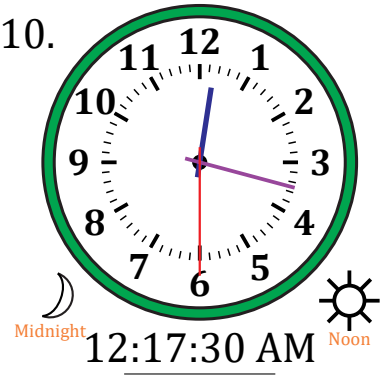

12:17:30 AM

11. 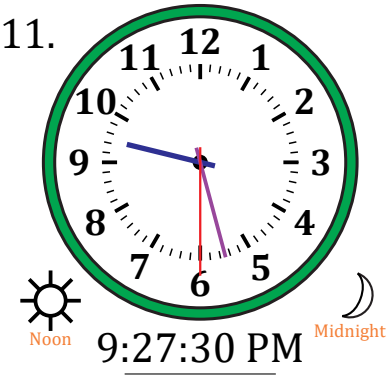

9:27:30 PM

12. 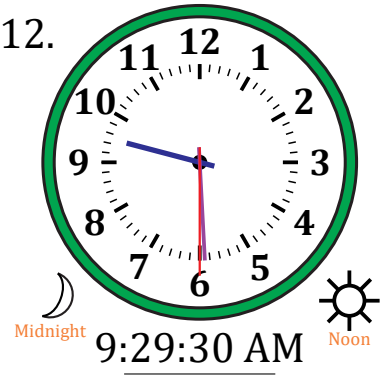

9:29:30 AM

Sketching Time on Analog Clocks (B)

Name: _____ Date: _____

Sketch each time on the clock face above it.

1. 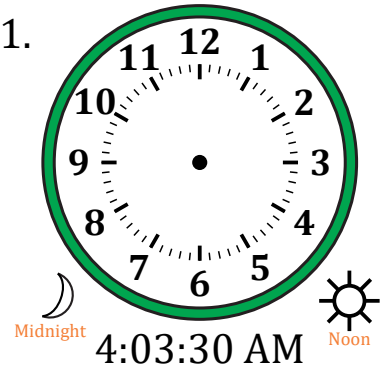

4:03:30 AM

2. 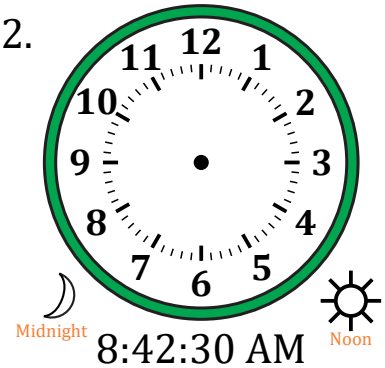

8:42:30 AM

3. 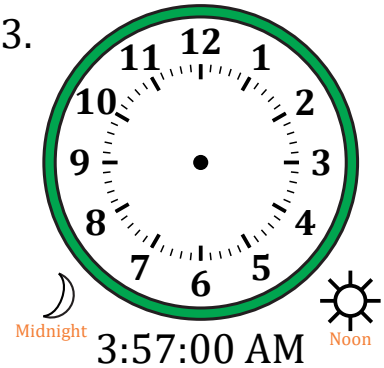

3:57:00 AM

4. 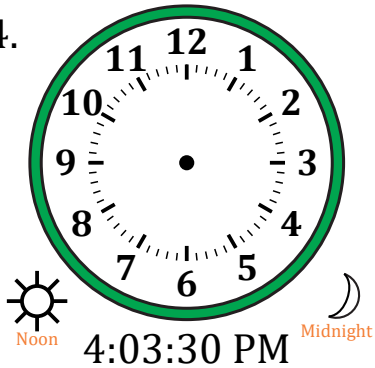

4:03:30 PM

5. 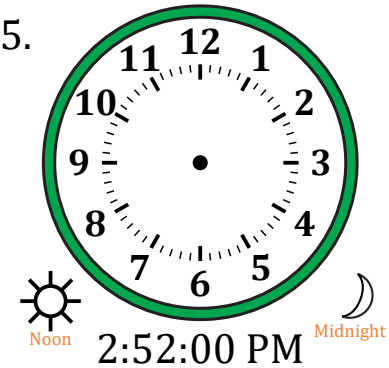

2:52:00 PM

6. 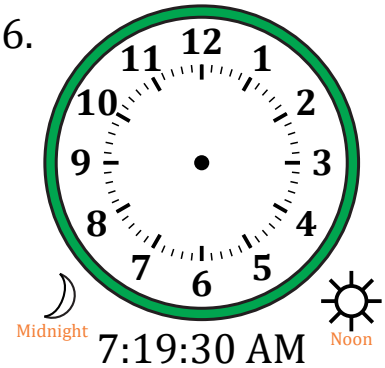

7:19:30 AM

7. 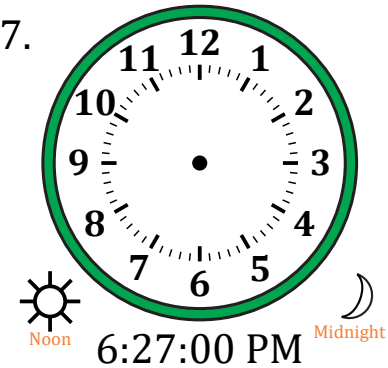

6:27:00 PM

8. 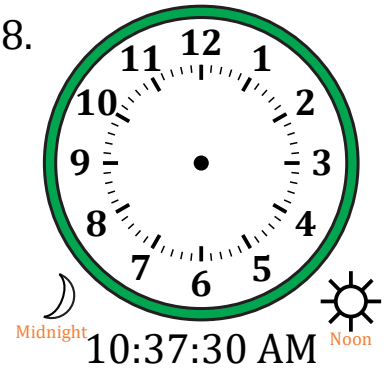

10:37:30 AM

9. 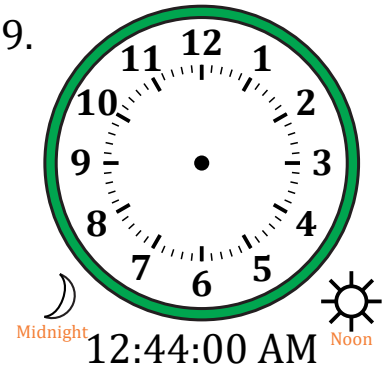

12:44:00 AM

10. 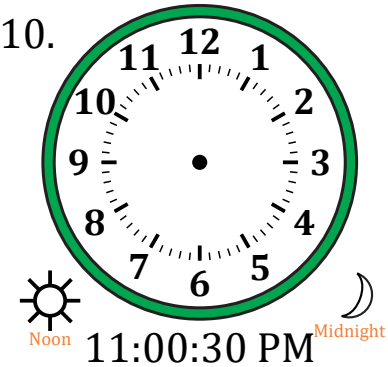

11:00:30 PM

11. 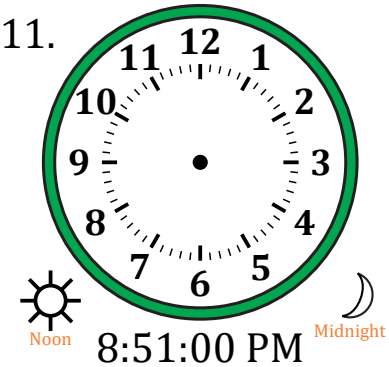

8:51:00 PM

12. 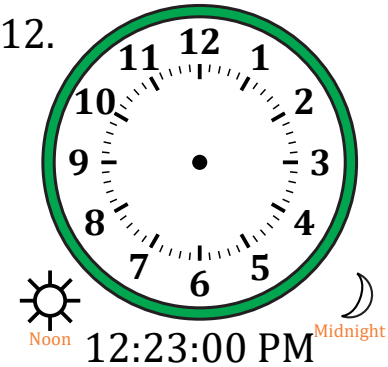

12:23:00 PM

Sketching Time on Analog Clocks (B) Answers

Name: _____ Date: _____

Sketch each time on the clock face above it.

1. 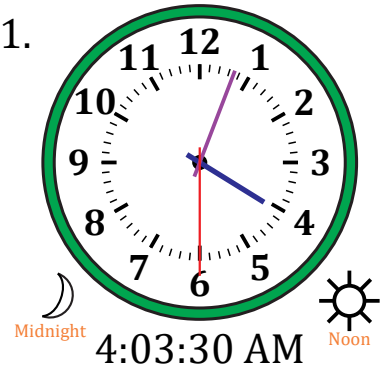

4:03:30 AM

2. 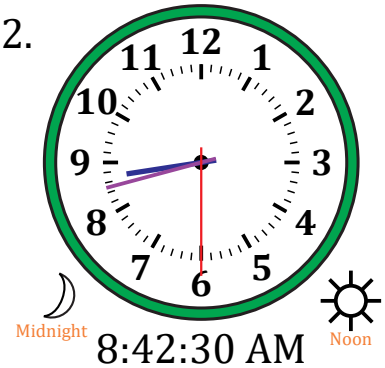

8:42:30 AM

3. 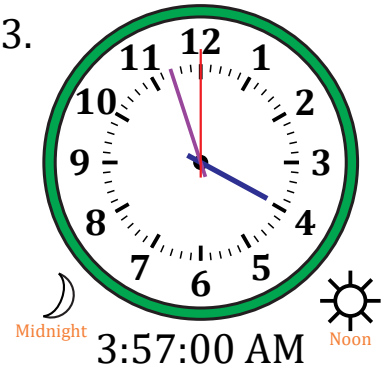

3:57:00 AM

4. 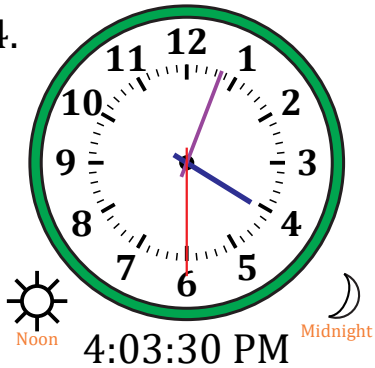

4:03:30 PM

5. 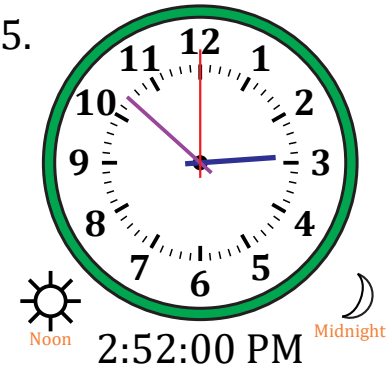

2:52:00 PM

6. 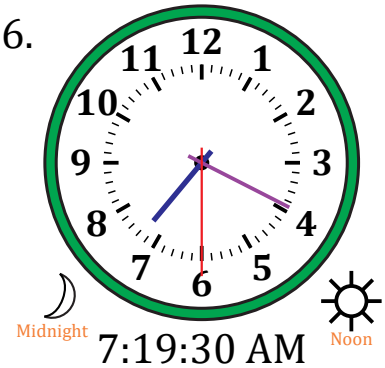

7:19:30 AM

7. 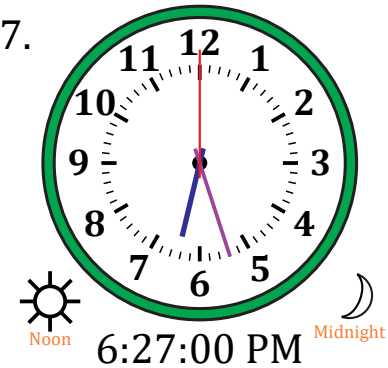

6:27:00 PM

8. 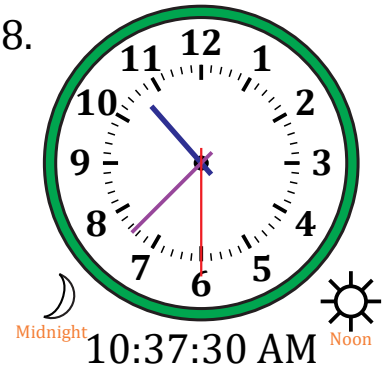

10:37:30 AM

9. 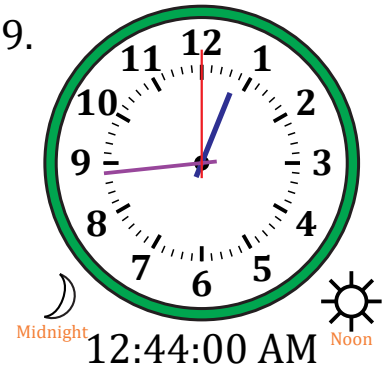

12:44:00 AM

10. 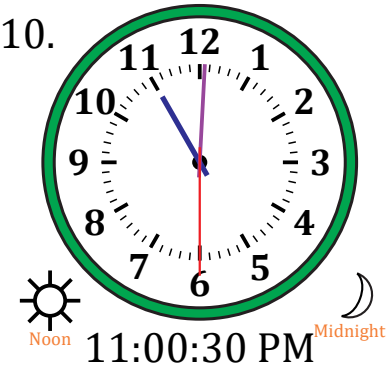

11:00:30 PM

11. 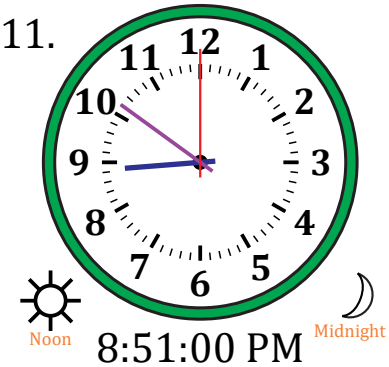

8:51:00 PM

12. 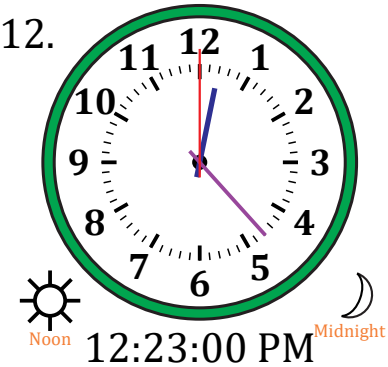

12:23:00 PM

Sketching Time on Analog Clocks (C)

Name: _____ Date: _____

Sketch each time on the clock face above it.

1. 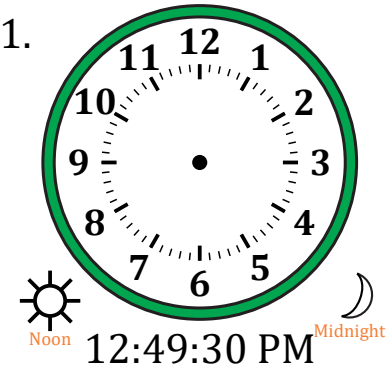

12:49:30 PM

2. 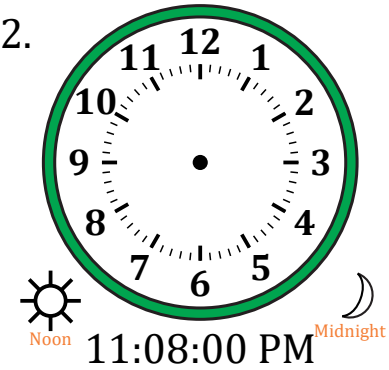

11:08:00 PM

3. 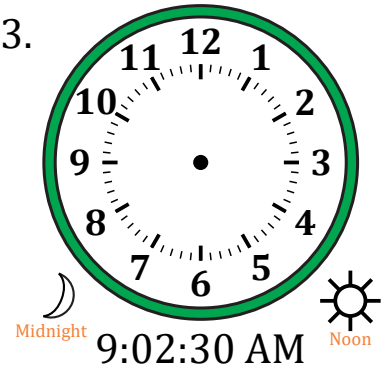

9:02:30 AM

4. 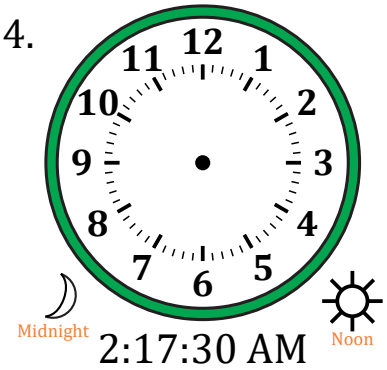

2:17:30 AM

5. 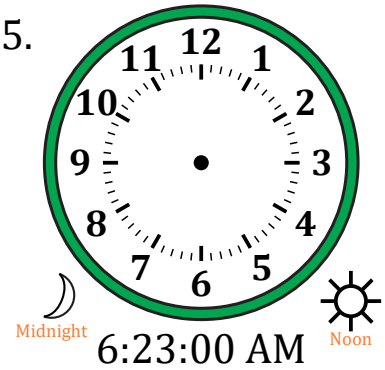

6:23:00 AM

6. 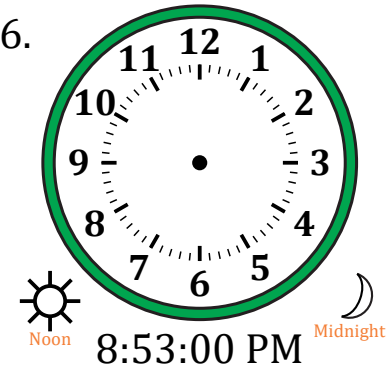

8:53:00 PM

7. 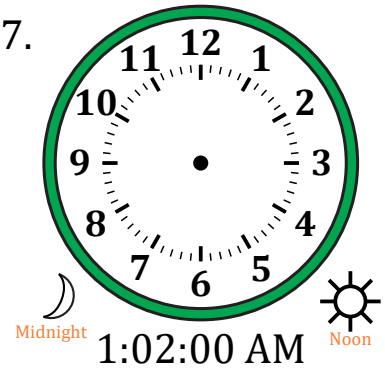

1:02:00 AM

8. 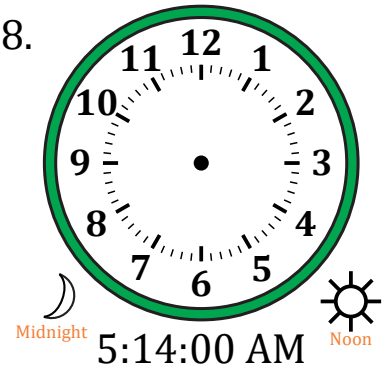

5:14:00 AM

9. 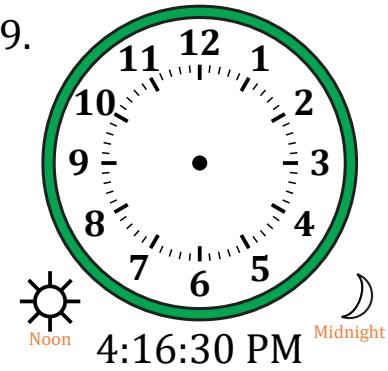

4:16:30 PM

10. 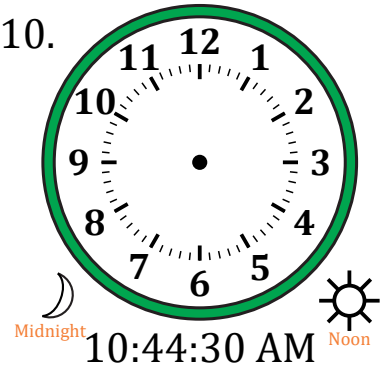

10:44:30 AM

11. 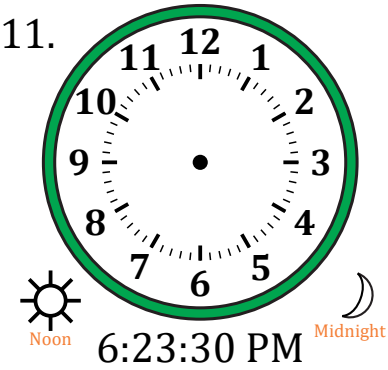

6:23:30 PM

12. 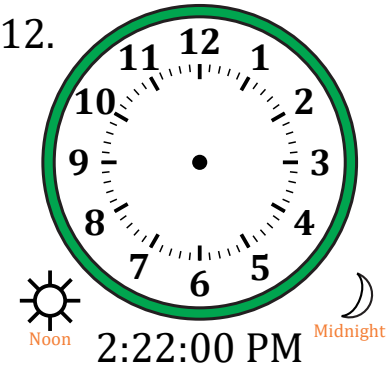

2:22:00 PM

Sketching Time on Analog Clocks (C) Answers

Name: _____ Date: _____

Sketch each time on the clock face above it.

1. 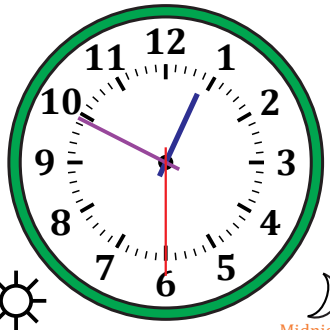

12:49:30 PM

2. 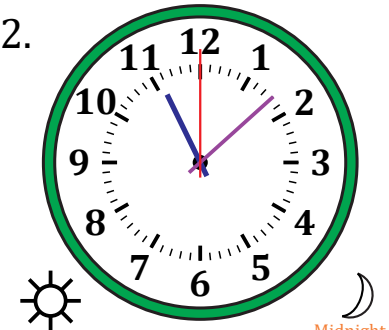

11:08:00 PM

3. 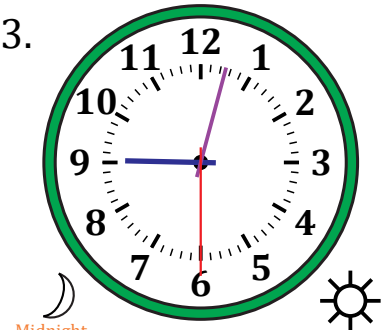

9:02:30 AM

4. 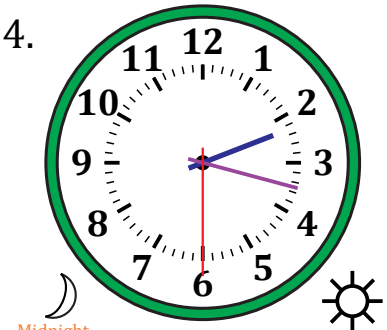

2:17:30 AM

5. 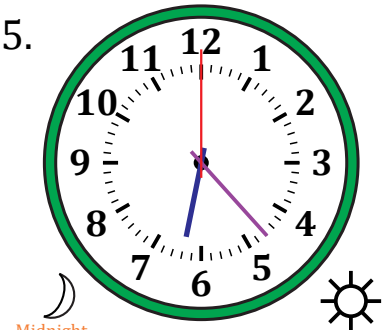

6:23:00 AM

6. 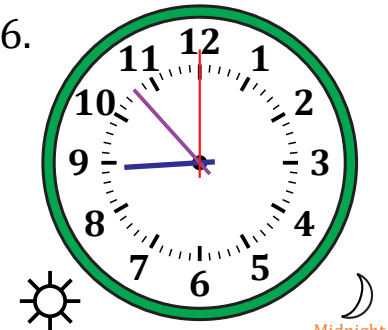

8:53:00 PM

7. 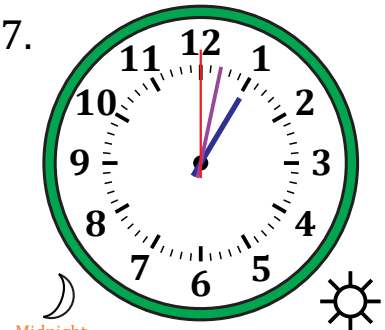

1:02:00 AM

8. 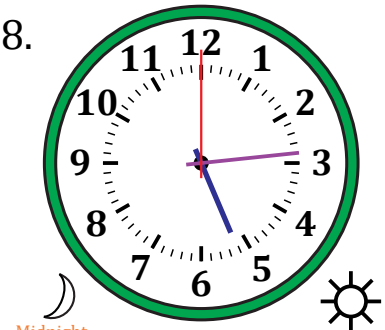

5:14:00 AM

9. 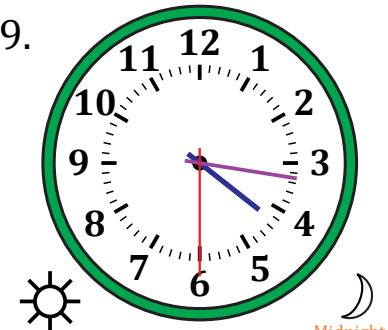

4:16:30 PM

10. 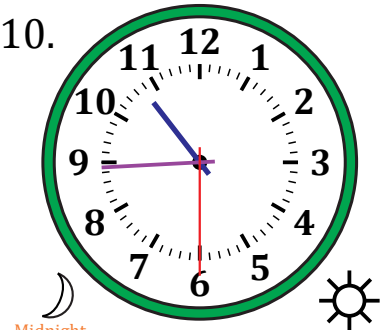

10:44:30 AM

11. 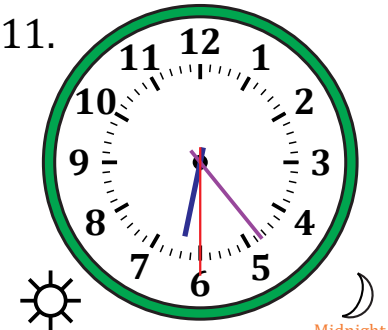

6:23:30 PM

12. 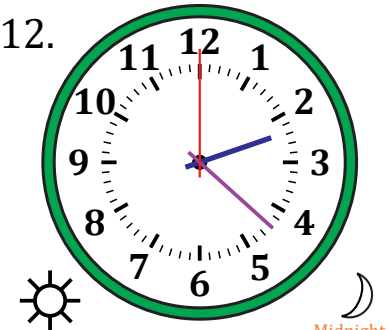

2:22:00 PM

Sketching Time on Analog Clocks (D)

Name: _____ Date: _____

Sketch each time on the clock face above it.

1. 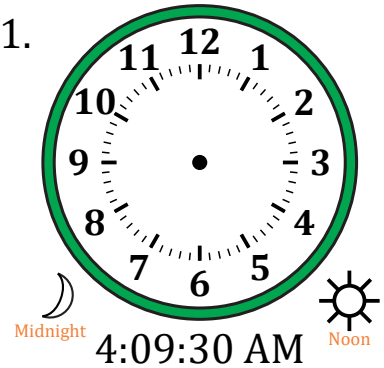

4:09:30 AM

2. 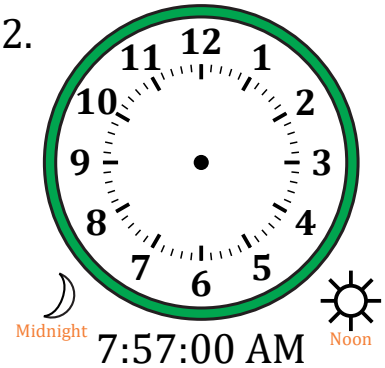

7:57:00 AM

3. 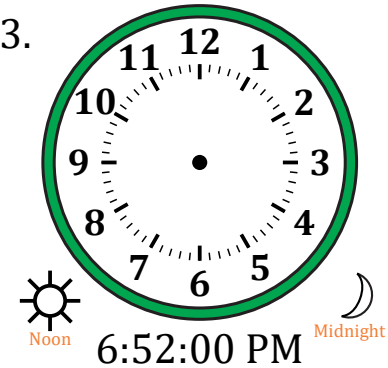

6:52:00 PM

4. 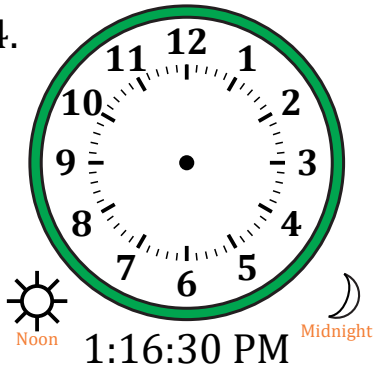

1:16:30 PM

5. 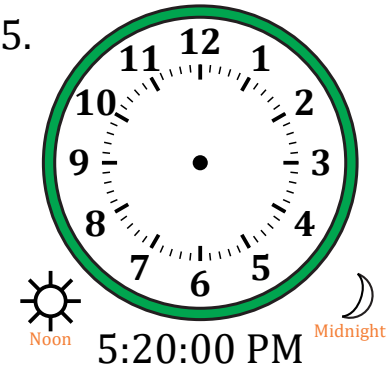

5:20:00 PM

6. 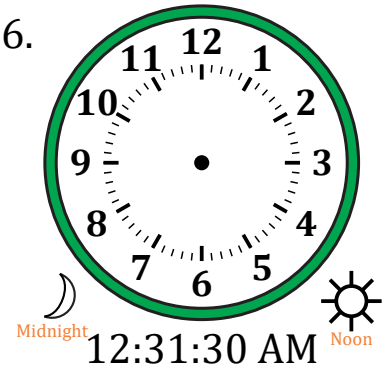

12:31:30 AM

7. 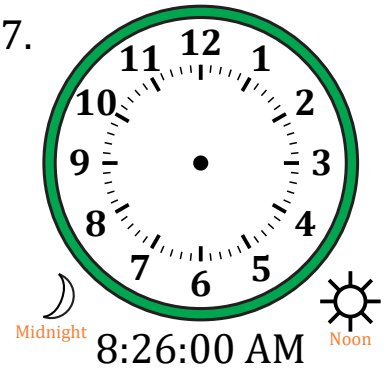

8:26:00 AM

8. 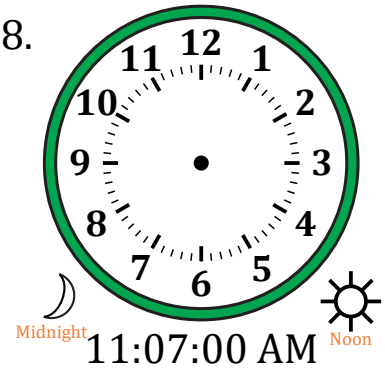

11:07:00 AM

9. 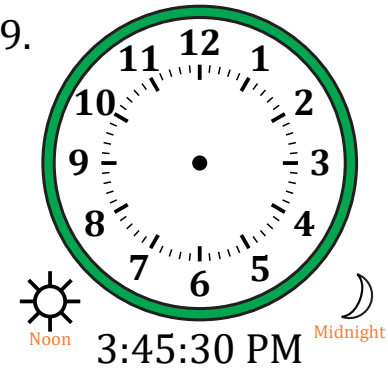

3:45:30 PM

10. 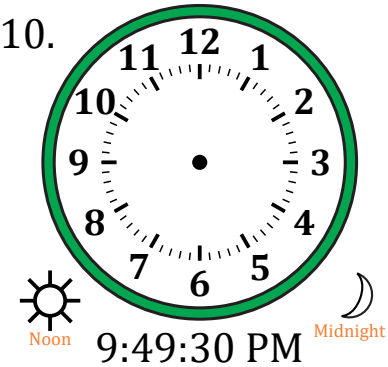

9:49:30 PM

11. 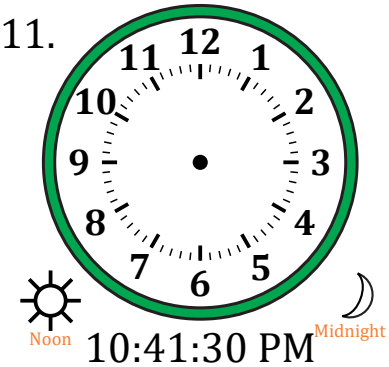

10:41:30 PM

12. 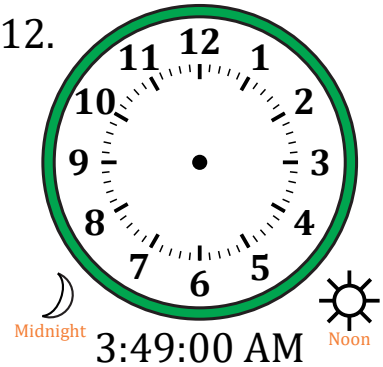

3:49:00 AM

Sketching Time on Analog Clocks (D) Answers

Name: _____ Date: _____

Sketch each time on the clock face above it.

1.
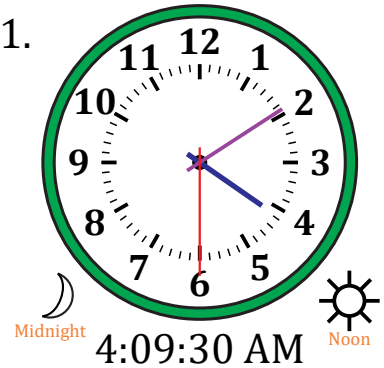

4:09:30 AM

2.
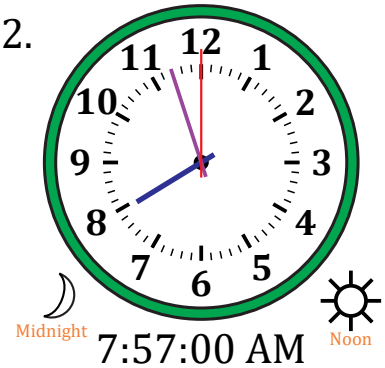

7:57:00 AM

3.
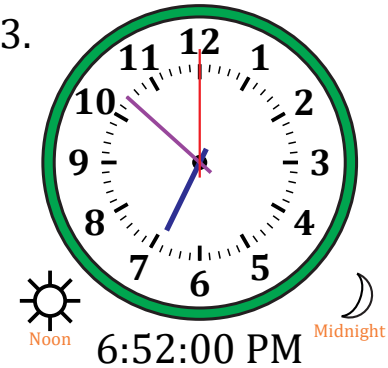

6:52:00 PM

4.
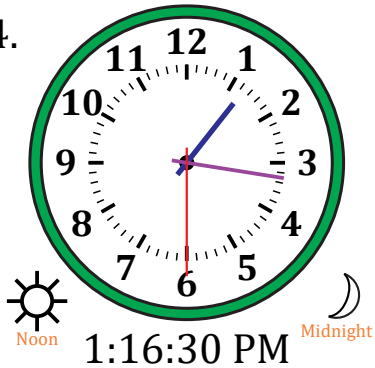

1:16:30 PM

5.
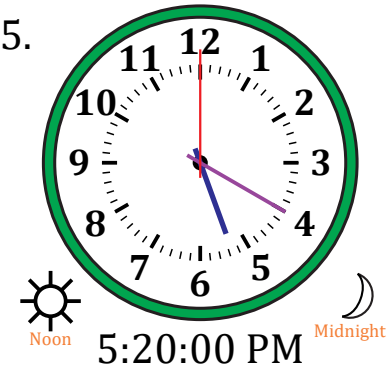

5:20:00 PM

6.
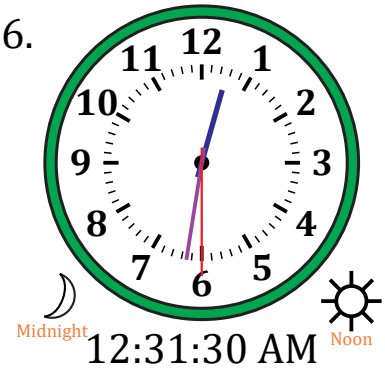

12:31:30 AM

7.
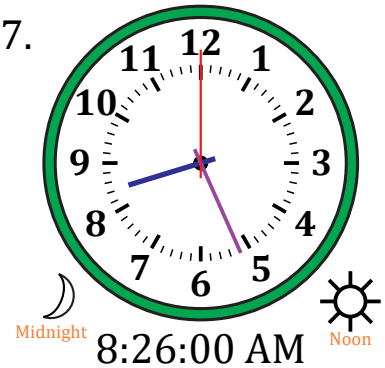

8:26:00 AM

8.
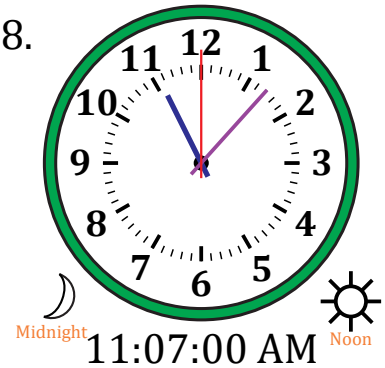

11:07:00 AM

9.
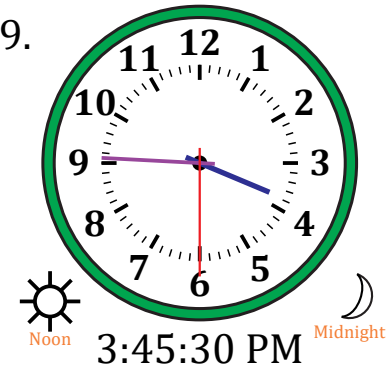

3:45:30 PM

10.
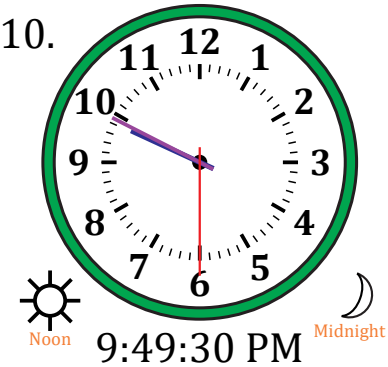

9:49:30 PM

11.
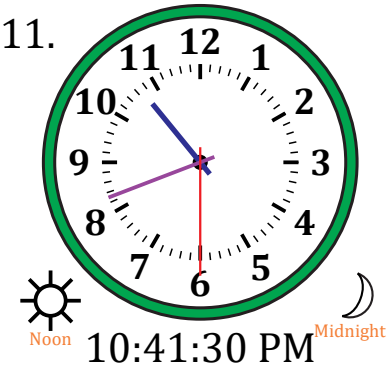

10:41:30 PM

12.
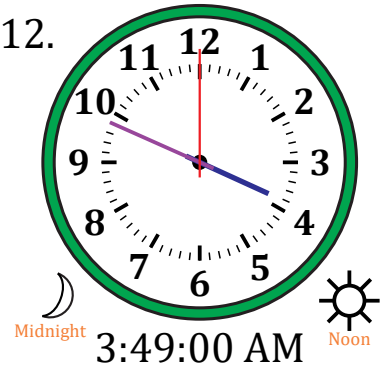

3:49:00 AM

Sketching Time on Analog Clocks (E)

Name: _____ Date: _____

Sketch each time on the clock face above it.

1. 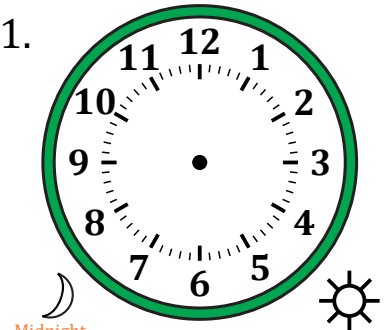

5:21:00 AM

2. 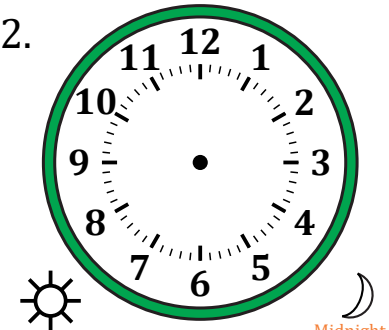

7:18:30 PM

3. 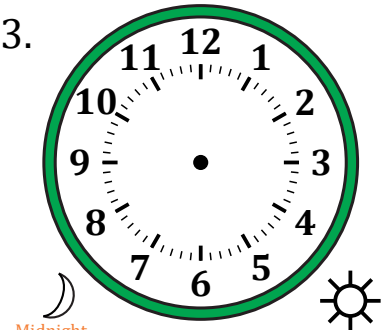

3:06:00 AM

4. 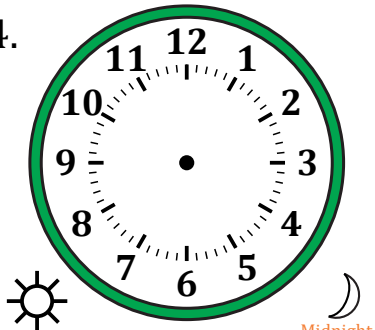

4:26:30 PM

5. 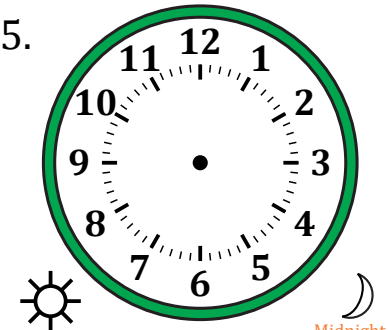

2:32:30 PM

6. 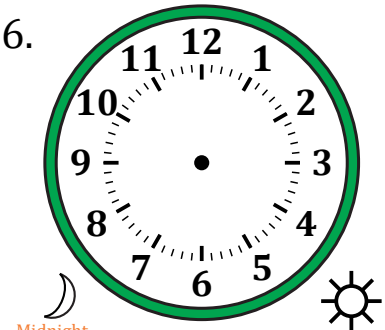

9:42:00 AM

7. 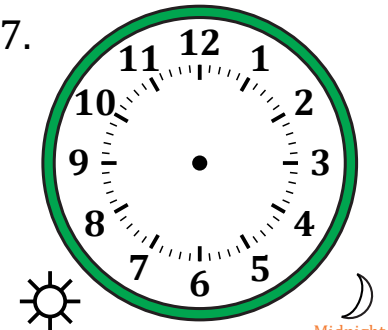

9:08:30 PM

8. 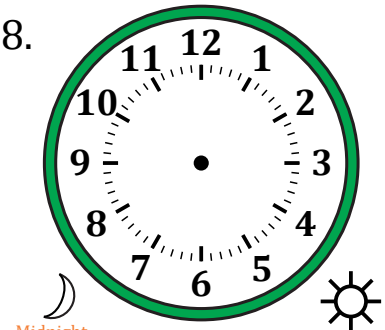

11:59:30 AM

9. 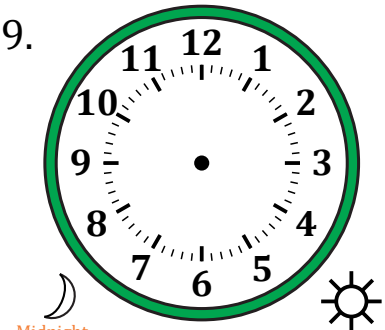

7:18:30 AM

10. 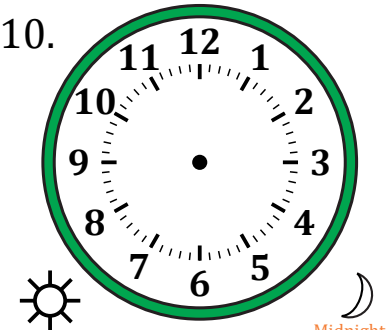

11:59:00 PM

11. 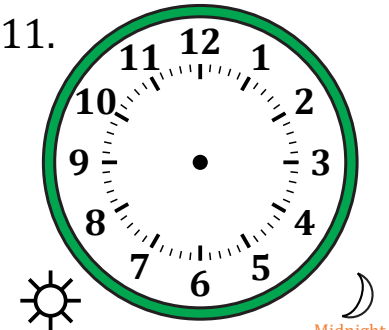

1:18:00 PM

12. 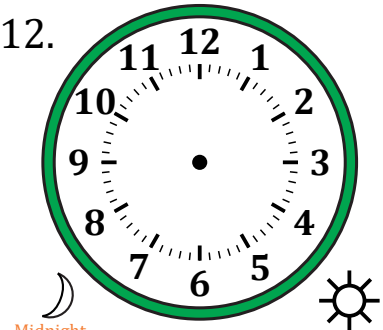

1:55:00 AM

Sketching Time on Analog Clocks (E) Answers

Name: _____ Date: _____

Sketch each time on the clock face above it.

1. 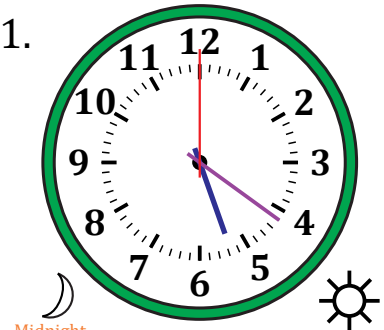

5:21:00 AM

2. 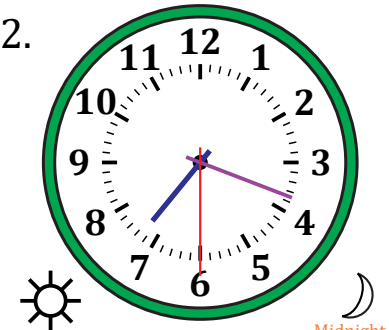

7:18:30 PM

3. 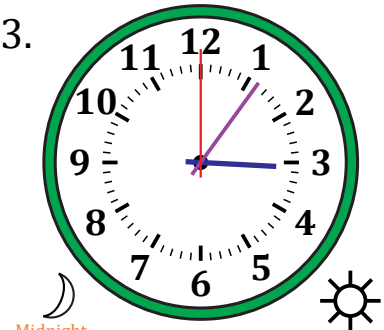

3:06:00 AM

4. 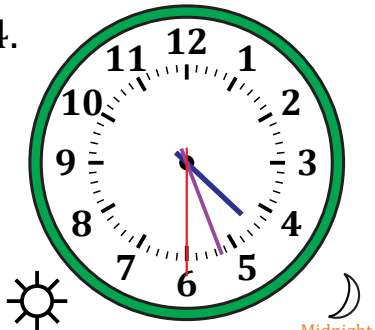

4:26:30 PM

5. 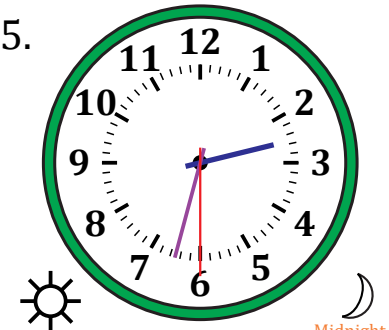

2:32:30 PM

6. 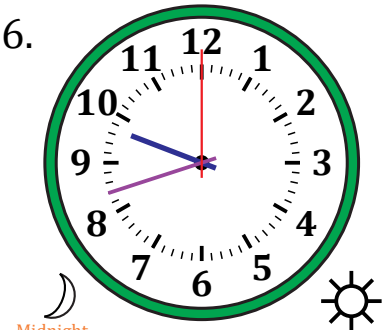

9:42:00 AM

7. 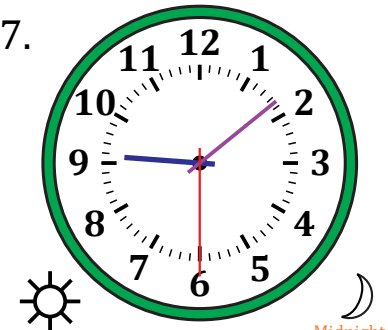

9:08:30 PM

8. 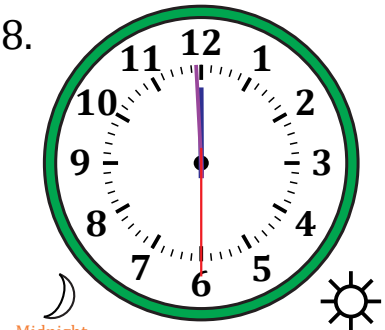

11:59:30 AM

9. 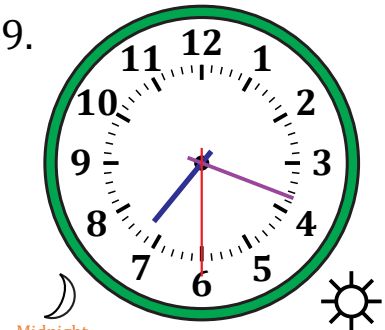

7:18:30 AM

10. 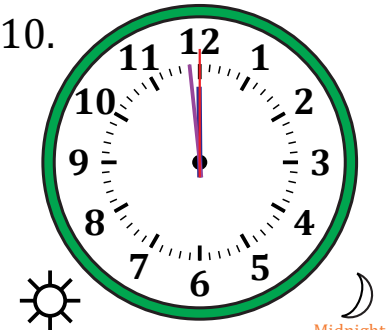

11:59:00 PM

11. 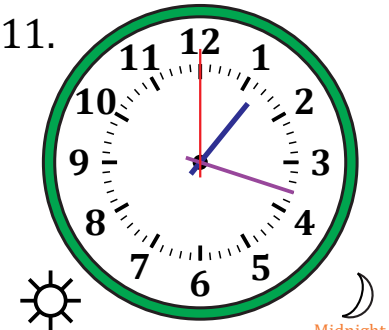

1:18:00 PM

12. 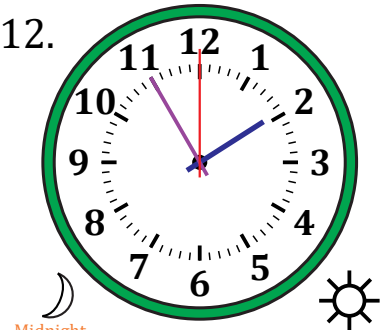

1:55:00 AM

Sketching Time on Analog Clocks (F)

Name: _____ Date: _____

Sketch each time on the clock face above it.

1. 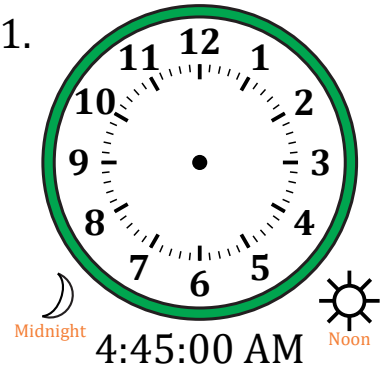

4:45:00 AM

2. 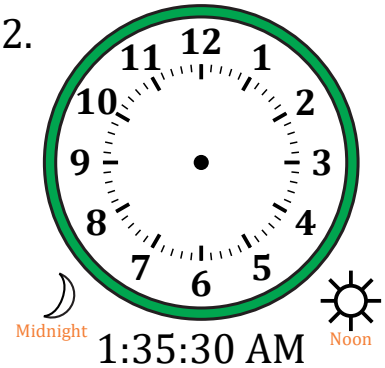

1:35:30 AM

3. 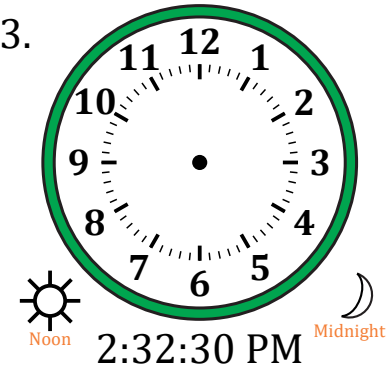

2:32:30 PM

4. 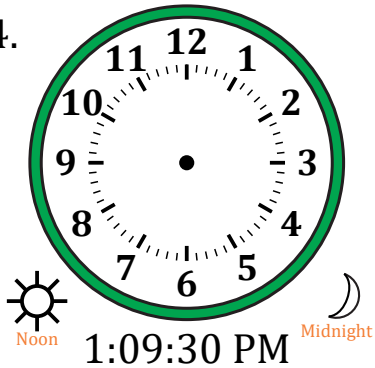

1:09:30 PM

5. 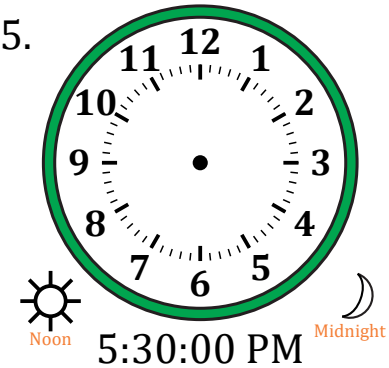

5:30:00 PM

6. 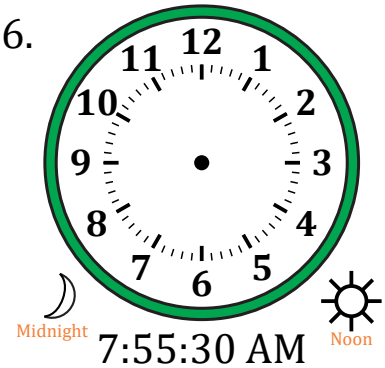

7:55:30 AM

7. 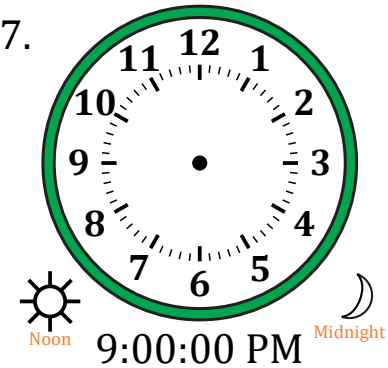

9:00:00 PM

8. 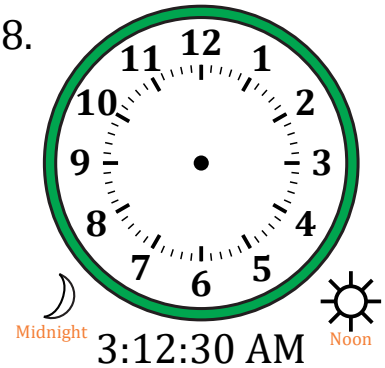

3:12:30 AM

9. 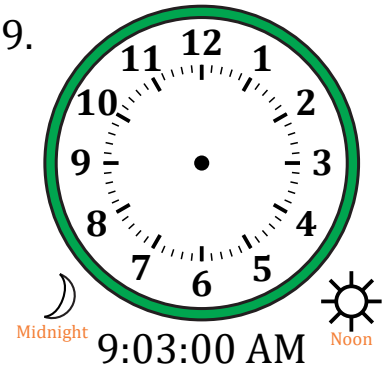

9:03:00 AM

10. 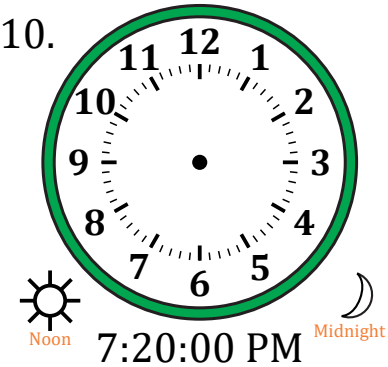

7:20:00 PM

11. 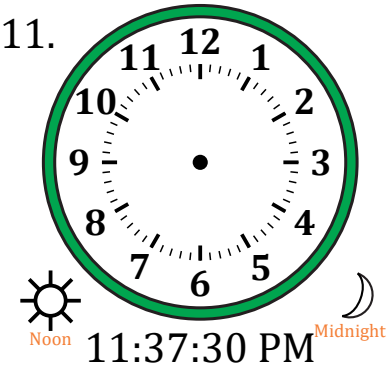

11:37:30 PM

12. 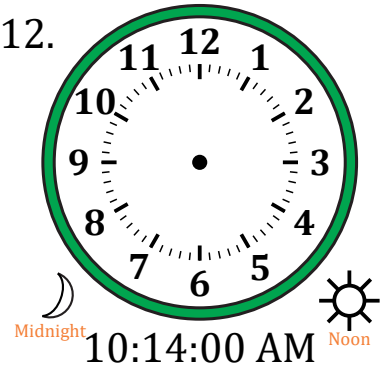

10:14:00 AM

Sketching Time on Analog Clocks (F) Answers

Name: _____ Date: _____

Sketch each time on the clock face above it.

1. 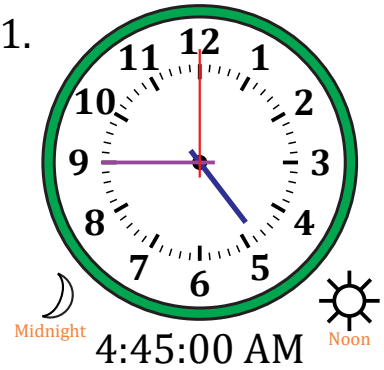

4:45:00 AM

2. 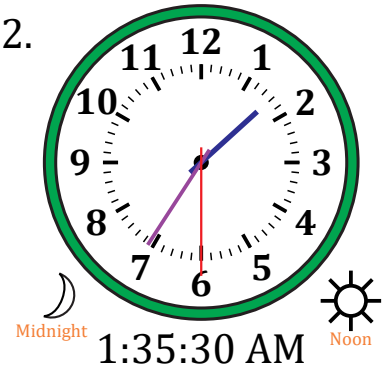

1:35:30 AM

3. 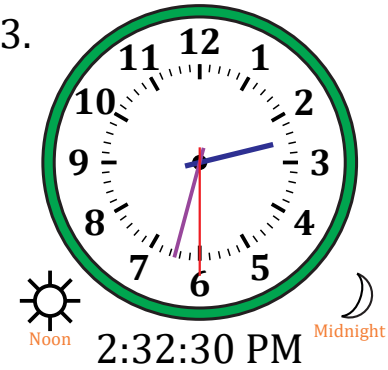

2:32:30 PM

4. 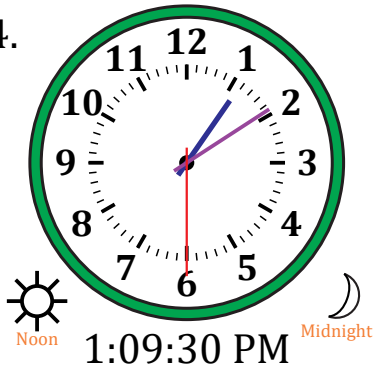

1:09:30 PM

5. 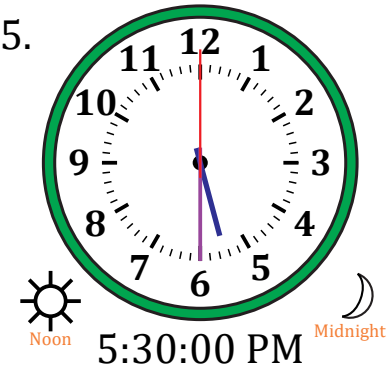

5:30:00 PM

6. 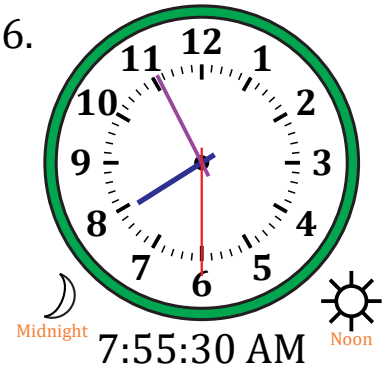

7:55:30 AM

7. 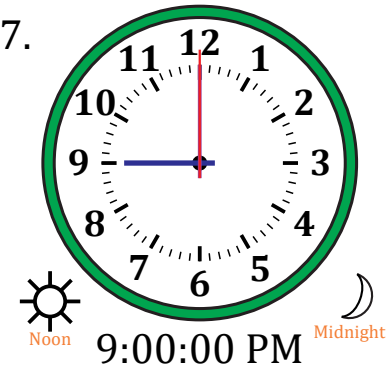

9:00:00 PM

8. 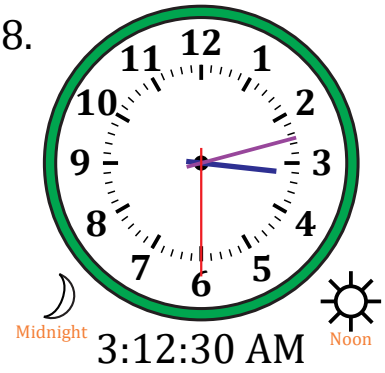

3:12:30 AM

9. 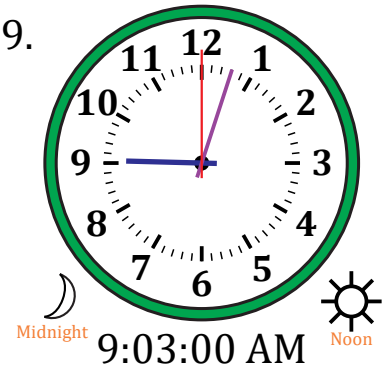

9:03:00 AM

10. 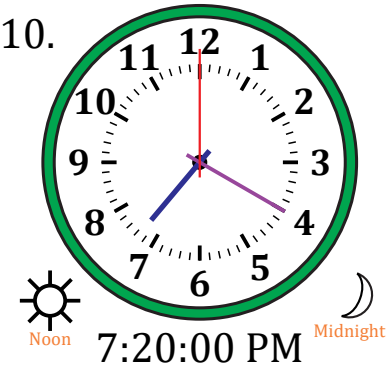

7:20:00 PM

11. 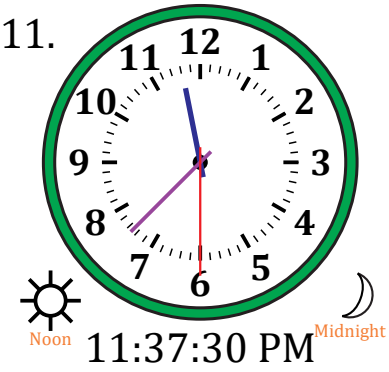

11:37:30 PM

12. 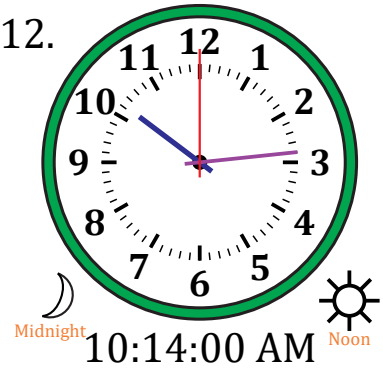

10:14:00 AM

Sketching Time on Analog Clocks (G)

Name: _____ Date: _____

Sketch each time on the clock face above it.

1. 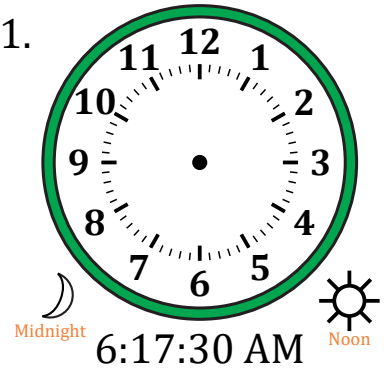

6:17:30 AM

2. 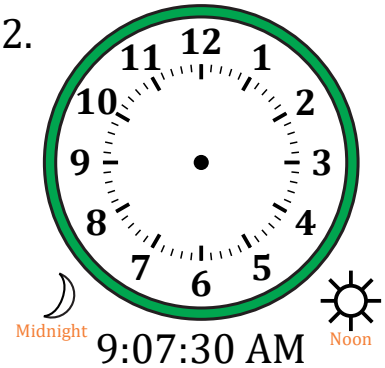

9:07:30 AM

3. 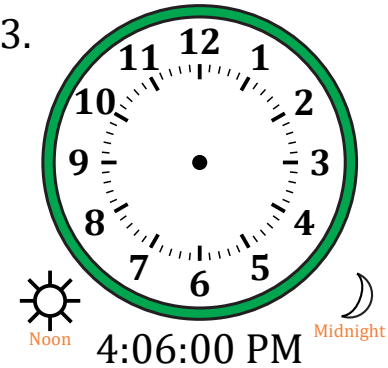

4:06:00 PM

4. 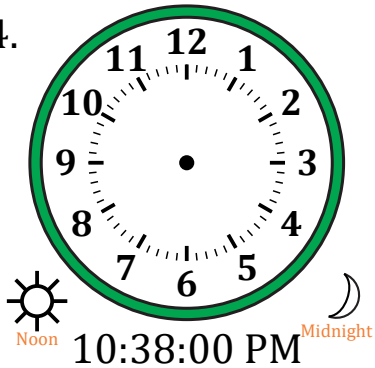

10:38:00 PM

5. 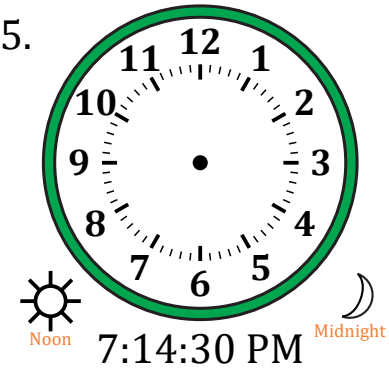

7:14:30 PM

6. 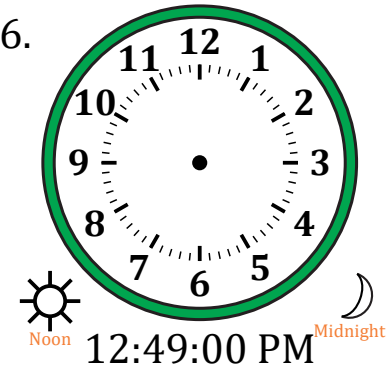

12:49:00 PM

7. 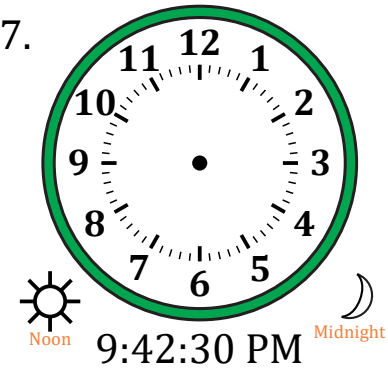

9:42:30 PM

8. 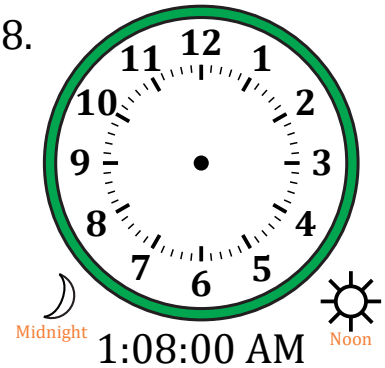

1:08:00 AM

9. 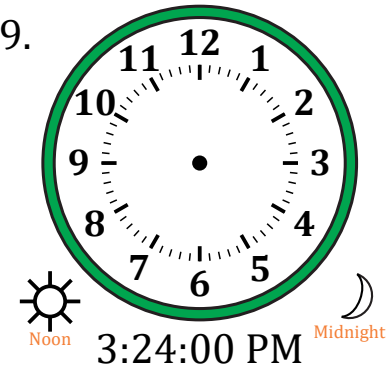

3:24:00 PM

10. 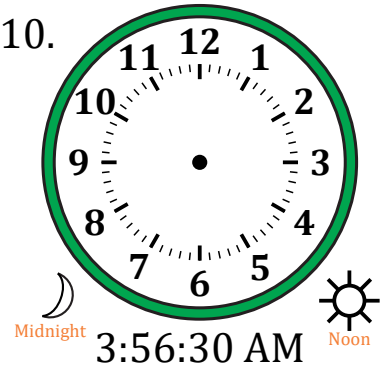

3:56:30 AM

11. 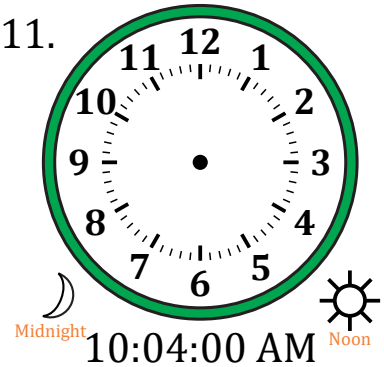

10:04:00 AM

12. 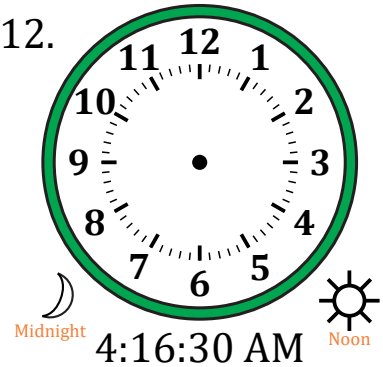

4:16:30 AM

Sketching Time on Analog Clocks (G) Answers

Name: _____ Date: _____

Sketch each time on the clock face above it.

1. 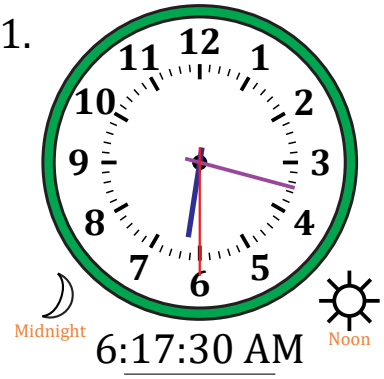

6:17:30 AM

2. 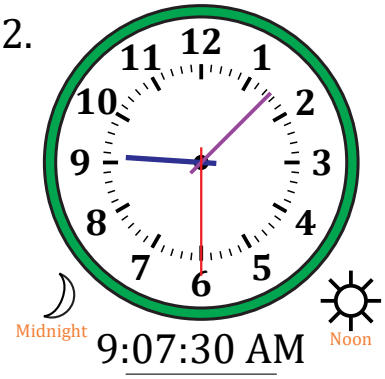

9:07:30 AM

3. 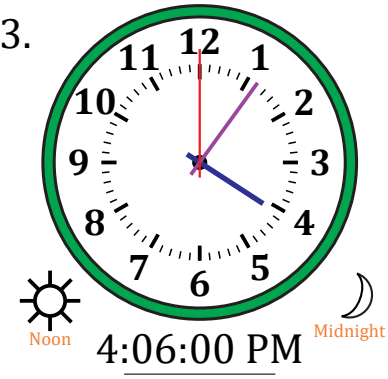

4:06:00 PM

4. 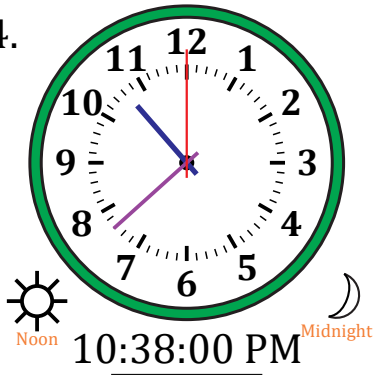

10:38:00 PM

5. 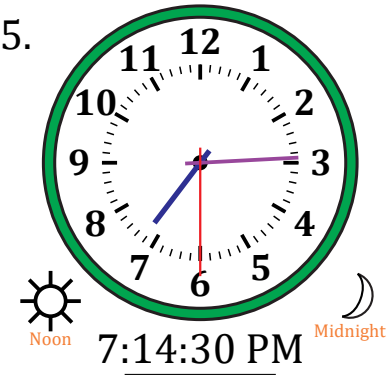

7:14:30 PM

6. 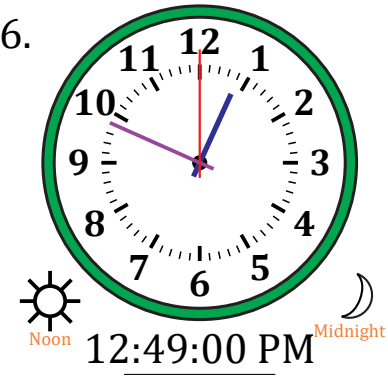

12:49:00 PM

7. 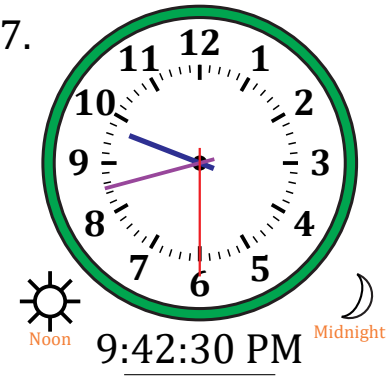

9:42:30 PM

8. 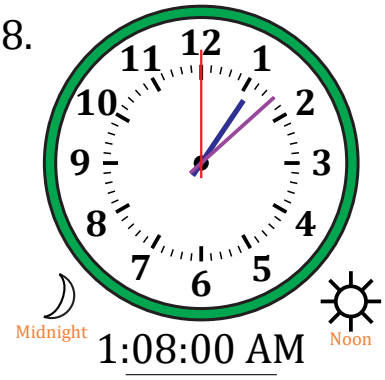

1:08:00 AM

9. 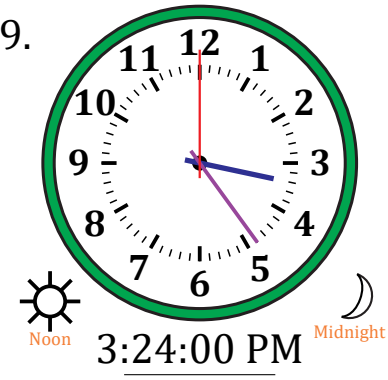

3:24:00 PM

10. 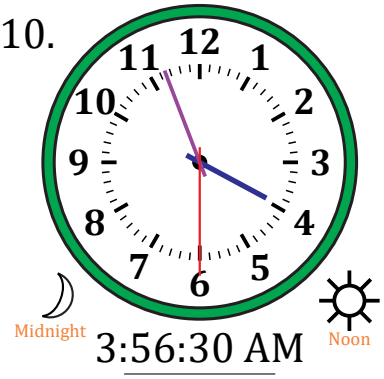

3:56:30 AM

11. 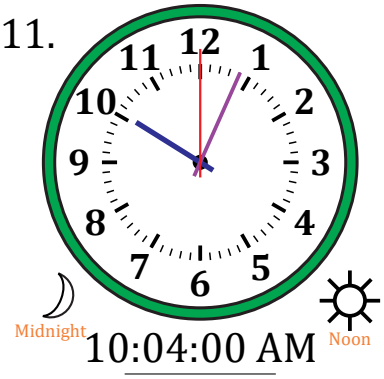

10:04:00 AM

12. 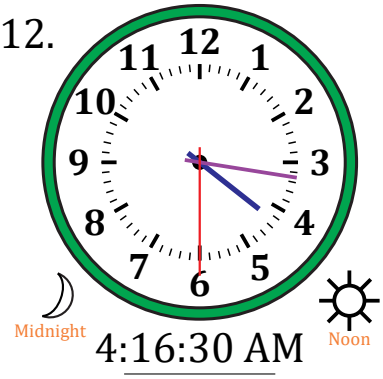

4:16:30 AM

Sketching Time on Analog Clocks (H)

Name: _____ Date: _____

Sketch each time on the clock face above it.

1. 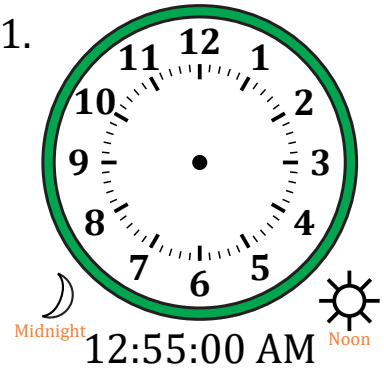

12:55:00 AM

2. 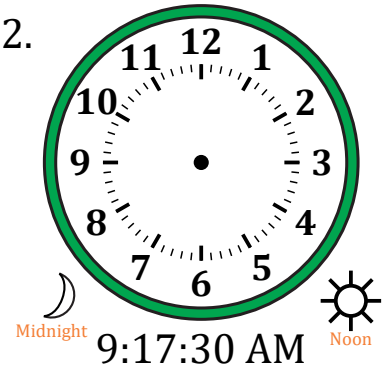

9:17:30 AM

3. 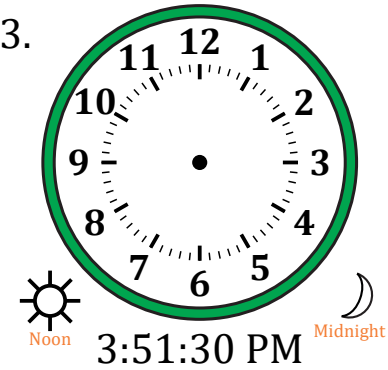

3:51:30 PM

4. 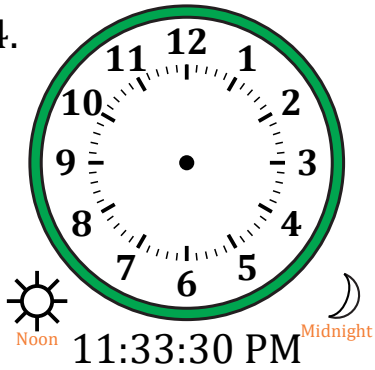

11:33:30 PM

5. 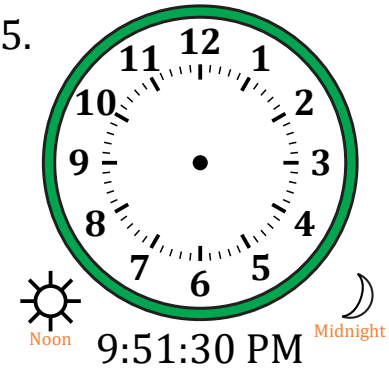

9:51:30 PM

6. 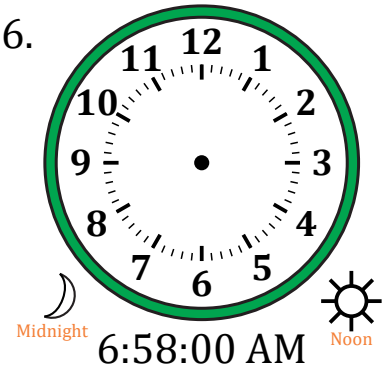

6:58:00 AM

7. 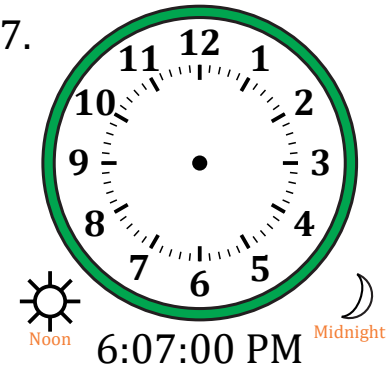

6:07:00 PM

8. 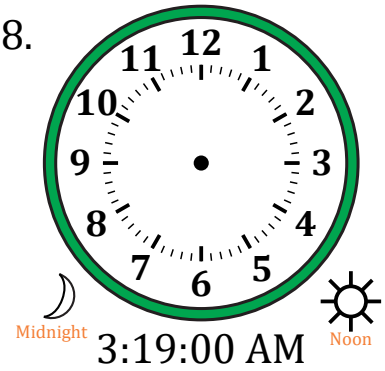

3:19:00 AM

9. 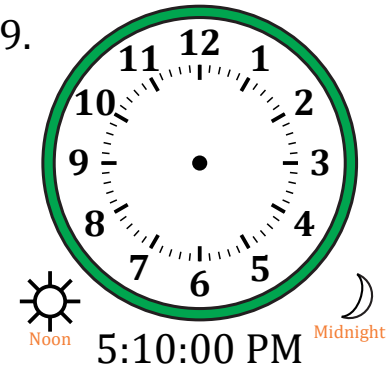

5:10:00 PM

10. 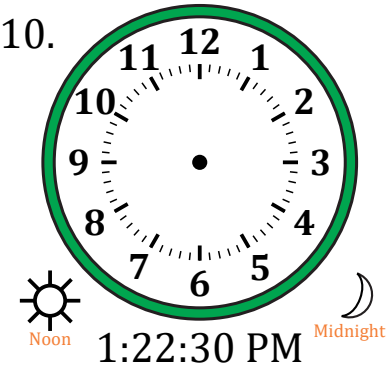

1:22:30 PM

11. 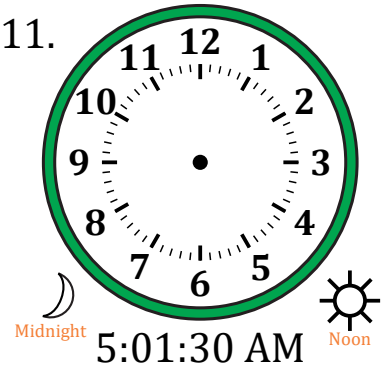

5:01:30 AM

12. 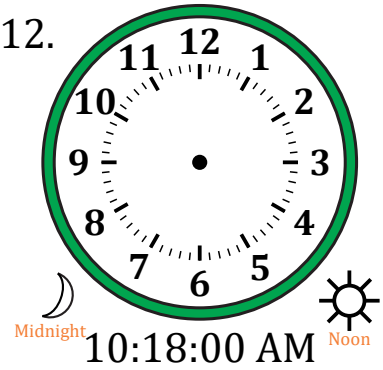

10:18:00 AM

Sketching Time on Analog Clocks (H) Answers

Name: _____ Date: _____

Sketch each time on the clock face above it.

1. 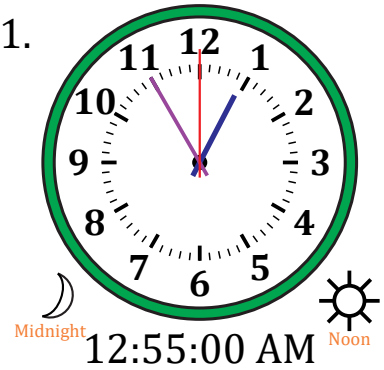

12:55:00 AM

2. 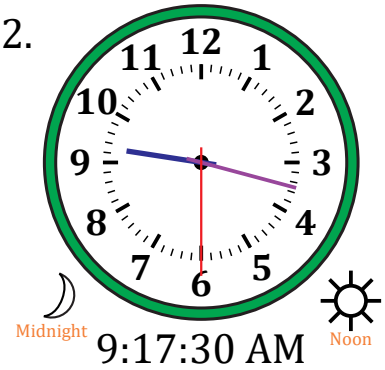

9:17:30 AM

3. 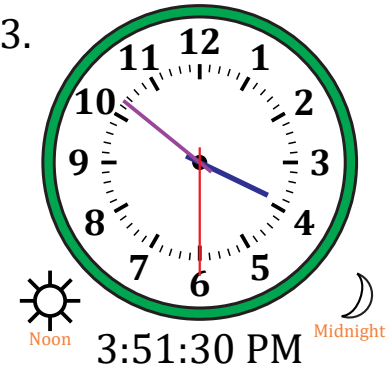

3:51:30 PM

4. 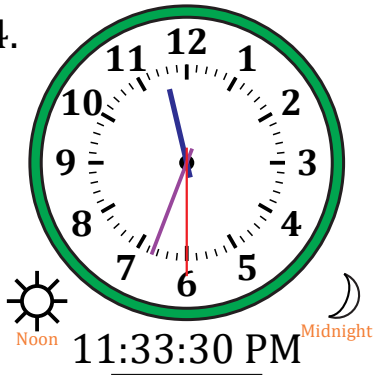

11:33:30 PM

5. 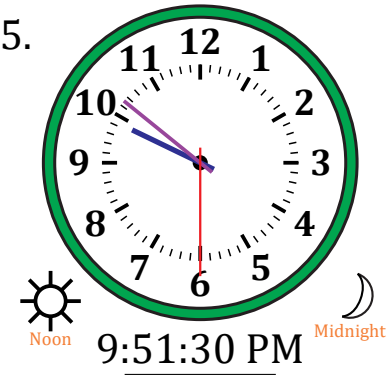

9:51:30 PM

6. 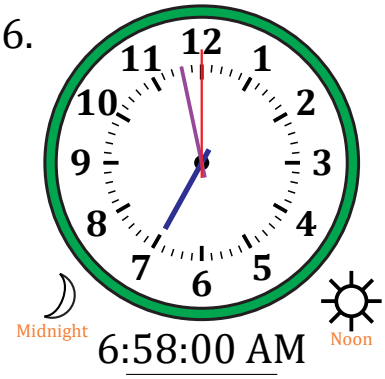

6:58:00 AM

7. 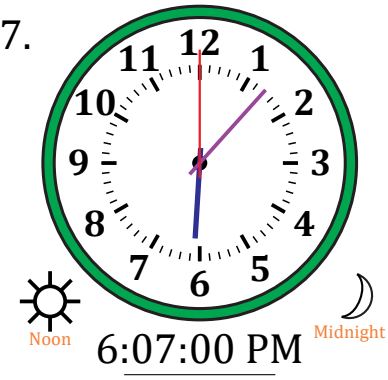

6:07:00 PM

8. 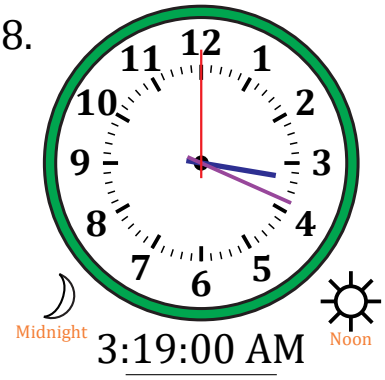

3:19:00 AM

9. 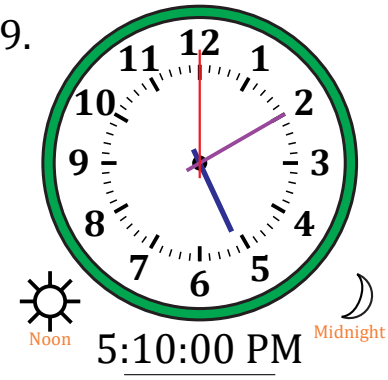

5:10:00 PM

10. 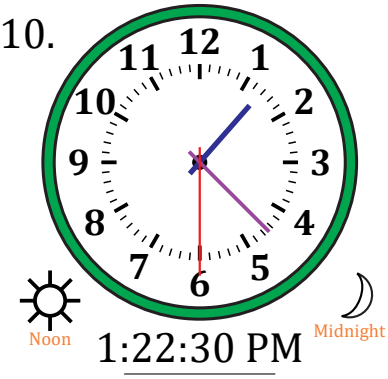

1:22:30 PM

11. 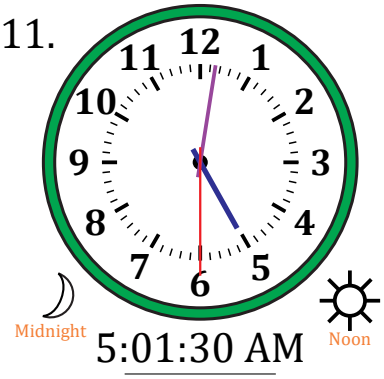

5:01:30 AM

12. 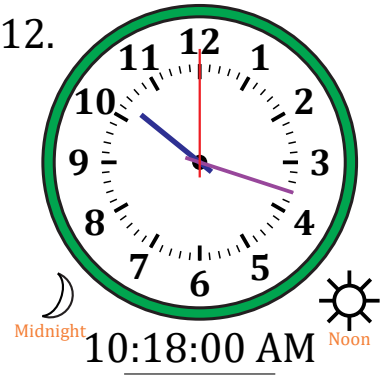

10:18:00 AM

Sketching Time on Analog Clocks (I)

Name: _____ Date: _____

Sketch each time on the clock face above it.

1. 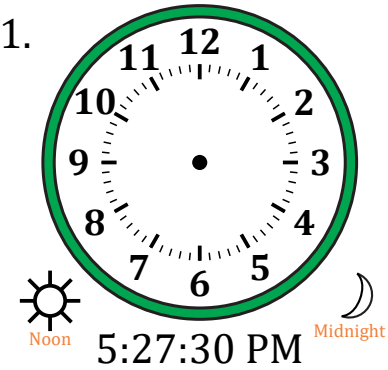

5:27:30 PM

2. 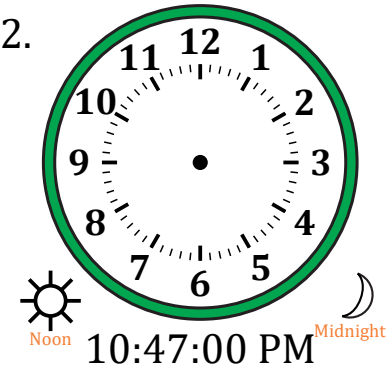

10:47:00 PM

3. 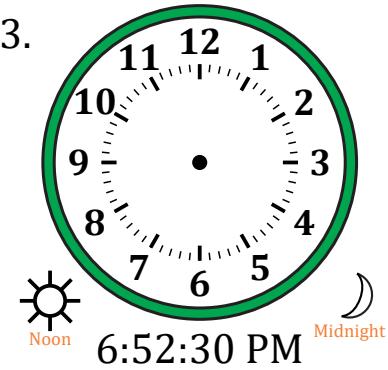

6:52:30 PM

4. 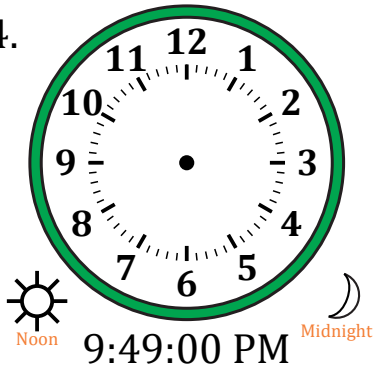

9:49:00 PM

5. 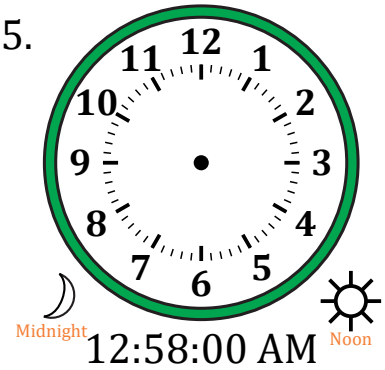

12:58:00 AM

6. 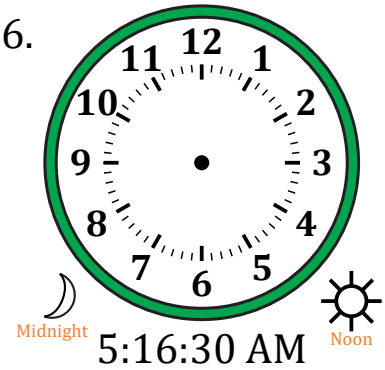

5:16:30 AM

7. 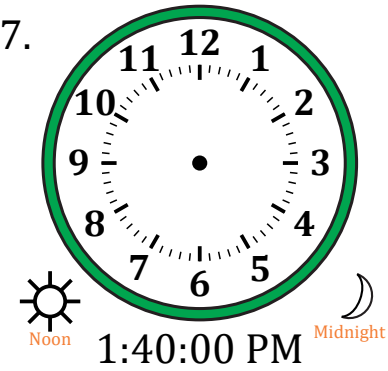

1:40:00 PM

8. 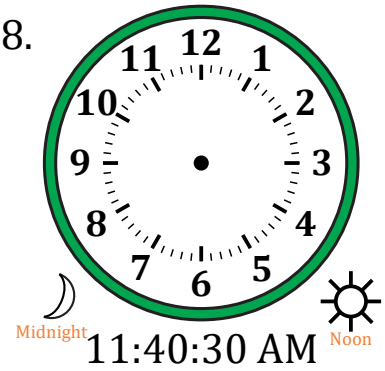

11:40:30 AM

9. 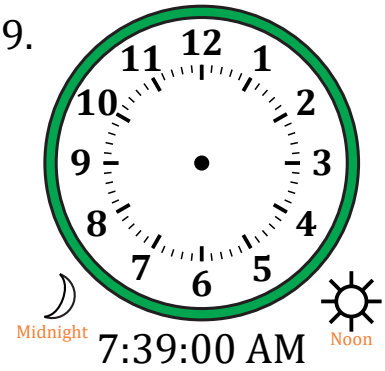

7:39:00 AM

10. 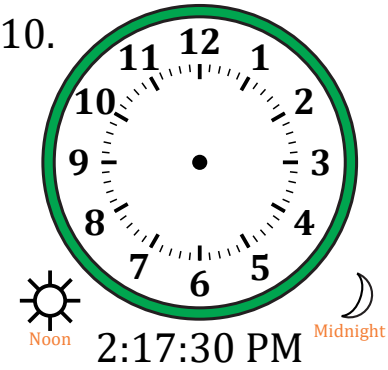

2:17:30 PM

11. 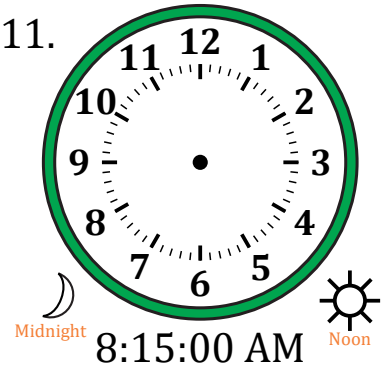

8:15:00 AM

12. 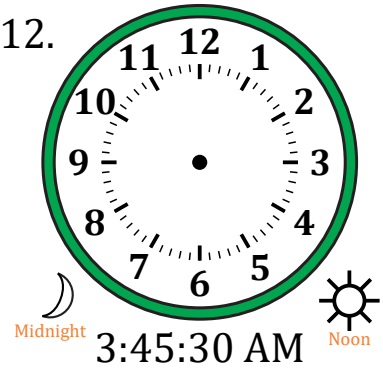

3:45:30 AM

Sketching Time on Analog Clocks (I) Answers

Name: _____ Date: _____

Sketch each time on the clock face above it.

1. 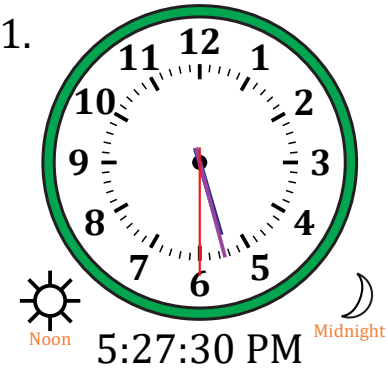

5:27:30 PM

2. 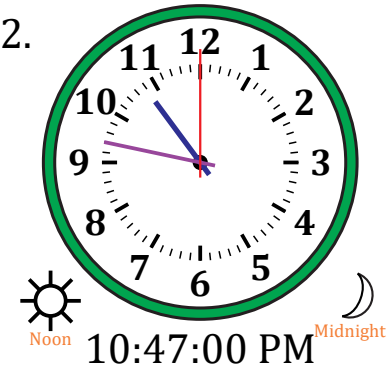

10:47:00 PM

3. 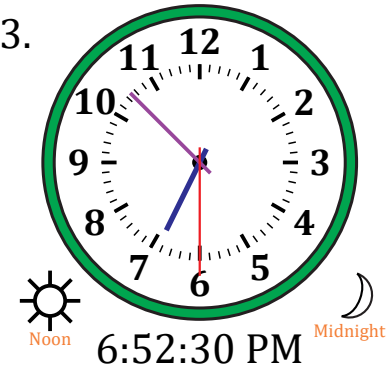

6:52:30 PM

4. 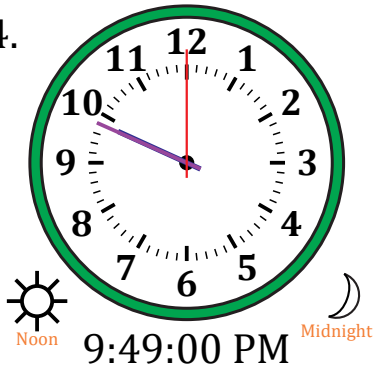

9:49:00 PM

5. 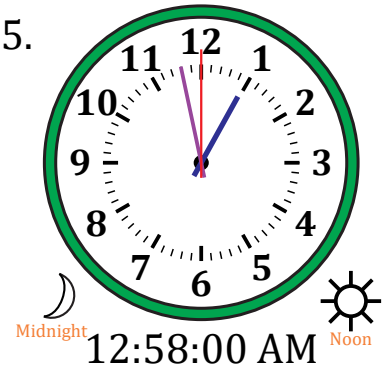

12:58:00 AM

6. 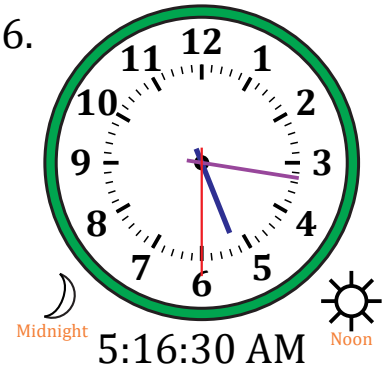

5:16:30 AM

7. 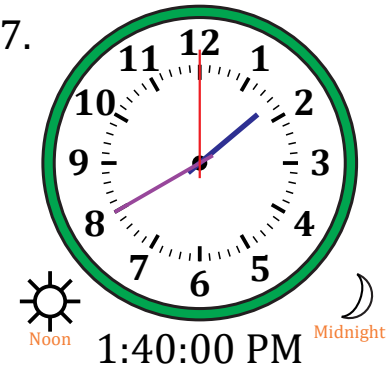

1:40:00 PM

8. 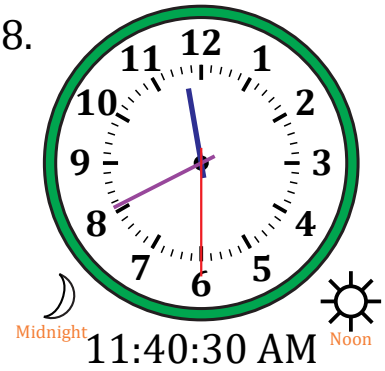

11:40:30 AM

9. 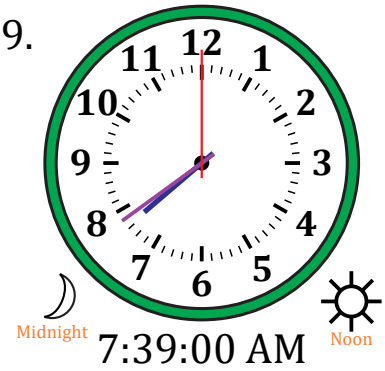

7:39:00 AM

10. 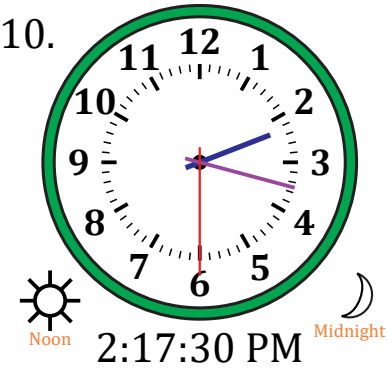

2:17:30 PM

11. 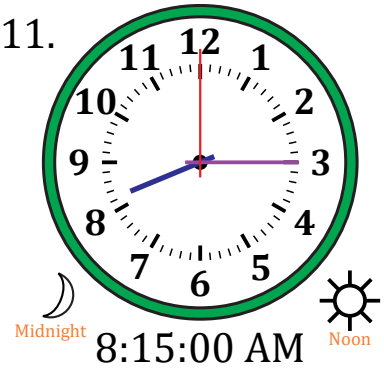

8:15:00 AM

12. 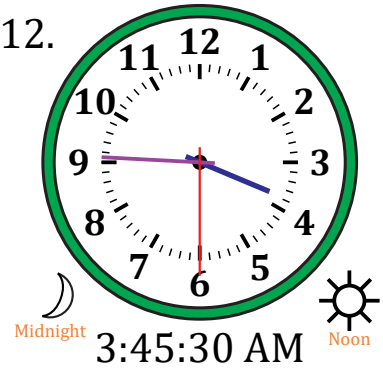

3:45:30 AM

Sketching Time on Analog Clocks (J)

Name: _____ Date: _____

Sketch each time on the clock face above it.

1. 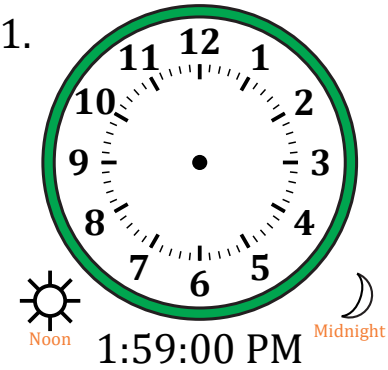

1:59:00 PM

2. 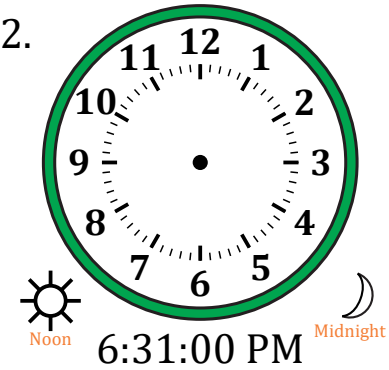

6:31:00 PM

3. 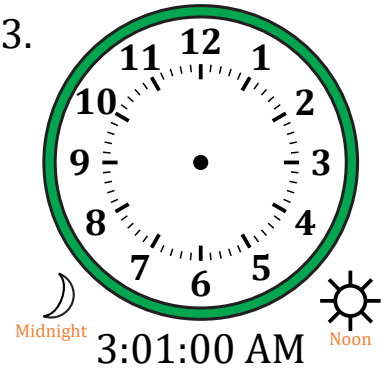

3:01:00 AM

4. 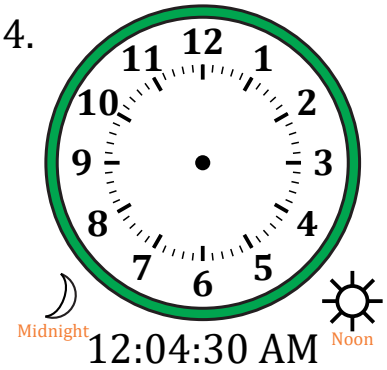

12:04:30 AM

5. 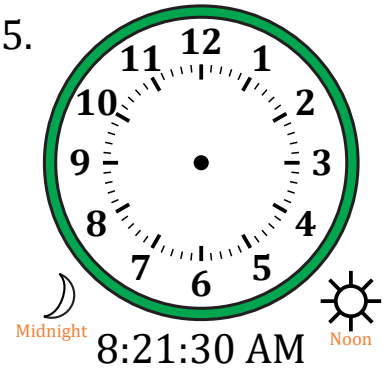

8:21:30 AM

6. 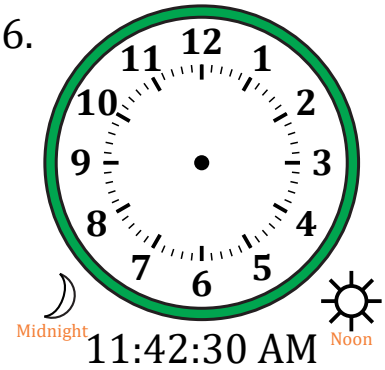

11:42:30 AM

7. 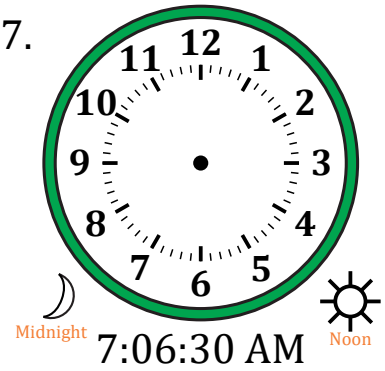

7:06:30 AM

8. 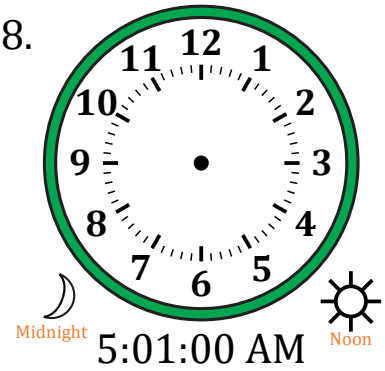

5:01:00 AM

9. 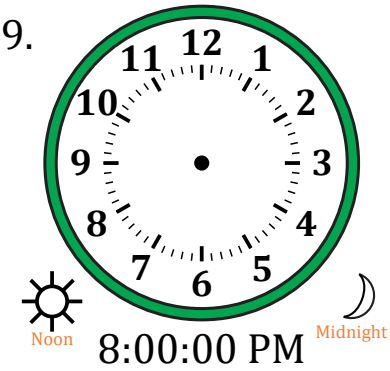

8:00:00 PM

10. 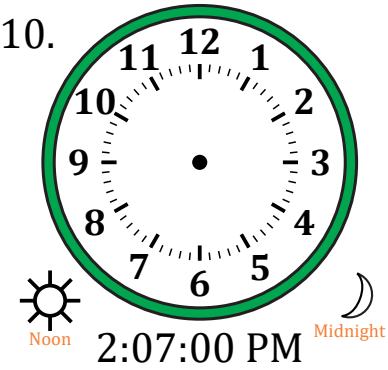

2:07:00 PM

11. 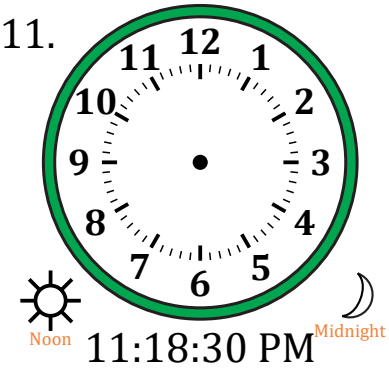

11:18:30 PM

12. 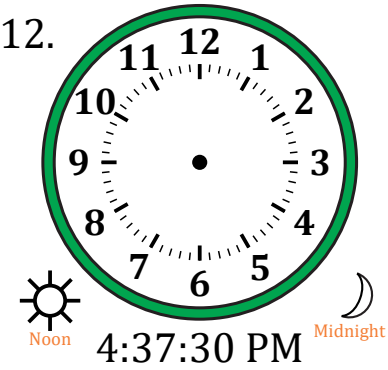

4:37:30 PM

Sketching Time on Analog Clocks (J) Answers

Name: _____ Date: _____

Sketch each time on the clock face above it.

1.
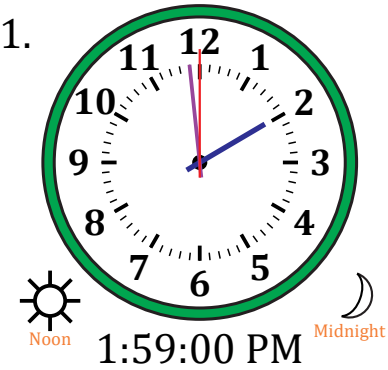

1:59:00 PM

2.
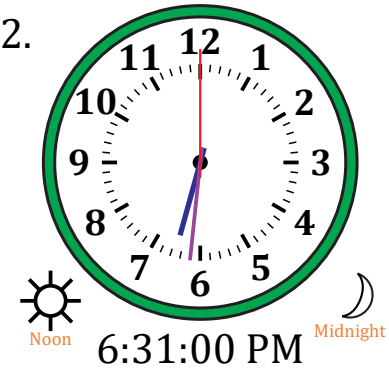

6:31:00 PM

3.
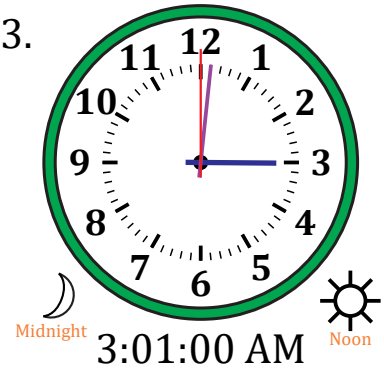

3:01:00 AM

4.
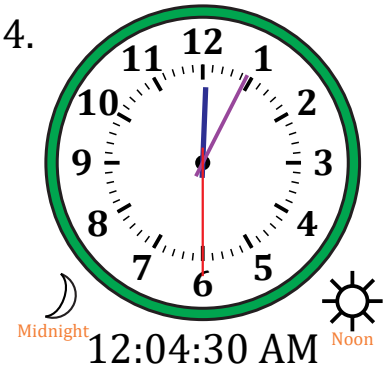

12:04:30 AM

5.
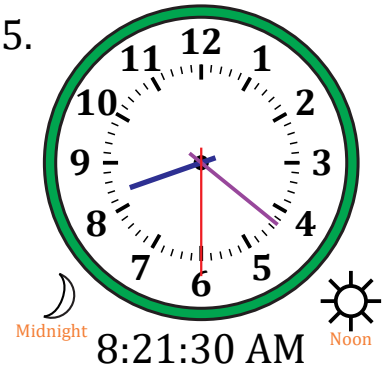

8:21:30 AM

6.
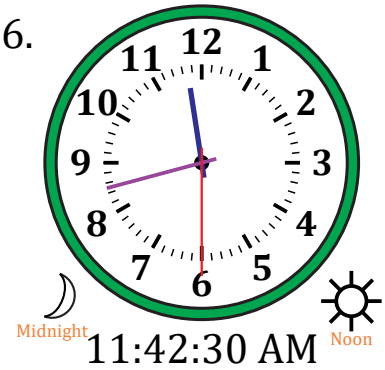

11:42:30 AM

7.
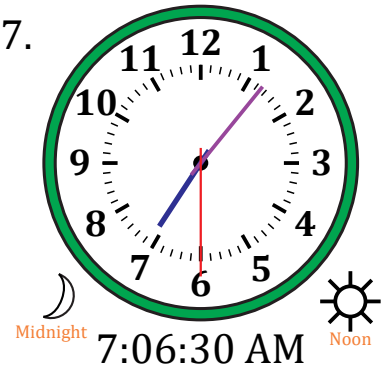

7:06:30 AM

8.
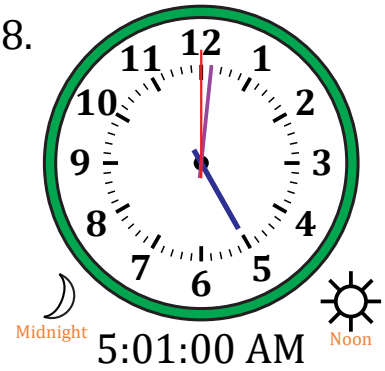

5:01:00 AM

9.
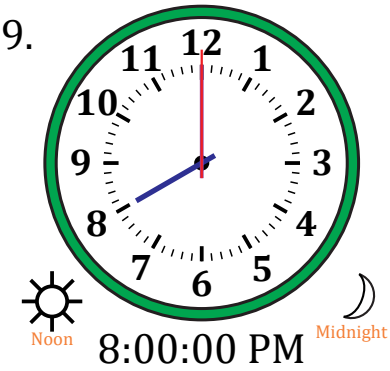

8:00:00 PM

10.
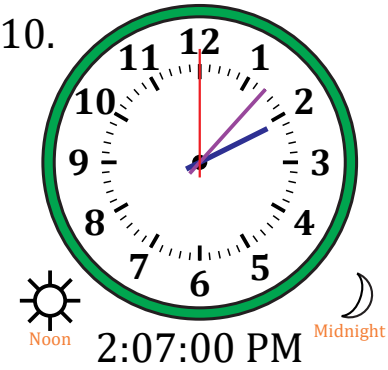

2:07:00 PM

11.
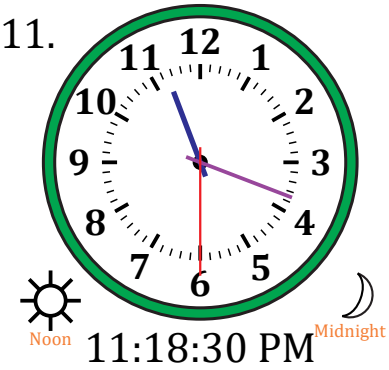

11:18:30 PM

12.
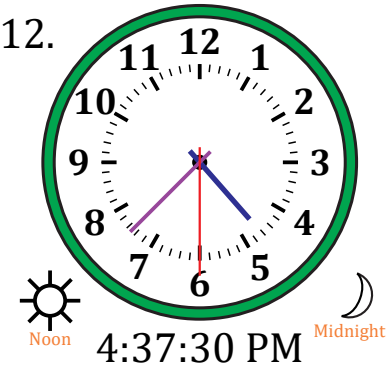

4:37:30 PM