Sketching Time on Analog Clocks (J)

Name: _____ Date: _____

Sketch each time on the clock face above it.

1.

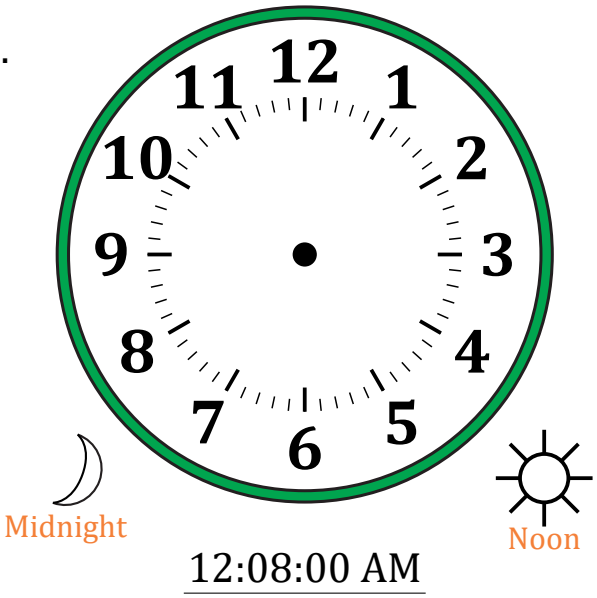

12:08:00 AM

2.

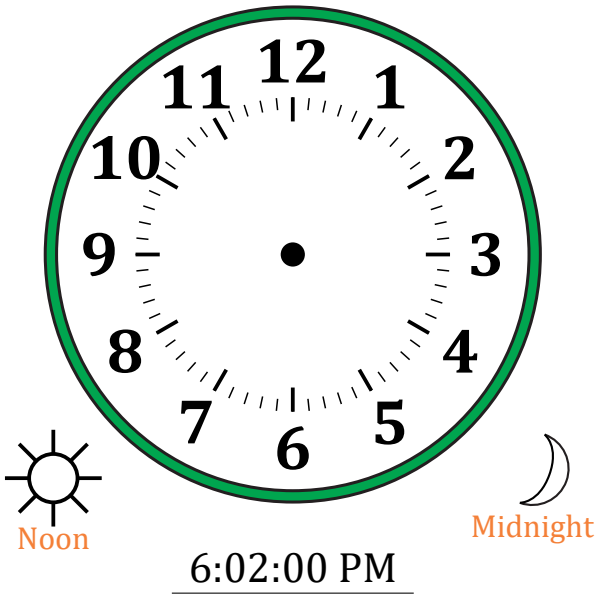

6:02:00 PM

3.

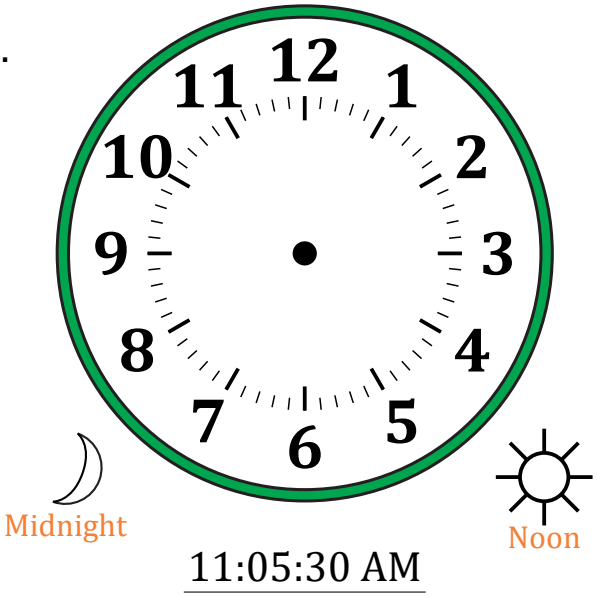

11:05:30 AM

4.

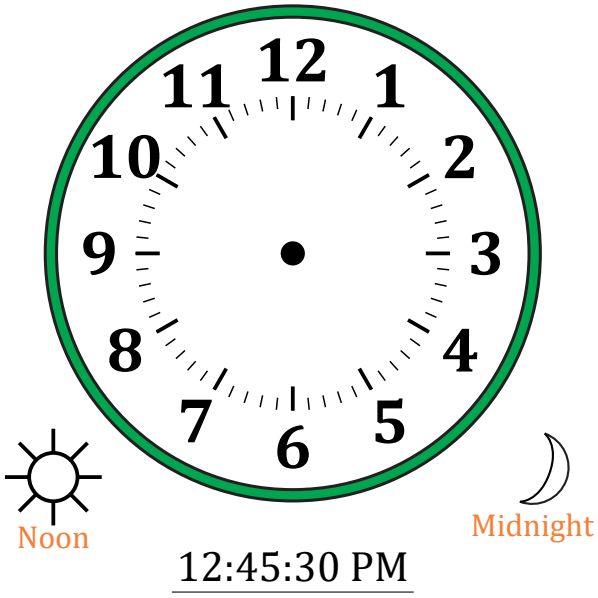

12:45:30 PM