Count the Cinnamon Hearts (A)

Count each group of cinnamon hearts.

1.

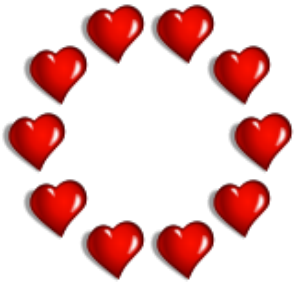

There are _____ cinnamon hearts in the group below.

2.

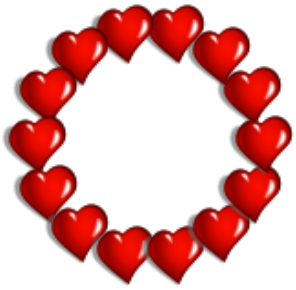

There are _____ cinnamon hearts in the group below.

3.

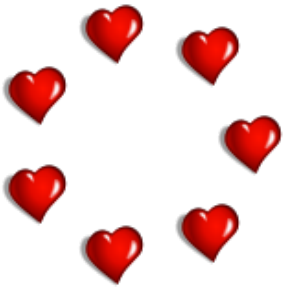

There are _____ cinnamon hearts in the group below.

4.

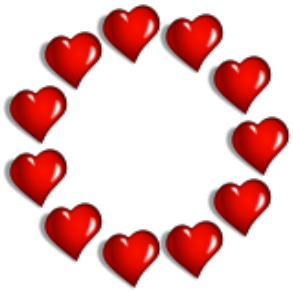

There are _____ cinnamon hearts in the group below.

5.

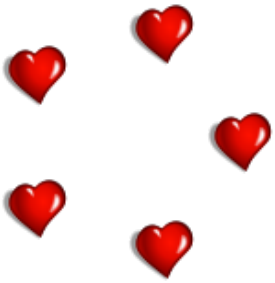

There are _____ cinnamon hearts in the group below.

6.

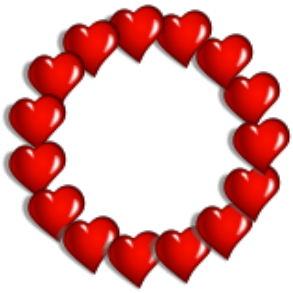

There are _____ cinnamon hearts in the group below.

Count the Cinnamon Hearts (A) Answers

Count each group of cinnamon hearts.

1.

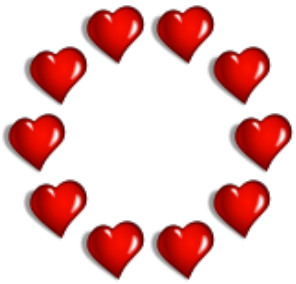

There are __10__ cinnamon hearts in the group below.

2.

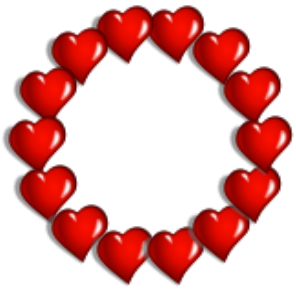

There are __14__ cinnamon hearts in the group below.

3.

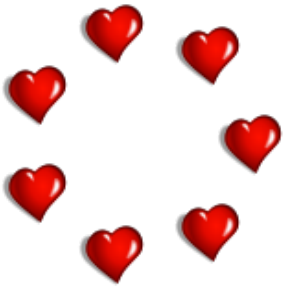

There are __7__ cinnamon hearts in the group below.

4.

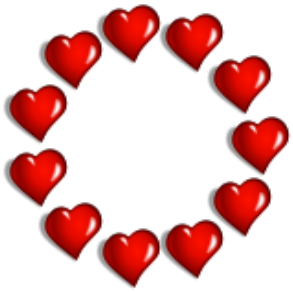

There are __11__ cinnamon hearts in the group below.

5.

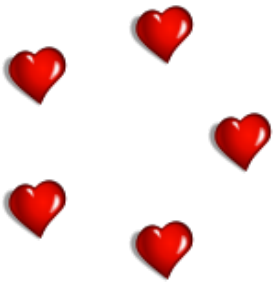

There are __5__ cinnamon hearts in the group below.

6.

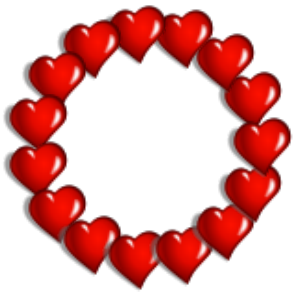

There are __15__ cinnamon hearts in the group below.

Count the Cinnamon Hearts (B)

Count each group of cinnamon hearts.

1.

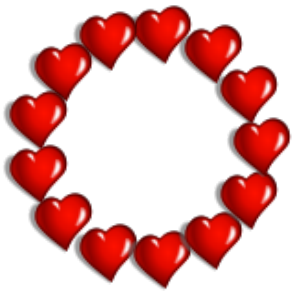

There are _____ cinnamon hearts in the group below.

2.

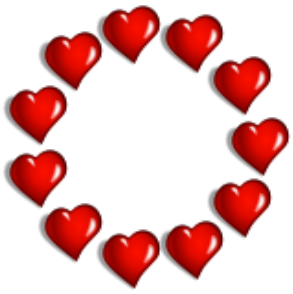

There are _____ cinnamon hearts in the group below.

3.

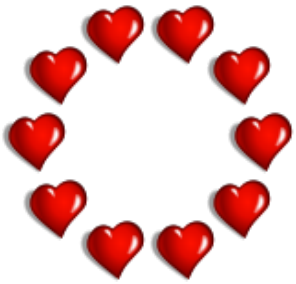

There are _____ cinnamon hearts in the group below.

4.

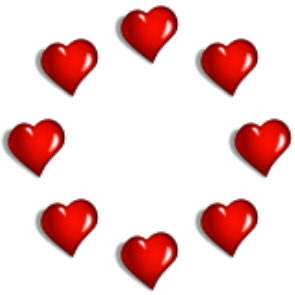

There are _____ cinnamon hearts in the group below.

5.

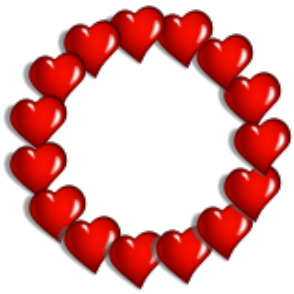

There are _____ cinnamon hearts in the group below.

6.

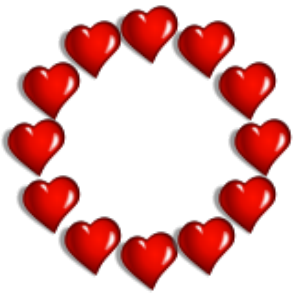

There are _____ cinnamon hearts in the group below.

Count the Cinnamon Hearts (B) Answers

Count each group of cinnamon hearts.

1.

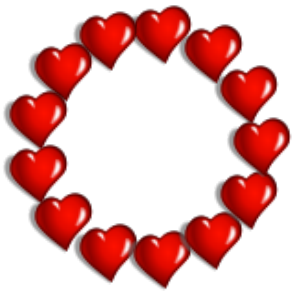

There are 13 cinnamon hearts in the group below.

2.

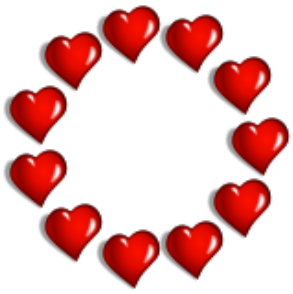

There are 11 cinnamon hearts in the group below.

3.

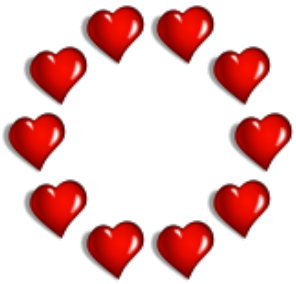

There are 10 cinnamon hearts in the group below.

4.

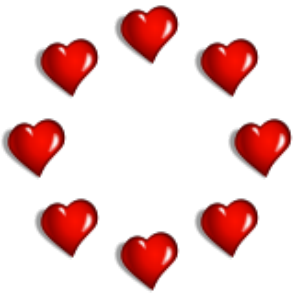

There are 8 cinnamon hearts in the group below.

5.

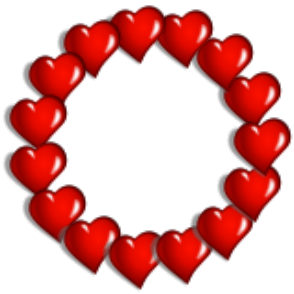

There are 15 cinnamon hearts in the group below.

6.

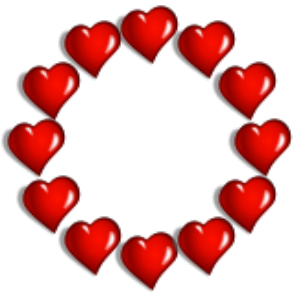

There are 12 cinnamon hearts in the group below.

Count the Cinnamon Hearts (C)

Count each group of cinnamon hearts.

1.

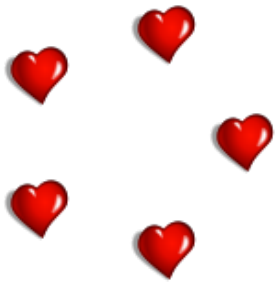

There are _____ cinnamon hearts in the group below.

2.

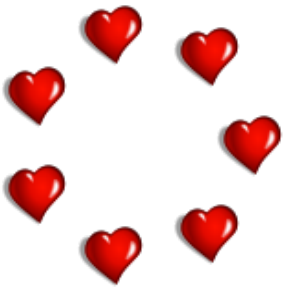

There are _____ cinnamon hearts in the group below.

3.

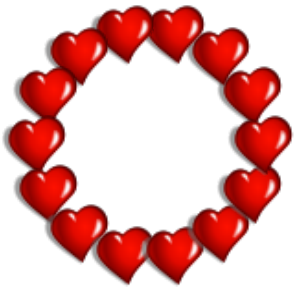

There are _____ cinnamon hearts in the group below.

4.

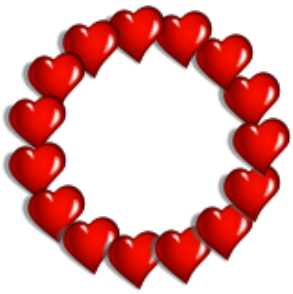

There are _____ cinnamon hearts in the group below.

5.

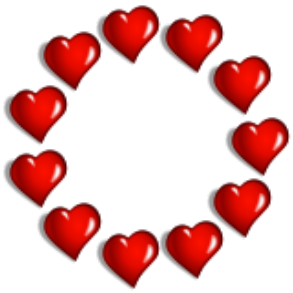

There are _____ cinnamon hearts in the group below.

6.

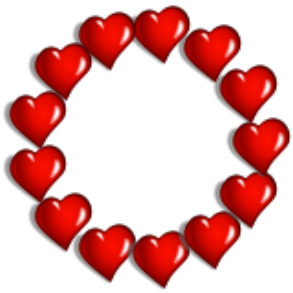

There are _____ cinnamon hearts in the group below.

Count the Cinnamon Hearts (C) Answers

Count each group of cinnamon hearts.

1.

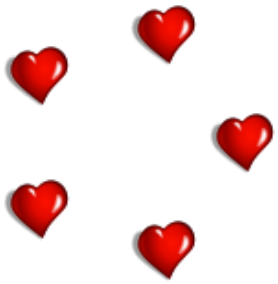

There are __5__ cinnamon hearts in the group below.

2.

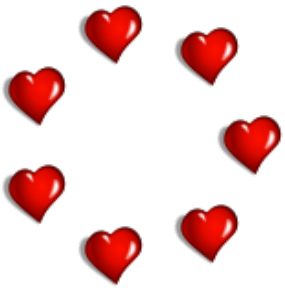

There are __7__ cinnamon hearts in the group below.

3.

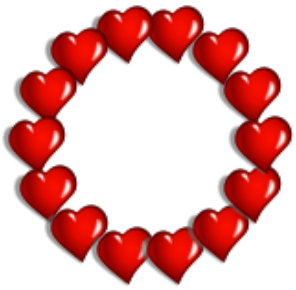

There are __14__ cinnamon hearts in the group below.

4.

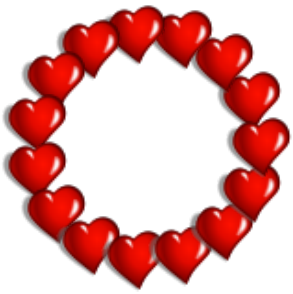

There are __15__ cinnamon hearts in the group below.

5.

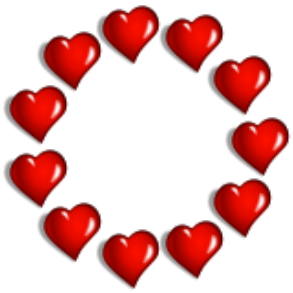

There are __11__ cinnamon hearts in the group below.

6.

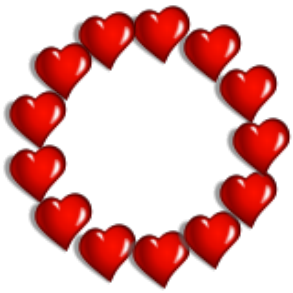

There are __13__ cinnamon hearts in the group below.

Count the Cinnamon Hearts (D)

Count each group of cinnamon hearts.

1.

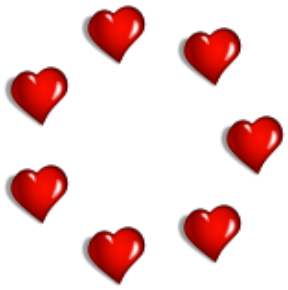

There are _____ cinnamon hearts in the group below.

2.

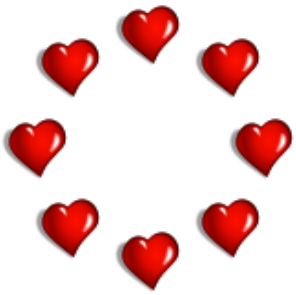

There are _____ cinnamon hearts in the group below.

3.

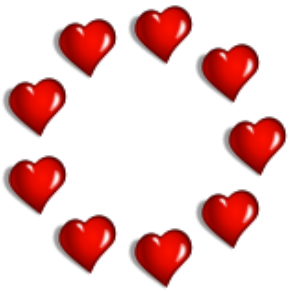

There are _____ cinnamon hearts in the group below.

4.

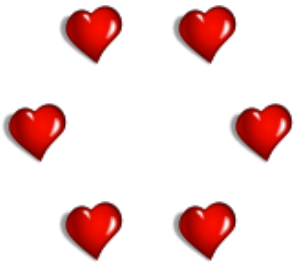

There are _____ cinnamon hearts in the group below.

5.

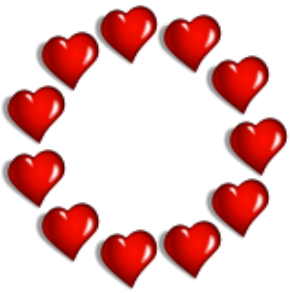

There are _____ cinnamon hearts in the group below.

6.

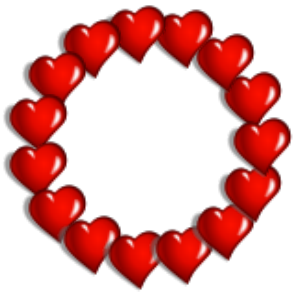

There are _____ cinnamon hearts in the group below.

Count the Cinnamon Hearts (D) Answers

Count each group of cinnamon hearts.

1.

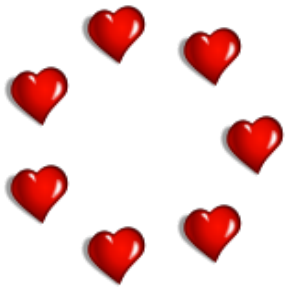

There are __7__ cinnamon hearts in the group below.

2.

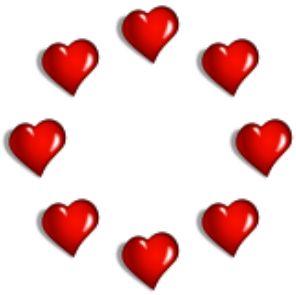

There are __8__ cinnamon hearts in the group below.

3.

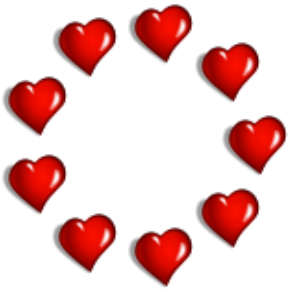

There are __9__ cinnamon hearts in the group below.

4.

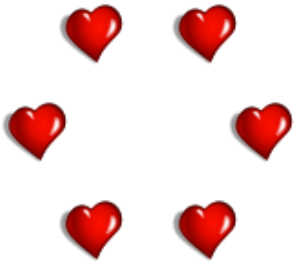

There are __6__ cinnamon hearts in the group below.

5.

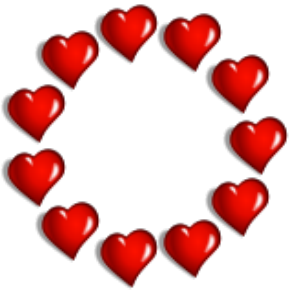

There are __11__ cinnamon hearts in the group below.

6.

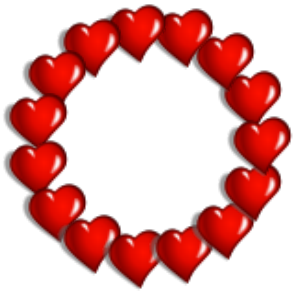

There are __15__ cinnamon hearts in the group below.

Count the Cinnamon Hearts (E)

Count each group of cinnamon hearts.

1.

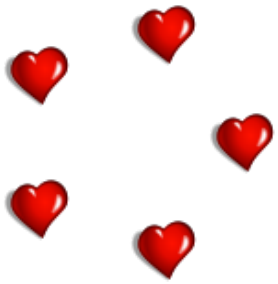

There are _____ cinnamon hearts in the group below.

2.

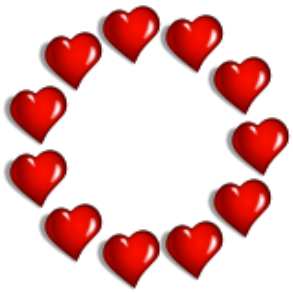

There are _____ cinnamon hearts in the group below.

3.

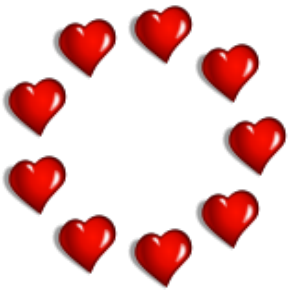

There are _____ cinnamon hearts in the group below.

4.

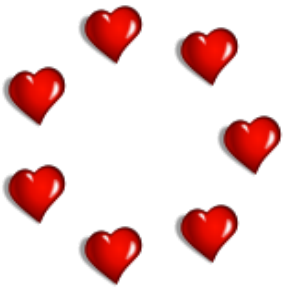

There are _____ cinnamon hearts in the group below.

5.

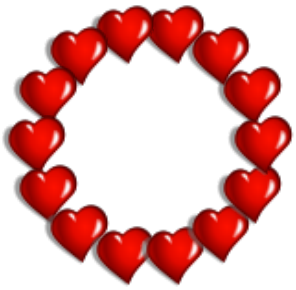

There are _____ cinnamon hearts in the group below.

6.

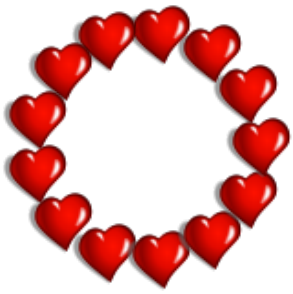

There are _____ cinnamon hearts in the group below.

Count the Cinnamon Hearts (E) Answers

Count each group of cinnamon hearts.

1.

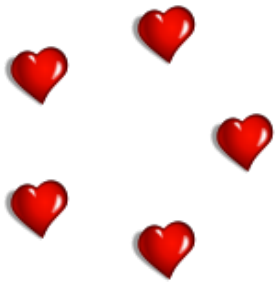

There are __5__ cinnamon hearts in the group below.

2.

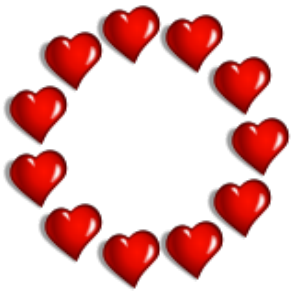

There are __11__ cinnamon hearts in the group below.

3.

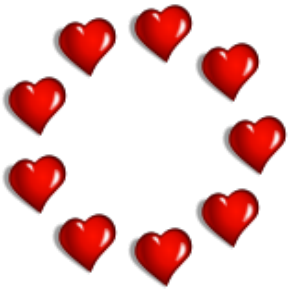

There are __9__ cinnamon hearts in the group below.

4.

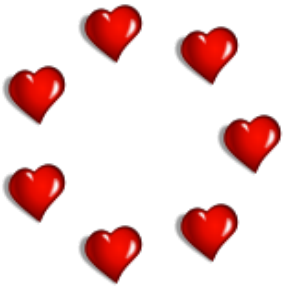

There are __7__ cinnamon hearts in the group below.

5.

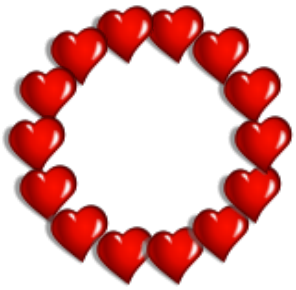

There are __14__ cinnamon hearts in the group below.

6.

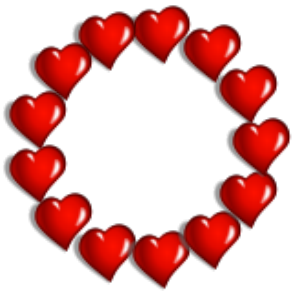

There are __13__ cinnamon hearts in the group below.

Count the Cinnamon Hearts (F)

Count each group of cinnamon hearts.

1.

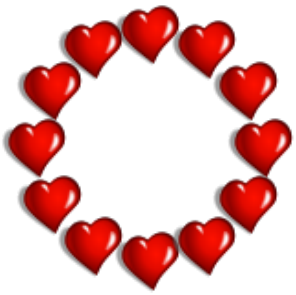

There are _____ cinnamon hearts in the group below.

2.

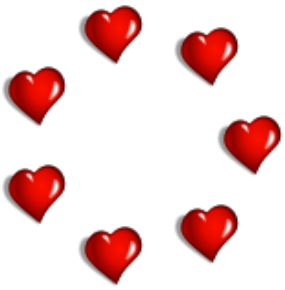

There are _____ cinnamon hearts in the group below.

3.

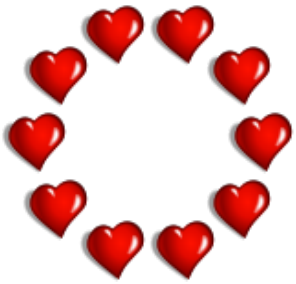

There are _____ cinnamon hearts in the group below.

4.

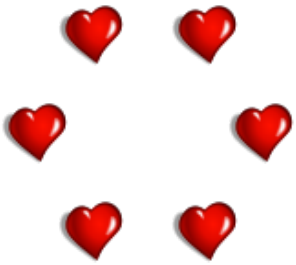

There are _____ cinnamon hearts in the group below.

5.

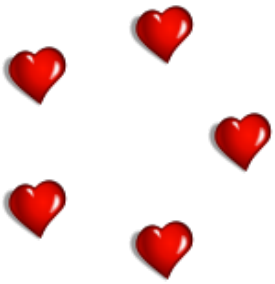

There are _____ cinnamon hearts in the group below.

6.

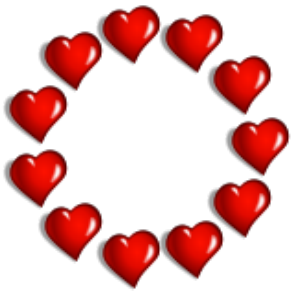

There are _____ cinnamon hearts in the group below.

Count the Cinnamon Hearts (F) Answers

Count each group of cinnamon hearts.

1.

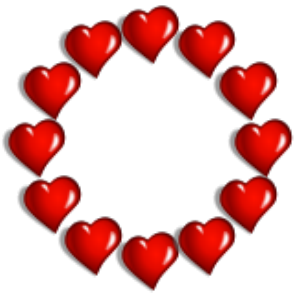

There are __12__ cinnamon hearts in the group below.

2.

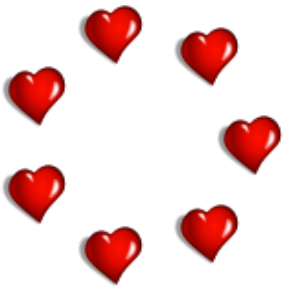

There are __7__ cinnamon hearts in the group below.

3.

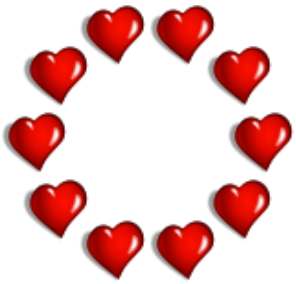

There are __10__ cinnamon hearts in the group below.

4.

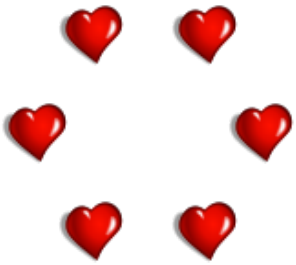

There are __6__ cinnamon hearts in the group below.

5.

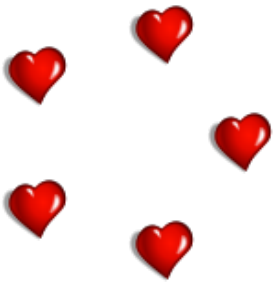

There are __5__ cinnamon hearts in the group below.

6.

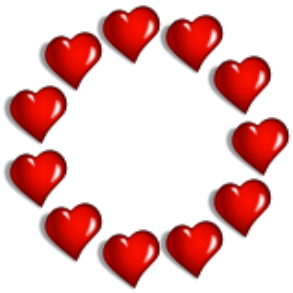

There are __11__ cinnamon hearts in the group below.

Count the Cinnamon Hearts (G)

Count each group of cinnamon hearts.

1.

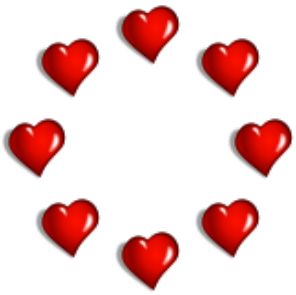

There are _____ cinnamon hearts in the group below.

2.

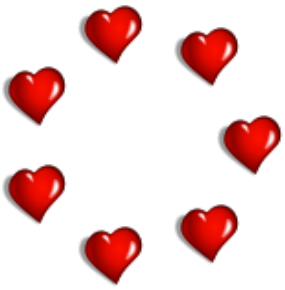

There are _____ cinnamon hearts in the group below.

3.

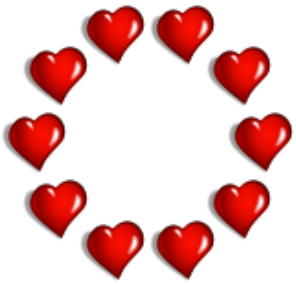

There are _____ cinnamon hearts in the group below.

4.

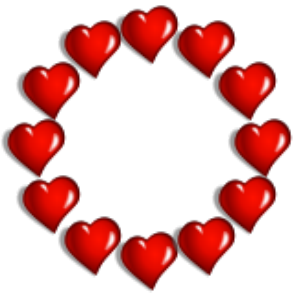

There are _____ cinnamon hearts in the group below.

5.

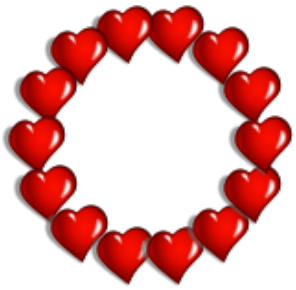

There are _____ cinnamon hearts in the group below.

6.

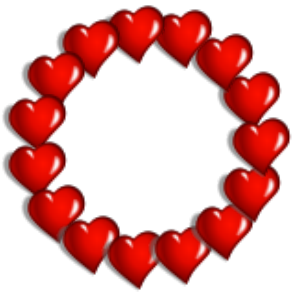

There are _____ cinnamon hearts in the group below.

Count the Cinnamon Hearts (G) Answers

Count each group of cinnamon hearts.

1.

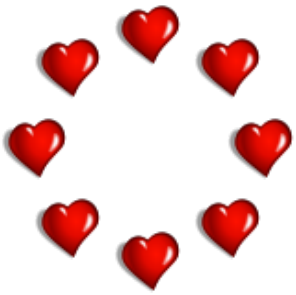

There are __8__ cinnamon hearts in the group below.

2.

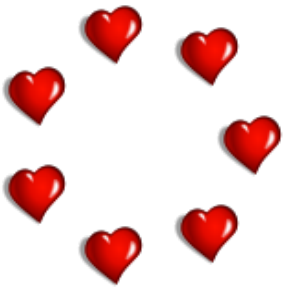

There are __7__ cinnamon hearts in the group below.

3.

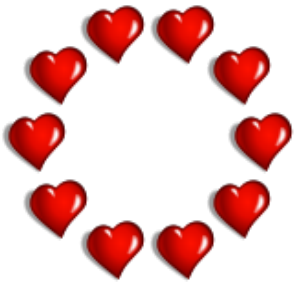

There are __10__ cinnamon hearts in the group below.

4.

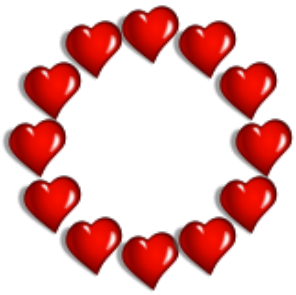

There are __12__ cinnamon hearts in the group below.

5.

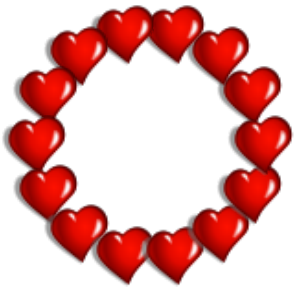

There are __14__ cinnamon hearts in the group below.

6.

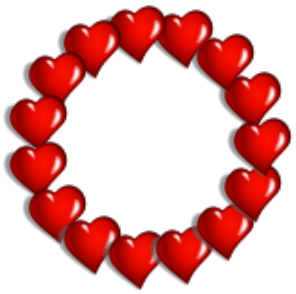

There are __15__ cinnamon hearts in the group below.

Count the Cinnamon Hearts (H)

Count each group of cinnamon hearts.

1.

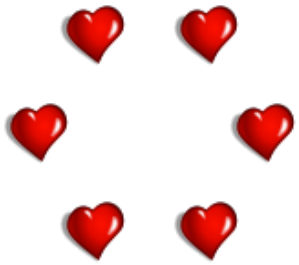

There are _____ cinnamon hearts in the group below.

2.

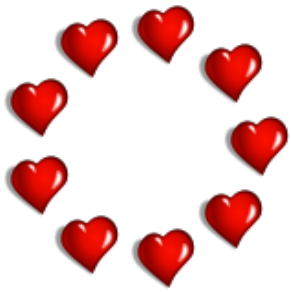

There are _____ cinnamon hearts in the group below.

3.

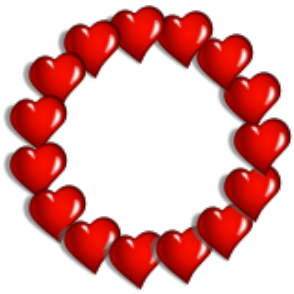

There are _____ cinnamon hearts in the group below.

4.

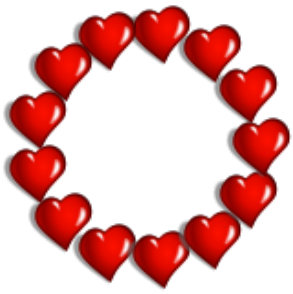

There are _____ cinnamon hearts in the group below.

5.

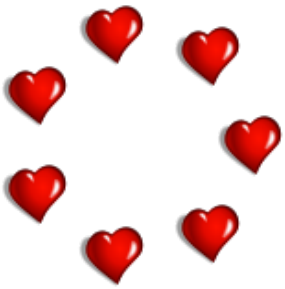

There are _____ cinnamon hearts in the group below.

6.

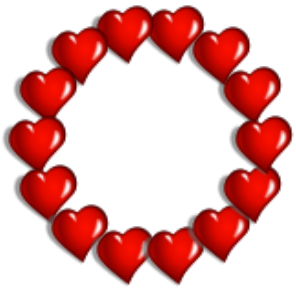

There are _____ cinnamon hearts in the group below.

Count the Cinnamon Hearts (H) Answers

Count each group of cinnamon hearts.

1.

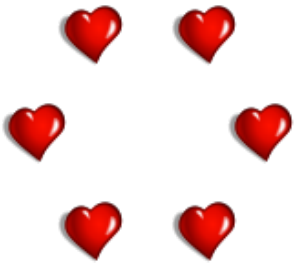

There are 6 cinnamon hearts in the group below.

2.

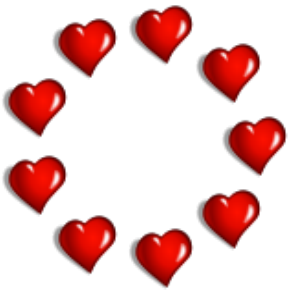

There are 9 cinnamon hearts in the group below.

3.

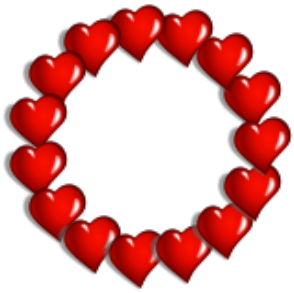

There are 15 cinnamon hearts in the group below.

4.

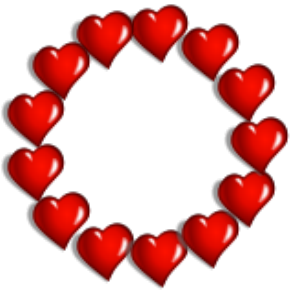

There are 13 cinnamon hearts in the group below.

5.

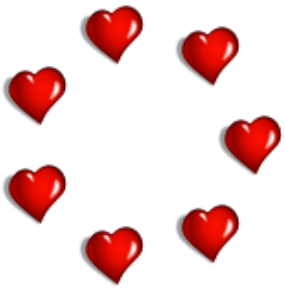

There are 7 cinnamon hearts in the group below.

6.

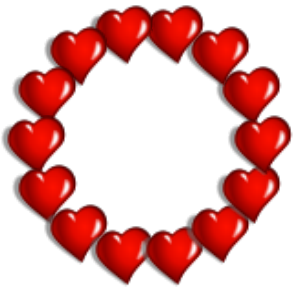

There are 14 cinnamon hearts in the group below.

Count the Cinnamon Hearts (i)

Count each group of cinnamon hearts.

1.

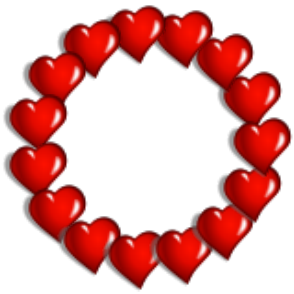

There are _____ cinnamon hearts in the group below.

2.

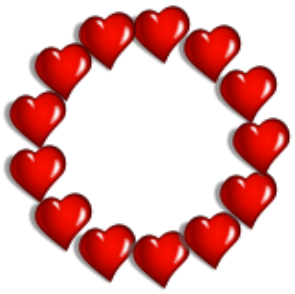

There are _____ cinnamon hearts in the group below.

3.

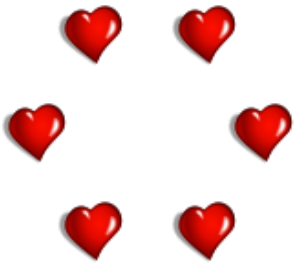

There are _____ cinnamon hearts in the group below.

4.

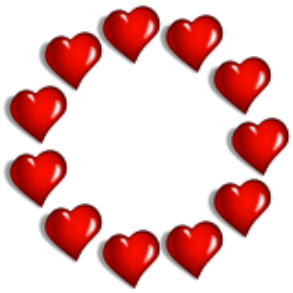

There are _____ cinnamon hearts in the group below.

5.

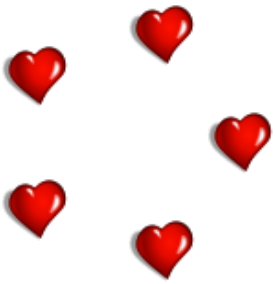

There are _____ cinnamon hearts in the group below.

6.

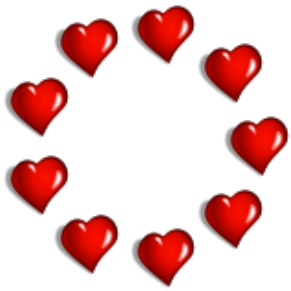

There are _____ cinnamon hearts in the group below.

Count the Cinnamon Hearts (i) Answers

Count each group of cinnamon hearts.

1.

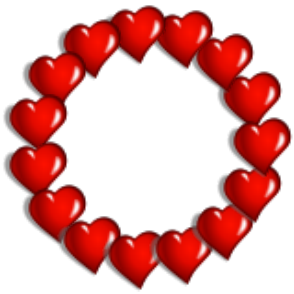

There are 15 cinnamon hearts in the group below.

2.

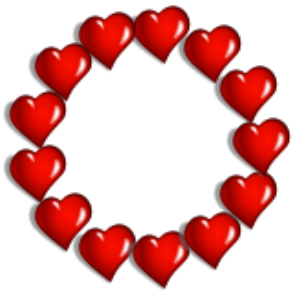

There are 13 cinnamon hearts in the group below.

3.

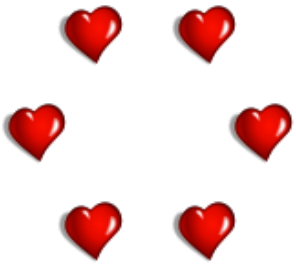

There are 6 cinnamon hearts in the group below.

4.

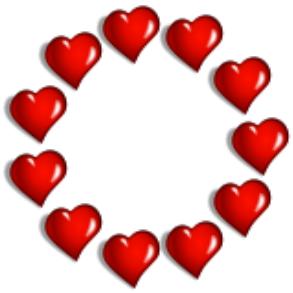

There are 11 cinnamon hearts in the group below.

5.

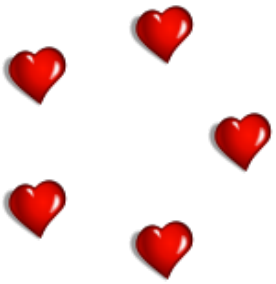

There are 5 cinnamon hearts in the group below.

6.

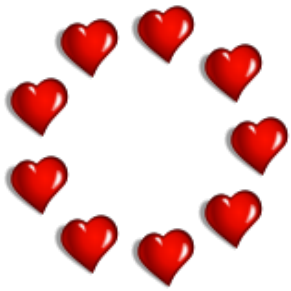

There are 9 cinnamon hearts in the group below.

Count the Cinnamon Hearts (j)

Count each group of cinnamon hearts.

1.

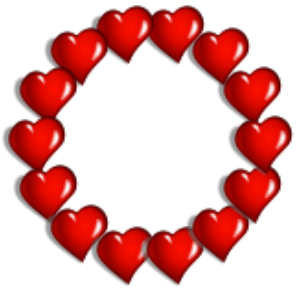

There are _____ cinnamon hearts in the group below.

2.

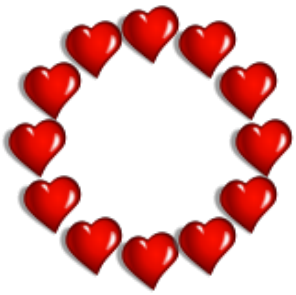

There are _____ cinnamon hearts in the group below.

3.

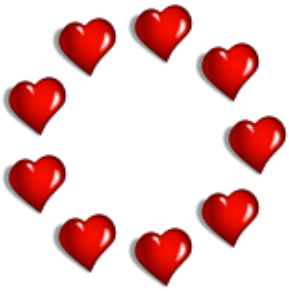

There are _____ cinnamon hearts in the group below.

4.

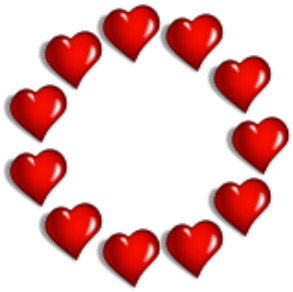

There are _____ cinnamon hearts in the group below.

5.

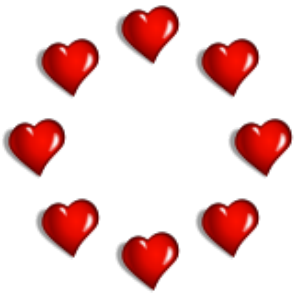

There are _____ cinnamon hearts in the group below.

6.

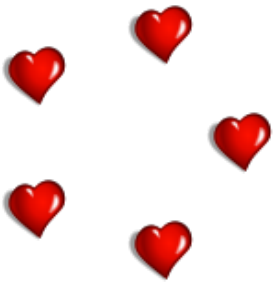

There are _____ cinnamon hearts in the group below.

Count the Cinnamon Hearts (j) Answers

Count each group of cinnamon hearts.

1.

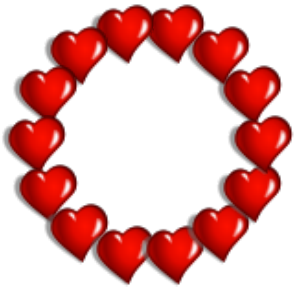

There are __14__ cinnamon hearts in the group below.

2.

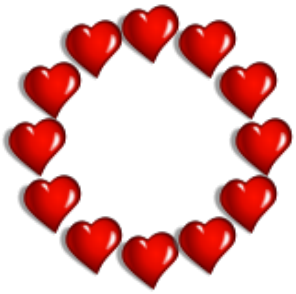

There are __12__ cinnamon hearts in the group below.

3.

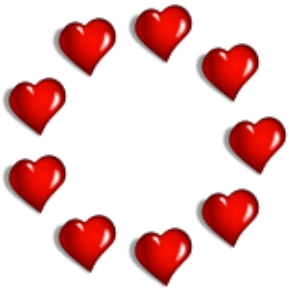

There are __9__ cinnamon hearts in the group below.

4.

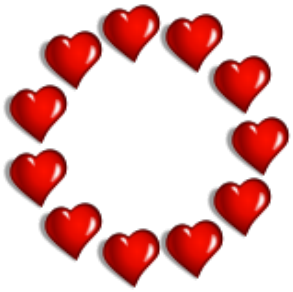

There are __11__ cinnamon hearts in the group below.

5.

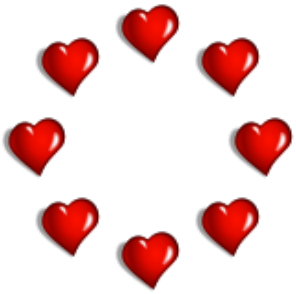

There are __8__ cinnamon hearts in the group below.

6.

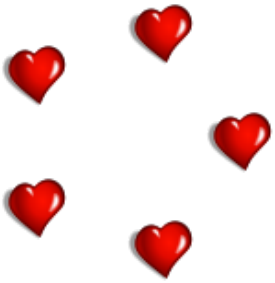

There are __5__ cinnamon hearts in the group below.