Count the Cinnamon Hearts (A)

Count each group of cinnamon hearts.

1.

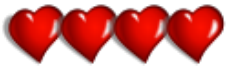

There are _____ cinnamon hearts in the group below.

2.

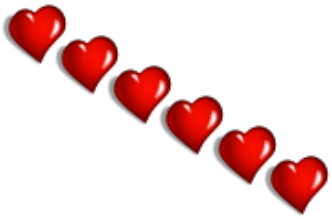

There are _____ cinnamon hearts in the group below.

3.

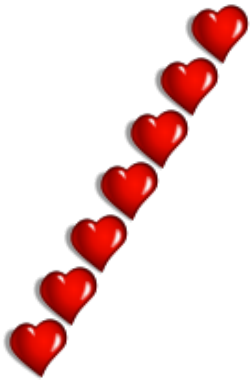

There are _____ cinnamon hearts in the group below.

4.

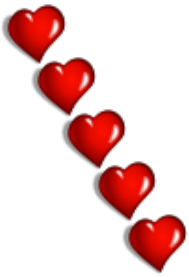

There are _____ cinnamon hearts in the group below.

5.

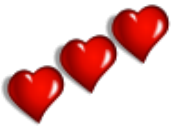

There are _____ cinnamon hearts in the group below.

6.

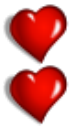

There are _____ cinnamon hearts in the group below.

Count the Cinnamon Hearts (A) Answers

Count each group of cinnamon hearts.

1.

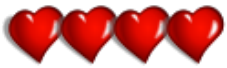

There are __4__ cinnamon hearts in the group below.

2.

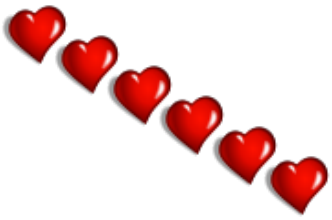

There are __6__ cinnamon hearts in the group below.

3.

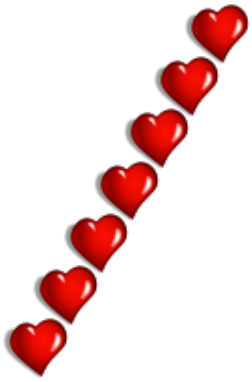

There are __7__ cinnamon hearts in the group below.

4.

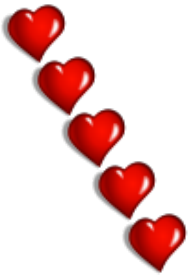

There are __5__ cinnamon hearts in the group below.

5.

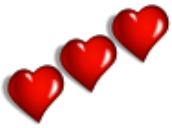

There are __3__ cinnamon hearts in the group below.

6.

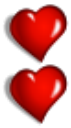

There are __2__ cinnamon hearts in the group below.

Count the Cinnamon Hearts (B)

Count each group of cinnamon hearts.

1.

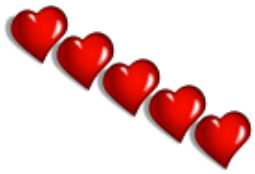

There are _____ cinnamon hearts in the group below.

2.

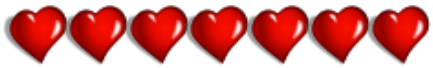

There are _____ cinnamon hearts in the group below.

3.

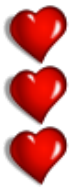

There are _____ cinnamon hearts in the group below.

4.

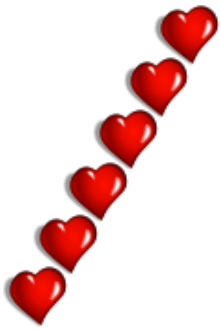

There are _____ cinnamon hearts in the group below.

5.

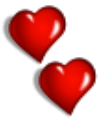

There are _____ cinnamon hearts in the group below.

6.

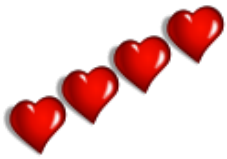

There are _____ cinnamon hearts in the group below.

Count the Cinnamon Hearts (B) Answers

Count each group of cinnamon hearts.

1.

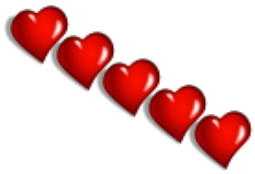

There are __5__ cinnamon hearts in the group below.

2.

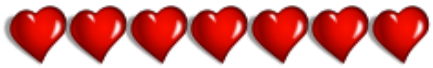

There are __7__ cinnamon hearts in the group below.

3.

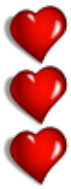

There are __3__ cinnamon hearts in the group below.

4.

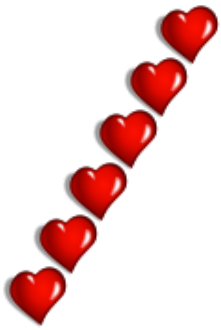

There are __6__ cinnamon hearts in the group below.

5.

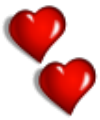

There are __2__ cinnamon hearts in the group below.

6.

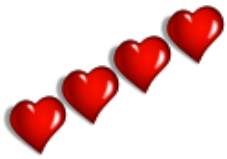

There are __4__ cinnamon hearts in the group below.

Count the Cinnamon Hearts (C)

Count each group of cinnamon hearts.

1.

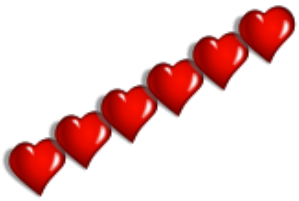

There are _____ cinnamon hearts in the group below.

2.

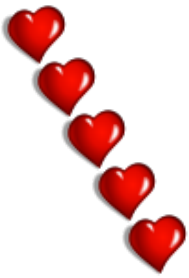

There are _____ cinnamon hearts in the group below.

3.

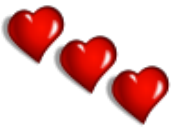

There are _____ cinnamon hearts in the group below.

4.

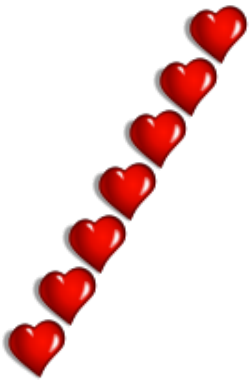

There are _____ cinnamon hearts in the group below.

5.

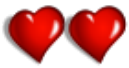

There are _____ cinnamon hearts in the group below.

6.

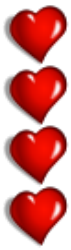

There are _____ cinnamon hearts in the group below.

Count the Cinnamon Hearts (C) Answers

Count each group of cinnamon hearts.

1.

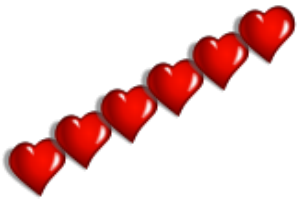

There are __6__ cinnamon hearts in the group below.

2.

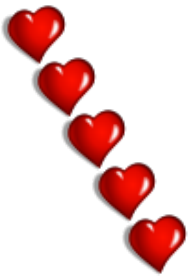

There are __5__ cinnamon hearts in the group below.

3.

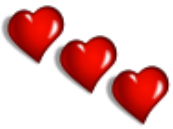

There are __3__ cinnamon hearts in the group below.

4.

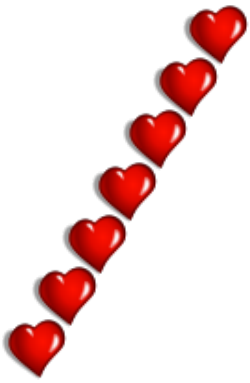

There are __7__ cinnamon hearts in the group below.

5.

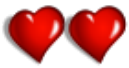

There are __2__ cinnamon hearts in the group below.

6.

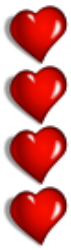

There are __4__ cinnamon hearts in the group below.

Count the Cinnamon Hearts (D)

Count each group of cinnamon hearts.

1.

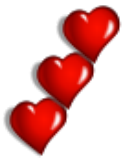

There are _____ cinnamon hearts in the group below.

2.

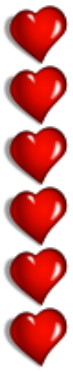

There are _____ cinnamon hearts in the group below.

3.

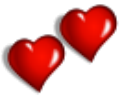

There are _____ cinnamon hearts in the group below.

4.

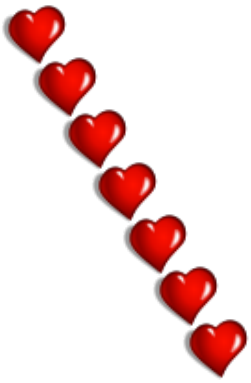

There are _____ cinnamon hearts in the group below.

5.

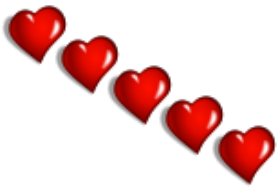

There are _____ cinnamon hearts in the group below.

6.

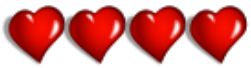

There are _____ cinnamon hearts in the group below.

Count the Cinnamon Hearts (D) Answers

Count each group of cinnamon hearts.

1.

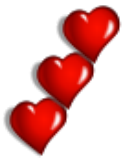

There are __3__ cinnamon hearts in the group below.

2.

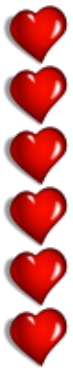

There are __6__ cinnamon hearts in the group below.

3.

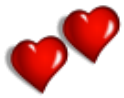

There are __2__ cinnamon hearts in the group below.

4.

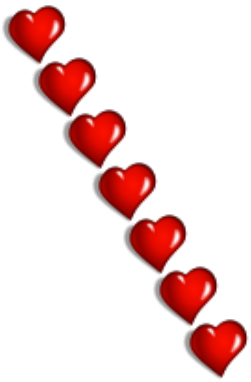

There are __7__ cinnamon hearts in the group below.

5.

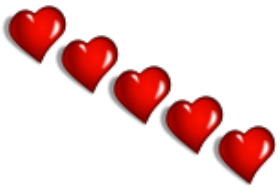

There are __5__ cinnamon hearts in the group below.

6.

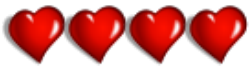

There are __4__ cinnamon hearts in the group below.

Count the Cinnamon Hearts (E)

Count each group of cinnamon hearts.

1.

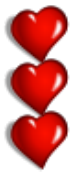

There are _____ cinnamon hearts in the group below.

2.

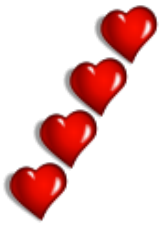

There are _____ cinnamon hearts in the group below.

3.

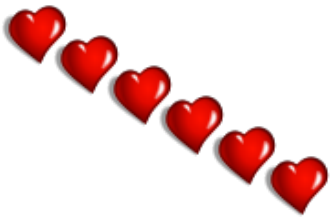

There are _____ cinnamon hearts in the group below.

4.

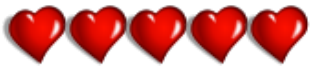

There are _____ cinnamon hearts in the group below.

5.

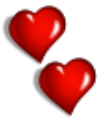

There are _____ cinnamon hearts in the group below.

6.

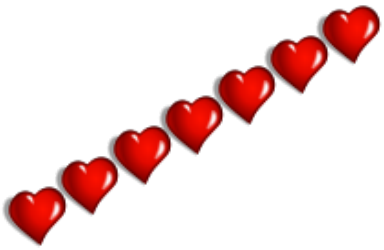

There are _____ cinnamon hearts in the group below.

Count the Cinnamon Hearts (E) Answers

Count each group of cinnamon hearts.

1.

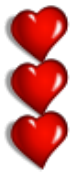

There are __3__ cinnamon hearts in the group below.

2.

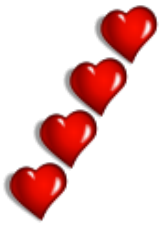

There are __4__ cinnamon hearts in the group below.

3.

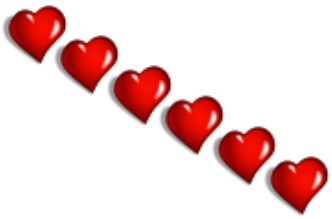

There are __6__ cinnamon hearts in the group below.

4.

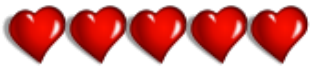

There are __5__ cinnamon hearts in the group below.

5.

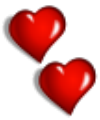

There are __2__ cinnamon hearts in the group below.

6.

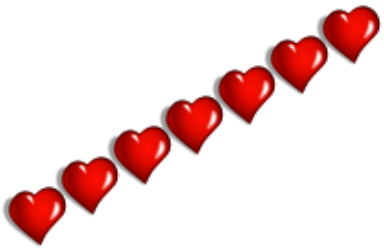

There are __7__ cinnamon hearts in the group below.

Count the Cinnamon Hearts (F)

Count each group of cinnamon hearts.

1.

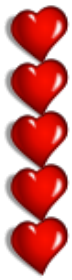

There are _____ cinnamon hearts in the group below.

2.

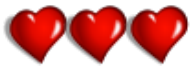

There are _____ cinnamon hearts in the group below.

3.

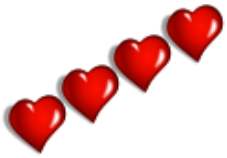

There are _____ cinnamon hearts in the group below.

4.

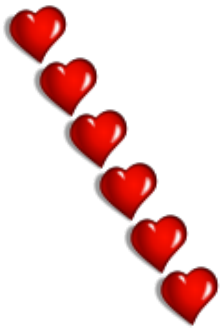

There are _____ cinnamon hearts in the group below.

5.

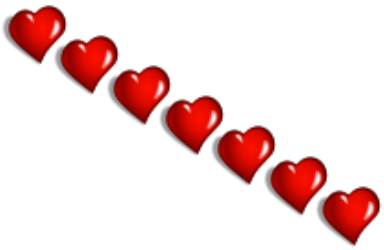

There are _____ cinnamon hearts in the group below.

6.

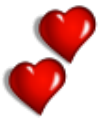

There are _____ cinnamon hearts in the group below.

Count the Cinnamon Hearts (F) Answers

Count each group of cinnamon hearts.

1.

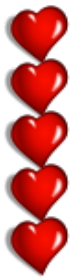

There are __5__ cinnamon hearts in the group below.

2.

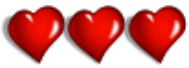

There are __3__ cinnamon hearts in the group below.

3.

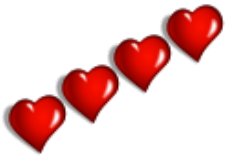

There are __4__ cinnamon hearts in the group below.

4.

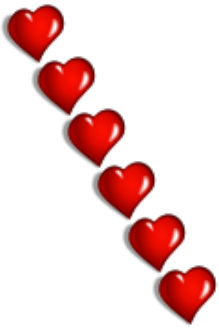

There are __6__ cinnamon hearts in the group below.

5.

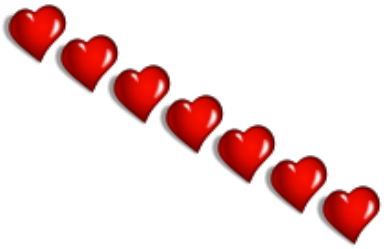

There are __7__ cinnamon hearts in the group below.

6.

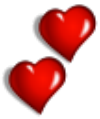

There are __2__ cinnamon hearts in the group below.

Count the Cinnamon Hearts (G)

Count each group of cinnamon hearts.

1.

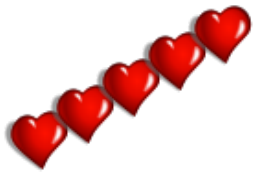

There are _____ cinnamon hearts in the group below.

2.

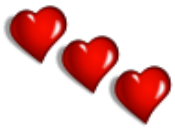

There are _____ cinnamon hearts in the group below.

3.

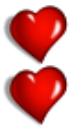

There are _____ cinnamon hearts in the group below.

4.

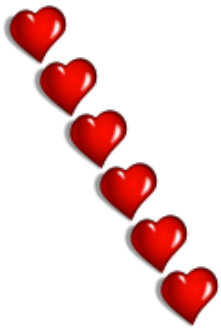

There are _____ cinnamon hearts in the group below.

5.

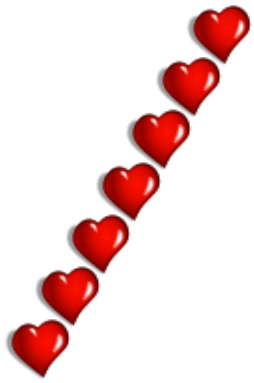

There are _____ cinnamon hearts in the group below.

6.

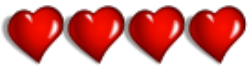

There are _____ cinnamon hearts in the group below.

Count the Cinnamon Hearts (G) Answers

Count each group of cinnamon hearts.

1.

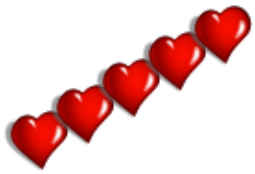

There are __5__ cinnamon hearts in the group below.

2.

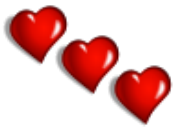

There are __3__ cinnamon hearts in the group below.

3.

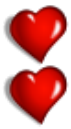

There are __2__ cinnamon hearts in the group below.

4.

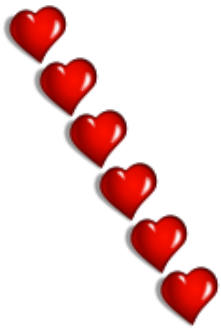

There are __6__ cinnamon hearts in the group below.

5.

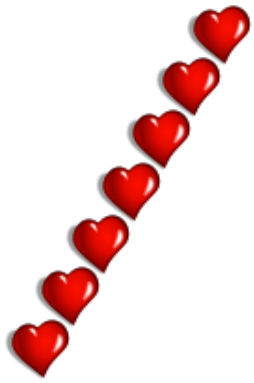

There are __7__ cinnamon hearts in the group below.

6.

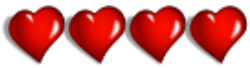

There are __4__ cinnamon hearts in the group below.

Count the Cinnamon Hearts (H)

Count each group of cinnamon hearts.

1.

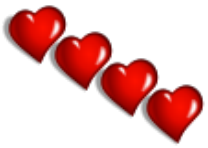

There are _____ cinnamon hearts in the group below.

2.

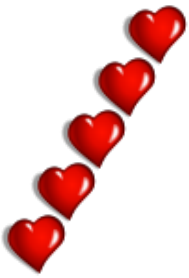

There are _____ cinnamon hearts in the group below.

3.

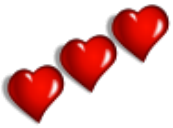

There are _____ cinnamon hearts in the group below.

4.

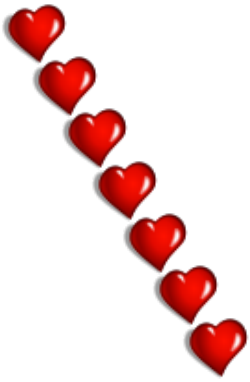

There are _____ cinnamon hearts in the group below.

5.

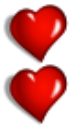

There are _____ cinnamon hearts in the group below.

6.

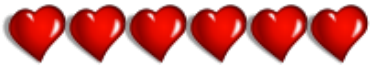

There are _____ cinnamon hearts in the group below.

Count the Cinnamon Hearts (H) Answers

Count each group of cinnamon hearts.

1.

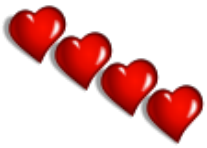

There are __4__ cinnamon hearts in the group below.

2.

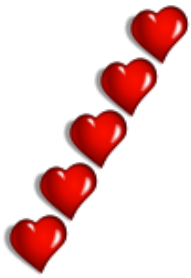

There are __5__ cinnamon hearts in the group below.

3.

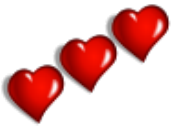

There are __3__ cinnamon hearts in the group below.

4.

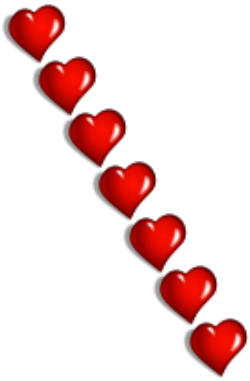

There are __7__ cinnamon hearts in the group below.

5.

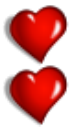

There are __2__ cinnamon hearts in the group below.

6.

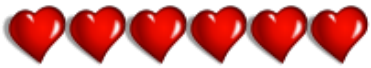

There are __6__ cinnamon hearts in the group below.

Count the Cinnamon Hearts (i)

Count each group of cinnamon hearts.

1.

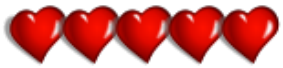

There are _____ cinnamon hearts in the group below.

2.

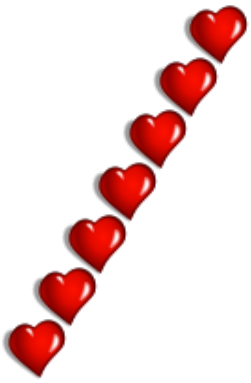

There are _____ cinnamon hearts in the group below.

3.

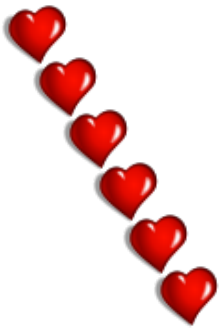

There are _____ cinnamon hearts in the group below.

4.

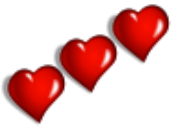

There are _____ cinnamon hearts in the group below.

5.

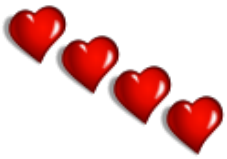

There are _____ cinnamon hearts in the group below.

6.

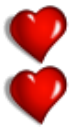

There are _____ cinnamon hearts in the group below.

Count the Cinnamon Hearts (i) Answers

Count each group of cinnamon hearts.

1.

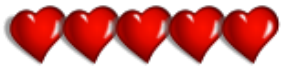

There are __5__ cinnamon hearts in the group below.

2.

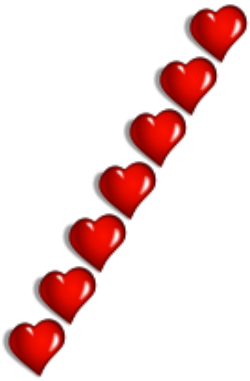

There are __7__ cinnamon hearts in the group below.

3.

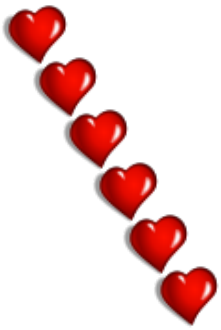

There are __6__ cinnamon hearts in the group below.

4.

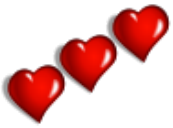

There are __3__ cinnamon hearts in the group below.

5.

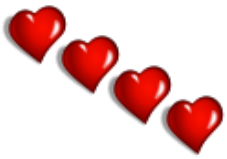

There are __4__ cinnamon hearts in the group below.

6.

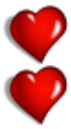

There are __2__ cinnamon hearts in the group below.

Count the Cinnamon Hearts (j)

Count each group of cinnamon hearts.

1.

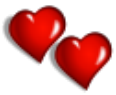

There are _____ cinnamon hearts in the group below.

2.

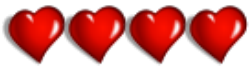

There are _____ cinnamon hearts in the group below.

3.

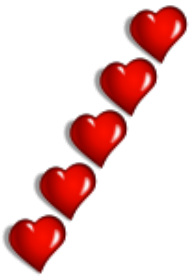

There are _____ cinnamon hearts in the group below.

4.

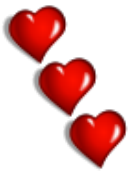

There are _____ cinnamon hearts in the group below.

5.

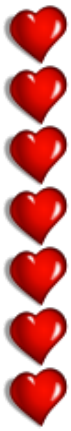

There are _____ cinnamon hearts in the group below.

6.

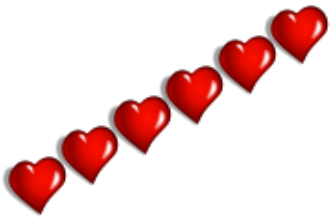

There are _____ cinnamon hearts in the group below.

Count the Cinnamon Hearts (j) Answers

Count each group of cinnamon hearts.

1.

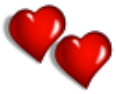

There are __2__ cinnamon hearts in the group below.

2.

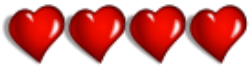

There are __4__ cinnamon hearts in the group below.

3.

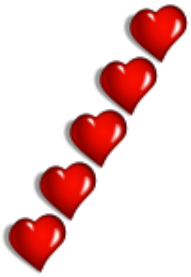

There are __5__ cinnamon hearts in the group below.

4.

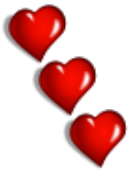

There are __3__ cinnamon hearts in the group below.

5.

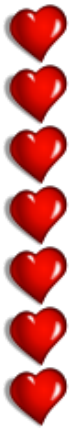

There are __7__ cinnamon hearts in the group below.

6.

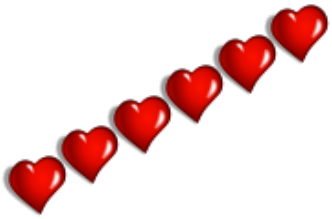

There are __6__ cinnamon hearts in the group below.