Counting Candy Hearts (A)

Name: _____ Date: _____

Count how many candy hearts there are in each group.

1.

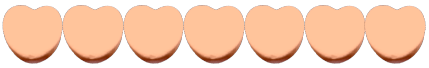

There are _____ orange hearts in the group below.

2.

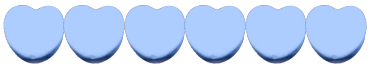

There are _____ blue hearts in the group below.

3.

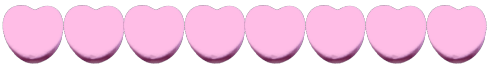

There are _____ pink hearts in the group below.

4.

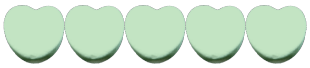

There are _____ green hearts in the group below.

Counting Candy Hearts (A) Answers

Name: _____ Date: _____

Count how many candy hearts there are in each group.

1.

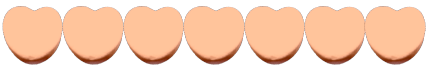

There are __7__ orange hearts in the group below.

2.

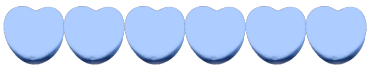

There are __6__ blue hearts in the group below.

3.

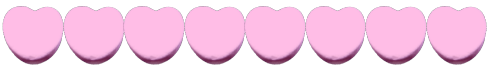

There are __8__ pink hearts in the group below.

4.

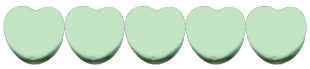

There are __5__ green hearts in the group below.

Counting Candy Hearts (B)

Name: _____ Date: _____

Count how many candy hearts there are in each group.

1.

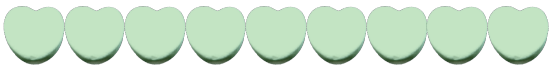

There are _____ green hearts in the group below.

2.

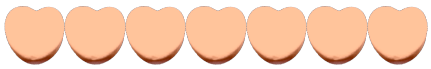

There are _____ orange hearts in the group below.

3.

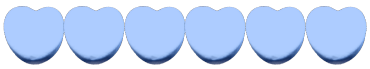

There are _____ blue hearts in the group below.

4.

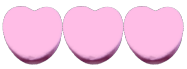

There are _____ pink hearts in the group below.

Counting Candy Hearts (B) Answers

Name: _____ Date: _____

Count how many candy hearts there are in each group.

1.

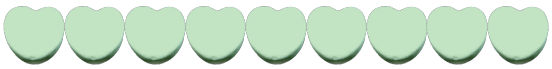

There are __9__ green hearts in the group below.

2.

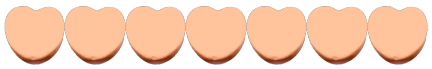

There are __7__ orange hearts in the group below.

3.

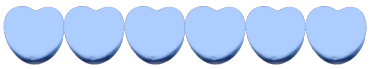

There are __6__ blue hearts in the group below.

4.

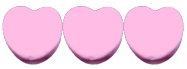

There are __3__ pink hearts in the group below.

Counting Candy Hearts (C)

Name: _____ Date: _____

Count how many candy hearts there are in each group.

1.

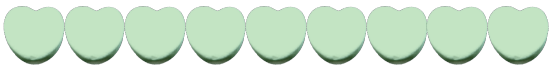

There are _____ green hearts in the group below.

2.

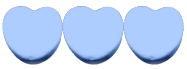

There are _____ blue hearts in the group below.

3.

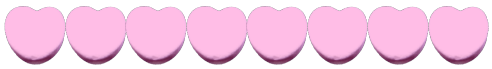

There are _____ pink hearts in the group below.

4.

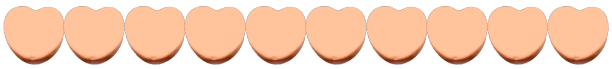

There are _____ orange hearts in the group below.

Counting Candy Hearts (C) Answers

Name: _____ Date: _____

Count how many candy hearts there are in each group.

1.

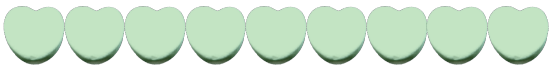

There are __9__ green hearts in the group below.

2.

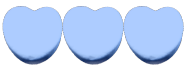

There are __3__ blue hearts in the group below.

3.

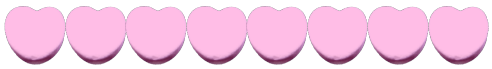

There are __8__ pink hearts in the group below.

4.

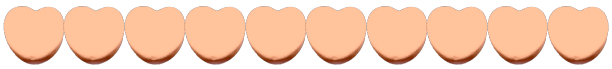

There are __10__ orange hearts in the group below.

Counting Candy Hearts (D)

Name: _____ Date: _____

Count how many candy hearts there are in each group.

1.

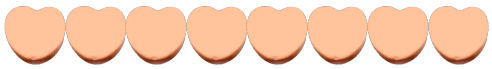

There are _____ orange hearts in the group below.

2.

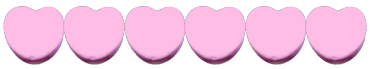

There are _____ pink hearts in the group below.

3.

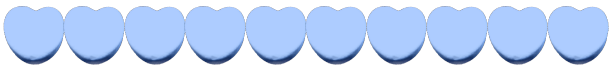

There are _____ blue hearts in the group below.

4.

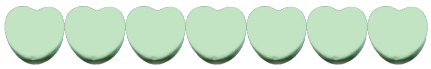

There are _____ green hearts in the group below.

Counting Candy Hearts (D) Answers

Name: _____ Date: _____

Count how many candy hearts there are in each group.

1.

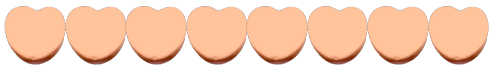

There are __8__ orange hearts in the group below.

2.

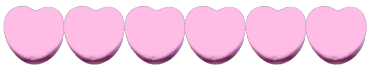

There are __6__ pink hearts in the group below.

3.

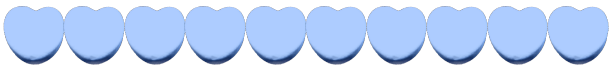

There are __10__ blue hearts in the group below.

4.

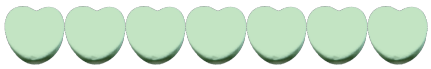

There are __7__ green hearts in the group below.

Counting Candy Hearts (E)

Name: _____ Date: _____

Count how many candy hearts there are in each group.

1.

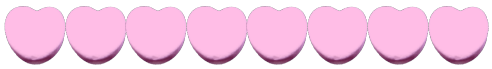

There are _____ pink hearts in the group below.

2.

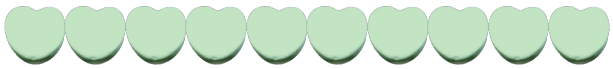

There are _____ green hearts in the group below.

3.

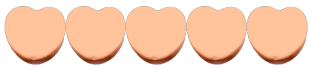

There are _____ orange hearts in the group below.

4.

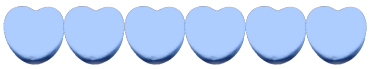

There are _____ blue hearts in the group below.

Counting Candy Hearts (E) Answers

Name: _____ Date: _____

Count how many candy hearts there are in each group.

1.

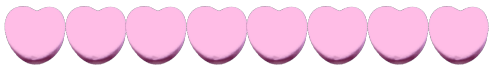

There are __8__ pink hearts in the group below.

2.

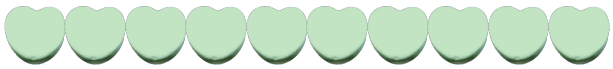

There are __10__ green hearts in the group below.

3.

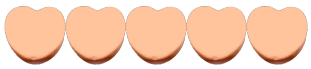

There are __5__ orange hearts in the group below.

4.

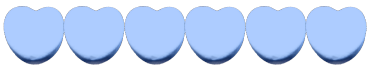

There are __6__ blue hearts in the group below.

Counting Candy Hearts (F)

Name: _____ Date: _____

Count how many candy hearts there are in each group.

1.

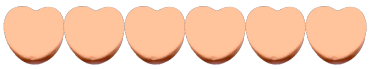

There are _____ orange hearts in the group below.

2.

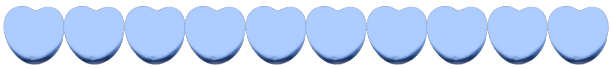

There are _____ blue hearts in the group below.

3.

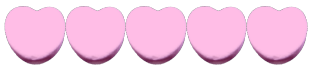

There are _____ pink hearts in the group below.

4.

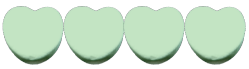

There are _____ green hearts in the group below.

Counting Candy Hearts (F) Answers

Name: _____ Date: _____

Count how many candy hearts there are in each group.

1.

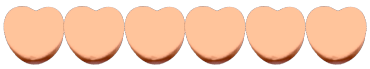

There are __6__ orange hearts in the group below.

2.

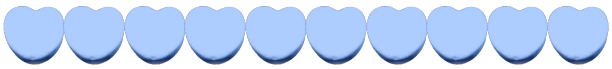

There are __10__ blue hearts in the group below.

3.

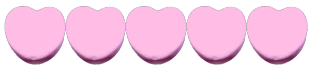

There are __5__ pink hearts in the group below.

4.

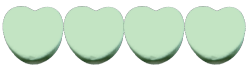

There are __4__ green hearts in the group below.

Counting Candy Hearts (G)

Name: _____ Date: _____

Count how many candy hearts there are in each group.

1.

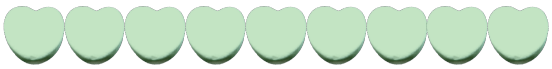

There are _____ green hearts in the group below.

2.

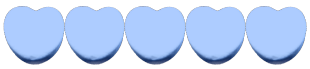

There are _____ blue hearts in the group below.

3.

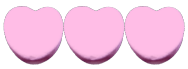

There are _____ pink hearts in the group below.

4.

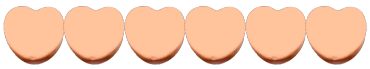

There are _____ orange hearts in the group below.

Counting Candy Hearts (G) Answers

Name: _____ Date: _____

Count how many candy hearts there are in each group.

1.

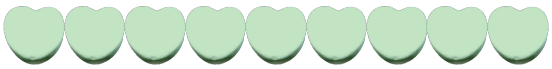

There are __9__ green hearts in the group below.

2.

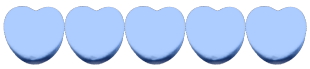

There are __5__ blue hearts in the group below.

3.

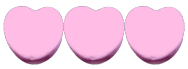

There are __3__ pink hearts in the group below.

4.

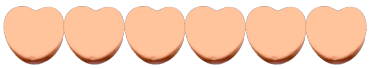

There are __6__ orange hearts in the group below.

Counting Candy Hearts (H)

Name: _____ Date: _____

Count how many candy hearts there are in each group.

1.

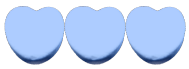

There are _____ blue hearts in the group below.

2.

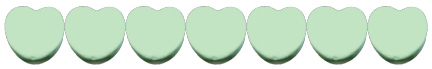

There are _____ green hearts in the group below.

3.

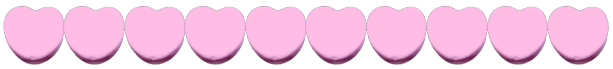

There are _____ pink hearts in the group below.

4.

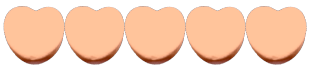

There are _____ orange hearts in the group below.

Counting Candy Hearts (H) Answers

Name: _____ Date: _____

Count how many candy hearts there are in each group.

1.

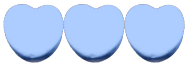

There are __3__ blue hearts in the group below.

2.

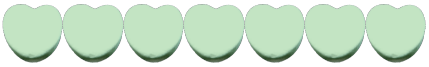

There are __7__ green hearts in the group below.

3.

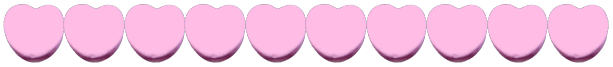

There are __10__ pink hearts in the group below.

4.

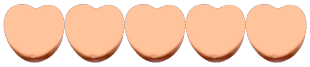

There are __5__ orange hearts in the group below.

Counting Candy Hearts (I)

Name: _____ Date: _____

Count how many candy hearts there are in each group.

1.

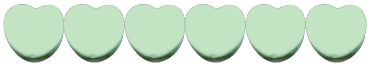

There are _____ green hearts in the group below.

2.

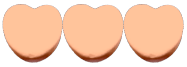

There are _____ orange hearts in the group below.

3.

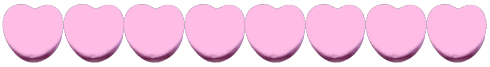

There are _____ pink hearts in the group below.

4.

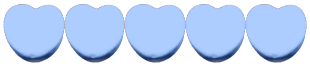

There are _____ blue hearts in the group below.

Counting Candy Hearts (I) Answers

Name: _____ Date: _____

Count how many candy hearts there are in each group.

1.

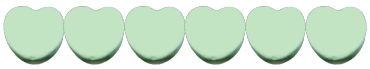

There are __6__ green hearts in the group below.

2.

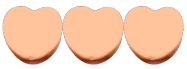

There are __3__ orange hearts in the group below.

3.

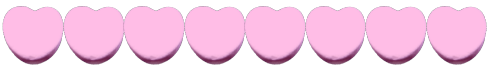

There are __8__ pink hearts in the group below.

4.

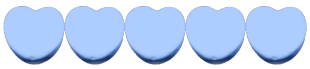

There are __5__ blue hearts in the group below.

Counting Candy Hearts (I)

Name: _____ Date: _____

Count how many candy hearts there are in each group.

1.

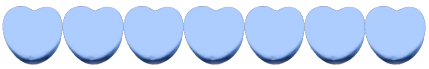

There are _____ blue hearts in the group below.

2.

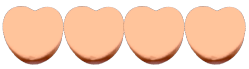

There are _____ orange hearts in the group below.

3.

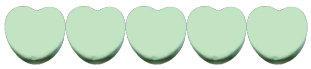

There are _____ green hearts in the group below.

4.

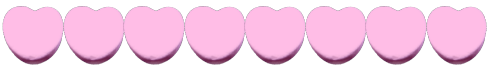

There are _____ pink hearts in the group below.

Counting Candy Hearts (I) Answers

Name: _____ Date: _____

Count how many candy hearts there are in each group.

1.

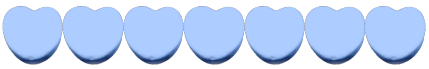

There are __7__ blue hearts in the group below.

2.

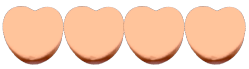

There are __4__ orange hearts in the group below.

3.

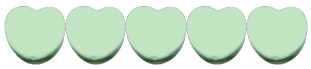

There are __5__ green hearts in the group below.

4.

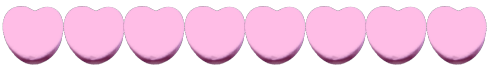

There are __8__ pink hearts in the group below.