Counting Candy Hearts (E)

Name: _____ Date: _____

Count how many candy hearts there are in each group.

1.

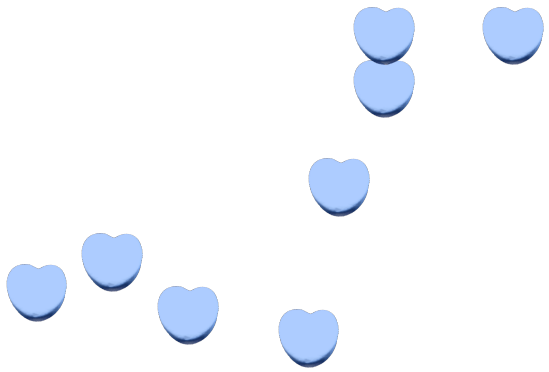

There are _____ blue hearts in the group below.

2.

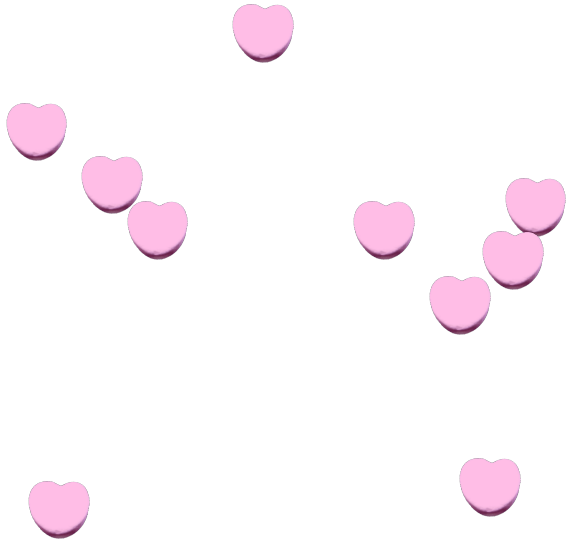

There are _____ pink hearts in the group below.

3.

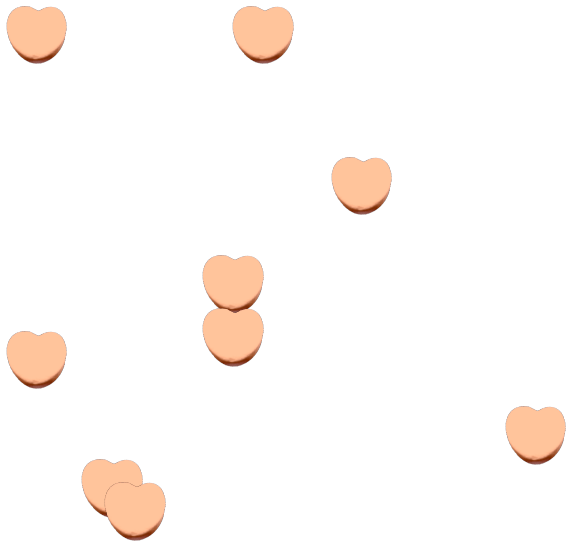

There are _____ orange hearts in the group below.

4.

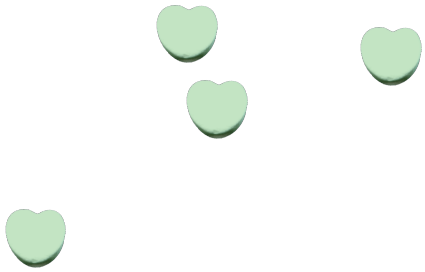

There are _____ green hearts in the group below.

Counting Candy Hearts (E) Answers

Name: _____ Date: _____

Count how many candy hearts there are in each group.

1.

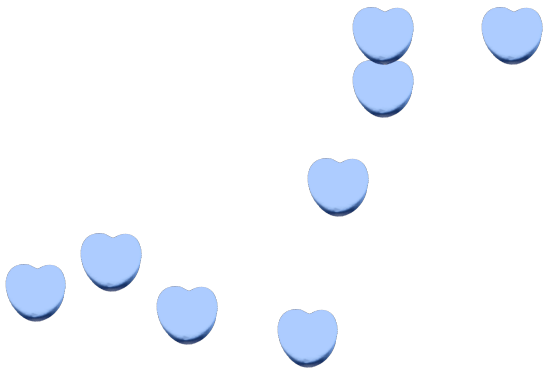

There are __8__ blue hearts in the group below.

2.

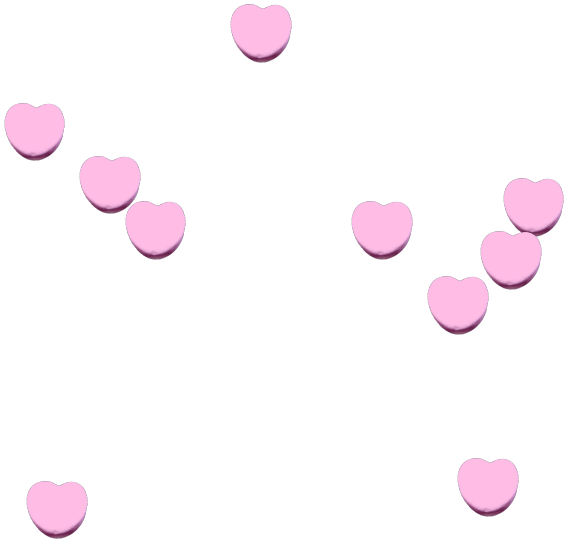

There are __10__ pink hearts in the group below.

3.

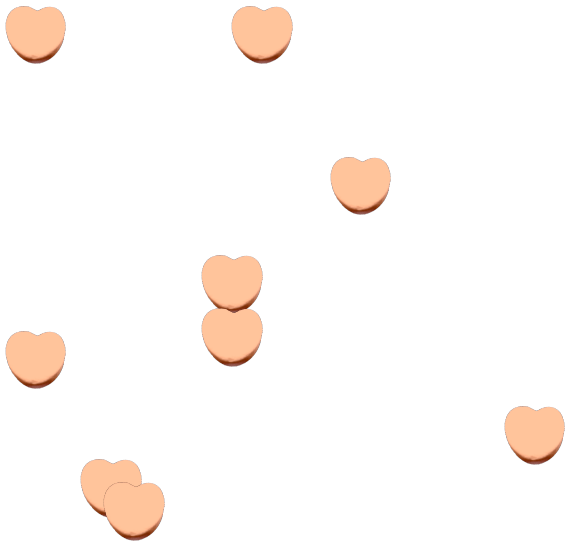

There are __9__ orange hearts in the group below.

4.

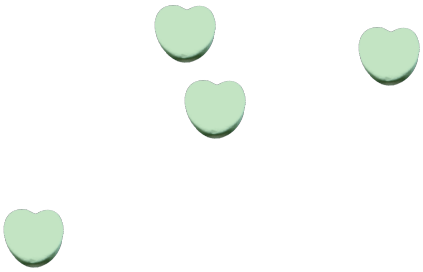

There are __4__ green hearts in the group below.