Counting Candy Hearts (A)

Name: _____ Date: _____

Count how many candy hearts there are in each group.

1.

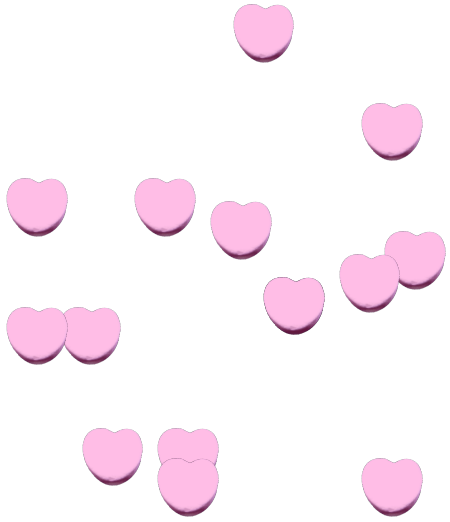

There are _____ pink hearts in the group below.

2.

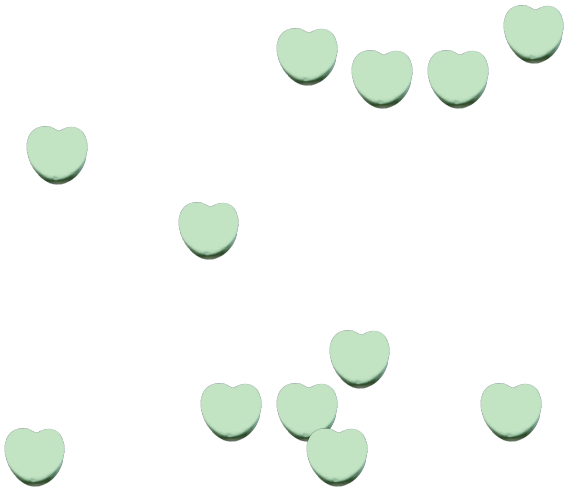

There are _____ green hearts in the group below.

3.

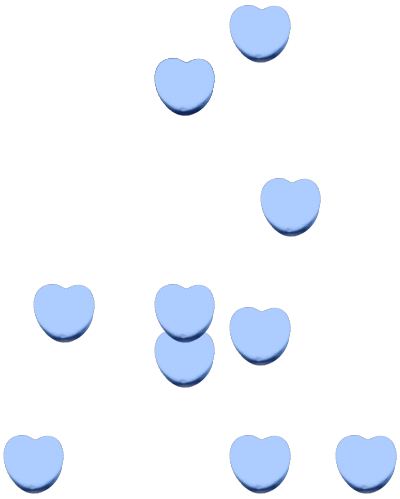

There are _____ blue hearts in the group below.

4.

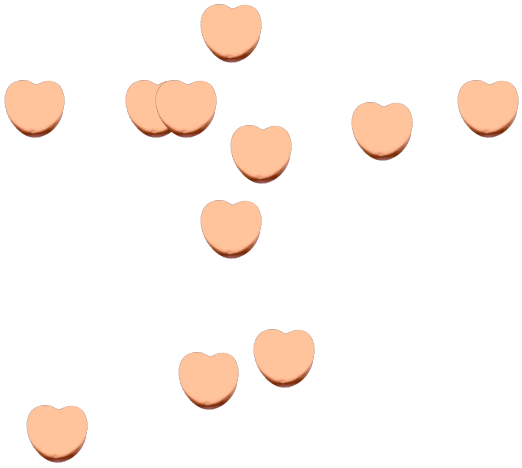

There are _____ orange hearts in the group below.

Counting Candy Hearts (A) Answers

Name: _____ Date: _____

Count how many candy hearts there are in each group.

1.

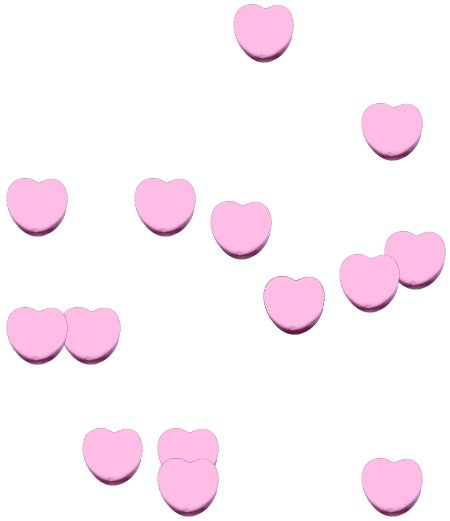

There are __14__ pink hearts in the group below.

2.

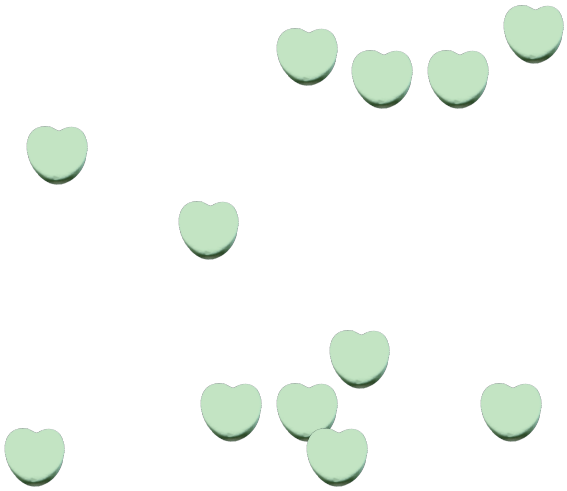

There are __12__ green hearts in the group below.

3.

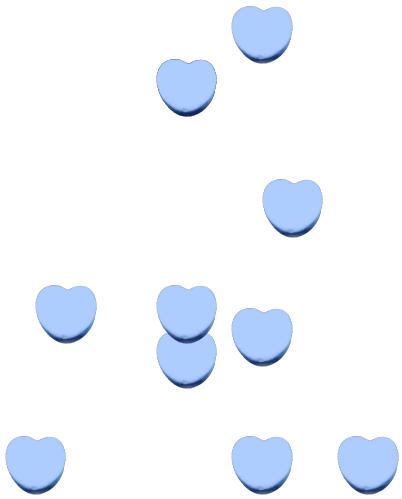

There are __11__ blue hearts in the group below.

4.

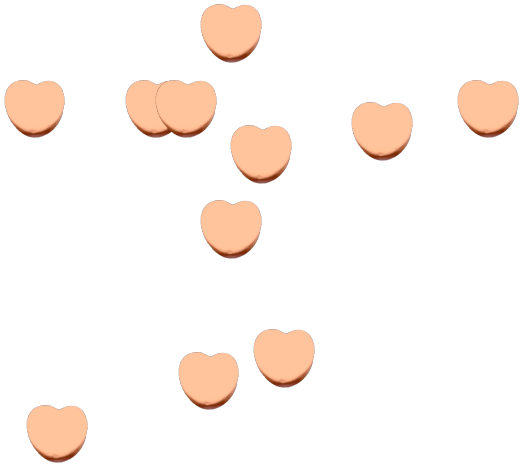

There are __11__ orange hearts in the group below.

Counting Candy Hearts (B)

Name: _____ Date: _____

Count how many candy hearts there are in each group.

1.

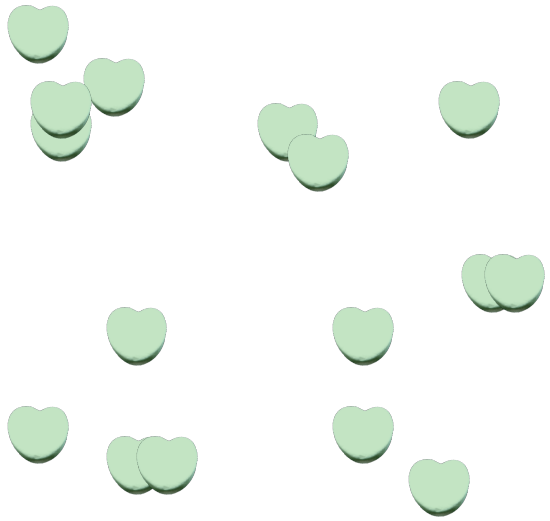

There are _____ green hearts in the group below.

2.

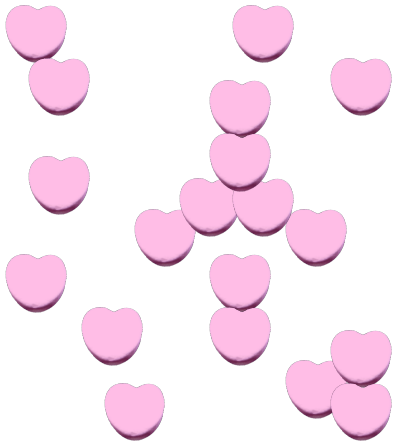

There are _____ pink hearts in the group below.

3.

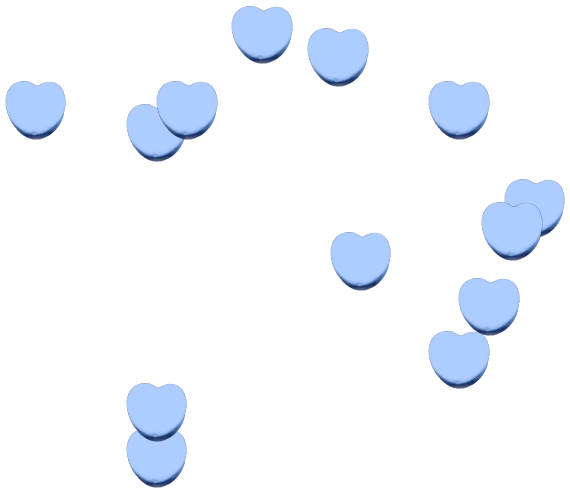

There are _____ blue hearts in the group below.

4.

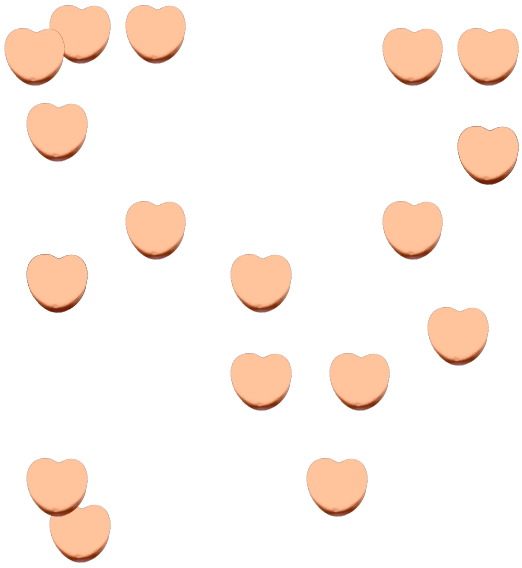

There are _____ orange hearts in the group below.

Counting Candy Hearts (B) Answers

Name: _____ Date: _____

Count how many candy hearts there are in each group.

1.

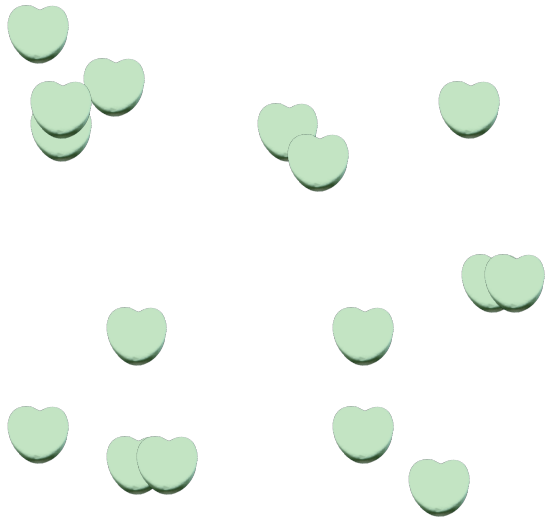

There are __16__ green hearts in the group below.

2.

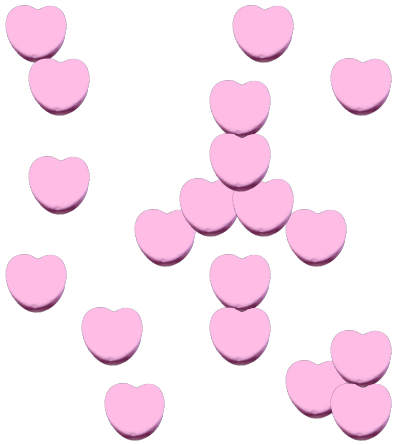

There are __19__ pink hearts in the group below.

3.

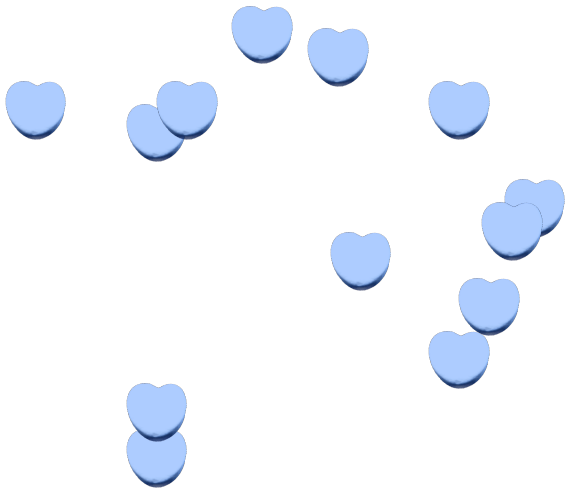

There are __13__ blue hearts in the group below.

4.

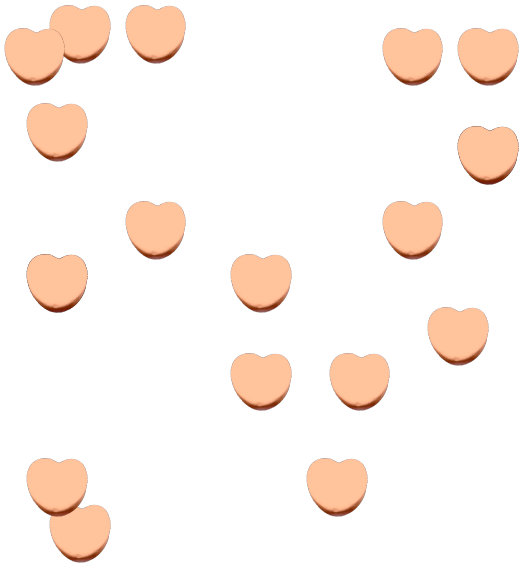

There are __17__ orange hearts in the group below.

Counting Candy Hearts (C)

Name: _____ Date: _____

Count how many candy hearts there are in each group.

1.

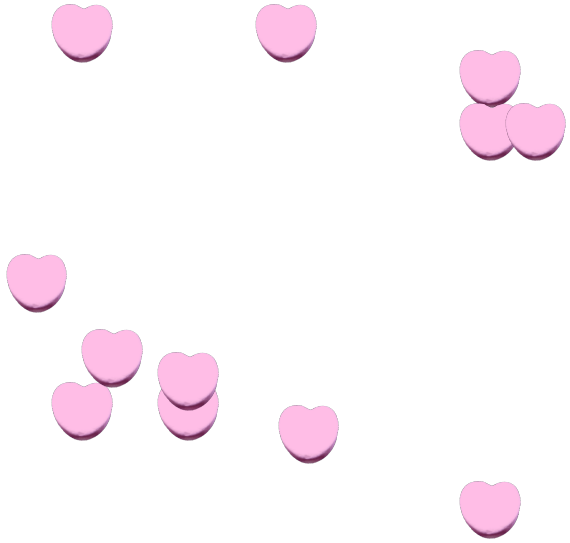

There are _____ pink hearts in the group below.

2.

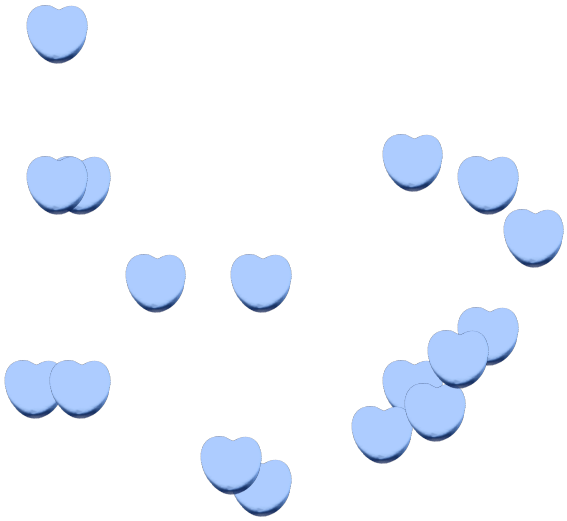

There are _____ blue hearts in the group below.

3.

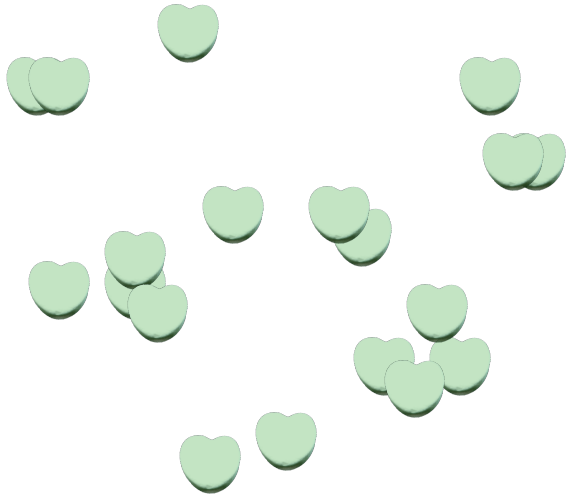

There are _____ green hearts in the group below.

4.

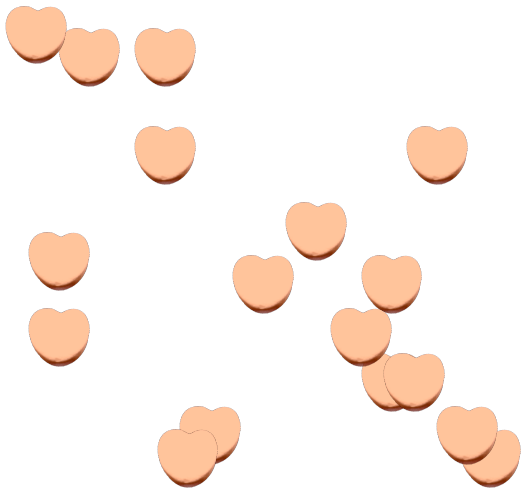

There are _____ orange hearts in the group below.

Counting Candy Hearts (C) Answers

Name: _____ Date: _____

Count how many candy hearts there are in each group.

1.

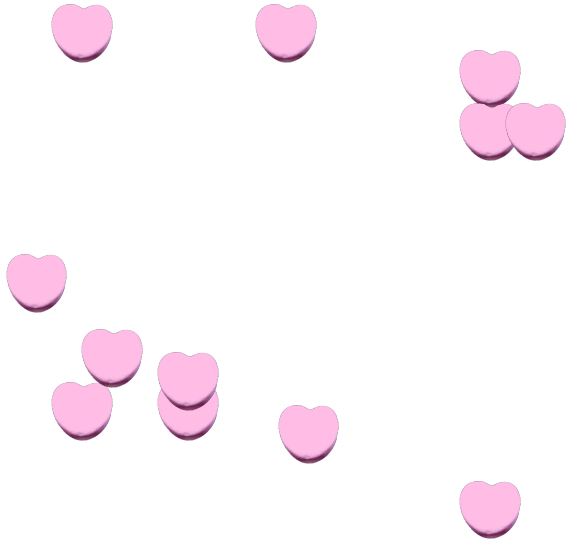

There are __12__ pink hearts in the group below.

2.

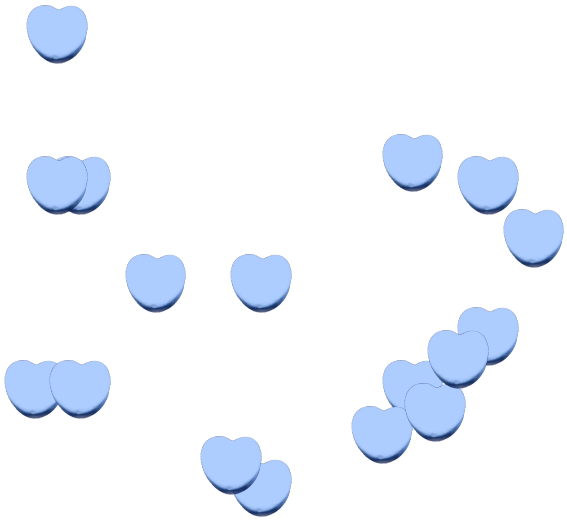

There are __17__ blue hearts in the group below.

3.

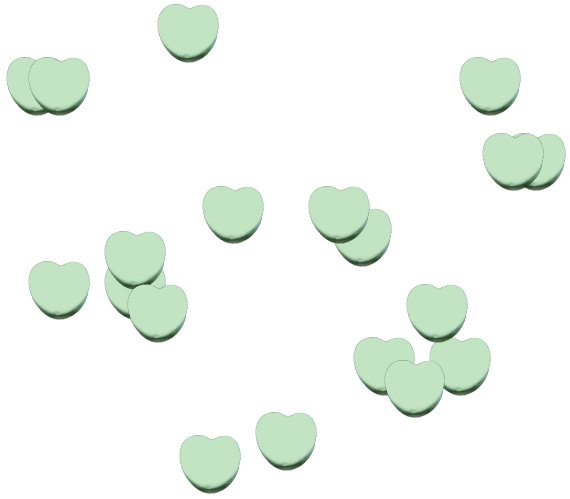

There are __19__ green hearts in the group below.

4.

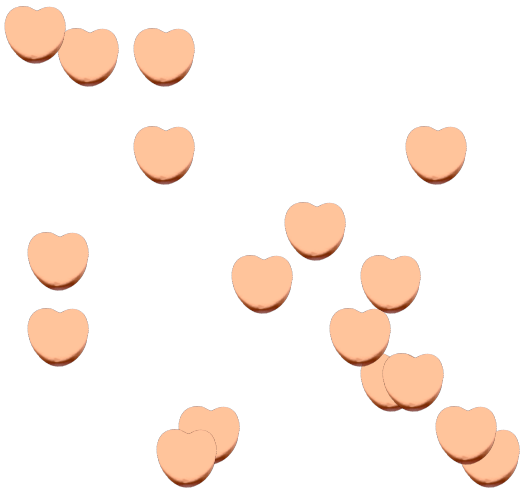

There are __17__ orange hearts in the group below.

Counting Candy Hearts (D)

Name: _____ Date: _____

Count how many candy hearts there are in each group.

1.

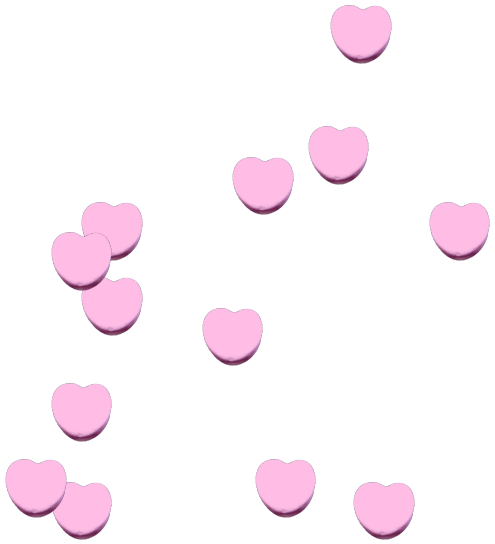

There are _____ pink hearts in the group below.

2.

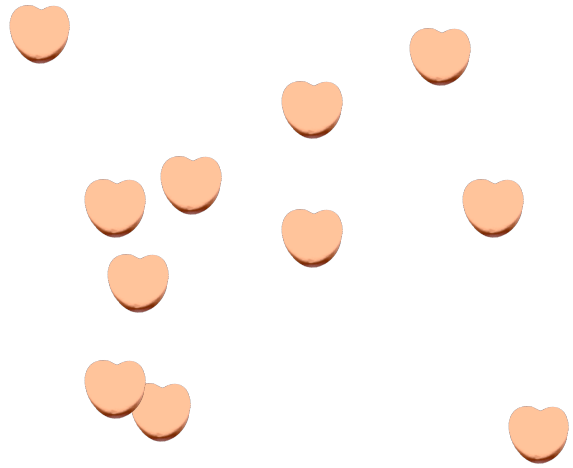

There are _____ orange hearts in the group below.

3.

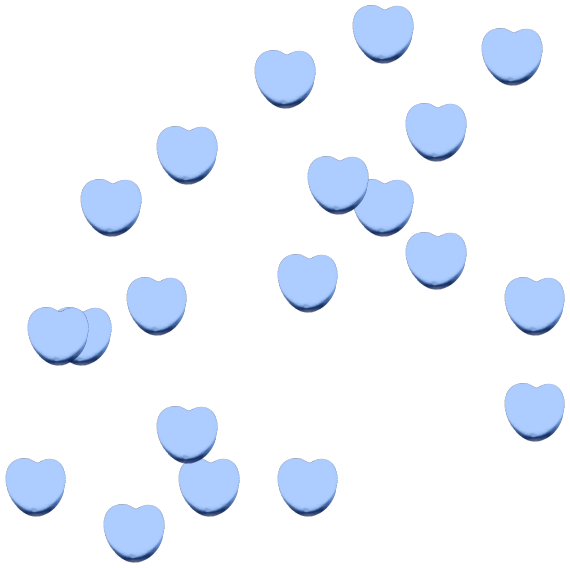

There are _____ blue hearts in the group below.

4.

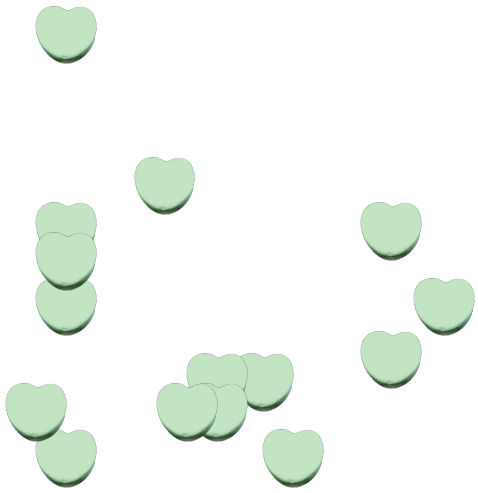

There are _____ green hearts in the group below.

Counting Candy Hearts (D) Answers

Name: _____ Date: _____

Count how many candy hearts there are in each group.

1.

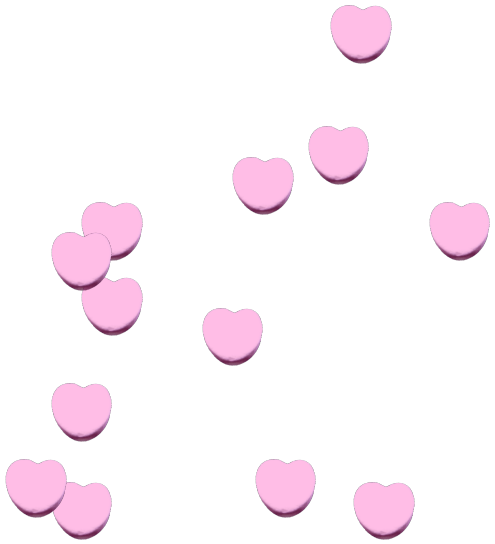

There are __13__ pink hearts in the group below.

2.

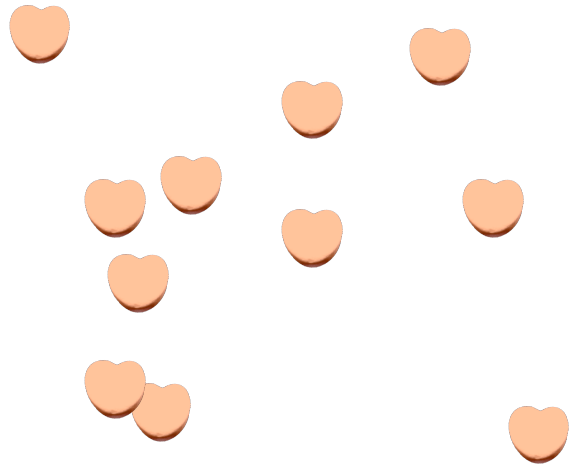

There are __11__ orange hearts in the group below.

3.

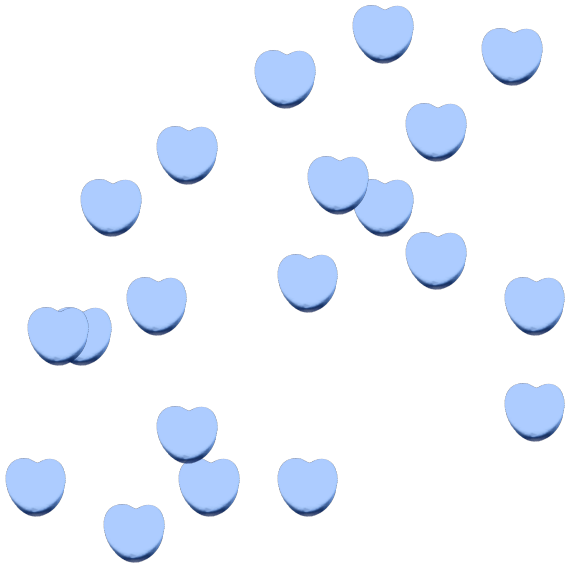

There are __20__ blue hearts in the group below.

4.

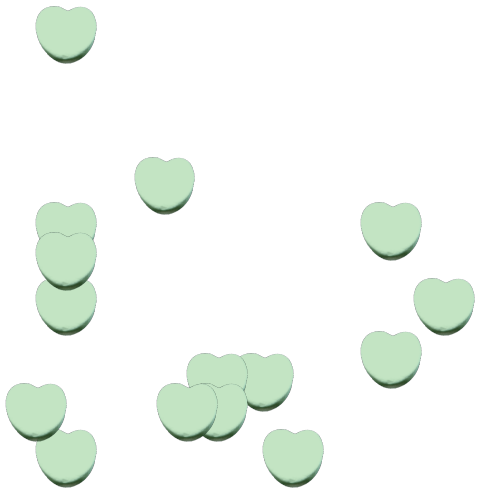

There are __15__ green hearts in the group below.

Counting Candy Hearts (E)

Name: _____ Date: _____

Count how many candy hearts there are in each group.

1.

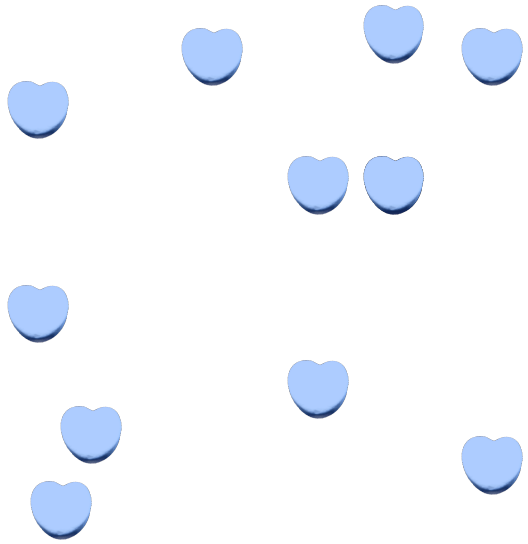

There are _____ blue hearts in the group below.

2.

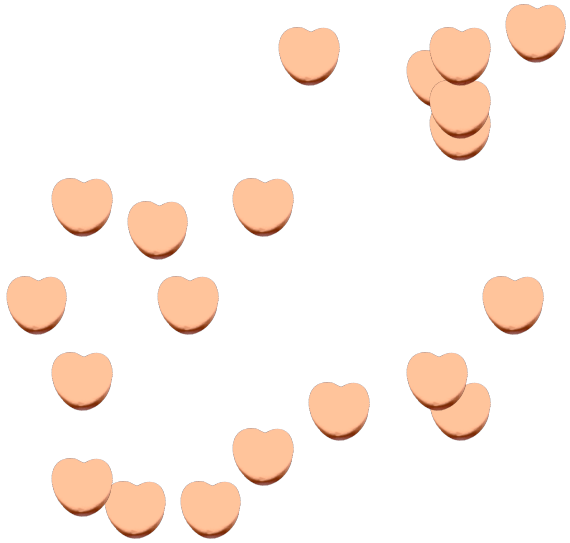

There are _____ orange hearts in the group below.

3.

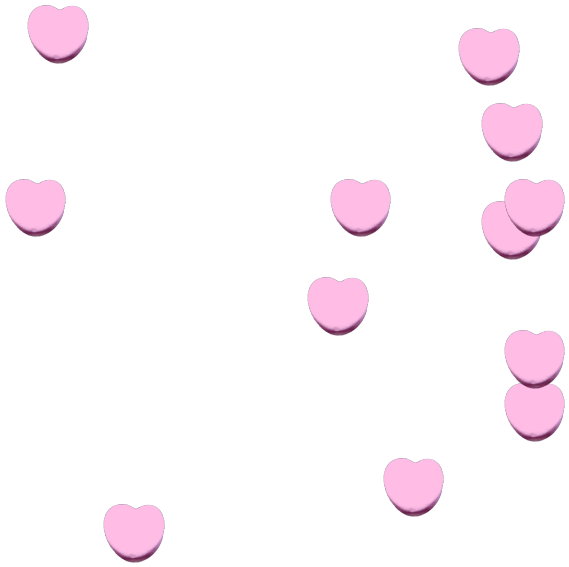

There are _____ pink hearts in the group below.

4.

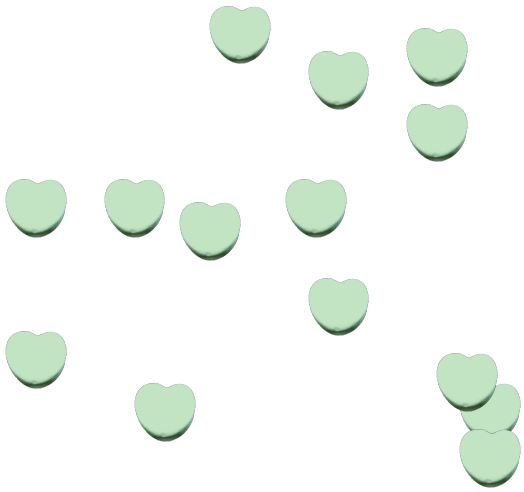

There are _____ green hearts in the group below.

Counting Candy Hearts (E) Answers

Name: _____ Date: _____

Count how many candy hearts there are in each group.

1.

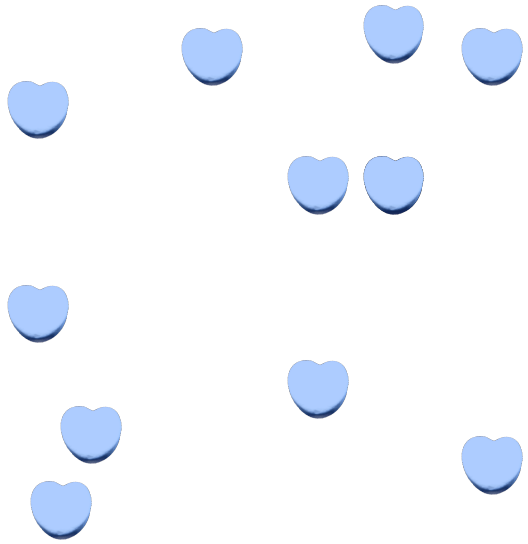

There are __11__ blue hearts in the group below.

2.

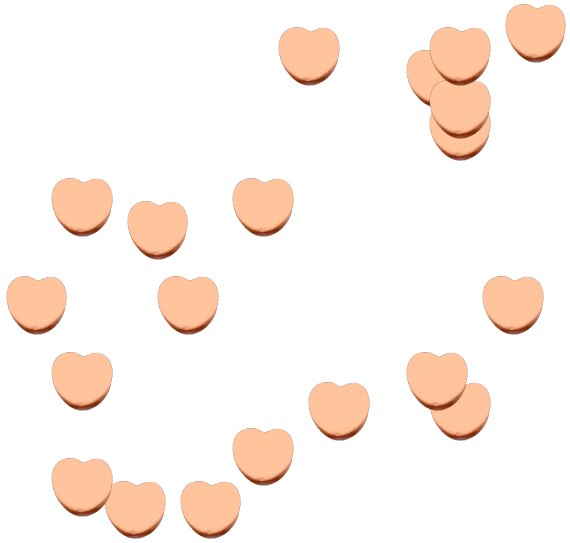

There are __20__ orange hearts in the group below.

3.

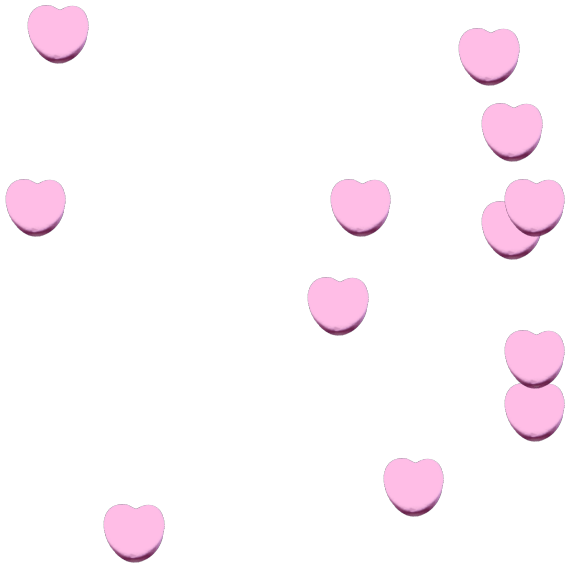

There are __12__ pink hearts in the group below.

4.

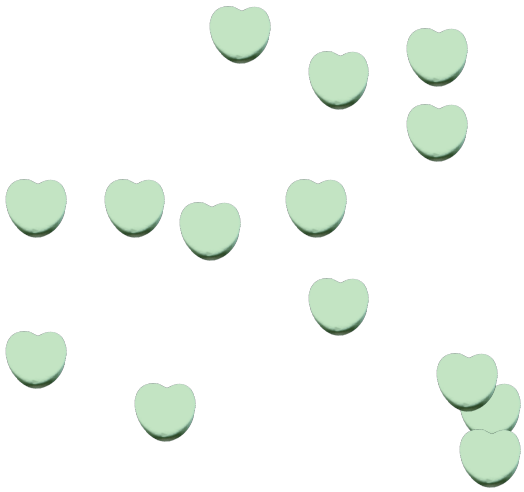

There are __14__ green hearts in the group below.

Counting Candy Hearts (F)

Name: _____ Date: _____

Count how many candy hearts there are in each group.

1.

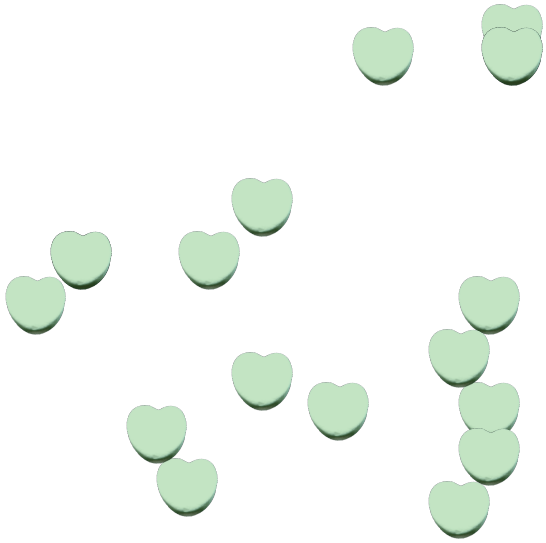

There are _____ green hearts in the group below.

2.

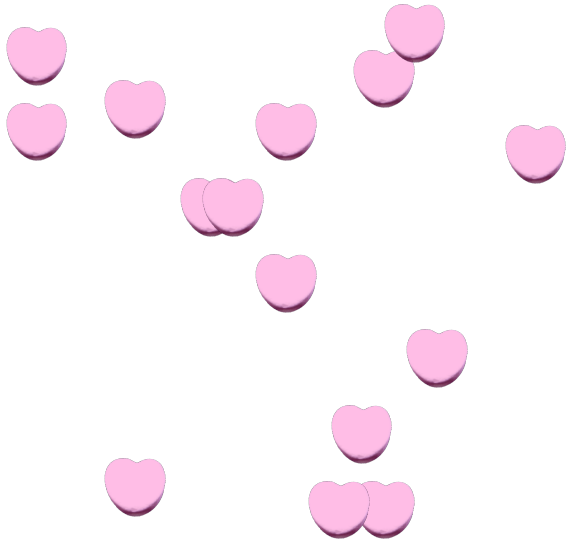

There are _____ pink hearts in the group below.

3.

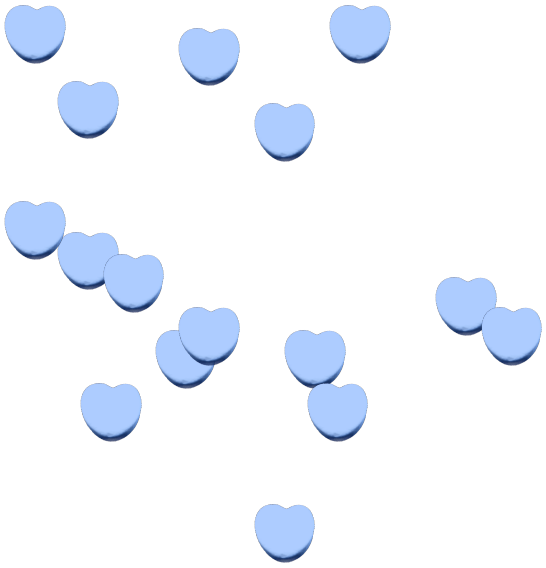

There are _____ blue hearts in the group below.

4.

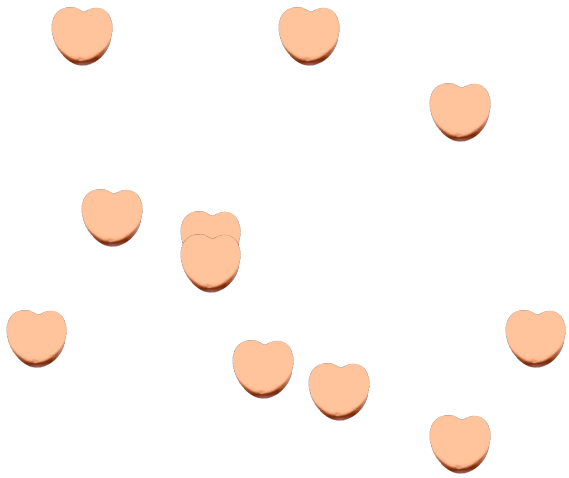

There are _____ orange hearts in the group below.

Counting Candy Hearts (F) Answers

Name: _____ Date: _____

Count how many candy hearts there are in each group.

1.

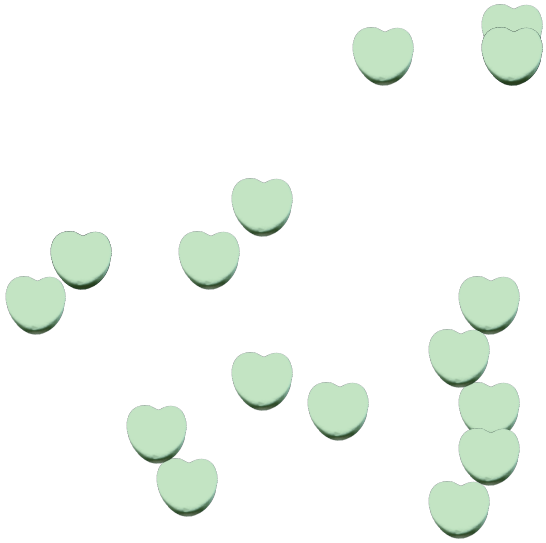

There are __16__ green hearts in the group below.

2.

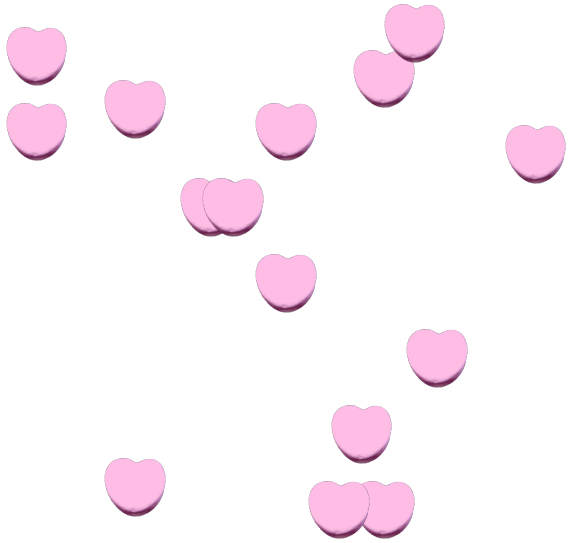

There are __15__ pink hearts in the group below.

3.

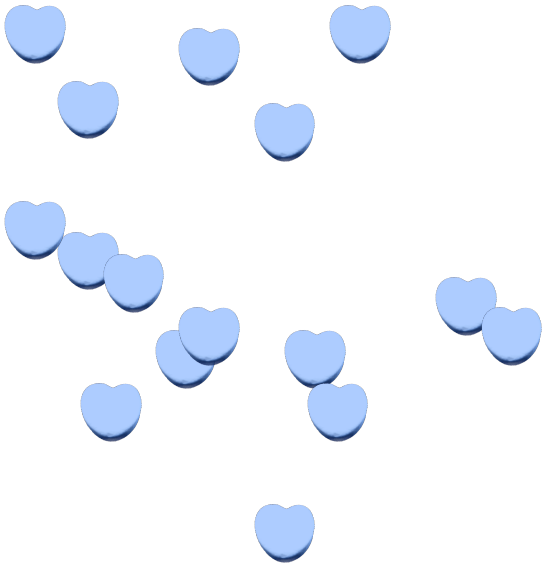

There are __16__ blue hearts in the group below.

4.

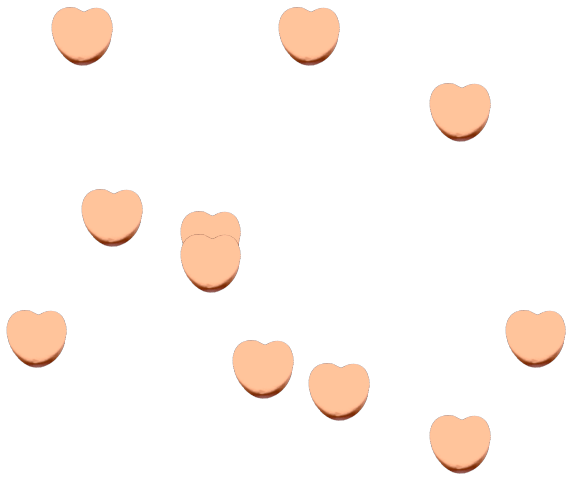

There are __11__ orange hearts in the group below.

Counting Candy Hearts (G)

Name: _____ Date: _____

Count how many candy hearts there are in each group.

1.

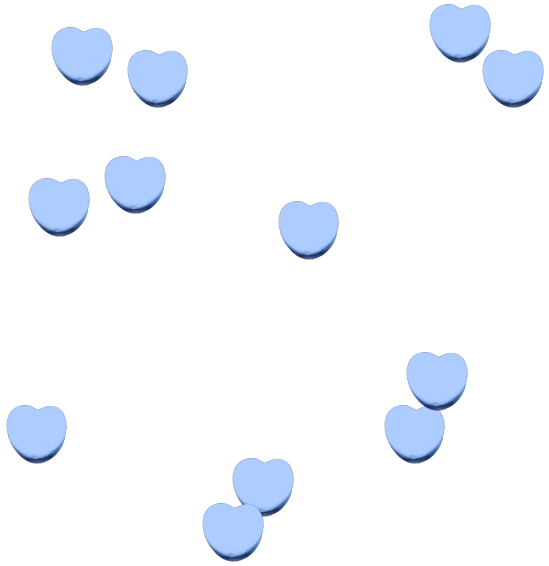

There are _____ blue hearts in the group below.

2.

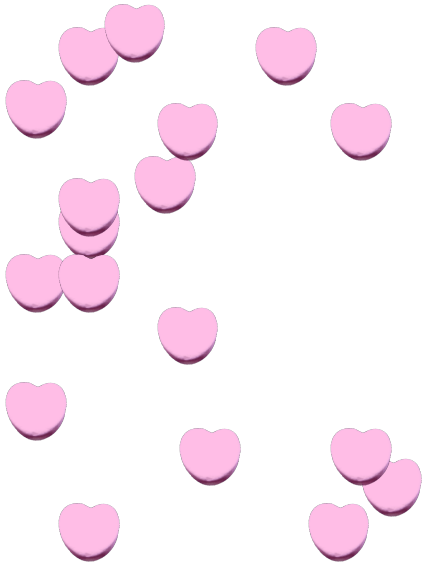

There are _____ pink hearts in the group below.

3.

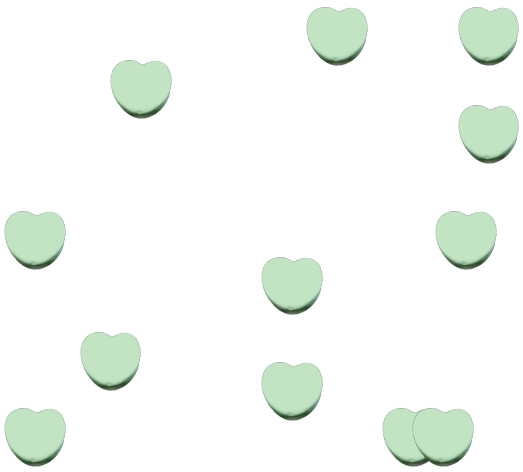

There are _____ green hearts in the group below.

4.

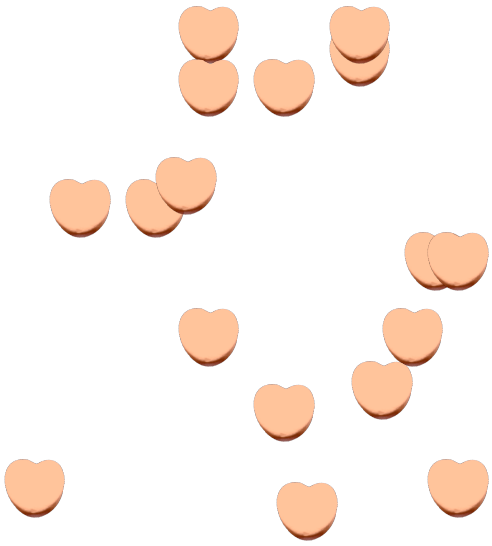

There are _____ orange hearts in the group below.

Counting Candy Hearts (G) Answers

Name: _____ Date: _____

Count how many candy hearts there are in each group.

1.

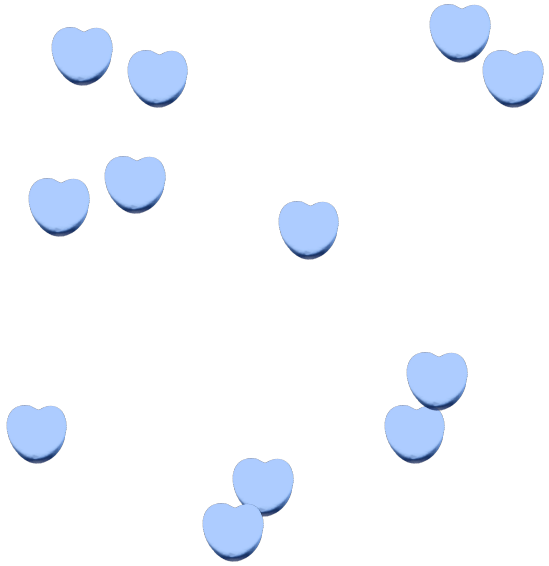

There are __12__ blue hearts in the group below.

2.

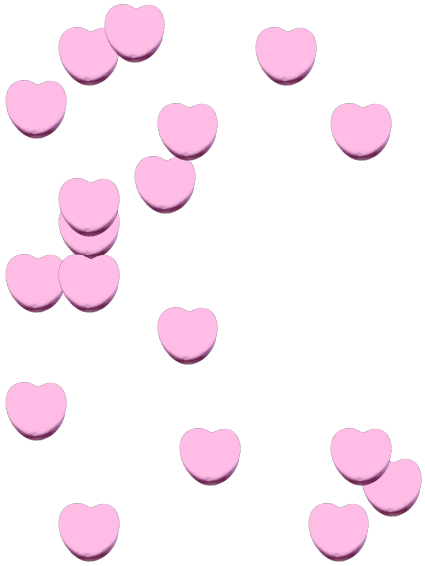

There are __18__ pink hearts in the group below.

3.

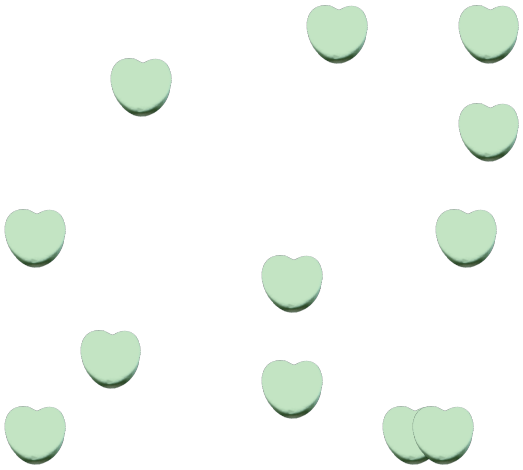

There are __12__ green hearts in the group below.

4.

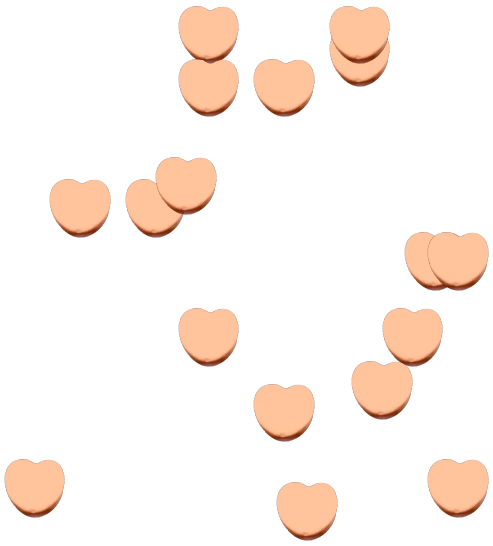

There are __17__ orange hearts in the group below.

Counting Candy Hearts (H)

Name: _____ Date: _____

Count how many candy hearts there are in each group.

1.

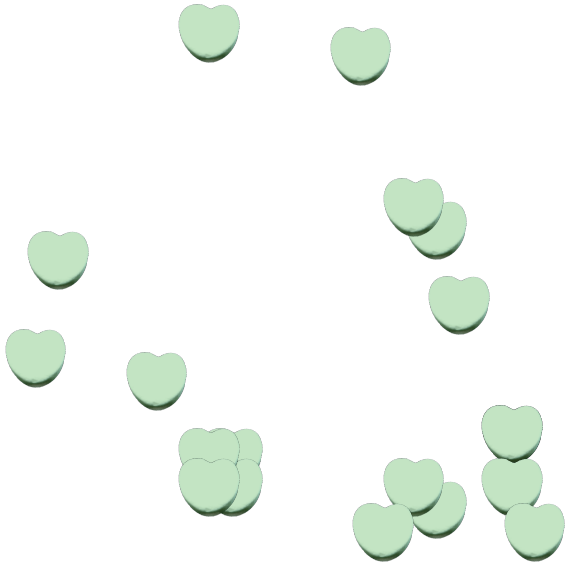

There are _____ green hearts in the group below.

2.

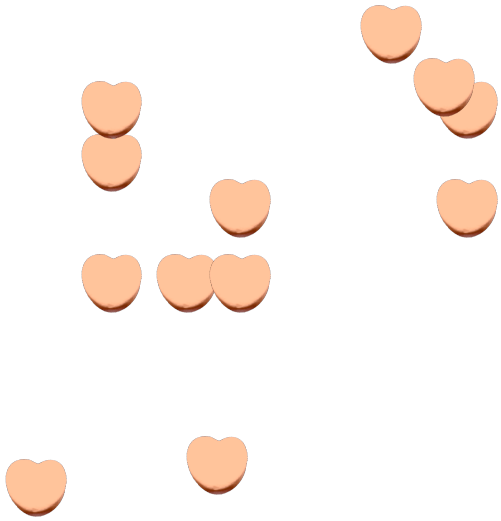

There are _____ orange hearts in the group below.

3.

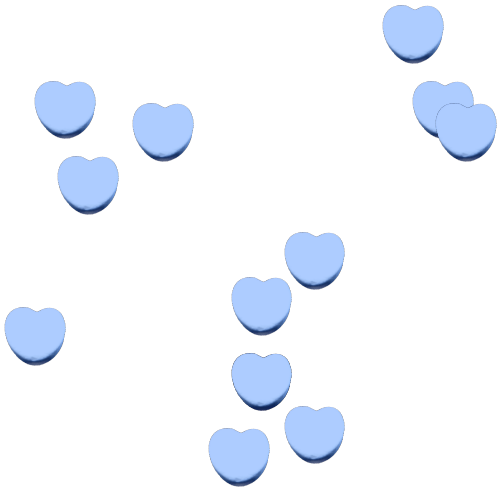

There are _____ blue hearts in the group below.

4.

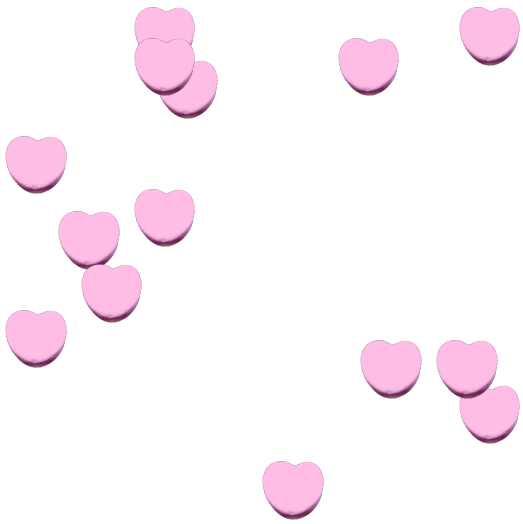

There are _____ pink hearts in the group below.

Counting Candy Hearts (H) Answers

Name: _____ Date: _____

Count how many candy hearts there are in each group.

1.

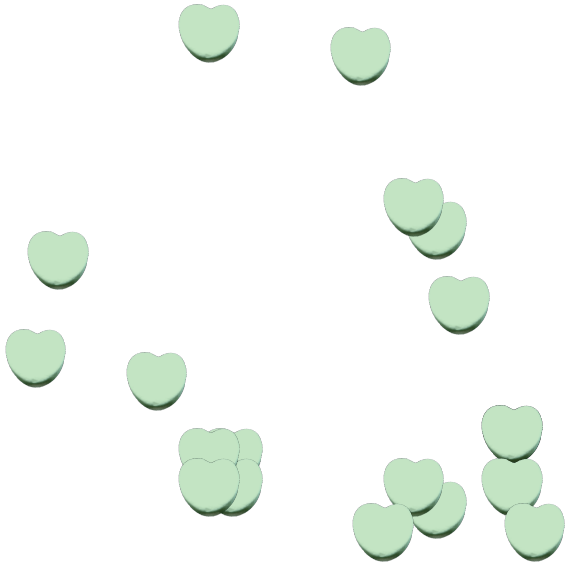

There are __18__ green hearts in the group below.

2.

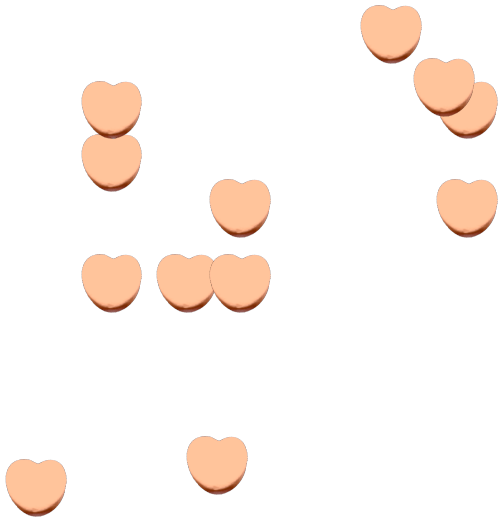

There are __12__ orange hearts in the group below.

3.

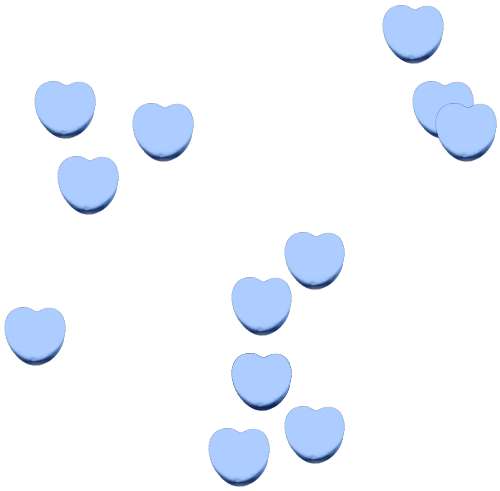

There are __12__ blue hearts in the group below.

4.

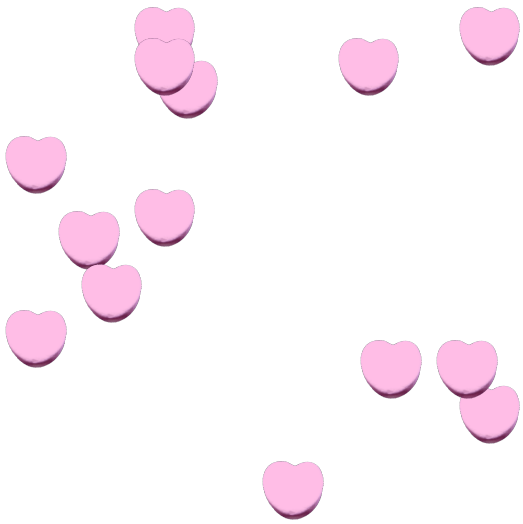

There are __14__ pink hearts in the group below.

Counting Candy Hearts (I)

Name: _____ Date: _____

Count how many candy hearts there are in each group.

1.

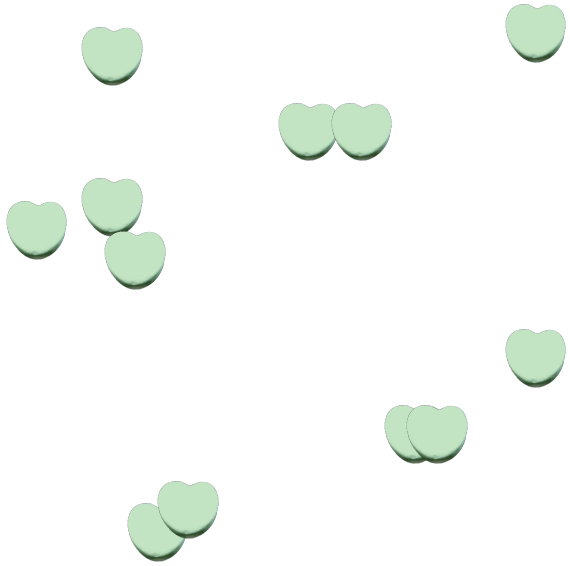

There are _____ green hearts in the group below.

2.

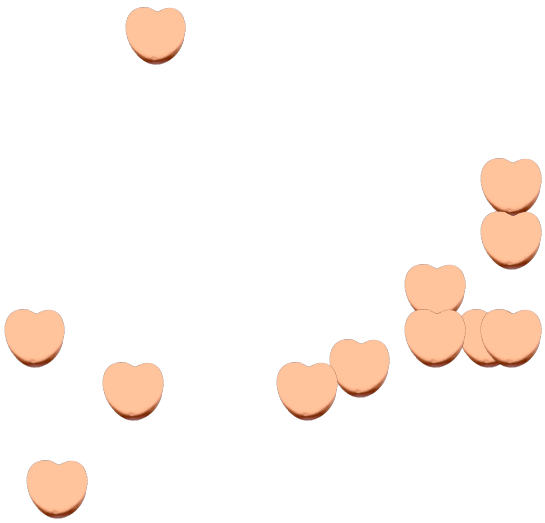

There are _____ orange hearts in the group below.

3.

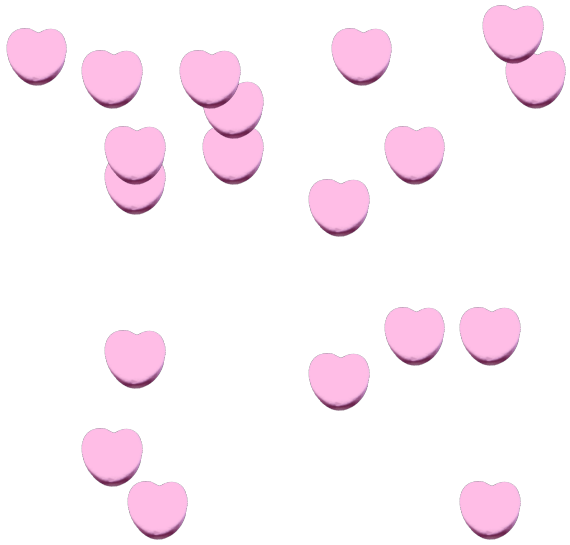

There are _____ pink hearts in the group below.

4.

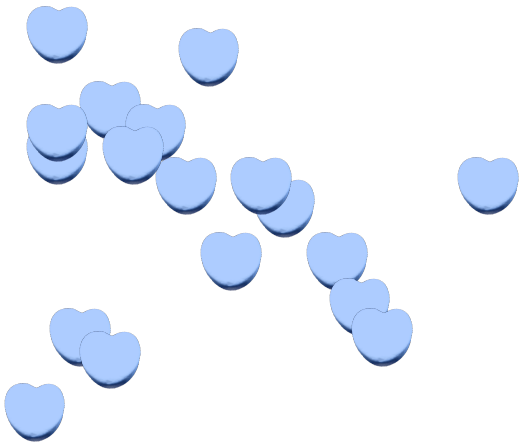

There are _____ blue hearts in the group below.

Counting Candy Hearts (I) Answers

Name: _____ Date: _____

Count how many candy hearts there are in each group.

1.

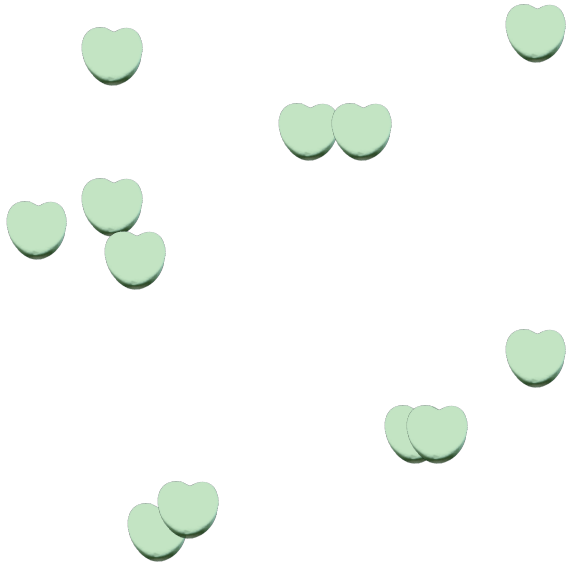

There are __12__ green hearts in the group below.

2.

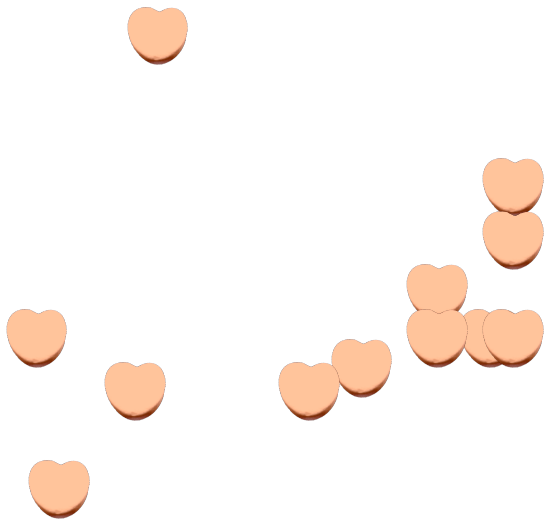

There are __12__ orange hearts in the group below.

3.

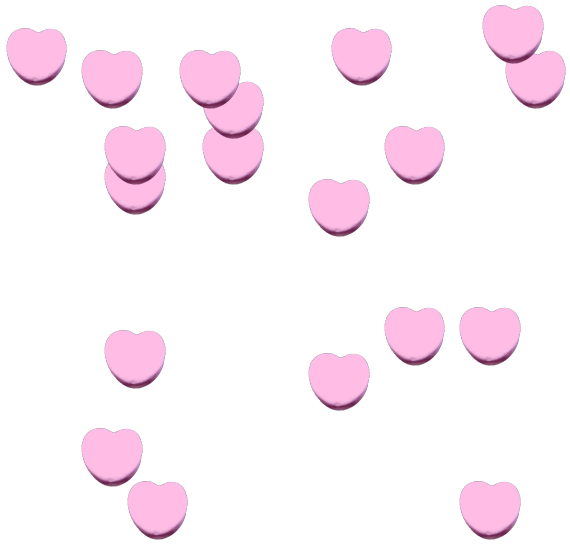

There are __19__ pink hearts in the group below.

4.

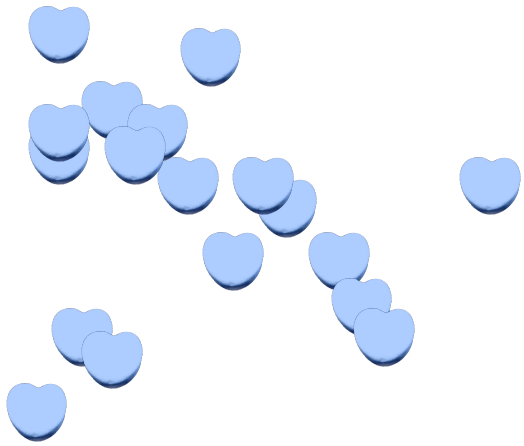

There are __18__ blue hearts in the group below.

Counting Candy Hearts (I)

Name: _____ Date: _____

Count how many candy hearts there are in each group.

1.

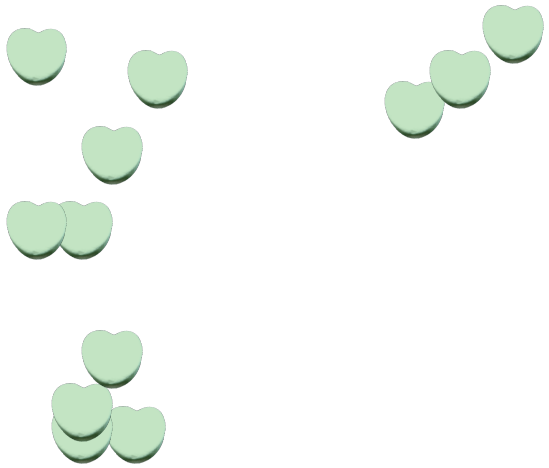

There are _____ green hearts in the group below.

2.

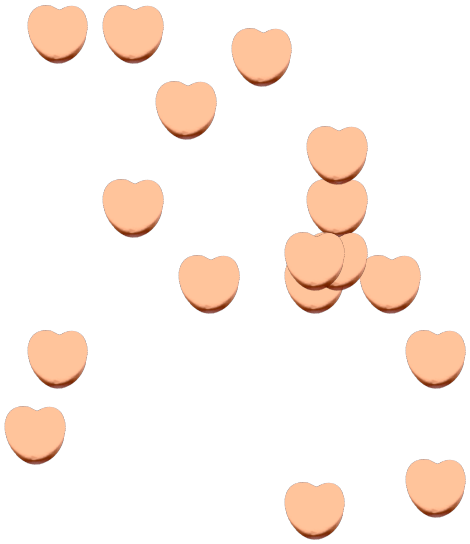

There are _____ orange hearts in the group below.

3.

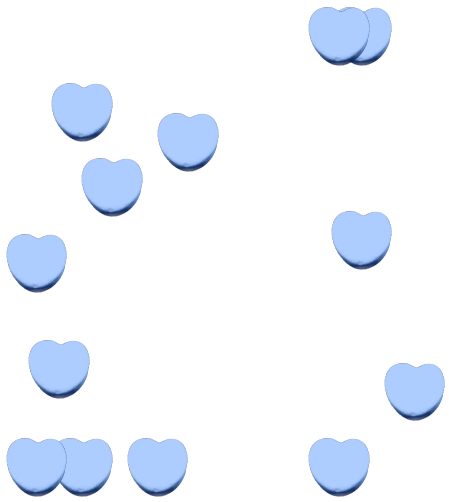

There are _____ blue hearts in the group below.

4.

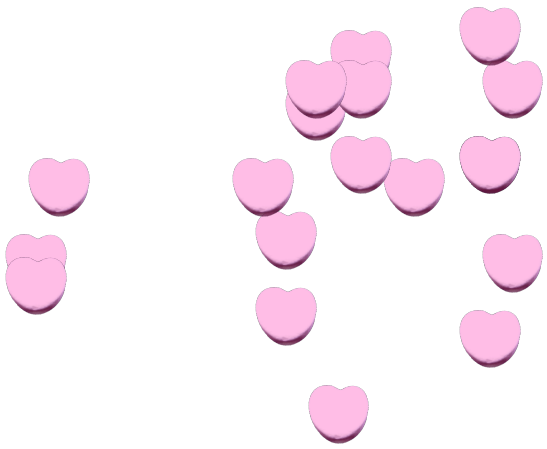

There are _____ pink hearts in the group below.

Counting Candy Hearts (I) Answers

Name: _____ Date: _____

Count how many candy hearts there are in each group.

1.

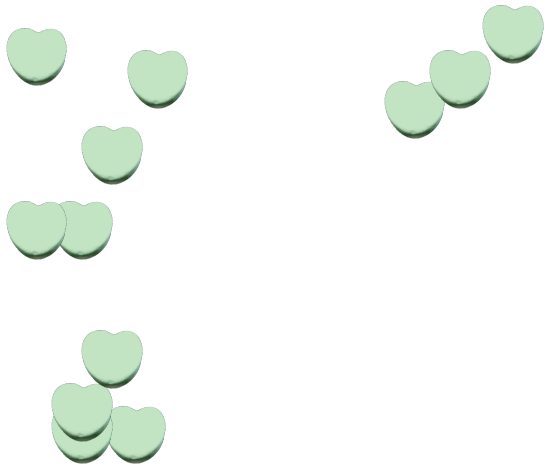

There are __12__ green hearts in the group below.

2.

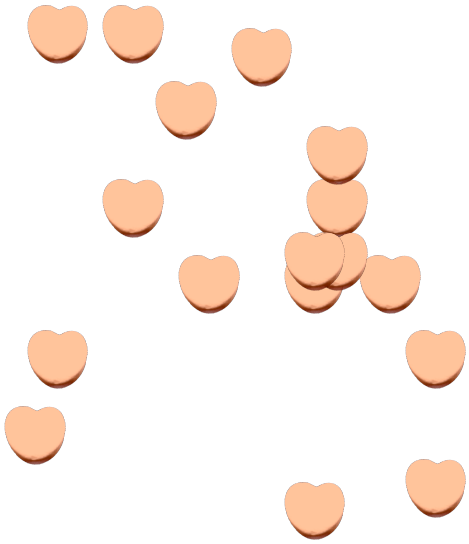

There are __17__ orange hearts in the group below.

3.

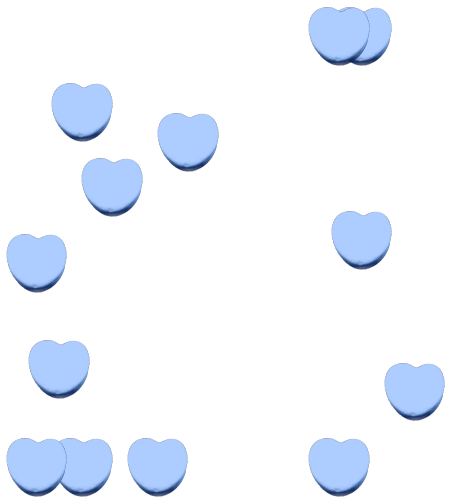

There are __13__ blue hearts in the group below.

4.

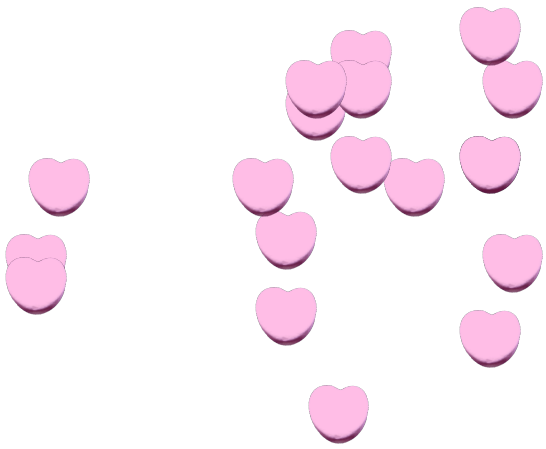

There are __18__ pink hearts in the group below.